Matric No:_____

NAPIER UNIVERSITY

SCHOOL OF COMPUTING

MODULE NO: CO22001 L

DATABASE SYSTEMS (LAUDER COLLEGE)

ACADEMIC SESSION: 2004-05

EXAMINATION DIET: JANUARY

TRIMESTER: ONE

EXAM DURATION: 2 HOURS

READING TIME: NONE

EXAM PAPER INFORMATION

Answer ALL questions.

Answers must be inserted on the EDPAC answer sheet provided using an HB pencil.

For full instructions see next page.

Select ONE from (a) to (e)

Number of pages – TWENTY-FIVE

Number of questions – FORTY

Number of sections – ONE

EXAMINERS: John Old, Ken Chisholm, Gordon Russell, Jessie Kennedy

PLEASE READ THE FULL INSTRUCTIONS BEFORE COMMENCING WRITING

Instructions to Candidates -

Write the following details in the top of the **Candidate Name** section **in this order**:

Your surname
Your Initials

In the machine readable part of the name section, make a **horizontal mark between the two brackets** on the letter of your choice to enter the following details in **machine readable** form **in this order:**

Your surname
Your initials

e.g. **[R] [U] [S] [S] [E] [L] [L] [G]**

In the box named **Candidate Number** mark in your **matriculation number.**

In the box named **Subject Code**, mark in **001**

Leave the subject box blank.

At the end of the test, return **your answer sheet** to the invigilator.

Attempt **all** of the following questions. The test consists of 40 multiple choice questions.

All the questions offer five options. For each you are required to indicate which you consider the single most appropriate answer. Indicate your selection by making a mark in the row on the answer sheet corresponding to the question number. Use an HB pencil and make a mark the width of the column (A - E), which corresponds to your chosen answer. To change an answer put the mark in the new column and **circle** the correction.

1. If a system can enforce referential integrity, then this ensures that

   a. a record is always referred to from another record
   b. a record can never contain a null value for a foreign key attribute.
   c. a foreign key attribute in a record always refers to another record which does not contain nulls
   d. a foreign key attribute in a record always refers to another record which contains nulls
   e. a non-null foreign key attribute always refers to another record

Mark: (1)

2. A golf club proposes to hold a database about members, instead of the current paper-based card system. (Please note that understanding of golf terms and/or any particular field is not assumed or indeed necessary). The current membership cards hold the following fields:

   Member Details:

```
Name, DOB, Category, Handicap, BufferValue, Increment,
Decrement, Home Club, Yardage, SSS
```

   The following functional dependencies are identified:

```
FD1: Name, DOB    => Handicap, HomeClub
FD2: DOB          => Category
                          (i.e. Junior, Ordinary, Senior
                          or Veteran etc.)
FD3: Handicap     => BufferValue, Increment, Decrement
                          (The SGU Handicap system)
FD4: Yardage      => SSS
                          (The Standard Scratch Score -
                          an indication of the difficulty
                          of the course based on its
                          total length in yards.)
```

   From this a third normal form of the relations has been produced which involves the following relations:

```
Member          concerns each individual member
Categories      concerns each type of membership
Handicap        concerns each class of golfer
Yardage         concerns each class of golf course
```

   What type of functional dependency describes FD4?

   a. A P.K.D.
   b. A whole-key dependency
   c. A virtual dependency
   d. A transitive dependency
   e. None of the above

Mark: (1)

3. Continuing from the previous question

   Select the appropriate description of the Handicap relation

   a. `Handicap: Handicap, BufferValue, Increment, Decrement`
   b. `Handicap: Handicap, BufferValue`
   c. `Handicap: BufferValue, Increment, Decrement, Handicap`
   d. `Handicap: Name, DOB, Handicap`
   e. `Handicap: Handicap, Name, DOB`

Mark: (1)

4. Select the TRUE statement which would indicate data in the database as "redundant".

   a. It is unique in the database
   b. It can be derived from other data in the database.
   c. Secondary keys are not unique
   d. A VIEW has the same data as a TABLE.
   e. The data has not yet been COMMITTED to the database

Mark: (1)

5. Given the following relation and dependencies, state which normal form the relation is in.

```
R(p,q,r,s,t)
p,q -> r,s,t
r,s -> p,q,t
t -> s
```

   a. Unnormalised
   b. First normal form
   c. Second normal form
   d. Third normal form
   e. BCNF

Mark: (1)

6. An athletics meeting involves several competitors who participate in a number of events. The database is intended to record who is to take part in which event and to record the outcome of each event. As results become available the winner attribute will be updated with the cid of the appropriate competitor.

```
Competitor(cid, name, nationality)
Event(eid, description, winner)
Competes(cid, eid)
```

Competitor		
cid	**name**	**nationality**
01	Pat	British
02	Hilary	British
03	Sven	Swedish
04	Pierre	French

Event		
eid	**description**	**winner**
01	running	
02	jumping	
03	throwing	

Competes	
cid	**eid**
01	01
02	01
03	02
04	02
04	03

Select the true statement

a. Competes is the Cartesian product of Competitor and Event
b. At least one of the tables is **NOT** in third normal form
c. There is no means to represent a tie in a particular event.
d. The Event table has a composite key
e. There is no means to represent a competitor taking part in more than one event

Mark: (1)

7. The following database contains weather measurements for a number of stations around the UK.. Each station is in a region, each station records a value for rainfall in cm and sunshine in hours.

```
region(regionid, name)
station(stationid, rainfall, sunshine, region)
```

REGIONID	NAME
1	BORDERS
2	FIFE
3	LOTHIAN

STATIONID	RAINFALL	SUNSHINE	REGION
1	10	2	1
2	11	4	1
3	55	0	3
4	23	1	3
5	17	6	2
6	11	4	2
7	41	3	2

Select the SQL statement which results in a list of the average rainfall for each region:

a.
```
SELECT name, AVG(rainfall)
FROM   region, station
WHERE  regionid = station.region
GROUP BY stationid;
```

b.
```
SELECT AVG(name), rainfall
FROM   region, station
WHERE  regionid = station.region
GROUP BY rainfall;
```

c.
```
SELECT name, AVG(rainfall)
FROM   region, station
WHERE  regionid = station.region
GROUP BY name;
```

d.
```
SELECT AVG(rainfall)
FROM   station
GROUP BY stationid;
```

e.
```
SELECT AVG(name) ,AVG(rainfall)
FROM   region, station
WHERE  regionid = station.region
GROUP BY rainfall;
```

Mark: (1)

8. Given the following relational database schema:

```
Customer(custno,name,address,telno,credit_rating)
Order(orderno,custno,data,delivery_date,total)
```

The following query is not well-formed SQL. Which of the following describes the main problem with the query.

```
select orderno,custno,date
from order
where total > 100
  union
      select * from order
      order by delivery_date
```

a. The layout is faulty
b. The join condition is missing
c. Incompatible condition clauses
d. The selects cannot be unioned
e. Keywords are in lower case

Mark: (1)

9.
```
SELECT a,b FROM c,d
```
where c has 10 records and d has 10 records results in

a. A table with 0 records
b. A table with 10 records
c. A table with 100 records
d. A table with 1000 records
e. The number of records cannot be predicted.

Mark: (1)

10. Films Database

Consider the following database:
MOVIE(id,title,yr)
ACTOR(id,name)
CASTING(movieid,actorid)

Identify the SQL command which will return the titles of all 1959 Marilyn Monroe films.

a. The following SQL...

```
SELECT title FROM movie,casting,actor
  WHERE    movieid = movie.id
  AND      name    = 'Marilyn Monroe'
;
```

b. The following SQL...

```
SELECT title FROM movie,casting,actor
  WHERE    movieid  = movie.id
  AND      actor.id = actorid
  AND      movie.yr = casting.yr
  AND      name     = 'Marilyn Monroe'
  AND      yr = 1959
;
```

c. The following SQL...

```
SELECT title FROM movie,actor
  WHERE    name    = 'Marilyn Monroe'
  AND      yr = 1959
;
```

d. The following SQL...

```
SELECT title FROM movie,casting,actor
  WHERE    movieid  = movie.id
  AND      actor.id = actorid
  AND      name     = 'Marilyn Monroe'
  AND      yr = 1959
;
```

e. None of the above

Mark: (1)

11. The role of a DBA includes which of the following topics

    a. user interfaces, salary budgeting, performance monitoring.
    b. Loading data, evaluating new database systems, performance monitoring
    c. security, system testing, java programming
    d. Installing databases, C++ programming, user support.
    e. Supporting all programming languages which might be used with a database.

Mark: (1)

12. A back-up and recovery regime should protect an organisation against:

    a. corrupt media
    b. incorrect data
    c. inconsistent data
    d. insecure data
    e. data validation

Mark: (1)

13. In relational database evolution, "Conceptual Design" is the stage where we map

    a. ER diagrams into tables
    b. Specification into ER diagrams
    c. ER diagrams into relations
    d. Specification into relations
    e. Specification into Marketing Ideas

Mark: (1)

14.

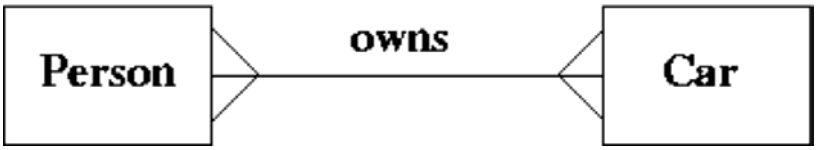

Given the following portion of an ER diagram with a n:m relationship which of the following is the correct rule for mapping it in to a relational schema?

a. Take the primary key from person and add it to the car relation as a foreign key.
b. Take the primary key from car and add it to the person relation as a foreign key.
c. Subsume one of the relations into the other.
d. All of the above will work.
e. Take the primary key from both car and person and put them into a new relation called "owns".

Mark: (1)

15. In the ANSI/SPARC three level database model, the external view is best described by which one of the following options:

a. It is the link between users and the storage structures.
b. It is the place where the storage structures link to the database.
c. It is not part of the model.
d. It is dependent on the underlying DBMS product used (e.g. Oracle, DBASE).
e. It is the place where the users interface to the DBMS.

Mark: (1)

16. Given the following relation select which of the ER diagrams could describe the relation.

```
R1(a,b,c,d)        d is a foreign key
R2(d,x,y)
```

a.

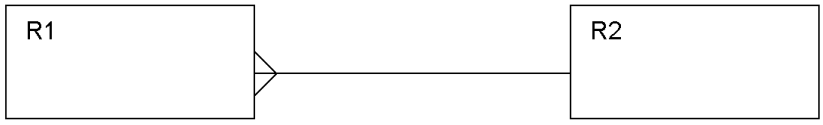

b.

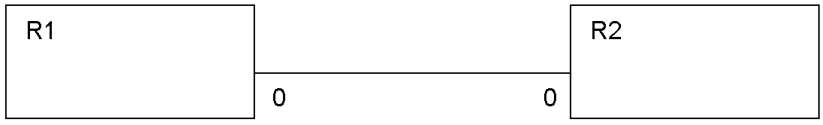

c.

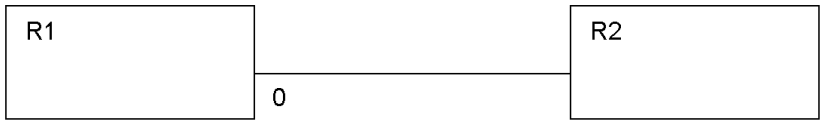

a. Diagram c.
b. Diagram b.
c. Diagram a.
d. two of the above
e. All three of a,b, and c.

Mark: (1)

17.

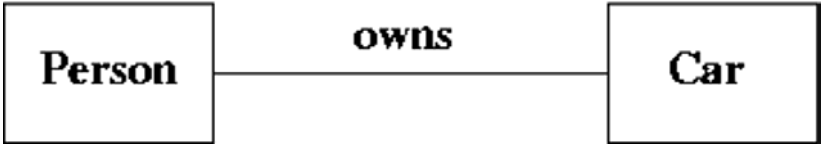

Given the following portion of an ER diagram with a 1:1 relationship which of the following is the correct rule for mapping it in to a relational schema?

a. Take the primary key from person and add it to the car relation as a foreign key.
b. Take the primary key from car and add it to the person relation as a foreign key.
c. Subsume one of the relations into the other.
d. All of the above will work.
e. Take the primary key from both car and person and put them into a new relation called "owns".

Mark: (1)

18. The external view of the ANSI-SPARC architecture chiefly concerns:

a. the way the data is actually stored
b. the formal description of the data
c. the way individual users see the data
d. the data that users outside the company are permitted to view
e. the interface to other applications

Mark: (1)

19.

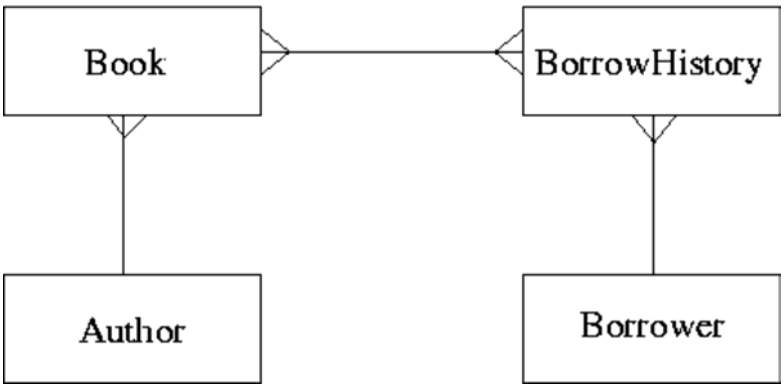

ER Scenario
The scenario described here is that of a book library. Books in the library can be borrowed by a borrower, and a complete history of all the books a borrower has borrowed is held in the BorrowHistory entity set. All books must have an author.

The attributes of each entity set are listed below:

```
Author(name,country)
Book(title,publisher)
BorrowHistory(when-borrowed,when-due-back)
Borrower(name,address,date-of-birth)
```

ER Scenario 1 is a good example of:

a. A Tsunami
b. A Chasm Trap
c. A Fan Trap
d. A Cliff Trap
e. None of the above

Mark: (1)

20.

job		
reference	**employer**	**salary**
01	Napier	£20000
02	GCHQ	£22000
03	Napier	£24000

requirement	
job	**skill**
01	Unix Admin
01	Oracle Admin
02	Unix Admin
02	Number Theory

Select the term which best describes the cardinality of the relationship between the table job to the table requirement.

a. some to many
b. one to one
c. one to many
d. many to many
e. many to one

Mark: (1)

21. Which of the following is part of the ANSI/SPARC three level architecture model.

a. conceptual
b. client
c. contextual
d. contactable
e. coaxial

Mark: (1)

22. Given the following transaction schedule:

time	TRANSACTION 1	TRANSACTION 2	TRANSACTION 3
t1	read(A)		
t2		read(B)	read(B)
t3	read(B)		
t4		write(C)	
t5			write(B)
t6			read(A)
t7			write(A)
t8	write(A)		
t9	write(C)		

Which of the following precedence graphs depicts the above scerario?

a.
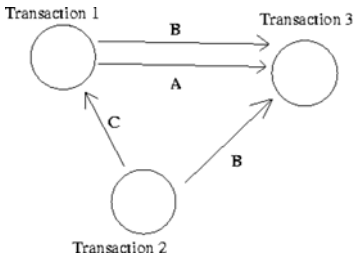

b.
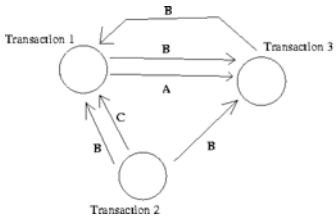

c.
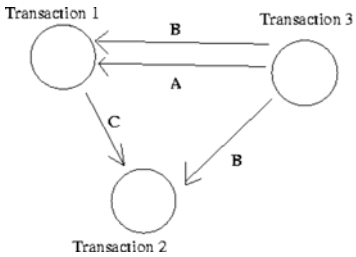

d.
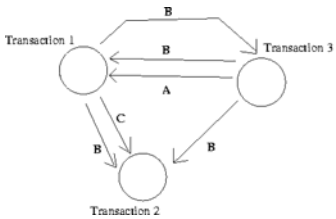

e. None of the above.

Mark: (1)

23. Which of the following is NOT one of the ACID properties of transactions.

a. Atomic
b. Durable
c. Consistency preserving
d. Isomorphic
e. All of the above are properties of ACID.

Mark: (1)

24. 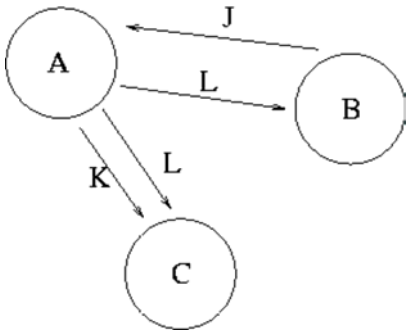

The graph in the Transaction Scenario was produced from the following schedule. time

time	Transaction A	Transaction B	Transaction C
1		WRITE(J)	
2	READ(J)		
3	WRITE(K)		
4			READ(K)
5	WRITE(L)		
6		READ(L)	
7			READ(L)
8	COMMIT		
9		COMMIT	
10			COMMIT

Compare the precedence graph to the transaction schedule, and select the TRUE statement from the following:

a. The precedence graph is accurately drawn
b. The circles should contain the attributes, and the loops labeled with the transaction names.
c. One or more of the loops are missing
d. One or more of the arrows are pointing the wrong way
e. Errors in BOTH loops and arrow direction

Mark: (1)

25. Using DEFERRED UPDATE, modifications made by a transaction which has not yet aborted or committed

    a. are applied in the same way as in IMMEDIATE UPDATE.
    b. are applied to the log file and then the disk
    c. are applied only to the disk
    d. are applied only to the log file
    e. None of the above

Mark: (1)

26. A database includes two relations S and P

S

Matric_No	F_Name	L_Name	Prog_Code
04009991	Alicia	Smith	0001
04009992	Alan	Smith	0002
04009993	John	Bush	NULL

P

Prog_Code	P_Name
0001	Computing
0002	Soft. Eng.

The result of the natural join of S and P is:

a.

Matric_No	F_Name	L_Name	Prog_Code	Prog_Code	P_Name
04009991	Alicia	Smith	0001	0001	Computing
04009991	Alicia	Smith	0001	0002	Soft. Eng.
04009992	Alan	Smith	0002	0001	Computing
04009992	Alan	Smith	0002	0002	Soft. Eng.
04009993	John	Bush	NULL	NULL	NULL
04009993	John	Bush	NULL	NULL	NULL

b.

Matric_No	F_Name	L_Name	Prog_Code	P_Name
04009991	Alicia	Smith	0001	Computing
04009992	Alan	Smith	0002	Soft. Eng.

c.

Matric_No	F_Name	L_Name	Prog_Code	P_Name
04009991	Alicia	Smith	0001	Computing
04009992	Alan	Smith	0002	Soft. Eng.
04009993	John	Bush	NULL	NULL

d.

Matric_No	F_Name	L_Name	Prog_Code	Prog_Code	P_Name
04009991	Alicia	Smith	0001	0001	Computing
04009991	Alicia	Smith	0001	0002	Soft. Eng.
04009992	Alan	Smith	0002	0001	Computing
04009992	Alan	Smith	0002	0002	Soft. Eng.
04009993	John	Bush	NULL	0001	Computing
04009993	John	Bush	NULL	0002	Soft. Eng.

e. None of the above

Mark: (1)

27. Relation C is the join of relation A and relation B on condition *p*. Which of the following statements must be **true in all cases**?

    a. The arity of C is greater than the arity of A
    b. The cardinality of C is less than the cardinality of A
    c. The arity of C is less than the arity of A
    d. The cardinality of C is greater than the cardinality of A
    e. None of the above

Mark: (1)

28. The option of dropping a secondary index to a table is being considered. Which of the following is most likely to be a consequence of dropping the index?

    a. Certain insertions may be faster
    b. Certain seek operations may be faster.
    c. Certain updates may be slower
    d. More disk space may be required
    e. Certain foreign key relations may not be maintained

Mark: (1)

29. Which of the following is TRUE concerning TRANSFER TIME for hard drives.

    a. Transfer time is measured in Mbytes.
    b. Seek time is greater than transfer time.
    c. Depends on the number of files being transferred.
    d. Is the time to move data from the disk surface to the hard drive.
    e. Must be measured as a ratio of seek time.

Mark: (1)

30. With respect to the B+ tree index method, select the TRUE statement:

    a. Only the primary key field may have a B+ tree index.
    b. Records are physically stored in primary key order.
    c. B+ trees use a hashing algorithm.
    d. The index tree may become unbalanced as a result of updates.
    e. None of the above.

Mark: (1)

31. Select the TRUE statement.

    a. SQL cursors indicate the next line of code to be executed in a C++ program.
    b. SQL is embedded within a C++ program to increase the speed of the C++ program.
    c. SQL is embedded to make C++ programs more efficient.
    d. SQL embedded in C++ provides facilities to extract data from a database.
    e. SQL is embedded within C++ to handle sequential file processing.

Mark: (1)

32. A PHP script is required to return the number of rows in the table X. Two approaches are being considered:

```
T1      A cursor based on the SQL statement
             "SELECT * FROM X" should be used.
T2      A cursor based on the SQL statement
             "SELECT COUNT(*) FROM X" should be used.
```

    a. T2 is feasible, T1 is not feasible.
    b. T1 and T2 are feasible however T2 is better.
    c. T1 and T2 are feasible however T1 is better.
    d. T1 is feasible, T2 is not feasible.
    e. Neither T1 nor T2 are feasible

Mark: (1)

33. Which of the following is a type of lock which cannot be obtained in Oracle.

    a. Insert lock
    b. Read lock
    c. Exclusive Lock
    d. Shared Lock
    e. Write Lock

Mark: (1)

34. Which one of the following techniques is sometimes used to solve integrity problems in a concurrent transaction scenario?

    a. Greedy algorithms.
    b. First-come first-served.
    c. First-fit.
    d. Strassens's algorithm.
    e. Two-phase locking.

Mark: (1)

35. A timetable database is required for a University Department. Each taught event is part of a module, each event will have exactly one member of staff associated and several individual students. Each event takes place in a single weekly time slot. Each time slot has a day of the week and a time of day associated. Staff and students can have more than one event to attend.

    Which of the following is the **best** approach to implementing the *students that attend* relationship using a relational database system?

    a. A repeating field *attends* is included as part of the *student* table
    b. A table *attends* contains an event/student pair for every instance of a student attending an event
    c. A repeating field *attends* is included as part of the *event* table
    d. A secondary *attends* key is added to the event table
    e. None of the above

Mark: (1)

36.

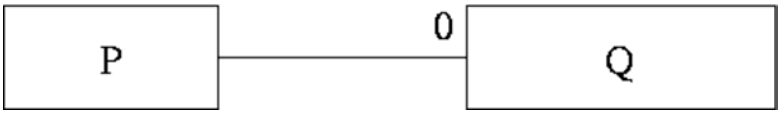

When producing relations for the diagram shown, where almost all P entities relate to a Q entity:

Which of the following is usually best?

a. Q should be subsumed into P.
b. Have an intermediate table containing the primary keys from both P and Q.
c. This cannot be mapped into relations.
d. P should be subsumed into Q.
e. it is best to keep P and Q as separate relations.

Mark: (1)

37. When mapping ER models into relations, which of the following is NOT true?

a. Each individual entity is mapped into a row of the corresponding relation.
b. Each 1-m relationship is mapped into a new relation.
c. Each m-n relationship is mapped into a new relation.
d. Each attribute is mapped into a column of the corresponding relation.
e. Each entity type is mapped into a relation.

Mark: (1)

38. In a relation, an instance is stored as

a. A Row
b. As an index
c. As a Many to many relationship
d. A Column
e. An Attribute

Mark: (1)

39. Aborting a transaction

    a. Results in deadlock
    b. Deletes the database for security reasons
    c. Is only possible in Microsoft Access
    d. Removes changes made in a transaction after it has committed.
    e. Removes changes made so far in the current transaction.

Mark: (1)

40. During Rollforward, which of the following is NOT true

    a. Transactions which are in the log but not yet committed are restarted where they left off.
    b. Transactions which are reapplied are reapplied to the image as it was since the last checkpoint.
    c. Only once the rollforward has been completed can new transactions be performed.
    d. Committed transactions in the log are reapplied.
    e. Committed transactions are reapplied in the same order as they appear in the log.

Mark: (1)

Total Marks [40]

End of Paper