ANGLO-CHINESE SCHOOL
(JUNIOR)

SEMESTRAL ASSESSMENT 2 (2006)
PRIMARY 3

SCIENCE
BOOKLET A

Thursday 2nd November 2006 1 hour 30 minutes

Name : _____( )

Class : P 3 _____

INSTRUCTIONS TO PUPILS

DO NOT TURN OVER THE PAGES UNTIL YOU ARE TOLD TO DO SO

Follow all instructions carefully.
There are 20 questions in this booklet.
Answer ALL questions.

INFORMATION FOR PUPILS

The total marks for this booklet is 40.
The total time for Booklets A and B is 1 hour 30 minutes.

This question paper consists of 13 printed pages. (Inclusive of cover page)

www.misskoh.com

Section A (40 marks)

For each question from 1 to 20, four options are given. One of them is the correct answer. Choose the correct option (**1, 2, 3 or 4**) and shade the correct oval on the Optical Answer Sheet (OAS).

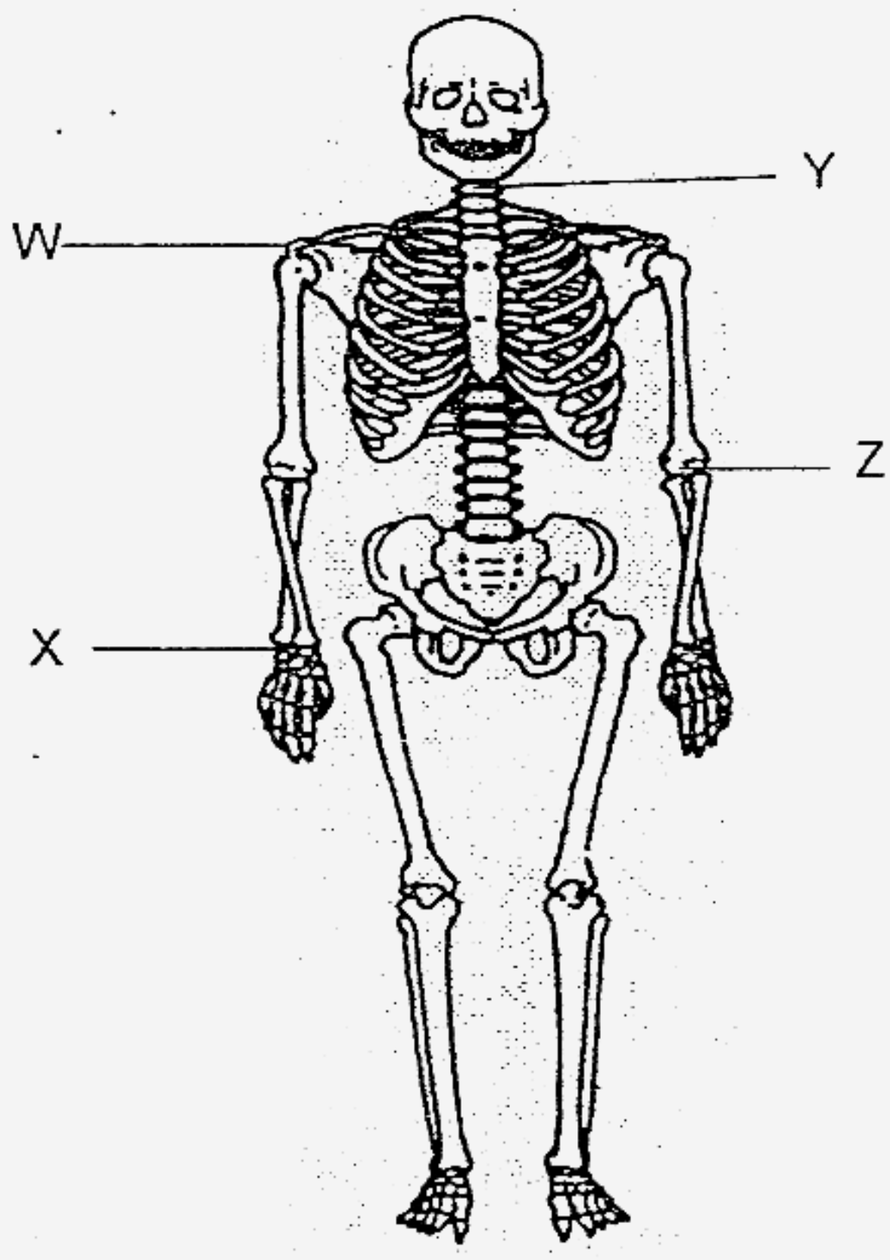

1 The diagram shows the human skeleton.

Which part of the skeleton has a joint which allows movements in only one direction?

(1) W
(2) X
(3) Y
(4) Z

www.misskoh.com

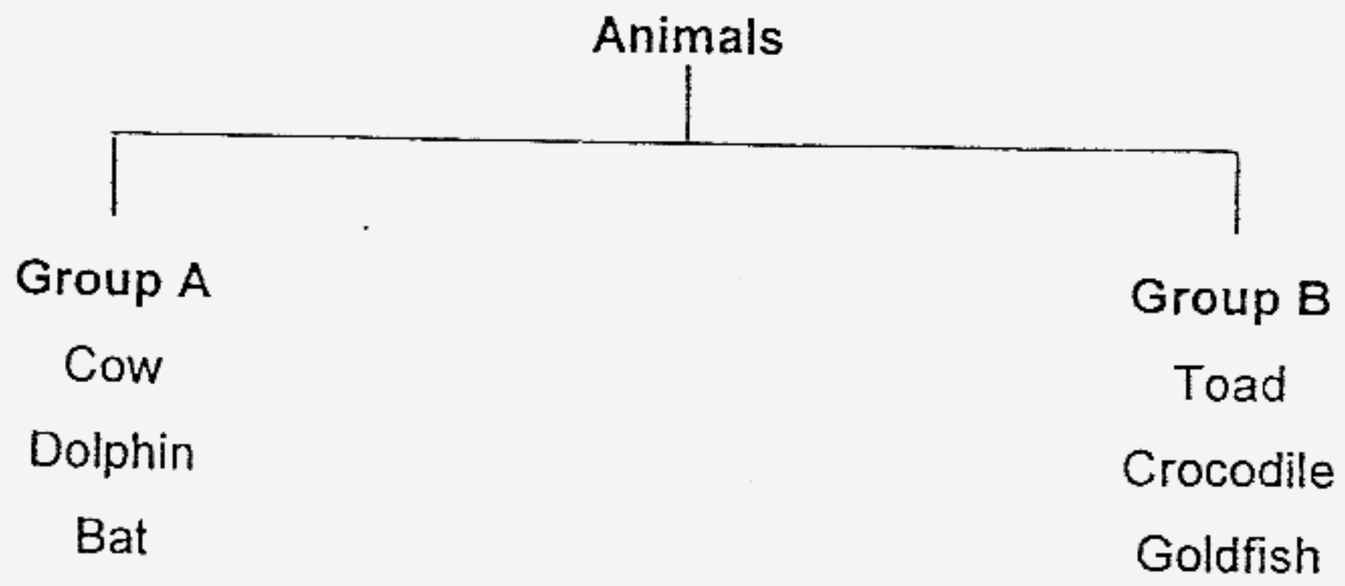

2 Study the classification diagram below. Which one of the following headings for Group A and Group B is correct?

	Group A	Group B
(1)	Mammals	Reptiles
(2)	Land animals	Sea animals
(3)	Animals that give birth to young	Animals that lay eggs
(4)	Animals that eat plants only	Animals that eat plants and animals

www.misskoh.com

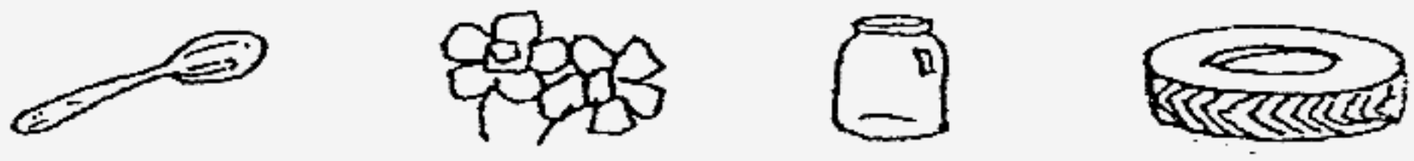

3 Which of the objects below are made from things which were once alive?

A	B	C	D
Wooden spoon	Paper flowers	Glass jar	Car tyre

(1) A and B only

(2) B and D only

(3) A, B and C only

(4) A, B and D only

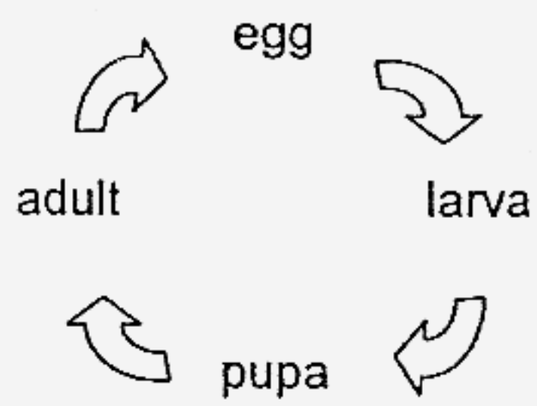

4 The diagram shows the life cycle of a beetle. It **does not** feed at the _____ stage.

(1) larva

(2) pupa

(3) egg and adult

(4) larva and adult

www.misskoh.com

5 Matthew did a study on two animals, X and Y. He drew a checklist and placed a tick (✓) in the box when he made the observation. The completed checklist is shown below.

Observation	Animal X	Animal Y
It has six legs	✓	✓
The young looks like the adult	✓	
There are 4 stages in the life cycle		✓

Which of the following animals could be Animal X and Animal Y?

	Animal X	Animal Y
(1)	cockroach	frog
(2)	grasshopper	cockroach
(3)	frog	butterfly
(4)	grasshopper	butterfly

www.misskoh.com

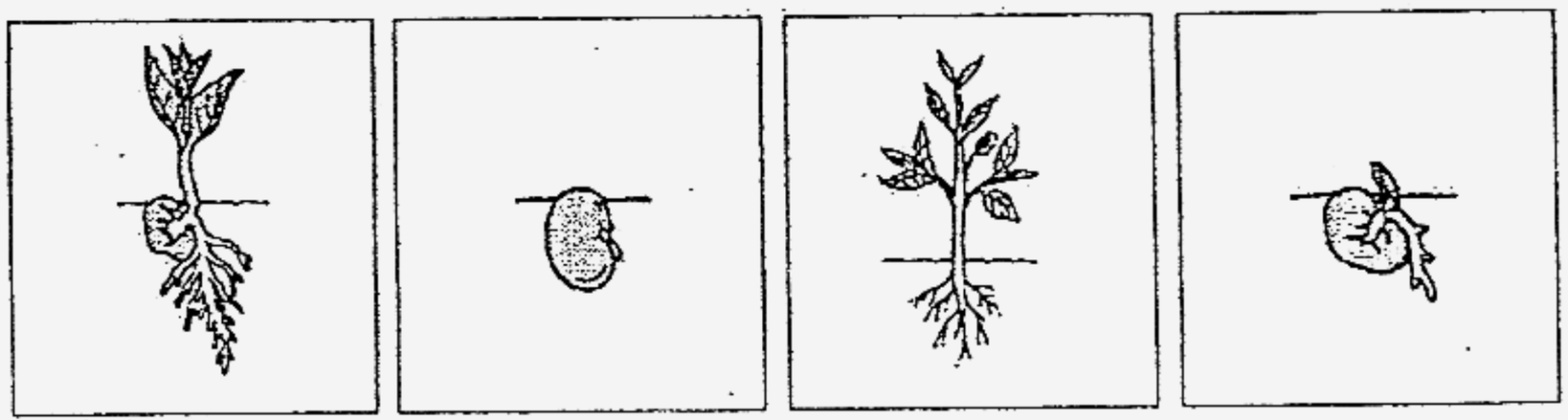

6 The diagrams show the different stages in the life cycle of a bean plant. Which of the following gives the correct order of the life cycle?

A B C D

(1) BCAD
(2) BDAC
(3) CBAD
(4) CADB

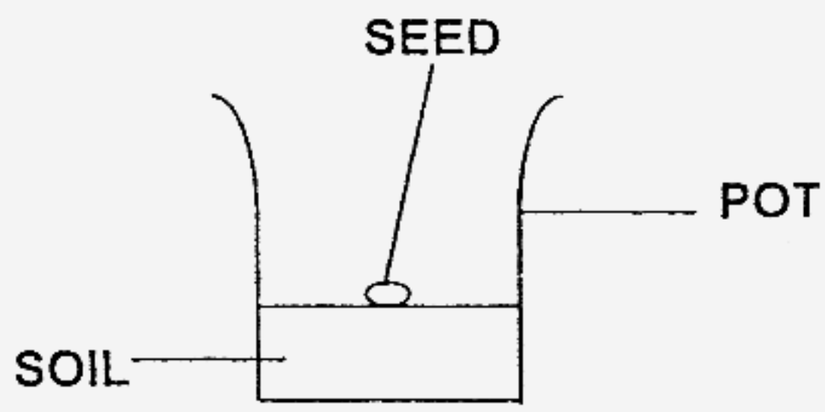

7 Timothy placed a seed in a pot of soil and left them in a dark cupboard.

What must he do to enable the seed to grow into a young plant?

(1) Add water to the soil.
(2) Add fertiliser to the soil.
(3) Place the pot next to the window.
(4) Place a lamp inside the cupboard.

www.misskoh.com

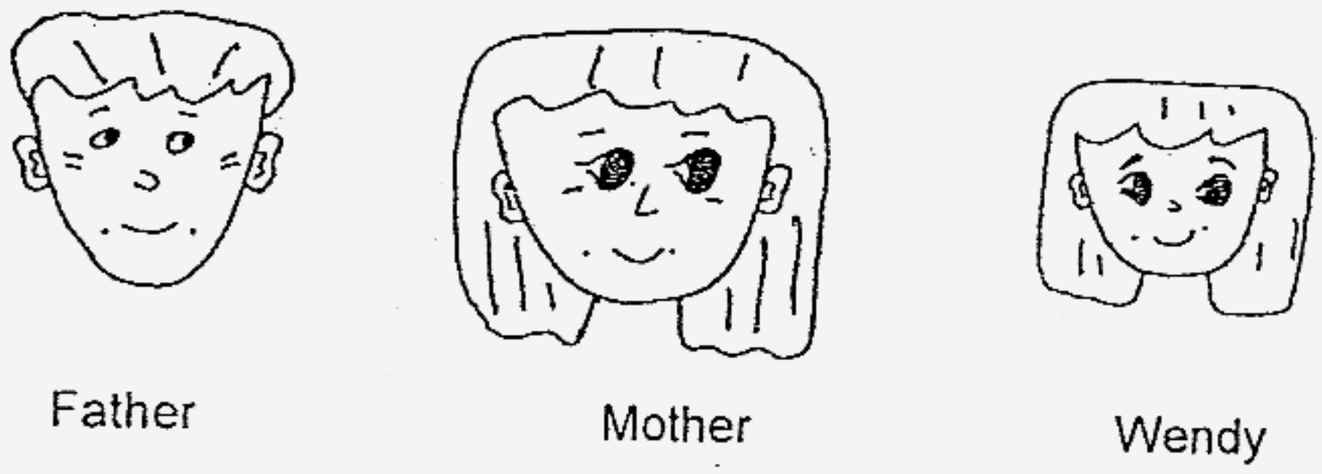

8 The diagrams show Wendy and her parents.

What characteristic did Wendy inherit from her mother?

(1) long hair

(2) short hair

(3) big eyes

(4) small eyes

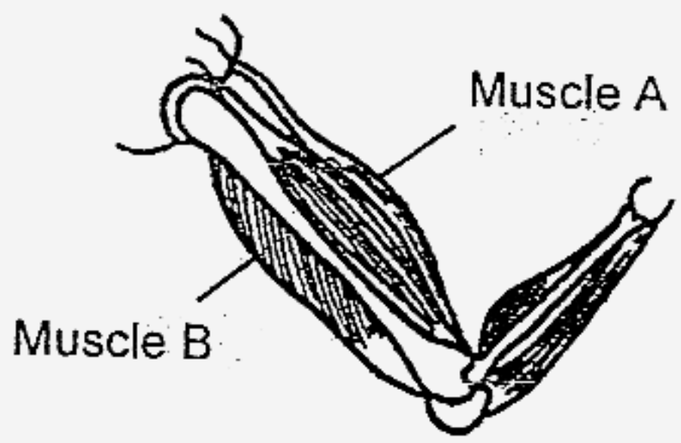

9 What happens to muscles A and B when the arm is bent as shown below?

	Muscle A	Muscle B
(1)	relax	relax
(2)	contract	contract
(3)	relax	contract
(4)	contract	relax

www.misskoh.com

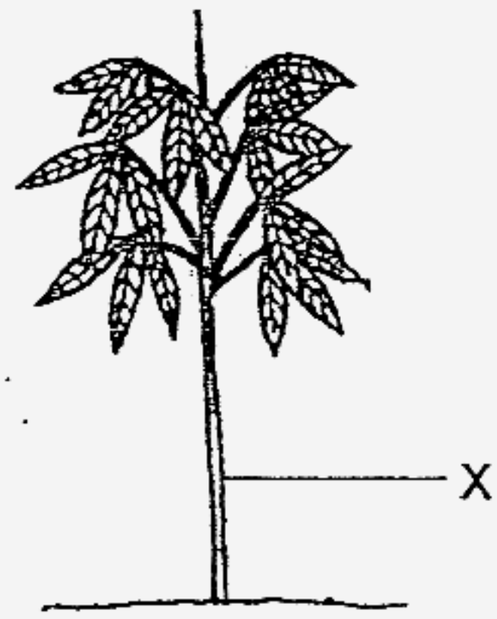

10 The diagram shows a green plant.

Which of the following is a function of part X?

(1) Absorbs water.

(2) Takes in mineral salts.

(3) Supports the branches and leaves.

(4) Holds the plant firmly in the ground.

11 Which of the following sense organs would you use to find out whether food has turned bad?

A ears

B eyes

C nose

D tongue

(1) A and C only

(2) B and D only

(3) B, C and D only

(4) A, B, C and D

www.misskoh.com

12 The _____ system of the human body works together with the digestive system by carrying the digested food to the different parts of the body.

(1) skeletal
(2) muscular
(3) circulatory
(4) respiratory

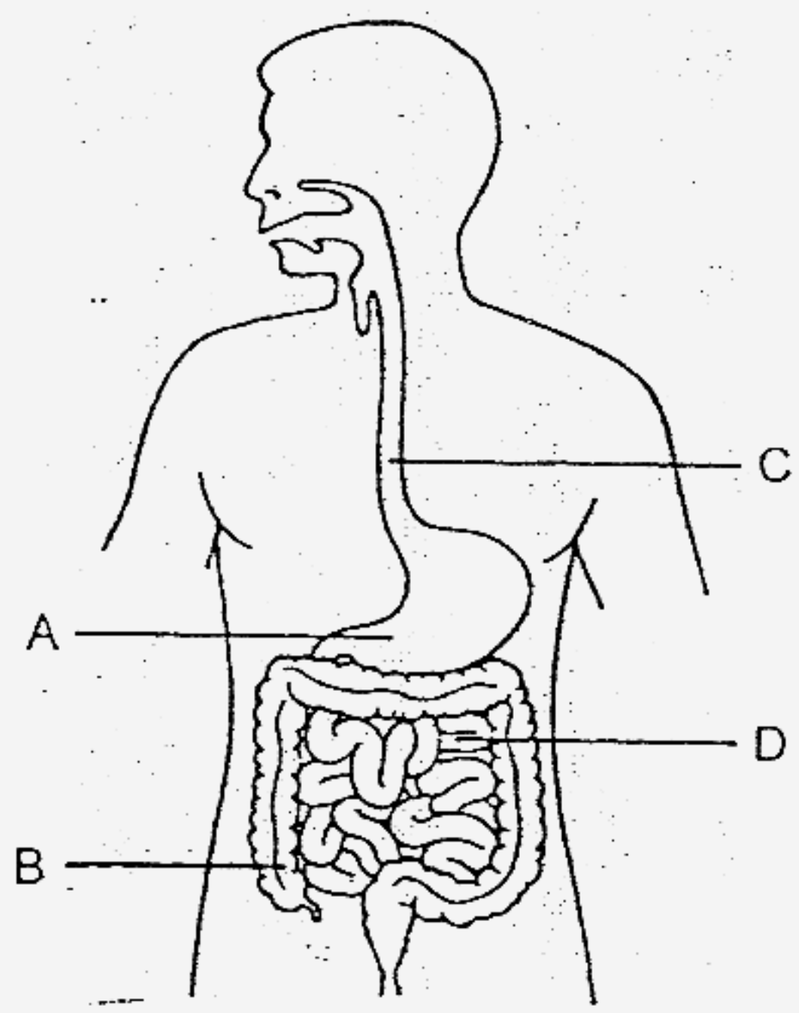

13 The diagram shows the digestive system of the human body.

Which part removes water from the food?

(1) A
(2) B
(3) C
(4) D

www.misskoh.com

14 The table below shows the strength of a magnet at different parts. Which parts of the magnet are the poles?

Part of Magnet	Number of pins attracted
P	10
Q	2
R	9
S	4

(1) P and Q

(2) P and R

(3) Q and S

(4) R and S

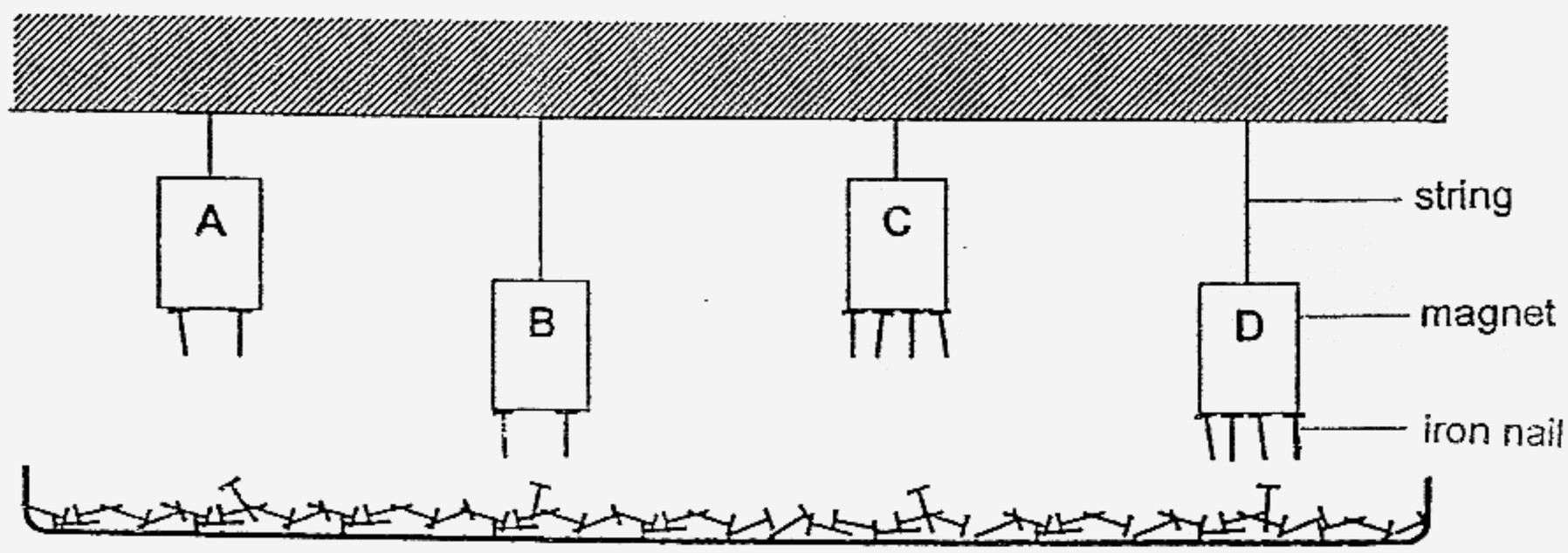

15 John hung 4 different magnets (A, B, C and D) above a tray of iron nails. The magnets were hung at different distances above the tray. The diagram shows the number of iron nails that were attracted by each magnet.

Which of the magnets has the strongest magnetic strength?

(1) A

(2) B

(3) C

(4) D

www.misskoh.com

16 Which of these objects **would not** be attracted by a magnet?

A 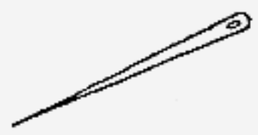 needle	B 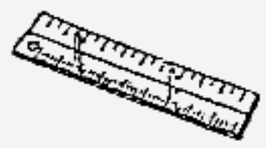 plastic ruler	C 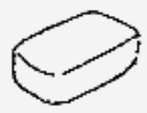 eraser
D 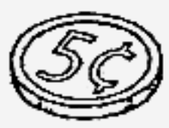 copper coin	E 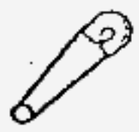 safety pin	F 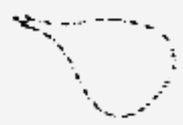 gold necklace

(1) A and E only

(2) D and E only

(3) B, C, D and F only

(4) A, B, C, D, E and F

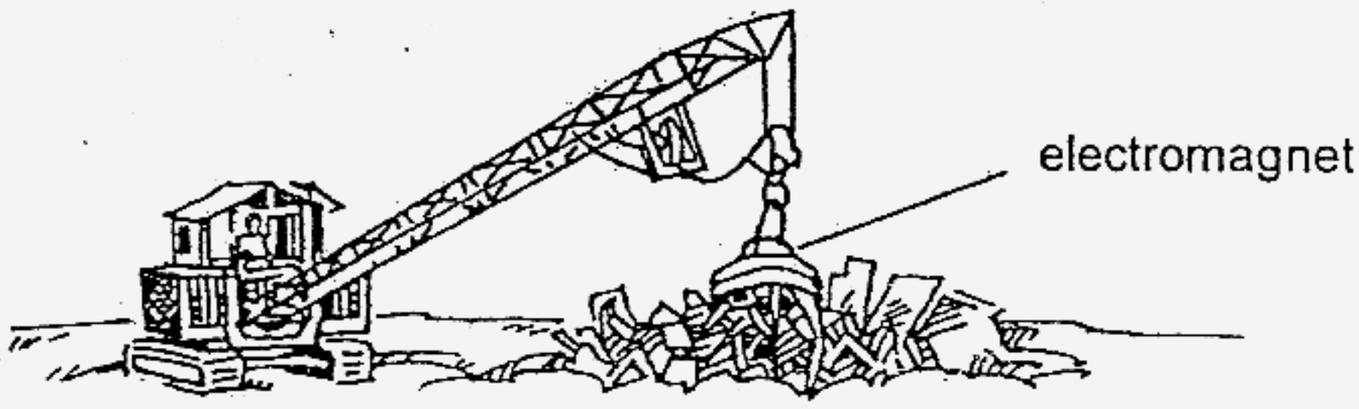

17 The diagram shows a machine at a metal scrap yard.

The electromagnet is used to separate _____ .

(1) iron from steel

(2) nickel from iron

(3) steel from aluminium

(4) aluminium from copper

www.misskoh.com

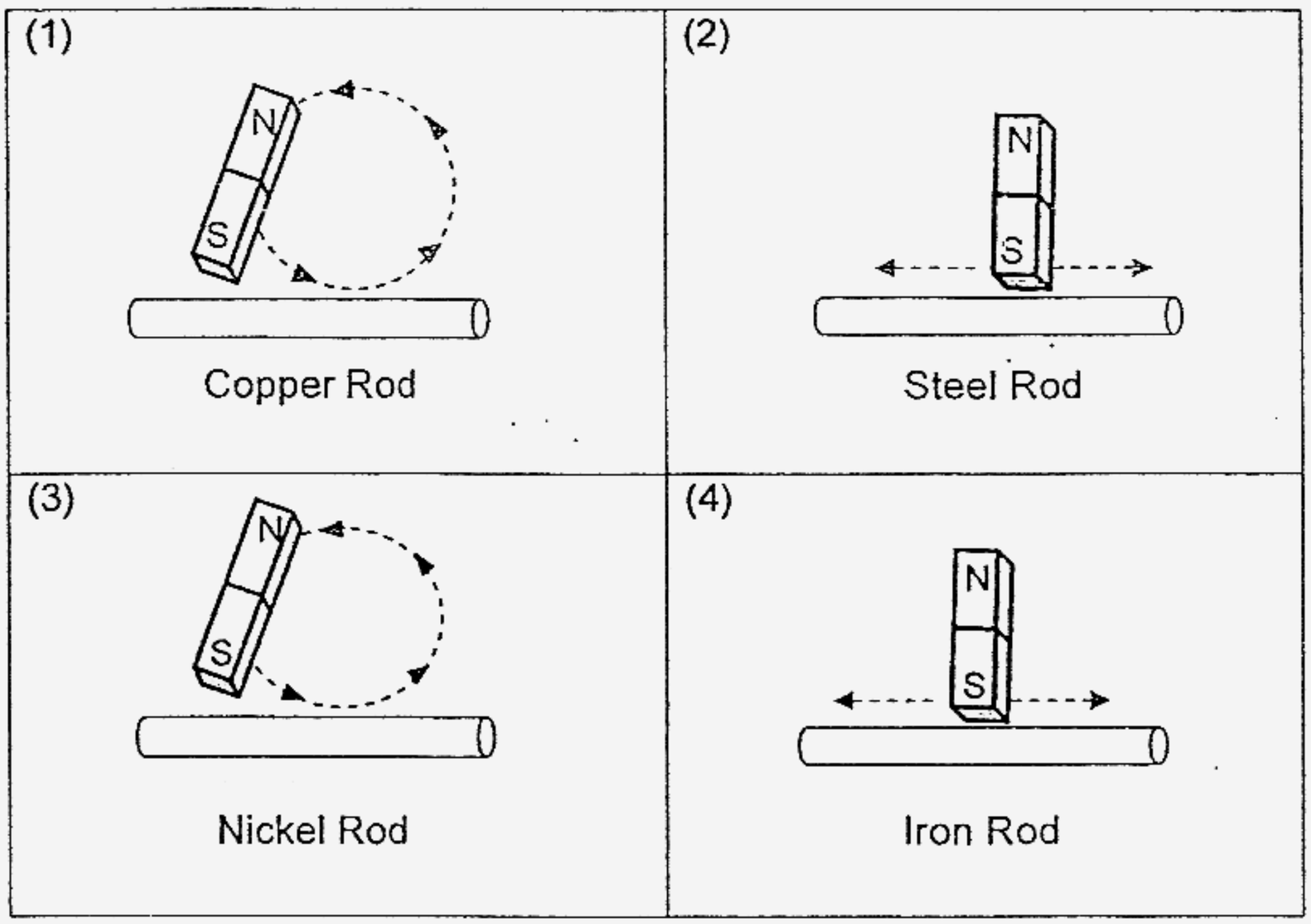

18 Jack wants to magnetise a rod using the touch method.

Which one of the diagrams shows the correct method?

19 We can use magnets to_____.

A separate iron filings from sand

B hold a piece of paper onto a magnetic board

C keep the door of a refrigerator tightly closed

(1) A only

(2) C only

(3) B and C only

(4) A, B and C

www.misskoh.com

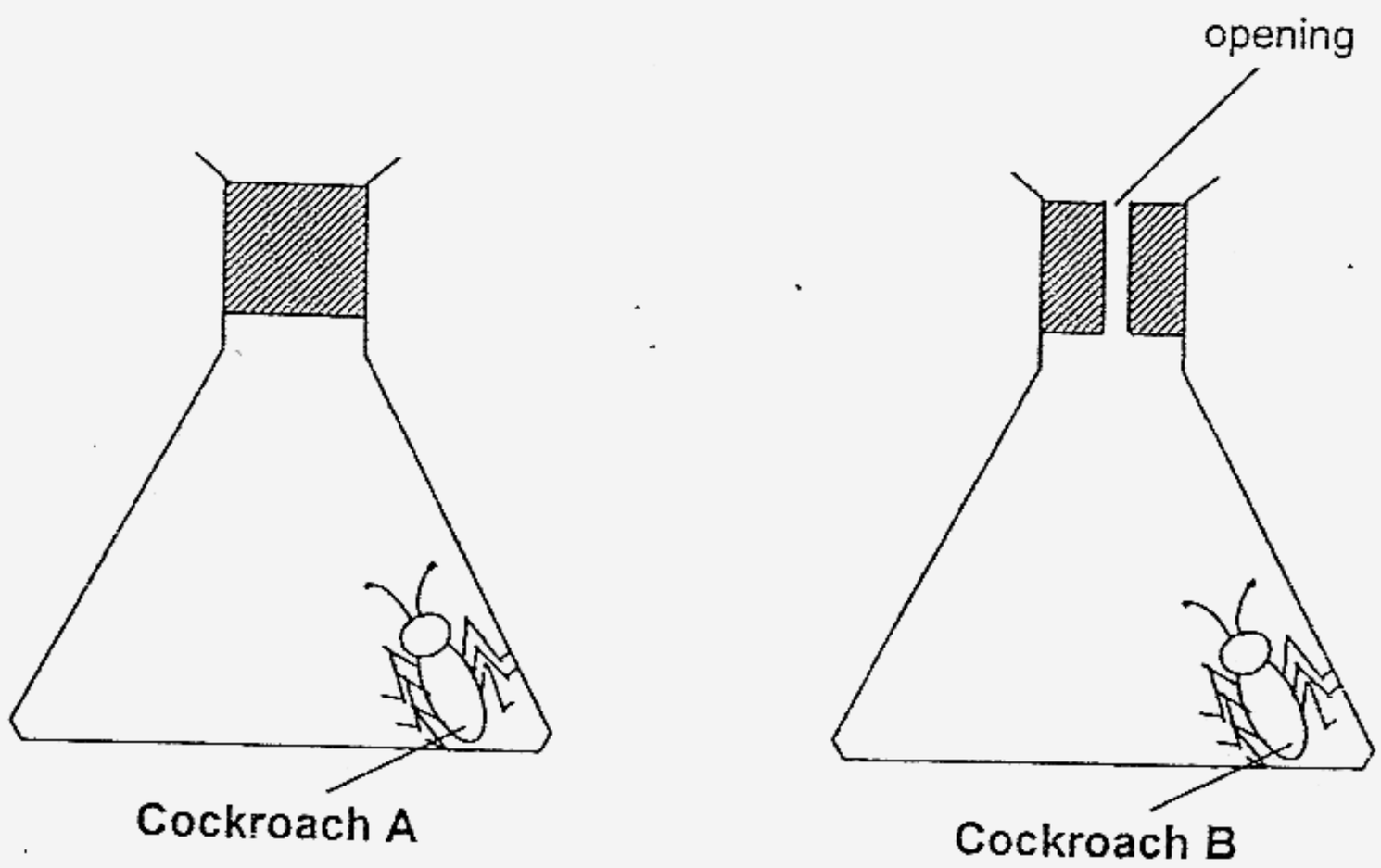

20 Cockroach A died first before Cockroach B. What is the **most likely** reason?

(1) It did not have sunlight.

(2) It did not have enough air.

(3) It did not have enough food.

(4) It did not have food and water.

www.misskoh.com

Section B (50 marks)

Write your answers to questions 21 to 38 in this booklet.
Fill in the blanks with the correct answers.

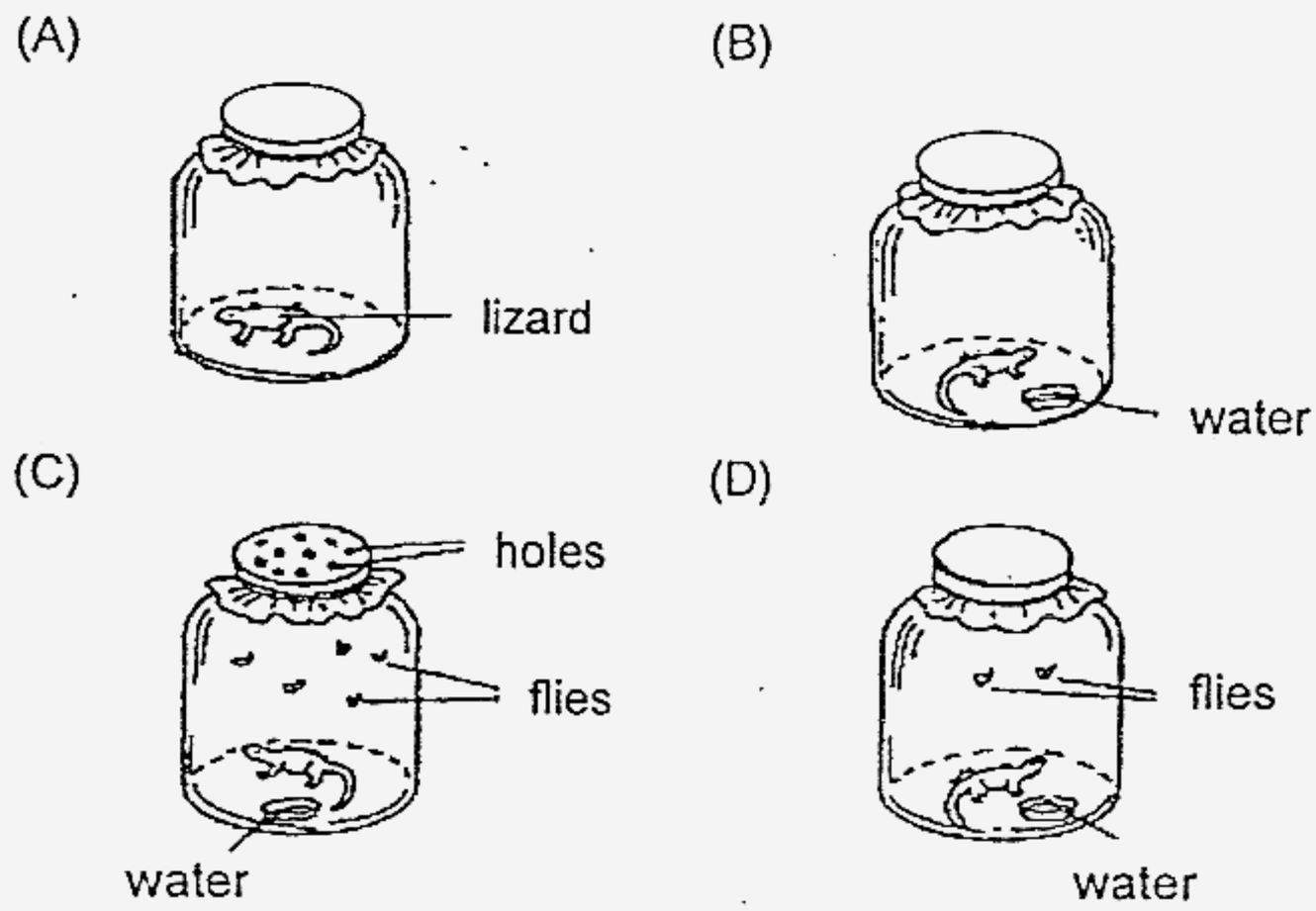

21 Jane placed four lizards in separate bottles, each having different living conditions.

(a) In which of the bottles (A, B, C or D) would the lizard most likely be alive after 7 days? [1]

_____

(b) Explain your answer in (a). [1]

_____

_____

www.misskoh.com

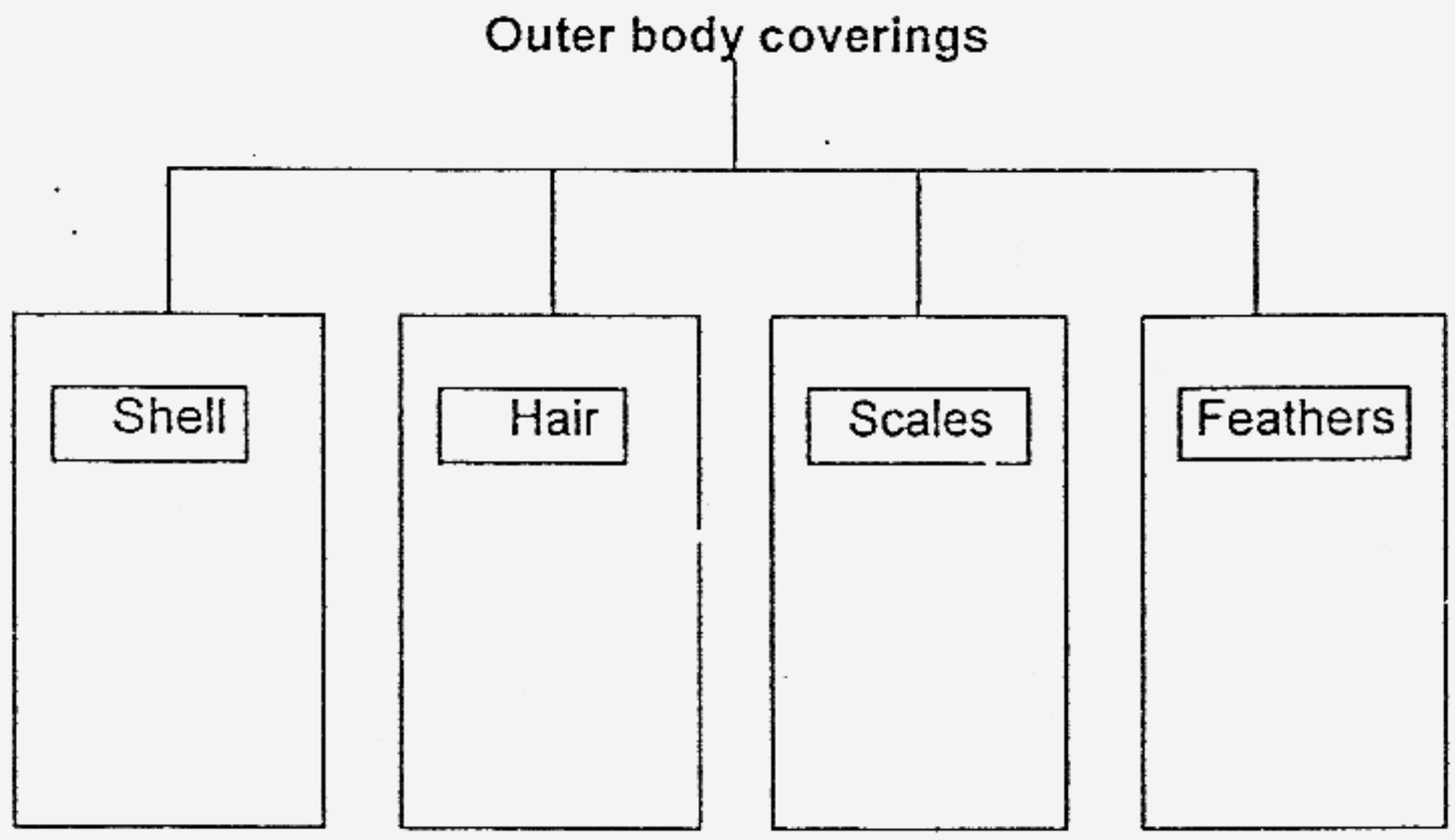

22 The diagram shows a classification chart for animals according to their body covering.

(a) Classify the animals according to their body coverings. [2]

snail	wolf	kangaroo
python	emu	turkey

(b) Can an earthworm be placed in the classification chart? Why? [1]

_____

_____

www.misskoh.com

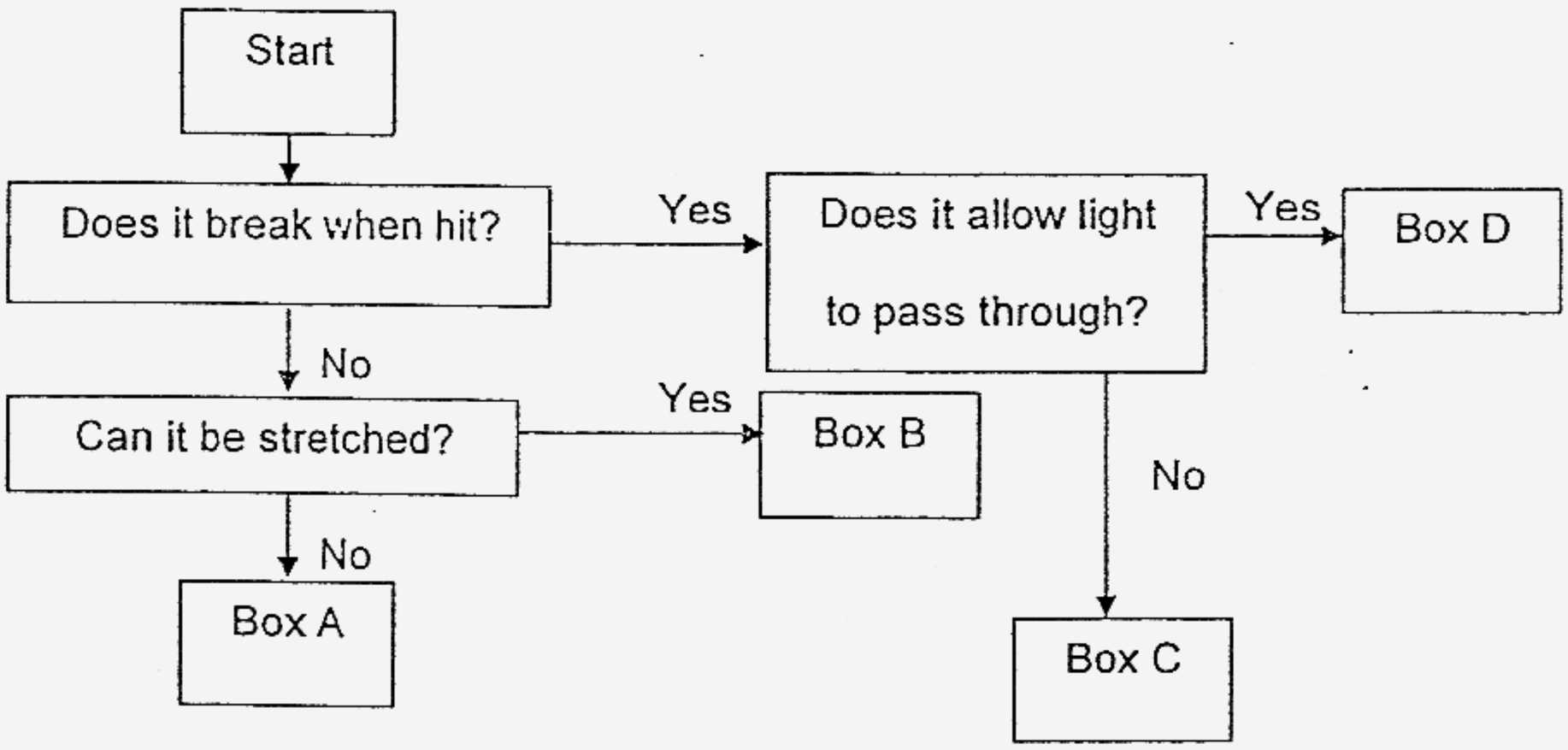

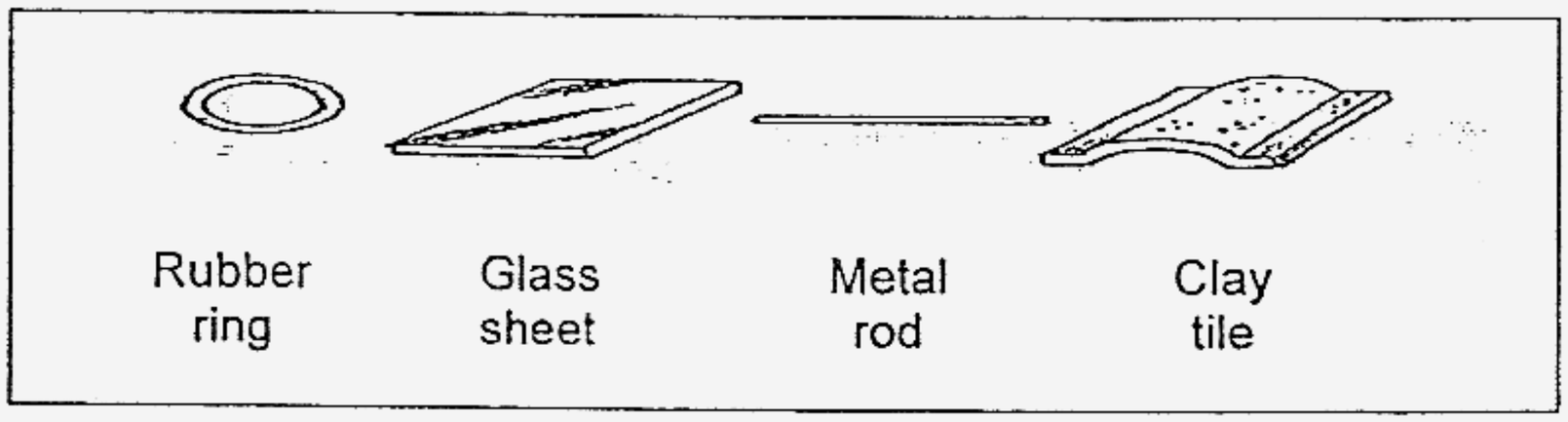

23 This is a flowchart for sorting objects into four boxes A, B, C and D. Study it carefully.

Joe has the following objects:

Complete the table by sorting out the objects into the correct boxes. [4]

Box	Object
A	
B	
C	
D	

 Sub-total:

www.misskoh.com

24 Fill in the blanks with a suitable word. [3]

Many plants have seeds which can grow into seedlings. When the conditions are right, a seed can _____ or start to grow. First the root grows, then the _____ appears. In the beginning the seedling gets its food from the seed. When _____ develop, the seedling starts making its own food. It grows to become an adult plant.

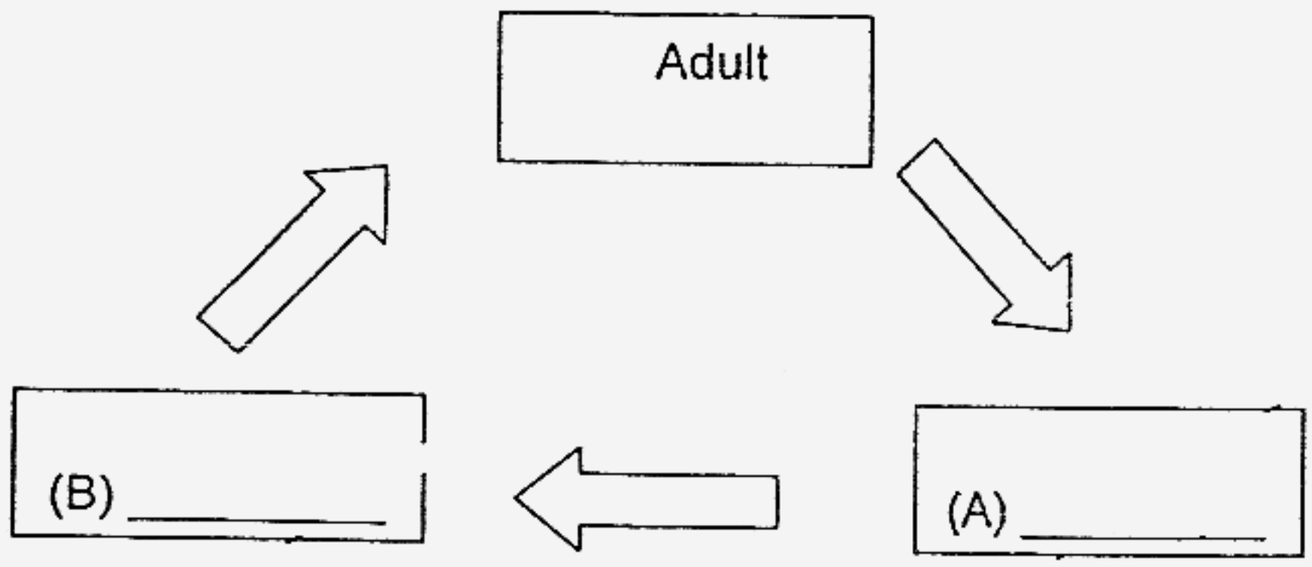

25 The diagram shows the life cycle of a cockroach.

(a) Fill in the stages represented by (A) and (B) in the diagram. [2]

(b) At which stage does the cockroach have wings? [1]

_____

_____

Sub-total:

www.misskoh.com

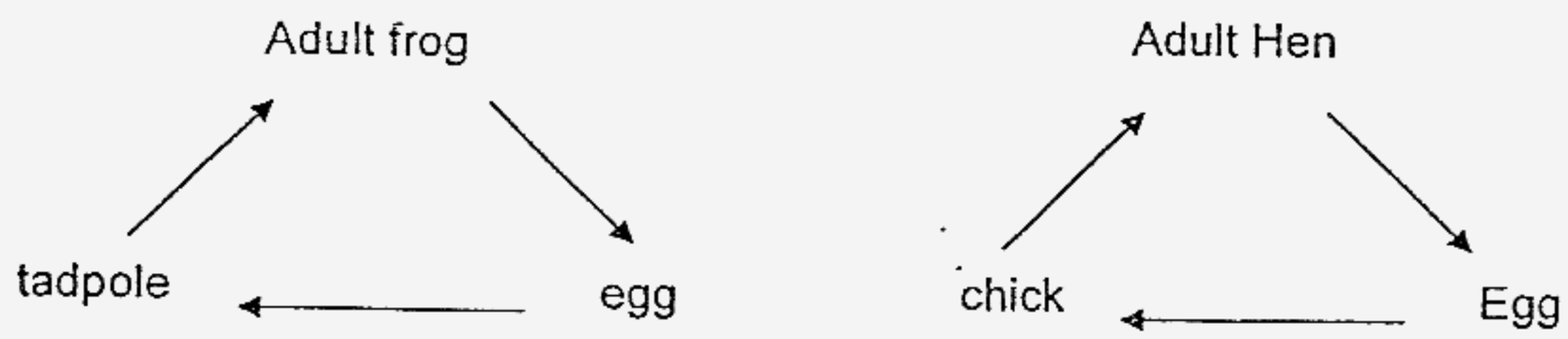

26 The diagrams show the life cycles of two animals.

List one similarity and one difference between the two life cycles. [2]

(a) Similarity: _____

_____

(b) Difference: _____

_____

(c) Name an aquatic animal that gives birth to young and also provides it with milk.

[1]

_____

_____

www.misskoh.com

27 A family tree can be represented as follows:

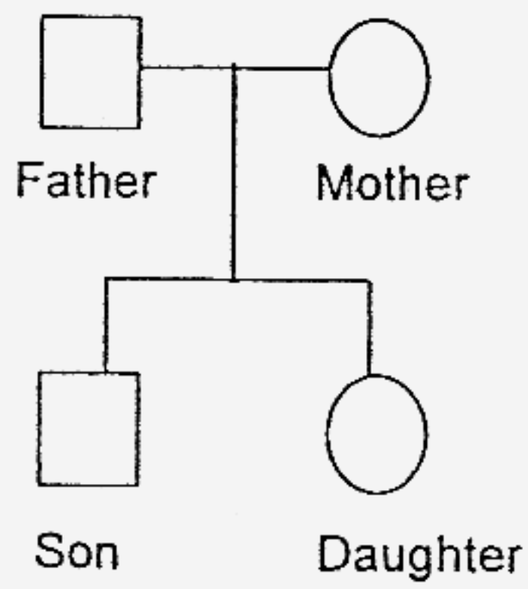

The diagram below shows a family tree.

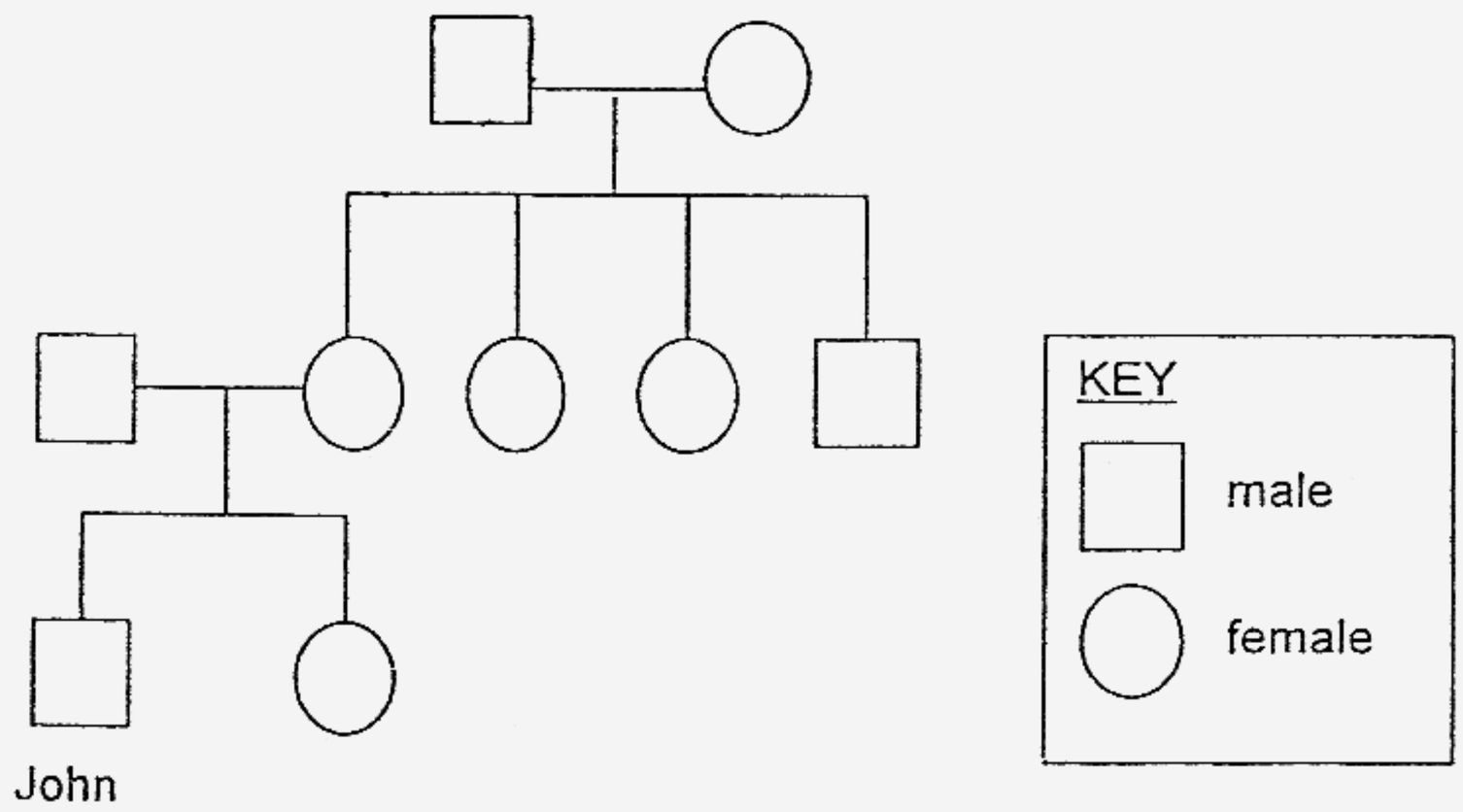

(a) How many brothers does John have? [1]

(b) How many aunts does John have? [1]

(c) Shade the part of the diagram which represents John's grandfather. [1]

www.misskoh.com

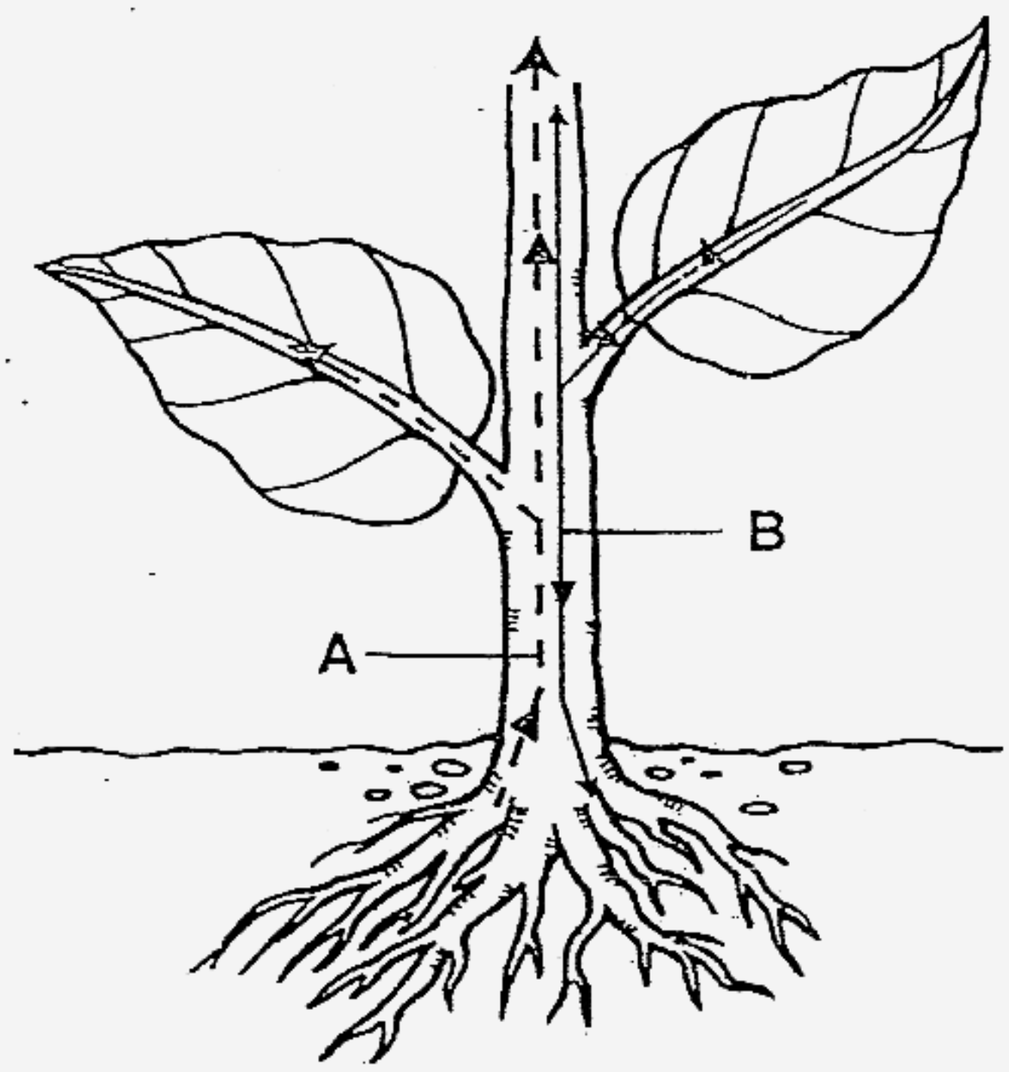

28 Tiny tubes A and B are found in the stem of a plant. The arrows in the diagram represents the movement of substances in the plant.

(a) Tube A carries _____ from the roots to the other parts of the plants. [1]

(b) Tube B carries _____ from the leaves to the other parts of the plant. [1]

(c) Name the green substance found in the leaves which enables it to trap the energy of sunlight. [1]

_____

_____

Sub-total: [ ]

www.misskoh.com

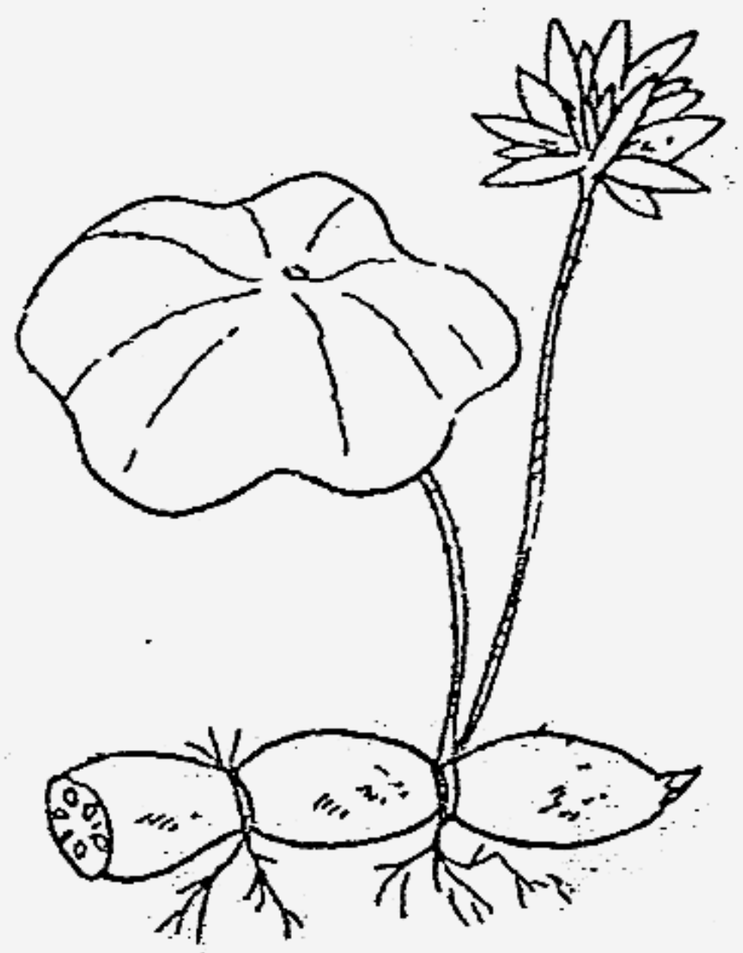

29 The diagram shows a lotus plant.

(a) Draw an arrow pointing to the plant part that takes in mineral salts. [1]

(b) Circle the part that can develop into a fruit. [1]

(c) The water lily plant is another flowering plant which lives in the water. What is **another** way in which the lotus plant is similar to the water lily plant? [1]

_____

_____

www.misskoh.com

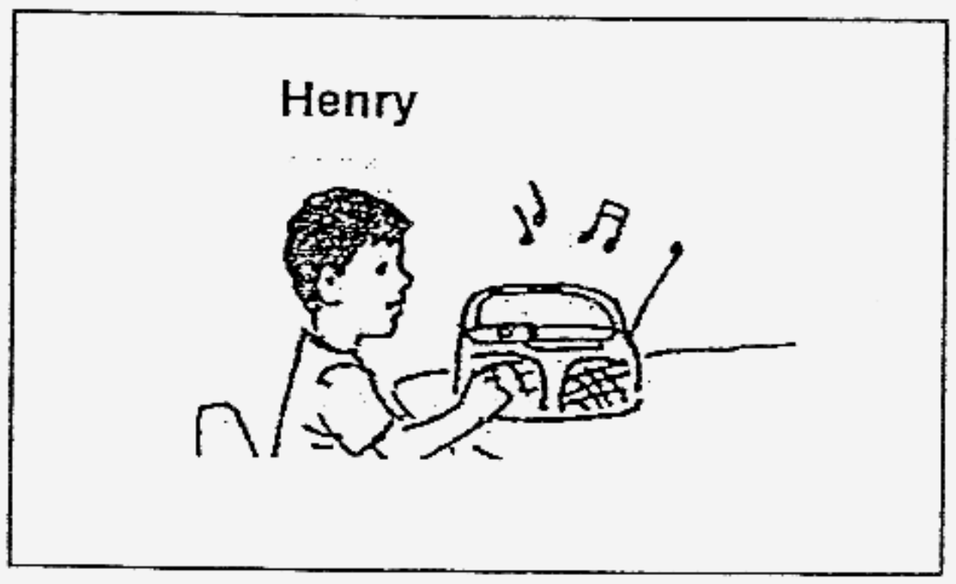

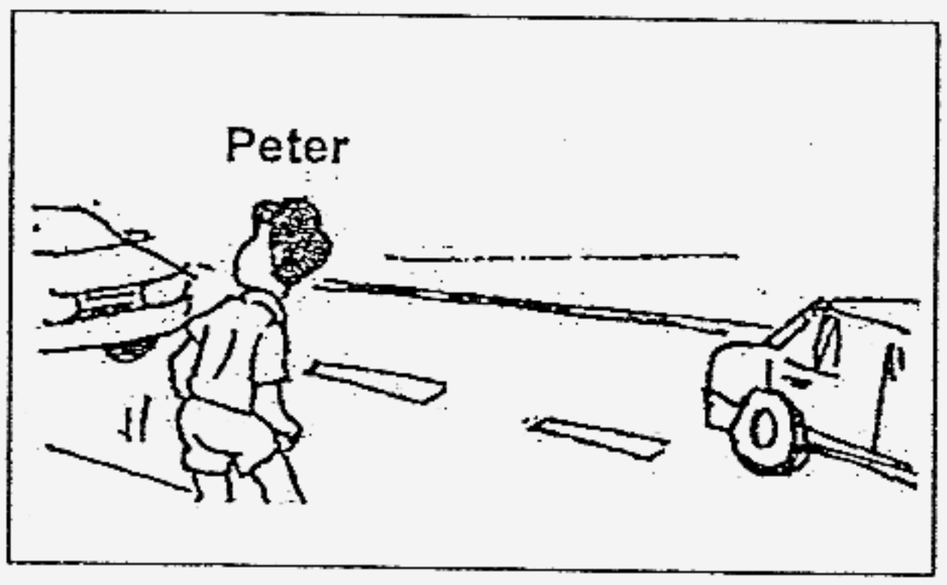

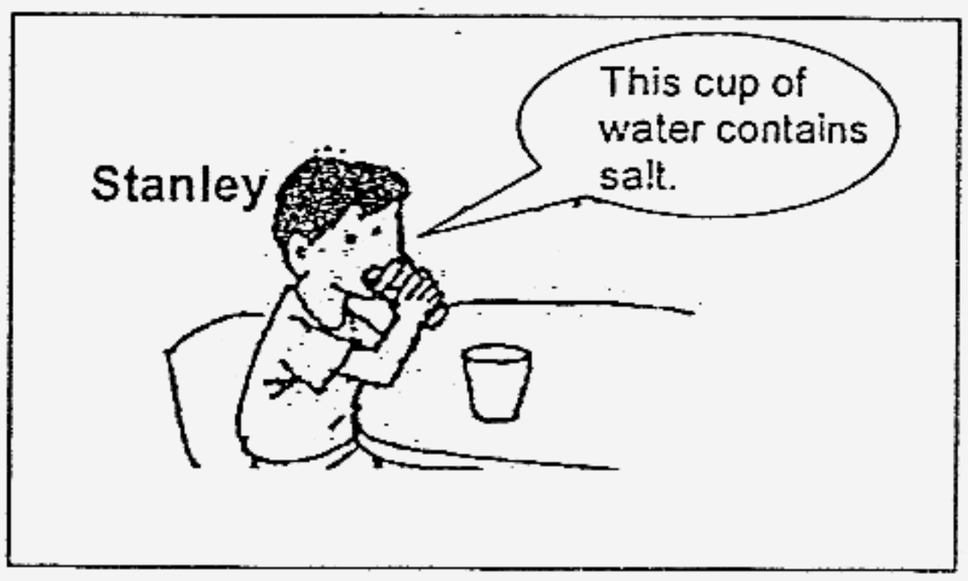

30 The diagrams show 3 boys doing 3 different activities.

(a) Which boy is doing an activity in which the sense of sight is most important?

_____ [1]

(b) Which <u>sense</u> enables Stanley to tell which cup of water contains salt?

_____ [1]

(c) Explain how a blind person can still enjoy the same activity as Henry. [1]

_____

 Sub-total:

www.misskoh.com

31 Draw lines to match the body systems to their functions. [2]

Circulatory System	Breaks down food into simple substances.
Respiratory System	Carries waste material away from different parts of the body.
Digestive System	Takes in oxygen and removes carbon dioxide.
Skeletal System	Supports the body.

Sub-total:

www.misskoh.com

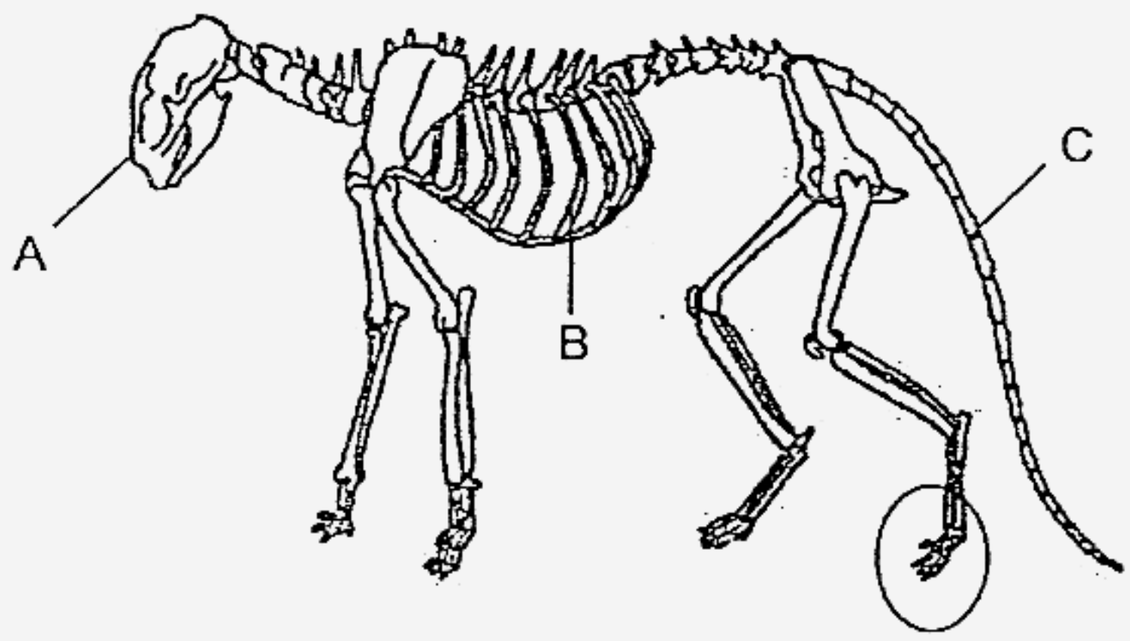

32 The diagram shows a skeleton of an animal.

(a) Which bone (A, B or C) does not protect an organ? [1]

_____

(b) The bone that is circled supports the animal and helps it to move. What is another function of the bone? [1]

_____

_____

(c) What is the difference in the **function** of bone A and B? [1]

_____

_____

www.misskoh.com

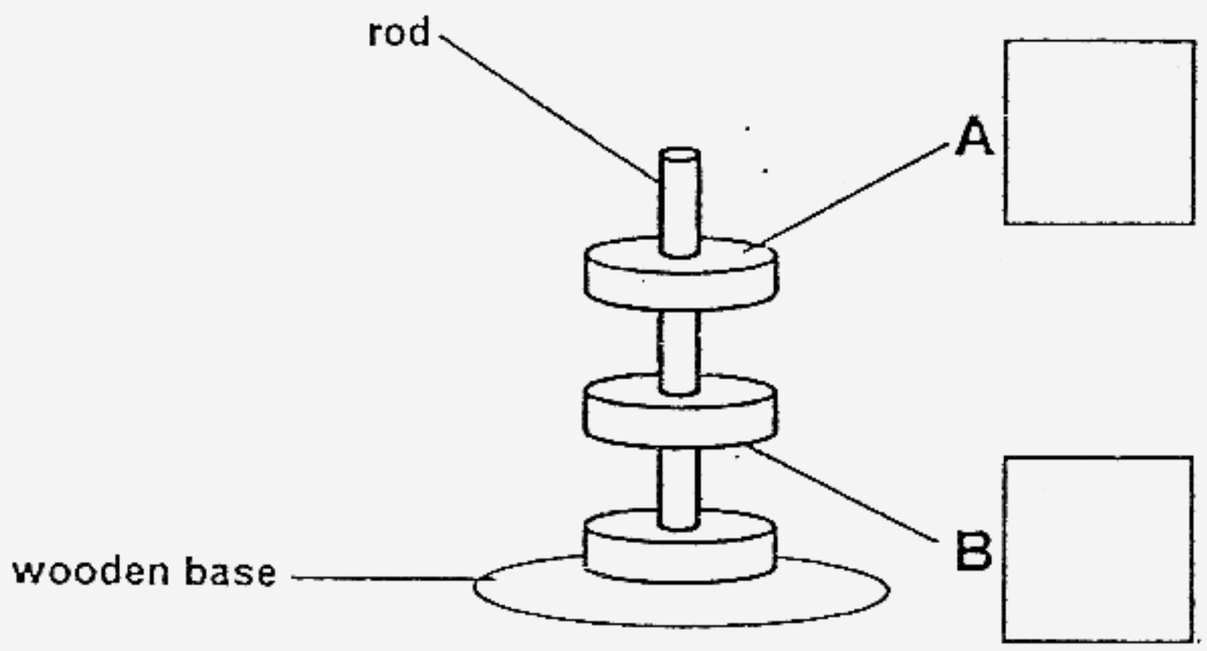

33 Sam put three ring magnets onto a rod as shown below. Two of the magnets 'floated' as shown in the diagram.

(a) In the diagram, label the poles A and B by writing N or S in each box. [1]

(b) What material is the rod made of? [1]

_____

_____

www.misskoh.com

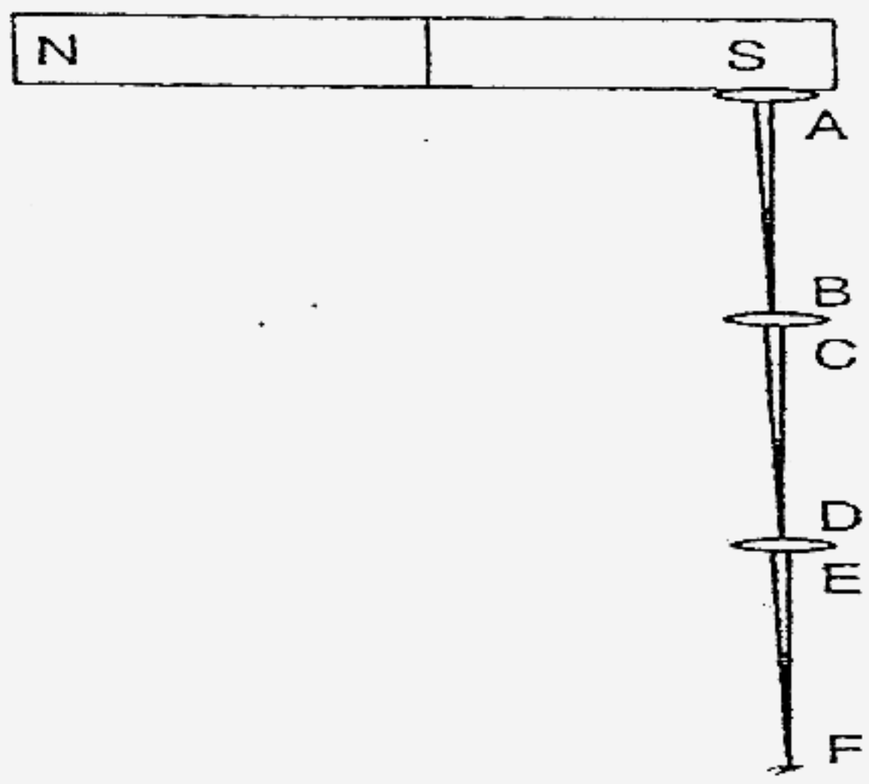

34 A magnet was placed next to some pins. Soon it was observed that the pins could be attracted.

(a) Why was pin CD able to attract pin EF? [1]

_____

_____

(b) The south pole of another magnet was brought close to F. What would happen to pin EF? Why? [1]

_____

_____

 Sub-total:

www.misskoh.com

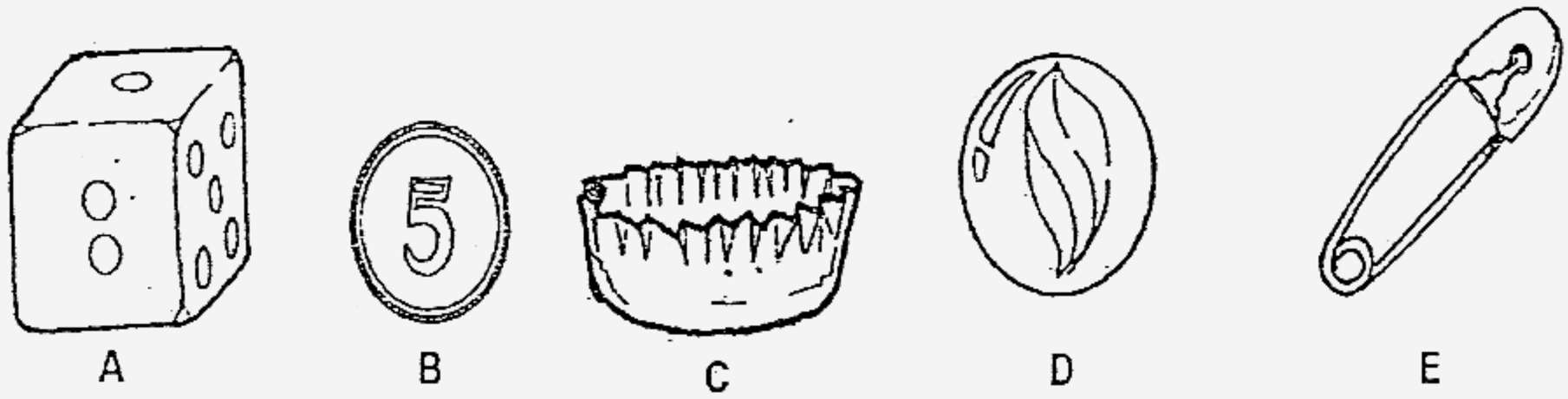

35 Meimei was playing with the items below and observed that only C and E were attracted to a magnet.

(a) From her observation, what can Meimei tell about A, B and D. [1]

_____

_____

(b) Meimei says that if she wrapped C and E in paper, the magnet would <u>not</u> be able to attract them. Do you agree with her ? Why? [1]

_____

_____

www.misskoh.com

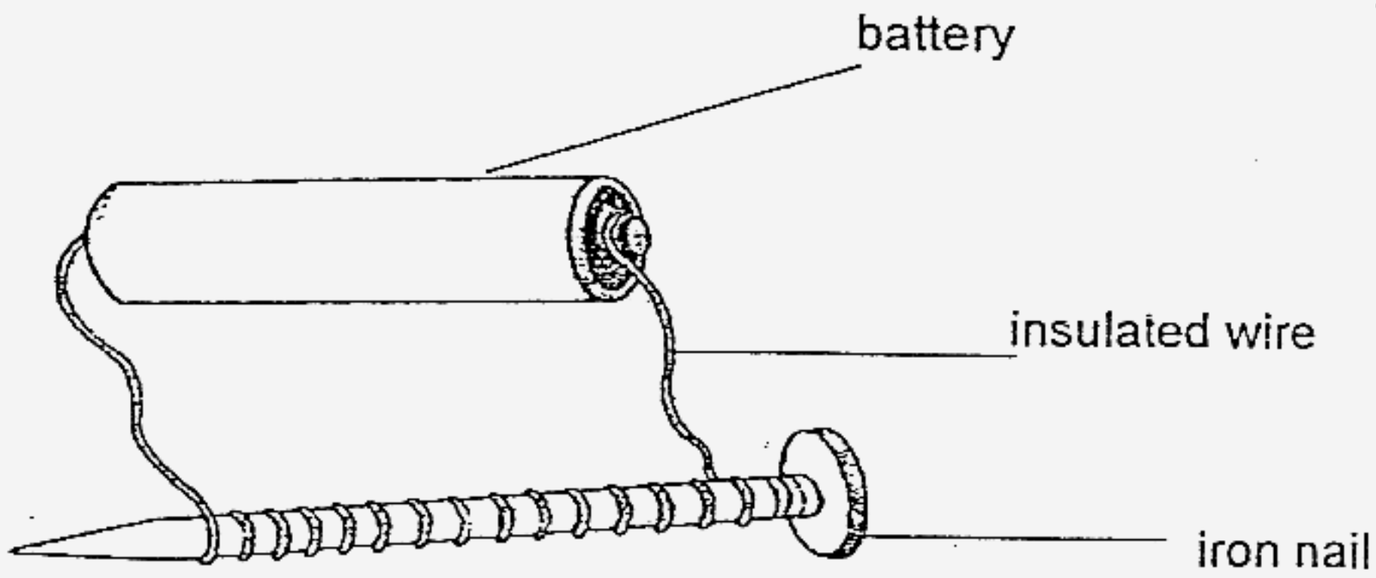

36 Sally prepared the set-up below.

(a) What will the nail become? [1]

_____

_____

(b) She found that the nail could attract 4 paper clips. Without using any new materials, what can she do to the set up so that the iron nail can attract more than 4 paper clips? [1]

_____

_____

 Sub-total:

www.misskoh.com

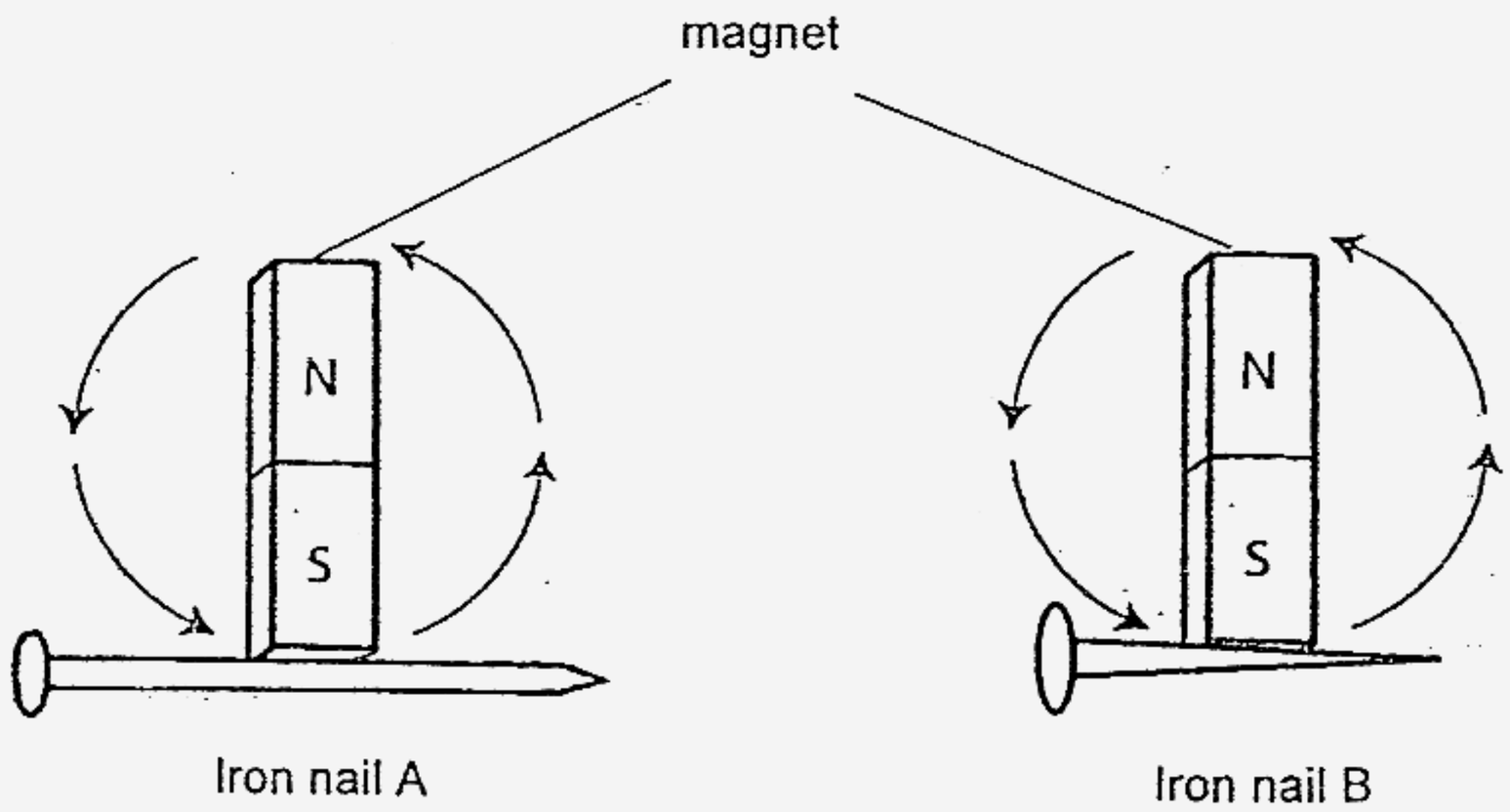

37 Alice used 2 magnets and 2 iron nails to test if she could make the nails into magnets.

(a) How can she prove that nail A and B have become magnets? [1]

(b) She is given 50 paper clips. How can she find out if nail A has become a stronger magnet? [2]

www.misskoh.com

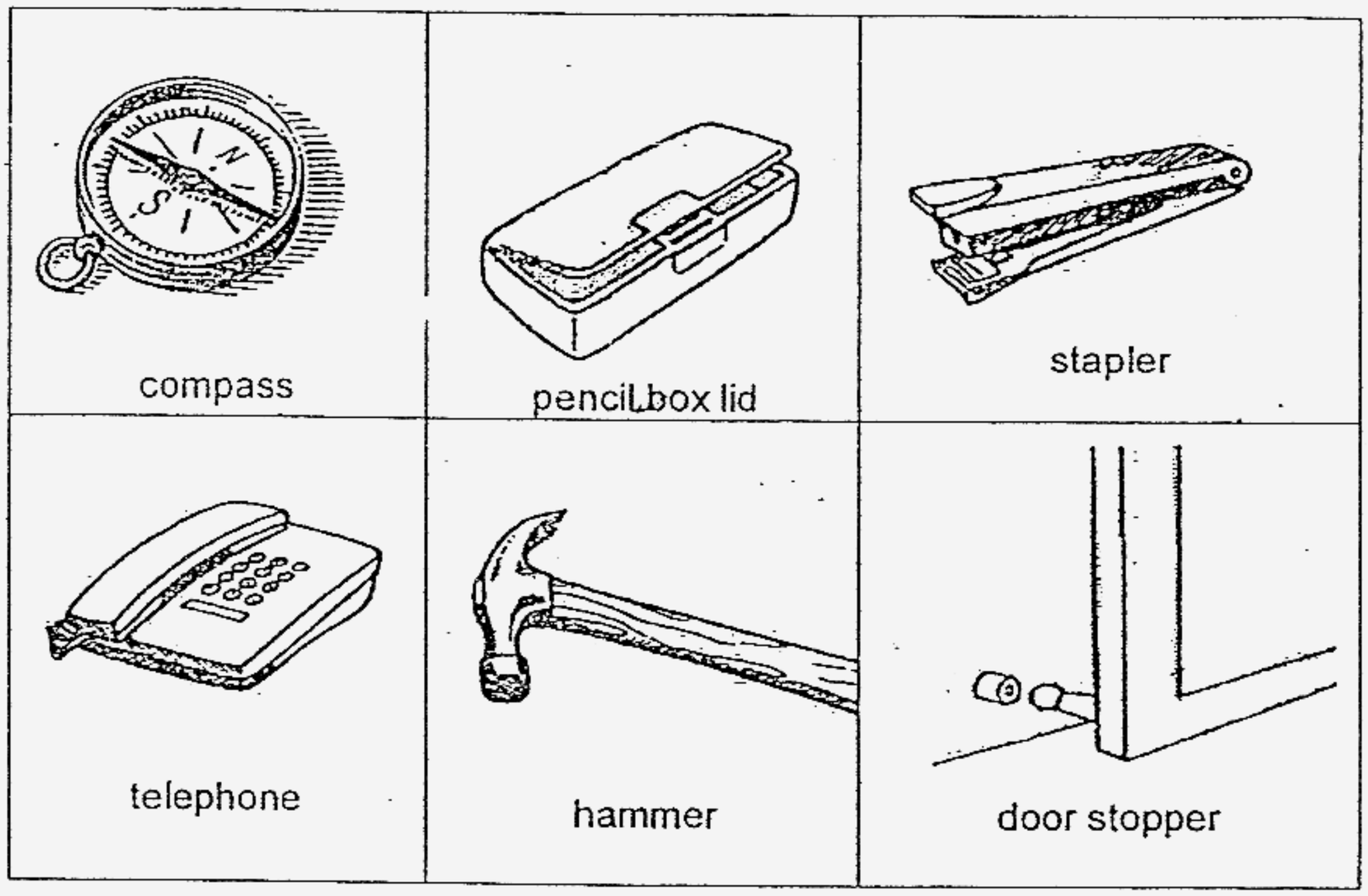

38 The pictures show some common objects used in our daily lives.

(a) Circle the objects that make use of magnets. [2]

(b) In which of the objects is the magnet used to show direction? [1]

_____

_____

(c) What could have happened to a magnet to make it lose its magnetism? [1]

_____

_____

☺ End of Paper ☺

Sub-total: [ ]

www.misskoh.com

1)	**4**	2)	**3**	3)	**4**	4)	**2**	5)	**4**
6)	**2**	7)	**1**	8)	**3**	9)	**4**	10)	**3**
11)	**3**	12)	**3**	13)	**2**	14)	**2**	15)	**3**
16)	**3**	17)	**3**	18)	**3**	19)	**4**	20)	**2**

Q21a. Bottle C

b. It has air, water and food.

Q22a.

Shell	:	snail
Hair	:	wolf , kangaroo
Scales	:	scales
Feathers	:	turkey, emu

b. Yes. Because its body covered with shell.

Q23

Box A ; Metal rod
Box B : Rubber ring
Box C : Clay tile
Box D : Glass sheet

Q24. Many plants have seeds which can grow into seedlings. When the conditions are right, a seed can **germinate** or start to grow. First the root grows, then the **shoot** appears. In the beginning the seedling gets its food from the seed. When the **leaves** develop, the seedling starts making its own food. It grows to become an adult.

Q25a.

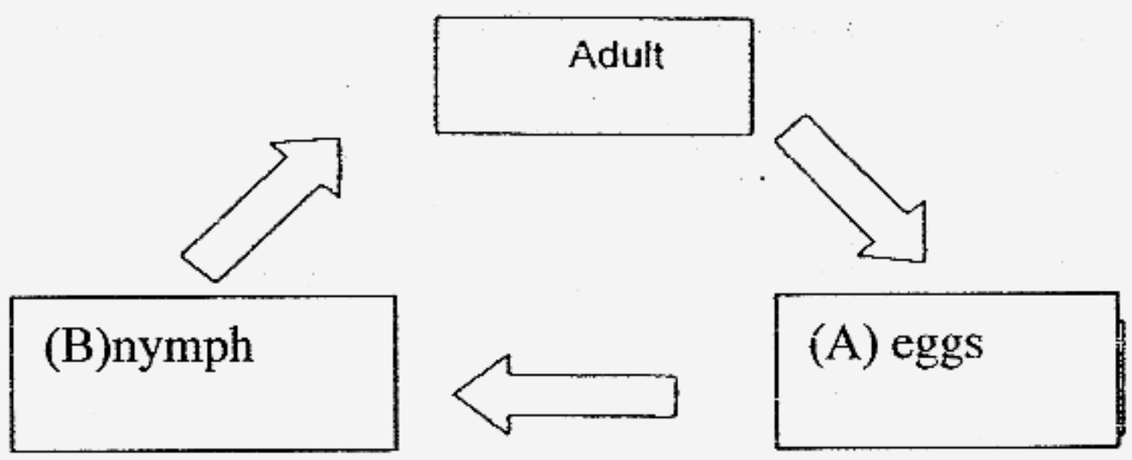

b. Adult stage.

www.misskoh.com

Q26.a Similarity : Both have 3 stages of life cycles.

b. Different : Chick resembles it parent but Frog does not resemble it parent.

c. Whale

Q27a. John has no brothers.

b. John has two aunties.

c.

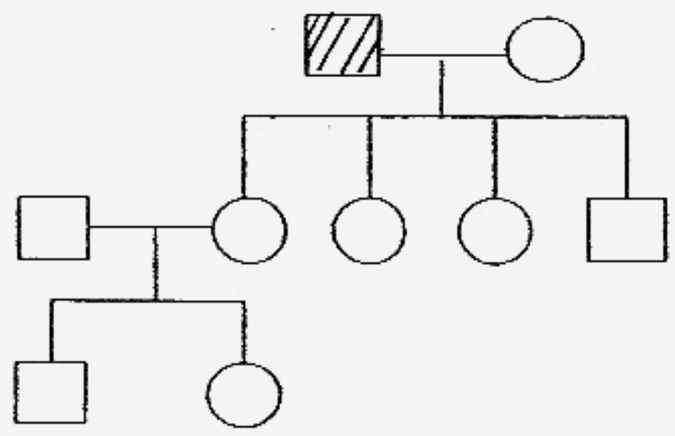

Q28a. Tube carries **water and mineral salts** from the roots to the others of the plants.

b. Tube B carries **food** from the leaves to the other parts of the plant.

c. Chlorophyll.

Q29a

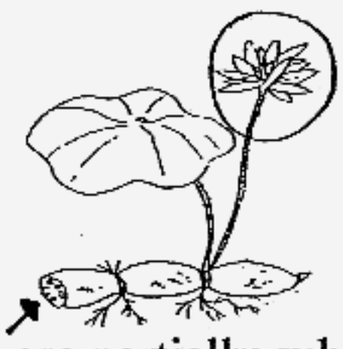

c. Both are partially submerged.

Q30a. Peter

b. Sense of Taste

c. Sense of hearing by using his sense of ear.

Q31.

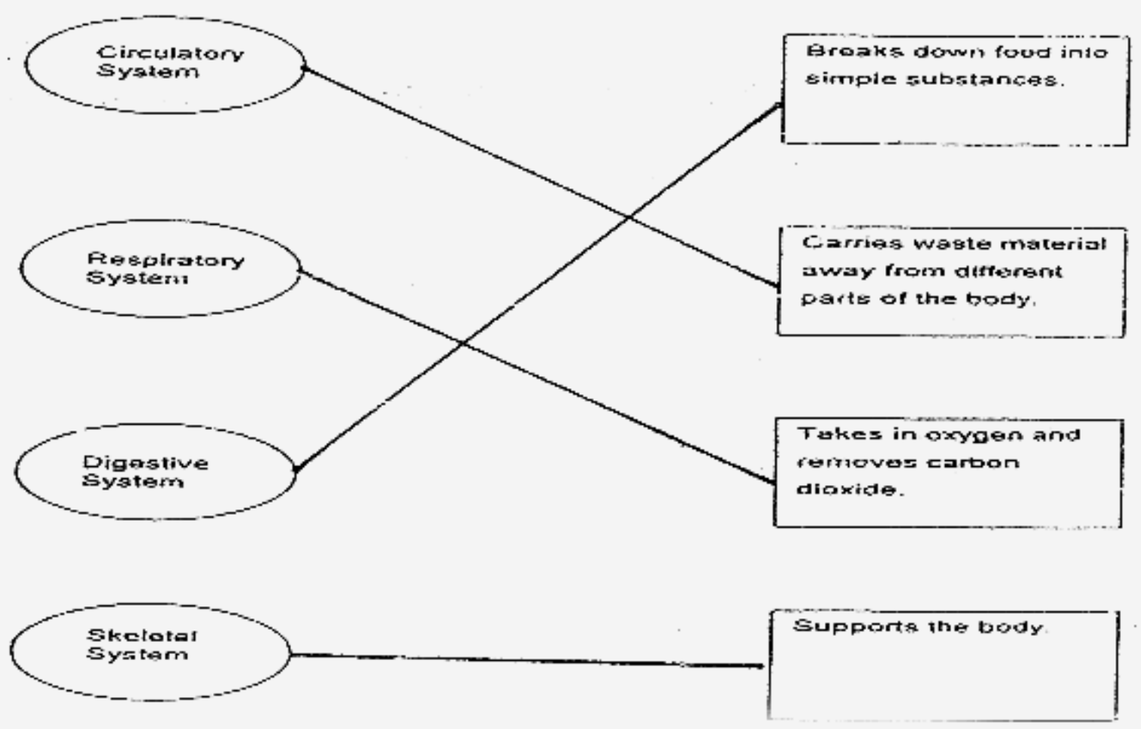

www.misskoh.com

Q32a. Bone C

b. Its give it shape

c. Bone A is a skull. It protects our brain, eyes and tongue .
Bone B is our chest ribs. It protect our heart and lungs

Q33a.

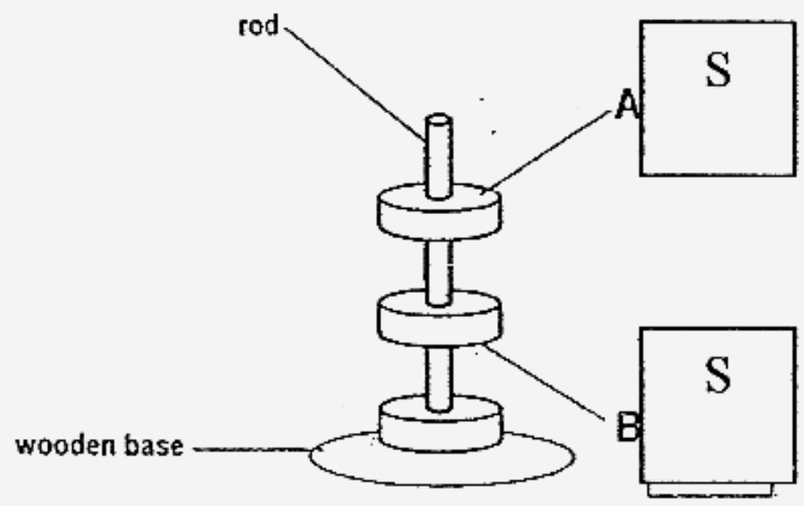

b. The rod is made of wood.

Q34a. It is magnetism.

b. It will repelled.

Q35a. They are non-magnetic objects.

b. No. It is because magnetic object can still pass through the paper..

Q36a. The nail becomes electromagnet.

b. Increased the number of turns of the insulated wire around the nail.

Q37a. Stroke both the iron nail several times with a magnet. The magnetized nail is then able to attract magnetic substances.

b. If nail A attracts the most paper clips, then it the stronger magnet than nail B.

Q38a.

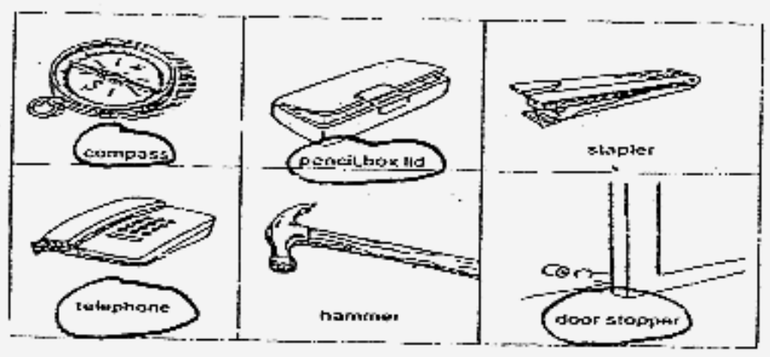

b. Compass

c. The magnetism can be lost by heating it, dropping it a few times and by hitting it a few times with a hammer.

www.misskoh.com