# Primary Two
# Mathematics
# Continual Assessment One

**Section A**

**I. Choose the best option and write its number (1, 2, 3 or 4) in the boxes provided. (10 X 1 mark)**

---

1. 726 = _____

(1) 70 + 2 + 6
(2) 70 + 20 + 6
(3) 700 + 2 + 60
(4) 700 + 20 + 6

2. 5 tens and 17 ones = _____

(1) 22
(2) 67
(3) 517
(4) 670

3. 819 – 36 = _____

(1) 838
(2) 883
(3) 738
(4) 783

4. 43 and _____ makes 150.

(1) 97
(2) 107
(3) 117
(4) 177

Copyright © Softhouse Technology Pte Ltd.

5. Which one of the following is correct?

(1) 6 tens 82 ones = 88
(2) 30 tens 7 ones = 37
(3) 90 tens 4 ones = 940
(4) 2 hundreds 9 ones = 209

6. 60 tens – 18 tens = _____

(1) 420
(2) 582
(3) 78
(4) 42

7. 339 + 11 = _____

(1) 340
(2) 349
(3) 350
(4) 351

8. 30 less than 531 is _____

(1) 231
(2) 501
(3) 561
(4) 831

Copyright © Softhouse Technology Pte Ltd.

Answer Questions 9 and 10 after studying the table carefully.

| | Star Shapes | Crystal Shapes |
|---|---|---|
| Jane | ☆ ☆ ☆<br>☆ ☆ ☆ | ✧ ✧<br>✧ |
| John | ☆ ☆<br>☆ ☆ | ✧ ✧<br>✧ ✧ ✧ ✧ |

Each ☆ stands for 2 star shapes.

Each ✧ stands for 3 crystal shapes.

9. Jane has _____ star shapes.

(1) 6
(2) 9
(3) 12
(4) 14

10. John has _____ more shape/shapes than Jane.

(1) 1
(2) 2
(3) 4
(4) 5

Copyright © Softhouse Technology Pte Ltd.

**Section B**
**II. Complete the followings. (18 X 1 mark)**

---

**Write in words.**

11. 874

---

12. 719

---

13. 502

---

**Write in numerals.**

14. Two hundred and thirteen

---

15. Four hundred and eleven

---

16. Nine hundred and four

---

**Complete the number patterns.**

17. 42, 64, 86, _____, 130, 152

18. 60, 100, _____, 180, 220

Copyright © Softhouse Technology Pte Ltd.

**Arrange the numbers in order beginning with the smallest.**

19.

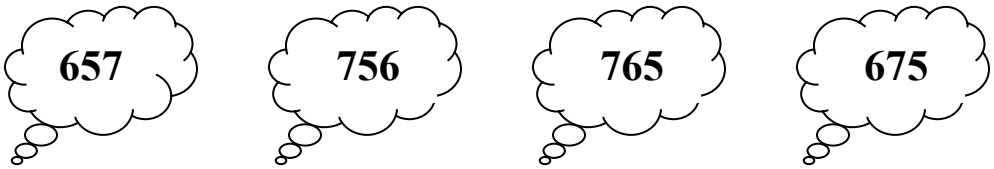


_____, _____, _____, _____
(Smallest) (Greatest)

**Write your answers in the spaces provided.**

20. The sum of 642 and 174 is _____.

21. 499 is 20 less than _____.

22. 730 is 300 more than _____.

23. Mrs. Lim has 180 pens. She gave 20 to David, 50 to Mary and 70 to Kelvin. How many pens has Mrs. Lim left?
_____

24. A story book has 120 pages. Joanne read 43 pages. She has _____ more pages to read to finish the book.

Copyright © Softhouse Technology Pte Ltd.

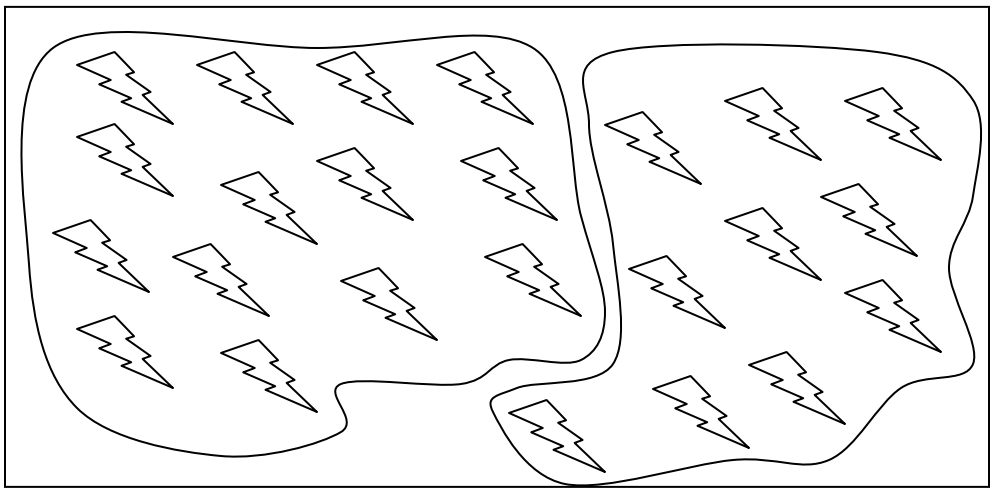

Study the picture below. Then answer Questions 25 and 26.

25. Write a subtraction sentence.

14, -, 24, 10, =

---

26. Write an addition sentence.

10, =, +, 24, 14

---

27.

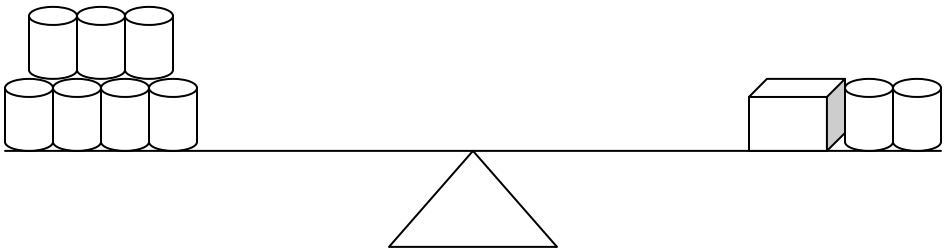

Study the picture below.

Write the correct number of 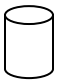 in the blank provided.

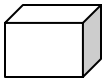 = _____ 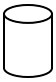

Copyright © Softhouse Technology Pte Ltd.

28. There are 4 rulers, W, X, Y, Z.

X is longer than W.
Z is shorter than W.
Y is shorter than X but longer than Z.

The longest ruler is _____.

**Section C**
**III. Do these sums carefully. (12 X 1 mark)**

---

29.

```
    6 6 9
+   2 3 3
_________

_________
```

30.

```
    5 4 7
+   1 0 2
_________

_________
```

31.

```
    4 8 1
+     7 8
_________

_________
```

32.

```
    1 7 1
-     6 9
_________

_________
```

Copyright © Softhouse Technology Pte Ltd.

33.

```
    8 1 7
-   2 5 6
_________
_________
```

34.

```
    7 0 0
-   1 9 9
_________
_________
```

35.

```
    3 4 5
    3 2 1
+     4 5
_________
_________
```

36.

```
    3 6 1
    1 5 4
+     9 7
_________
_________
```

37.

```
    3 5 0
+ [     ]
_________
    4 7 0
_________
```

Copyright © Softhouse Technology Pte Ltd.

38.

| | |
|---|---|
| | $\boxed{\phantom{000}}$ |
| + | 570 |
| | 780 |

39.

| | |
|---|---|
| | 900 |
| - | $\boxed{\phantom{000}}$ |
| | 560 |

40.

| | |
|---|---|
| | $\boxed{\phantom{000}}$ |
| - | 270 |
| | 76 |

Copyright © Softhouse Technology Pte Ltd.

**Section D**
**IV. Do these story sums carefully. Show your workings and answers clearly in the space provided below. (5 X 2 marks)**

---

41. Kimmy has 55 stamps. Her sister has 32 stamps more than her. How many stamps does Kimmy's sister have?

Her sister has _____ stamps.

42. Ali has 270 books. He has 30 less books than Jan. How many books does Jan have?

Jan has _____ books.

Copyright © Softhouse Technology Pte Ltd.

43. Winnie had 29 hair clips left after giving 38 hair clips to Landy and Jeannie. How many hair clips did Winnie have at first?

Winnie had _____ hair clips at first.

44. Box A has 555 ribbons and Box B has 388 ribbons.
How many ribbons are there in the two boxes?

There are _____ ribbons in the two boxes.

Copyright © Softhouse Technology Pte Ltd.

45. Shawn completed 437 sums in a Mathematics assessment book. He made 213 mistakes in the sums. How many sums were correct?

_____ sums were correct.

Copyright © Softhouse Technology Pte Ltd.