SAI
SAJ ONLY

ANGLO-CHINESE SCHOOL
(PRIMARY)

MID-YEAR EXAMINATION 2004 SAM

MATHEMATICS

Name: _____ ( )

100

Class: Primary 1 _____

Date: 13 May 2004

Duration of paper: 1 h 30 min

Parent's Signature

Section	Maximum marks	Marks obtained
A	30	
B	34	
C	12	
D	24	

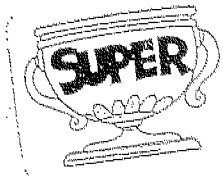

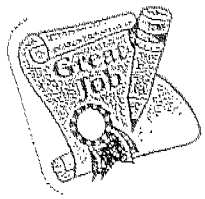

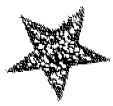

THIS BOOKLET CONTAINS 17 PAGES.
DO NOT OPEN THIS BOOKLET UNTIL YOU ARE TOLD TO DO SO.
FOLLOW ALL INSTRUCTIONS CAREFULLY.

Section A (15 questions x 2 marks each)

Choose the correct answer and write its number in the brackets.

Look at the pictures carefully.

1.

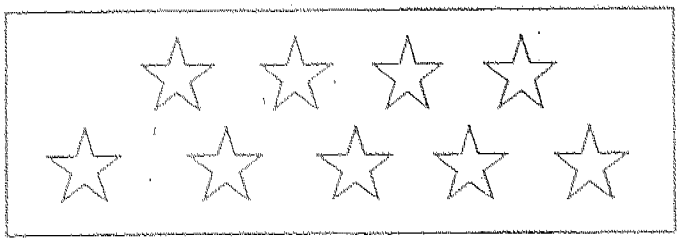

Count the number of stars.

(1) 6
(2) 7
(3) 8
(4) 9 ( )

2. 17 - 8 = ___?___

(1) 7
(2) 8
(3) 9
(4) 11 ( )

3. Find the missing number.

_____ is 1 more than 16.

(1) 14
(2) 15
(3) 16
(4) 17 ( )

For Excellent Result, Contact Eric HP 9850 1195

4. Complete the number sentence

2 + 5 + 3 = ___?___

(1) 7
(2) 8
(3) 9
(4) 10 ( )

5.

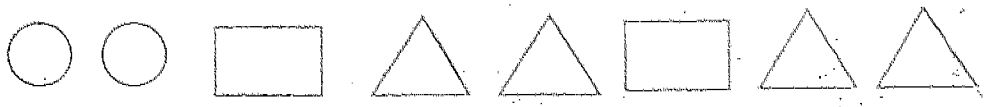

There are ___?___ rectangles fewer than triangles.

(1) 5
(2) 2
(3) 3
(4) 4 ( )

www.misskoh.com

6.

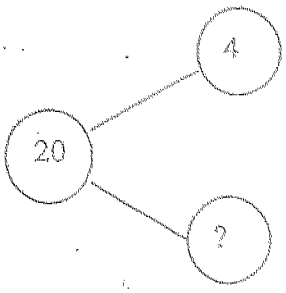

Complete the number bond.

(1) 4
(2) 6
(3) 16
(4) 24 ( )

7.

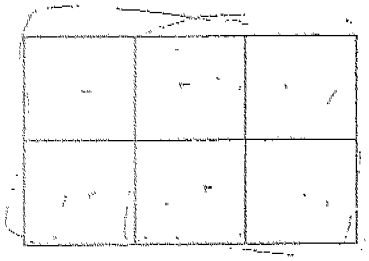

Count the number of squares of different sizes in this figure.

(1) 6
(2) 8
(3) 9
(4) 10 ( )

8. Which one of the following gives the greatest answer?

(1) 8 + 6
(2) 10 + 2
(3) 2 + 9
(4) 7 + 5 ( )

9.

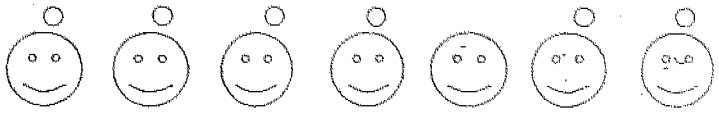

Which smiley face does not have a circle above the head?

1st

(1) 5th
(2) 2nd
(3) 3rd
(4) 4th ( )

10. John has 14 toy cars. His brother has 3 toy cars fewer. How many toy cars has his brother?

(1) 7
(2) 11
(3) 17
(4) 20 ( )

11.

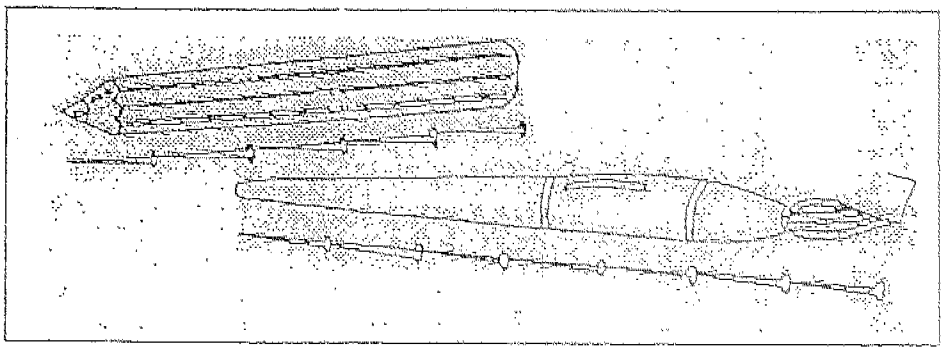

The brush is longer than the pencil by ___?___

(1) 7
(2) 5
(3) 3
(4) 2 ( )

12. Find the missing number.

18 + 2 = 10 + ___?___

(1) 6
(2) 8
(3) 10
(4) 20 ( )

13.

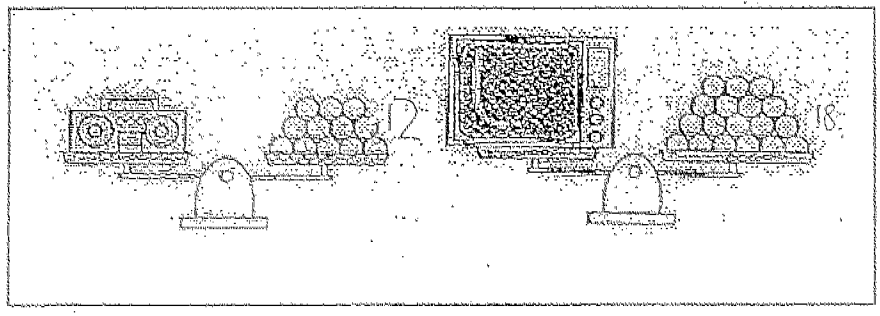

The television is heavier than the radio by ___?___ ○.

(1) 4
(2) 6
(3) 8
(4) 20 ( )

14.

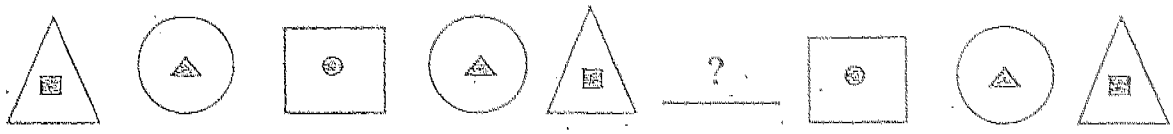

Find the missing shape in the pattern.

(1) 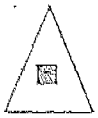

(3) 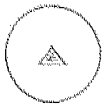

(2) 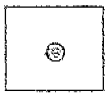

(4) 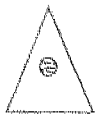

( )

15. Find the missing number.

___?___ + 4 = 2 + 2 + 8

(1) 8
(2) 12
(3) 16
(4) 4

( )

Section B (17 questions x 2 marks)

16. Write the number 15 in words.

_____

17.

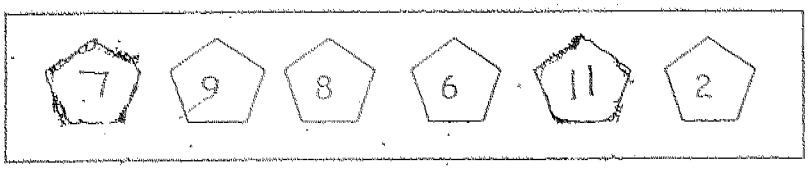

Colour the 2 numbers that add up to 17.

18. Circle the subtraction sentence below that gives the answer 3.

11 - 7	12 - 5	18 - 4	19 - 16

19. The sum of 15 and 4 is ☐

20.

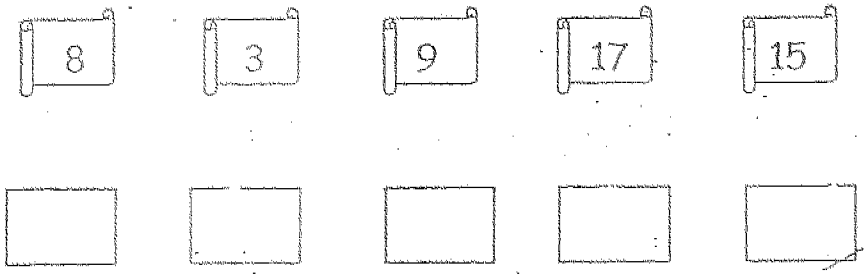

Arrange these numbers in order beginning with the greatest.

greatest

21. Complete the number sentence.

19 - 6 = ☐

22.

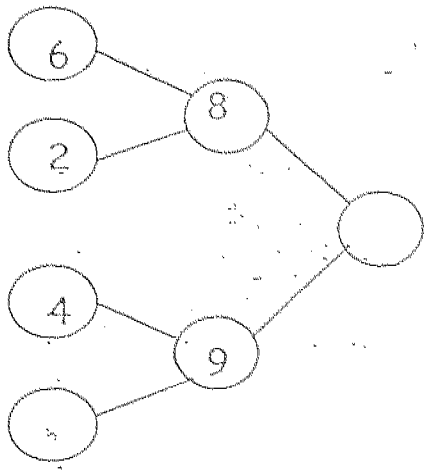

Fill in the missing numbers in the circles to complete the number bonds.

23.

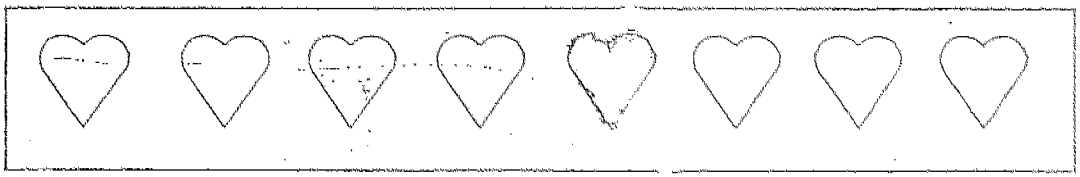

Colour the th heart from the right.

24. The number just before 9 is _____

25.

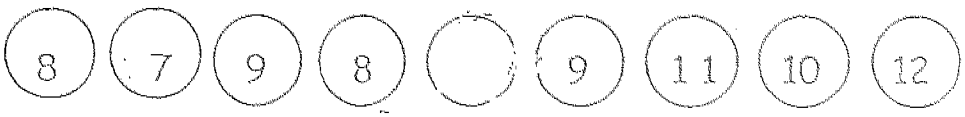

Complete this number pattern

26. a)

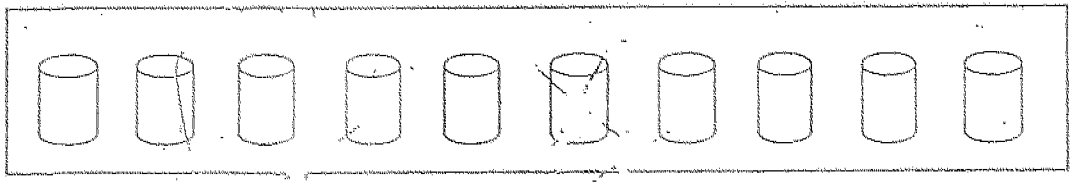

Circle the 3rd tin from your left.

b) Cross out the 6th tin from your right.

27. 1 less than ☐ is 5.

28.

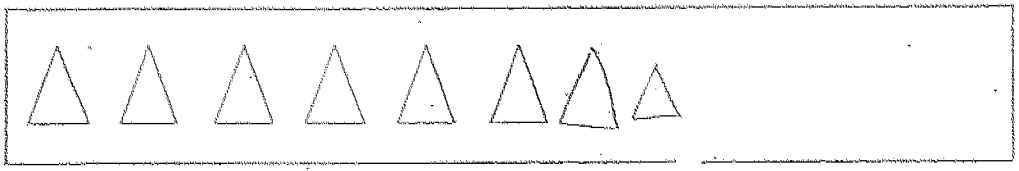

Count the triangles and draw more to make 8.

29. ✚ + ☆ + ▽ = 20

☆ + ▽ = 13

✚ = ?

The value of ✚ is _____

30.

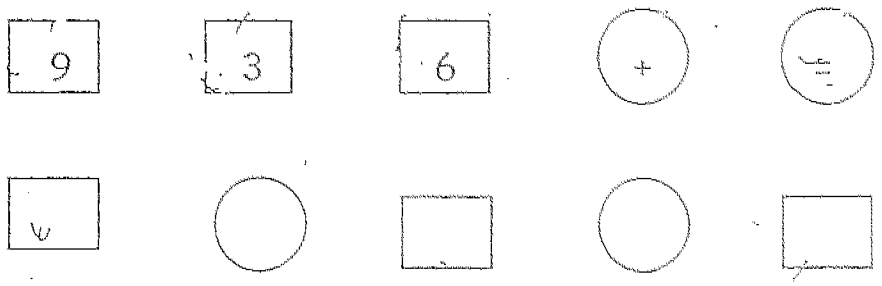

Write an addition sentence with these numbers and signs.

31.

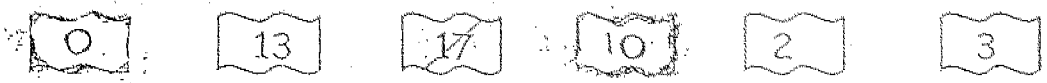

Colour the 2 numbers that give a difference of 11

32.

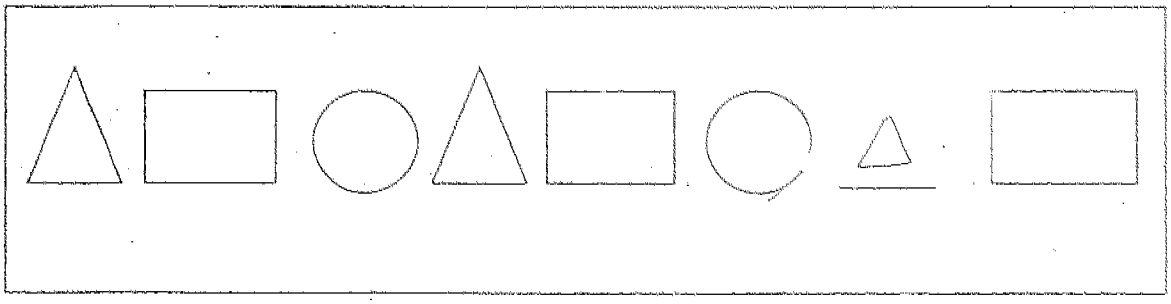

Draw the missing shape.

Section C (4 questions x 3 marks each)

Study the pictures carefully. Then fill in each blank with the correct answer.

33.

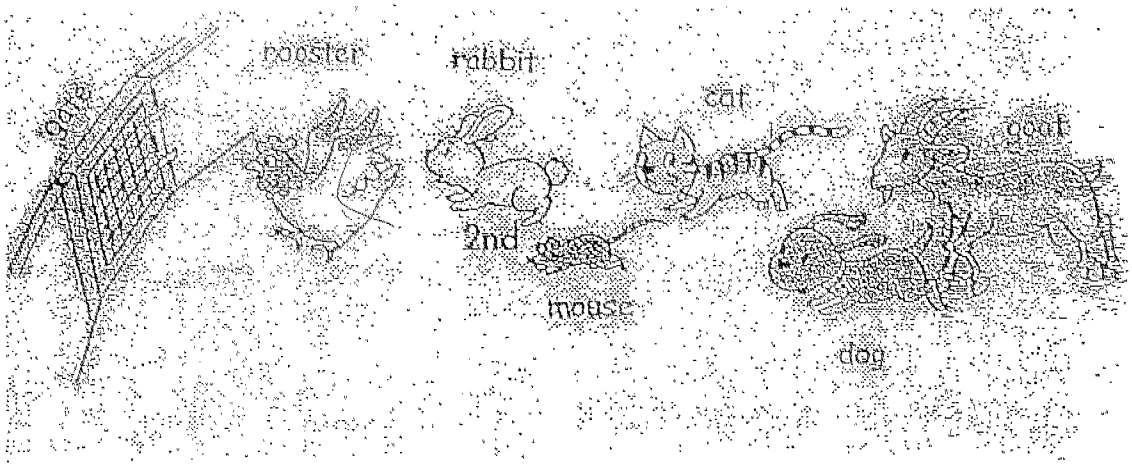

(a) There are _____ animals running toward the gate.

(b) The mouse is in the _____ position to reach the gate.

(c) The dog is running in front of the goat and it is the _____ animal in the race.

34.

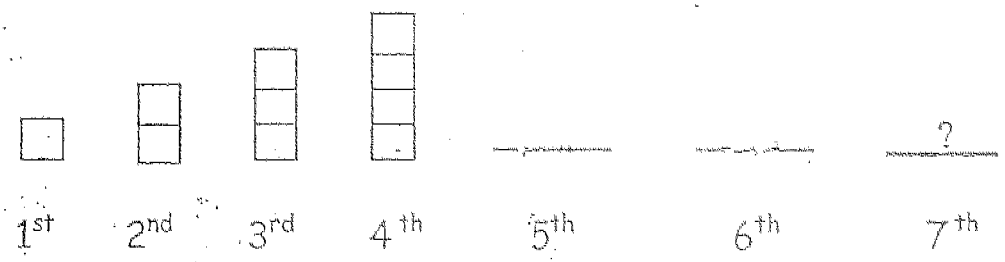

Study the pictures. Then answer the questions below.

a) Draw and complete the figures on the 5th and 6th position.
(2 marks)

b) There will be _____ squares on the 7th position.
(1 mark)

35.

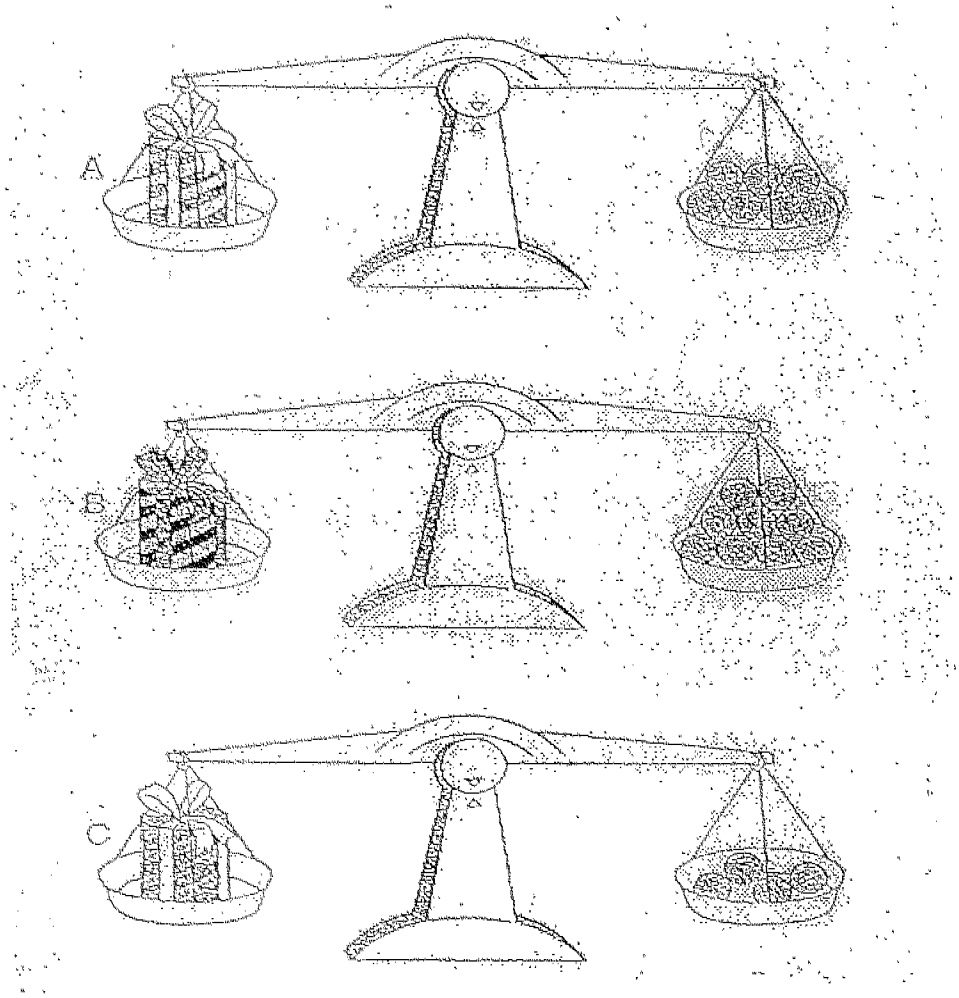

(a) The mass of gift A is _____ _____ .

(b) The total mass of gift A and gift C is _____ _____ .

(c) The total mass of gift A and gift C is heavier than the mass of gift B by _____ _____ .

36.

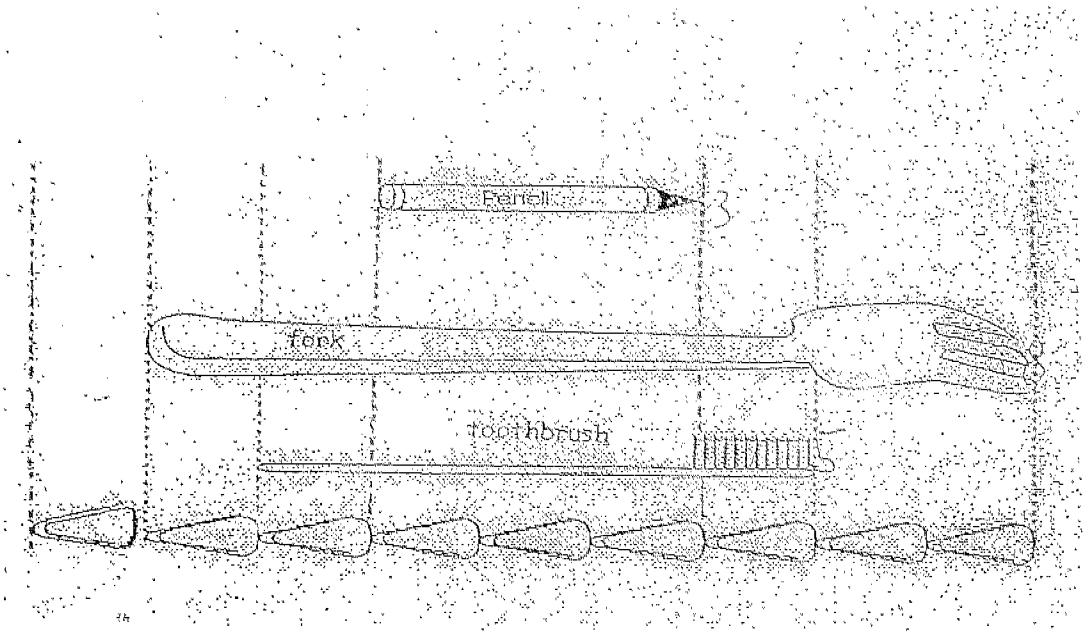

Fill in each blank with the correct answer.

(a) The longest item is the _____ _____ _____.

(b) The toothbrush is shorter than the fork by

_____ _____

(c) The total length of the pencil, fork and toothbrush is

_____ _____

Section D (8 questions x 3 marks each)
Read the story sums carefully. Complete the number sentences and fill in the answers in the final statements .

37. The children have 6 toy cars. Their aunt gives them 3 more. How many toy cars do they have altogether?

□ ○ □ = □

They have _____ toy cars altogether.

38. Terry was given 20 marbles and he lost 6 of them. How many marbles had he left?

□ ○ □ = □

He had _____ marbles left.

39. Jenny has 15 stickers. Jenny has 4 stickers more than Linda. How many stickers does Linda have?

□ ○ □ = □

Linda has _____ stickers.

40. Tim has 12 marbles. Joe has 4 marbles more than Tim. Peter has 9 marbles fewer than Tim.

a)

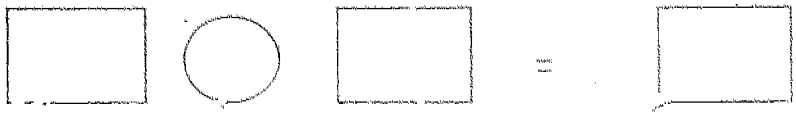

How many marbles does Joe have?

Joe has _____ _____ marbles.

b)

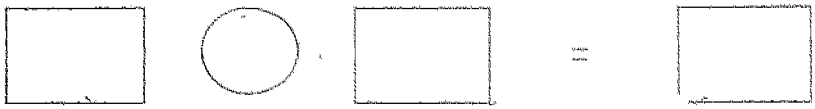

How many marbles does Peter have?

Peter has _____ _____ marbles.

41.

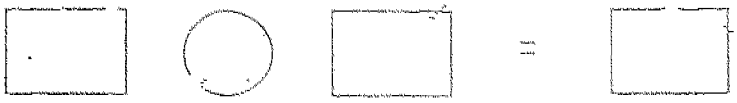

Bill bought 13 kites. He bought 5 kites fewer than Joe. How many kites did Joe buy?

Joe bought _____ _____ kites.

42.

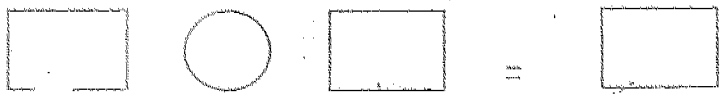

Jovi had 11 mangoes. Ben gave him some more mangoes. Now Jovi has 18 mangoes. How many mangoes did Ben give Jovi?

Ben gave Jovi _____ mangoes.

43.

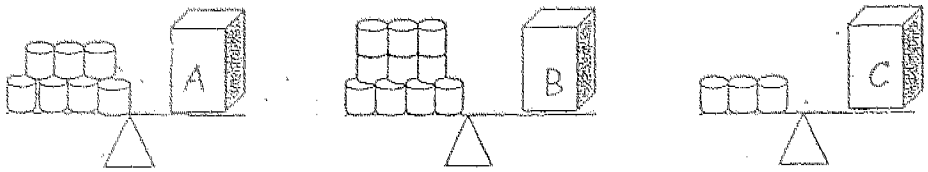

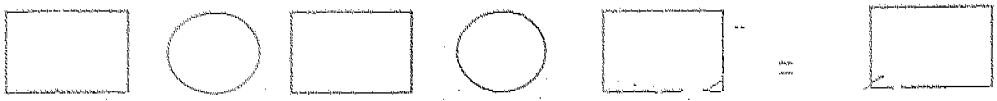

Look at the picture carefully. Then complete the number sentence below.

The total mass of the boxes is _____ .

Setter: L Wee

* * * END OF PAPER * * *

For Excellent Result, Contact Eric HP 9850 1195

ANGLO CHINESE SCHOOL (PRIMARY)
MID YEAR EXAMINATION 2004
PRIMARY 1 MATHEMATICS

SA1

1) 4

2) 3

3) 4

4) 4

5) 2

6) 3

7) 2

8) 1

9) 3

10) 2

11) 4

12) 3

13) 2

14) 3

15) 1

16) fifteen

17) 9 8

18) 19 - 16

19) 19

20) 17 15 9 8 3

21) 13

22) 17

5

23) 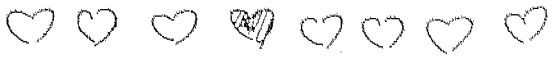

24) 8

25) 10

26) 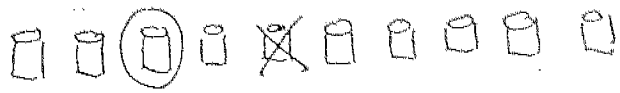

27) 6

28) draw 2 more triangles

29) 7

30) 6 + 3 = 9

31) 13 2

32) 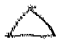

33) a) 6

b) 3rd

c) 5th

34) a) 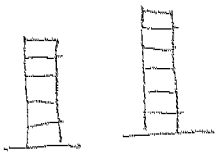

b) 7

35) a) 7 b) 11 c) 2

36) a) fork b) 3 c) 16

37) 6 + 3 = 9

9

38) 20 - 6 = 14

14

39) 15 - 4 = 11

11

40) a) 12 + 4 = 16 16

b) 12 - 9 = 3 3

41) 13 - 5 = 8 8

42) 18 - 11 = 7 7

43) 7 + 10 + 3 = 20

20