Star Zest Home
Tuition Tel 63845607

Digitally signed by Star Zest Home Tuition Tel 63845607
DN: cn=Star Zest Home Tuition Tel 63845607, o=Star Zest Home Tuition Tel 63845607, ou=Star Zest Home Tuition Tel 63845607, email=info@starzesthometuition.com.sg, c=SG
Location: Serangoon
Date: 2008.06.12 15:58:28 +08'00'

Methodist Girls' School (Primary)
2007 End-Of-Year Examination
Primary 1
Mathematics

Name : _____ ( )

Class : _____

Date : _____

Marks : 96 / 100

Parent's Signature : _____

Section A (10 X 1 m)

Count and write the **number** of objects in each box.

1)

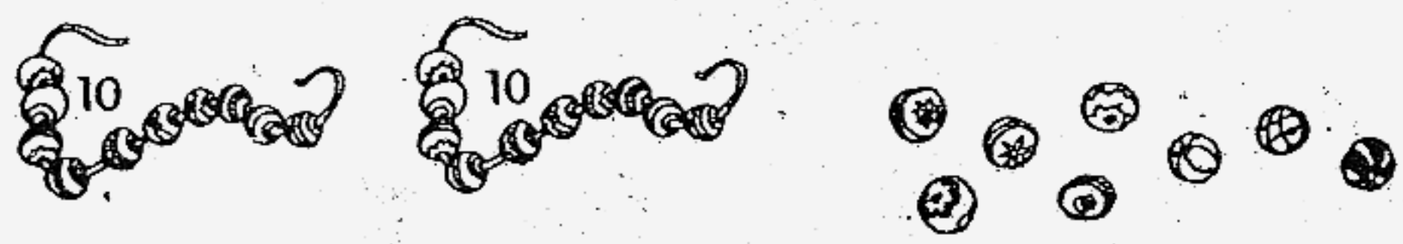

2)

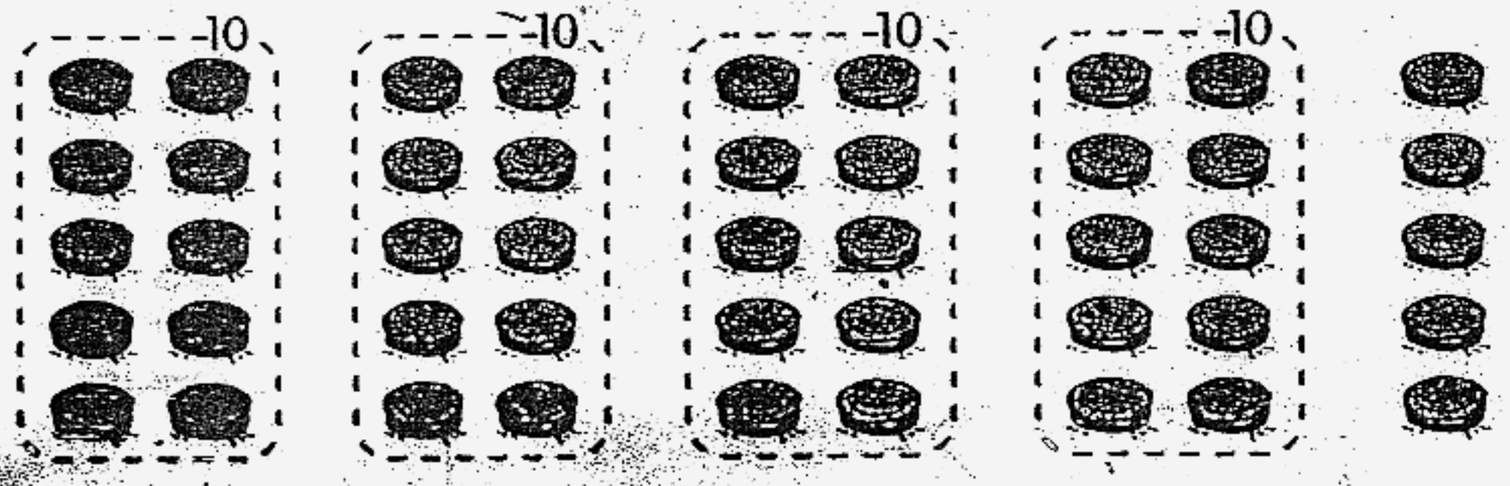

3)

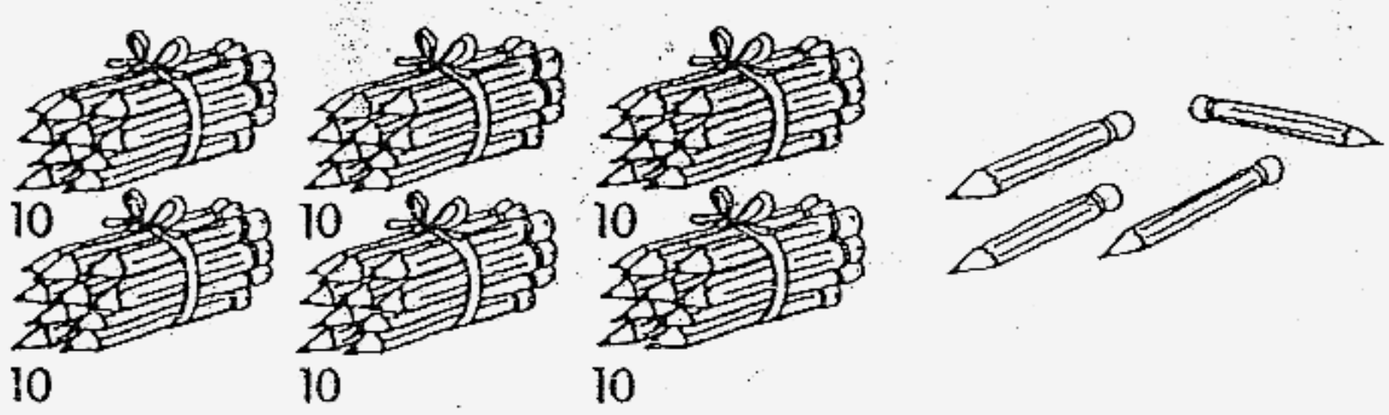

Count the number of objects.
Then write the number in **words** in the box.

4)

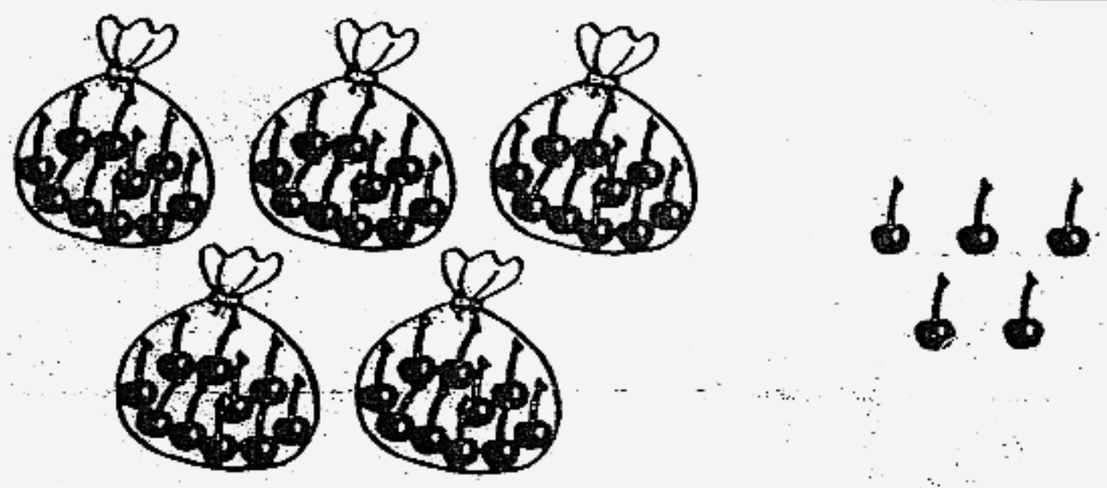

5)

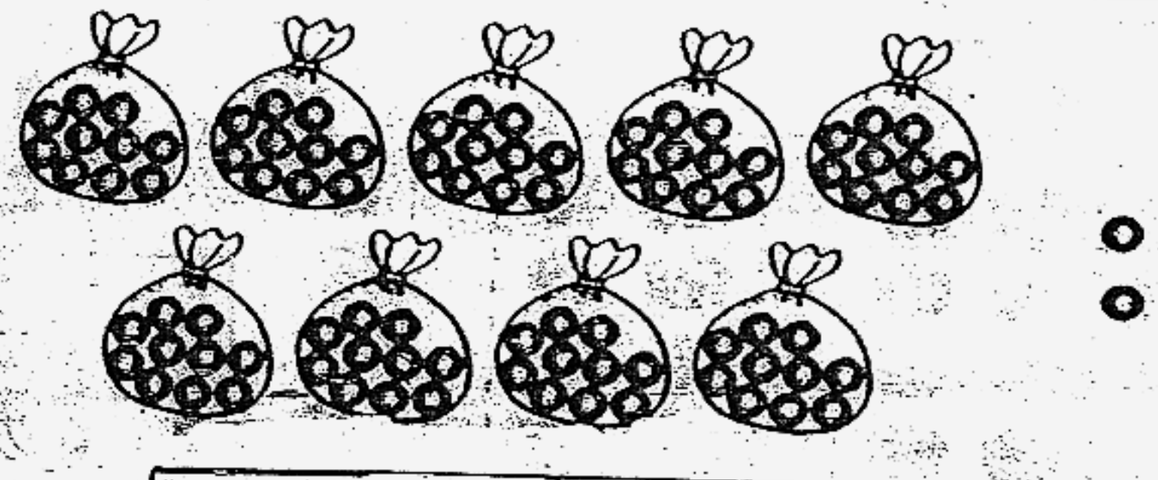

6)

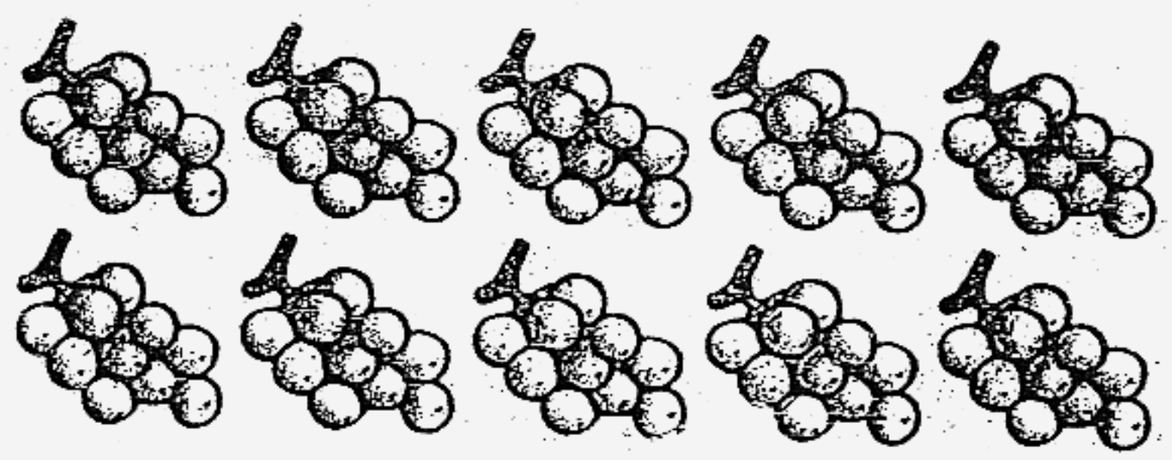

Do the following and write the answer in the box.

7)
$$\begin{array}{r} 27 \\ +\ 32 \\ \hline \end{array}$$

8)
$$\begin{array}{r} 43 \\ +\ 48 \\ \hline \end{array}$$

9)
$$\begin{array}{r} 65 \\ -\ 33 \\ \hline \end{array}$$

10)
$$\begin{array}{r} 85 \\ -\ 27 \\ \hline \end{array}$$

Section B (36 x 2 m)

Fill in the missing numbers.

11)

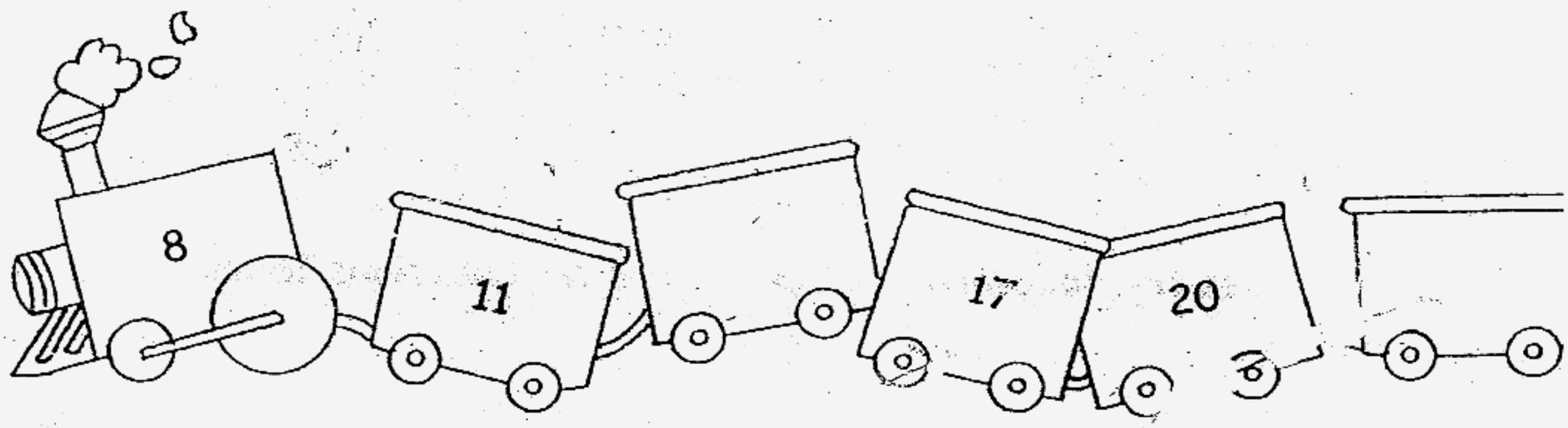

12)

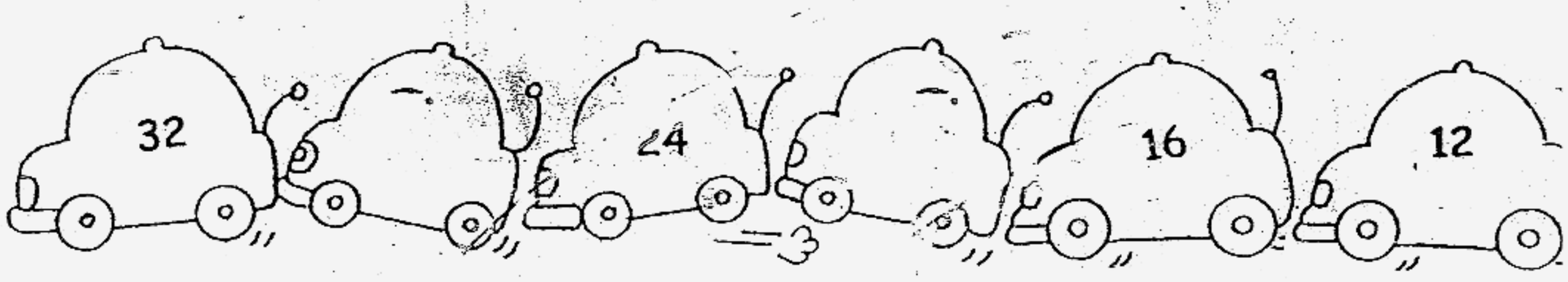

13)

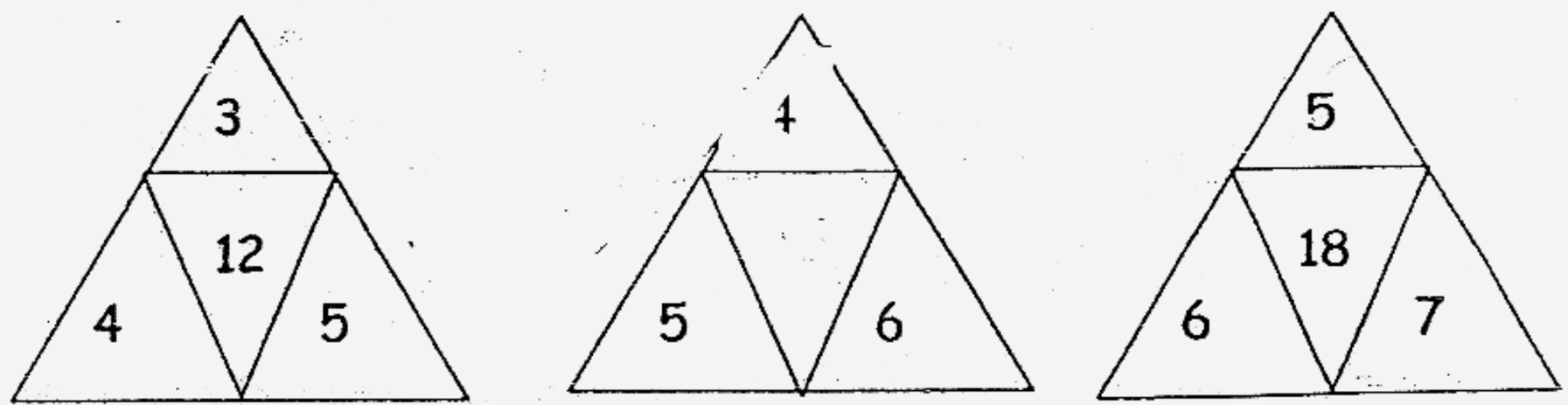

Fill in the boxes with the correct answers.

14) 96 is ☐ more than 80 .

15) 2 tens less than 64 is ☐

Use the following numbers to answer questions 16 and 17.

55 80 25

39 75

16) ☐ is greater than 55 but smaller than 80.

17) ☐ is 30 more than the smallest number.

STAR ZEST HOME TUITION TEL 63845607

18) If ☆ + ☆ + ☆ = 9

then ☆ = ☐

19) 4 + 4 + 4 + 4 + 4 = ☐ × ☐

= ☐ fours

20)

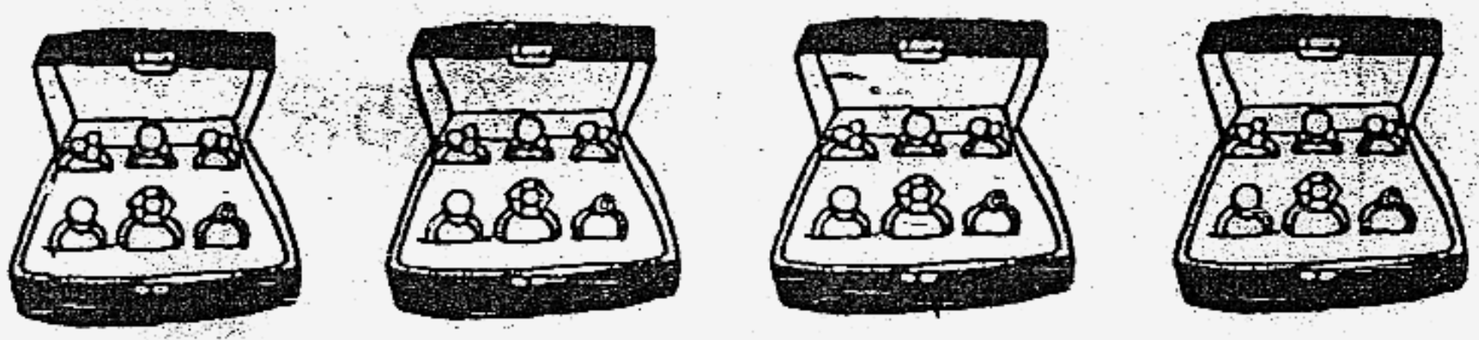

Fill in the boxes with the correct numbers.

☐ × ☐ = ☐

STAR ZEST HOME TUITION TEL 63845607

21)

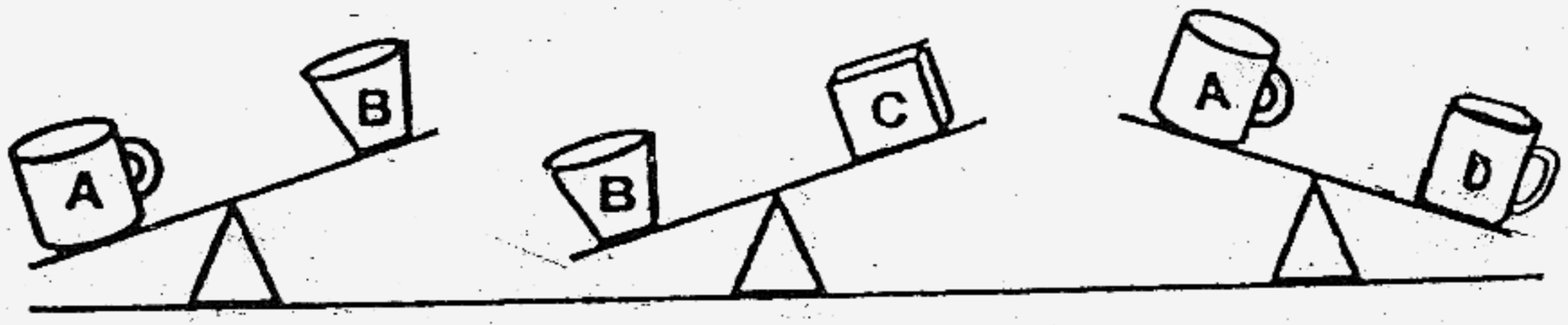

(a) Object [ ] is the lightest.

(b) Object [ ] is the heaviest.

22)

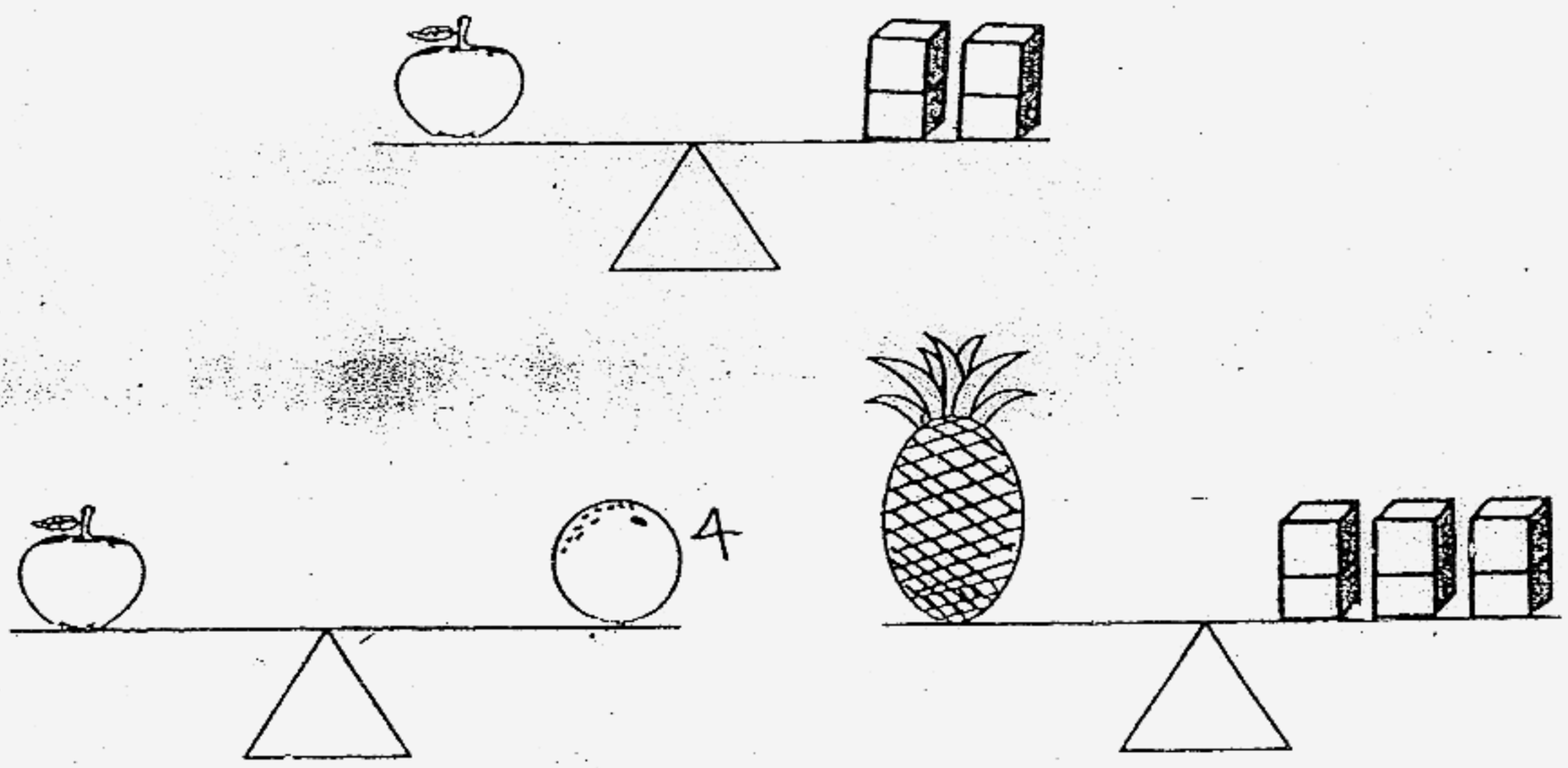

The total mass of an apple, an orange and a pineapple is

[ ] .

STAR ZEST HOME TUITION TEL 63845607

23)

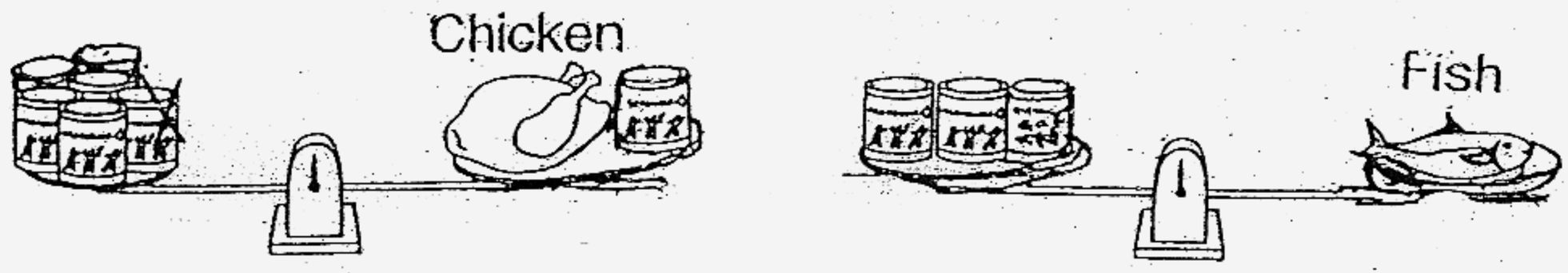

Each 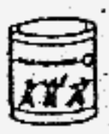 stands for 1 unit.

(a) The mass of the chicken is _____ units.

(b) The chicken is _____ units heavier than the fish.

STAR ZEST HOME TUITION TEL 63845607

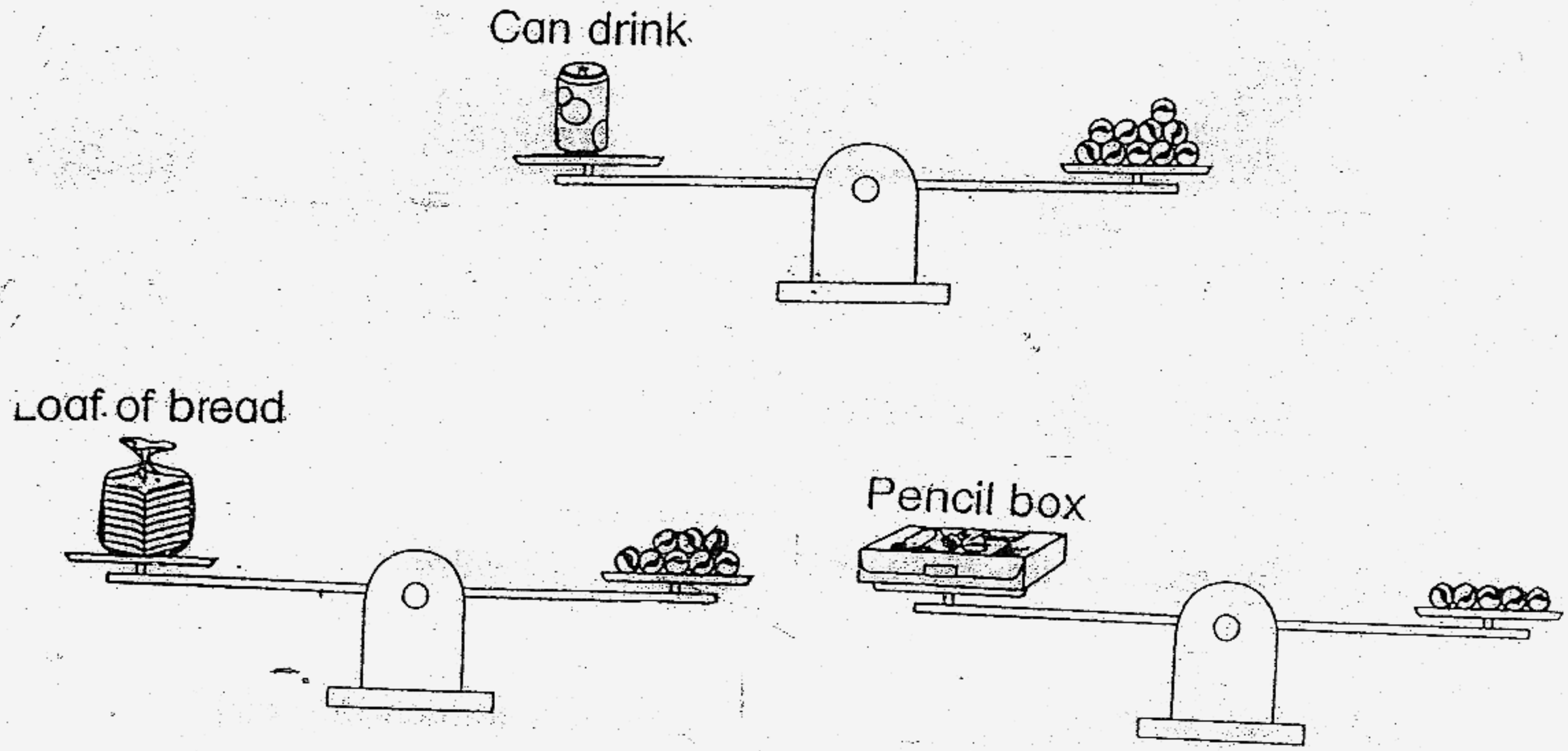

Look at the pictures below and answer questions 24 and 25.

Each ⊖ stands for 1 unit

24) The mass of the loaf of bread is _____ units.

25) The mass of the can drink and the pencil box is _____ units altogether.

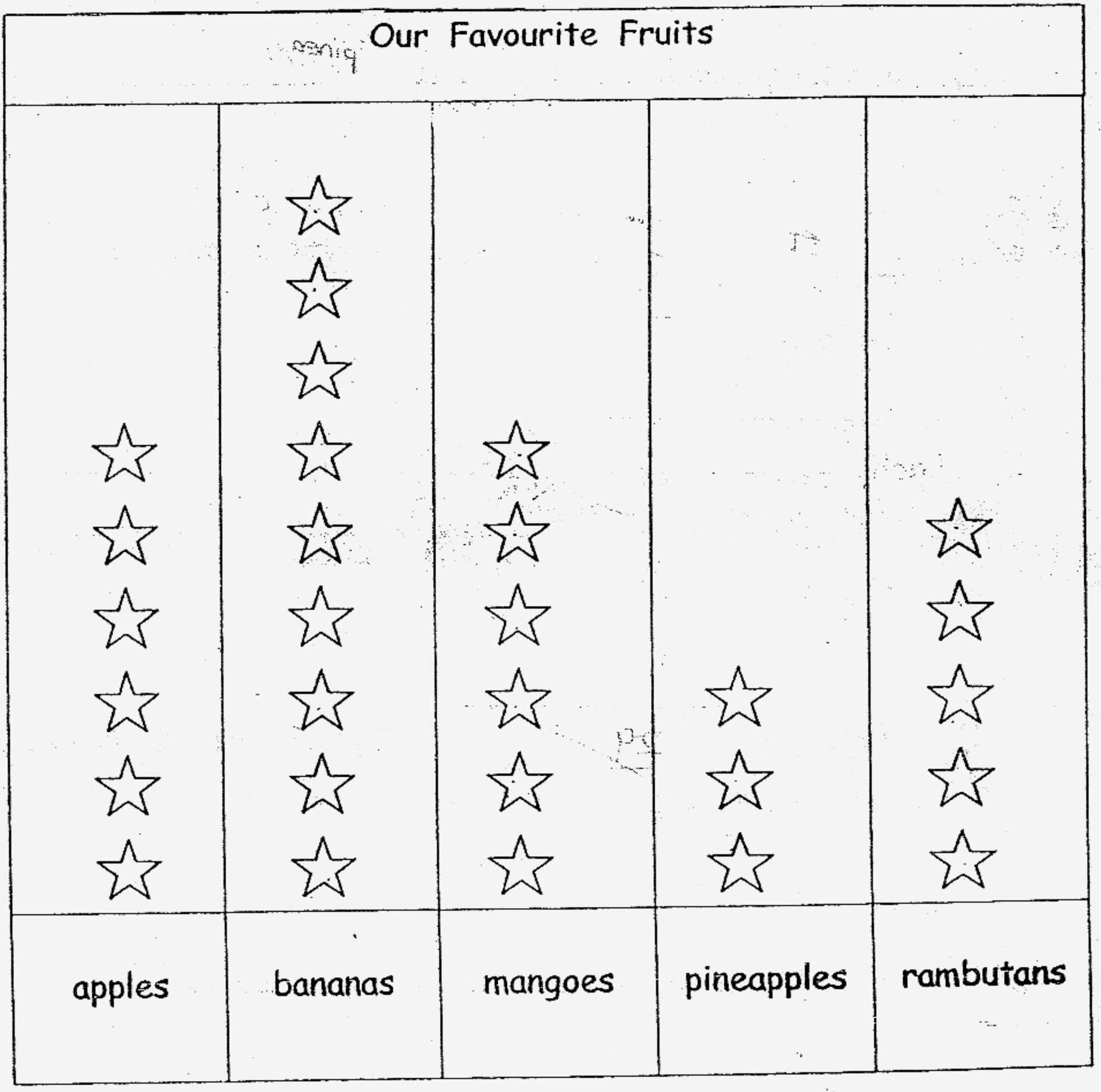

The picture graph shows the favourite fruits of the pupils in class 1D.
Use it to answer questions 26 to 30.

Each ☆ stands for 1 pupil.

26) The same number of pupils like _____ and _____

27) 3 more pupils like mangoes than _____

28) _____ fewer pupils like rambutans than bananas.

29) Most pupils like _____

30) There are _____ pupils in class 1D altogether.

STAR ZEST HOME TUITION TEL 63845607

Tick (✓) the correct time.

31)

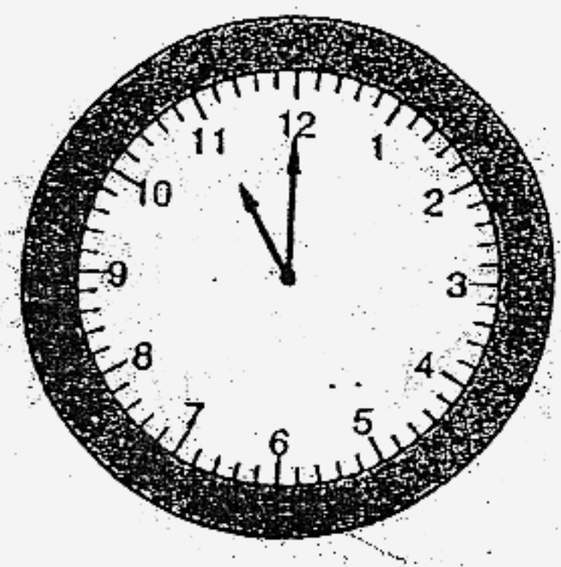

☐ 1 o'clock

☐ 11 o'clock

32)

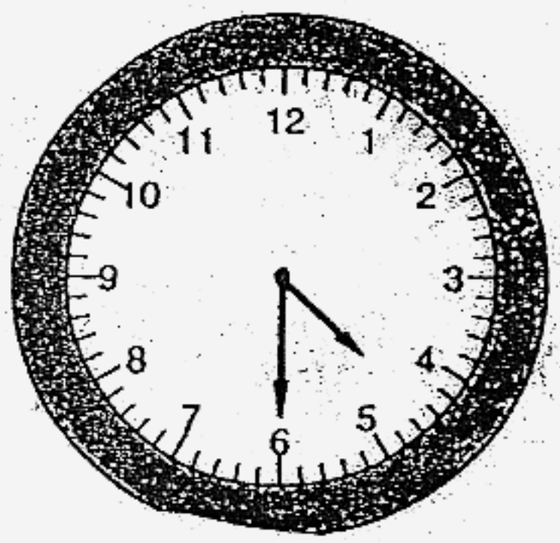

☐ half past 4

☐ half past 5

Write the time shown on each clock.

33)

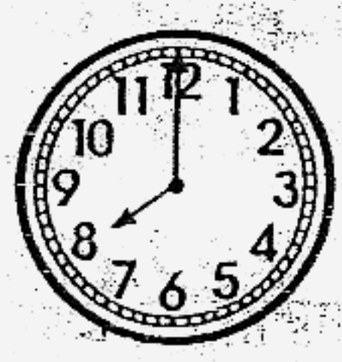

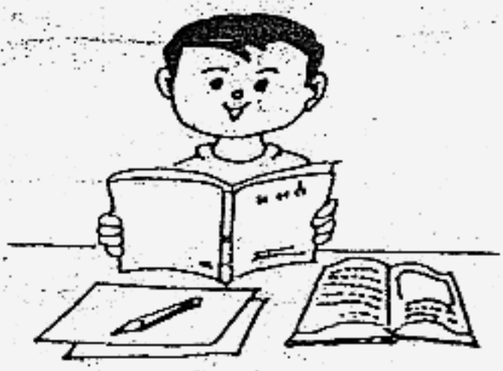

Mingfa does his homework at ☐

34)

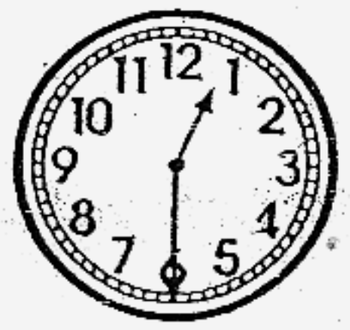

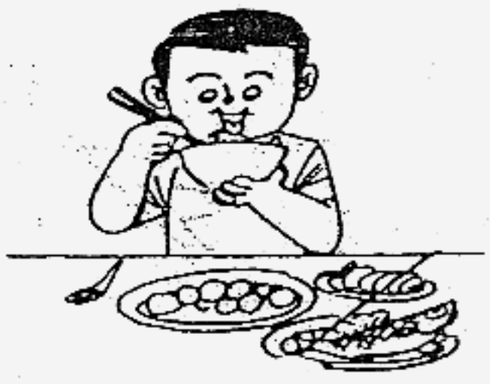

Mingfa has his lunch at ☐

35)

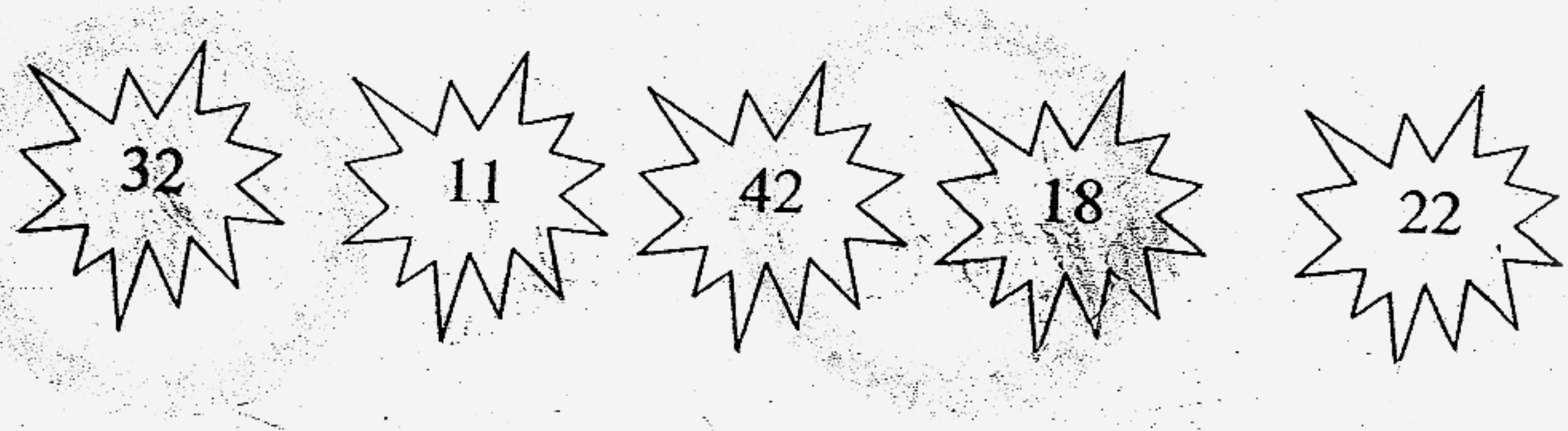

Colour 2 numbers that add up to 50.

36)

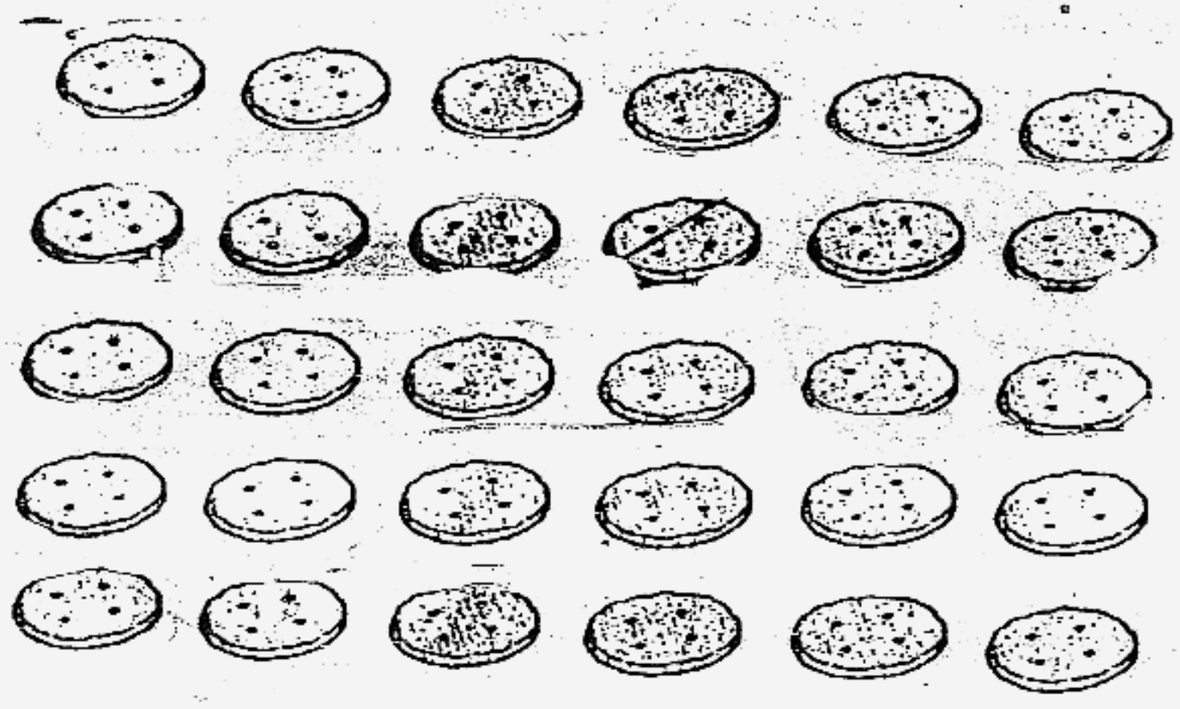

Mother bakes 30 cookies and packed them into packets of 6.
How many packets would she have ?
Circle to show your answer.

She would have [ ] packets of cookies.

37)

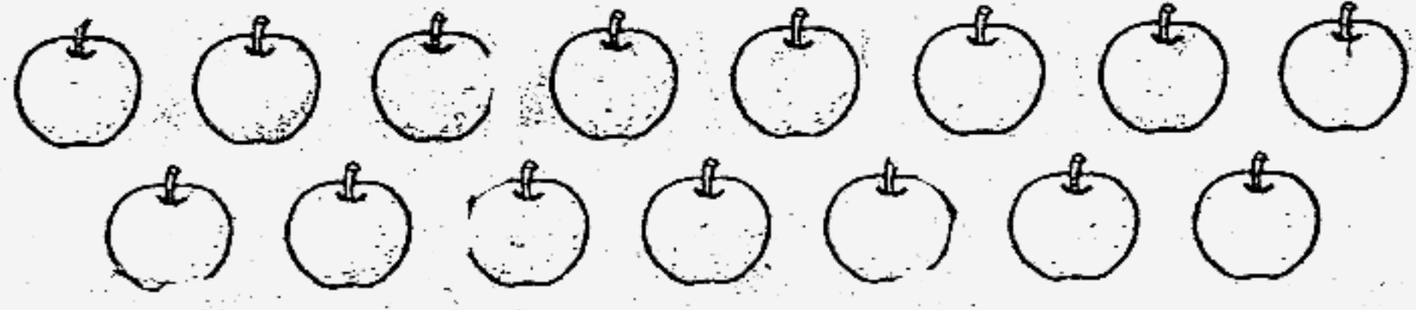

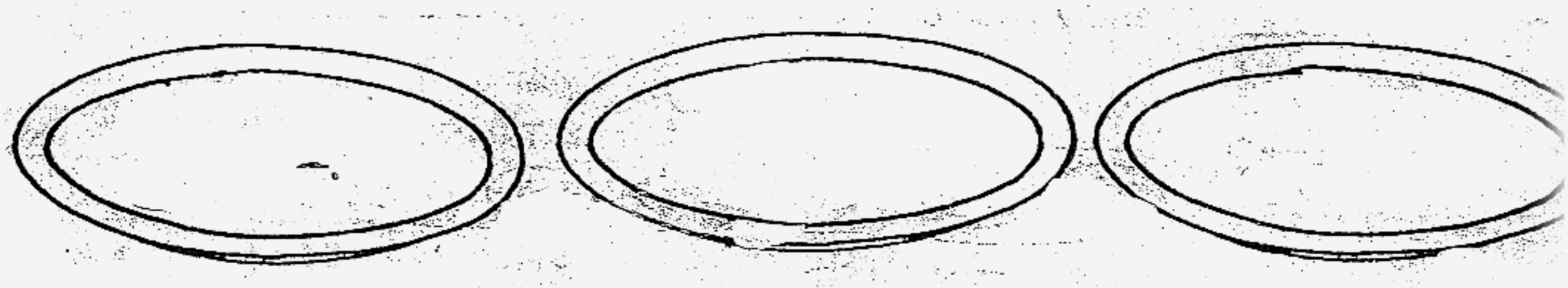

Draw an equal number of apples on each plate.

There are _____ apples on each plate.

Colour the correct amount of money for each of the following items.

38)

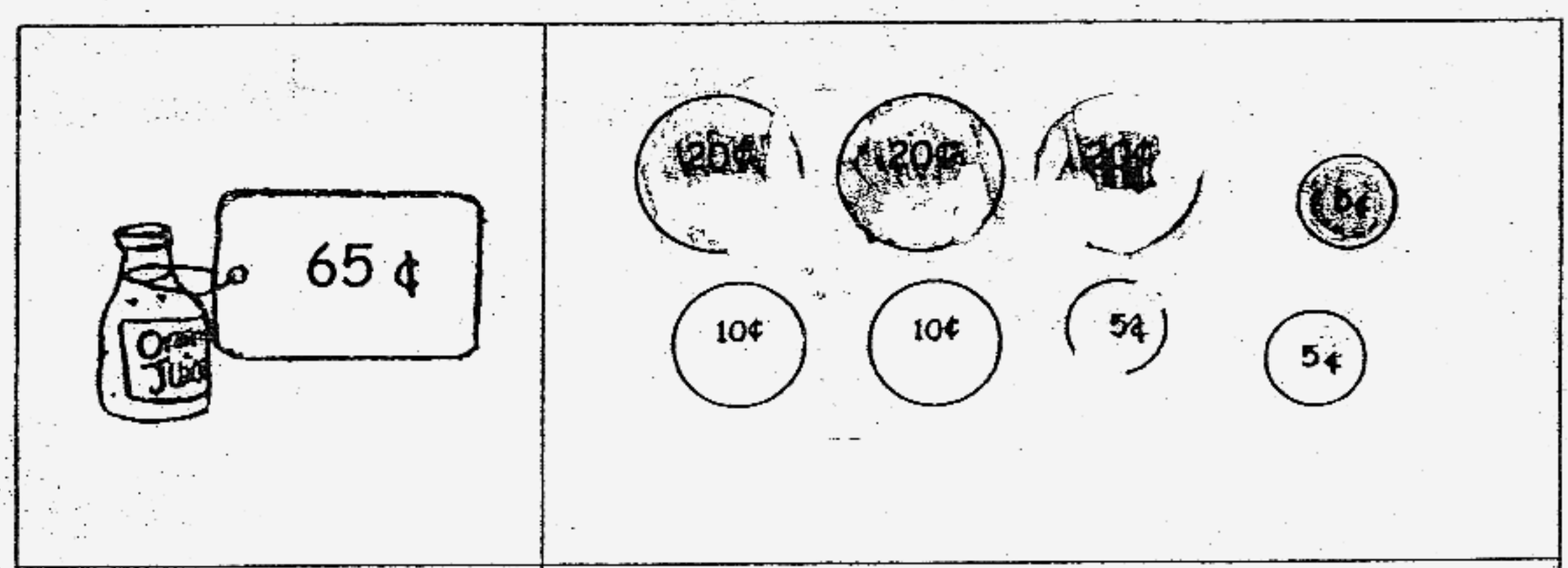

39)

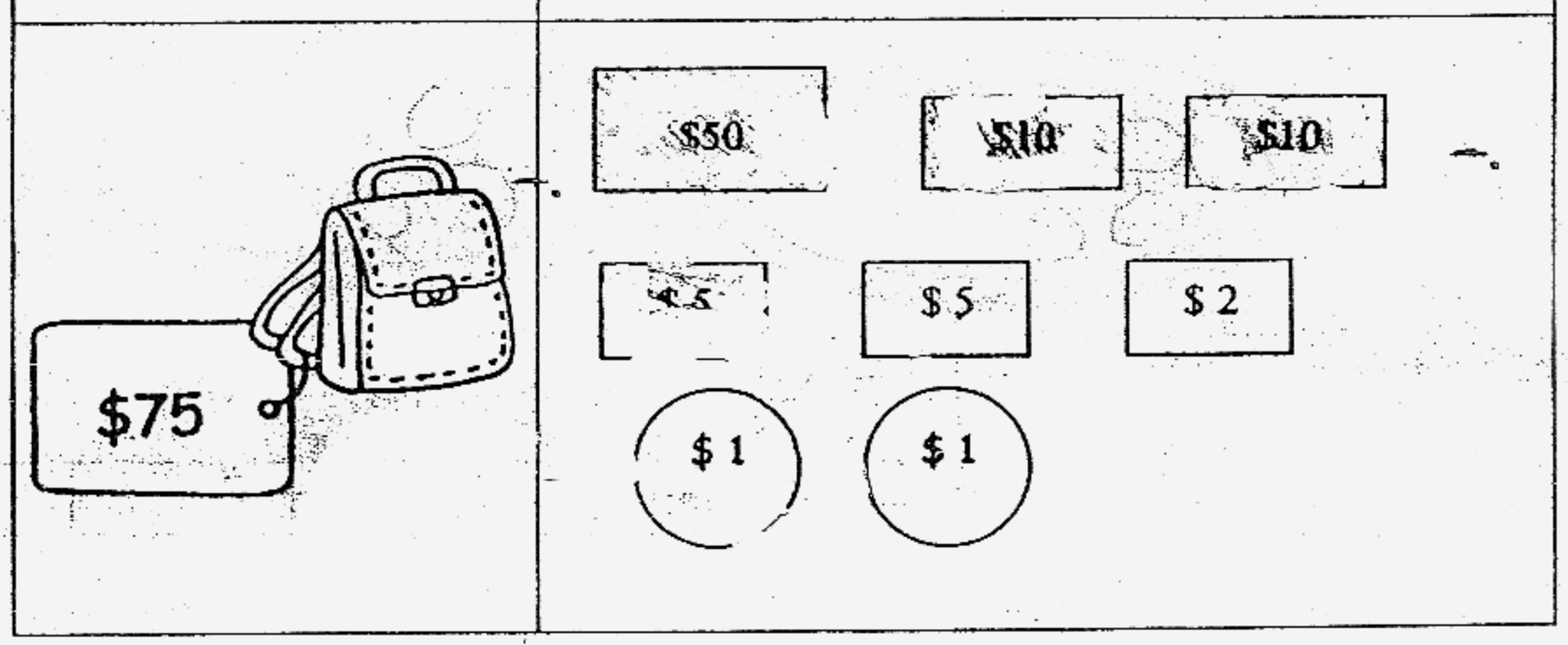

Write down the amount of money in each set of coins or notes.

40)

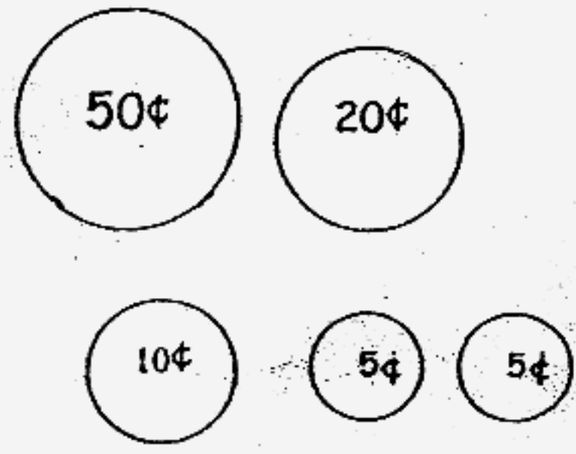

41)

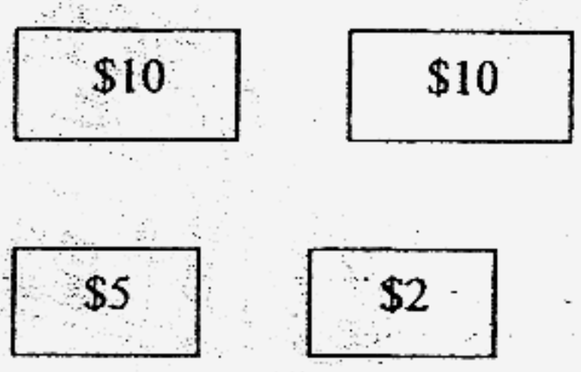

Work out how much change you will get for each of the following items.

42)

43)

Pay to cashier	Cost	Change
$ 1	45¢	
$ 10	$3	

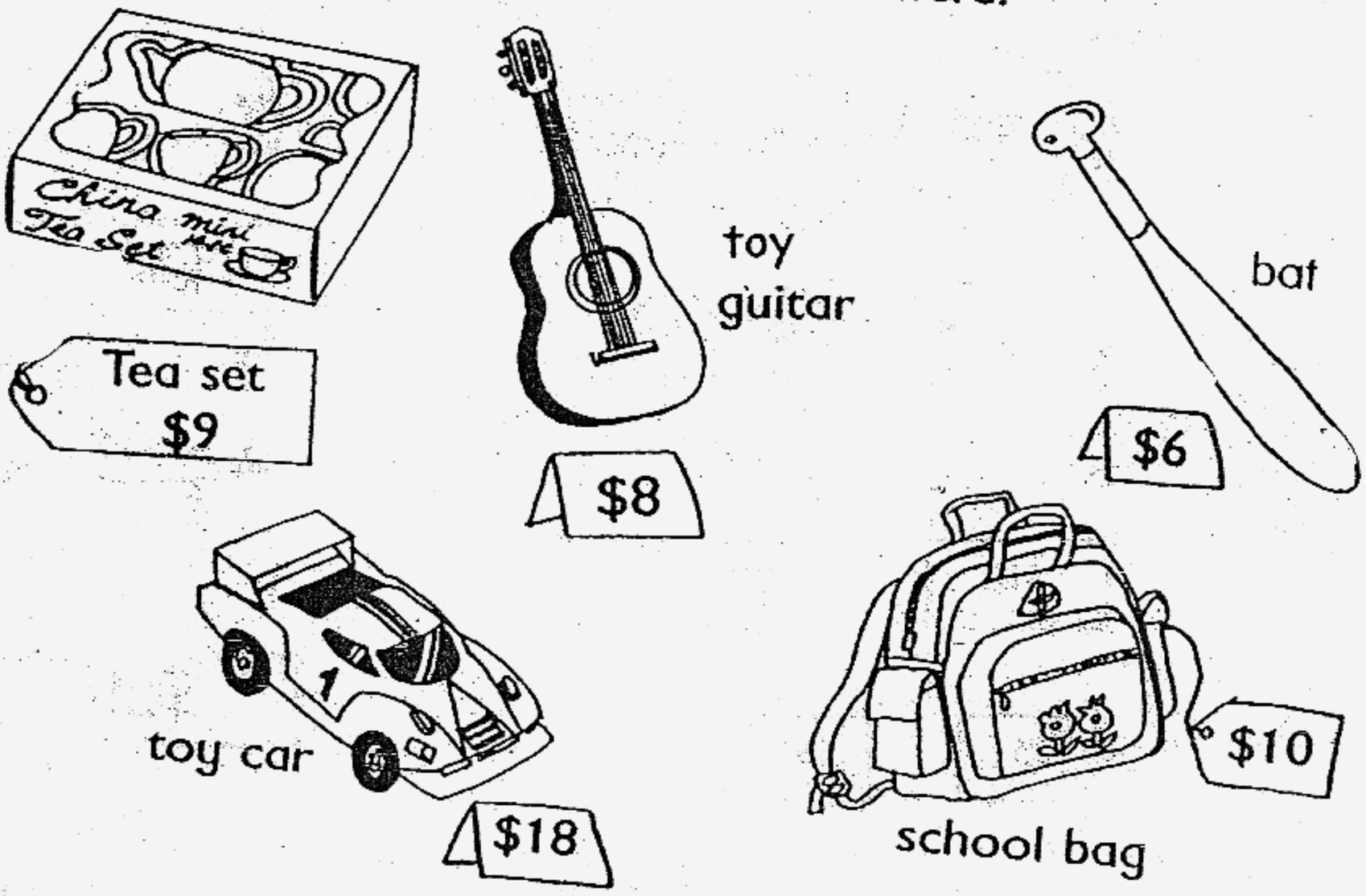

The following items are sold in Mr Lee's shop. Look at the pictures and fill in the boxes with the correct answers.

44) Jane spent $ 15 in Mr Lee's shop.

She bought a [ ] and a [ ]

45) Rahmat had $ 10. He wanted to buy the toy car.

He needed $ [ ] more.

46) Devi had $ 30. She bought a toy guitar and school bag.

She had $ [ ] left.

Section C (6 X 3 m)

Do the story sums. All working must be clearly shown.

47)

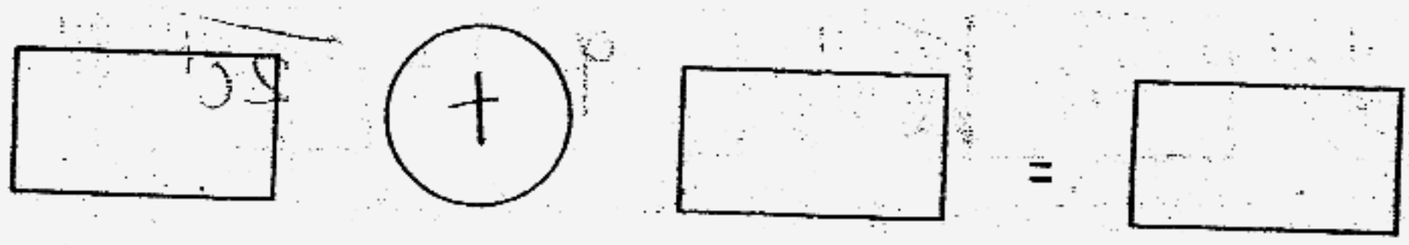

Wilson has 67 marbles.
He has 5 marbles fewer than Ahmad.
How many marbles does Ahmad have ?

Ahmad has _____ marbles.

48)

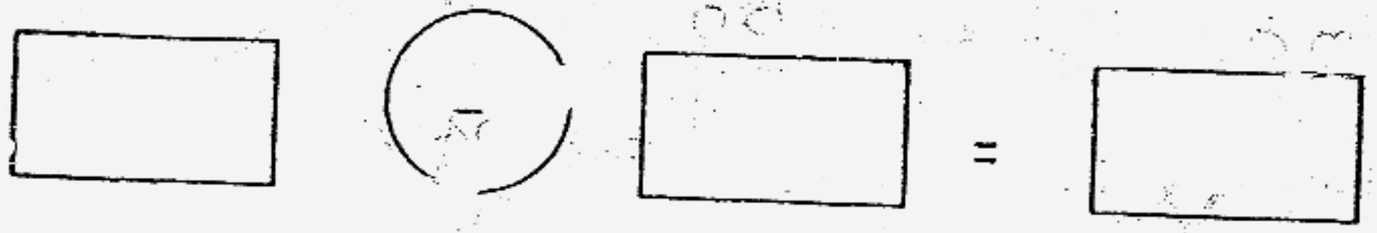

Siti has 70 stickers in an album.
She gives 18 stickers to her sister.
How many stickers does she have now ?

Siti has _____ stickers now.

49) There are 31 passengers on a bus.
At a bus stop, 20 passengers got off and 9 passengers got on the bus.
How many passengers are there on the bus now ?

☐ − ☐ + ☐ = ☐

There are _____ passengers on the bus now.

50)

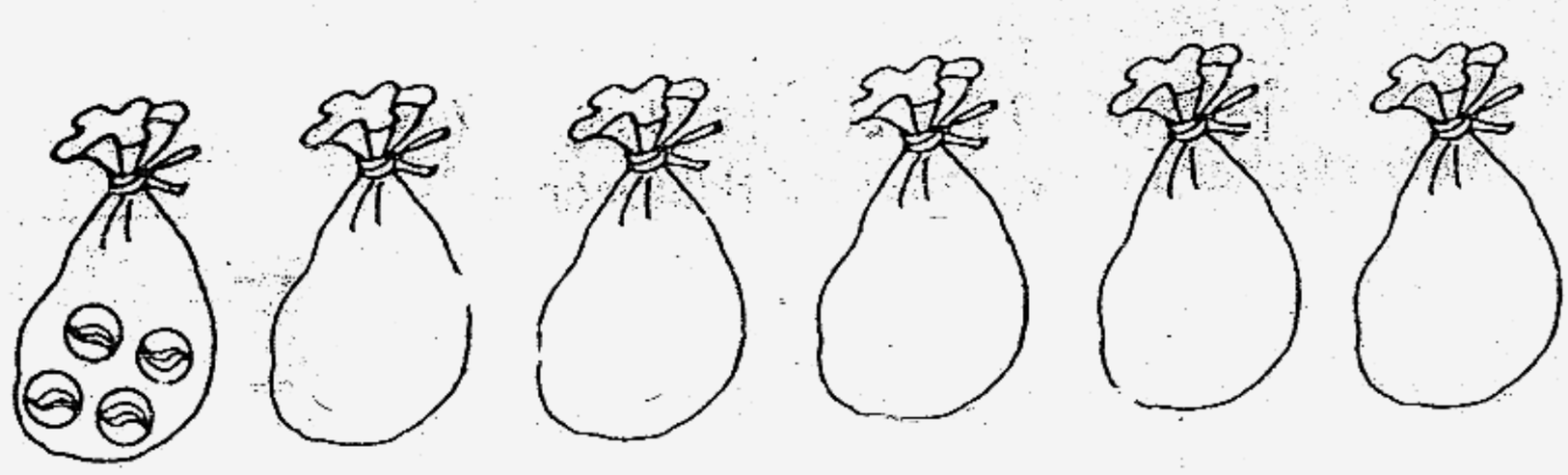

Betty puts 4 marbles in each bag.
How many marbles does she need to put in 6 bags ?

☐ ÷ ☐ = ☐

She needs to put _____ marbles in 6 bags.

51)

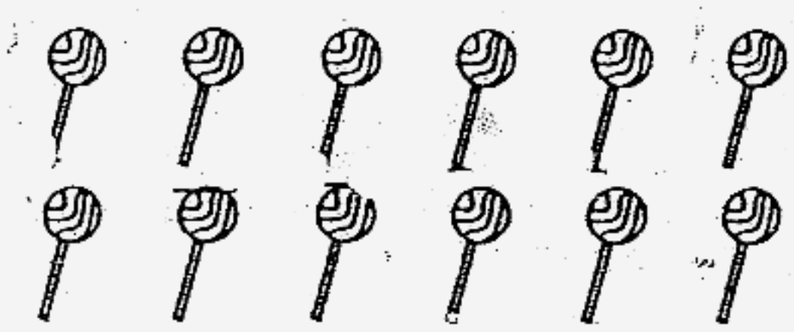

There were 12 lollipops in a box.
Jane ate 2 lollipops and shared the rest equally between her two brothers.
How many lollipops did each brother get ?
Circle the picture below to show the answer.

Each brother got _____ lollipops.

52)

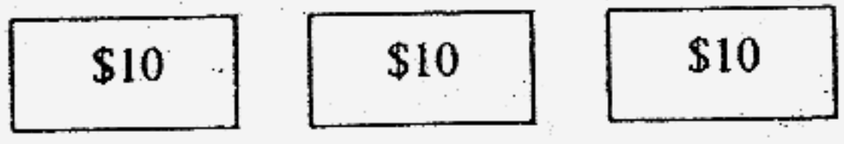

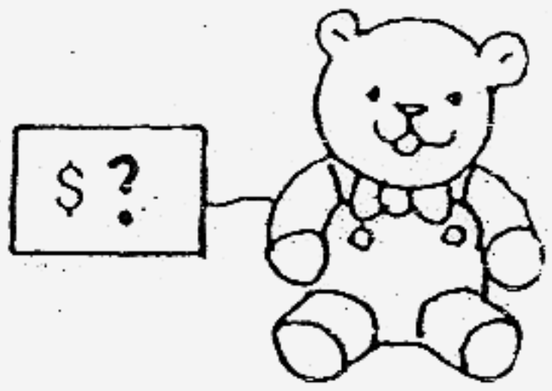

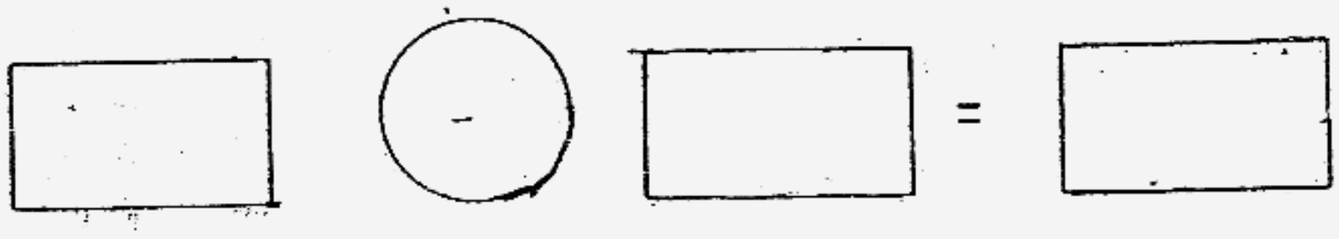

Jean had 3 ten-dollar notes.
After buying the bear, she had $7 left.
What was the cost of the bear ?

The bear cost _____.

M G S PRIMARY SCHOOL - PRIMARY 1 MATHEMATICS 2007
SEMESTRAL ASSESSMENT (2)

1. 28
2. 45
3. 64
4. fifty-five
5. ninety-two
6. one hundred
7. 59
8. 91
9. 32
10. 58
11. 14,23
12. 28,20
13. 15
14. 16
15. 44
16. 75
17. 55
18. 3
19. 5x4=5 fours
20. 4x6=24
21. a)C b)D
22. 14
23. a)5 b)2
24. 8
25. 15
26. apples, mangoes
27. pineapples
28. 4
29. bananas
30. 29

31) 11 o'clock
32) half past 4
33) 8 o'clock
34) half past 12
35) 32,18
36)

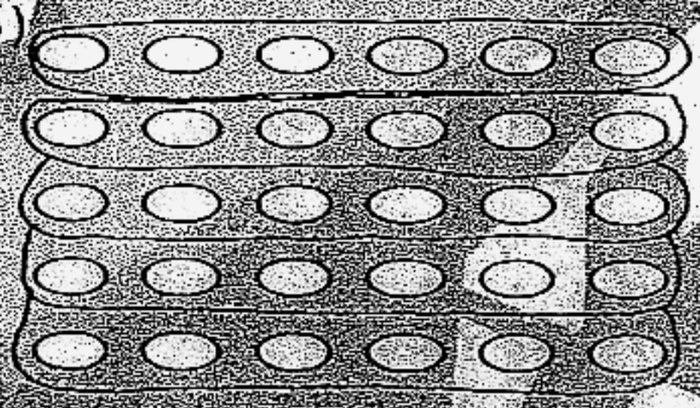

He would have 5 packets of cookies

37)

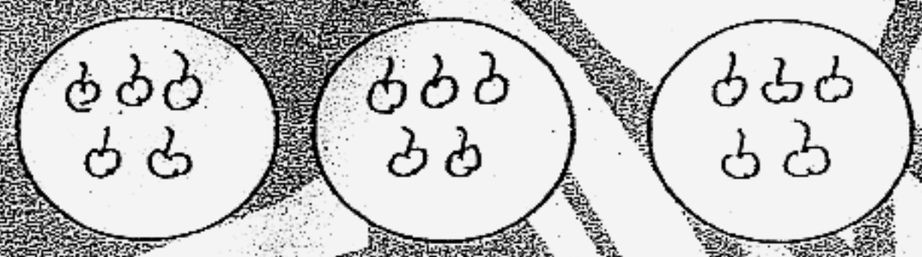

There are 6 apples on each plate.

38)

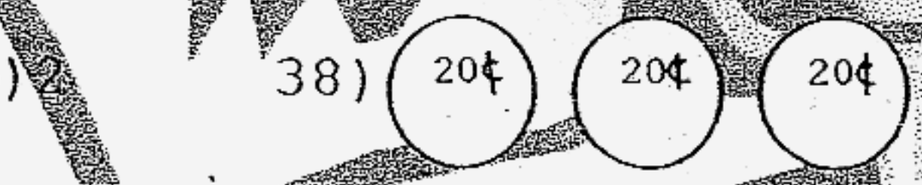

39)

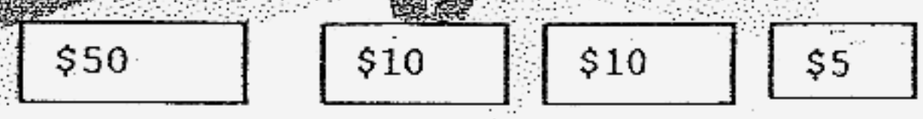

40) 90¢ 41) $27 42) 55¢

43) $7 44) Tea set, bat

45) $8 46) $12

47) 67+5=72
Ahmad has 72 marbles.

48) 70-18=52
Siti has 52 stickers now.

49) 31-20+9=20
There are 20 passengers on the bus now.

50) 6x4=24
She needs to put 24 marbles in 6 bags

51) § § § § § §
§ § § § § §

Each brother got 5 lollipops.

52) $30-$7=$23
The bear cost $23