KONG HWA SCHOOL
END-OF-YEAR EXAMINATION 2005
MATHEMATICS
PRIMARY ONE

Name: _____( ) Marks: /

Class: Pr 1 ( )

Date: 25 October 2005

Duration: 1 hr 30 min

Parent's Signature:

_____

Section A: (40 x 2 marks)

Do Questions 1 to 40 carefully.

1.

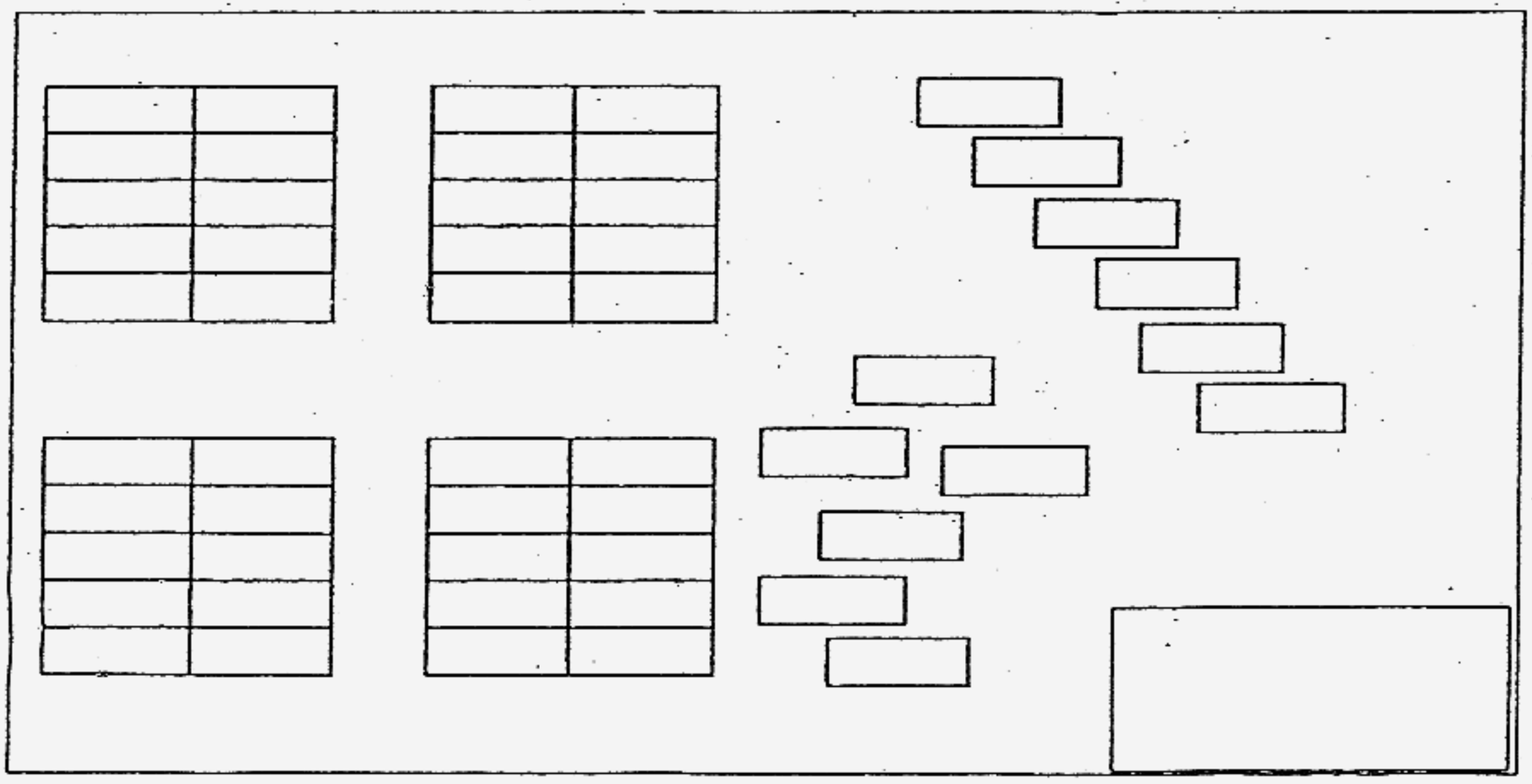

Count the bricks and write the number in **words** in the box.

www.misskoh.com

2.

95	23	50	48

[ ] is less than **5** tens but more than **45.**

---

3. Ring the **2** numbers that make up **37.**

13 22 16 15

4.

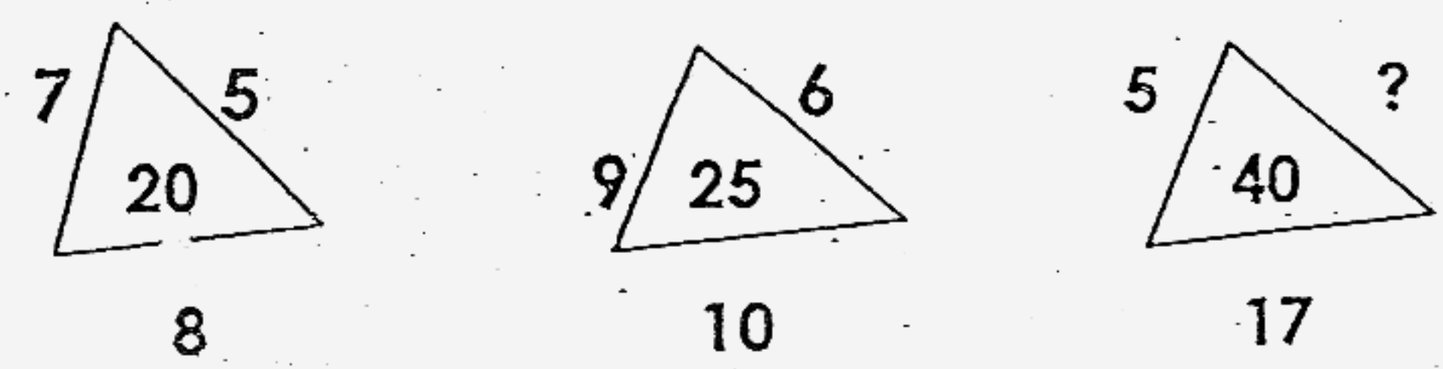

Fill in the box with the missing number for the last triangle.

The missing number is [ ].

---

5. 75 – 8 = 60 + [ ]

---

www.misskoh.com

6.

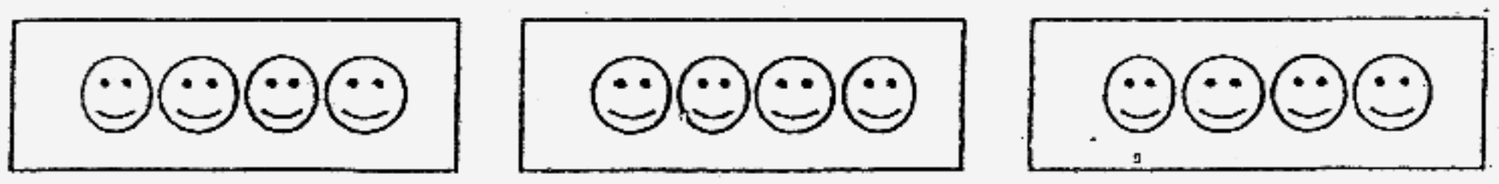

Look at the picture and fill in the correct answers.

a) There are ☐ groups of fours.

b) There are ☐ ☺ altogether.

7.

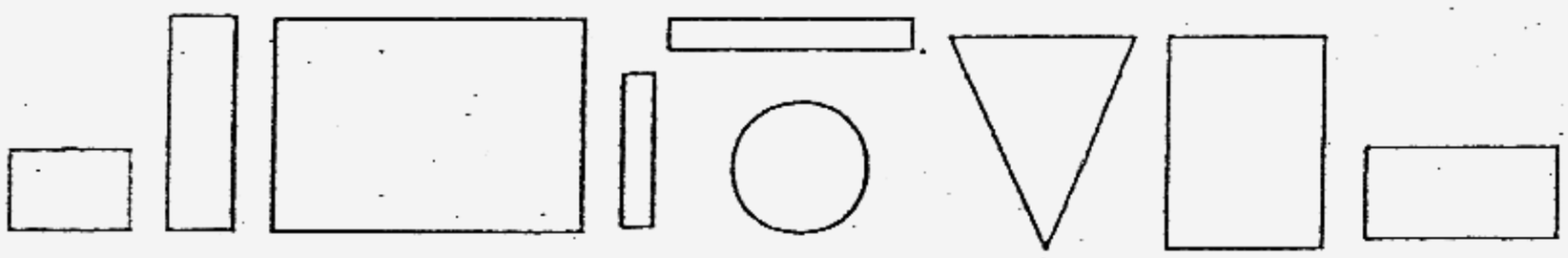

Study the figures carefully and count the number of rectangles.

There are ☐ rectangles.

8.

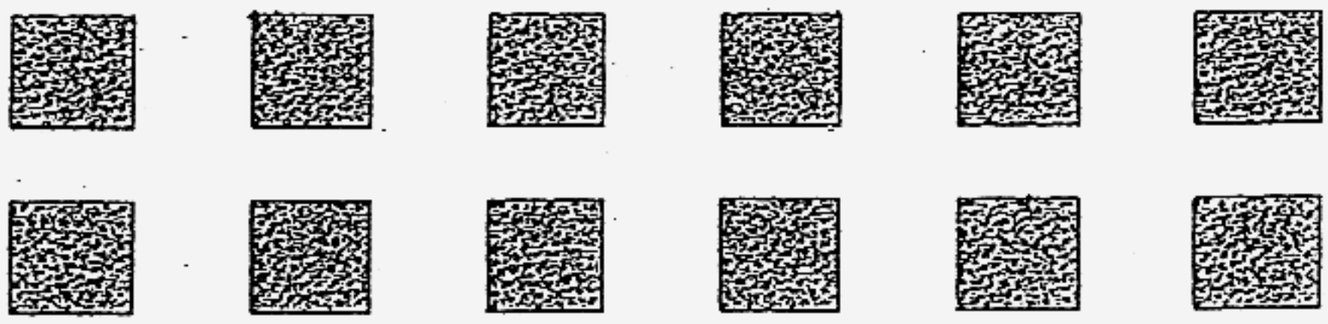

Ring the biscuits into 6 equal groups and fill in the box with the correct answer.

There are ☐ biscuits in each group.

---

www.misskoh.com

9. 5 + 5 + 5 is the same as ☐ x 5

10. Tick (✓) the one with the **smallest** value.

eighty ☐	4 threes ☐	7 tens 1 one ☐	1 less than 30 ☐

Fill in the boxes with the correct answers.

11. 63 – ☐ = 27

12. ☐ – 28 = 72

13. ☐ + 43 + 17 = 85

14.

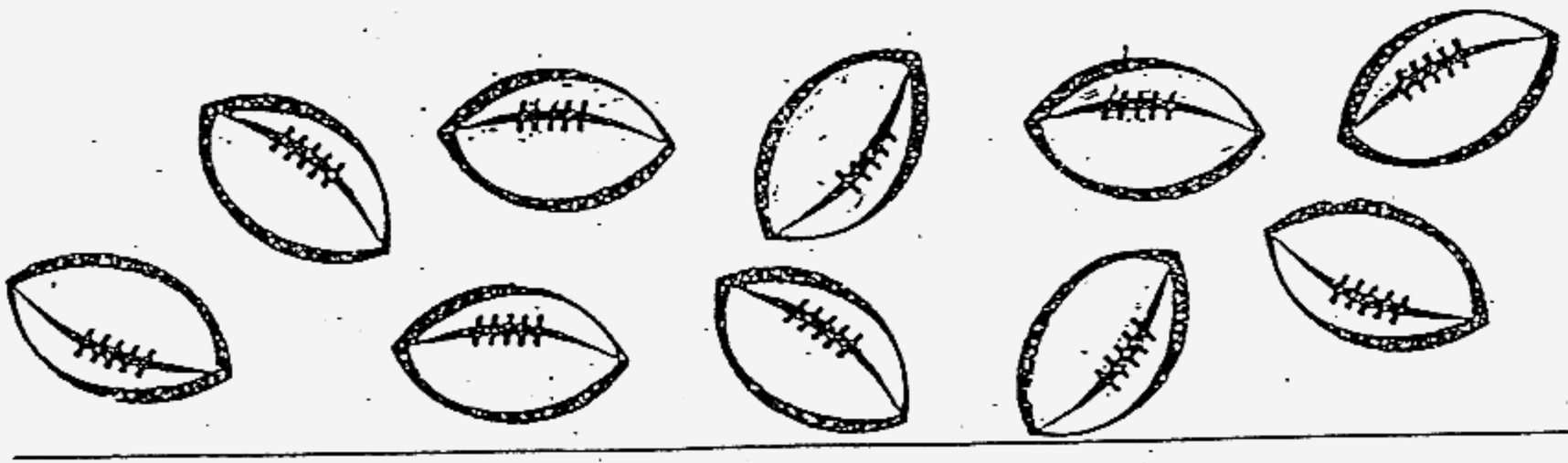

Julie has 10 balls. Some are red and some are blue. She has 2 more red balls than blue balls. Colour the number of red and blue balls she has.

www.misskoh.com

15.

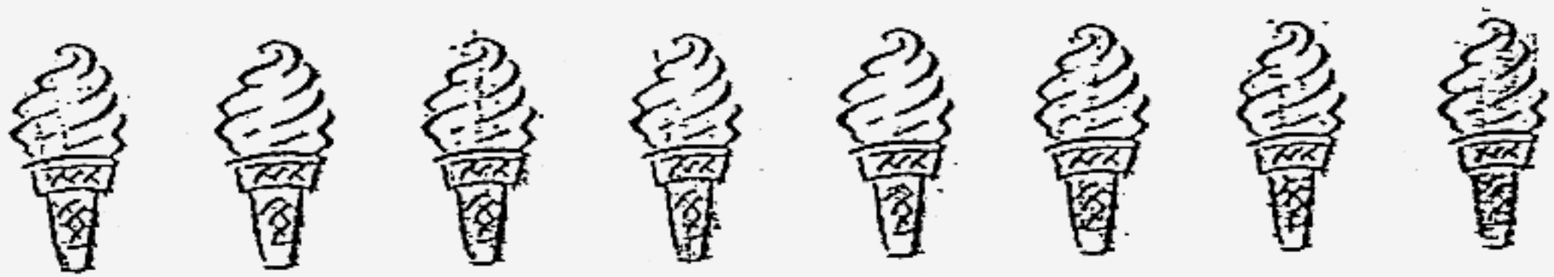

Colour all the ice-cream between the 4th and the 7th ice-cream.

4th

16. Fill in the missing numbers.

a) 75 , 80 , ____ , 90 , 95 , ____ , 105

b) 30 , 31 , ____ , 36 , ____ , 45 , 51

17.

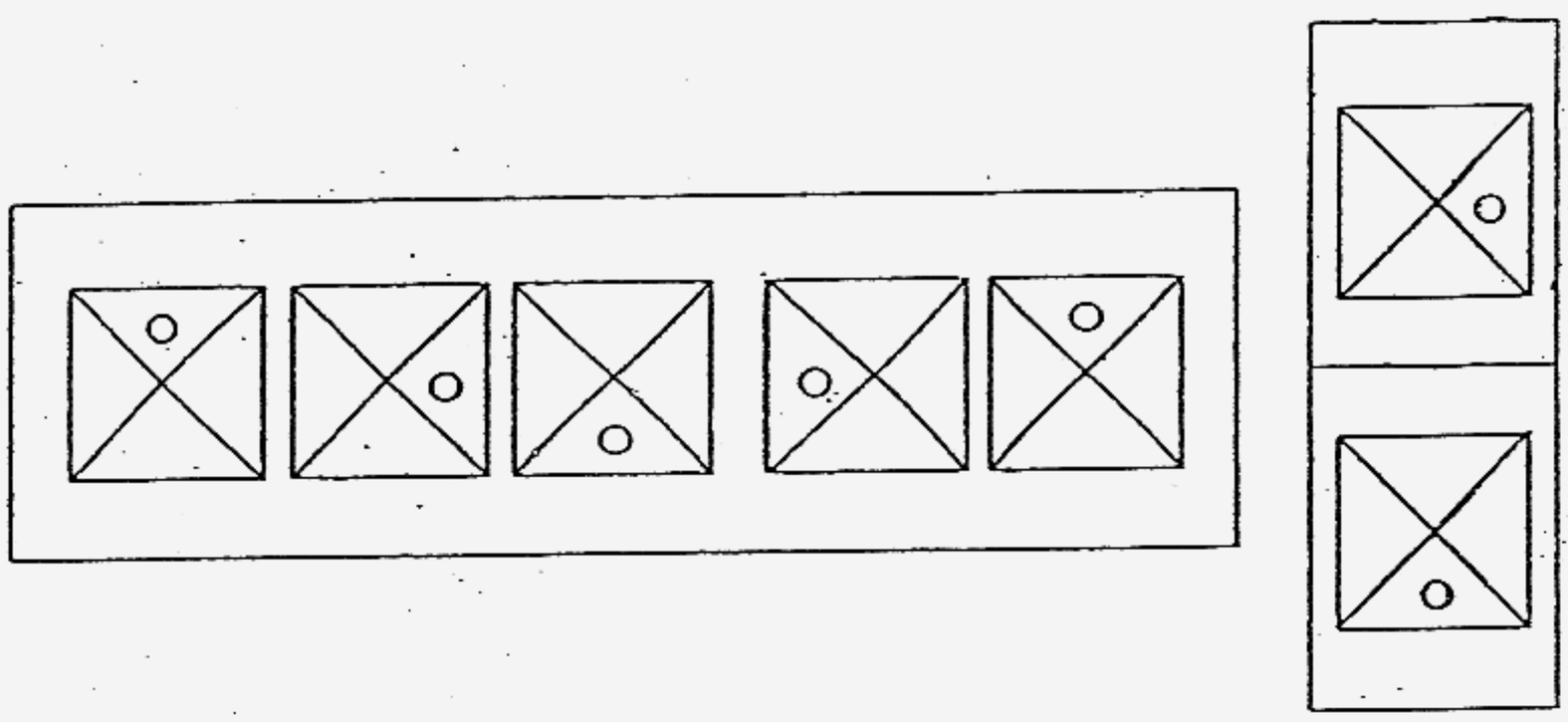

Study the pattern and ring the shape which comes next.

18. Draw ☆ to show 6 groups of 3.

www.misskoh.com

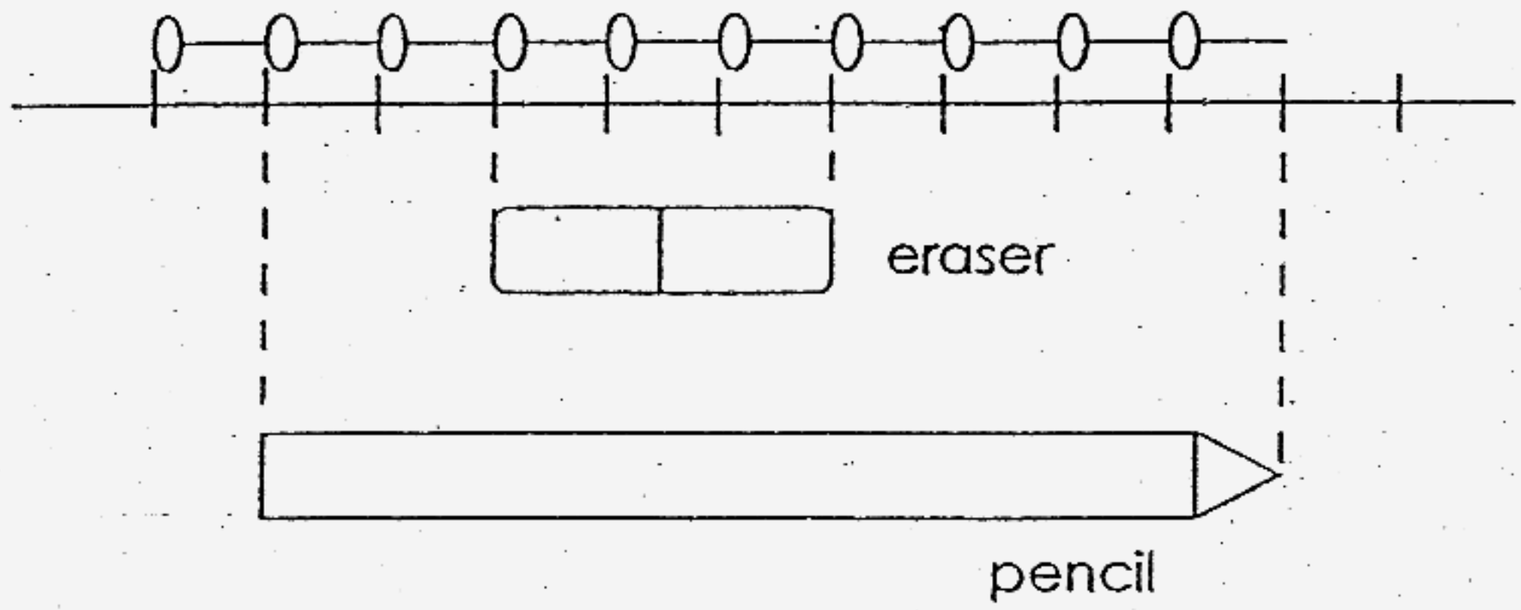

Look at the diagram carefully and answer Questions 19 and 20.

Use 0— as 1 unit.

19a) The eraser is ☐ units long.

b) The eraser is ☐ units shorter than the pencil.

20. ☐ erasers are as long as one pencil.

21.

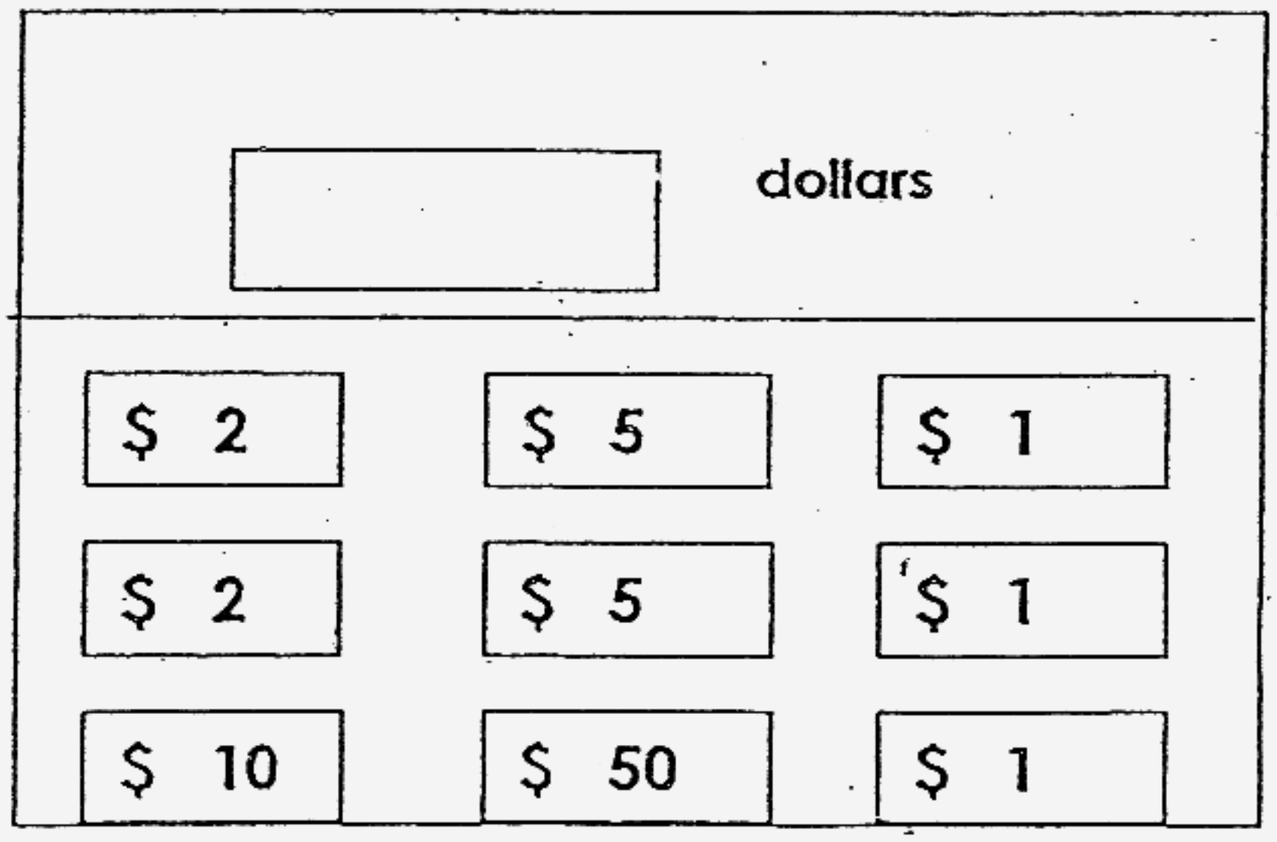

Count and write the correct amount of money in the box.

---

www.misskoh.com

22. Tim bought 8 books. Each book cost 2 dollars.
How much did he pay for the books altogether?

He paid $ [ ] for the books altogether.

23.

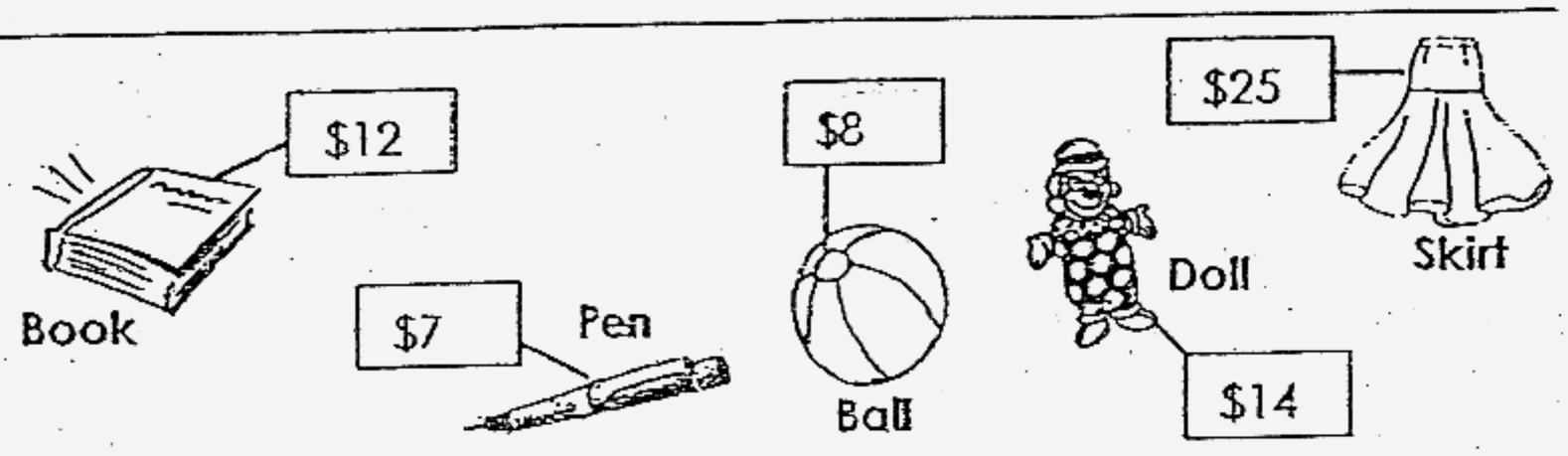

Sue spent $40 on 3 items.

Which items did she buy?

She bought [ ] [ ] and [ ]

24.

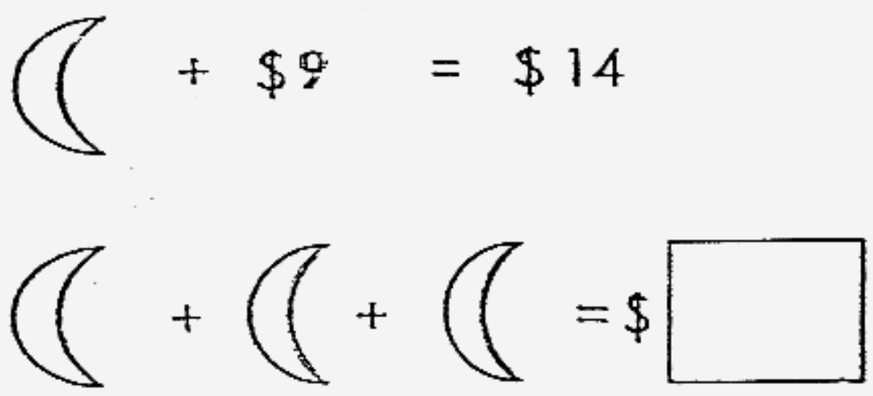

Write the correct answer in the box.

25.

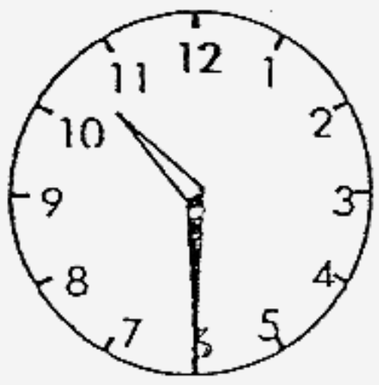

Mei reaches school at [ ]

for her English remedial lessons.

---

www.misskoh.com

26.

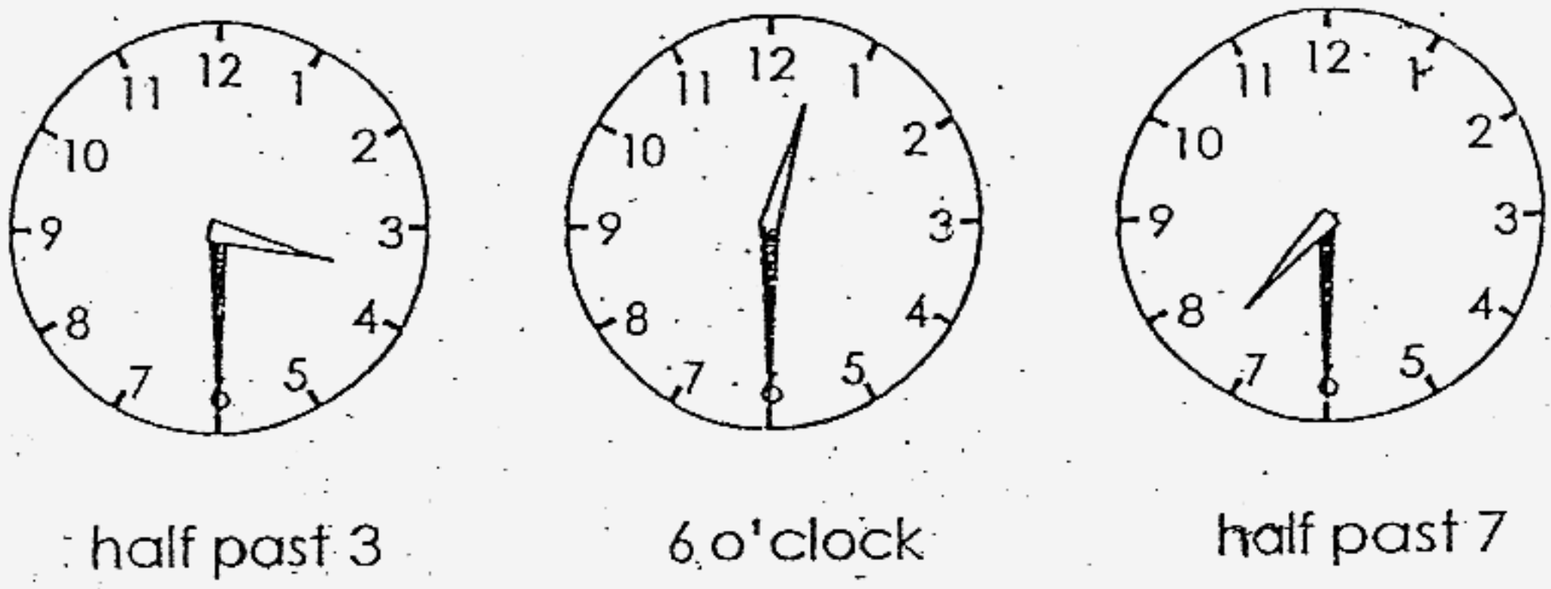

Ring the clock that shows the **Incorrect** time.

27.

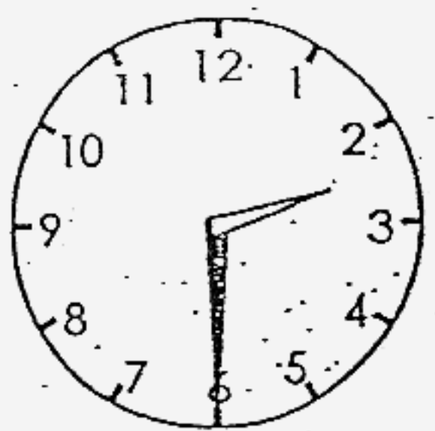

Mother goes shopping at [ ].

28. Tom usually goes to school at [ ]. It is noon.

29.

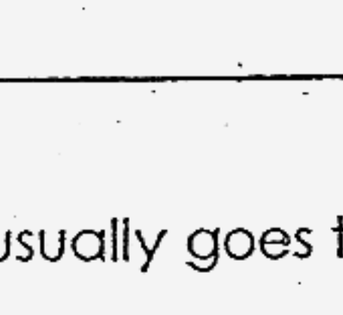

Suling uses 4 petals to form one flower.

She uses [ ] petals to form 4 separate flowers.

www.misskoh.com

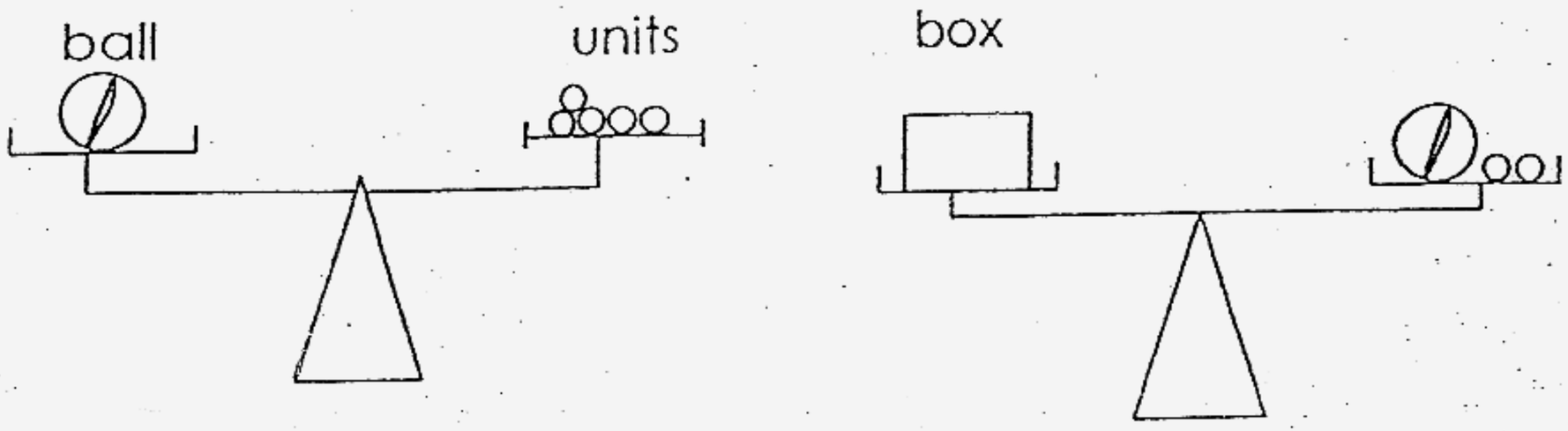

Look at the pictures and answer Questions 30 to 32.

Use o as 1 unit.

30. The mass of the ball is ☐ units.

31. The mass of box is ☐ units more than the ball.

32. The mass of 3 boxes is ☐ units.

---

33. Joe bought a can of fruit juice with a one - dollar coin.

He received 20 cents change.

The can of fruit juice cost ☐ cents.

34.

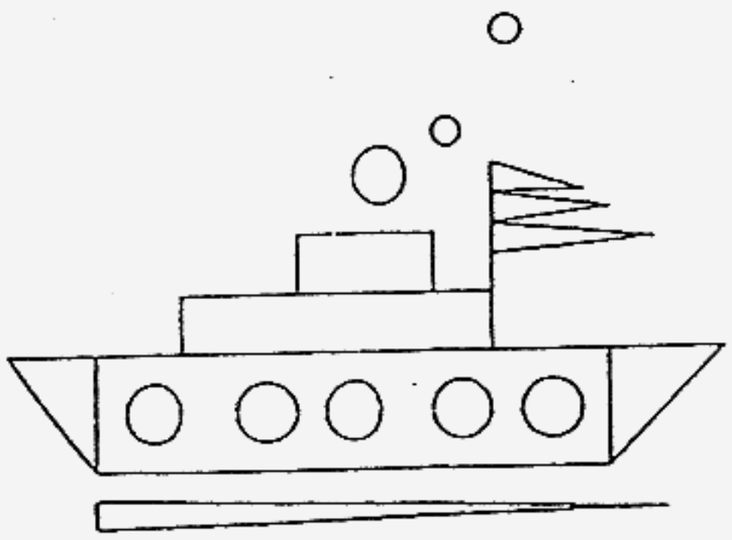

This figure is made up of ☐ triangles and ☐ circles.

---

www.misskoh.com

35. Cross out the third can from the left.

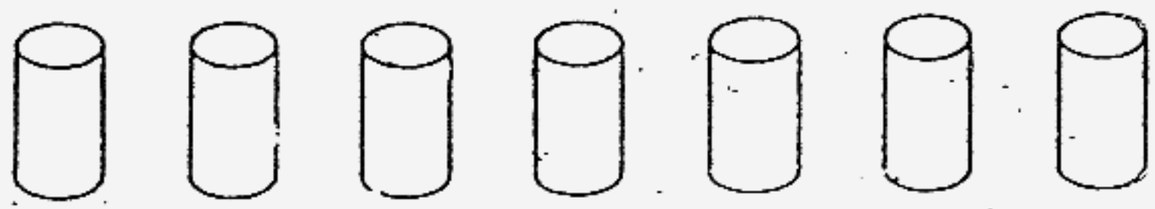

Study the graph below and answer Questions 36 to 40.

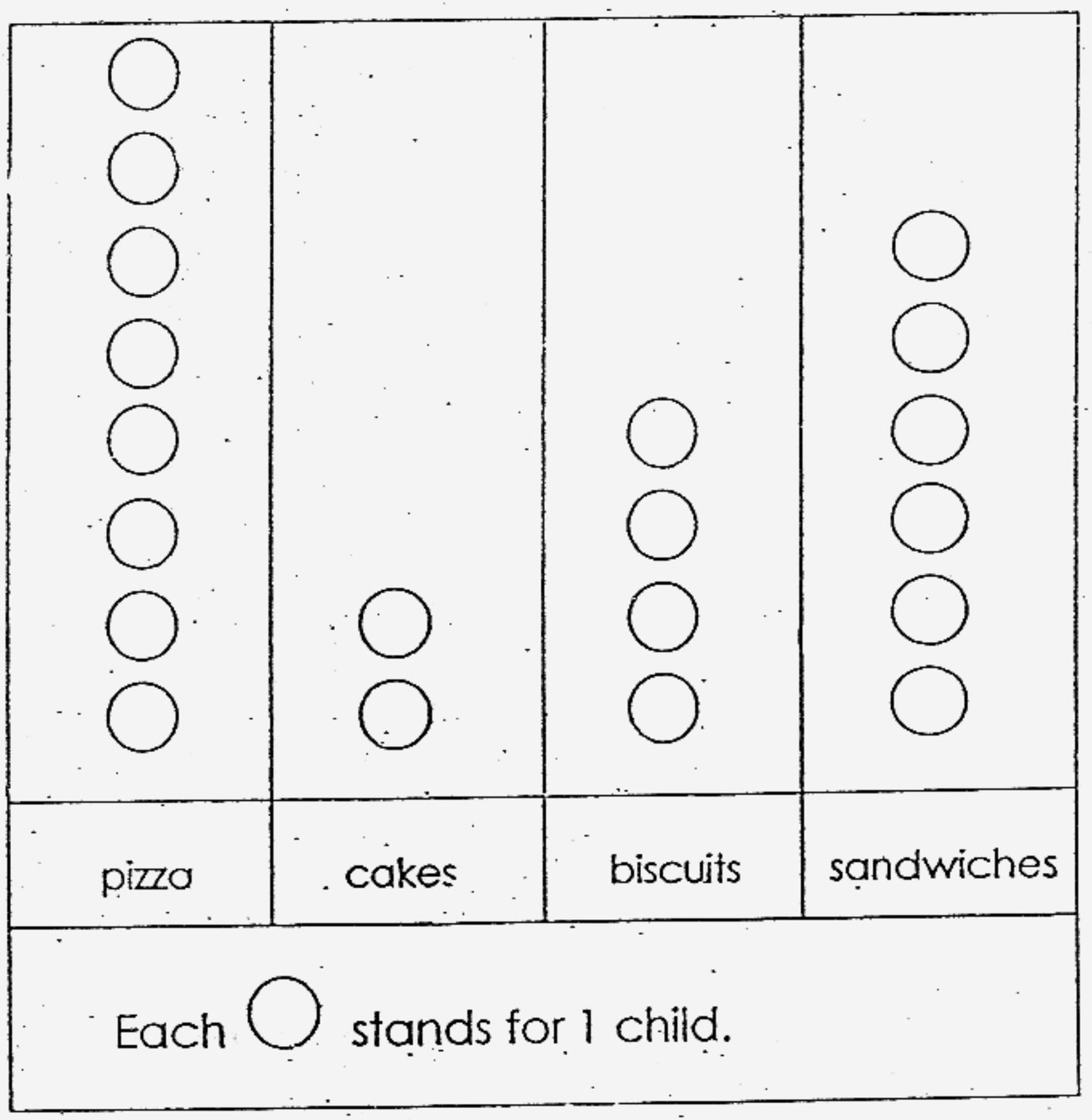

36. The most popular snacks is ☐

37. ☐ more children like pizza than biscuits.

38. Two fewer children like cakes than ☐ .

39. The total number of children who like cakes and biscuits is the same as the number of children who like ☐ .

40. ☐ children like to eat the four snacks altogether.

www.misskoh.com

Section B: (5 x 4 marks)

Do these sums carefully. Show your working clearly.

41. Tom puts 8 toys in a box.
How many toys are there in 5 boxes?

□ ○ □ = □

There are _____ toys in 5 boxes.

---

42. Dan has 70 stickers in an album.
He gives away 18 stickers to his brother.
How many stickers does he have now?

□ ○ □ = □

He has _____ stickers now.

---

43. In a class, there are 6 groups of children.
If there are 5 children in each group, how many children are there altogether?

□ ○ □ = □

There are _____ children altogether.

---

www.misskoh.com

44. John has 43 stamps.
He has 17 fewer stamps than his brother.
How many stamps does his brother have?

□ ○ □ = □

His brother has _____ stamps.

45.

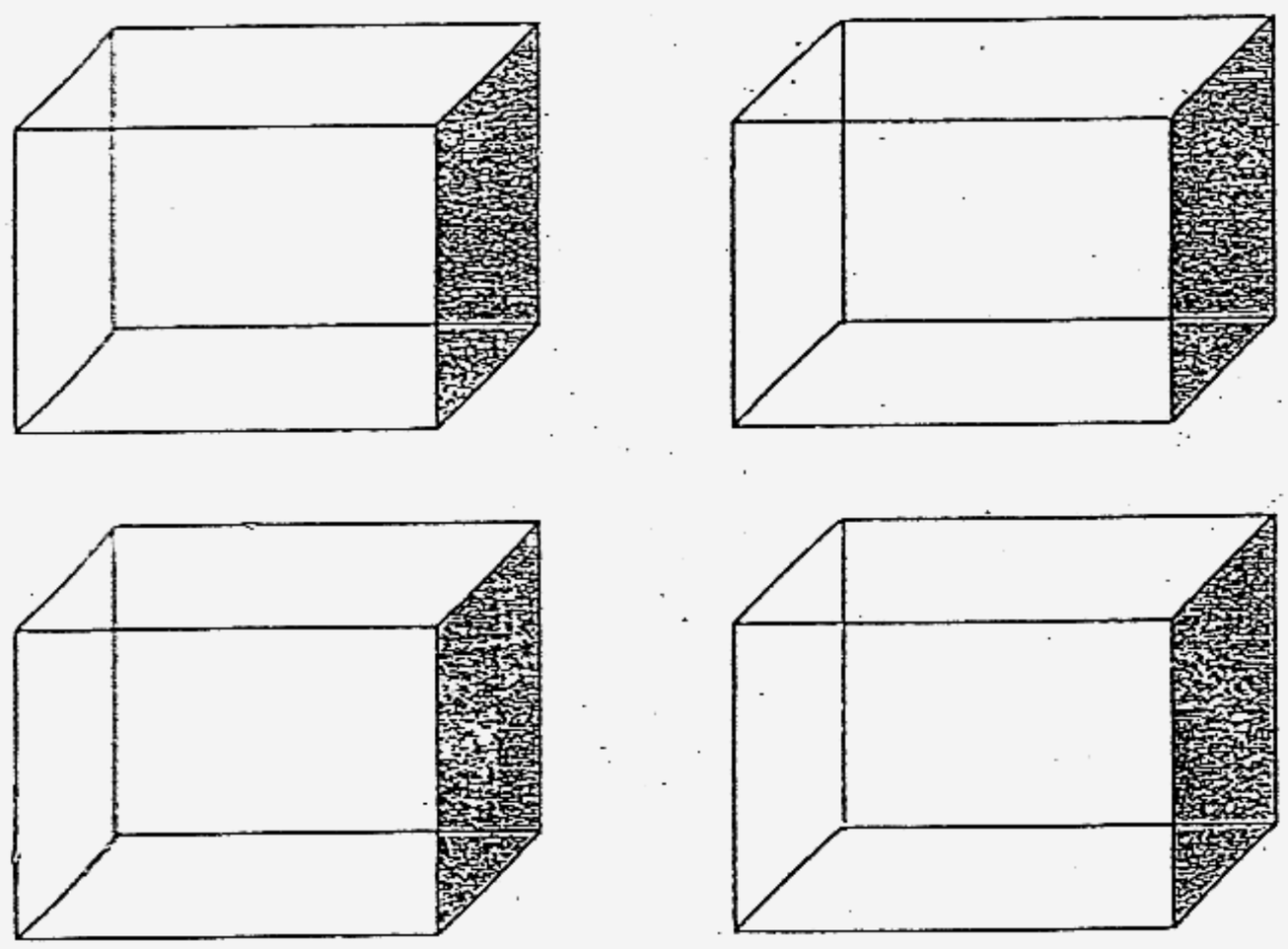

Willy has 24 marbles (⌀) in these boxes.
He puts the same number of marbles in each box.
Draw the correct number of marbles in each box.
Then fill in the blank with the correct answer.

Willy has _____ marbles in each box.

End of Paper
Please remember to check your answers.

www.misskoh.com

Answer Sheets

1)fifty-two 2)48 3)22 & 15 4)18 5)7.

6)a.3 b.12 7)7 8)2 9)3

10)4 threes 11)36 12)100 13)25 14)6 red 4 blue

15)

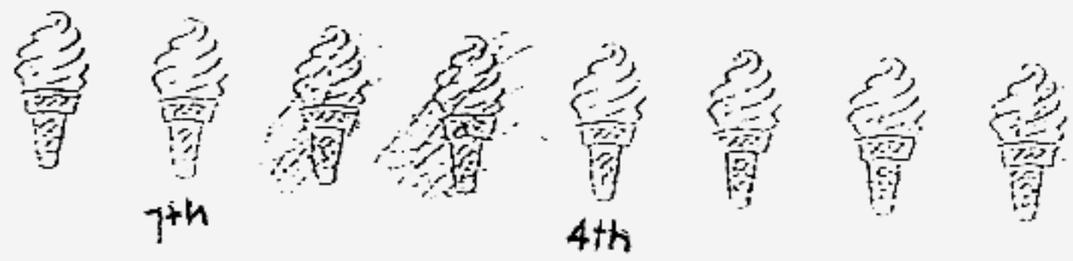

16)a.75,80,85,90,95,100,105 b.30,31,33,36,40,45,51

17)

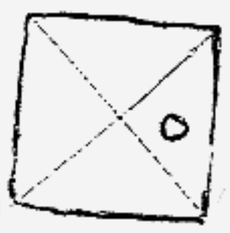

18)

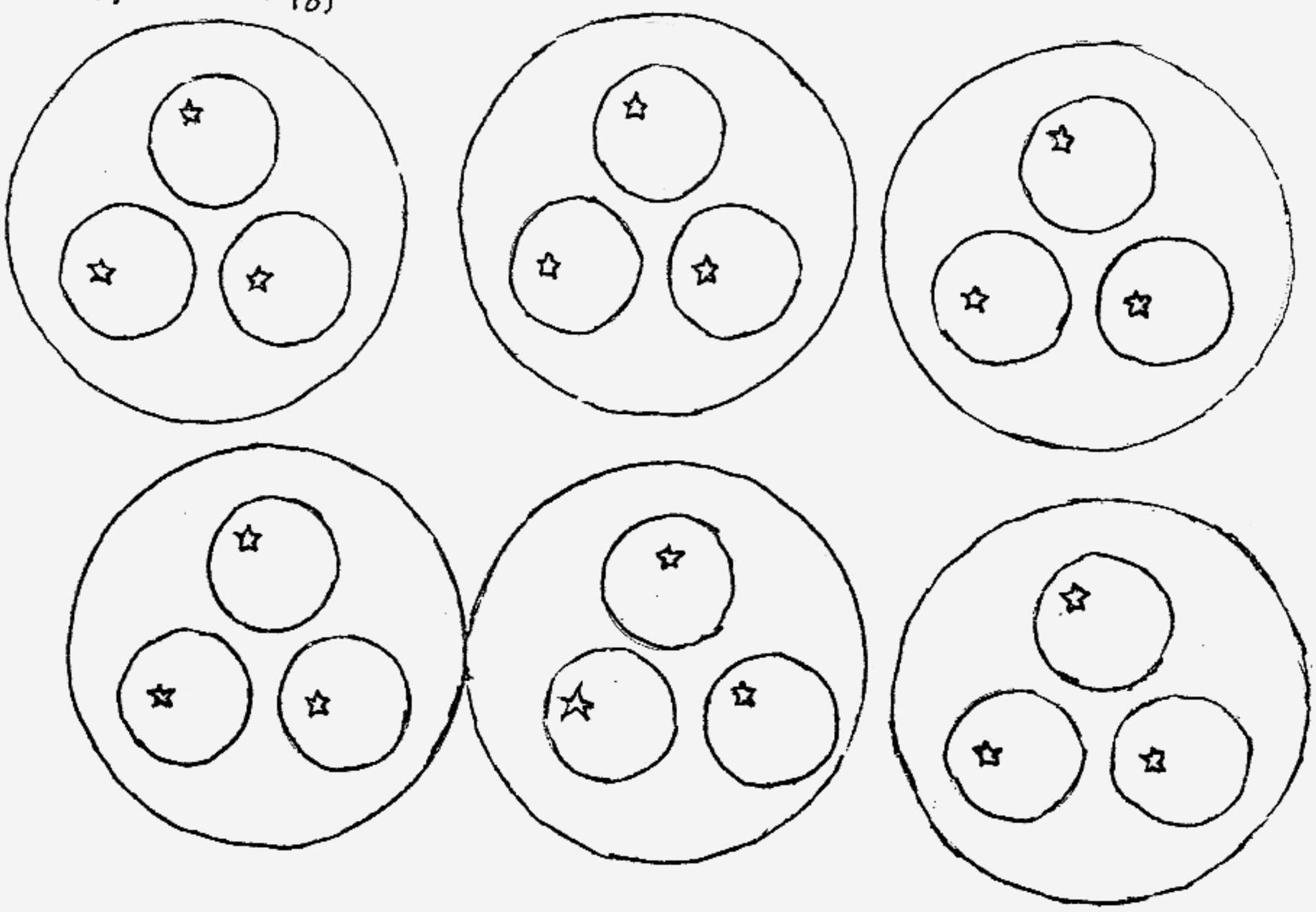

www.misskoh.com

Answer Sheets

19)a.3 b.6 20)3 21)77 22)$16

23)pen, ball and skirt 24)$15 25)half past 10

26)6 o'clock 27)half past 2 28)12 o'clock

29)16 30)5 31)2 32)21

33)80 cents 34)6 triangles and 8 circles

35)

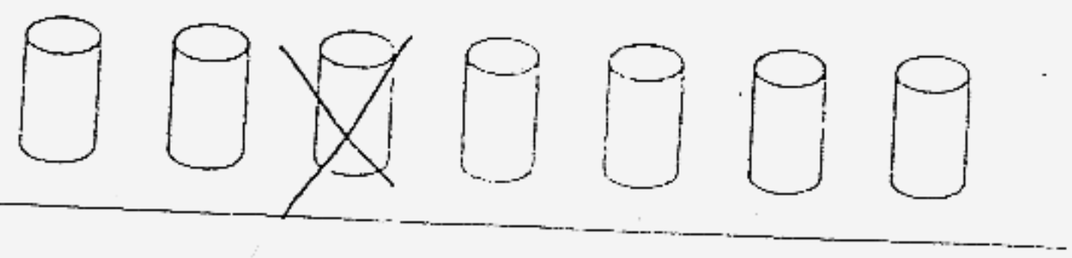

36)pizza 37)4 38)biscuits 39)sandwiches

40)20 41)8 x 5 =40 42)70-18=52

43)6 x 5=30 44)43+17=60

45)

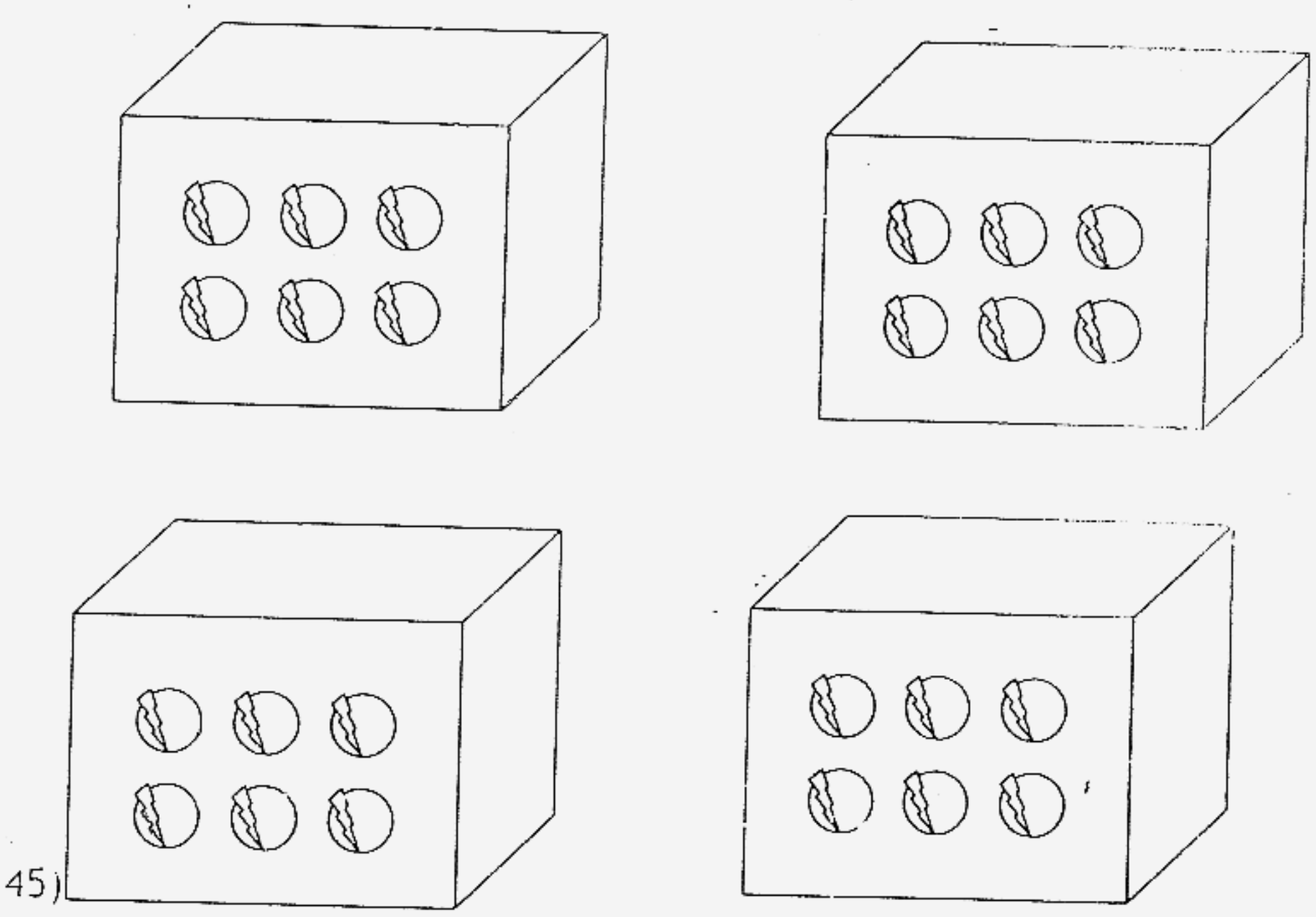

Willy has 6 marbles in each box.

www.misskoh.com