STAR ZEST HOME TUITION TEL 63845607

Star Zest Home Tuition Tel 63845607

Digitally signed by Star Zest Home Tuition Tel 63845607
DN: cn=Star Zest Home Tuition Tel 63845607, o=Star Zest Home Tuition Tel 63845607, ou=Star Zest Home Tuition Tel 63845607, email=info@starzesthometuition.com.sg, c=SG
Location: Serangoon
Date: 2008.06.12 18:13:02 +08'00'

CHIJ OUR LADY QUEEN OF PEACE

SEMESTRAL ASSESSMENT 2
2007

PRIMARY 1
MATHEMATICS

/100

Name : _____ ( )

Class : Primary 1 _____

Date: _____

Total number of Questions : 45
Total time : 1h 15min

Parent's Signature : _____

DO NOT OPEN THIS BOOKLET UNTIL YOU ARE TOLD TO DO SO.
FOLLOW ALL INSTRUCTIONS CAREFULLY.
ANSWER ALL QUESTIONS.

STAR ZEST HOME TUITION TEL 63845607

PART 1 : (10 X 2 marks)

For questions 1 to 10, choose the correct answer and write its number (1, 2, 3 or 4) in the bracket provided.

1.

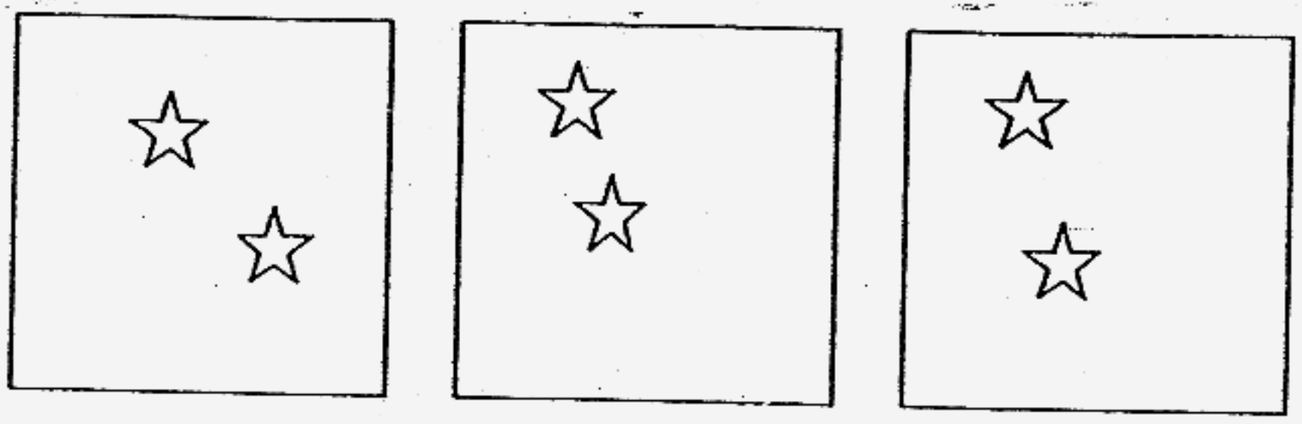

This picture shows _____.

(1) 3 threes
(2) 2 groups of 3
(3) 2 + 2 + 2 + 2
(4) 3 × 2

( )

2.

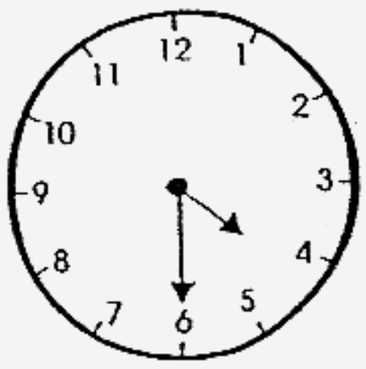

What time does the clock below show?

(1) 4 o'clock
(2) 5 o'clock
(3) half past 4
(4) half past 5

( )

3. Lyn has the amount of money shown below. She will not be able to buy the _____.

Lyn's money

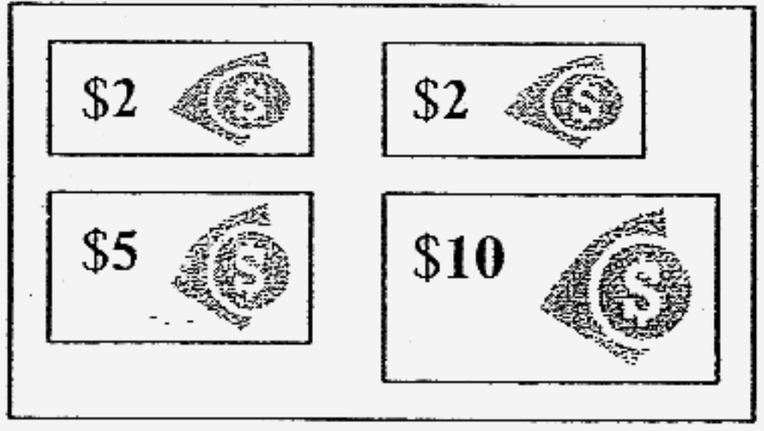

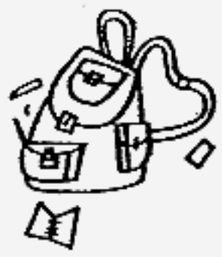

School bag $20

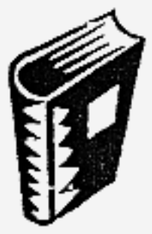

Book $19

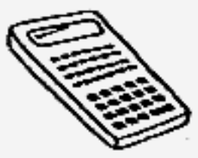

Calculator $18

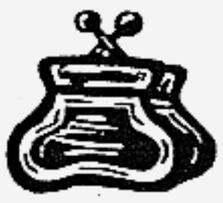

Purse $7

(1) school bag
(2) book
(3) calculator
(4) purse ( )

4. There are 2 thumbs on each pair of hands. How many thumbs do 8 children have altogether?

(1) 32
(2) 16
(3) 8
(4) 4 ( )

STAR ZEST HOME TUITION TEL 63845607

5. Jenny bought a sweet and a balloon. How much did she spend altogether?

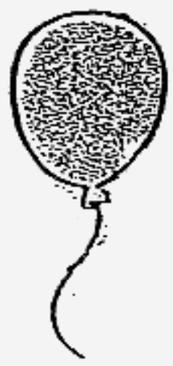

65 ¢

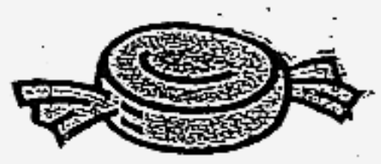

35 ¢

(1) $1
(2) 95¢
(3) 90¢
(4) $100

( )

6. Add 7 to 6. The answer is 1 ten _____ ones.

(1) 13
(2) 6
(3) 3
(4) 17

( )

STAR ZEST HOME TUITION TEL 63845607

7.

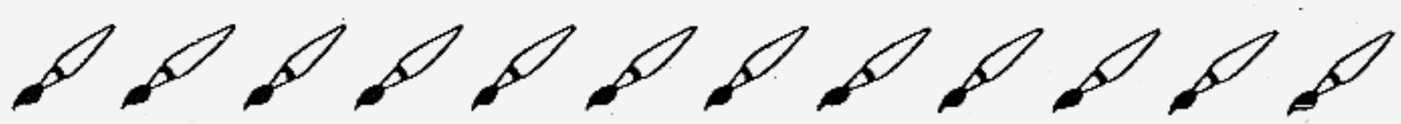

There are 12 brushes. There are 2 girls and 1 boy.
Share them equally among the children.
How many brushes does each child get?

(1) 15
(2) 12
(3) 6
(4) 4 ( )

8. Which set of coins has the largest value?

(1)
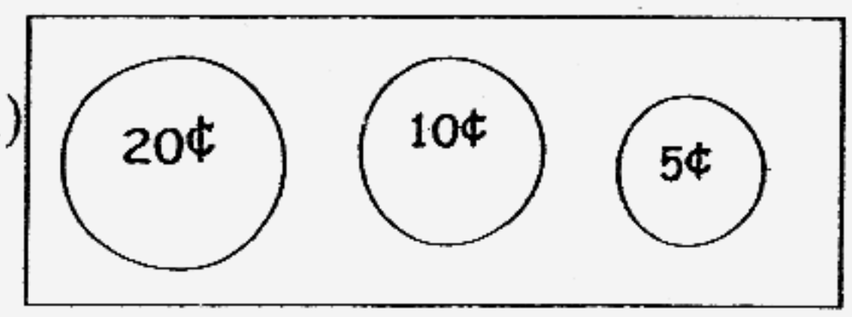

(2)
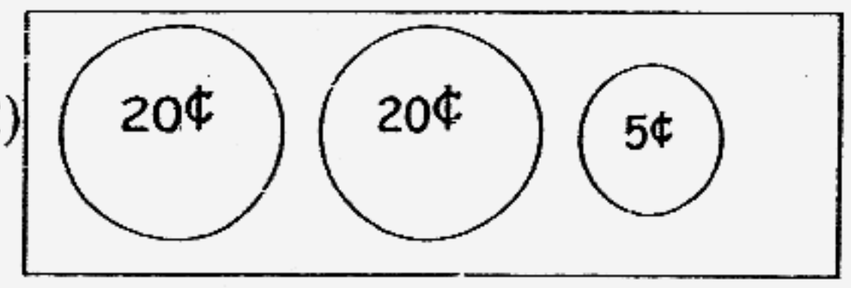

(3)
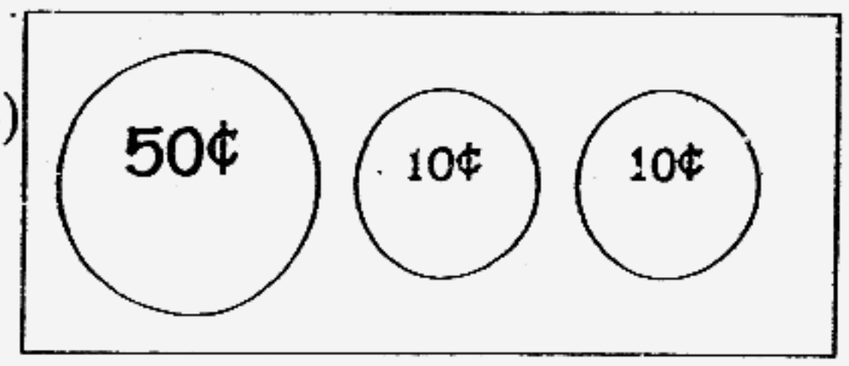

(4)
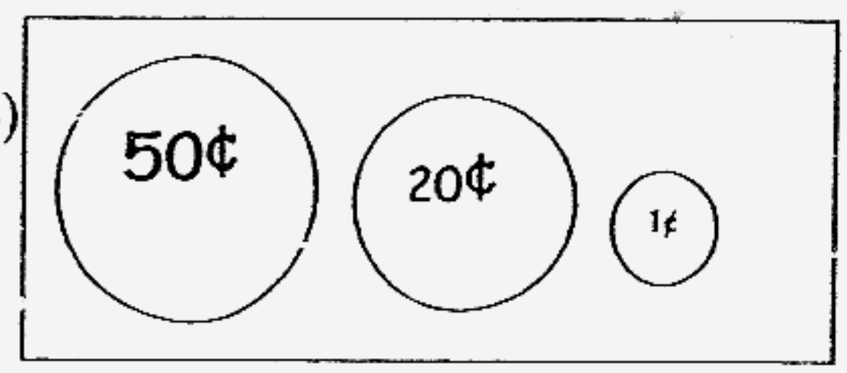

( )

STAR ZEST HOME TUITION TEL 63845607

9. The sum of two numbers is 14. If one of the numbers is 6, what is the other number?

(1) 7
(2) 8
(3) 10
(4) 20 ( )

10. Look at the pictures below. Which of the following shows the correct order of Tim's activities?

(a)

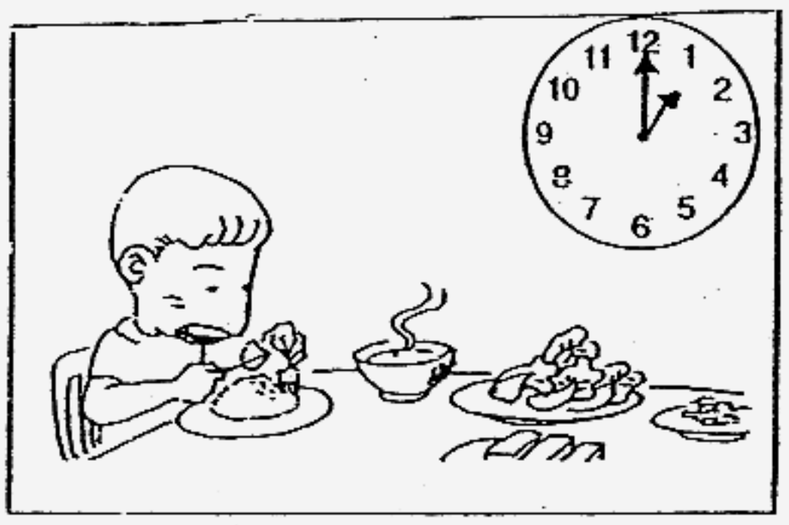

(b)

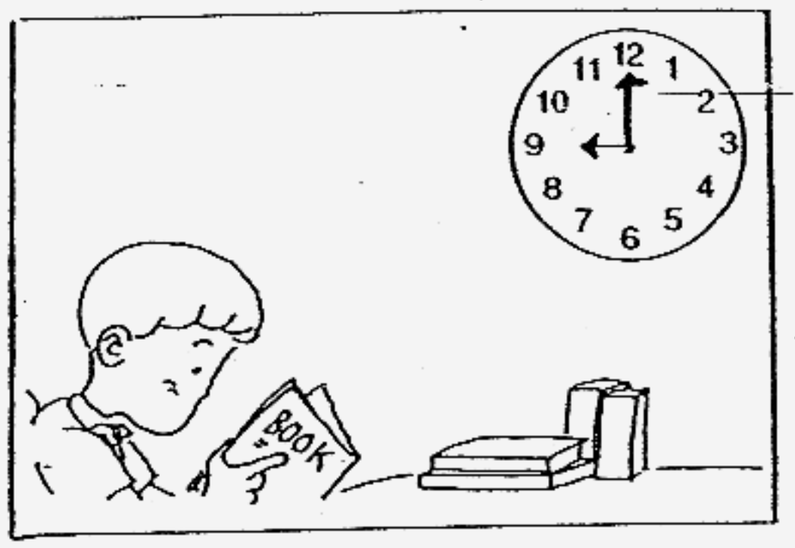

(c)

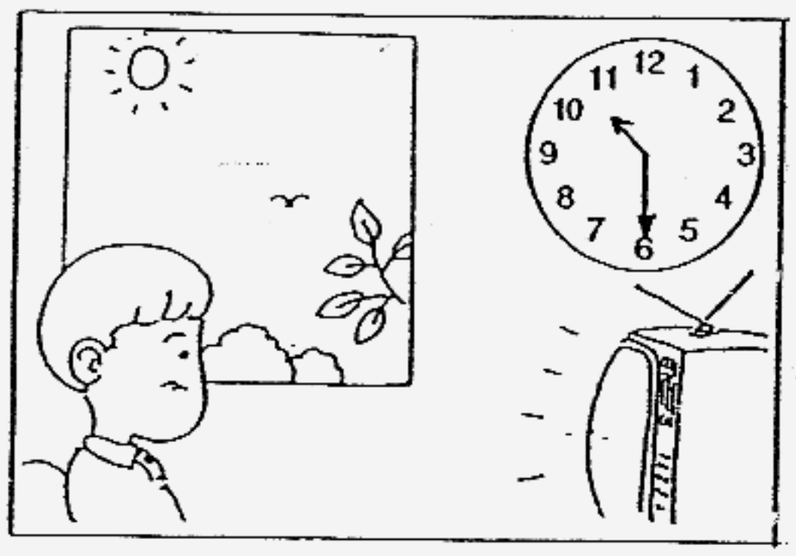

(d)

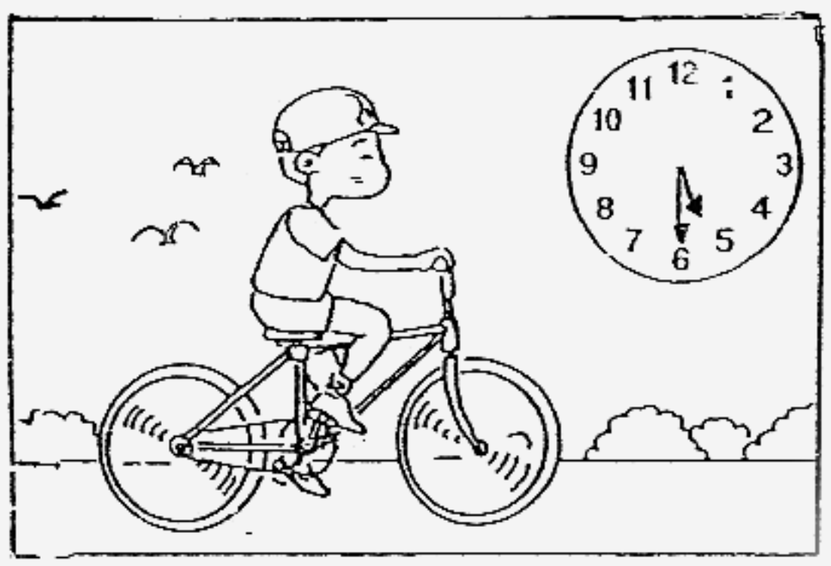

(1) c, a, d, b
(2) c, d, a, b
(3) c, a, b, d
(4) c, b, a, d ( )

STAR ZEST HOME TUITION TEL 63845607

STAR ZEST HOME TUITION TEL 63845607

Write your answers on the blanks provided.

11. What is 18 − 4? Write your answer in words.

_____

12. 3 + 10 = 19 − $\boxed{?}$

_____

13.

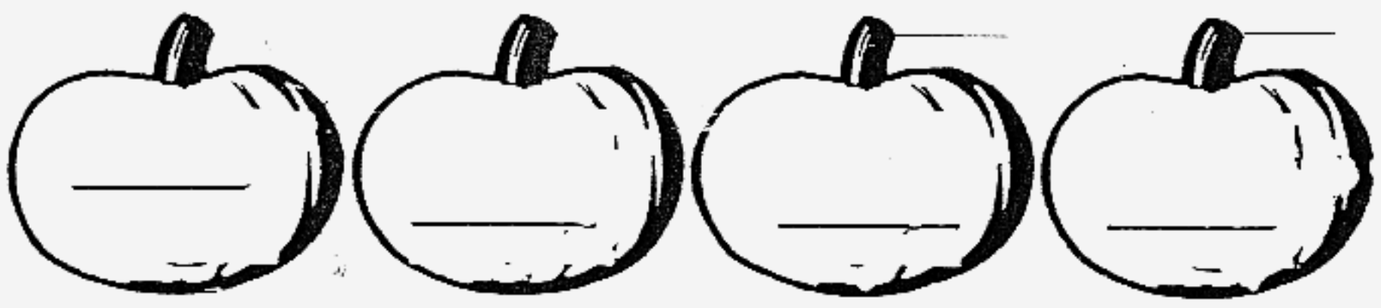

Arrange these numbers in order. Begin with the **largest** number.

20 7 15 10

largest

STAR ZEST HOME TUITION TEL 63845607

14.

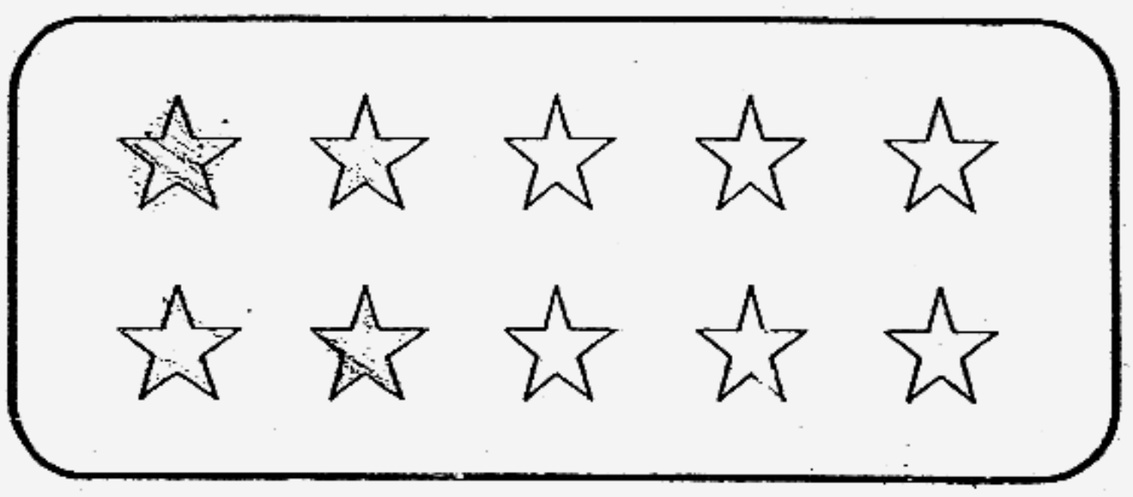

Colour 4 stars. How many are **not coloured**?

_____

15.

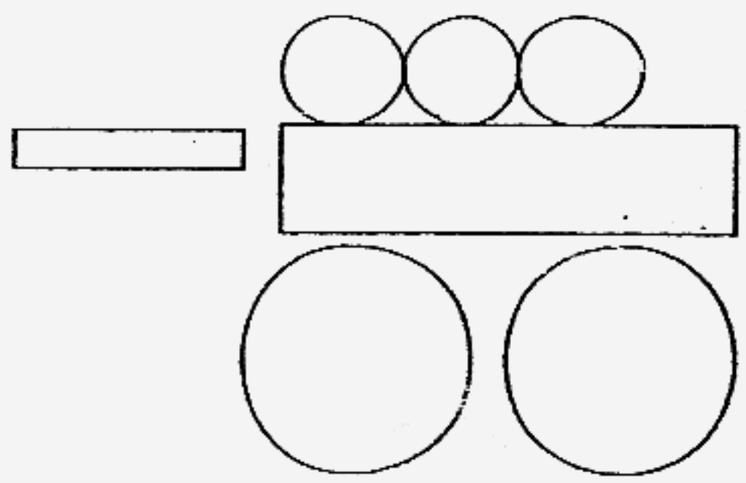

Look at the picture below.

Name the two shapes that are used.

_____ and _____

16.

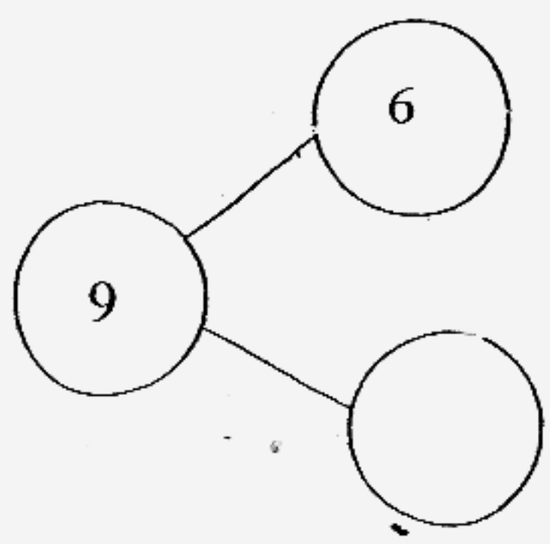

Complete the number bond.

17.

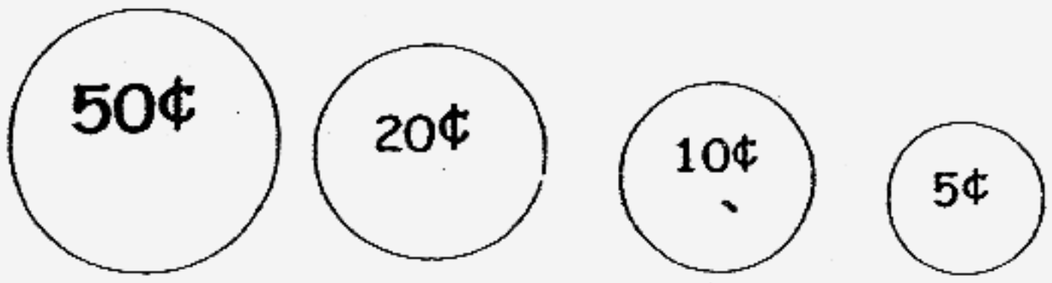

Find the total value of the coins below.

_____¢

18.

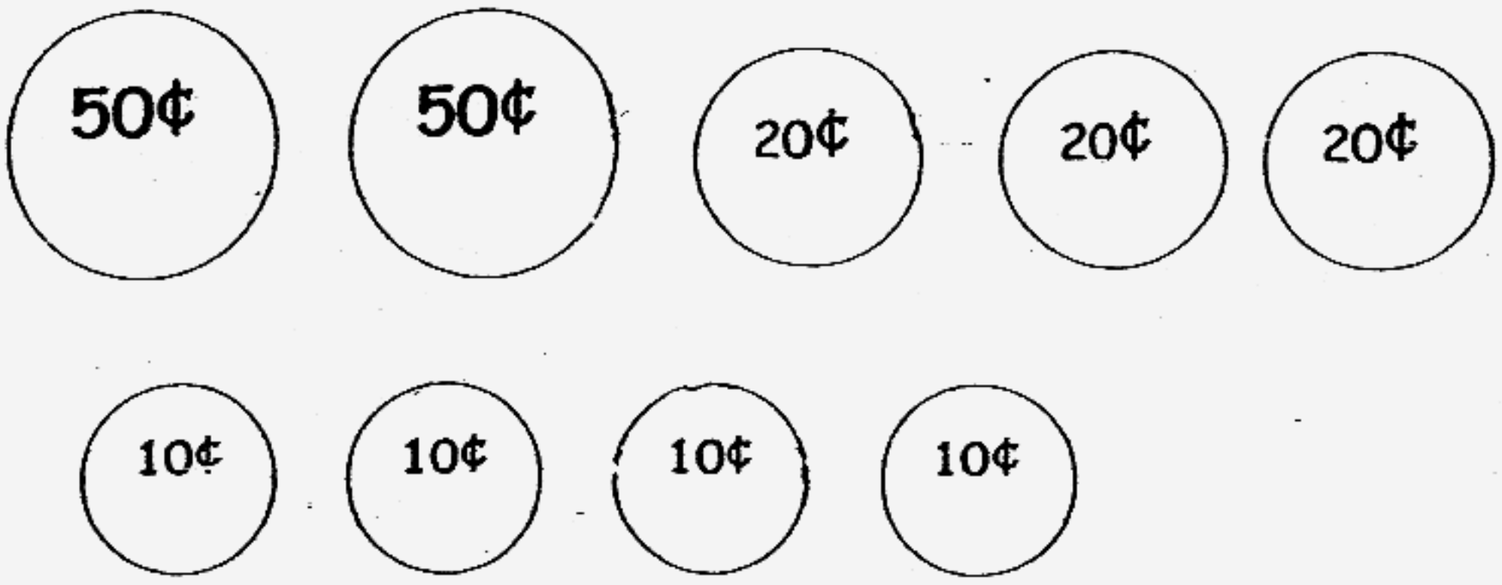

Ring **5 coins** to make up $1.

19.

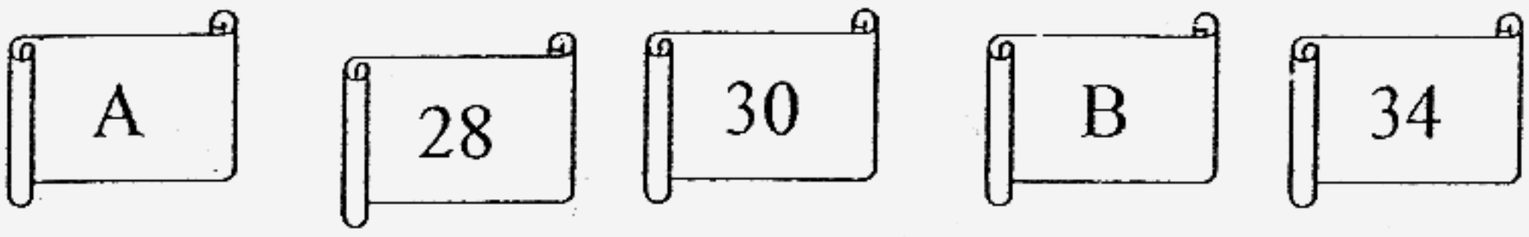

Look at the pattern below. Find the values of A and B.

A _____

B _____

20. Match the clock to the correct time.

9.30	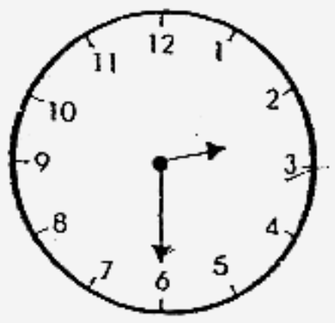
Half past 2	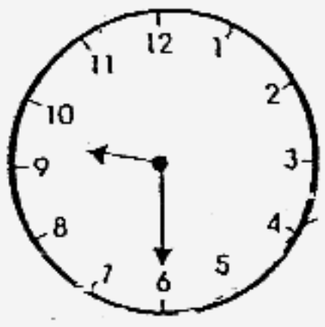
3.00	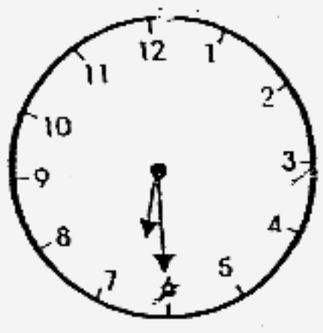
Half past 6	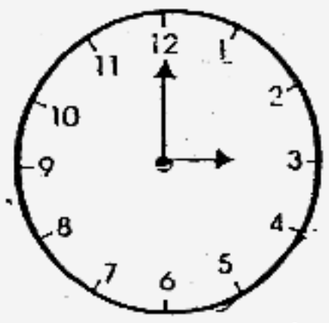

21.

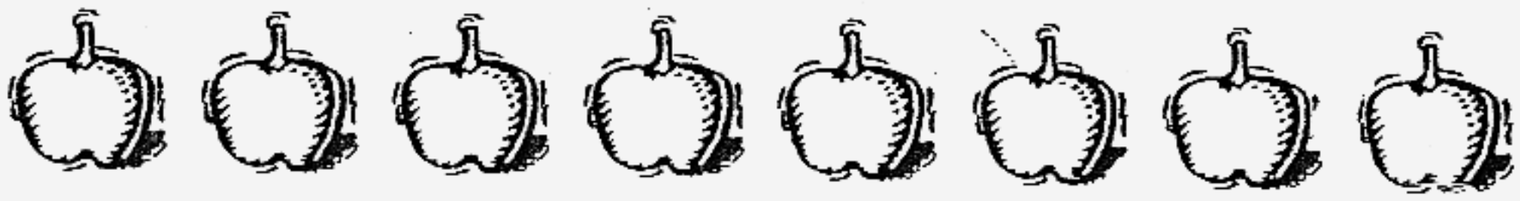

Circle the 2nd apple from the right and cross the sixth apple from the left.

STAR ZEST HOME TUITION TEL 63845607

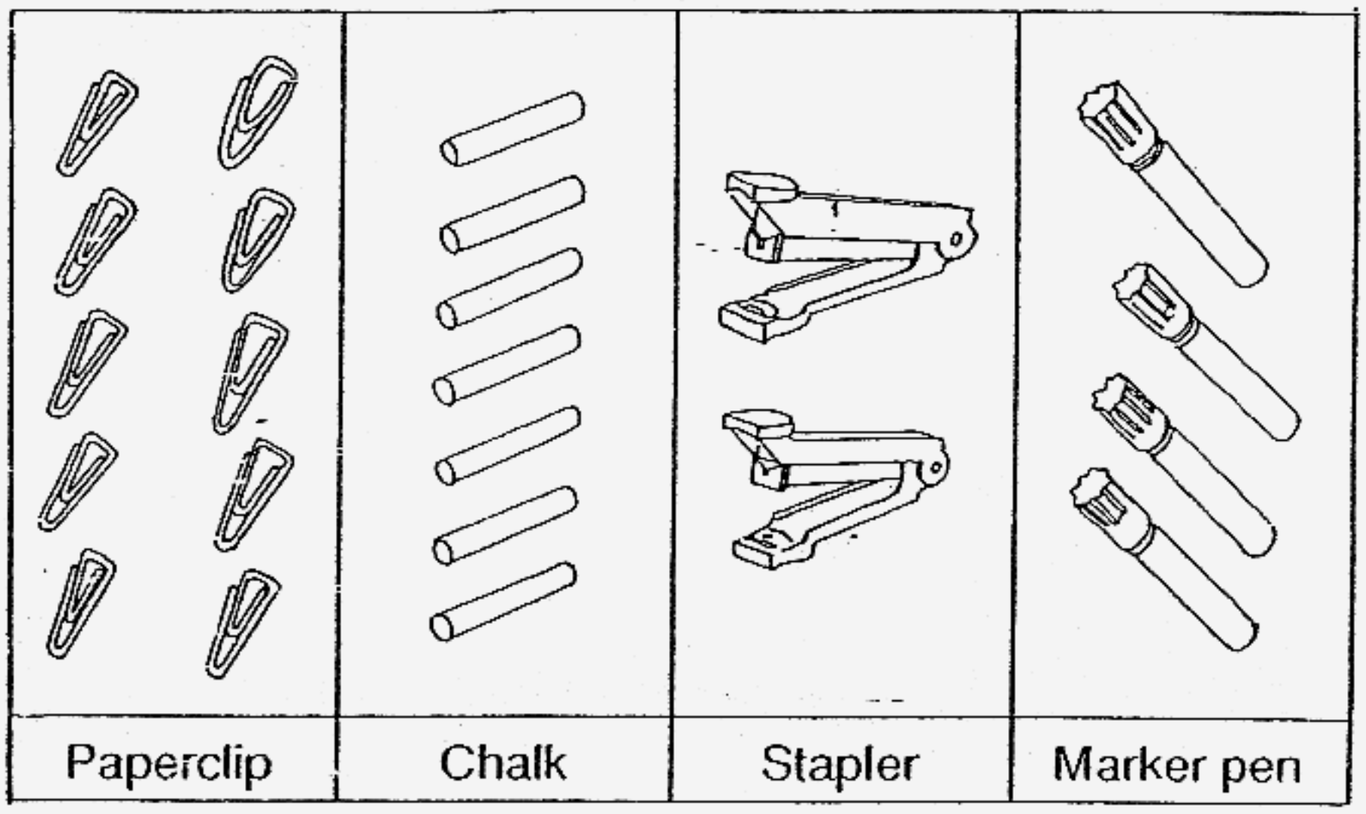

Study the graph below carefully and answer questions 22-24.

Things Kim has in her stationery box.

22. How many fewer staplers than pieces of chalk are there in the box?

_____

23. What is the total number of marker pens and paperclips?

_____

24. How many more paperclips than pieces of chalk are there in the box?

_____

STAR ZEST HOME TUITION TEL 63845607

25.

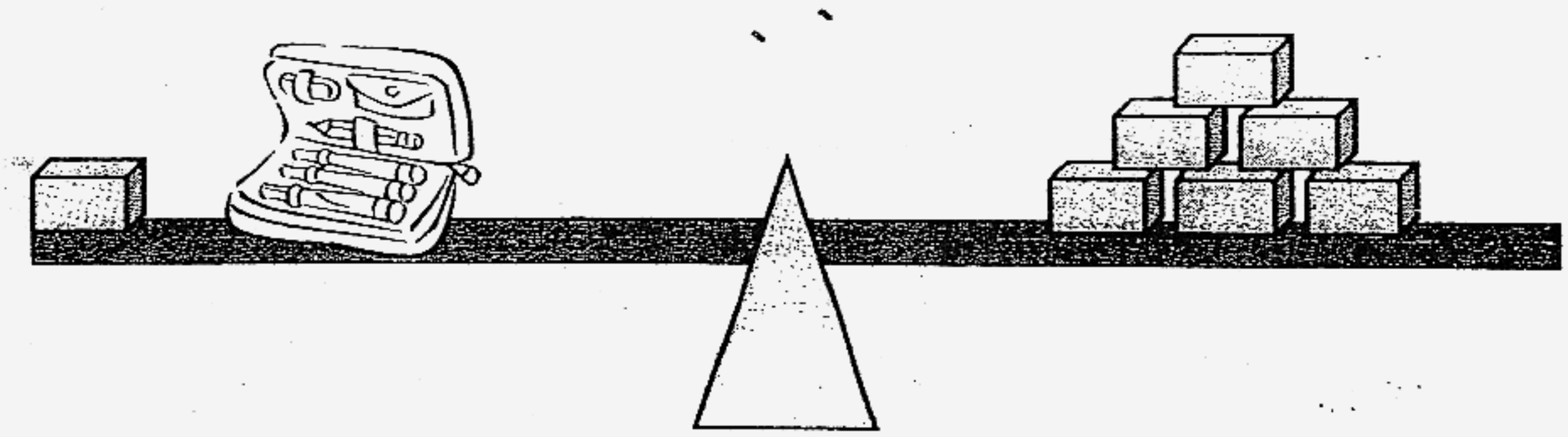

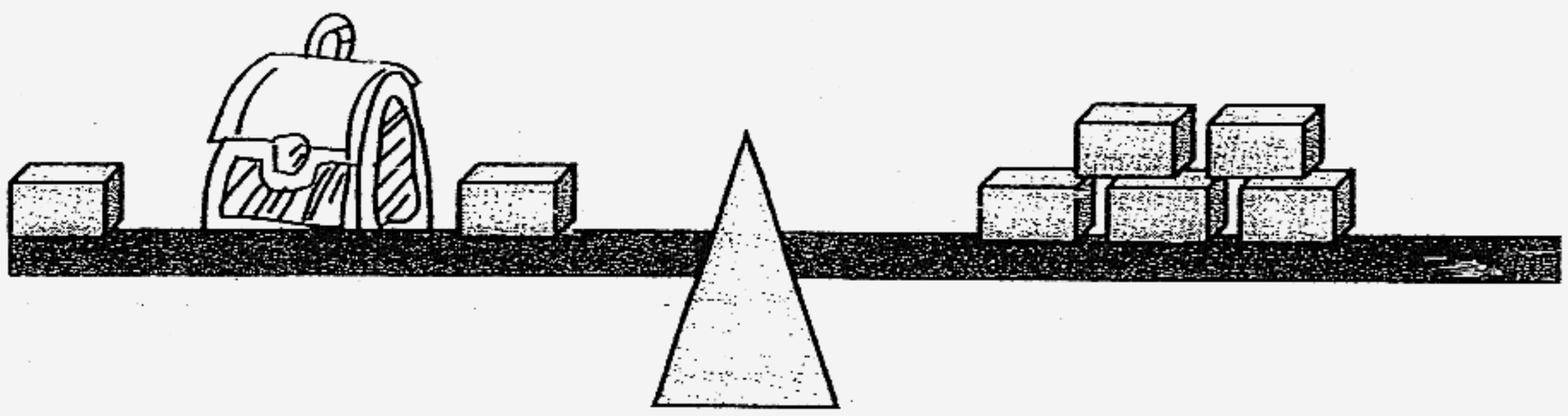

Study the two balances below. Which is heavier, the pencil case or the handbag?

26. Jane has 4 books, Lily has 5 books and Gina has 9 books. If Jane's mother asks the three girls to share their books equally, how many books will each girl get?

Jane	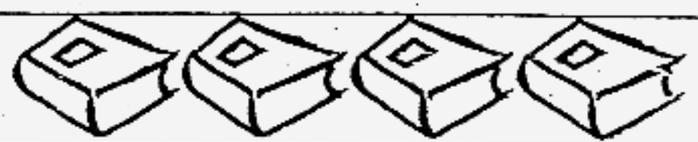
Lily	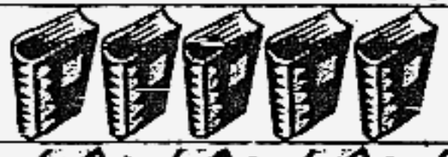
Gina	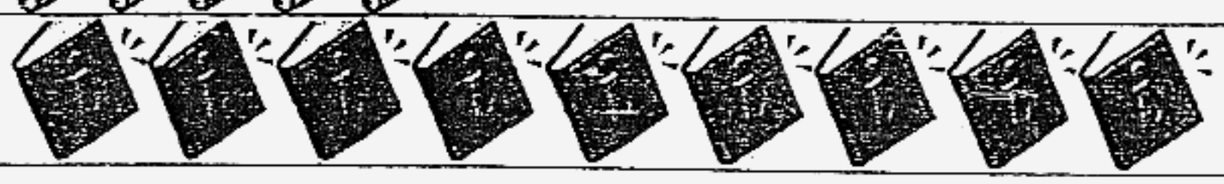

_____ books

STAR ZEST HOME TUITION TEL 63845607

27.

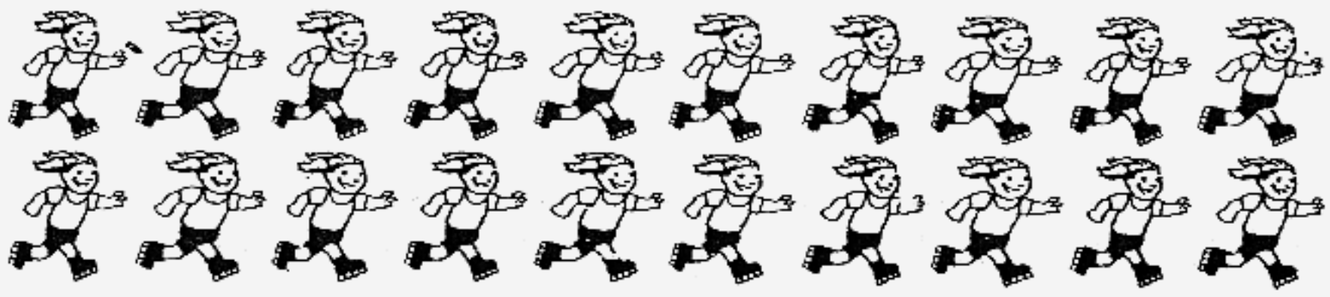

There are 20 children in a class. Their PE teacher asks them to get into groups of 5. How many groups will there be?

28.

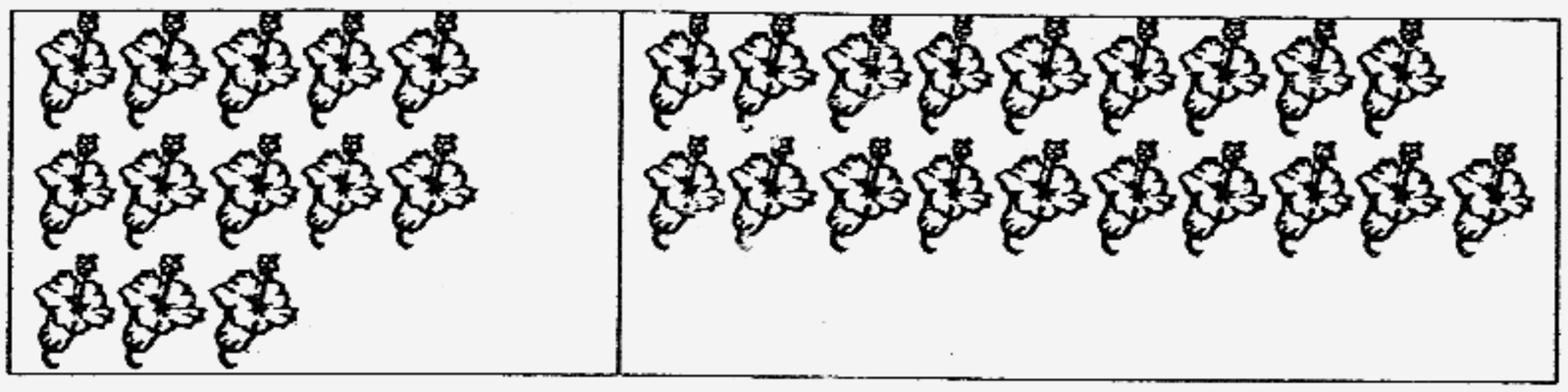

Look at the picture. Write 1 addition and 1 subtraction sentence.

a) ☐ + ☐ = ☐

b) ☐ − ☐ = ☐

29. 14 + 59 = 98 − ☐ ?

www.misskoh.com
STAR ZEST HOME TUITION TEL 63845607

STAR ZEST HOME TUITION TEL 63845607

30. What is 6 more than 75?

_____

31. What is the number that comes just before 8 tens?

_____

32.

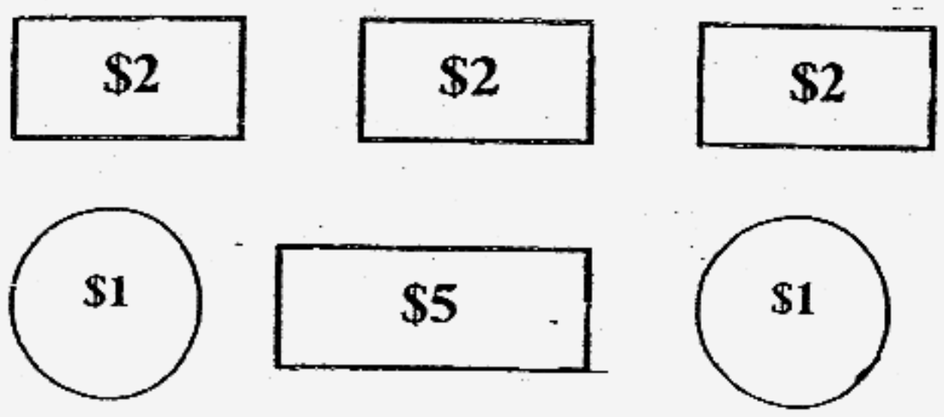

Juliet spends $10 on a bag. Circle the correct amount.

33.

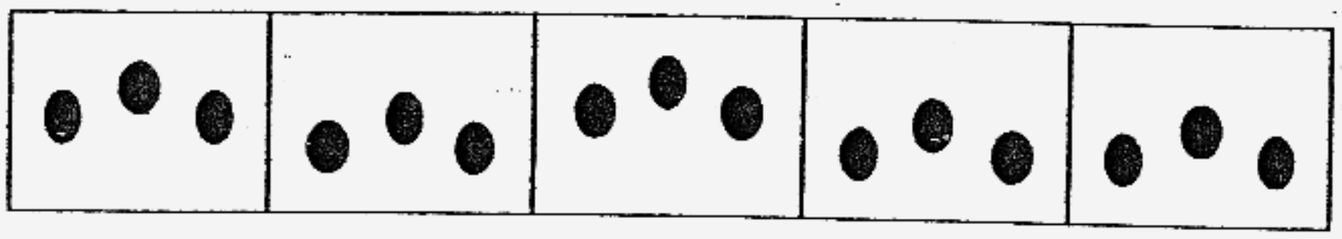

Study the picture.

15 = [?] x 3

www.misskoh.com
STAR ZEST HOME TUITION TEL 63845607

STAR ZEST HOME TUITION TEL 63845607

34.

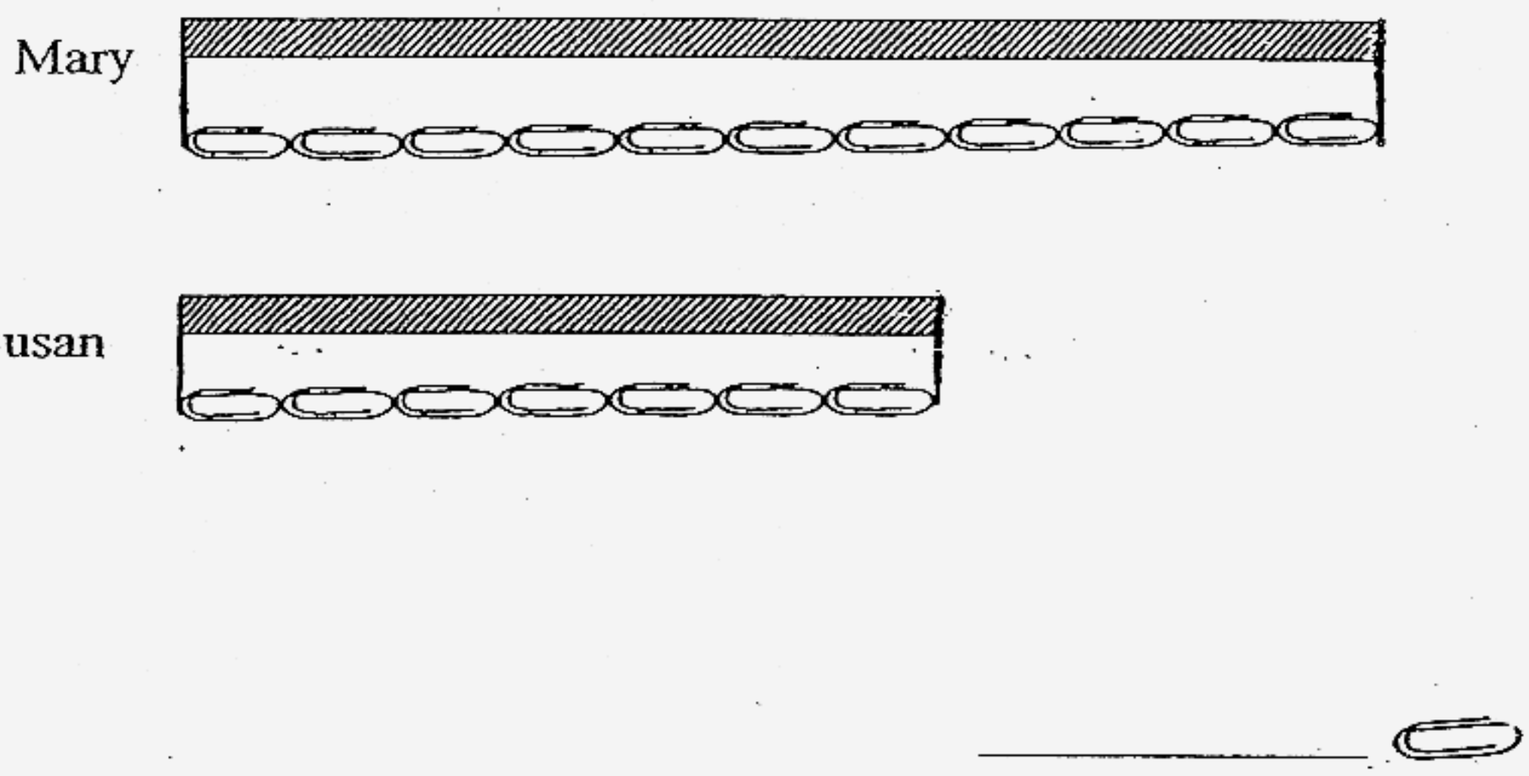

Study the picture. What is the total length of Mary and Susan's ▨ ?

35.

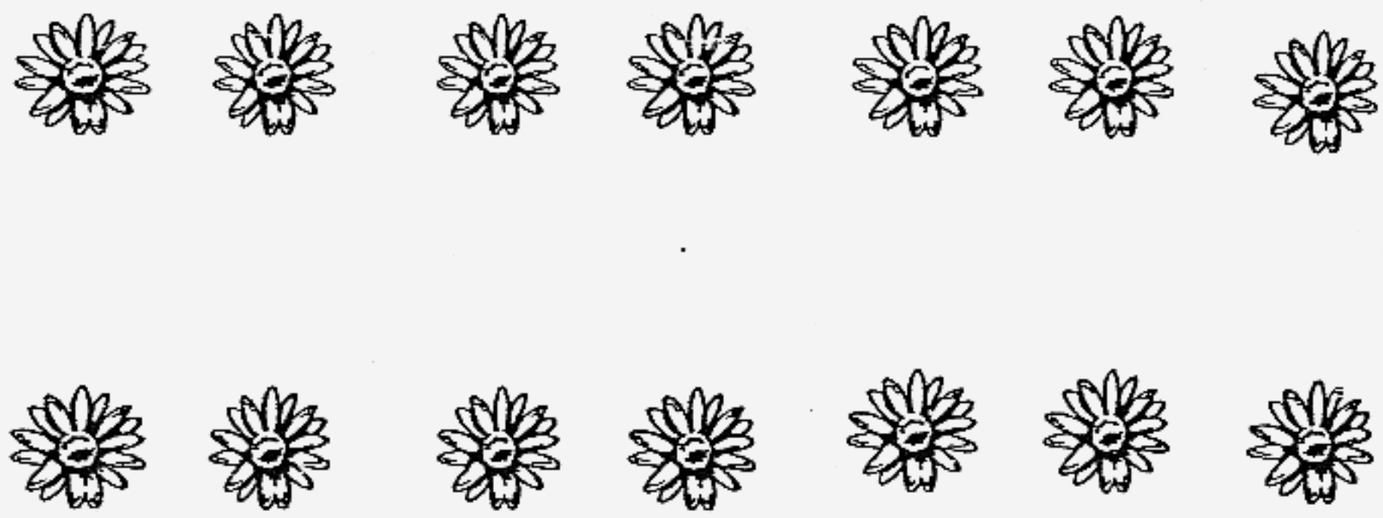

Put the flowers below into 2 equal groups. How many flowers will there be in each group?

www.misskoh.com
STAR ZEST HOME TUITION TEL 63845607

STAR ZEST HOME TUITION TEL 63845607

36.

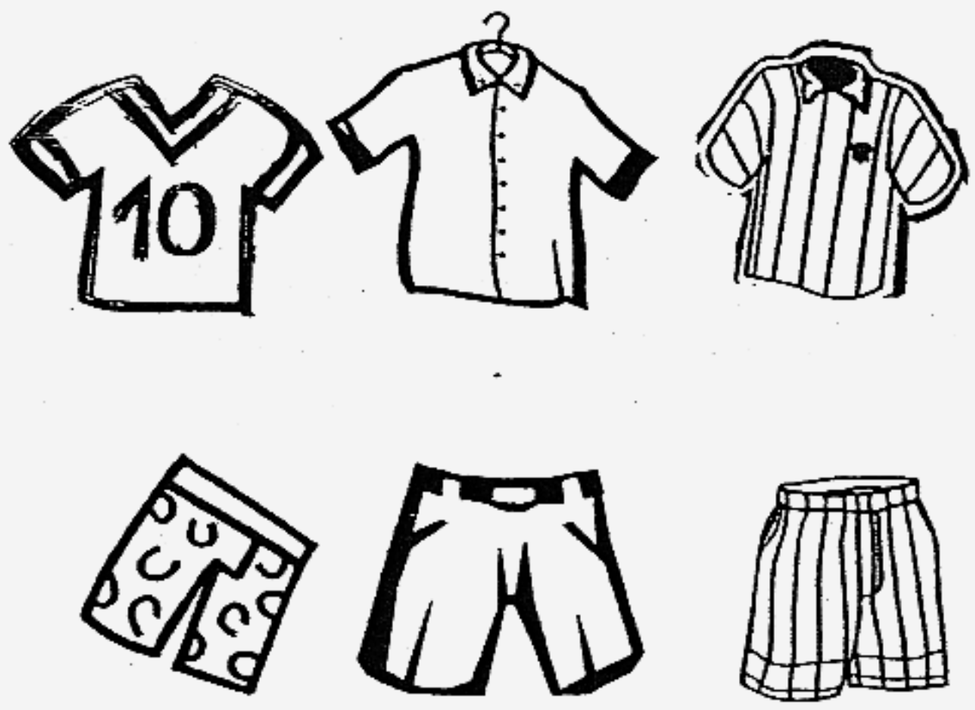

Mr Tan has 3 shirts and 3 pairs of shorts. How many different ways can he wear his clothes?

_____ ways

37. $4 + 4 + 4 + 4 + 4 + 4 = \boxed{\ ?\ } \times 4$

_____

www.misskoh.com
STAR ZEST HOME TUITION TEL 63845607

38. What is 3 sixes + 2 tens?

_____

39. 10 tens = $\boxed{\quad ? \quad}$

_____

40. What is 40 less than 67?

_____

www.misskoh.com

STAR ZEST HOME TUITION TEL 63845607

Story Sums: (5 X 4 marks)

Work out these word problems.

41.

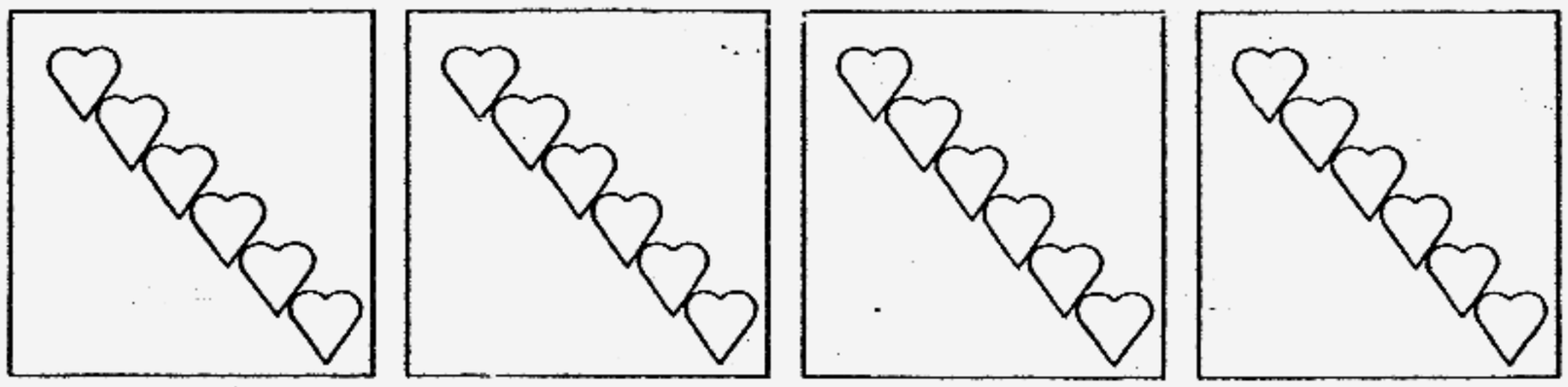

There are 4 squares. There are 6 hearts in each square. How many hearts are there altogether?

☐ × ☐ = ☐

There are _____ hearts altogether.

42. Mrs Chew baked 90 cookies. She gave 48 cookies to her neighbour. How many cookies did she have left?

☐ ○ ☐ = ☐

She had _____ cookies left.

www.misskoh.com

STAR ZEST HOME TUITION TEL 63845607

43.

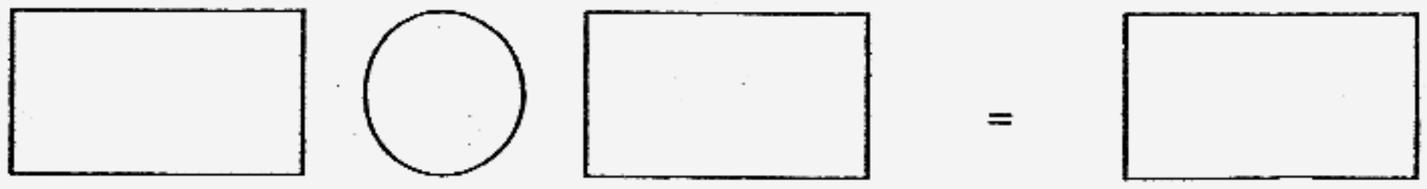

Sally has 65 bookmarks. She has 19 bookmarks more than Jolene. How many bookmarks does Jolene have?

Jolene has _____ bookmarks.

44.

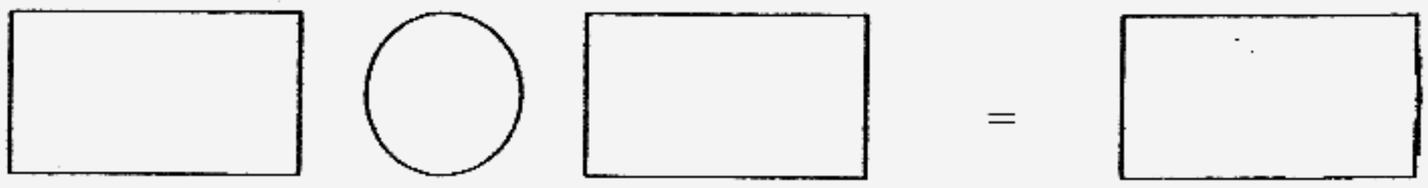

Wendy has 8 dolls. Rina has 7 more dolls than Wendy. How many dolls does Rina have?

Rina has _____ dolls.

www.misskoh.com

45. June has $29. She wants to buy the teddy bear shown below. How much more money does she need?

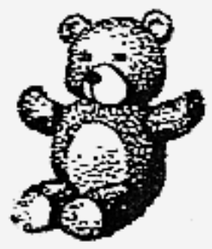

$42

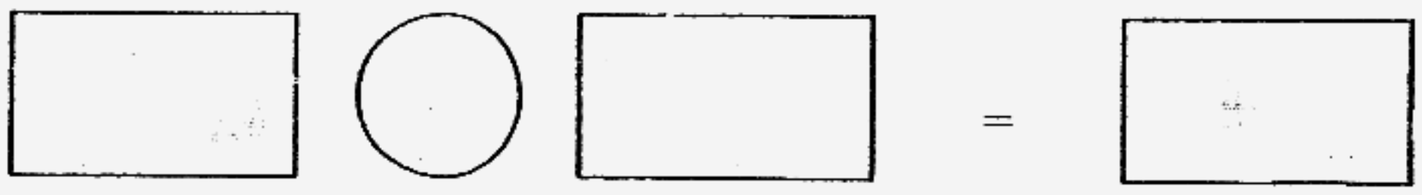

She needs $_____.

www.misskoh.com

STAR ZEST HOME TUITION TEL 63845607

CHIJ PRIMARY SCHOOL - PRIMARY 1 MATHEMATICS 2007
SEMESTRAL ASSESSMENT (2)

1. 4
2. 3
3. 1
4. 2
5. 1
6. 3
7. 4
8. 4
9. 2
10. 1
11. fourteen
12. 6
13. 20,15,10,7
14. 6 stars
15. rectangles and circles
16. 3
17. 85¢
18.

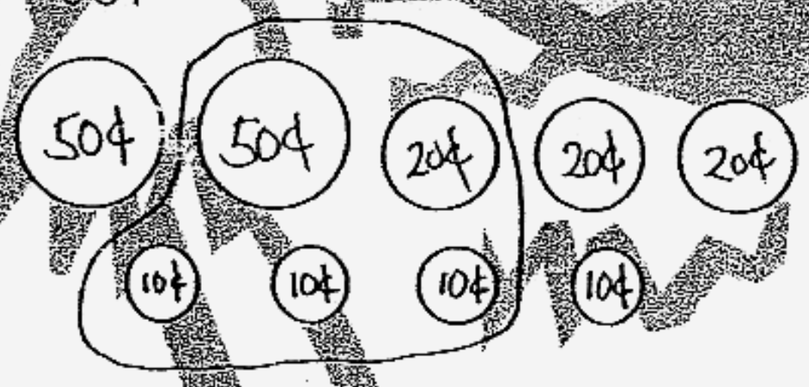

19. A:26
B:32
20.

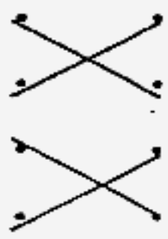

21. ☆☆☆☆☆xO☆

22) 5
23) 14
24) 3
25) pencil case
26) 6 books
27)

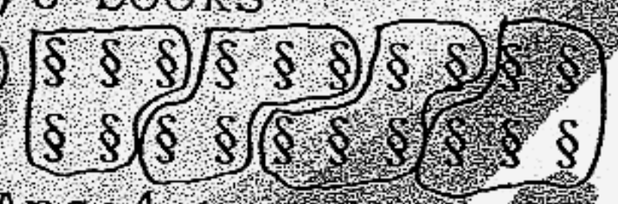

Ans: 4

28) a) 13+19=32
b) 32-19=13

www.misskoh.com
STAR ZEST HOME TUITION TEL 63845607

29) 25
30) 81
31) 79
32)

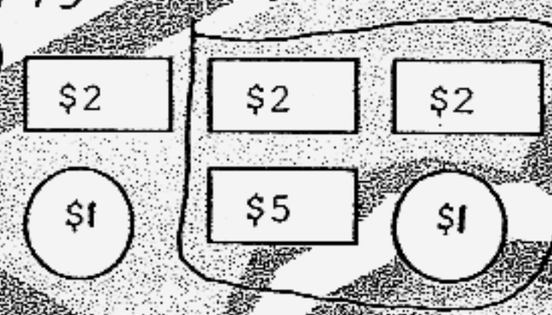

33) 5
34) 18
35)

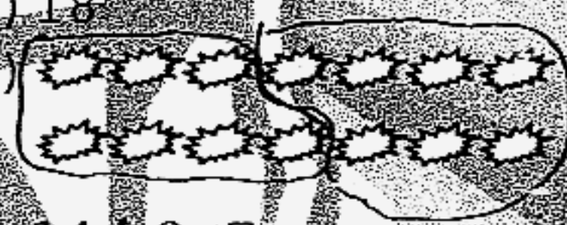

14 ÷ 2=7

36) 9 ways
37) 6
38) 38
39) 100
40) 27

41) 4x6=24
There are 24 hearts altogether

42) 90-48=42
She had 42 cookies left.

43) 65-19=46
Jolene has 46 bookmarks.

44) 8+7=15
Rina has 15 dolls.

45) 42-29=13
She needs $13

www.misskoh.com