AI TONG SCHOOL

2005

YEAR-END EXAMINATION

PRIMARY 1

MATHEMATICS

DURATION : 1 h 30 min

DATE: 25 October 2005

INSTRUCTIONS

Do not open the booklet until you are told to do so.
Follow all instructions.
Answer all questions.

Name : _____

Class : Primary 1_____

Marks: _____ / 100

Parent's Signature : _____

Date : _____

www.misskoh.com

Section A (28 x 2 marks)

1.

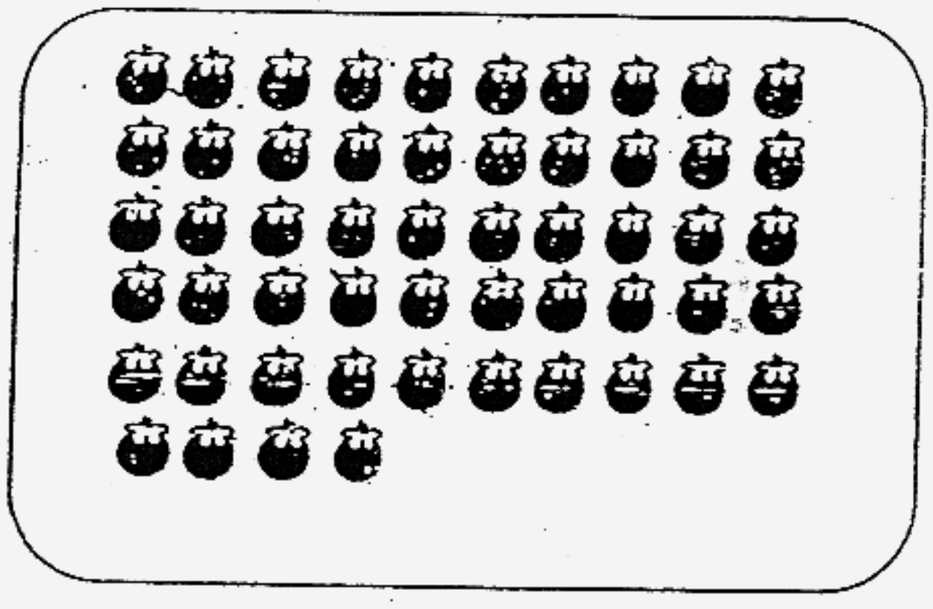

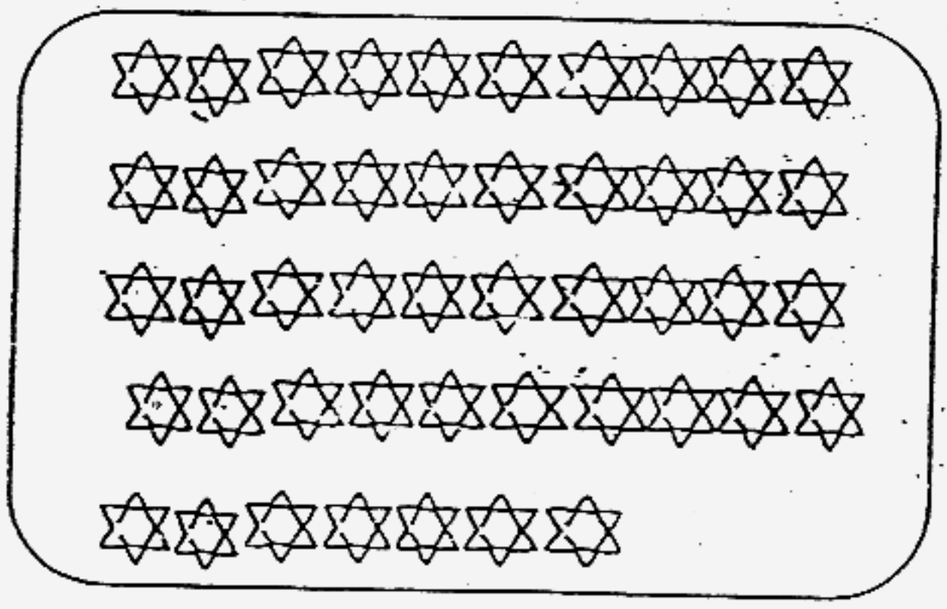

Count carefully and write the number in the box.

2. Circle the biggest number.

Thirty-eight | 53 | 2 tens 7 ones

3. Write in words:

49: _____

6

www.misskoh.com

4. Write in number:

Eighty- three: _____

Fill in the missing numbers for question 5 and 6.

5.

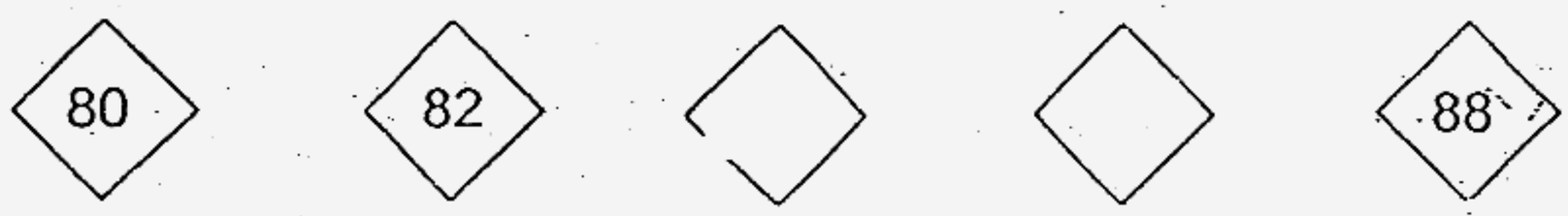

6.

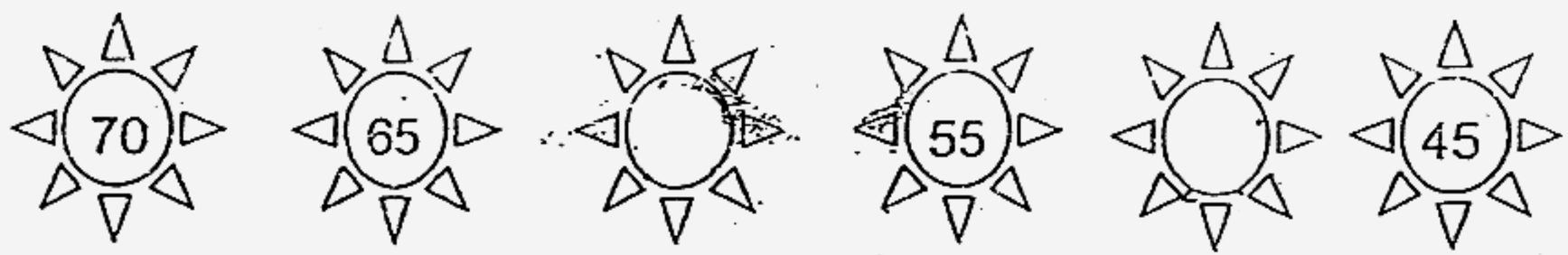

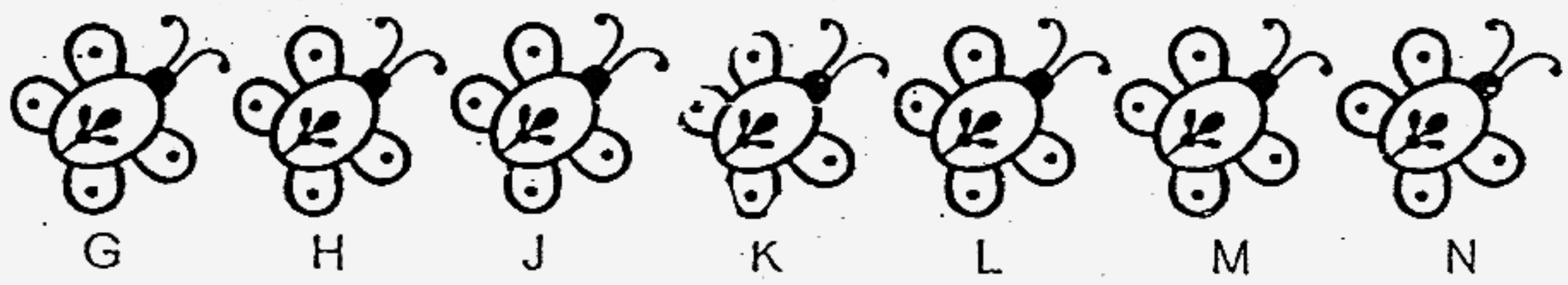

Look at the pictures and answer questions 7 and 8.

7. Butterfly _____ is 5th from the left.

8. Circle the 4th butterfly from the right.

10

www.misskoh.com

Fill in the missing number for questions 9 and 10.

9.

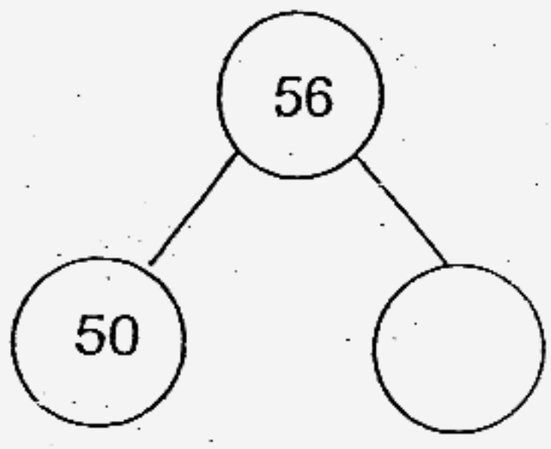

10.

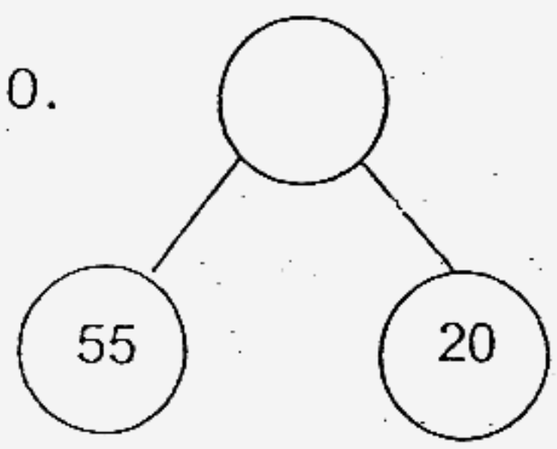

11.

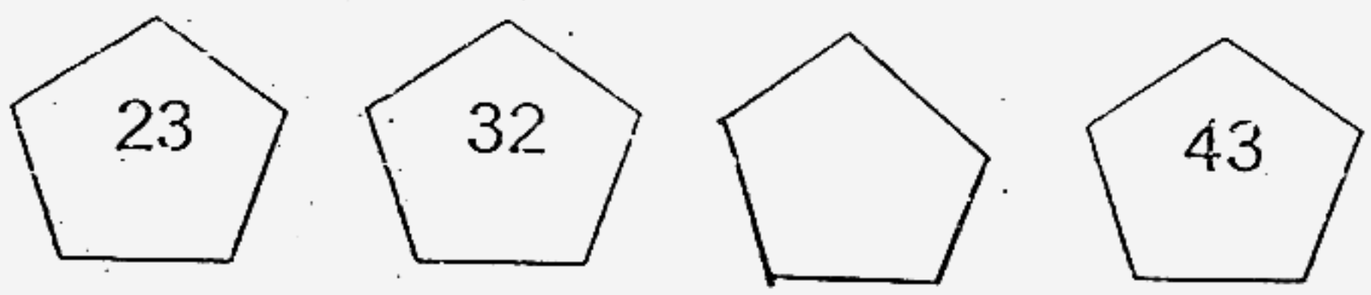

Colour the answer for 26 + 8.

12.

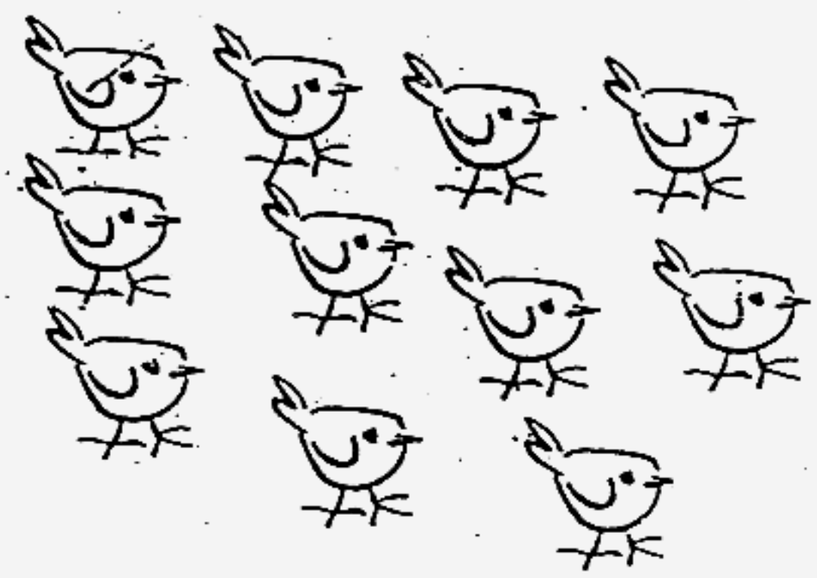

chicks

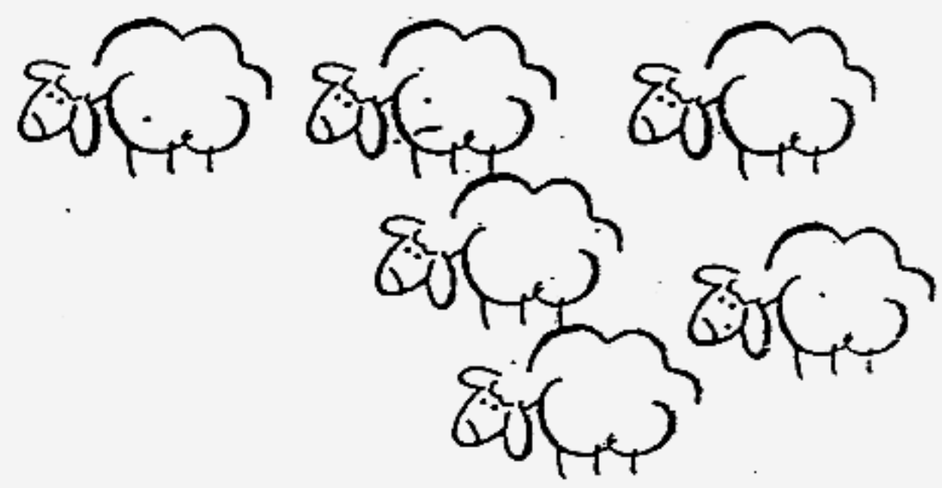

sheep

There are _____ more chicks than sheep.

/8

www.misskoh.com

13.

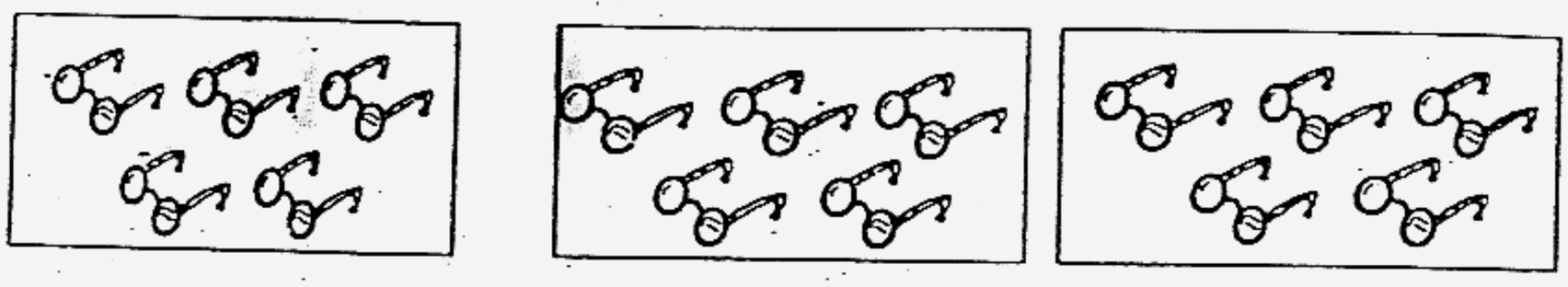

The above picture shows _____groups of _____.

14.

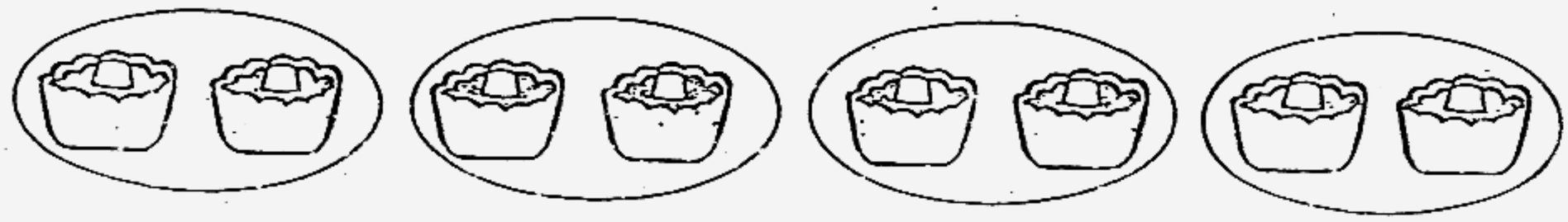

Complete the multiplication sentence.

☐ x ☐ = ☐

15.

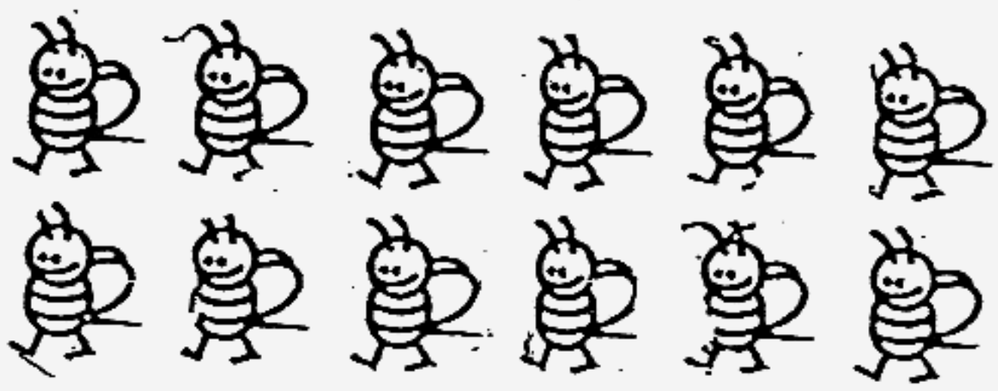

Ring the bees into groups of 3.

There are _____ groups of 3.

www.misskoh.com

16.

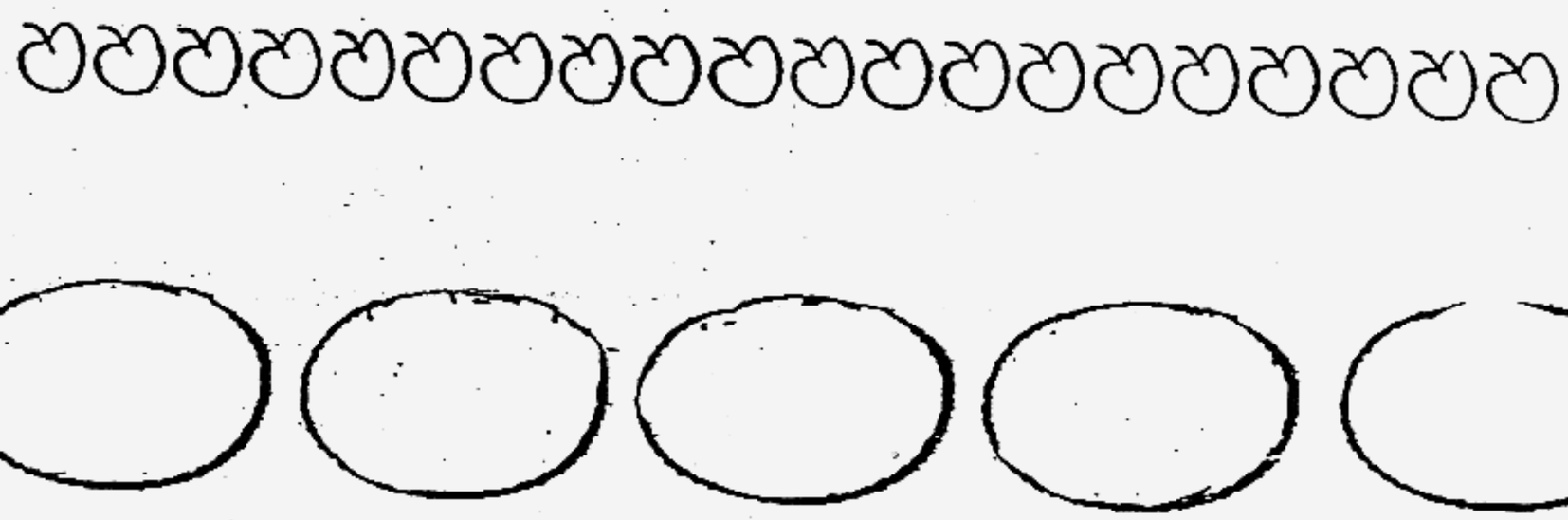

Put 20 apples equally into 5 plates.
Draw the apples on the plates.

17.

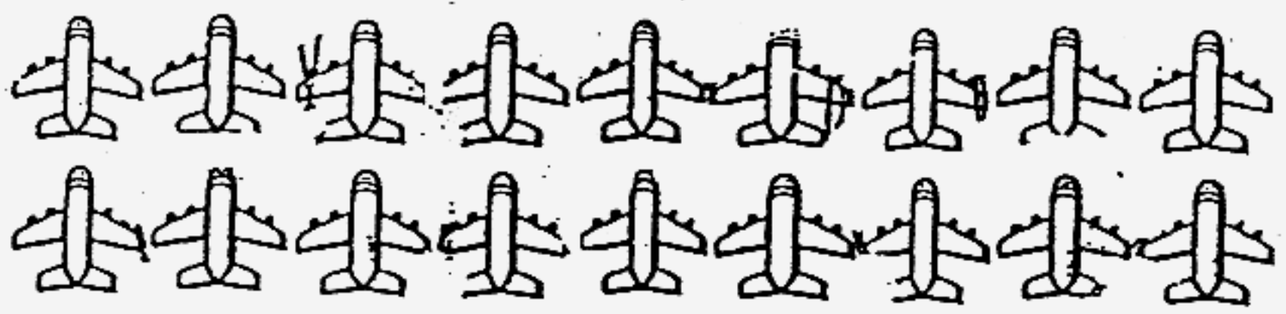

Put 18 aeroplanes equally in 6 groups.

There are _____ aeroplanes in each group.

4

www.misskoh.com

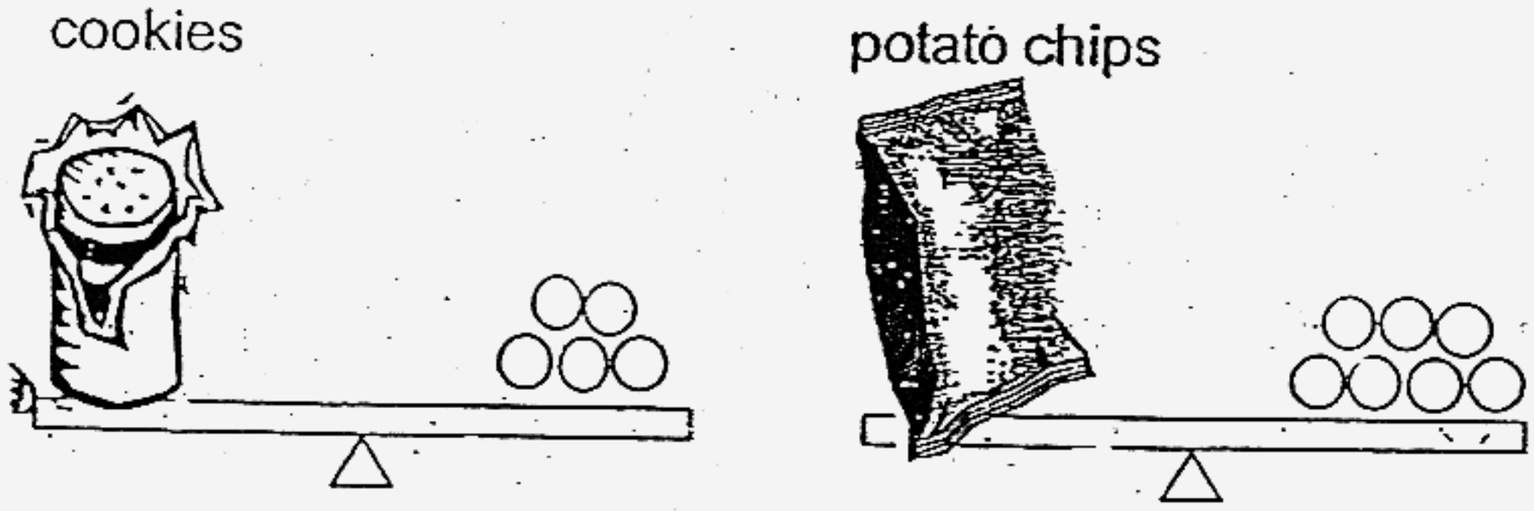

Look at the pictures and answer questions 18 and 19.

Use ○ as 1 unit.

18. The cookies weigh _____ units.

19. The cookies are _____ the potato chips.
(heavier than lighter than as heavy as)

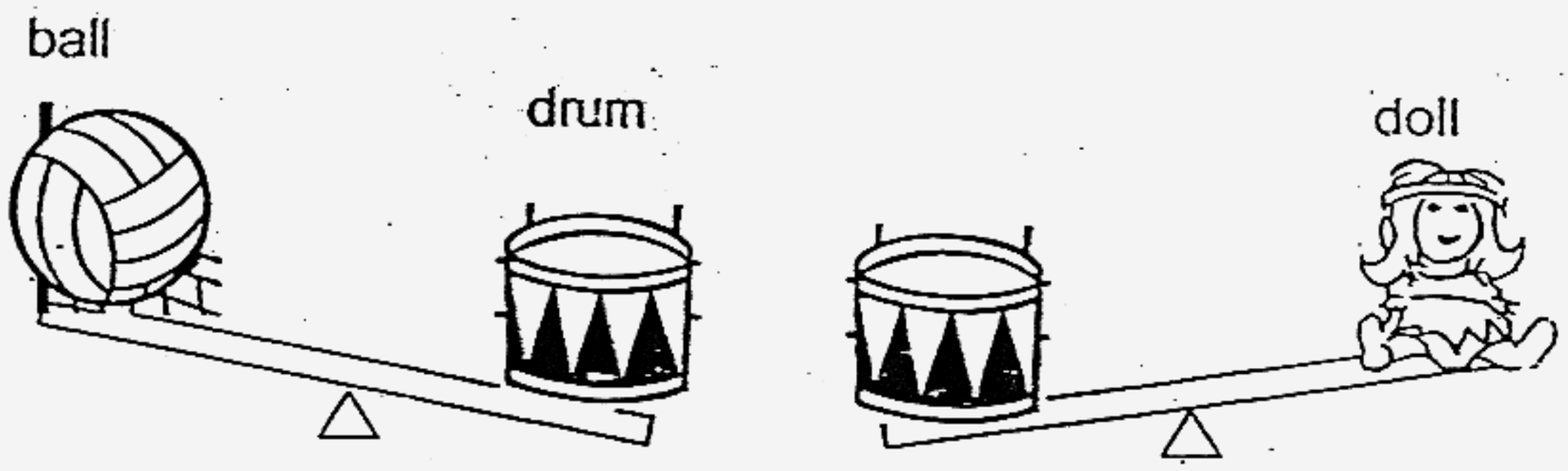

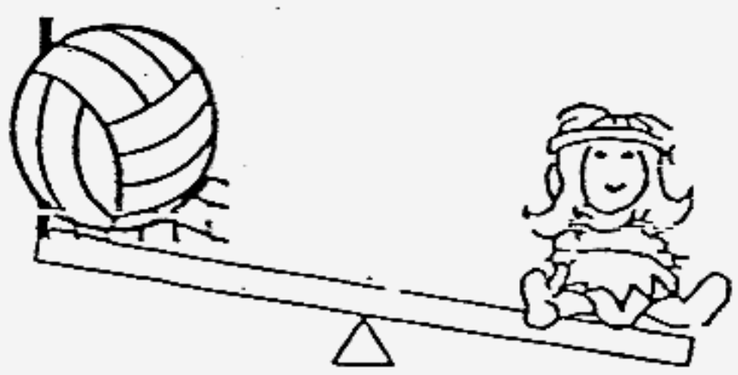

Look at the pictures and answer the question below.

20. The _____ is the lightest.

6

www.misskoh.com

21.

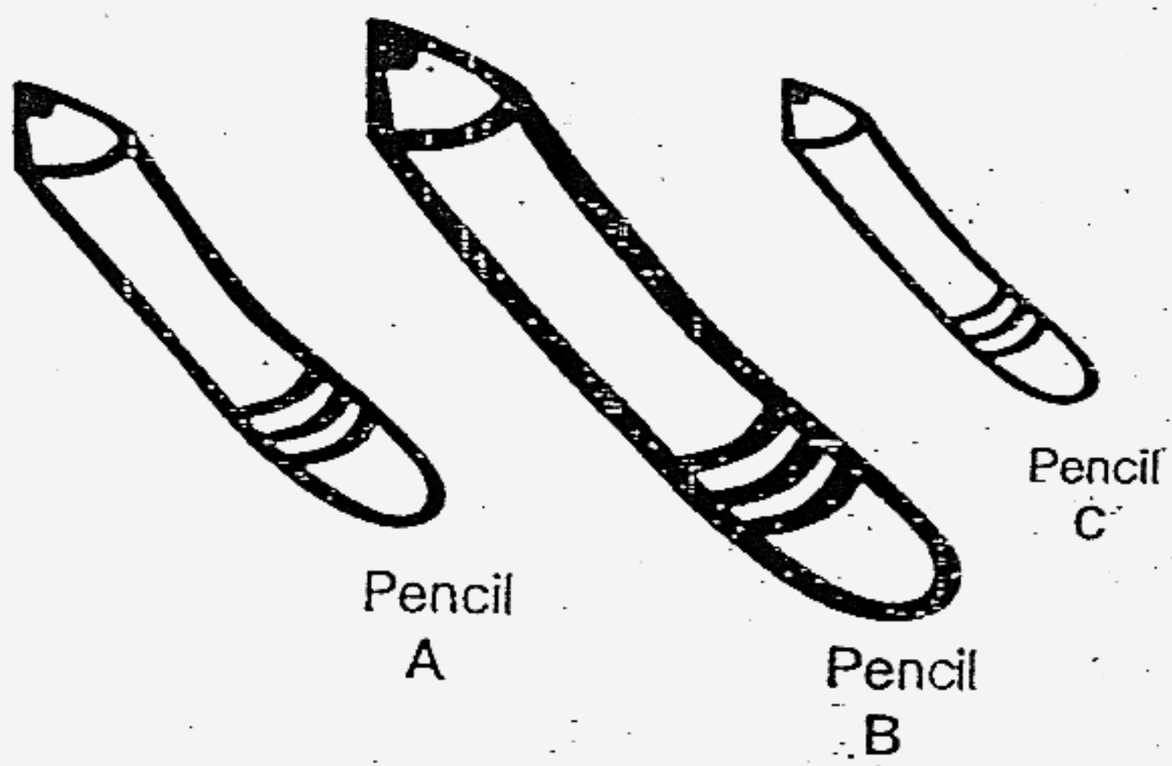

Pencil A is longer than Pencil _____ .

22.

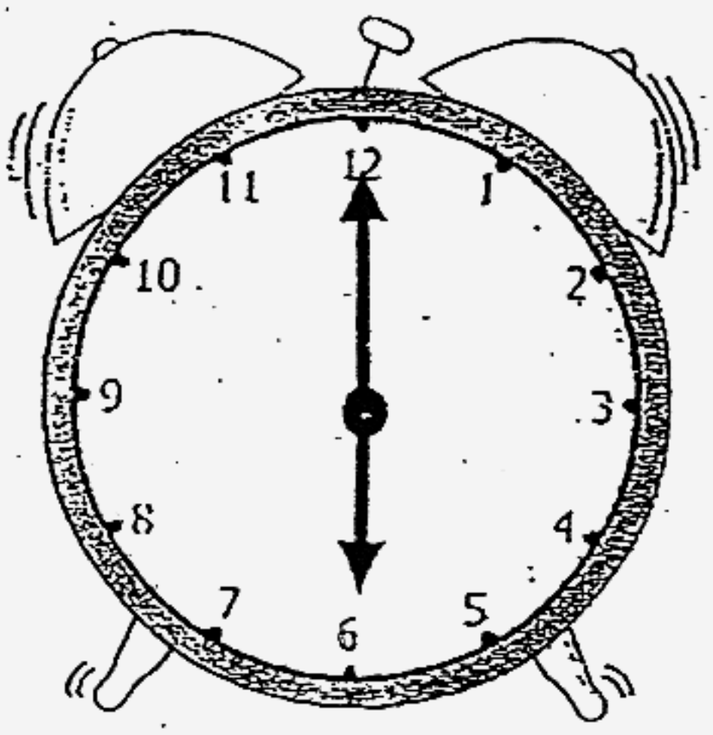

Colour the correct time shown on the clock face.

12 o'clock

half past 6

half past 12

4

www.misskoh.com

23.

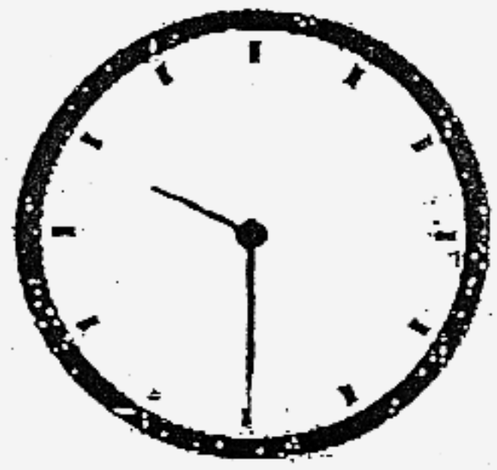

Write the time shown on the clock face.

The time is _____

24.

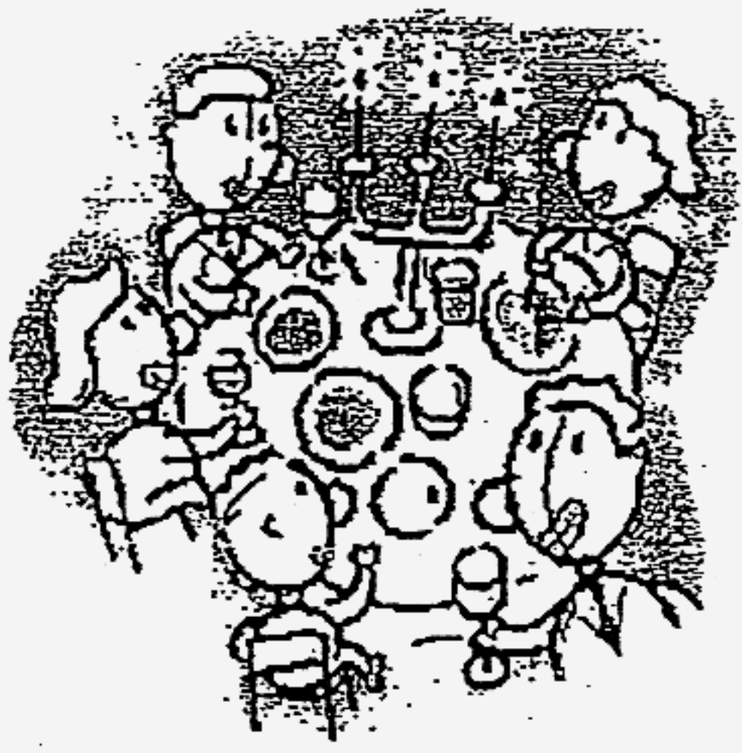

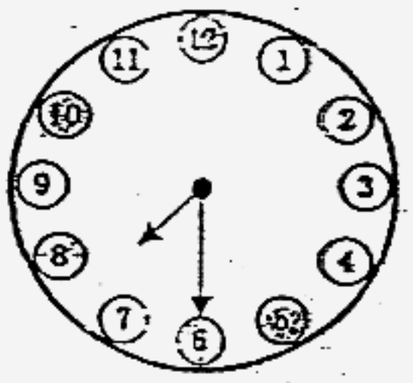

Write the correct answer in the blank.

10 o'clock	12 o'clock	2 o'clock
half past 3	half past 7	

We have dinner at _____

4

www.misskoh.com

25.

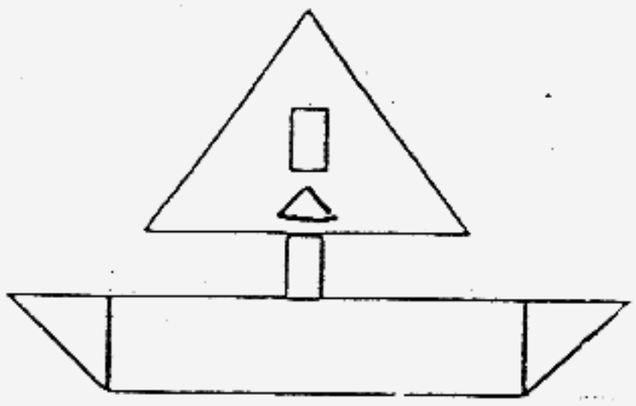

Colour the smallest triangle blue.

26.

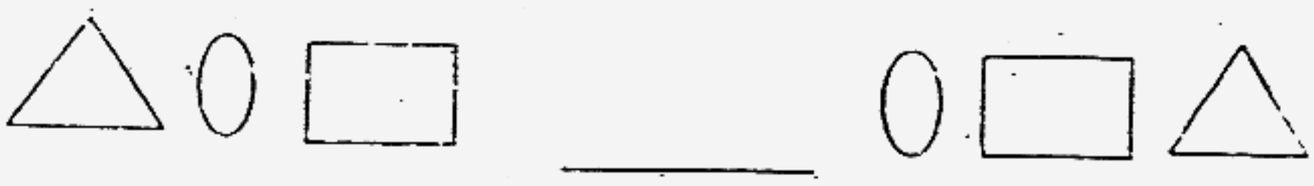

Draw the missing shape.

27.

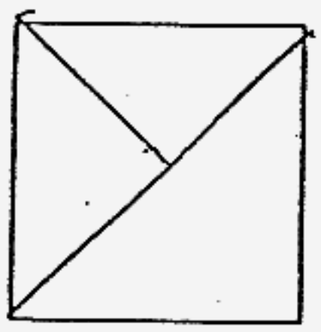

Draw 2 lines to make 3 triangles.

28.

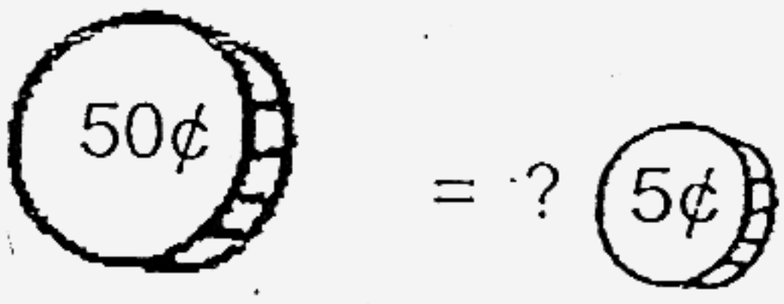

One 50¢ coin = _____ 5¢ coins

8

www.misskoh.com

Section B (13 x 2 marks)
Do the sums carefully.

29. The number between 89 and 91 is _____ .

30. 8 more than 54 is _____.

31. 6 less than 7 tens 9 ones is _____ .

32. 64 + 5 = _____ .

33. 89 = _____ tens _____ ones

34 78 - _____ =

35. 93 - 8 = _____

36. 3 groups of 2 = _____

37. 6 + 6 + 6 + 6 = _____ x 6

/18

www.misskoh.com

38. 5 nines = _____ x _____

39. 3 groups of 8 = _____ + _____ + _____

40. $16 + $ 8 = $_____

41. 3 twenty-cent coins and 1 five-cent coin = _____ ¢

/8

www.misskoh.com

Section C (6 x 3 marks)

42. Mother buys 34 oranges and 5 mangoes from the supermarket.
How many fruits does she buy altogether?

_____

Mother buys _____ fruits altogether.

43. Jane plants 8 green beans, 5 red beans and 6 black beans into a flower pot.
How many beans are there in the flower pot?

_____

There are _____ beans in the flower pot.

6

www.misskoh.com

44. Bala has 48 toy aeroplanes.
He has 9 more toy aeroplanes than Ali.
How many toy aeroplanes does Ali have?

_____

Ali has _____ toy aeroplanes.

45.

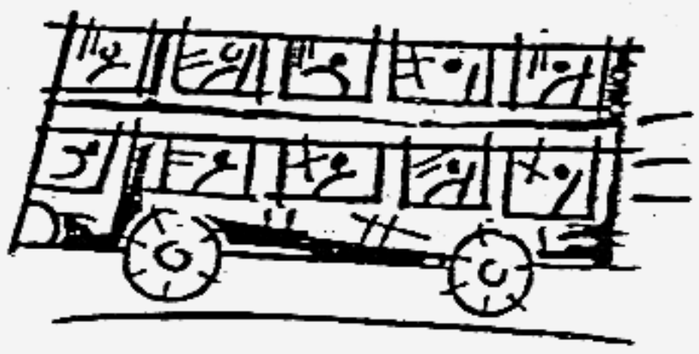

There are 33 children and 12 adults on a bus.
How many more children than adults are there on the bus?

_____

There are _____ more children.

6

www.misskoh.com

46.

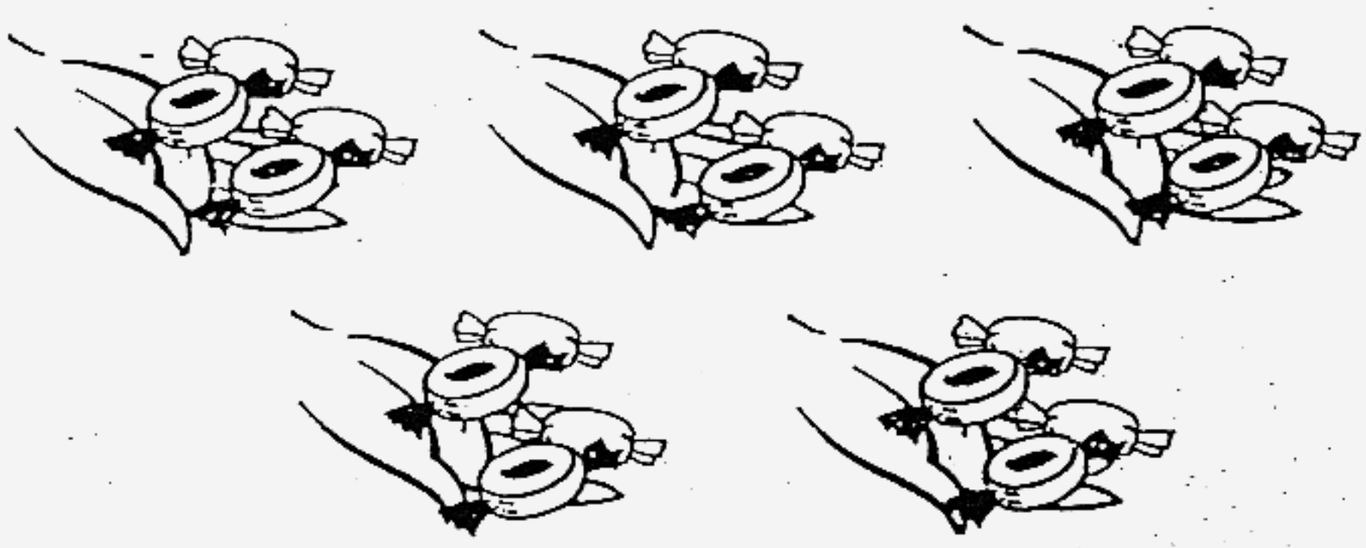

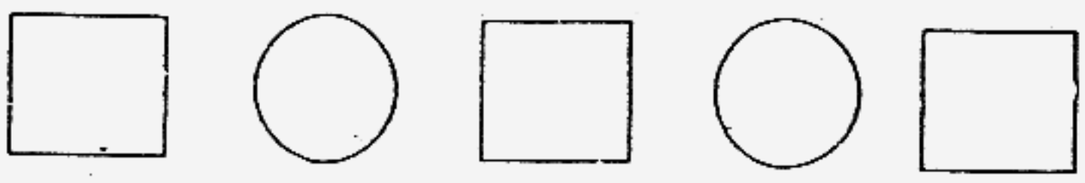

There are 5 children at a party. Each child gets 4sweets.
How many sweets do they get altogether?

They get _____ sweets altogether.

47.

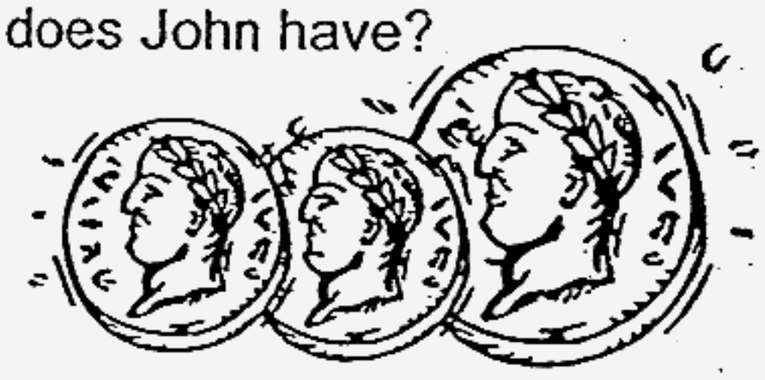

Mark and John have 90 cents altogether. Mark has 50 cents.
How much does John have?

_____ _____

John has _____¢.

- End of paper-
Have you checked your work?

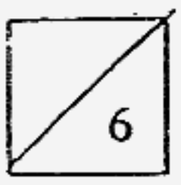

www.misskoh.com

Answer Sheets

1)54,47 2)53 3)forty-nine 4)83 5)80,82,84,86,88

6) 70,65,60,55,50,45 7)L

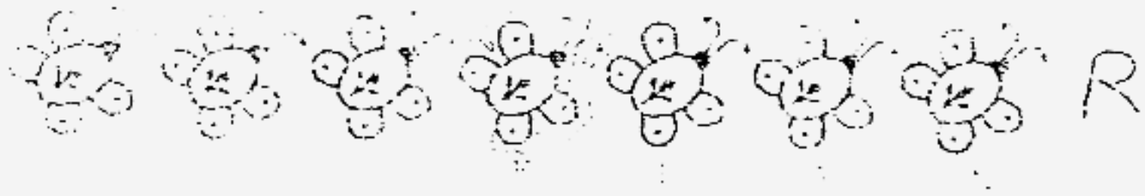

8) K

9)6 10)75

11)34

12)5

13)3 groups of 5 14)4x2=8 15)4 groups of 3

16) 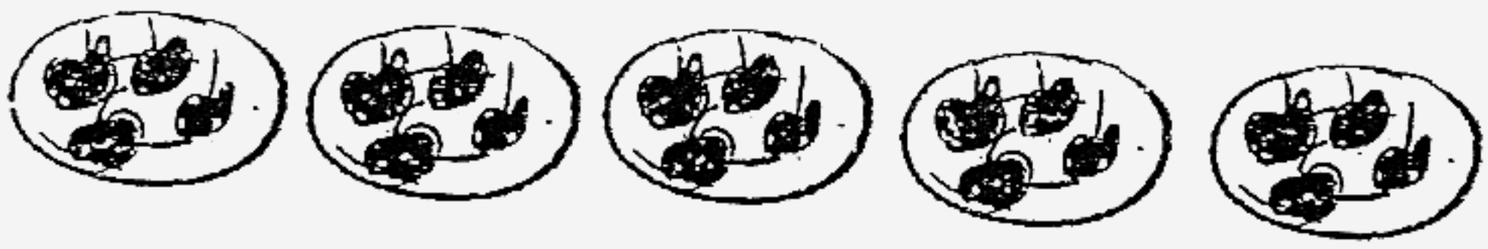

17)3 18)5 units 19)lighter than

20)ball 21)C 22)6 O'clock 23)half past 9

24)half past 7 26) 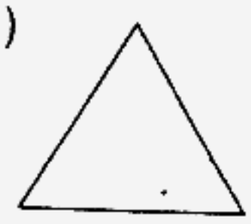

27) 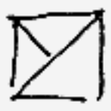 28)10 29)90 30)62 31)73 32)69

33)8 tens 9 ones 34)6 35)85 36)6 37)4

38)5 x 9 39.8 + 8 +8 40)$24 41)65¢ 42)34+5=39 43)8+5+6=19

44)48-9=39 45)33-12=21 46)5 x 4=20 47)40¢

www.misskoh.com