STAR ZEST HOME TUITION TEL 63845607

Star Zest Home Tuition Tel 63845607

Digitally signed by Star Zest Home Tuition Tel 63845607
DN: cn=Star Zest Home Tuition Tel 63845607, o=Star Zest Home Tuition Tel 63845607, ou=Star Zest Home Tuition Tel 63845607, email=info@starzesthometuition.com.sg, c=SG
Location: Serangoon
Date: 2008.06.12 18:09:49 +08'00'

AI TONG SCHOOL

2007
END-OF-YEAR EXAM
PRIMARY 1
MATHEMATICS

DURATION : 1 h 30 min

DATE : 25 October 2007

INSTRUCTIONS

Do not open the booklet until you are told to do so.
Follow all instructions.
Answer all questions.

Name : _____ ( )

Class : Primary 1_____ **Marks:** 10

Parent's Signature : _____

Date : _____

STAR ZEST HOME TUITION TEL 63845607

Section A: (28 x 2 marks)

1.

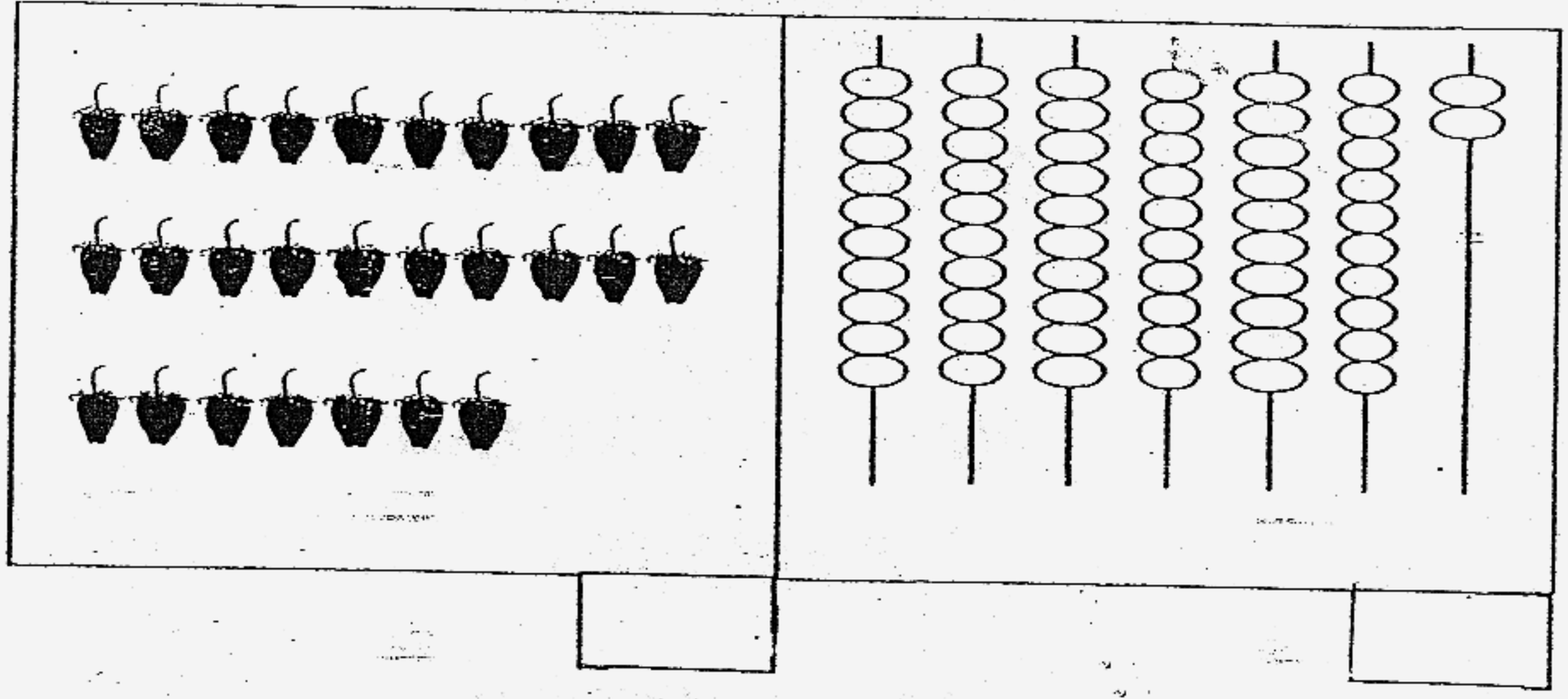

Count carefully and write the answer in the box.

For questions 2 and 3, write in words.

2. 11 : _____

3. 79 : _____

4.

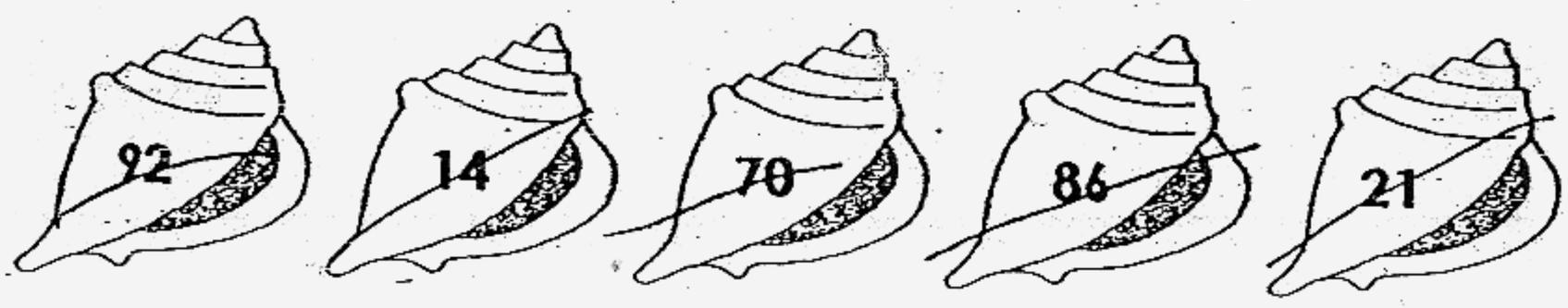

Arrange the numbers in order from the smallest to the greatest.

8

STAR ZEST HOME TUITION TEL 63845607

Fill in the missing numbers for questions 5 to 9.

5. _____ , 48 , _____ , 56 , 60 , 64

6. 85 , _____ , 65 , 55 , _____ , 35

7. 45 + 38 = _____ tens _____ ones

8.

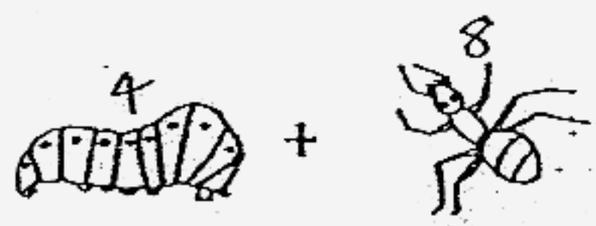

= 13

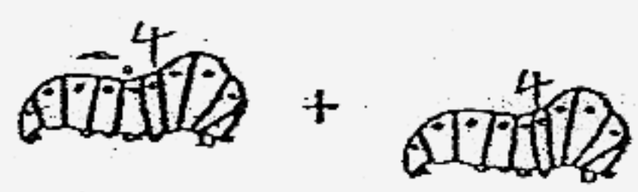

= 8

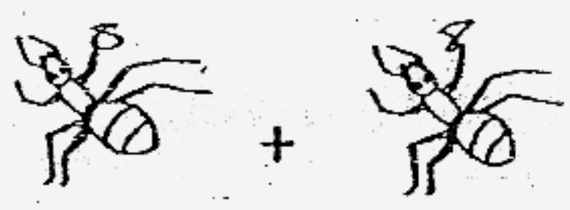

=

9a.

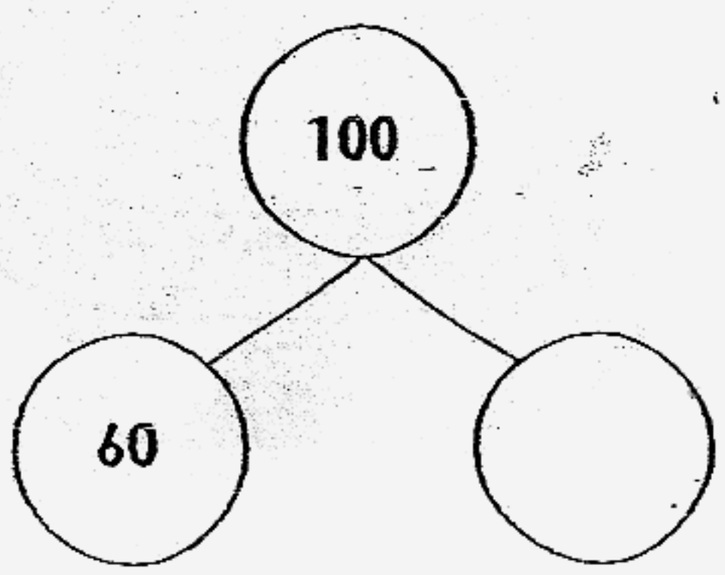

9b.

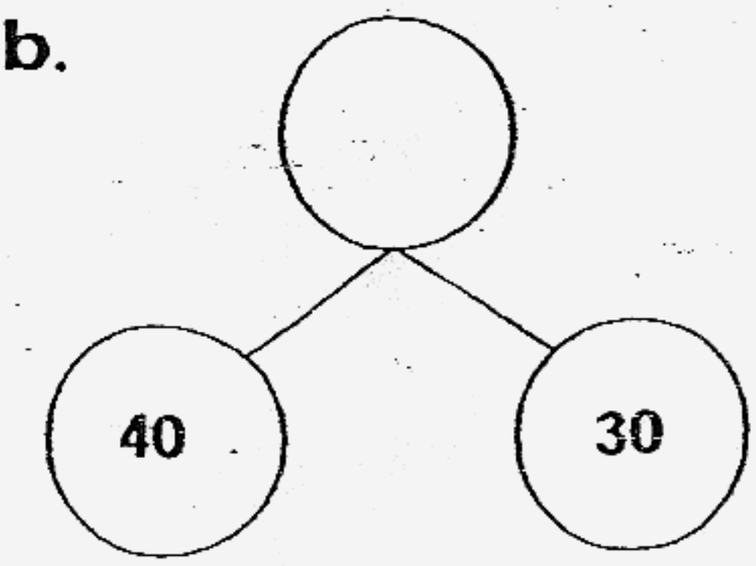

25

10

STAR ZEST HOME TUITION TEL 63845607

10.

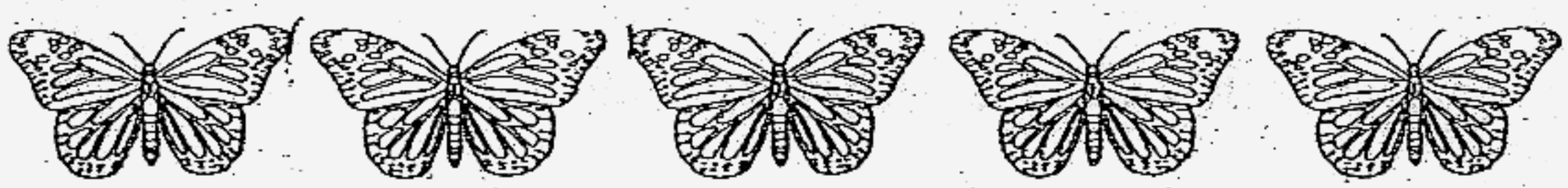

Circle the 4th butterfly.

2nd

11.

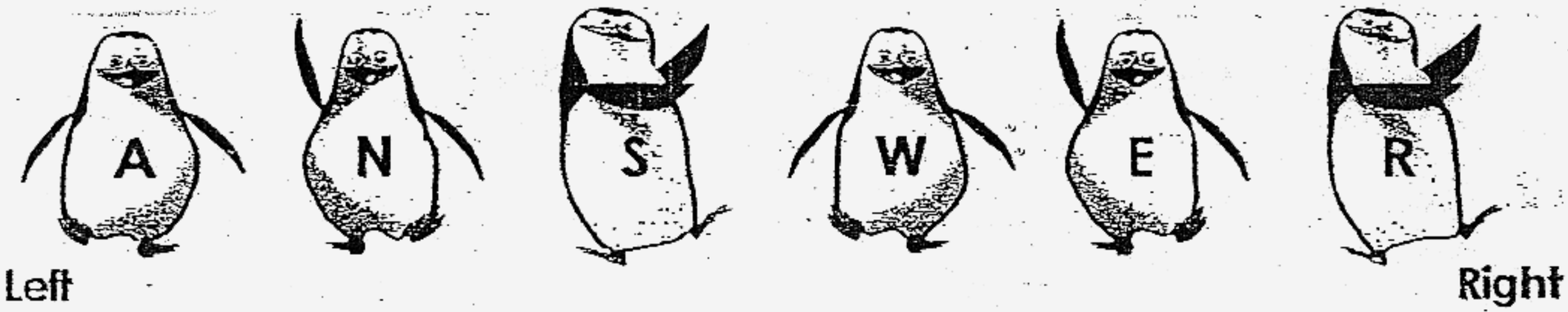

Look at the pictures carefully and fill in the blanks with the correct answers.

Penguin _____ is 4th from the right.

Penguin N is _____ from the left.

12.

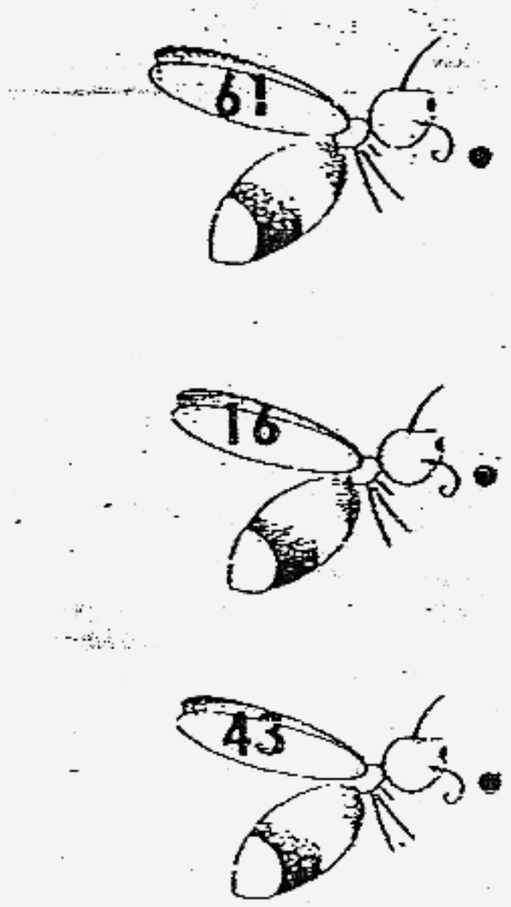

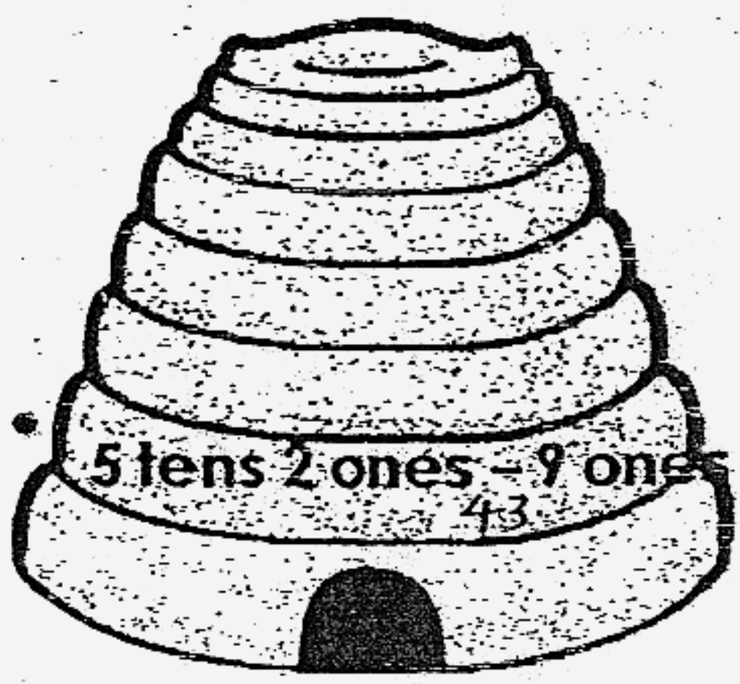

Match the question to the correct answer.

26

6

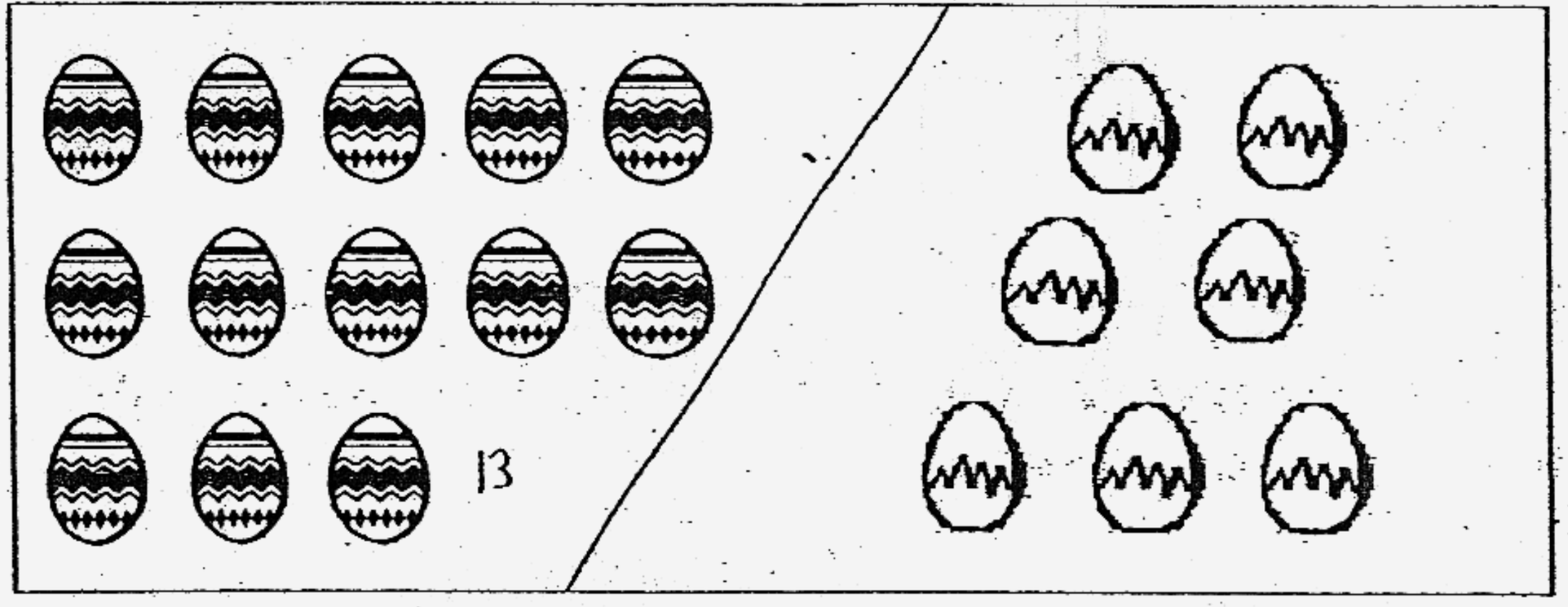

For question 13, write an addition sentence for the picture below.

13. ☐ + ☐ = ☐

14.

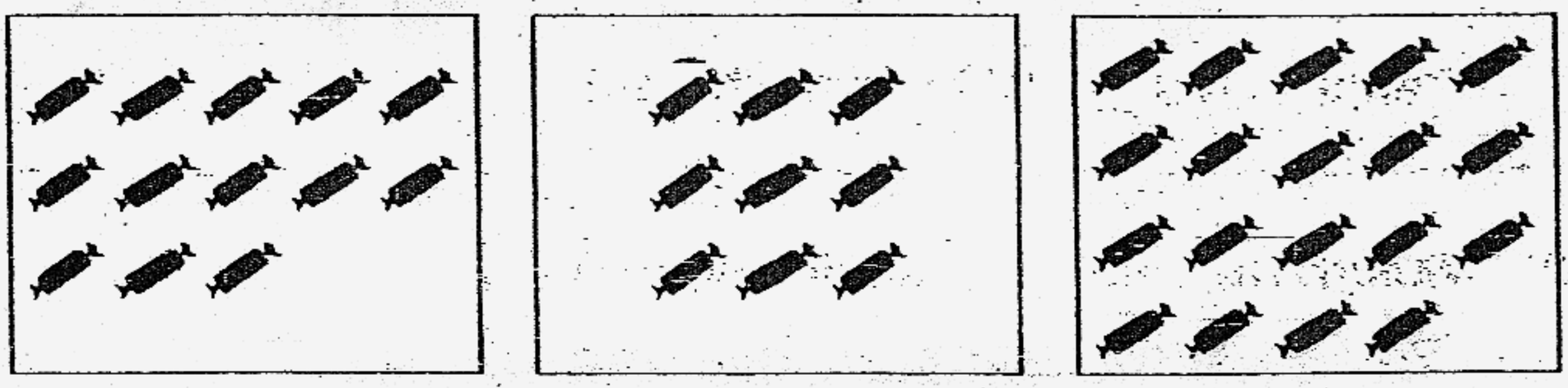

Fill in the blanks.

Set A Set B Set C

Set _____ has 4 more sweets than Set B.

Set A has _____ fewer sweets than Set C.

27 4

15.

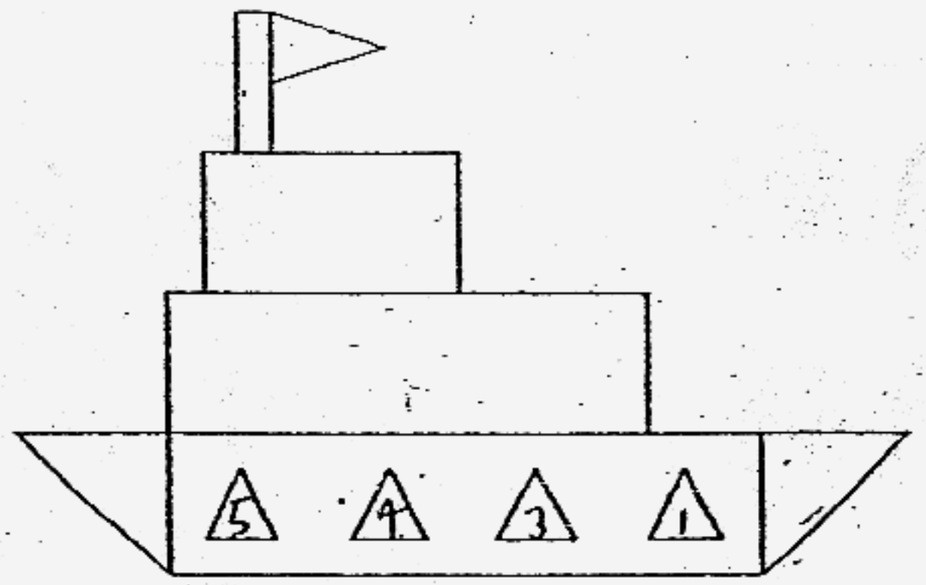

Look at the picture and fill in the blanks.

There are _____ rectangles and _____ triangles in the picture.

16.

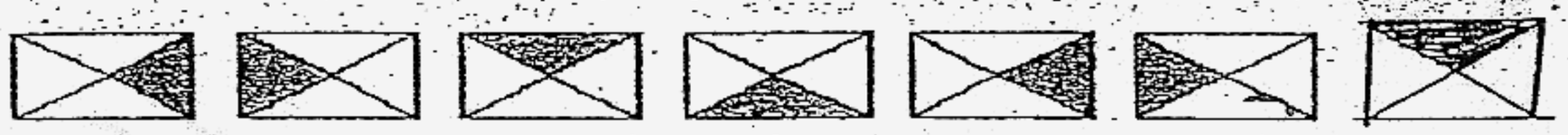

Complete the pattern by drawing the missing shape.

17.

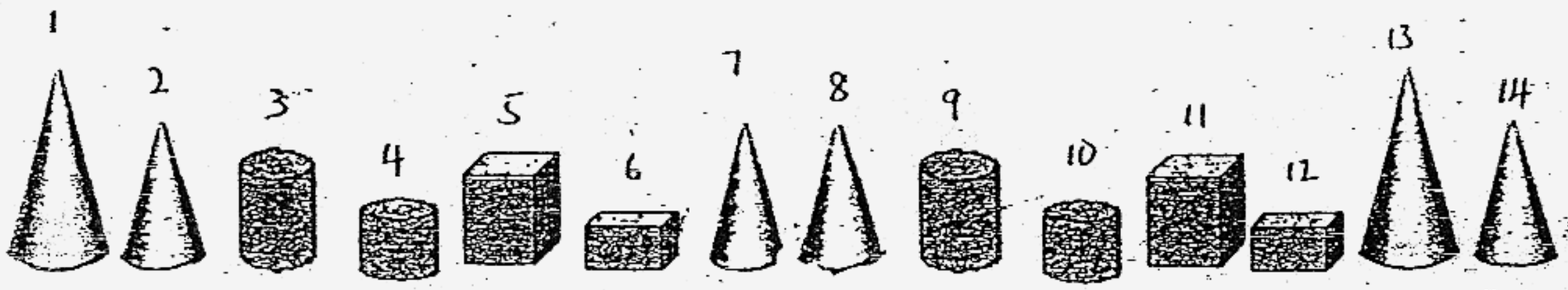

Circle the mistake in the pattern below.

6

28

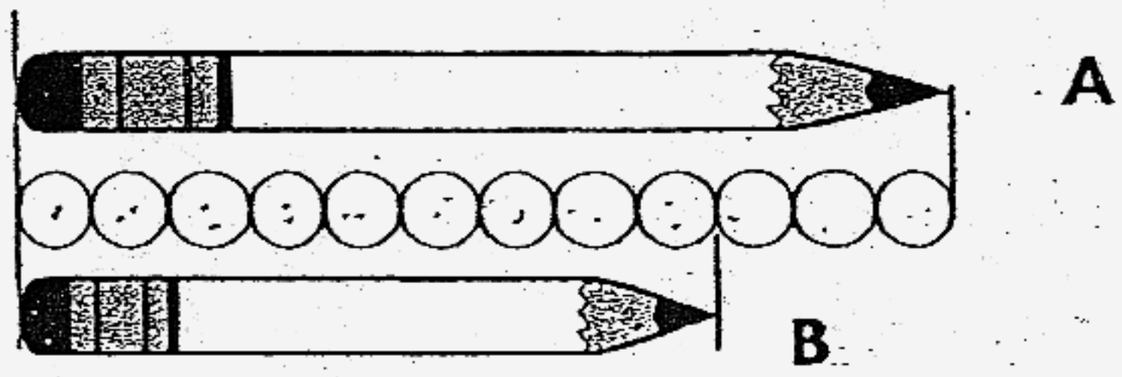

Look at the picture below and complete questions 18 and 19.

Take ◯ as 1 unit.

18. Pencil A is about _____ units long.

19. Pencil B is _____ units shorter than pencil A.

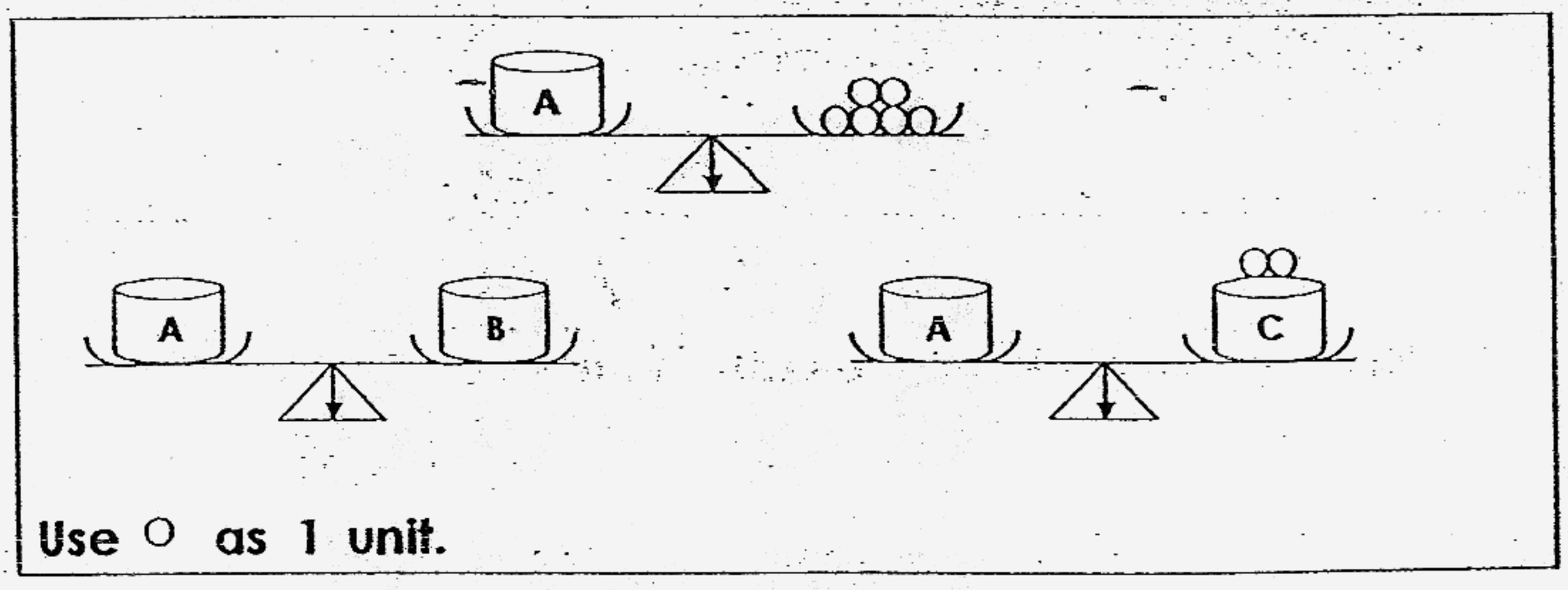

Look at the pictures carefully and answer questions 20 and 21.

20. The mass of Tin A is _____ units.

21. **Circle the correct answer.**

Tin B is (**lighter than, as heavy as , heavier than**) Tin C.

29

8

22.

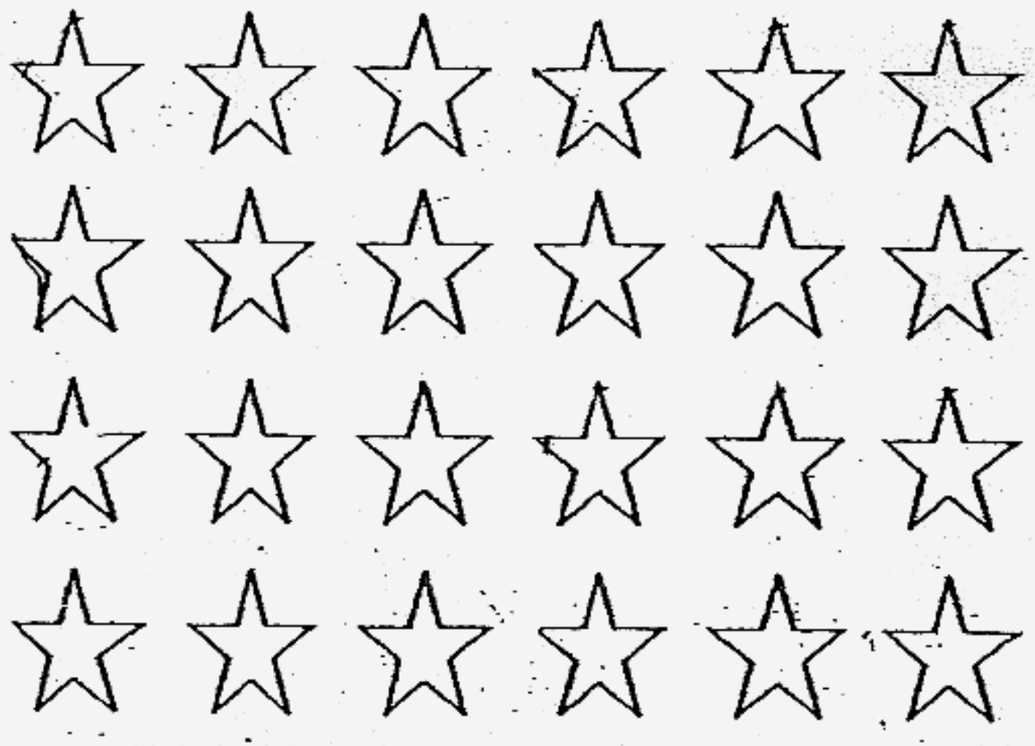

There are 24 stars.

Ring groups of 6.

There are _____ groups of 6 stars.

23.

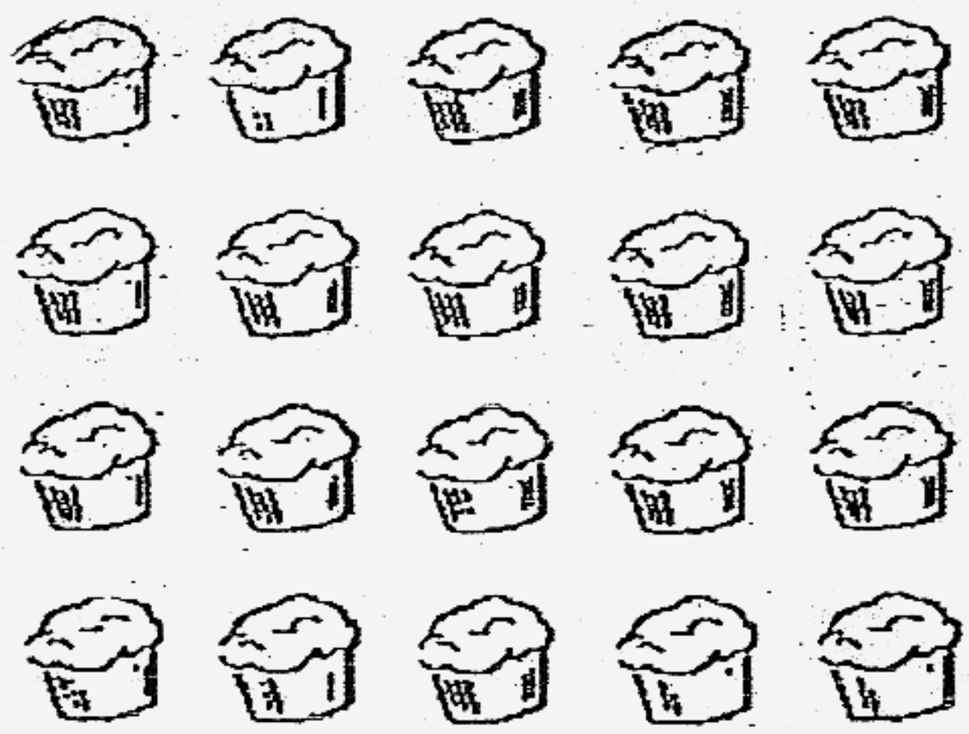

Look at the picture below. Fill in the blanks with the correct answers.

Mother bakes _____ muffins.

She puts them equally onto 4 plates.

There are _____ muffins on each plate.

30

4

24.

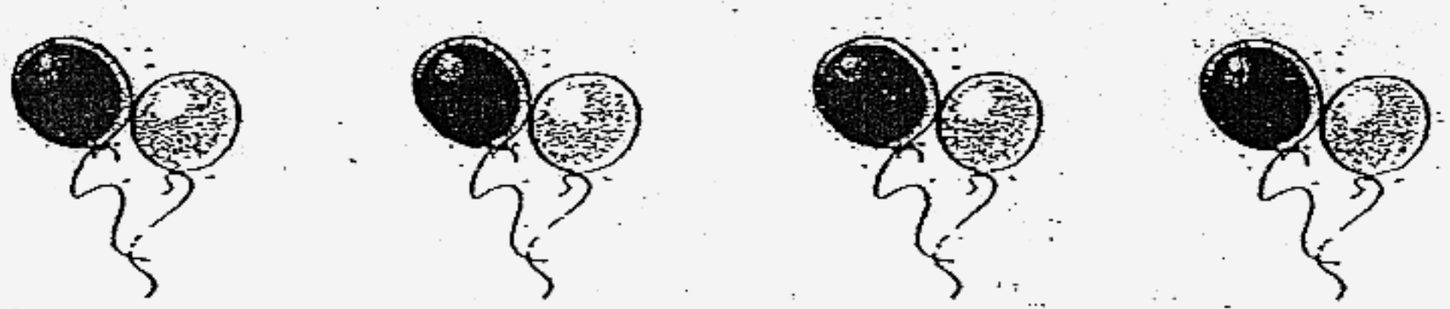

Write a multiplication sentence for the pictures below.

☐ x ☐ = ☐

25. Draw 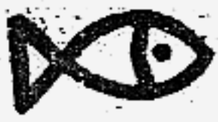 to show 3 groups of 6.

31

4

STAR ZEST HOME TUITION TEL 63845607

26.

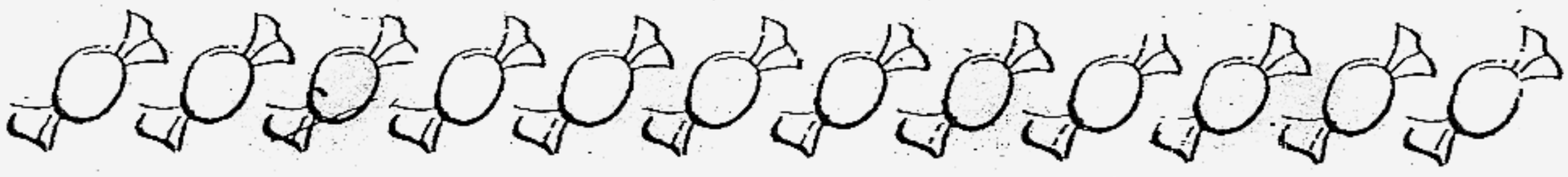

4 children share 12 sweets equally.
Ring the sweets to show the correct answer.

Each child gets _____ sweets.

27.

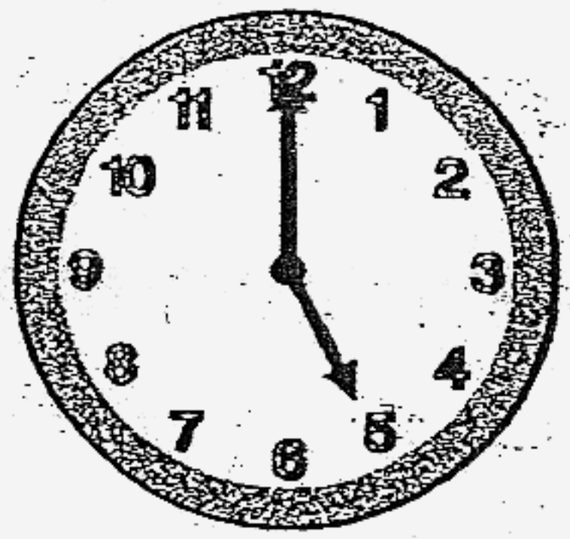

Look at the clock and fill in the blank.

It is now _____ o'clock.

28.

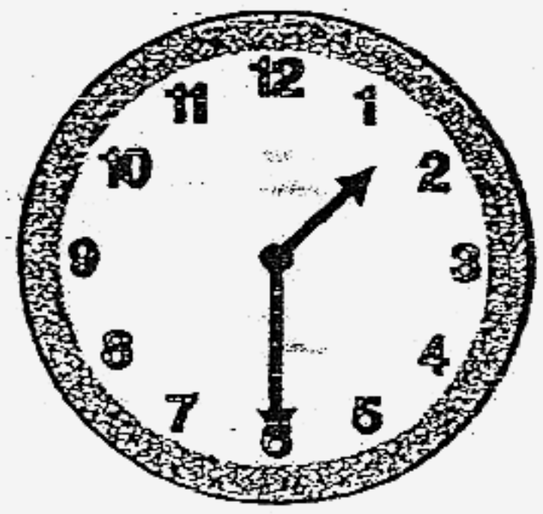

Match the clock to the correct time.

- half past 12
- half past 1
- half past 2

32

6

STAR ZEST HOME TUITION TEL 63845607

Section B: (13 x 2 marks)

For questions 29 and 30, use the numbers below to fill in the blanks.

37	71	64	28	56

29. The greatest number is _____.

30. _____ is greater than 28 but smaller than 56.

31. 100 = _____ tens

32. **Circle the two numbers that make 57.**

23	16	29	34	18

8

33

STAR ZEST HOME TUITION TEL 63845607

33. **Subtract** 3 tens 4 ones from 86.

The answer is _____.

34. What is the missing number in the box ?

$$\begin{array}{r} 3\ \ 8 \\ +\ \square\ \ 7 \\ \hline 6\ \ 5 \\ \hline \end{array}$$

35.

$$\begin{array}{r} \cancel{7}\ \ 12 \\ -2\ \ \ 6 \\ \hline \\ \hline \end{array}$$

36. 2 + 5 + 2 + 5 = _____ ___ × 2

37. 2 tens + 15 ones = _____

34

10

38. Match to the correct answer.

5 eights =

- 8 + 8 + 8 +8
- 5 x 8
- 5 + 8

39.

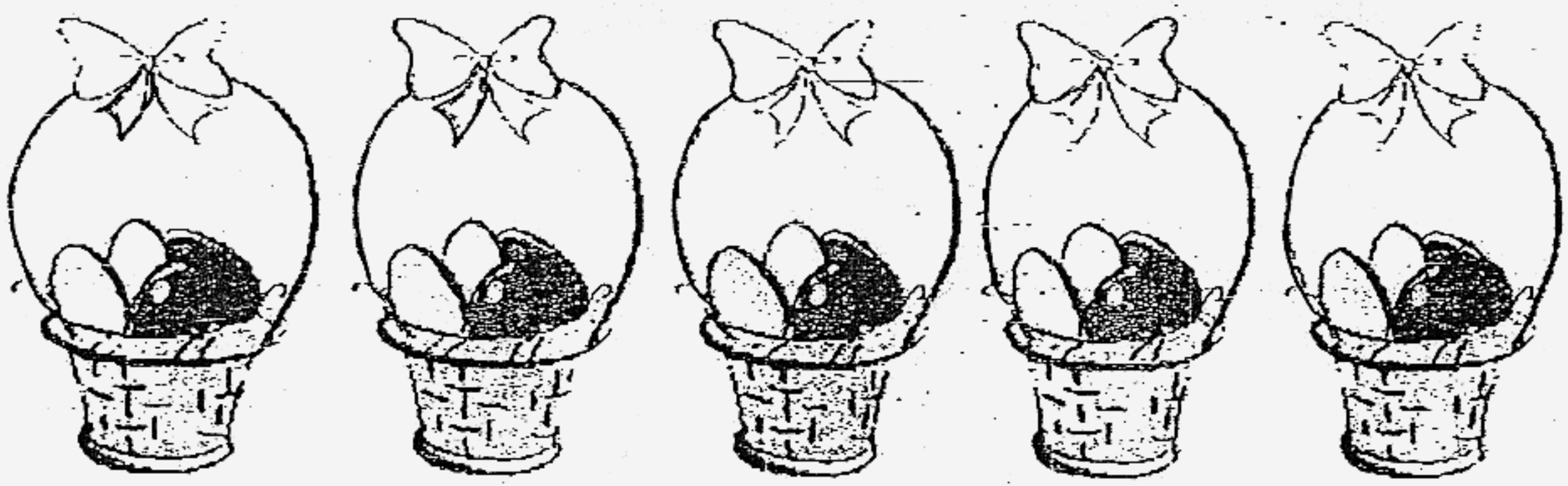

There are 4 eggs in each basket.
How many eggs are there in 5 baskets ?

_____ ◯ _____ = _____

35 / 4

40.

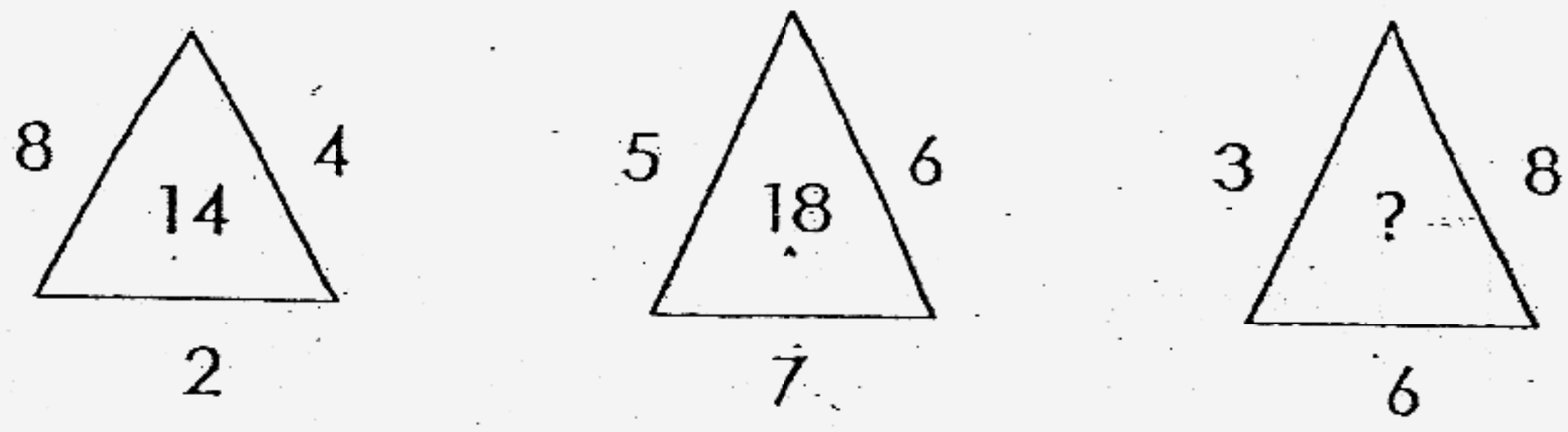

What is the missing number in the △ below ?

The missing number is _____.

41.

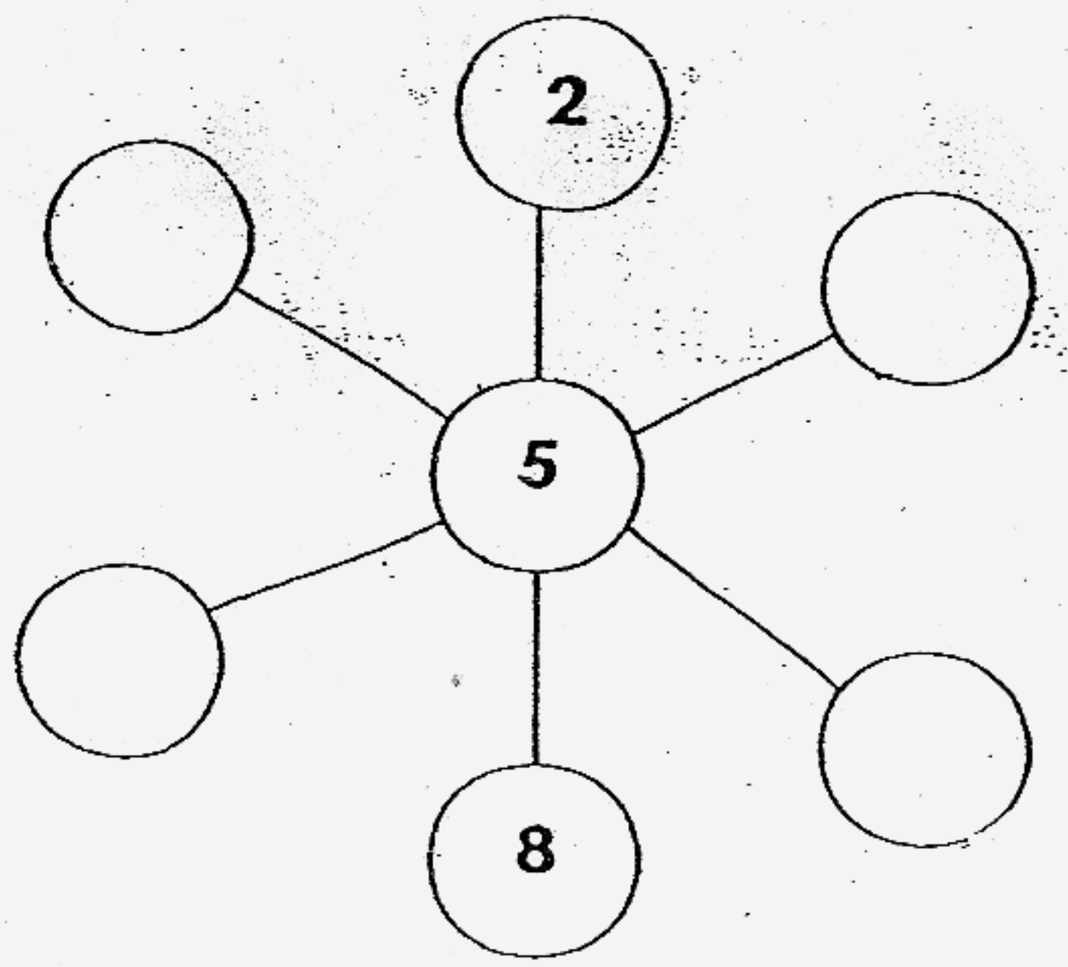

Fill the ○ with any of these numbers.

3	4	6	7

The numbers in each line must add up to 15.
For example, **2 + 5 + 8 = 15**
Use each number only once.

4

STAR ZEST HOME TUITION TEL 63845607

Section C: (6 x 3 marks)

Do these story sums.

---

42. Lily collected 9 stickers.
Amy collected 5 stickers and Joey collected 6 stickers.
How many stickers did the three girls collect altogether ?

_____ ◯ _____ ◯ _____ = _____

They collected _____ stickers altogether.

43. Tom and Dick have 18 marbles altogether.
8 of them are yellow and the rest are green.
How many marbles are green?

_____ ◯ _____ = _____

_____ marbles are green.

6

STAR ZEST HOME TUITION TEL 63845607

STAR ZEST HOME TUITION TEL 63845607

44. Mrs Lim bought 17 mangoes.
Mrs Tan bought 9 fewer mangoes than Mrs Lim.
How many mangoes did Mrs Tan buy ?

_____ ◯ _____ = _____

Mrs Tan bought _____ mangoes.

45.

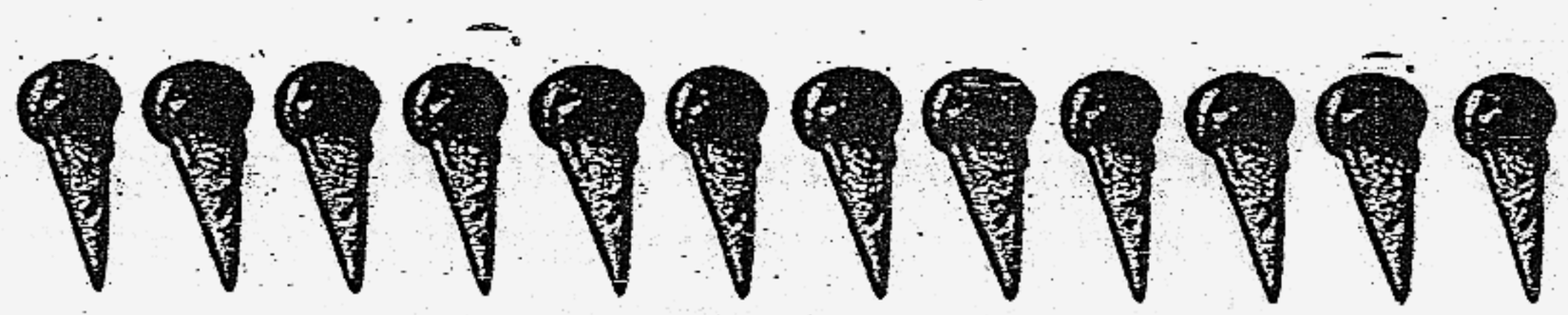

Write 3 multiplication sentences for the pictures below:

☐ × ☐ = ☐

☐ × ☐ = ☐

☐ × ☐ = ☐

6

STAR ZEST HOME TUITION TEL 63845607

46.

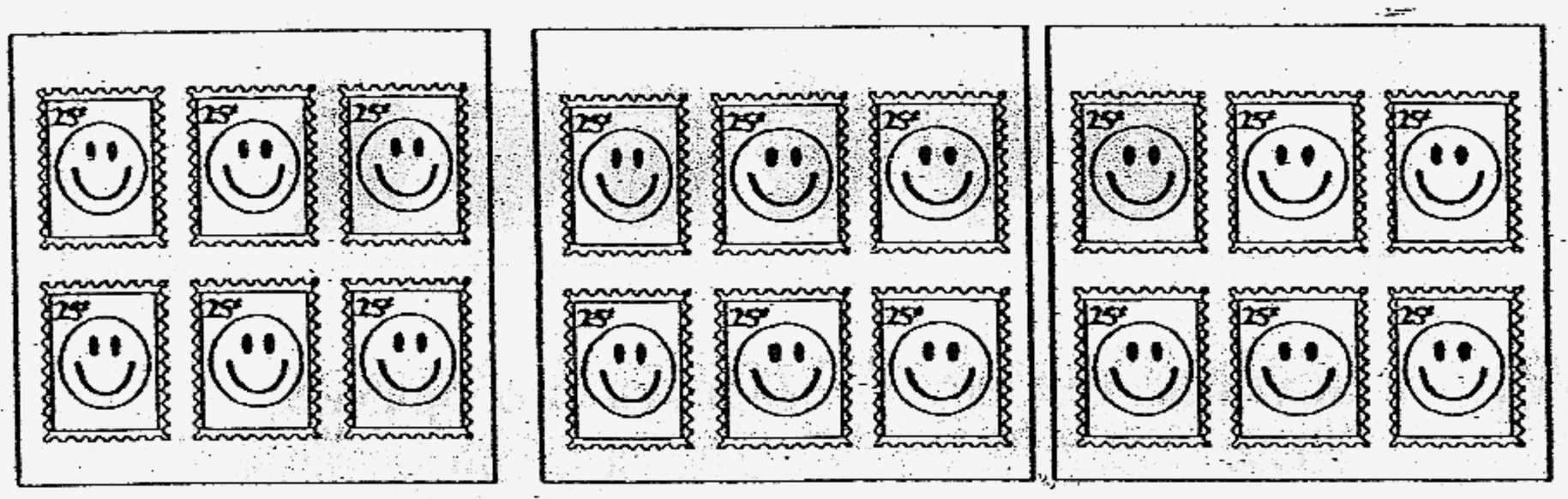

Gary has some stamps.
He puts them equally on 3 pages of his album.
If there are 6 stamps on each page, how many stamps does Gary have ?

_____ ◯ _____ = _____

Gary has _____ stamps.

3

47.

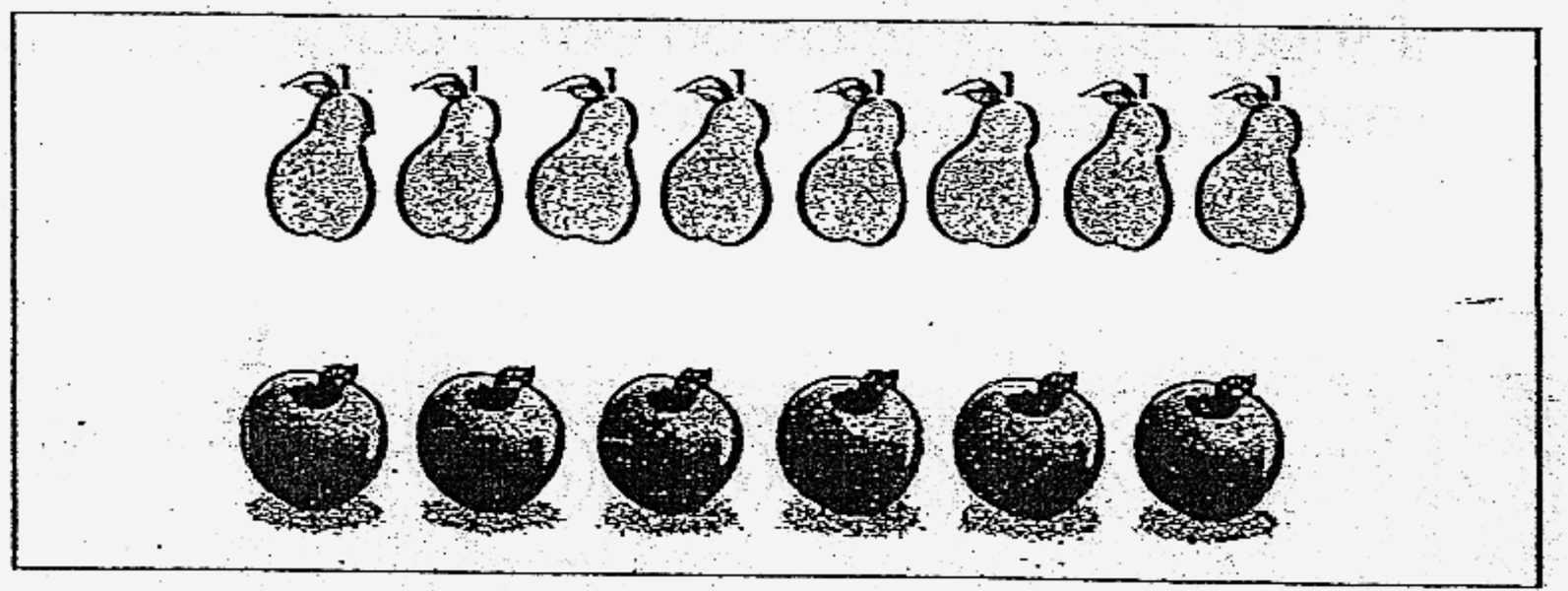

Answer questions 47a and 47b.

47a. Jamilah bought 8 pears and 6 apples.
How many fruits did she buy altogether ?

_____ ◯ _____ = _____

She bought _____ fruits altogether.

47b. Her family ate 5 pears.
How many fruits had she left ?

_____ ◯ _____ = _____

She had _____ fruits left.

~ End of Paper ~
Have you checked your work?

3

STAR ZEST HOME TUITION TEL 63845607

AI TONG PRIMARY SCHOOL - PRIMARY 1 MATHEMATICS 2007
SEMESTRAL ASSESSMENT (2)

1. 27,62
2. eleven
3. seventy-nine
4. 14,21,70,86,92
5. 44,52
6. 75,45
7. 8,3
8. 18
9. a)40 b)70
10. 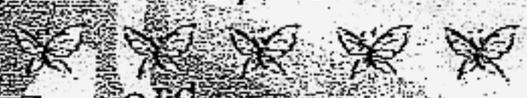
11. S, 2nd
12. 43
13. 13+7=20
14. A, 6
15. 4, 7
16. 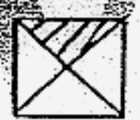
17. 7
18. 12
19. 3
20. 6
21. heavier than
22. 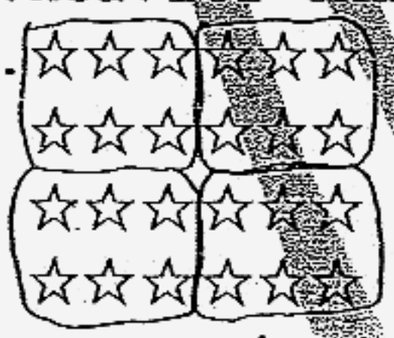

There are 4 groups of 6 stars.

23) 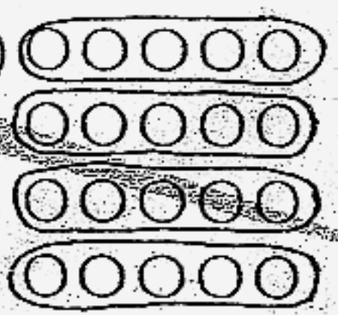

Mother bakes 20 muffins.
She puts them equally onto 4 plates.
There are 5 muffins on each plate.

24) 4x2=8

25) 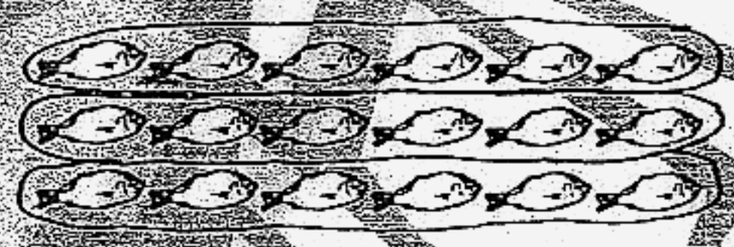

26) 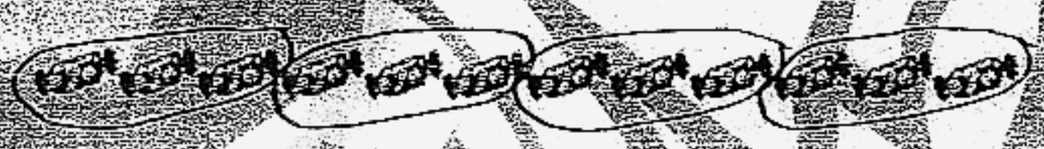

27) 5 o'clock

28) half past 1

29) 71

STAR ZEST HOME TUITION TEL 63845607

30) 37
31) 10
32) 23, 34
33) 52
34) 2
35) 46
36) 7
37) 35
38) 5x8
39) 5x4=20
40) 17

41)

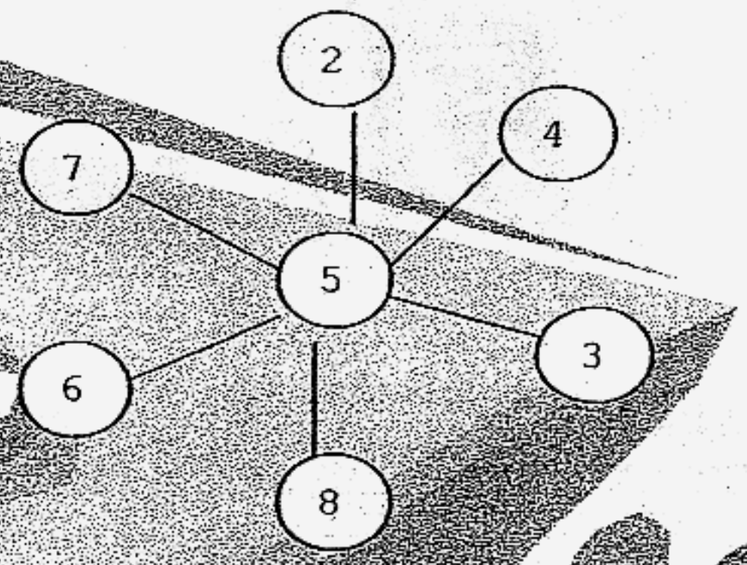

42) 9+5+6=20
They collected 20 stickers altogether

43) 18-8=10
10 marbles are green.

44) 17-9=8
Mrs Tan bought 8 mangoes.

45) 12x1=12
2x6 =12
3x4 =12

46) 3x6=18
Gary has 18 stamps.

47) a) 8+6=14
She bought 14 fruits altogether.

b) 14-5=9
She had 9 fruits left.