StudentBounty.com

DIRECTORATE FOR QUALITY AND STANDARDS IN EDUCATION
Department for Curriculum Management and eLearning
Educational Assessment Unit
Annual Examinations for Secondary Schools 2011

Tra

FORM 1 **TEXTILES STUDIES** **TIME: 1h 30min**

Name: _____ **Class:** _____

1.

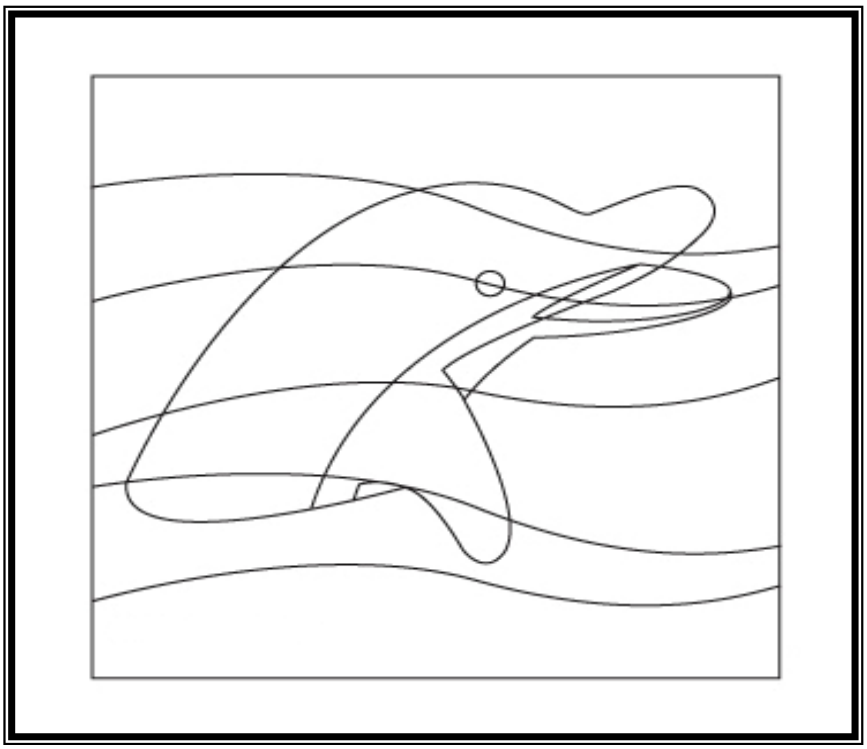

This is a picture found on the internet and suitable to make into a collage for a child's room. Explain by labelling on the picture, how you would make it up creatively, using your own ideas.

a. Give a name to the collage.

_____ (1 mark)

b. Which fabric would you use for the background?

_____ (2 marks)

c. What would you use to make the waves and the dolphin?

_____

_____ (2 marks)

d. Draw **two** simple stitches you can use to make up the collage. *(Draw and name these on the picture.)(*Marks will be awarded for neatness) (2, 2 marks)

e. Finally colour your picture taking care not to cover your handwriting. (5 marks)

f. Suggest another item where this design can be used in the child's room.

_____ (1 mark)

www.StudentBounty.com
Homework Help & Pastpapers

StudentBounty.com

2. At school this year, you designed a Christmas stocking.

a.

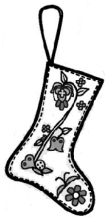

Using the stocking template below, fill in the Christmas stocking you made showing all de and decorations. An idea has been given to help you. *(Marks will be given for neatness)*

(4 marks)

b. Draw **two** stitches you would use to decorate the stocking. Name each stitch used.

*(Draw and name these on the stocking template and use **different stitches** than those used in **question 1, page1**)* (2, 2 marks)

c. Name the fabric you would use to make the stocking.

_____ (1 mark)

d. Why did you use this fabric?

_____

_____ (2 marks)

www.StudentBounty.com
Homework Help & Pastpapers

StudentBounty.com

3. You used temporary stitches to make your stocking.

a.

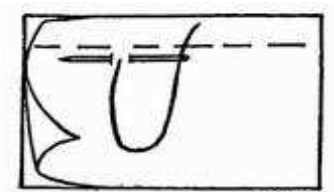

Name the temporary stitch in the diagram. (1

b. Draw and name **two** other temporary stitches.

c. Temporary stitches are _____

(1 mark)

Name: _____ _____ _____

(2, 1, 2, 1 marks)

4.

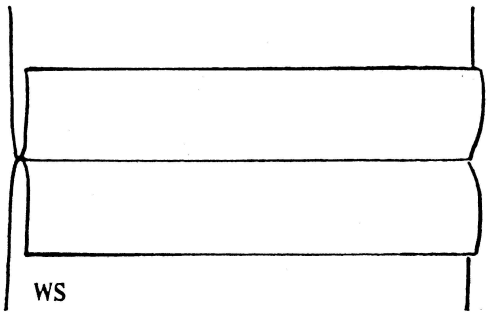

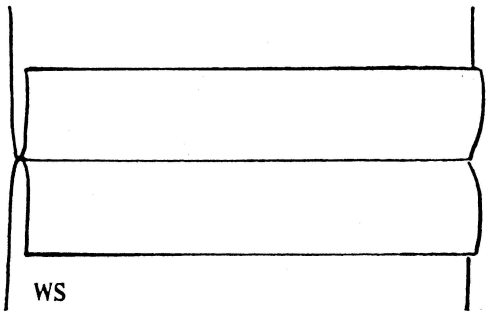

Draw and name **two** ways of neatening the plain seam.

Name: _____ _____ (2, 2 marks)

5. The colour wheel is very important for a designer.

a.

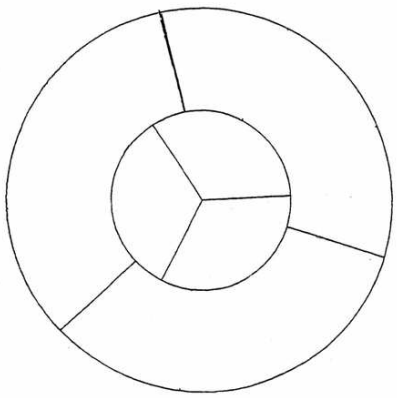

Fill in the primary and secondary colours of the colour wheel below. (3, 3 marks)

b. Fabric can be coloured using tea. What colour would the fabric take after using this product?

_____ (1 mark)

c. Name **one** other natural product that can be used to colour fabric. Name the colour obtained with this method.

Product _____ Resulting colour _____

(1, 1 marks)

www.StudentBounty.com
Homework Help & Pastpapers

StudentBounty.com

6a. Name the tools in the picture and say which kind of tool they belong to. (*The first one is done for you.*)

	Tape measure	Measuring tool
	_____	_____
	_____	_____ (4 marks)

b.

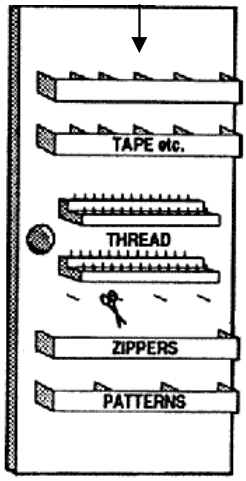

A dress form is used for _____

In the storage unit we store: *(look at the picture to help you)*

(i) _____

(ii) _____

(iii) _____

What would you store in the top shelf marked with an arrow?

_____

A full length mirror is used to _____

_____ (2, 3, 1, 2 marks)

c.

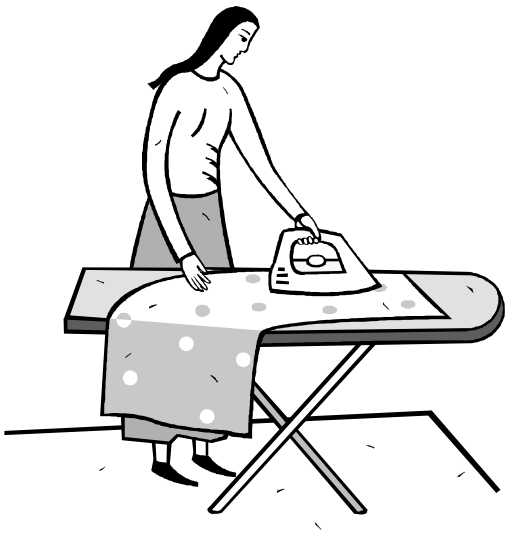

Name **three** pressing tools found in the needlework room. Give the use of each tool.

(i) **Name** _____

Use _____

_____

(ii) **Name** _____

Use _____

_____

(iii) **Name** _____

Use _____

_____ (3, 6 marks)

www.StudentBounty.com
Homework Help & Pastpapers

StudentBounty.com

d. Write **three** safety rules you should follow when ironing or pressing garments at home/school.

(i) _____

_____

(ii) _____

_____

(iii) _____

_____

(2, 2, 2 marks)

7a.

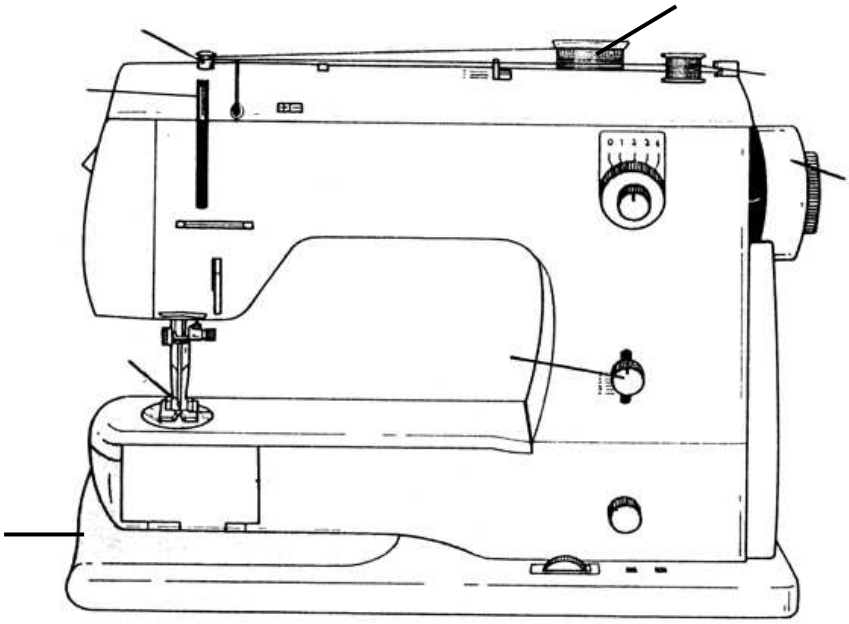

Name **four** of the marked parts of the sewing machine in the diagram.

b. Give the use of each part.

(4, 4 marks)

	Name	**Use**
(i)	_____	_____
(ii)	_____	_____
(iii)	_____	_____
(iv)	_____	_____

8. When buying a sewing machine, the consumer has a right to a guarantee.

Name **one** other right the consumer is entitled to (*should be given*).

_____

_____

(2 marks)

www.StudentBounty.com
Homework Help & Pastpapers

StudentBounty.com

9. A young fashion designer wants to create a range of sportswear for teenagers.

a.

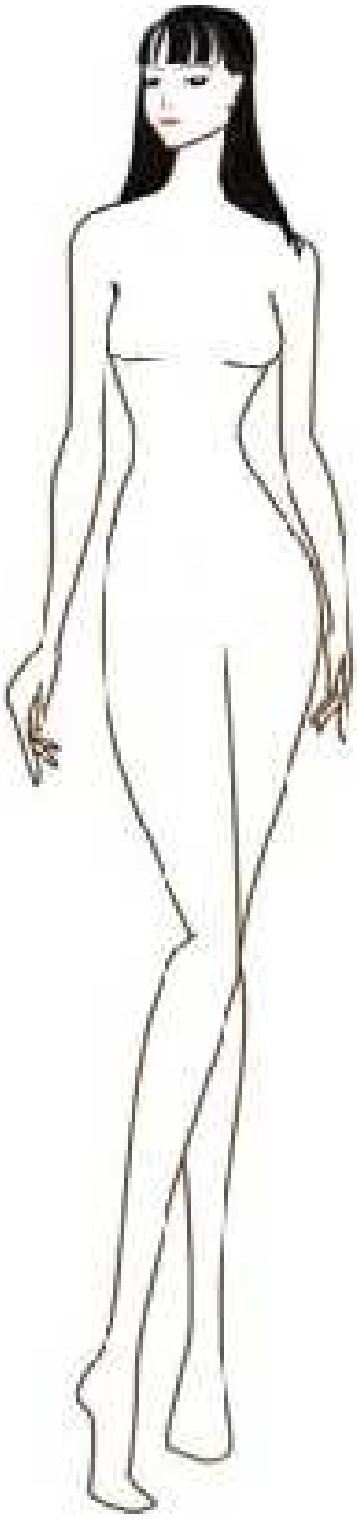

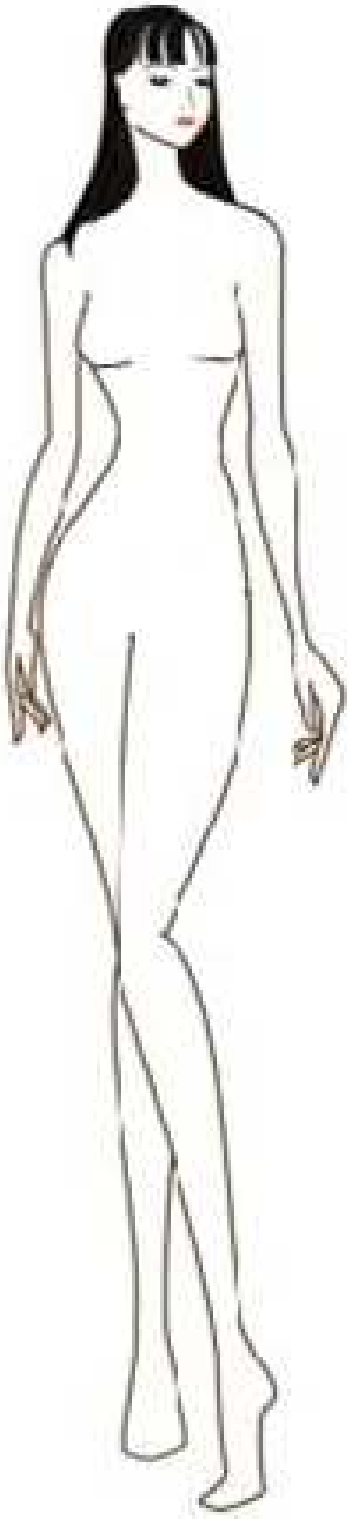

Using the figure templates below, draw **two** sports outfits which you think the young desig
should include in her range. (4, 4 ma

b. On your designs, label the style features. (2, 2 marks)

c. Colour your designs (2, 2 marks)

www.StudentBounty.com
Homework Help & Pastpapers