StudentBounty.com

DIRECTORATE FOR QUALITY AND STANDARDS IN EDUCATION
Department for Curriculum Management and eLearning
Educational Assessment Unit
Annual Examinations for Secondary Schools 2010

Tra

FORM 3 **TEXTILES STUDIES** **TIME: 1h 30min**

Name: _____ **Class:** _____

1a.

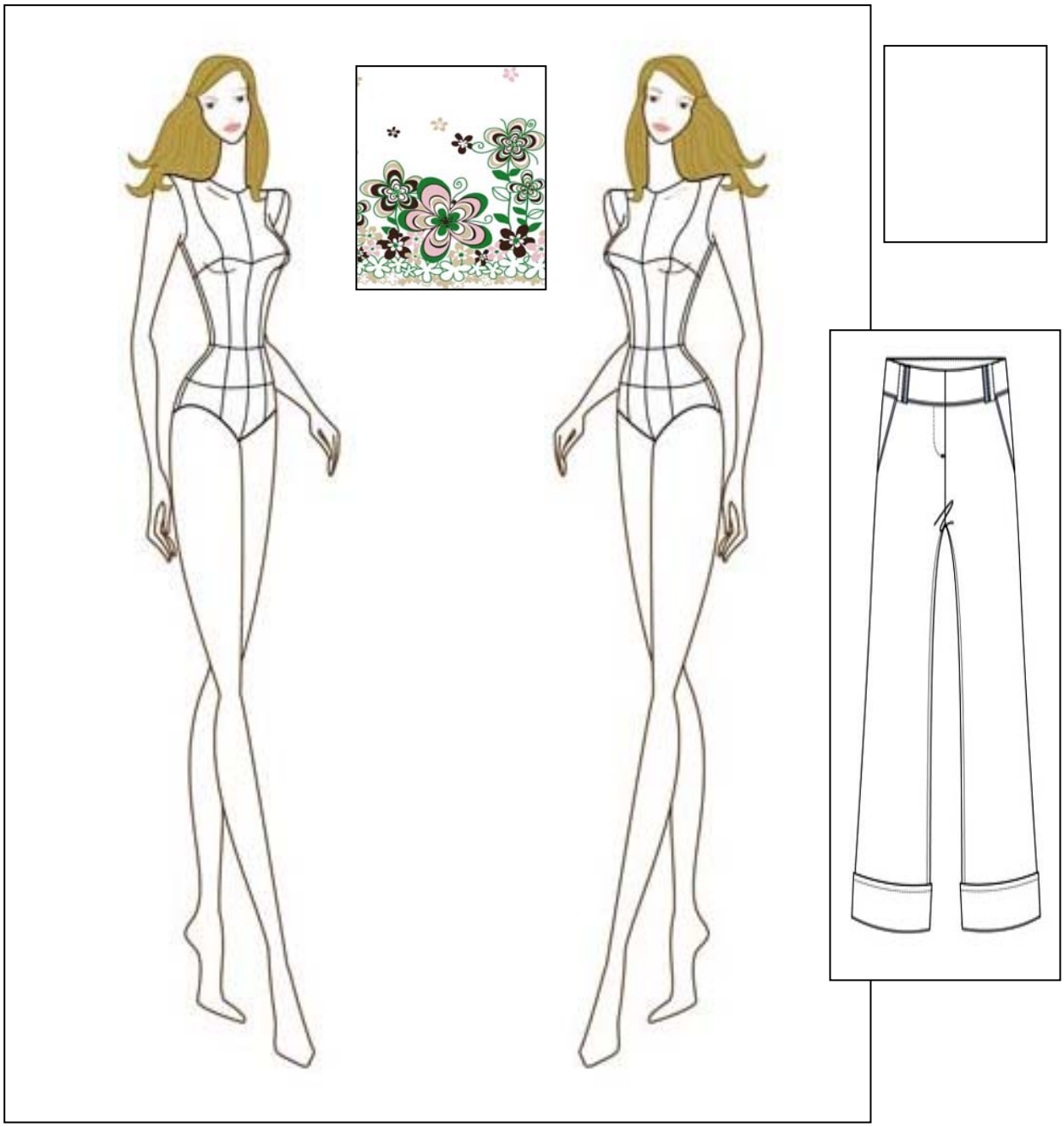

Using the templates below, design **two** pairs of trousers suitable for a casual occasion. Each trouser must have a pocket. Look at the example to help you.
b. Sketch a top to match with each trouser.
c. Colour your designs.
d. The box shows a sample of a fabric which can be used for the trousers. Draw another fabric in the empty box provided. (3, 3, 3, 3, 4, 2 marks)

www.StudentBounty.com
Homework Help & Pastpapers

StudentBounty.com

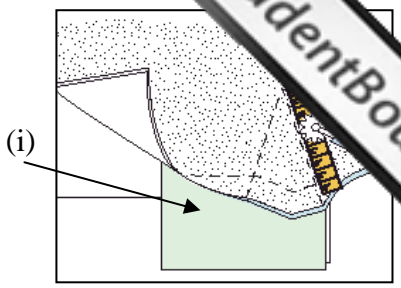

2a. Name the marking tools shown in the diagram.

(i) Tracing P __ __ __ __

(ii) Tracing W__ __ __ __ (2 marks)

b. Name and draw **two** other methods of marking.

Name (i) _____ (ii) _____

(2, 2 marks)

c. Name these **two** common pattern markings. Give the meaning of each marking

An example has been done for you.

Name	**Marking/Symbol**	**Meaning**
Straight grain	→	Put parallel to selvedge
D __ __ __		Shows _____
F __ __ __	__ __ __ __ __ __ __	Put pattern _____

(2, 2 marks)

3a.

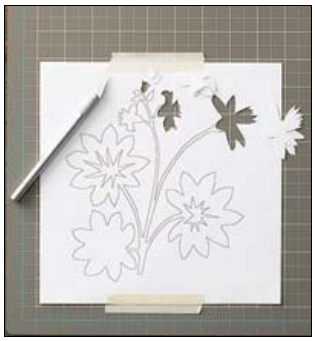

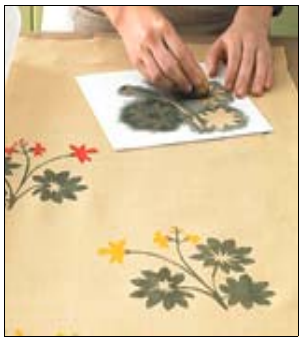

With the help of these pictures, fill in the missing words to explain how to prepare and use a stencil to decorate a cushion,

Plastic, design, dry, stencil, colour, cut

(i) Draw or trace d__ __ __ __ __ on plastic film or waterproof paper.

(ii) C__ __ out design with a sharp tool.

(iii) Place p__ __ __ __ __ __ under fabric to protect surface from paints.

(iv) Fix stencil to fabric using tape so it does not move when applying c__ __ __ __ __.

(v) Prepare paints and apply leaving each colour to d __ __ slightly before applying other colours.

(vi) Lift off s__ __ __ __ __ __ sharply to avoid smudging and leave to dry. (6 marks)

www.StudentBounty.com
Homework Help & Pastpapers

StudentBounty.com

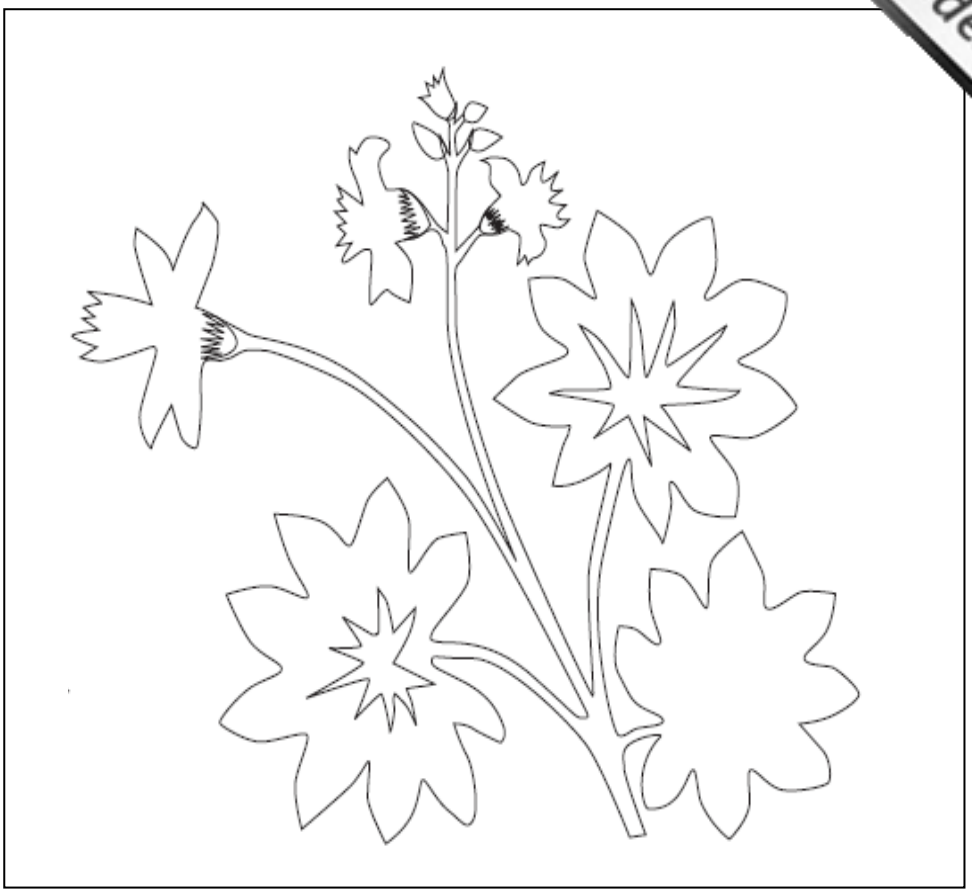

The picture shows the stencil pattern used for the cushion.

b. On the pattern, draw **three** embroidery stitches you can use to decorate your design. Show clearly where you would use each stitch. Name the stitches used. (3, 3 marks)

c. **One** other way of colouring fabric is _____. (1 mark)

d. List **three** safety rules that need to be observed when colouring fabrics.

(i) _____

(ii) _____

(iii) _____ (3 marks)

The fabric used for the cushion needs to be absorbent.

e. Name a suitable fabric that can be used for this cushion.

_____ (1 mark)

f. List **two** other properties of this fabric.

_____

_____ (2 marks)

g. List **three** things you need to make this cushion.

(i) _____

(ii) _____

(iii) _____ (3 marks)

www.StudentBounty.com
Homework Help & Pastpapers

StudentBounty.com

4a.

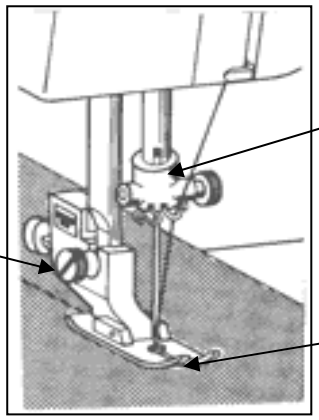

Name the **three** marked parts of the sewing machine in the picture.

(i) _____

(ii) _____

(iii) _____

(3 marks)

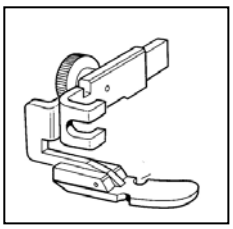

b. Name the sewing machine attachment in the picture.

Z __ __ __ __ __ Foot. (1 mark)

c. What is the use of this attachment?

_____

_____ (2 marks)

d. List **three** points to keep in mind when using a sewing machine to keep it in good working order.

(i) _____

(ii) _____

(iii) _____

(3 marks)

e.

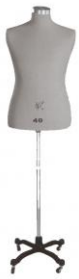

Name and give the use of the piece of equipment in the picture.

Name _____

Use _____

_____ (1, 2 marks)

f.

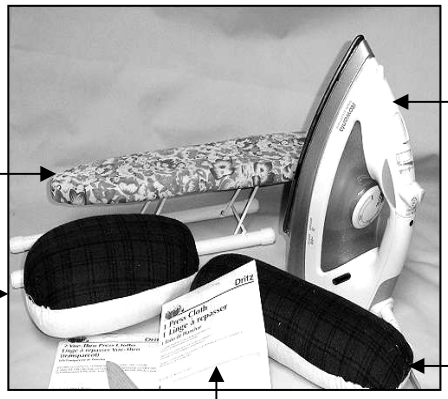

Name **two** pressing tools from the picture.

Give the use of each tool. An example has been done for you.

_____

_____

_____

_____

_____

_____

_____

_____

Pressing cloth

Used for ironing to prevent shine (2, 2 marks)

www.StudentBounty.com
Homework Help & Pastpapers

StudentBounty.com

5. Seams are used to stitch fabric pieces together.

a.

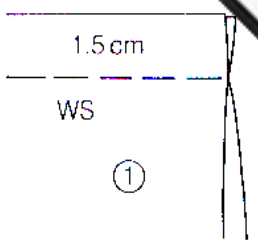

Name the seam shown in the diagrams.

O __ __ __ S __ __ __ (1 ma

b. Explain in **five** simple steps how to work the seam.

(i) _____

(ii) _____

(iii) _____

(iv) _____

(v) _____

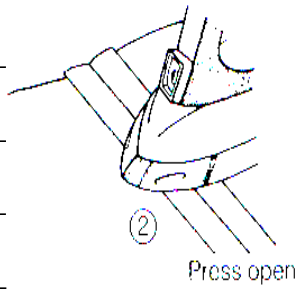

(5 marks)

c. Draw diagrams and name **two** methods of neatening this seam.

Name _____ **Name** _____ (2, 2, 1, 1 marks)

This pocket is often used on jeans.

d.

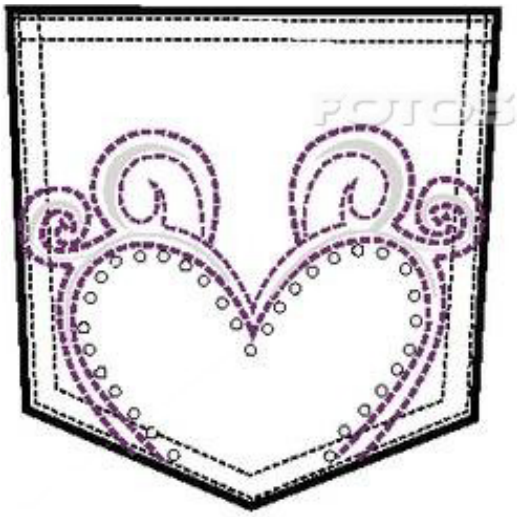

Name the pocket. _____ (1 mark)

e. With notes and diagrams, explain how you would make the pocket.

(i) Cut out pocket and work motif using machine embroidery.

(ii) Mark _____.

(iii) Tack and _____ using a twin needle.

(iv) Hem edges of _____

_____.

(v) Attach to trouser using a twin needle and _____.

(4 marks)

f. What can be added to the design to make it more attractive? Give **two** ideas.

(i) _____

(ii) _____ (2 marks)

www.StudentBounty.com
Homework Help & Pastpapers

StudentBounty.com

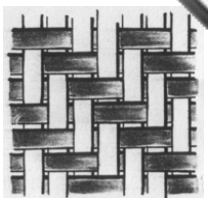

Jeans are made from a cotton fabric made with a twill weave.

g. Name this cotton fabric. D __ __ __ __.

h. Draw **two** other types of weave and name each weave.

(i) _____

(ii) _____ (i) (ii)

(2, 2 marks)

6. Cotton is a natural fibre.

a. List **three** properties of cotton.

_____

_____

_____ (3 marks)

b. Name an experiment you have done in class to find out **one** property of cotton.

_____ (1 mark)

c. Using notes and a diagram, explain how you would carry out this experiment.

Diagram **Notes**

_____

_____

_____

_____ (2, 4 marks)

www.StudentBounty.com
Homework Help & Pastpapers