StudentBounty.com

DIRECTORATE FOR QUALITY AND STANDARDS IN EDUCATION
Department for Curriculum Management and eLearning
Educational Assessment Unit
**Annual Examinations for Secondary Schools 2011**

Tra

**FORM 1** **TEXTILES STUDIES** **TIME: 1h 30min**

**Name:** _____ **Class:** _____

1.

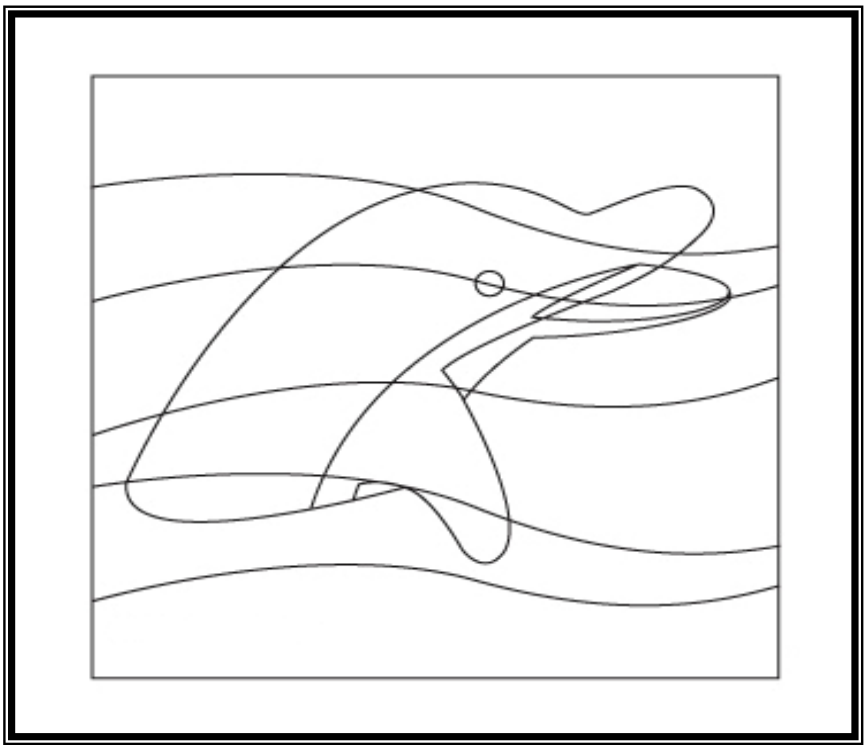

Below is a picture of a collage.

   Show by labelling on the picture, how you would make it up using your own ideas.

a. Where would you put this collage?

   _____ (1 mark)

b. Name a fabric you can use for the background.

   _____ (2 marks)

c. What would you use to make the waves and the dolphin?

   _____

   _____ (2 marks)

d. On the picture, draw **two** simple stitches you can use to make up the collage. *(Marks will be awarded for neatness)* (2, 2 marks)

e. Finally colour your picture taking care not to cover your handwriting. (5 marks)

f. Suggest another item on which you can use this design.

   _____ (1 mark)

www.StudentBounty.com
Homework Help & Pastpapers

StudentBounty.com

2.

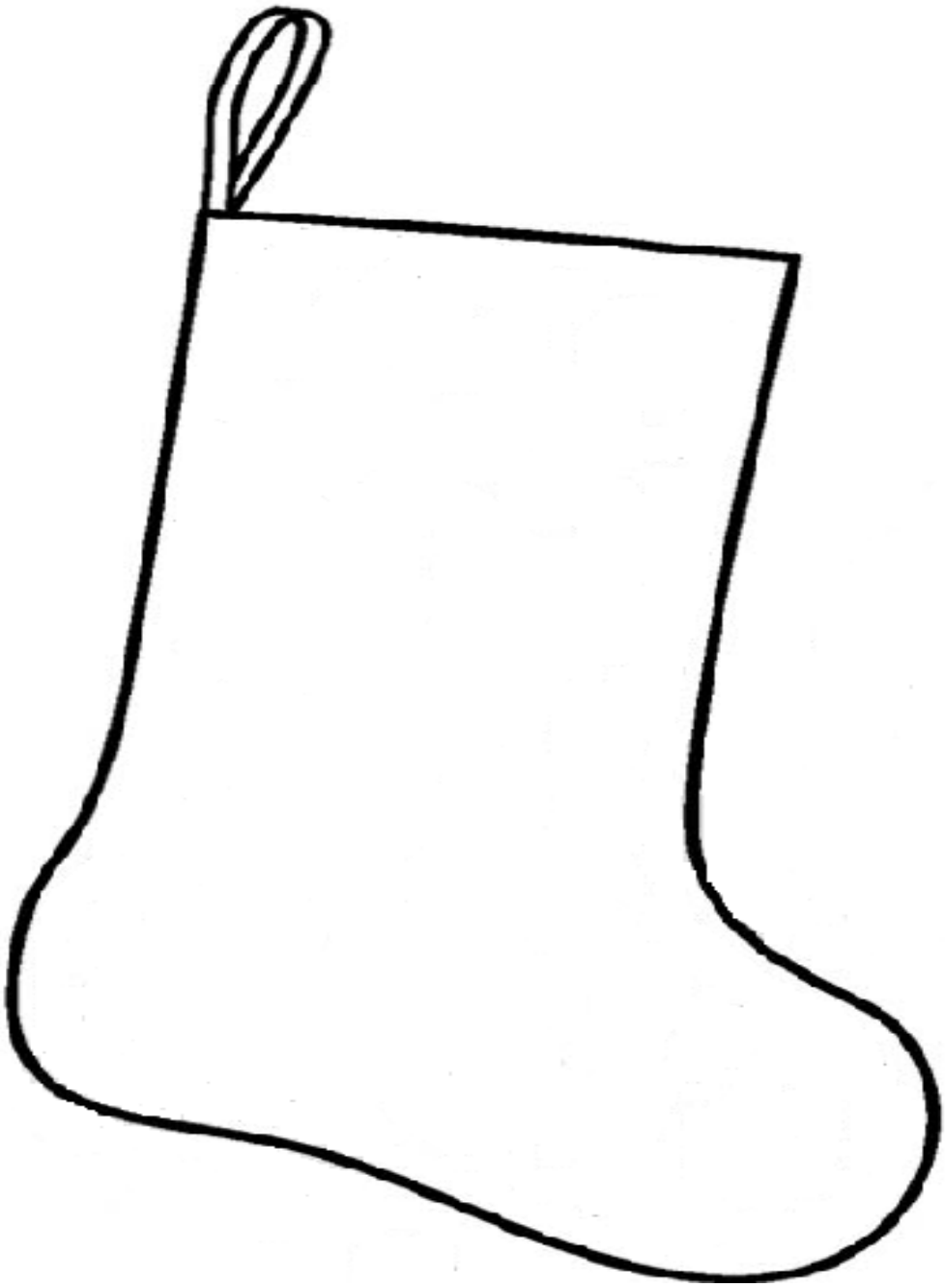

At school this year, you made a Christmas stocking.

a. On the stocking template below, fill in the Christmas stocking you made showing all dec
An idea has been given to help you. *(Marks will be given for neatness)* (4 ma

b. Draw **two** other stitches (different from those in **question 1, page 1**), you would use to decorate the stocking. Name each stitch used. (2, 2 marks)

c. Name the fabric you would used for the stocking.

_____ (1 mark)

d. Give a reason for your choice.

_____

_____ (2 marks)

www.StudentBounty.com
Homework Help & Pastpapers

StudentBounty.com

3a.

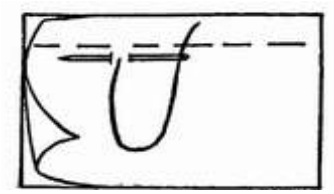

Name the temporary stitch in the diagram.

b. Draw and name **two** other temporary stitches.

c. Temporary stitches are r __ __ __ __ __ __ after permanent stitches have been worked.

(1 mark)

**Name**: E __ __ __ tacking _____ tacking _____ tacking

(2, 1, 2, 1 marks)

4.

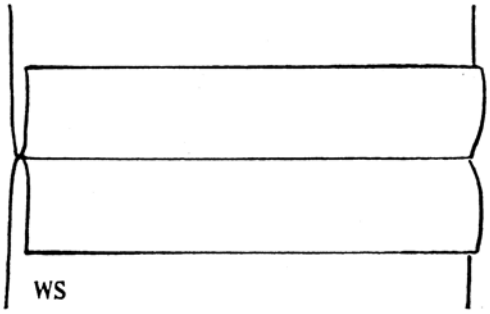

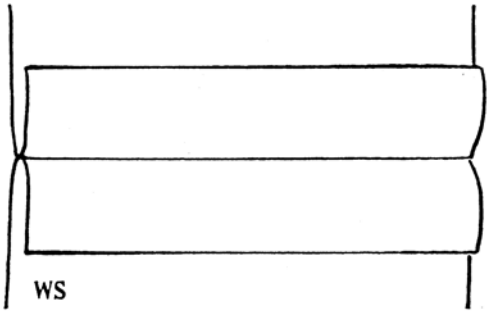

Draw and name **two** ways of neatening the plain seam.

**Name**: _____ _____ (2, 2 marks)

5a.

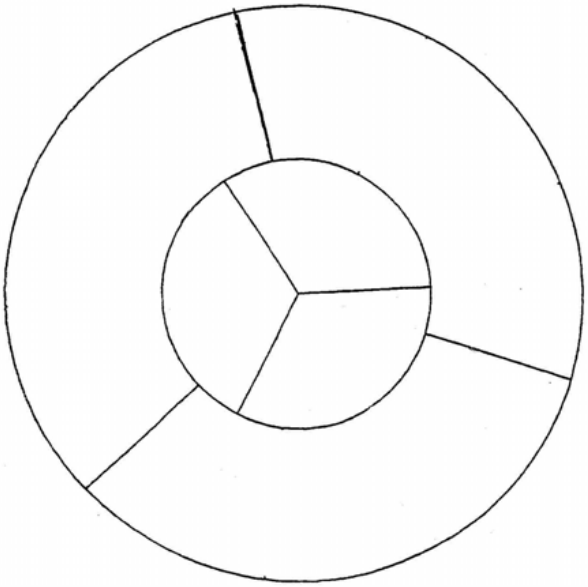

Fill in the primary and secondary colours of the colour wheel below. (3, 3 marks)

b. Fabric can be coloured using tea.

Name **two** other natural ways of colouring fabric.

(i) _____ (ii) _____

(1, 1 marks)

www.StudentBounty.com
Homework Help & Pastpapers

StudentBounty.com

6a. Name the tools in the picture. Say which kind of tool they belong to.

(*The first **one** has been done for you.*)

| | Tape measure | Measuring tool |
|---|---|---|
| | C __ __ __ __ __ __ out shears | _____ |
| | T __ __ __ __ __ __ | _____ (4 marks) |

b.

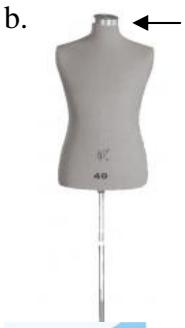

A dress form is used for _____

In the storage unit we store: *(look at the picture to help you)*

(i) _____

(ii) _____

(iii) _____

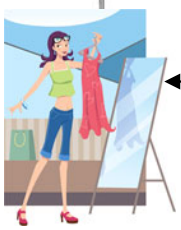

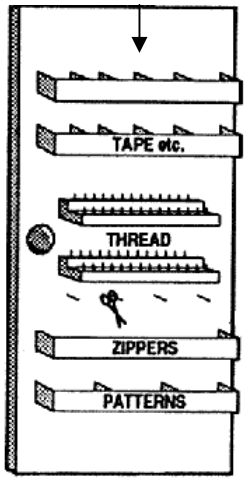

A full length mirror is used to _____

_____

(2, 3, 2 marks)

c.

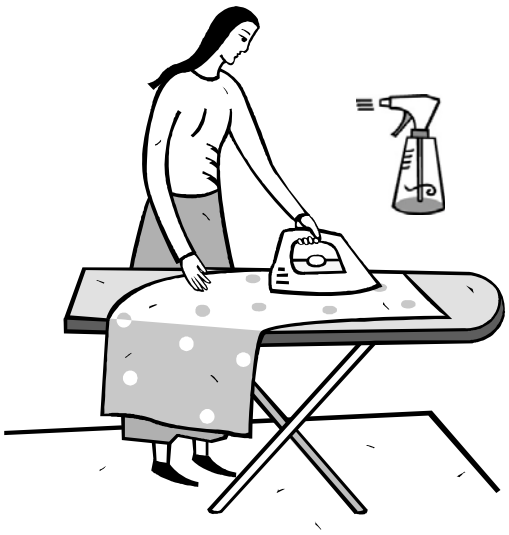

Name the **three** pressing tools in the picture. Give the use of each tool.

(i) **Name** _____

**Use** _____

_____

(ii) **Name** _____

**Use** _____

_____

(iii)**Name** _____

**Use** _____

_____ (3, 6 marks)

www.StudentBounty.com
Homework Help & Pastpapers

StudentBounty.com

d. Write **three** safety rules you should follow when ironing.

(i) _____

_____

(ii) _____

_____

(iii) _____

_____

(2, 2, 2 marks)

7a.

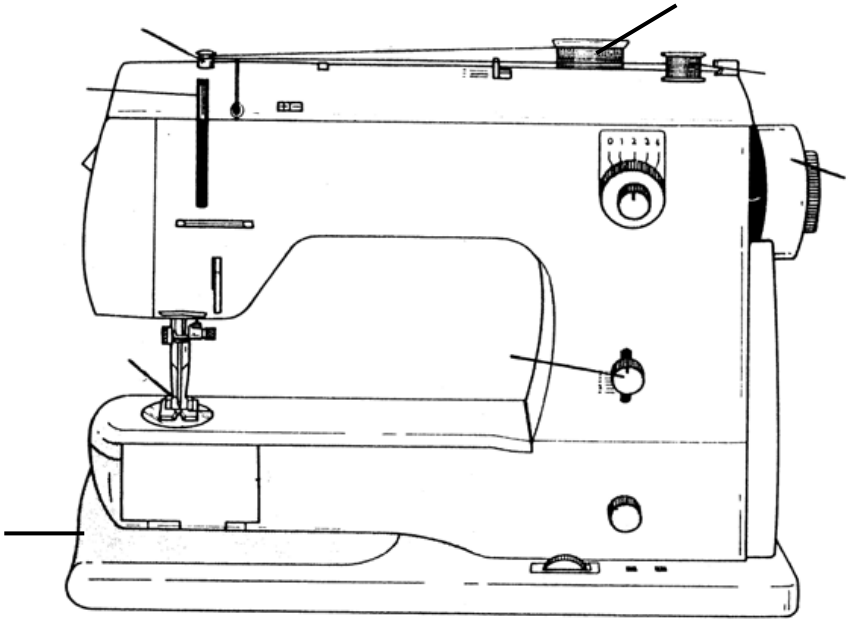

Name **four** of the marked parts of the sewing machine in the diagram.

b. Give the use of each part.

(4, 4 marks)

| | **Name** | **Use** |
|---|---|---|
| (i) | _____ | _____ |
| (ii) | _____ | _____ |
| (iii) | _____ | _____ |
| (iv) | _____ | _____ |

8. When buying a sewing machine, the consumer has a right to a guarantee.

Name **one** other right the consumer should be given.

_____

_____

(2 marks)

www.StudentBounty.com
Homework Help & Pastpapers

StudentBounty.com

9a.

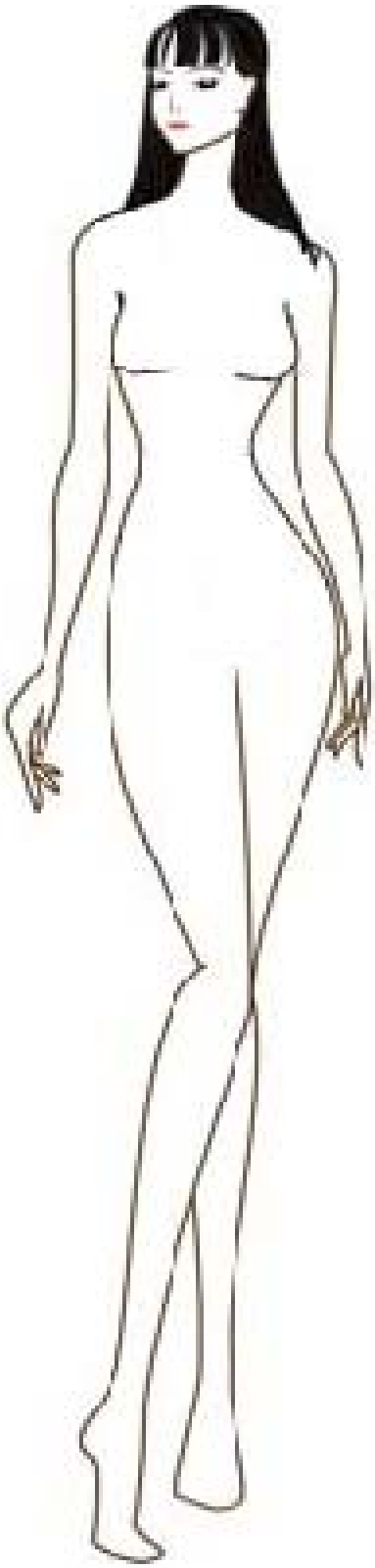

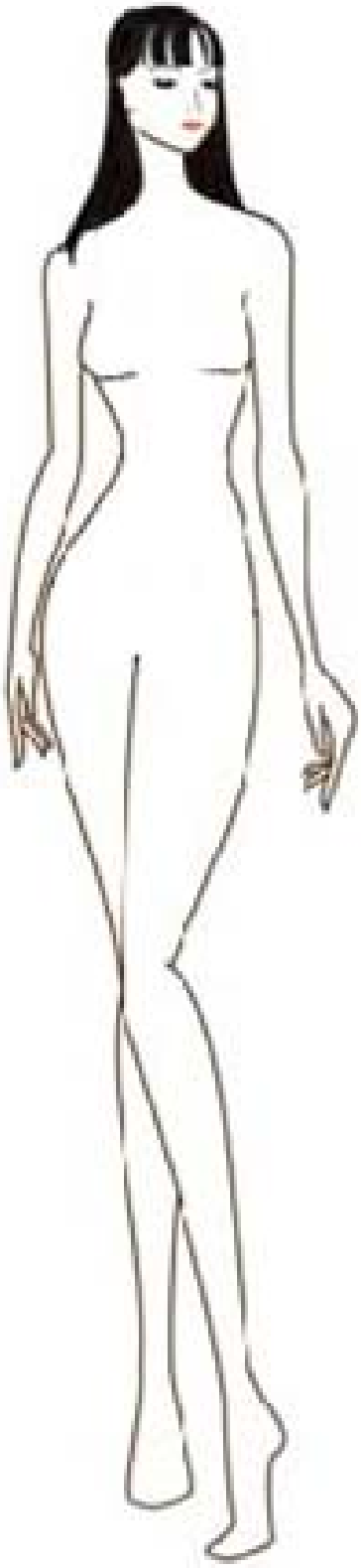

Using the figure templates below, draw **two** sports outfits suitable for teenagers. )

b. On your designs label the style features. (2, 2

c. Colour your designs (3, 3 ma

www.StudentBounty.com
Homework Help & Pastpapers