StudentBounty.com

DIRECTORATE FOR QUALITY AND STANDARDS IN EDUCATION
Department for Curriculum Management and eLearning
Educational Assessment Unit
Annual Examinations for Secondary Schools 2011

Tra

FORM 1 **GEOGRAPHY** **TIME: 1h 30min**

Name: _____ **Class:** _____

N.B. Answer all questions and write clearly.

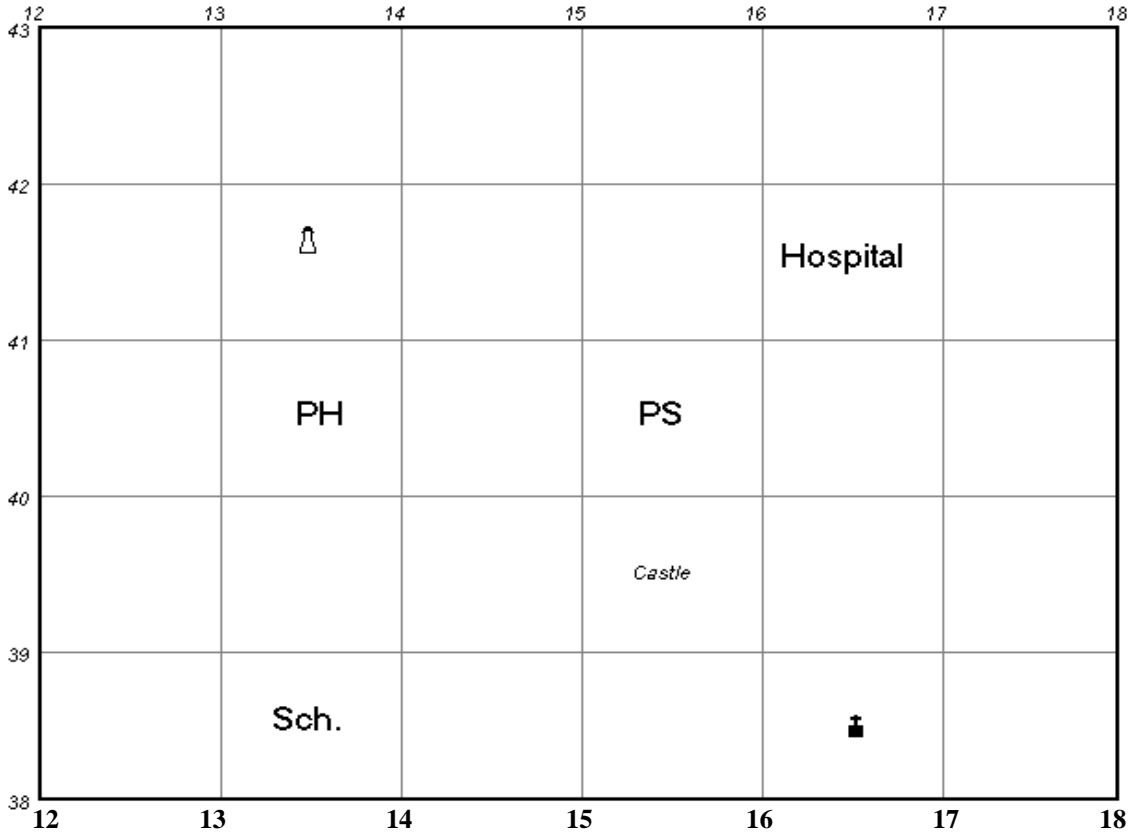

A. Give the correct *compass directions*.

1. From the Castle to the Police Station _____
2. From the lighthouse to the Public House _____
3. From the hospital to the lighthouse _____
4. From the school to the church _____
5. From the church to the lighthouse _____
6. From the Police Station to the school _____

Underline the correct **four figure** grid reference.

7. The church is in grid square (1638; 1739; 1342)
8. The lighthouse is in grid square (1440; 1341; 1541).
9. The castle is in grid square (1238; 1841; 1539) 18 marks

www.StudentBounty.com
Homework Help & Pastpapers

StudentBounty.com

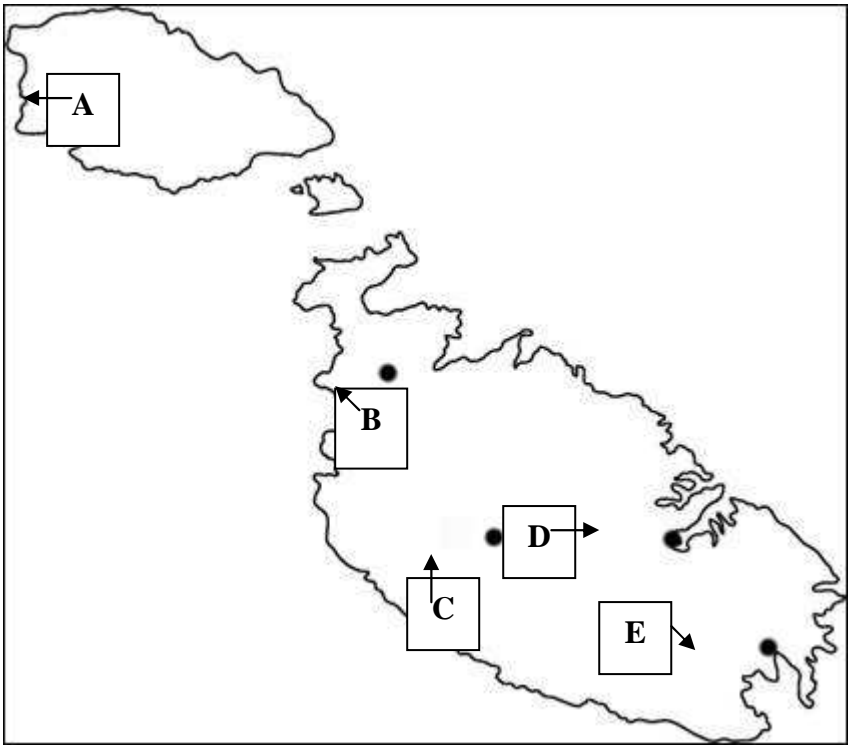

B. Examine the Map of Malta and then work out the exercise below.

Write **True** or **False** next to each sentence.

1. Point A is in the centre of Gozo and this settlement is Rabat. _____
2. Point B is St. Paul's Bay which lies by the sea. _____
3. Point C is Mdina the old capital city of Malta. _____
4. Point D is the Grand Harbour where many tourists arrive on cruise liners. _____
5. Point E is the fishing village of Marsaxlokk. _____

10 marks

C. Tick the correct column.

Mediterranean Countries	Not in the EU	EU Member
Malta		
Spain		
Libya		
Greece		
Cyprus		
Italy		
Portugal		

www.StudentBounty.com
Homework Help & Pastpapers

Albania		
Croatia		
Slovenia		

10 marks

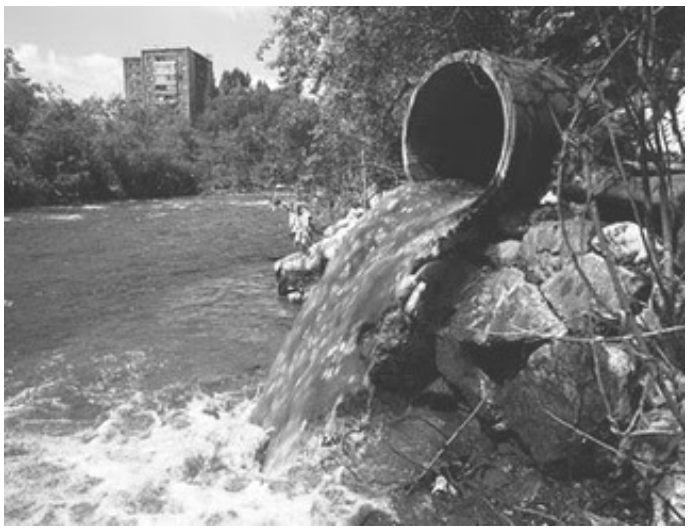

D. Write **four sentences** to explain the **different types of pollution** harming the Mediterranean Sea.

You can use these clues to help you:

farming; high density of population; rivers; petroleum; tourists; factories

1. _____

_____

2. _____

_____

3. _____

_____

4. _____

_____

Give two possible solutions to reduce this pollution in the Mediterranean Sea.

5. _____

_____

6. _____

_____

12 marks

StudentBounty.com
www.StudentBounty.com
Homework Help & Pastpapers

StudentBounty.com

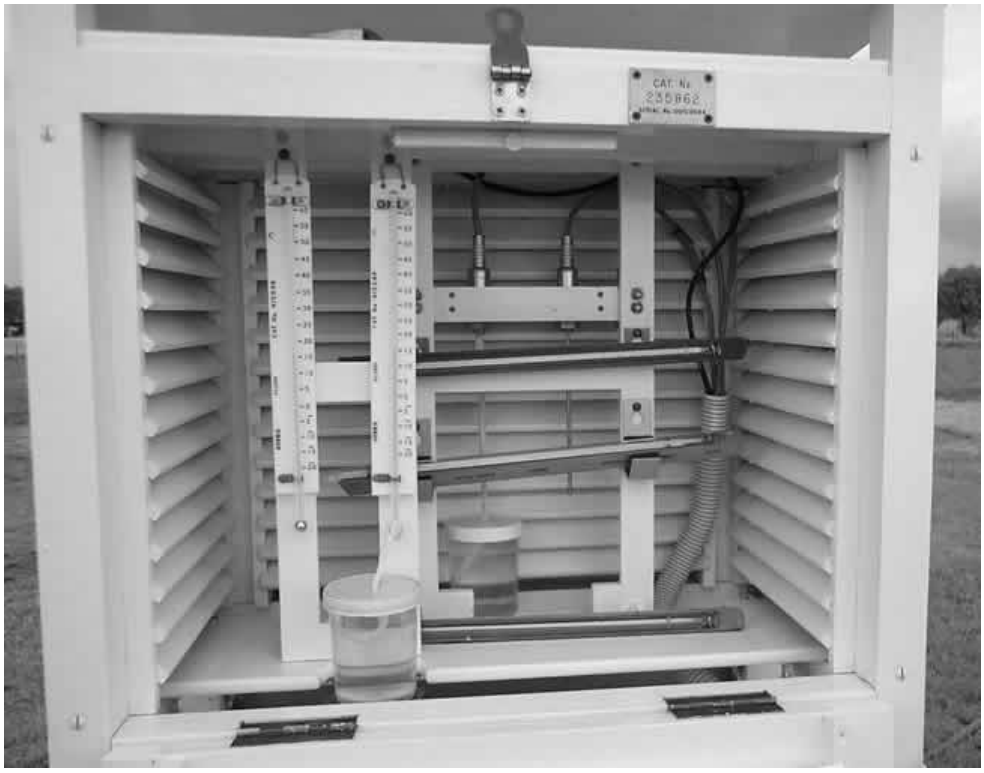

E. Write the weather terms under the correct heading in the table found below:

temperature; inside the Stevenson Screen; barometer; kept outside; mm; rainfall; mb; kept indoors; rain gauge; thermometer; °C; air pressure.

Weather element	Instrument	Unit	Location

12 marks

www.StudentBounty.com
Homework Help & Pastpapers

StudentBounty.com

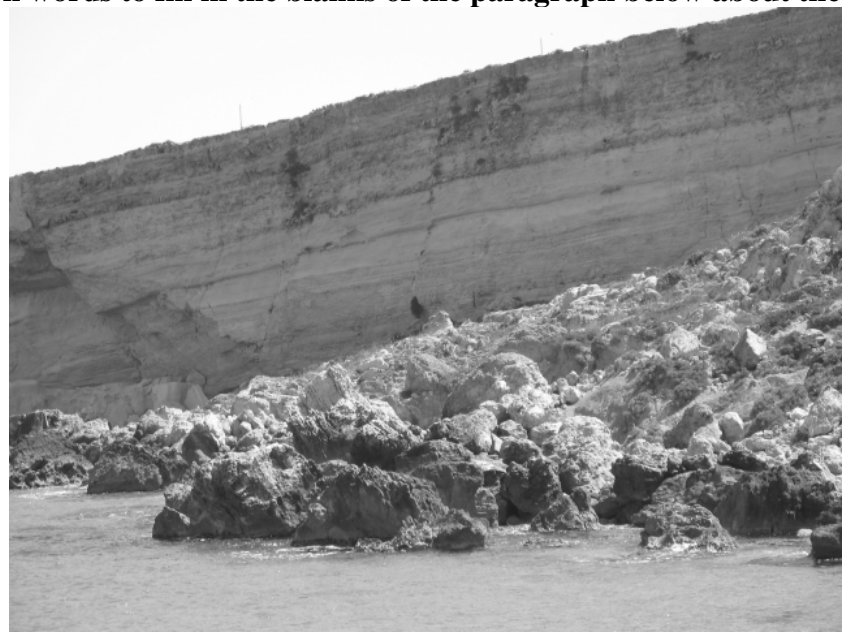

F. Use the given words to fill in the blanks of the paragraph below about the Rock

greensand; layers; upper coralline limestone; soil; sea; geology; outcrops; sedimentary; lower coralline limestone; thickness; fragments

In some areas of the Maltese Islands, the rock is uncovered and there is no _____, nor is there anything growing on these rock _____. Malta is made up of five different _____ of rocks. These rock layers rest on top of each other and are all called _____ rocks that were all formed underneath the _____ several million years ago. The top layer or _____ often breaks into large blocks and is very hard, while the blue clay breaks into small _____ resembling soil. Neither are the layers of the same colour or _____. The thinnest is the _____ while the thickest is the _____ reaching under the level of the sea. All this study of rocks is called _____.

11 marks

G. Give the purpose for these different types of sea vessels:

Sea Vessels	**Purpose (What is it used for?)**
Trawler	
Cargo ship	
Cruise Liner	
Oil tanker	

8 marks

www.StudentBounty.com
Homework Help & Pastpapers

StudentBounty.com

H. In the boxes below, make simple drawings to explain the type of settlement o pattern.

Nucleated Settlement	Linear Settlement

Planned Settlement	Hamlet

8 marks

I. Write these crops next to the type of cultivation under which they are grown.

wheat; tomatoes; barley; clover; marrows; fruit

Irrigated fields (Saqwi) _____ _____ _____

Dry farming (Bagħli) _____ _____ _____

6 marks

J. Classify these occupations under **primary**, **secondary** or **tertiary industry**.

Occupations	**Type of industry**
Fishermen	
Working in Factories	
Farmers	
Builders	
Doctors	

5 marks

End of Paper

www.StudentBounty.com
Homework Help & Pastpapers