StudentBounty.com

DIRECTORATE FOR QUALITY AND STANDARDS IN EDUCATION
Department for Curriculum Management and eLearning
Educational Assessment Unit
Annual Examinations for Secondary Schools 2013

Tra

FORM 5 **TEXTILES STUDIES** **TIME: 1h 45min**

Name: _____ **Class:** _____

1.

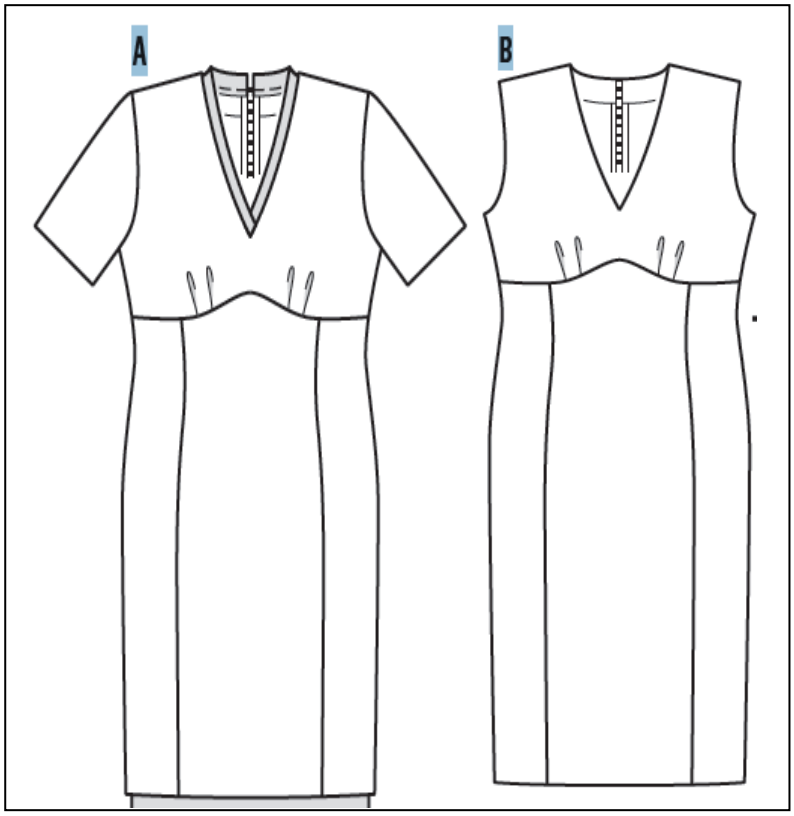

Look at the following two dresses.

a) Identify **one** difference in the style.

- _____

(½ mark)

b) List **three** basic measurements needed to make these dresses.

i. _____

ii. _____

iii. _____

(1½ marks)

c) List **two** sewing notions needed to make these dresses.

i. _____

ii. _____

(1 mark)

d) i. For which of the following figure types is this style most suitable? Underline the correct answer.

Fuller figure Slimmer figure (1 mark)

ii. Explain why.

- _____

_____

(2 marks)

www.StudentBounty.com
Homework Help & Pastpapers

StudentBounty.com

e) Both these dresses are fastened with a zip. Using the following diagrams, match the steps in the correct order. (*The first one has been done for you).*

Figure i	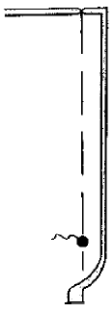		Open seam flat. Working from wrong side, tack one side of the zipper to the seam.
Figure ii	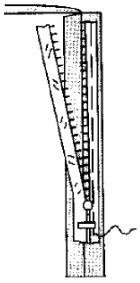	*i*	Close seam securely with tacking.
Figure iii	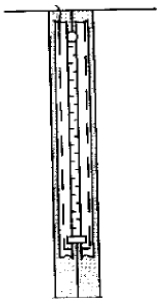		On the right side, stitch along tacking through all thicknesses. Remove tacking and press.
Figure iv	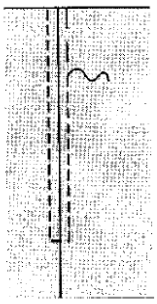		Close zipper. Tack other side of zipper.

(3 marks)

www.StudentBounty.com
Homework Help & Pastpapers

StudentBounty.com

f) The dresses in question 1a are made from **silk**. Fill in the missing information on the label.

Water temperature →	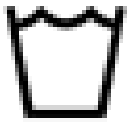	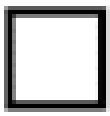	← Tumble drying
Bleaching symbols →	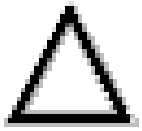	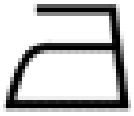	← Ironing (dot)

(4 marks)

g) The fabric of these dresses frays.

Fill in using the words provided below to describe the main problems you are likely to meet when:

i. making and neatening seams:

- seam allowance will _____ easily.
- neatening stitch will cause _____ unless handled with great care.
- needle might _____ edges of fabric causing more fraying.

puckering	**tear**	**fray**

(3 marks)

ii. putting up the hem:

- hem edge frays while_____ hem.
- hem edge frays while _____ unless a double turning is made or _____ is applied.
- hem edge frays while neatening edge unless a special stitch is used such as _____.

overlock	**three step zig-zag**	**stitching**	**putting up**

(4 marks)

www.StudentBounty.com
Homework Help & Pastpapers

StudentBounty.com

2.

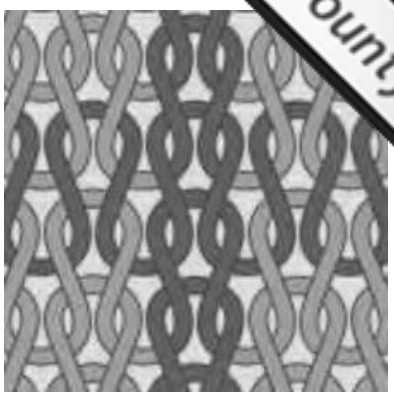

Knitted fabrics are a popular choice for many textile items, including garments.

a) State **two** points to be considered when stitching knitted fabrics. (*The first one has been done as an example).*

- *Tack knitted layers carefully together to prevent slippage*.
- _____
- _____

(2 marks)

b) The following are some of the advantages of using knitted fabrics for textile items. Using the words provided, fill in the missing words.

lighter **heat** **absorbent** **elasticity** **warmer** **tighter**

i. Knitted fabrics are _____ than woven fabrics. The process of knitting (by hand or machine) creates pockets of air within the material used. These pockets of air act as insulation by trapping _____ next to the body thus adding additional warmth.

ii. Knitted fabrics offer more _____ than woven fabrics. This makes them more flattering to the human body, as the fit can be _____.

iii. When full of air and loosely bound together, knitted fabrics are much _____ than woven fabrics.

iv. Knitted fabrics are more _____ than woven fabrics as the stitches have more room to expand.

(6 marks)

c) Describe how knitted garments should be cared for. *(The first one has been done as an example).*

- *Store flat to prevent overstretching and to maintain shape if garment is heavy.*
- _____
- _____
- _____

(6 marks)

www.StudentBounty.com
Homework Help & Pastpapers

StudentBounty.com

3. These last few years, the recycling of textiles has become big fashion news.

a) Suggest **two** different ways of recycling each of the following textile products:

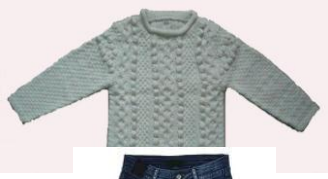

i. a hand knitted woolen jersey:

- _____
- _____

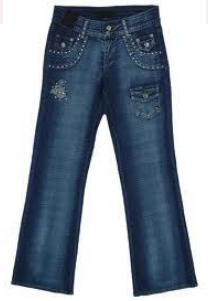

ii. a denim jeans:

- _____
- _____

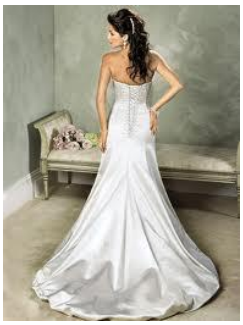

iii. a large train of a wedding dress:

- _____
- _____

(2, 2, 2 marks)

b) Give **two** reasons why the practice of recycling textiles should be encouraged.

- _____
  _____
- _____
  _____

(4 marks)

4. Why is a tracksuit a popular item of sportswear?

a) Fill in the blanks using the words provided to give reasons why tracksuits are suitable for sportswear.

comfortable **finish** **cost** **genders** **team** **quick** **warm** **care for**

i. It helps to keep the sportsperson _____ when not participating.

ii. A tracksuit makes the sportsperson look like part of a _____.

iii. It is _____ to put on and take off.

iv. The tracksuit is _____ and easy to wear.

v. It has reasonable _____.

vi. Fabric is usually easy to _____.

vii. Sometimes fabric is treated with a _____ e.g. windproof.

viii. It is unisex which means that it is suitable for both _____.

(8 marks)

www.StudentBounty.com
Homework Help & Pastpapers

StudentBounty.com

b) Your seven year old brother needs a tracksuit for school.

List **three** features you need to consider when designing this tracksuit. (*The first one has been done as an example).*

i. *Choose a style that allows for growth with fullness, good hems, adjustable fastenings.*

ii. _____

iii. _____

iv. _____

(3 marks)

c) Sketch a tracksuit suitable for your brother. Show the front and back views. Label **two** special features.

Front View	*Back View*

(2, 2, 2 marks)

www.StudentBounty.com
Homework Help & Pastpapers

StudentBounty.com

d. Sketch a design to decorate the front top of the tracksuit, making use of some left fabrics. Give details of **three** colours used and **three** decorative stitches.

Front top of tracksuit

i. Design (2 marks)

ii. Explain your inspiration for this design.

_____

_____

_____

(2 marks)

iii. Give an effective colour scheme for your design:

- _____

_____

(1 mark)

iv. Draw and name each decorative stitch used.

Name of decorative stitch 1: _____	Name of decorative stitch 2: _____	Name of decorative stitch 3: _____
Diagram	Diagram	Diagram

(3 marks)

e) Name **two** suitable fabrics you can buy for this tracksuit.

- _____
- _____ (2 marks)

f) Which of these **two** fabrics mentioned above do you prefer?

Fabric: _____ (1 mark)

www.StudentBounty.com
Homework Help & Pastpapers

StudentBounty.com

g) Name **three** properties that have influenced your preferred choice of material. (*An example has been given).*

- *It is crease resistant.*
- _____
- _____
- _____

(3 marks)

h) Name **two** experiments which you can carry out to test your chosen fabric. (*An example has been given).*

Resistance to sunlight. _____ _____

(2 marks)

i) Choose **one** experiment from the above and write in brief, including a diagram, how this experiment is carried out.

Name of experiment: _____

Diagram **Method**

1. _____
_____
2. _____
_____
3. _____
_____
4. _____
_____
5. _____
_____

(2, 5 marks)

5.

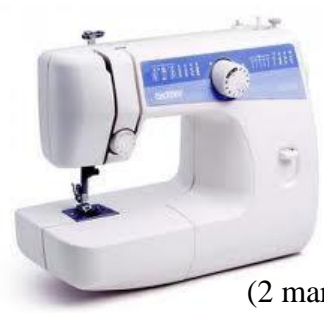

A sewing machine is a basic tool for making clothing items.

a) State why a sewing machine is a useful tool for making clothes.

- _____
- _____

(2 marks)

b) Mention **three** factors you would consider when buying a sewing machine. (*An example has been given).*

- *Carry out research work on many different models and brands.*
- _____
- _____
- _____

(3 marks)

www.StudentBounty.com
Homework Help & Pastpapers

StudentBounty.com

c)

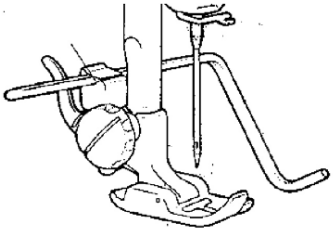

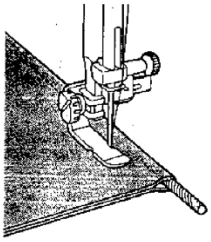

Name the following **two** attachments of the sewing machine. Explain the use of ea attachment.

Name of attachment i: _____

Use: _____

Name of attachment ii: _____

Use: _____

(1,1,1,1 marks)

d) List **three** safety rules to be followed when using the sewing machine.

- _____
- _____
- _____

(3 marks)

e)

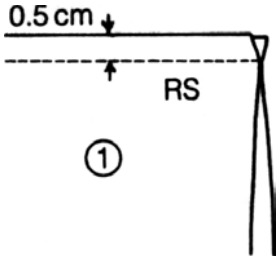

The French Seam is a suitable seam in a garment made from transparent fabrics. Using the following diagrams to help you, describe how to work this seam.

1. _____

_____

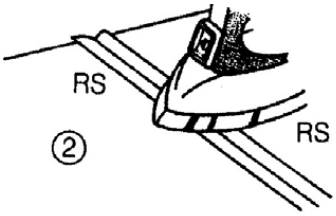

2. _____

_____

3. _____

_____

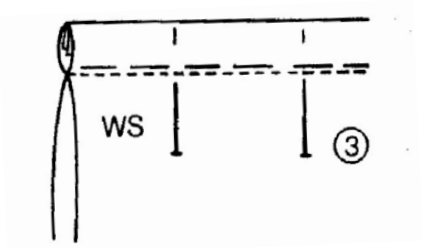

4. _____

_____

(4 marks)

www.StudentBounty.com
Homework Help & Pastpapers