StudentBounty.com

DIRECTORATE FOR QUALITY AND STANDARDS IN EDUCATION
Department for Curriculum Management and eLearning
Educational Assessment Unit
**Annual Examinations for Secondary Schools 2013**

**LE**

**5 – 6 – 7 –**

**FORM 1** **TEXTILES STUDIES** **TIME: 1h 30min**

**Name:** _____ **Class:** _____

1.

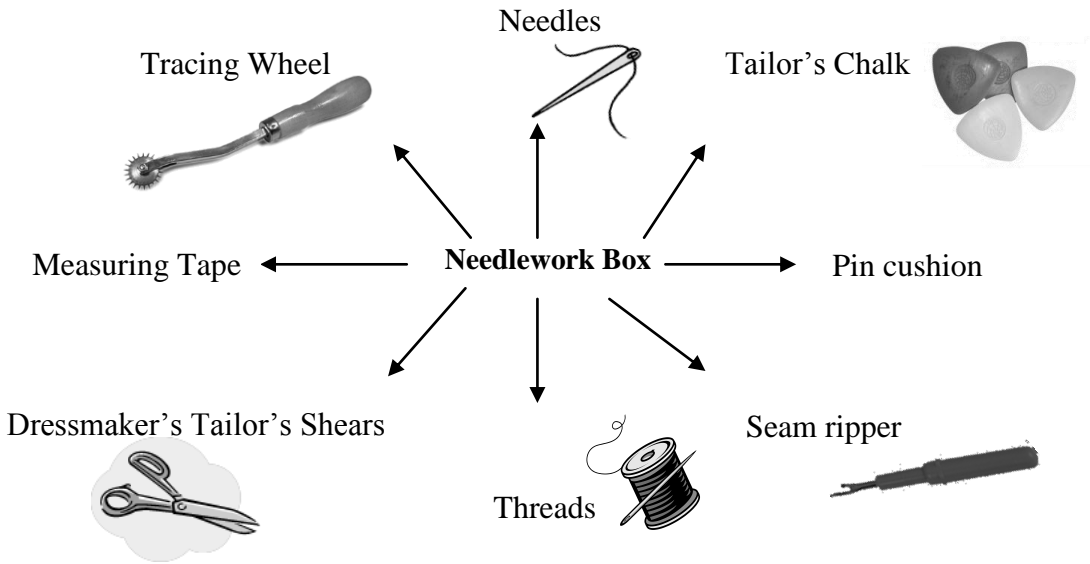

The following include sewing tools found in a Needlework box.

a. **Two** of the tools do not have a picture. Draw them. (2 marks)

b. Choose any **four** tools from the above and state the correct use of each.

| | **Tool** | **Correct Use** |
|---|---|---|
| i. | _____ | _____ |
| ii. | _____ | _____ |
| iii. | _____ | _____ |
| iv. | _____ | _____ |

(4 marks)

www.StudentBounty.com
Homework Help & Pastpapers

StudentBounty.com

c.

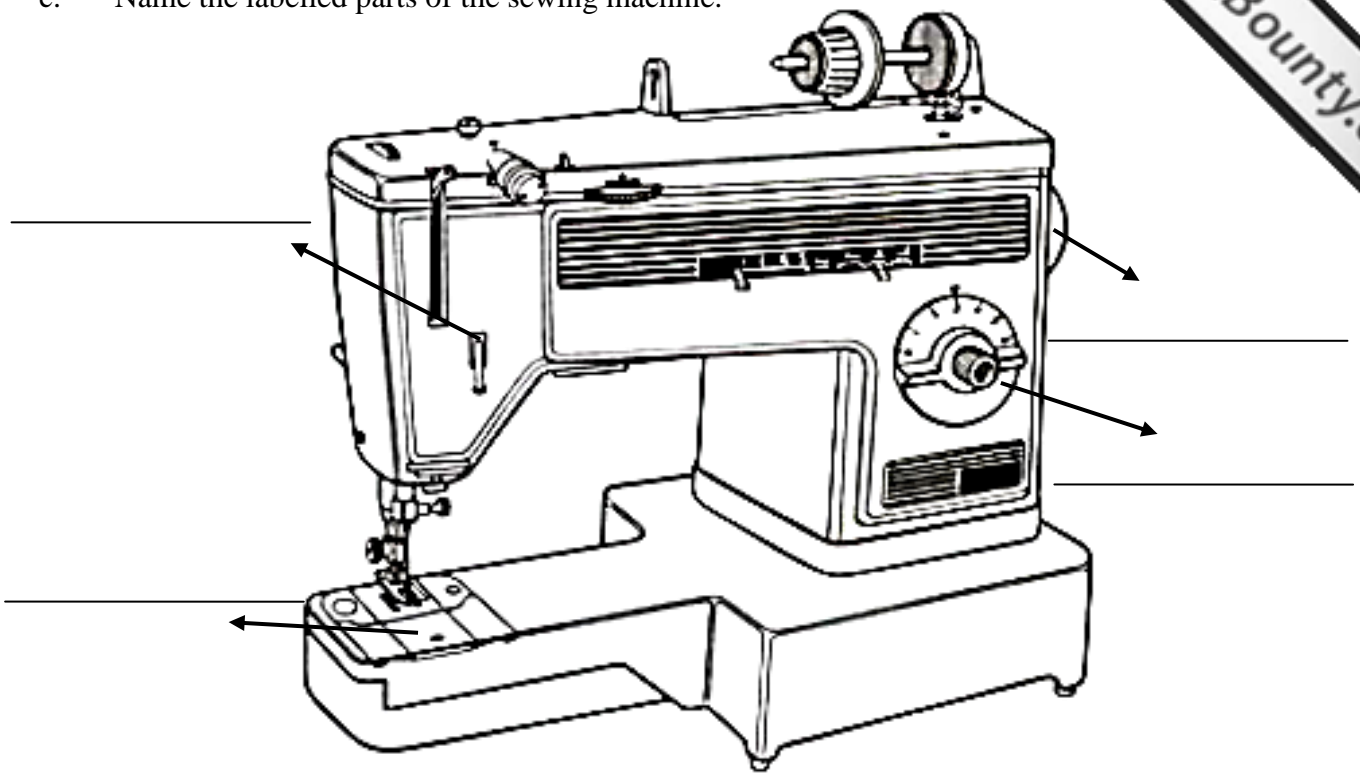

Name the labelled parts of the sewing machine.

(4 marks)

2.

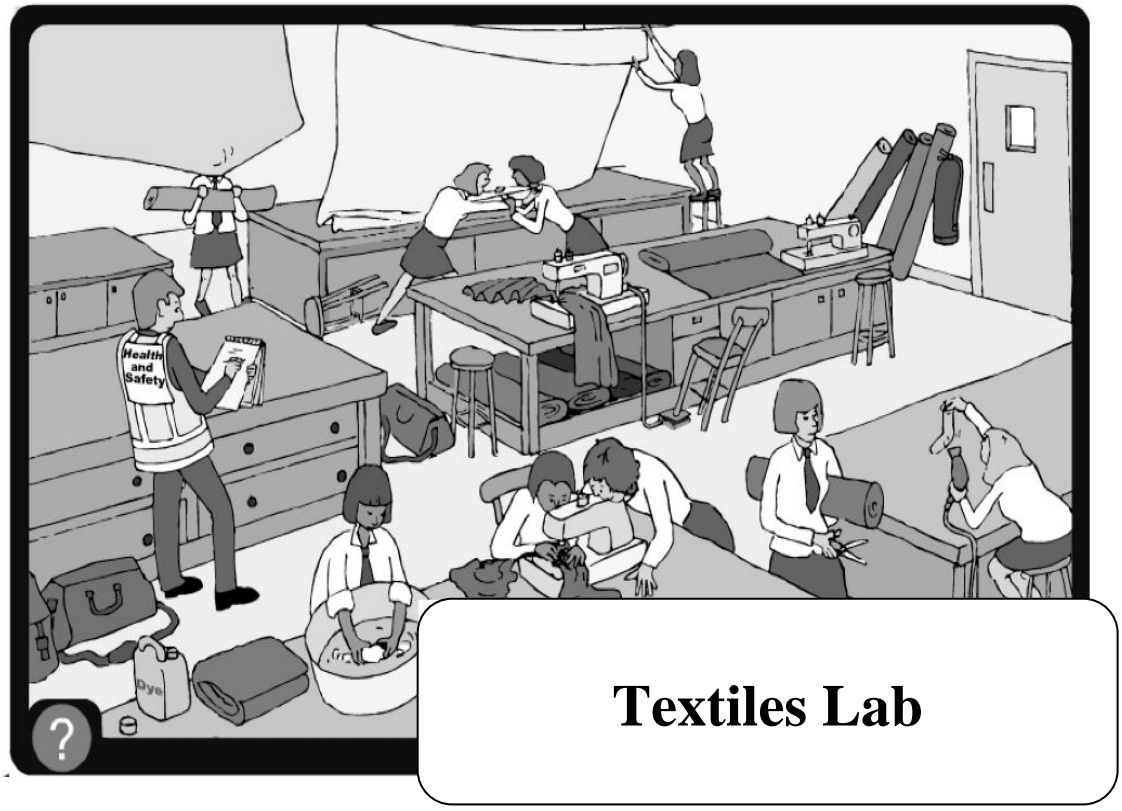

Look at the picture of a Textiles lab and answer the questions given.

a. Circle **four** dangers which are present in the Textiles lab. (2 marks)

www.StudentBounty.com
Homework Help & Pastpapers

StudentBounty.com

b. Suggest a safety measure for each of the dangers spotted.

- _____
- _____
- _____
- _____

(4 marks)

c. Describe how you would organise the Textiles lab differently.

- _____
- _____

(2 marks)

3a.

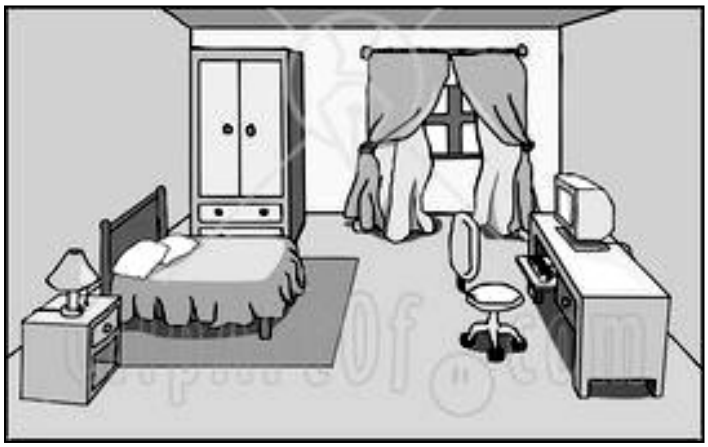

Name **four** textiles items shown in the picture given. Give the use of each item.

| | **Name of Textiles Items** | **Use** |
|---|---|---|
| i. | _____ | _____ |
| ii. | _____ | _____ |
| iii. | _____ | _____ |
| iv. | _____ | _____ |

(2, 4 marks)

b. Mention **two** different fabric properties which you would look for in a quilt.

i. _____ ii. _____

(2 marks)

www.StudentBounty.com
Homework Help & Pastpapers

StudentBounty.com

4a. Suggest **one** main fabric property required for the activities given below. Give [illegible] each answer.

i. 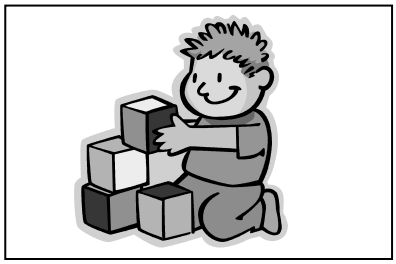

ii. 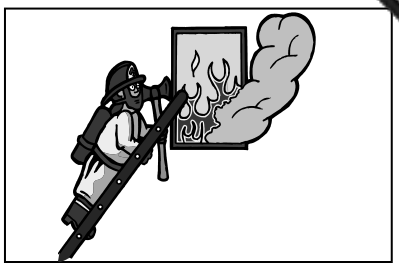

| | Fabric Property | Reason |
|---|---|---|
| i. | _____ | _____ |
| ii. | _____ | _____ |

(2, 4 marks)

b.

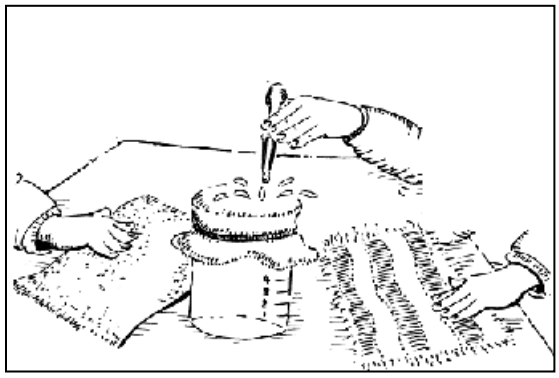

Name the experiment shown in the diagram given.

_____

(1 mark)

c. Describe the method followed to carry out this experiment.

- _____
- _____
- _____

(3 marks)

d. Complete the table by listing **four** different fabrics which would give different results in this experiment.

| Results | Fabric | |
|---|---|---|
| Absorbent fabric | | |
| Non-absorbent fabric | | |

(4 marks)

www.StudentBounty.com
Homework Help & Pastpapers

StudentBounty.com

5a. Write the correct meaning of the following care labels:

i. 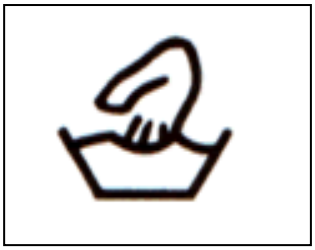

ii. 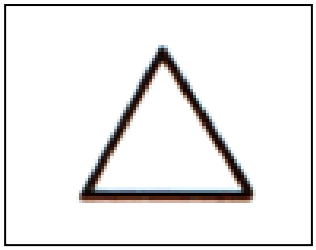

iii. 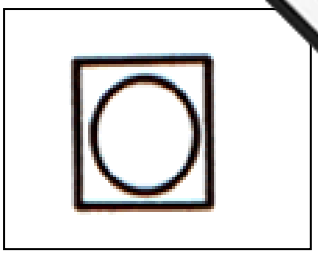

_____ _____ _____

(3 marks)

b. Draw the care label symbols for the following:

i. Do not tumble dry:

ii. Iron using a hot temperature:

iii. Do not wash:

iv. Dry clean only:

(4 marks)

6a. Using the pictures below, identify the sources of natural fibres.

Wool

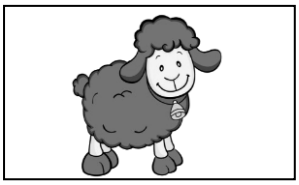

Silk

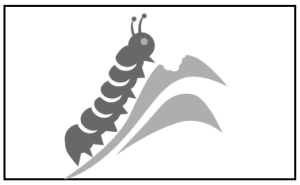

Cotton

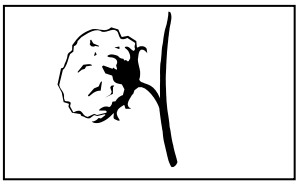

Linen

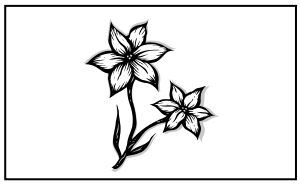

_____ _____ _____ _____

(2 marks)

www.StudentBounty.com
Homework Help & Pastpapers

StudentBounty.com

b. Write down the correct natural fibre for each statement given.

i. A soft and fine animal fibre which burns slowly, is very strong and needs iron: _____

ii. A staple plant fibre which is cool to wear, absorbent but burns easily: _____

iii. A fibre which is very warm but not so strong, very elastic and does not crease easily: _____

iv. It comes from the flax plant, is a good conductor of heat, does not stretch but creases badly: _____

(4 marks)

7a. State **four** ways how you can be a sustainable consumer of textiles.

Example: *Use old jeans to make very strong grocery bags.*

i. _____

ii. _____

iii. _____

iv. _____

(4 marks)

b. Name **four** textiles items which can be made from recycled material.

i. _____

ii. _____

iii. _____

iv. _____

(4 marks)

www.StudentBounty.com
Homework Help & Pastpapers

StudentBounty.com

8a. What is a fabric collage?

_____

_____

(2 marks)

b. Give **two** examples of embellishment that can be used on a collage.

i. _____ ii. _____

(2 marks)

c. Name **one** creative way of colouring the fabric for the background of a collage.

_____

(1 mark)

d. Draw and name **three** different embroidery stitches which can be used on a collage.

i. ii. iii.

_____ _____ _____

(6 marks)

e. Draw one fabric collage making use of **one** embroidery stitch differently and creatively.

(4 marks)

www.StudentBounty.com
Homework Help & Pastpapers

StudentBounty.com

9a. In spring, you enjoy going for long walks in the countryside with your family. Design a comfortable outfit for you to wear. (4 marks)

b. Colour your design. *Marks will be given for neatness.* (3 marks)

c. Include a pair of suitable shoes. (2 marks)

d.

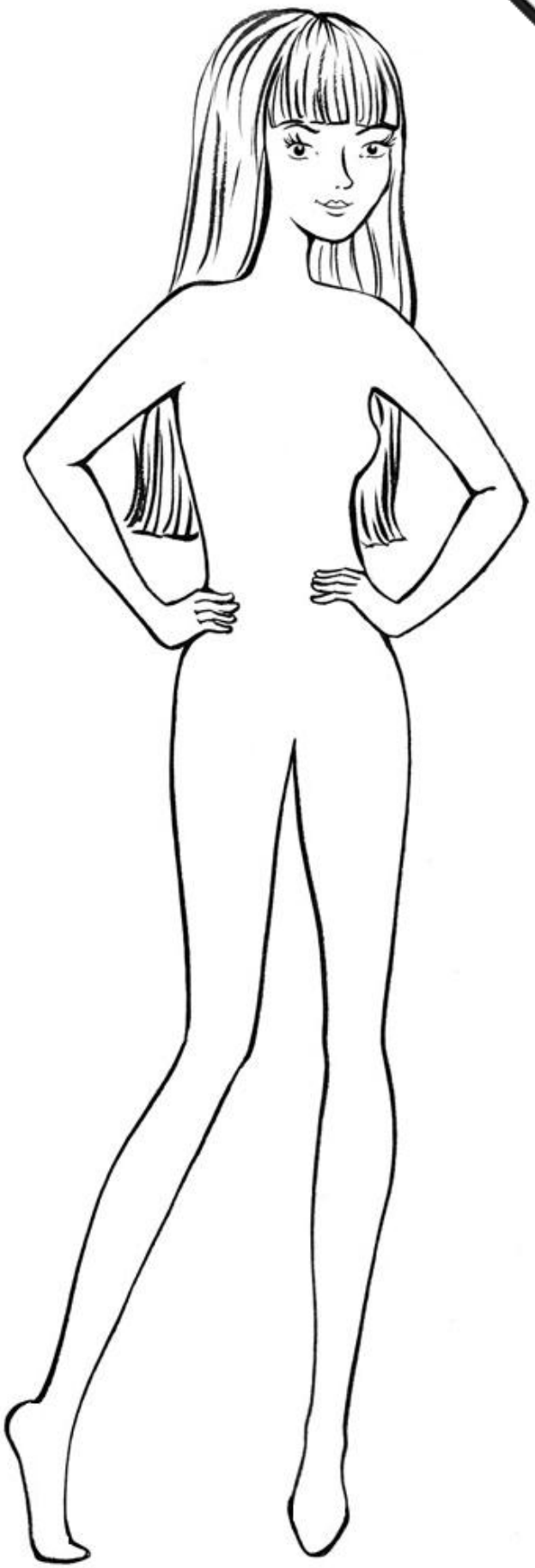

Give a reason for your choice of:

(i) Style:

_____

_____

_____

_____

_____

(ii) Fabric:

_____

_____

_____

_____

_____

(4 marks)

www.StudentBounty.com
Homework Help & Pastpapers

StudentBounty.com

10a.

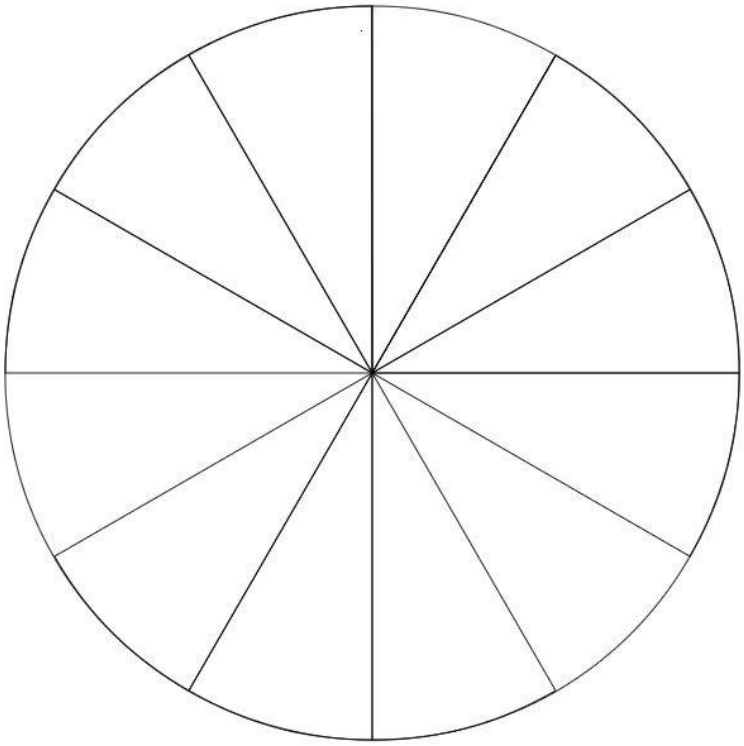

Fill in the correct colours of the colour wheel in each part of the wheel.

(6 marks)

b. Give **one** example of each:

- Primary colour: _____
- Secondary colour: _____
- Tertiary colour: _____ (3 marks)

11. Read the situation given and answer the questions below:

Anne is happy with her new sewing machine which she has bought some time ago. However, the sewing machine has developed a fault and is not working properly when used for embroidery. The sewing machine has five years guarantee. She decides to visit the shop and complain about the problem.

Suggest **one** consumer responsibility that Anne needs to keep in mind.

_____

_____

(2 marks)

www.StudentBounty.com
Homework Help & Pastpapers