StudentBounty.com

DIRECTORATE FOR QUALITY AND STANDARDS IN EDUCATION
Department for Curriculum Management and eLearning
Educational Assessment Unit
Annual Examinations for Secondary Schools 2012

Trac

FORM 3 **TEXTILES STUDIES** **TIME: 1h 30min**

Name: _____ **Class:** _____

1a.

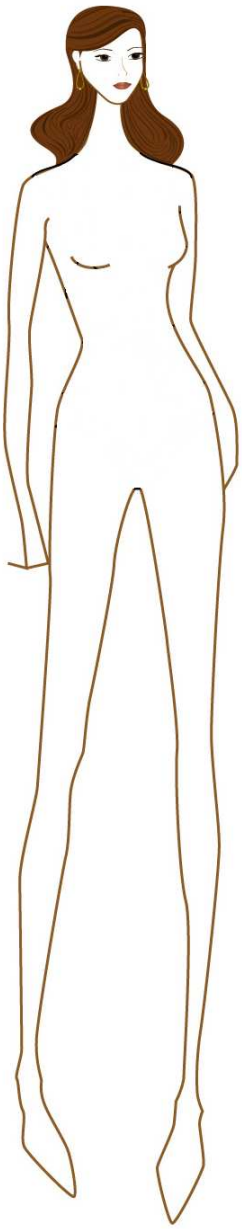

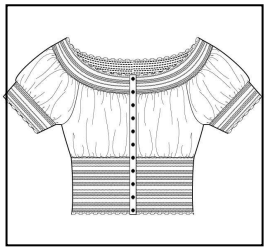

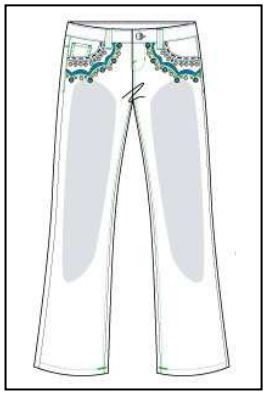

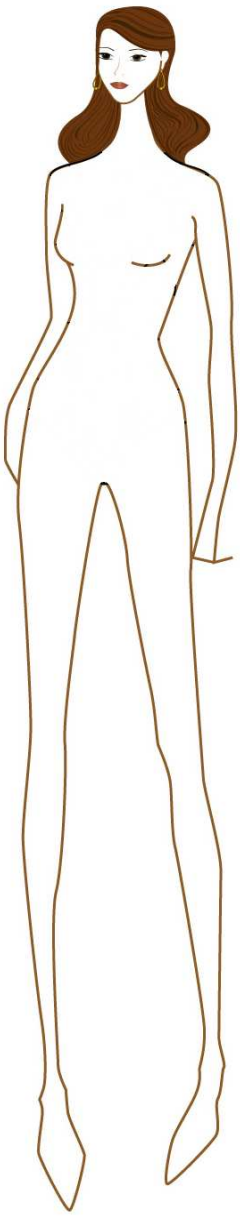

Using the templates below, design **two** pairs of trousers ideal for wearing to a friend's birthday party.
The trousers should have **a special feature**. Look at the example to help you.

b. Sketch a matching top with each pair of trousers.

c. Draw **two** accessories and footwear for each outfit.

d. Colour your designs. (3, 3, 3, 3, 3, 3, 2 marks)

www.StudentBounty.com
Homework Help & Pastpapers

StudentBounty.com

2a.

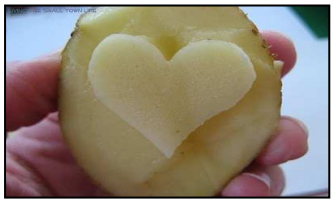

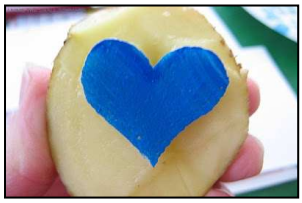

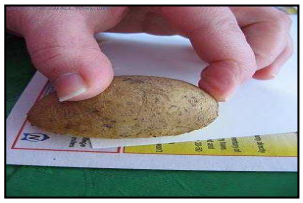

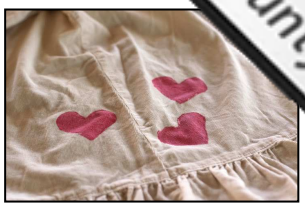

Complete the method shown below with the words given to explain how you wou friend's **two** children decorate a T shirt during the party.

design	knife	potato	dry	shapes	paint	newspapers

(i) Cut the _____ in half lengthwise so that you have a large area to create a block. Draw your _____ in pencil and cut using a craft _____or pastry cutter.

(ii) Pat dry with tissue. Apply fabric _____ or acrylic paint to the shape, making sure it is evenly coated. Protect surface with plastic or _____ .

(iii) Print a sample first to decide amount of pressure and paint needed. Pull off shape sharply to avoid smudging. Use new _____ for each colour.

(iv) Print the shapes and leave to _____. Fabric paints should be ironed before washing. This is not necessary for acrylic paints. (7 marks)

b.

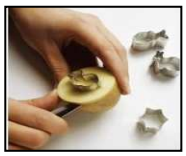

This method of colouring fabric is known as _____ printing.

(1 mark)

c. Make a list of equipment and materials needed to carry out this project. The first one has been done for you.

(i) Craft knife (ii) _____

(iii) _____ (iv) _____

(v) _____ (vi) _____

(vii) _____ (6 marks)

d. Name **two** very important safety rules to be observed when carrying out this project. An example is given to help you.

(i) *Keep sharp knives or blades out of reach of small children.*

(ii) _____

_____

(iii) _____

_____

(2, 2 marks)

www.StudentBounty.com
Homework Help & Pastpapers

e.

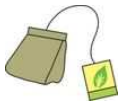

Fabrics can be dyed using natural dyes. Name **two** natural dyes.

(i) _____ (ii) _____ (2 ma

3a.

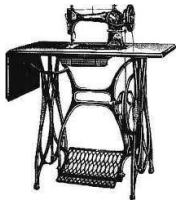

Name the type of sewing machine in the picture.

_____

b. Name **one** other type of sewing machine.

_____

(1, 1 marks)

c.

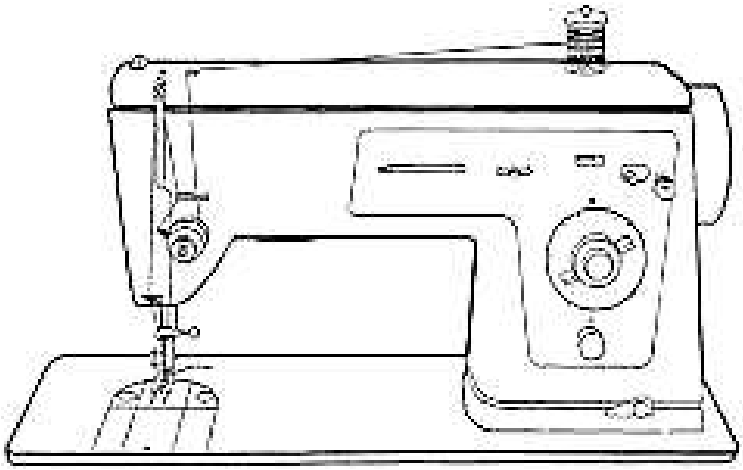

Choose **four** parts of the sewing machine below. Name and state the use of each part. Write the name of the parts of the sewing machine on the diagram.

(i) _____ _____

(ii) _____ _____

(iii) _____ _____

(iv) _____ _____

(4, 4 marks)

d. List **two** important points to keep in mind when buying a new sewing machine.

(i) _____

_____

(ii) _____

_____

(2, 2 marks)

StudentBounty.com
www.StudentBounty.com
Homework Help & Pastpapers

StudentBounty.com

4a.

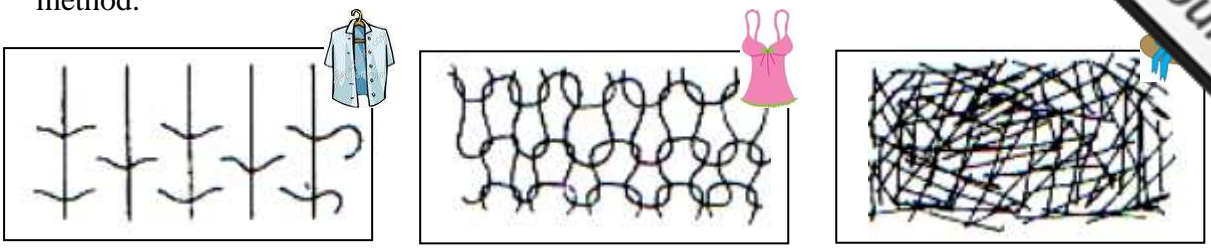

Name the methods of fabric construction in the diagram and name **one** fabric made by each method.

Methods:

(i) W __ __ __ __ (ii) K __ __ __ __ __ __ (iii) Non- W __ __ __ __

Fabrics:

(i) _____ (ii) _____ (iii) _____

(2, 2, 2 marks)

b.

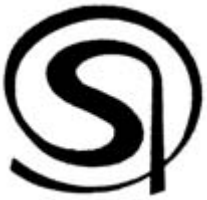

One of your shirts has this label. Which fibre is the shirt made of?

_____ (1 mark)

c. List **two** properties of this fibre.

(i) _____

(ii) _____ (2 marks)

d. This fibre can be used to make shirts, _____ and _____. (2 marks)

e. This fibre is a n __ __ __ __ __ __ fibre. (1 mark)

f.

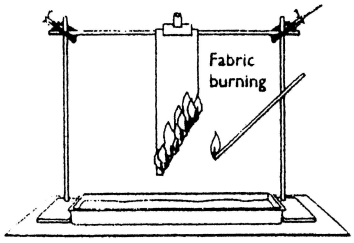

Name the experiment shown in the diagram below.

_____ (1 mark)

g. Using the diagram to help you, explain how you would carry out this experiment.

Method

(i) _____

(ii) _____

(iii) _____

(iv) _____

(4 marks)

h.

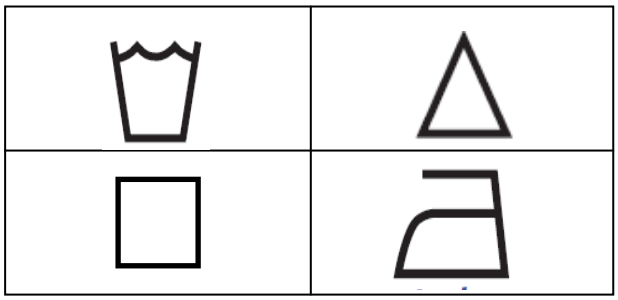

In the box provided, complete the care label symbols for washing, bleaching, drying and ironing this fibre.

(4 marks)

www.StudentBounty.com
Homework Help & Pastpapers

StudentBounty.com

i.

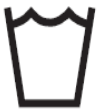

Wool shrinks if it is not washed correctly.

At what temperature should wool be washed?

j. Name **one** vegetable / plant fibre.

_____ (1 mark)

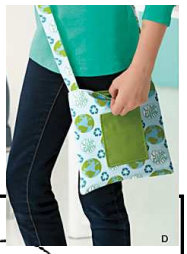

5. Your friend bought a new bag and would like to add a pocket to it.

a.

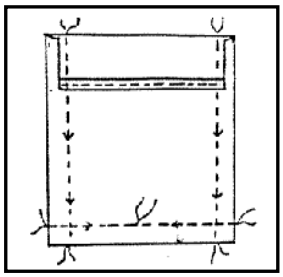

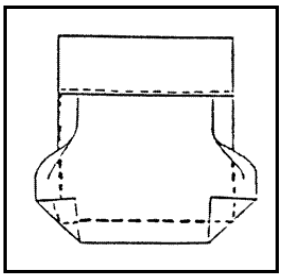

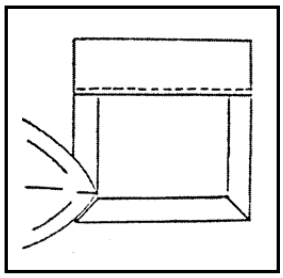

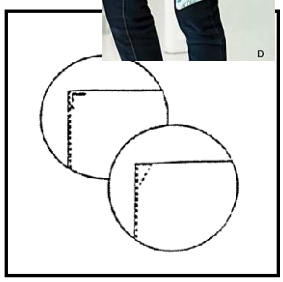

Using the following diagrams, explain how you would make up this pocket.

(i) _____

_____

(ii) _____

_____

(iii) _____

_____

(iv) _____

_____

(2, 2, 2, 2 marks)

b. What is the name of the pocket?

_____ (1 mark)

c. Name **one** other type of pocket.

_____ (1 mark)

d. Draw a garment showing **one** type of pocket. →

For whom would this garment be suitable?

_____ (1, 1 marks)

www.StudentBounty.com
Homework Help & Pastpapers

StudentBounty.com

6. When buying clothes, consumers must be aware of their rights and obligations.

a. Name **one** right of the consumer.

_____

(1 mark)

b. Name **one** obligation of the consumer.

_____

(1 mark)

7a.

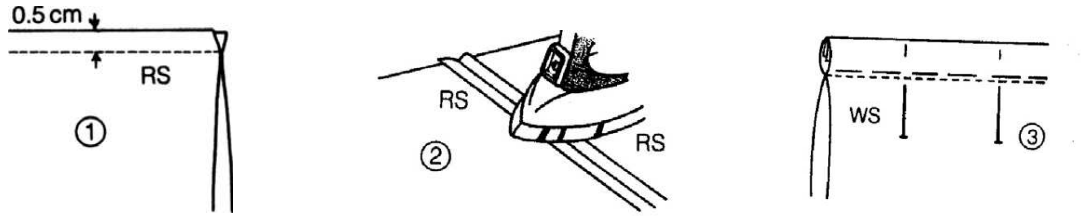

Put the method in order for making the french seam by writing the numbers in the boxes.

☐ Press seam open.

☐ Fold right sides together on the machining line. Pin, tack and machine. Press.

☐ With wrong sides together, stitch a seam 0.5 cm from the edge.

(3 marks)

b. Draw and name **one** other seam.

Draw

Name _____ (2, 1 mark)

8.

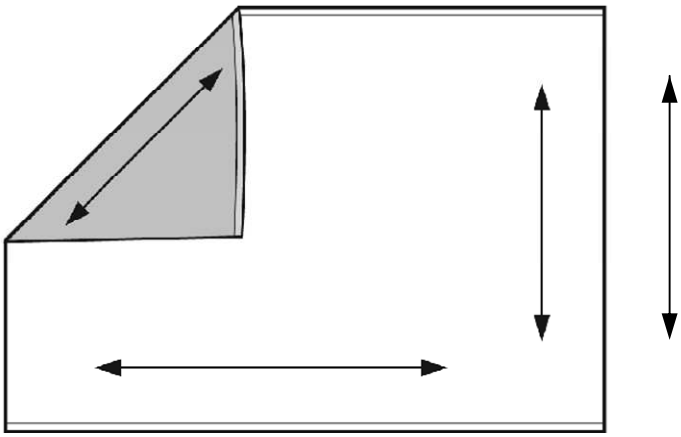

On the diagram, mark the warp, weft, bias and selvedge of this piece of fabric.

(4 marks)

www.StudentBounty.com
Homework Help & Pastpapers