StudentBounty.com

DIRECTORATE FOR QUALITY AND STANDARDS IN EDUCATION
Department for Curriculum Management and eLearning
Educational Assessment Unit
**Annual Examinations for Secondary Schools 2012**

Trac

**FORM 2** **TEXTILES STUDIES** **TIME: 1h 30min**

**Name:** _____ **Class:** _____

1. This year you are going to make a bag at school. You need your needlework box to sew the bag.

a. Name the **three** tools found in your needlework box in the pictures below. Draw and name **three** other small tools in the boxes provided.

| (i) 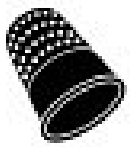 | (ii) 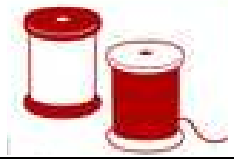 | (iii) 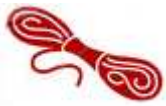 |
|---|---|---|
| (iv) | (v) | (vi) |

(i) _____ (ii) _____

(iii) _____ (iv) _____

(v) _____ (vi) _____

(3, 6 marks)

b. List **two** important points to keep in mind when handling sewing tools to avoid danger.

(i) _____

(ii) _____

(2 marks)

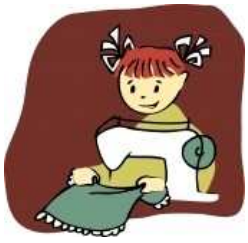

c. Explain in detail what a consumer should keep in mind when purchasing expensive sewing equipment, such as a sewing machine.

_____

_____

_____ (3 marks)

www.StudentBounty.com
Homework Help & Pastpapers

StudentBounty.com

2. Design a bag suitable for taking with you when going swimming. Show details of y

Work in this way:

a. Draw the bag in the box provided. (3 marks)

b. Create a design suitable for working on the bag. (3 marks)

c. Decorate the design with **two** embroidery stitches. (2, 2 marks)

d. Label at least **one** fabric which you can use to make the design. (1 mark)

e. Colour your design making sure you do not cover your work. (3 marks)

f. Make a list of things you need to buy to realize your project.

(i) _____ (ii) _____

(iii) _____ (iv) _____

(4 marks)

g. Explain how you would stitch the seam of your bag. Draw diagrams to support your answer.

**Method** **Diagrams**

(i) _____

(ii) _____

(iii) _____

(iv) _____

(4, 2 marks)

www.StudentBounty.com
Homework Help & Pastpapers

StudentBounty.com

3. Handles for bags are very important since they are meant to carry weight.

a. Draw **two** different types of handles that can be used for bags.

A B

(2 marks)

b. Which handles do you prefer? Give a reason for your choice.

(i) Handles

(ii) Reason for choice

_____

_____

(2 marks)

4.

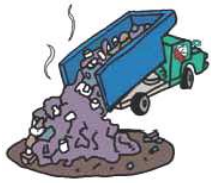

A landfill or a dump is where the waste we throw away is buried. The rubbish may take hundreds of years to decompose, which causes a great threat to our environment.

a. List **two** textile items which can easily be reused or made into something new.

b. In each case, say what you would re-create from these items.

| | Old Fabric Items | New Fabric Items |
|---|---|---|
| (i) | _____ | _____ |
| (ii) | _____ | _____ |

(2, 2 marks)

c.

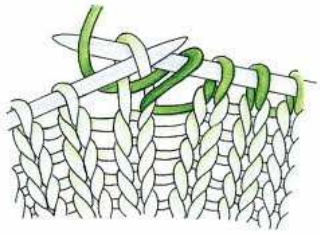

Fabrics can be made in different ways. One method of making fabric is weaving.

(i) Name this other method of making fabric.

_____

(ii) This type of fabric _____ which makes it suitable for sportswear.

(1, 1 marks)

www.StudentBounty.com
Homework Help & Pastpapers

StudentBounty.com

d.

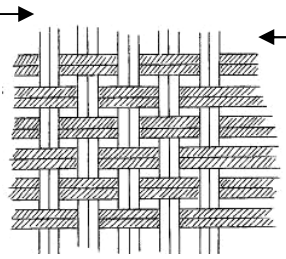

There are various types of weaves.

(i) This is a _____or hopsack weave.

(ii) Mark the warp and weft threads on the diagram. (1, 2 marks)

(iii) In the boxes provided, draw **two** other types of weave. Name the weaves.

_____ _____

(2, 1, 2, 1 marks)

e. Weaving is done on a machine called a _____. (1 mark)

f. Felting is another method of making fabric.

(i) Name a fabric made with this method.

_____ (1 mark)

(ii) List **two** properties of this fabric.

- _____
- _____ (2 marks)

g.

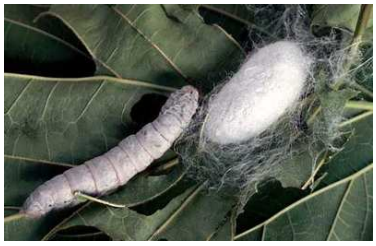

The picture shows the source of silk fibre.

(i) What is the source of silk fibres?

_____ (1 mark)

(ii) Why is silk mostly used for special occasions? List **two** reasons.

_____

_____ (2 marks)

h. In the box provided, fill in the symbols for washing, drying and ironing silk fabric.

| | | |
|---|---|---|
| | | |

(1, 1, 1 marks)

i. Name **three** popular items that can be made from silk fabric.

_____

_____

_____ (3 marks)

www.StudentBounty.com
Homework Help & Pastpapers

StudentBounty.com

5. Describe how you would conduct an experiment of your choice to find out **one** prop
fabric.

**Experiment**: _____ (1 ma

(i) _____

(ii) _____

(iii) _____

(iv) _____

(4 marks)

6a.

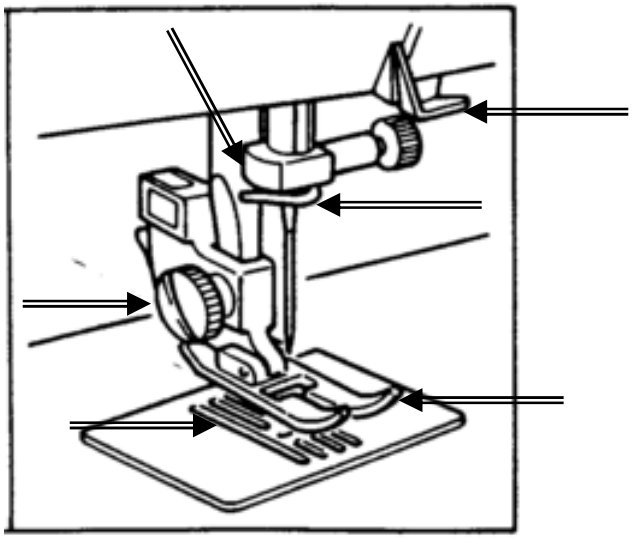

On the diagram of the sewing machine below, name any **four** of the marked parts.
State the use of each part.

| **Parts** | **Use** |
|---|---|
| (i) _____ | _____ |
| (ii) _____ | _____ |
| (iii) _____ | _____ |
| (iv) _____ | _____ |

(4, 4 marks)

b. Your sewing machine keeps skipping stitches.
Suggest **one** reason for this and explain what you can do to remedy *(fix)* the problem.

**Reason** _____

_____

**Solution** _____

_____

(2, 2 marks)

www.StudentBounty.com
Homework Help & Pastpapers

StudentBounty.com

7.

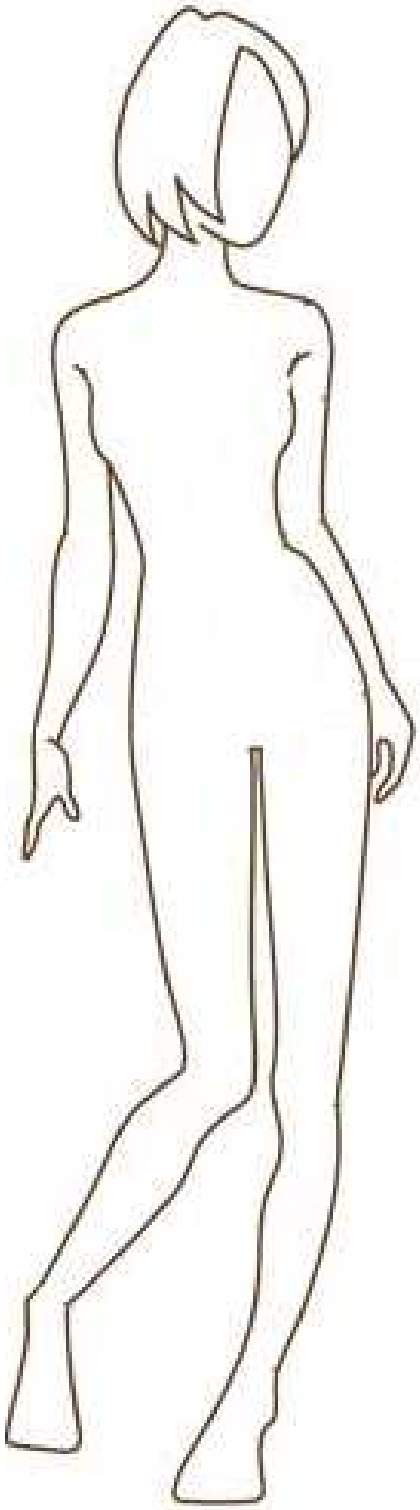

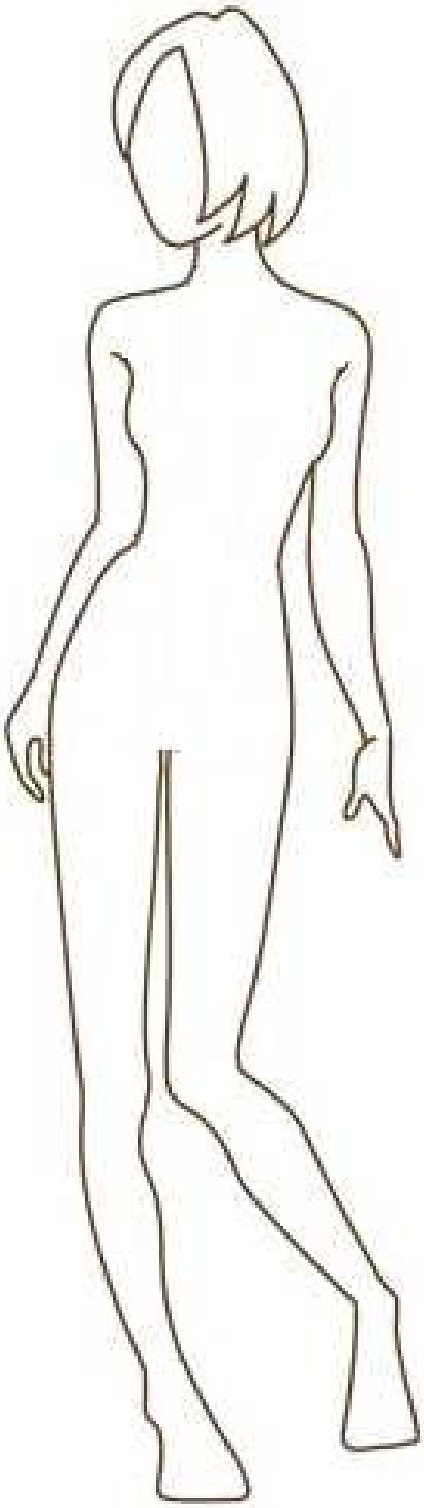

You are going to the cinema with your friends

a. On the figure template below, design **two** casual outfits that you can wear for this occa

b. Design a suitable bag and sandals to match with each outfit.

c. Colour your designs. *(Marks will be awarded for neatness)*

(3, 3, 1, 1, 1, 1, 3 marks)

www.StudentBounty.com
Homework Help & Pastpapers