StudentBounty.com

SECONDARY SCHOOL ANNUAL EXAMINATIONS 2011

DIRECTORATE FOR QUALITY AND STANDARDS IN EDUCATION

Educational Assessment Unit

FORM 5 **HOME ECONOMICS** **TIME: 1h 45min**

Name: _____ **Class:** _____

Section A

Answer all the Questions

1.

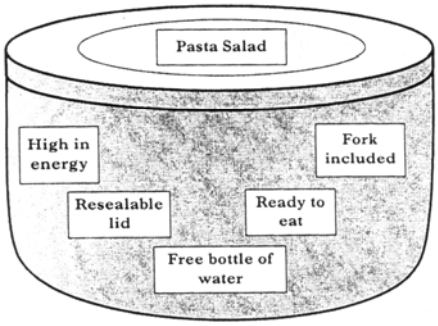

A fifteen year old bought a pasta salad to eat after he finishes playing football. Study the information given about the chosen snack and answer the questions that follow.

a. List the benefits of the features given.
(The first one has been done for you)

Features:	**Benefits:**
• *free bottle of water*	• *a healthy drink is provided*
• _____	• _____
• _____	• _____
• _____	• _____
• _____	• _____

(4 marks)

b. Draw a symbol that could be found on a food container to indicate that the manufacturer cares for the environment and explain what it means.

	Explanation: _____

Symbol (1, 2 marks)

www.StudentBounty.com
Homework Help & Pastpapers

StudentBounty.com

2. A family with three young children live on a low income. One child is hyperactive and another has a nut allergy. The mother works part-time outside the home. The family want to try a new breakfast cereal.

Study the information about breakfast cereals below and answer the questions that follow:

Information about breakfast cereals		
A	**B**	**C**
Preparation: Serve with hot milk **Artificial additives:** Colouring E102 **Ease of opening:** Easy **Best before:** End July 2011 Free recipe booklet Reseable pack	**Preparation:** Serve with chilled milk **Artificial additives:** None **Ease of opening:** Very easy **Best before:** End March 2011 On special offer	**Preparation:** Measure. Mix with water. Simmer 8 mins. **Artificial additives:** None **Ease of opening:** Difficult **Best before:** End February 2012 May contain nut traces

a. i. Choose the most suitable breakfast cereal for the family.

Breakfast Cereal _____ (1 mark)

ii. Give **three** reasons for your choice.

- _____
  _____
- _____
  _____
- _____
  _____

(2, 2, 2 marks)

www.StudentBounty.com
Homework Help & Pastpapers

StudentBounty.com

b. Suggest **two** reasons why it is important to start the day with a good breakfast.

Reason (i) _____

_____

Reason (ii) _____

_____

(2, 2 marks)

c. Name **two** foods which could be added to the chosen breakfast cereal to improve its nutritive value and identify **two** nutrients for each food.

Food	**Nutrients**	
• _____	• _____	• _____
• _____	• _____	• _____

(½, 2, ½, 2 marks)

3a.

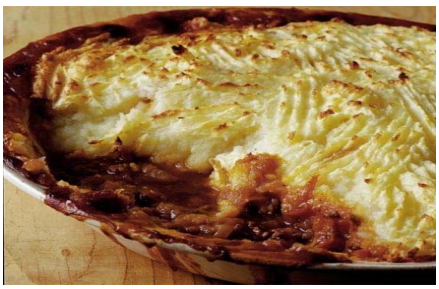

The following nutrients can be found in a shepherd's pie.

- **Carbohydrates**
- **Proteins**
- **Sodium**
- **Iron**

Write down **one** function of each nutrient.

- **Carbohydrates** _____

  _____
- **Proteins** _____

  _____
- **Sodium** _____

  _____
- **Iron** _____

  _____

(4 marks)

www.StudentBounty.com
Homework Help & Pastpapers

StudentBounty.com

b. i. If you were to serve the shepherd's pie to a person who suffers from high blood pressure, which ingredient would you leave out?

Ingredient _____ (½ mark)

ii. Suggest another ingredient that you would add to enhance the flavour of the pie.

Ingredient _____ (½ mark)

c. Suggest **two** accompaniments you could serve with the shepherd's pie. List the nutrients present in each accompaniment.

Accompaniments	**Nutrients Present**
• _____	_____
• _____	_____

(1, 2 marks)

4a. i. Name **two** water soluble vitamins.

_____ _____

(1 mark)

ii. List **three** guidelines that should be followed when preparing vegetables in order to avoid vitamin loss.

- _____
- _____
- _____

(3 marks)

b. Explain **two** effects of cooking on vegetables.

- _____
- _____

(2 marks)

www.StudentBounty.com
Homework Help & Pastpapers

StudentBounty.com

c. Suggest **two** cooking methods and explain how they help prevent Vitamin loss.

Cooking method (1) _____

Explanation _____

_____

(½, 1 mark)

Cooking method (2) _____

Explanation _____

_____

(½, 1 mark)

Section B

Answer all the Questions

5a. The CINDI Dietary Guidelines suggest that babies should be breastfed during the first year of life.

Write down **three** advantages of breastfeeding a baby.

(an example has been done for you)

Advantages:

i. Breastmilk is always at the correct temperature.

ii. _____

iii. _____

iv. _____

(3 marks)

b. i. It has been found that children who are obese (very overweight) usually lack exercise and do not eat healthy food.

List **two** CINDI Dietary Guidelines which can help prevent obesity.

Guideline i) _____

Guideline ii) _____

(2 marks)

www.StudentBounty.com
Homework Help & Pastpapers

StudentBounty.com

ii. Choose **one** guideline from b) i) and suggest how it can be put into practice when preparing family meals.

Guideline: _____

Suggestions:

- _____
  _____
- _____
  _____
- _____
  _____

(2, 2, 2 marks)

iii. Suggest **two** types of exercise that would be suitable for an obese six year old schoolchild.

- _____
- _____

(1 mark)

6a. Below is a list of ingredients found in a convenience food. Identify the diet related disease which can be caused by each food by matching Column A with Column B.

	A		B
i.	cheddar cheese		high blood pressure
ii.	bacon		heart disease
iii.	cane sugar		high blood cholesterol
iv.	red meat		Diabetes

(2 marks)

b. Convenience food have become very popular in meal preparation.
List **two** advantages and **two** disadvantages of using convenience food.

Advantages	Disadvantages
i. _____	i. _____
_____	_____
ii. _____	ii. _____
_____	_____

(2, 2 marks)

www.StudentBounty.com
Homework Help & Pastpapers

StudentBounty.com

c.

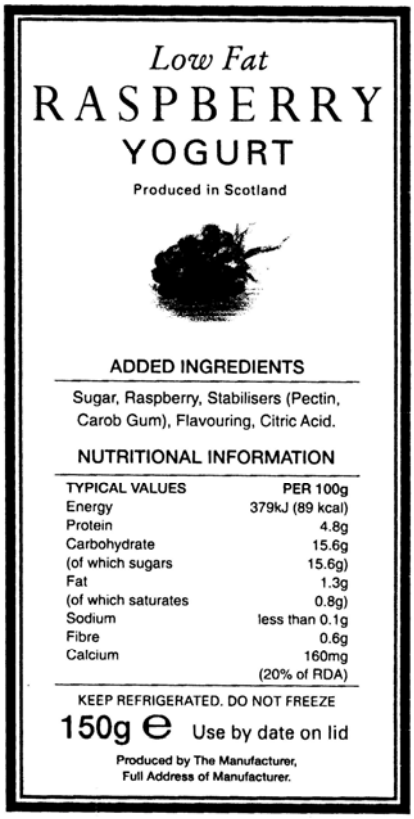

Look carefully at the label and list **four** important pieces of information. Also identify why each piece of information is important.

Low Fat

RASPBERRY

YOGURT

Produced in Scotland

ADDED INGREDIENTS

Sugar, Raspberry, Stabilisers (Pectin, Carob Gum), Flavouring, Citric Acid.

NUTRITIONAL INFORMATION

TYPICAL VALUES	PER 100g
Energy	379kJ (89 kcal)
Protein	4.8g
Carbohydrate	15.6g
(of which sugars	15.6g)
Fat	1.3g
(of which saturates	0.8g)
Sodium	less than 0.1g
Fibre	0.6g
Calcium	160mg (20% of RDA)

KEEP REFRIGERATED. DO NOT FREEZE

150g ℮ Use by date on lid

Produced by The Manufacturer, Full Address of Manufacturer.

Information	Importance for Consumer
• _____	• _____
• _____	• _____
• _____	• _____
• _____	• _____

(2, 4 marks)

www.StudentBounty.com
Homework Help & Pastpapers

StudentBounty.com

d. i. Name **three** different types of packaging materials used in the food industry and give an example of a food packed in it.

Packaging Material	Use
•	•
•	•
•	•

(1½, 1½ marks)

ii. As a green consumer, what must you keep in mind when choosing packaging materials to make sure that they cause the least harm to the environment?

- _____
- _____

(2 marks)

7. Freezing is a method of storing food for a long time.

a. Name **six** foods / dishes which freeze well.

i. _____ ii. _____ iii. _____

iv. _____ v. _____ vi. _____

(3 marks)

b. Write down **two** rules you would follow when freezing food at home.

(an example has been done for you)

RULES

i. *Make sure food to be frozen is really fresh.*

ii. _____

_____

iii. _____

_____

(2, 2 marks)

www.StudentBounty.com
Homework Help & Pastpapers

StudentBounty.com

c. The foods listed below do not freeze well. What happens when they are frozen?

Unsuitable for freezing	**What happens when frozen.**
Bananas	•
Whole Eggs	•
Mayonnaise	•
Whole Tomatoes	•

(4 marks)

8a.

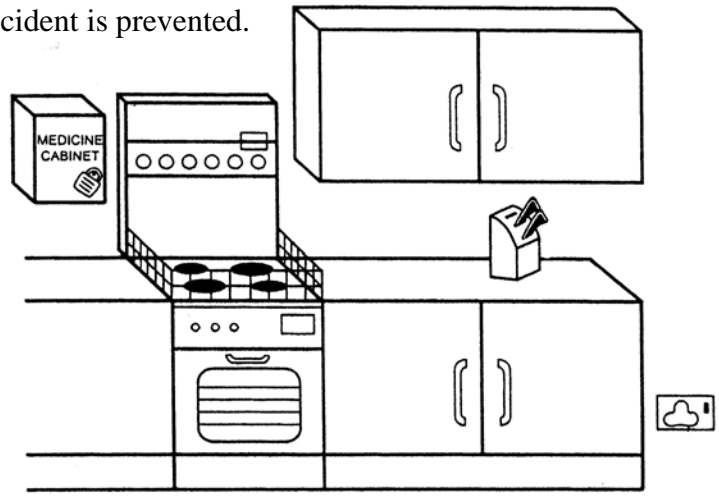

Below is the kitchen of a family with young children. Find **three** safety features which ensure that young children do not have accidents.

Also write down how the accident is prevented.

Safety Feature	**How Accident is Prevented**
• _____	• _____
• _____	• _____
• _____	• _____

(3, 3 marks)

www.StudentBounty.com
Homework Help & Pastpapers

StudentBounty.com

b. Hygiene is very important in the kitchen.

List **two** kitchen hygiene rules and explain why each rule is important.

Hygiene Rule 1: _____

Importance: _____

_____

(1, 2 marks)

Hygiene Rule 2: _____

Importance: _____

_____

(1, 2 marks)

9a. A parent needs to buy a detergent for washing the baby's clothes. The detergent must be:

- easy to measure
- suitable for sensitive skin
- suitable for washing at low temperatures
- leaves clothes soft

Look at the information below.

Information about detergents		
A	B	C
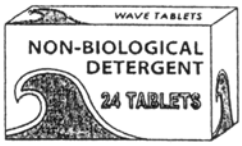	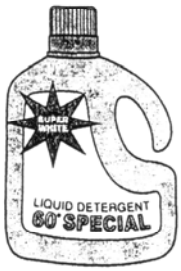	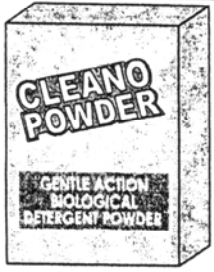
* Tablets * Non-biological * Fragrance free * Built in softener * Use from 30°C–90°C	* Liquid detergent * Biological * Forest fragrance * Built in softener * Best results from 60°C	* Powder detergent * Biological * Ocean fragrance * Co-ordinating softener available * Use from 40°C–90°C

www.StudentBounty.com
Homework Help & Pastpapers

StudentBounty.com

i. Which detergent do you think is the best choice?

Detergent _____

(1 mark)

ii. Give **two** reasons for your choice of detergent.

Reason 1 _____

_____

Reason 2 _____

_____

(2, 2 marks)

b.

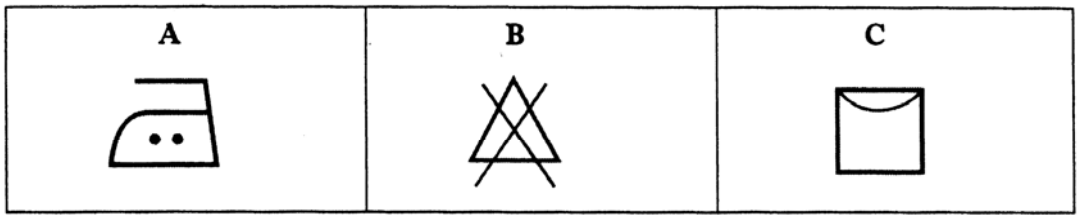

The following symbols were found on a care label. What does each symbol mean?

Symbol A

Meaning: _____

Symbol B

Meaning: _____

Symbol C

Meaning: _____

(1, 1, 1 marks)

www.StudentBounty.com
Homework Help & Pastpapers