StudentBounty.com

JUNIOR LYCEUM ANNUAL EXAMINATIONS 2009

Directorate for Quality and Standards in Education
Educational Assessment Unit

FORM 4 **TEXTILES STUDIES** **TIME: 1h 30min**

Name: _____ **Class:** _____

1a.

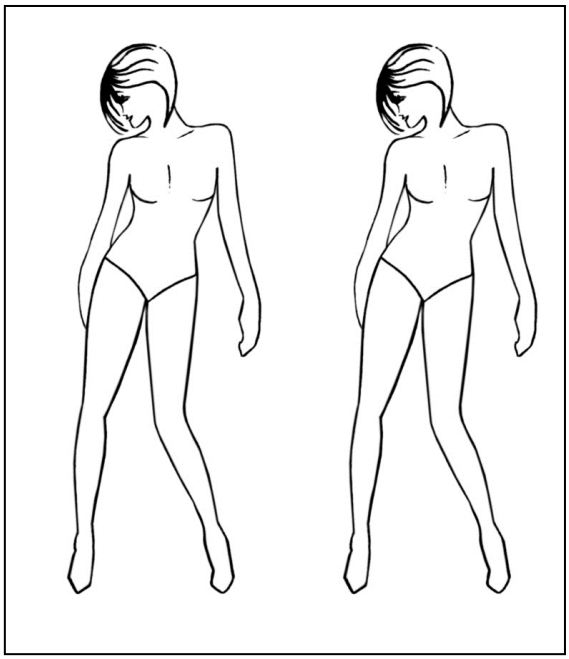

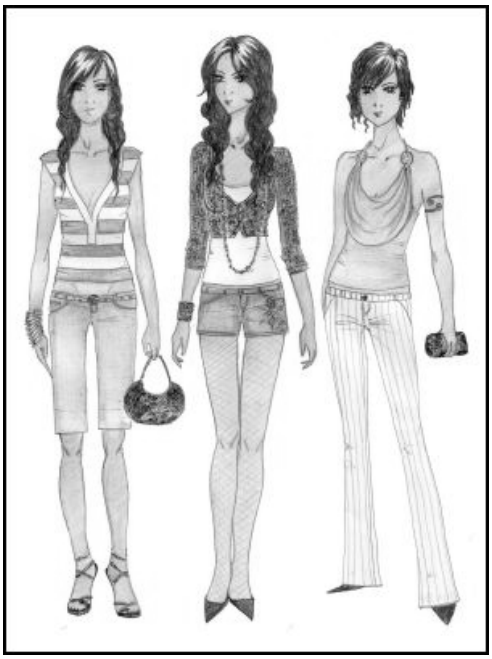

These trousers are designed for teenagers. Using the templates to help you, design another **two** pairs of trousers. Sketch tops and accessories to match the new trousers.

(3, 3, 2, 2, 2 marks)

b. List **two** factors that influence fashion designers when they are designing new collections.

_____

_____ (2 marks)

c. Give the names of **two** fashion designers which you admire.

_____ _____ (2 marks)

d. Name a suitable fabric for **one** of the trousers.

Fabric _____ (1 mark)

e. List **two** properties of this fabric.

_____

_____ (2 marks)

www.StudentBounty.com
Homework Help & Pastpapers

StudentBounty.com

f. Describe an experiment you could carry out to find out **one** of these properties. Draw a diagram of the experiment.

Experiment. _____ (1 mark)

Diagram **Method**

_____

_____

_____ (2, 3 marks)

2. 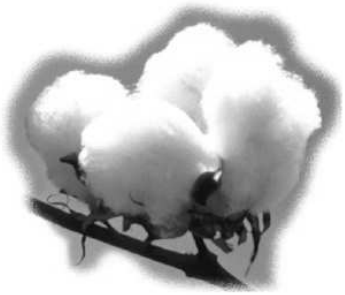

Cotton is widely used in the clothing industry, because of its natural good properties. It is often used as a blend with synthetic fibres.

a. Name **one** common cotton/synthetic blend.

_____ (1 mark)

b. What properties will cotton gain when blended with this fibre? Name **two**.

_____ _____ (2 marks)

c. Prepare a care label to be attached to garments made from this fabric.

washing	**drying**
bleaching	**ironing**

(4 marks)

3a.

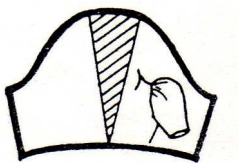

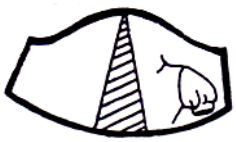

Identify the **two** pattern alterations shown in the diagrams.

(i) _____ (ii) _____ (2 marks)

www.StudentBounty.com
Homework Help & Pastpapers

StudentBounty.com

b. Describe briefly how each pattern piece is altered.

(i) _____

(ii) _____ (2, 2 ma

4.

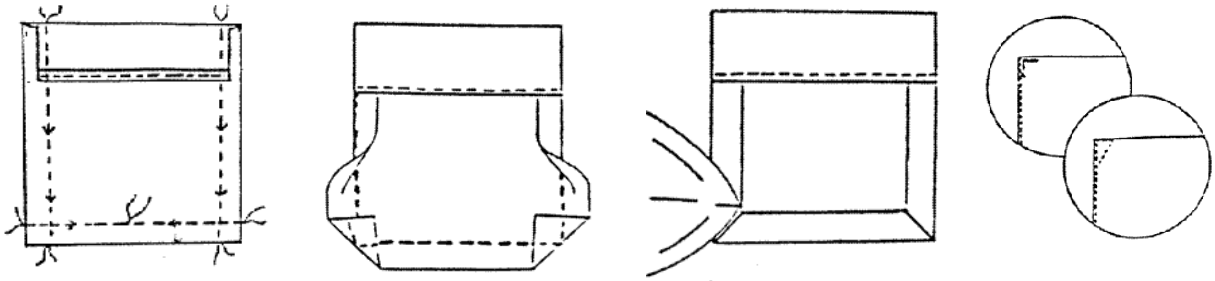

With the help of these diagrams, explain how to make a patch pocket.

(i) (ii) (iii) (iv)

(i) _____

_____

(ii) _____

_____

(iii)_____

_____

(iv)_____

_____

(2, 2, 2, 2 marks)

5.

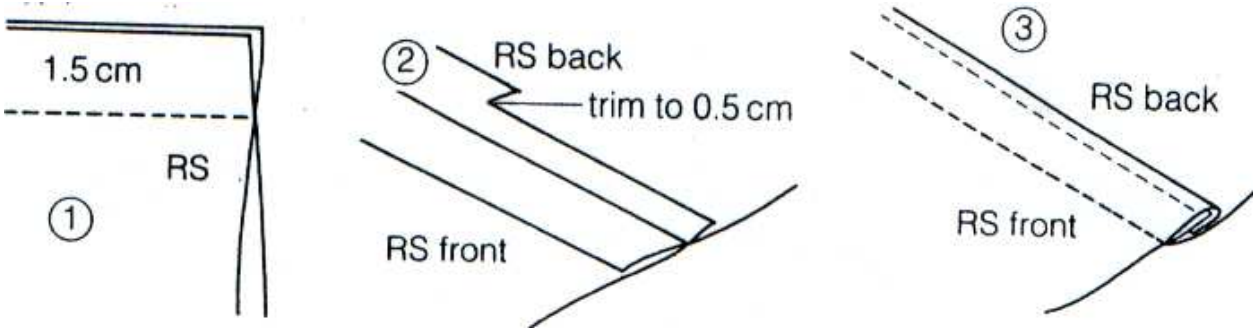

This seam is widely used when sewing trousers.

a. Name the seam _____ (1 mark)

b. Write in point form how to make up the seam.

(i) _____

(ii) _____

(iii) _____

(iv) _____

(v) _____

(vi) _____

(6 marks)

www.StudentBounty.com
Homework Help & Pastpapers

StudentBounty.com

6a. On the diagram of the sewing machine provided label the following parts:

(i) tension discs (ii) balance wheel (iii) bobbin w

(iv) needle clamp (v) stitch regulator (5 ma

b.

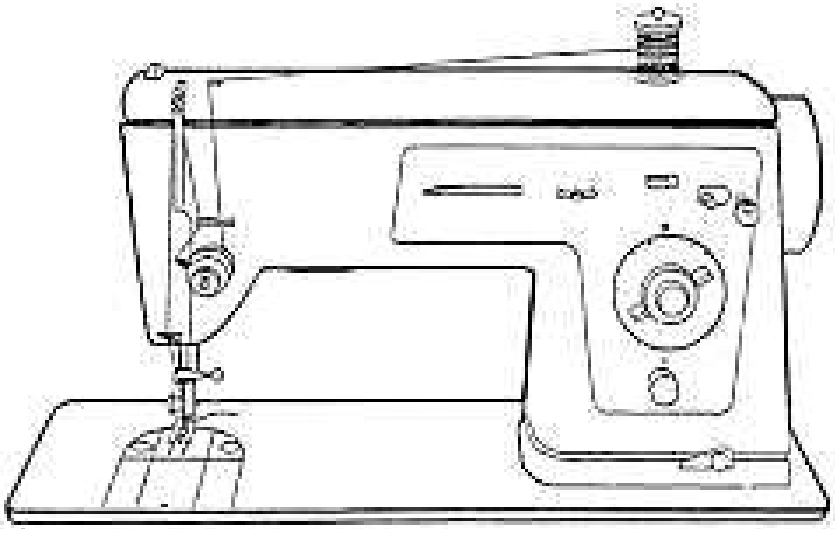

This machine does not have a free arm. What is the use of the free arm in a sewing machine?

_____

(2 marks)

c. Name **three** important safety rules to be kept in mind when using a sewing machine.

(i) _____

(ii) _____

(iii)_____

(3 marks)

d. Explain the difference between pressing and ironing.

_____

_____

(2 marks)

e. 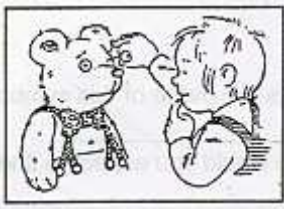

This picture shows that soft toys for toddlers need to be chosen very carefully.

Name the risk for the child if he plays with this toy.

_____

(1 mark)

f. What would make the toy safer for small children to play with?

_____

(2 marks)

www.StudentBounty.com
Homework Help & Pastpapers

StudentBounty.com

g.

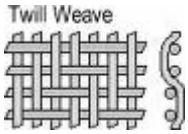

Name **one** fabric commonly constructed *(made)* with a twill weave pattern.

_____ (

h. Name **one** important property of twill weave fabrics.

_____ (1 mark)

i. Name and draw another type of weave.

Name _____ (1 mark)

Draw →

j.

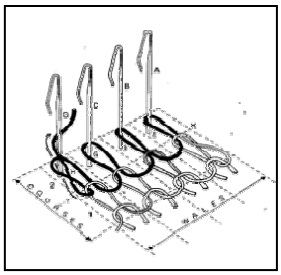

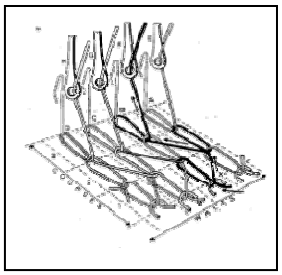

Knitting is another way of making fabric. Name these **two** types of knitting. Give **one** property of each type of knitting.

(i)_____ (ii)_____ (2 marks)

(i)_____ (ii)_____ (2 marks)

7a.

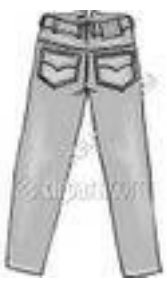

We often throw away clothes because they are no longer fashionable. This all goes into landfills causing pollution. Jeans and T shirts are the commonest clothes we discard *(throw away)*. T shirts can be cut into strips and woven into rugs.

Sketch **two** ideas of what you can make from jeans, making clear diagrams of your work.

(2, 2 marks)

b. The stitching of a new pair of jeans has frayed during the first wash. Write **three** things you have a right to ask for, when you go back with it to the shop to complain.

(i) _____

(ii) _____

(iii) _____ (3 marks)

www.StudentBounty.com
Homework Help & Pastpapers

StudentBounty.com

8.

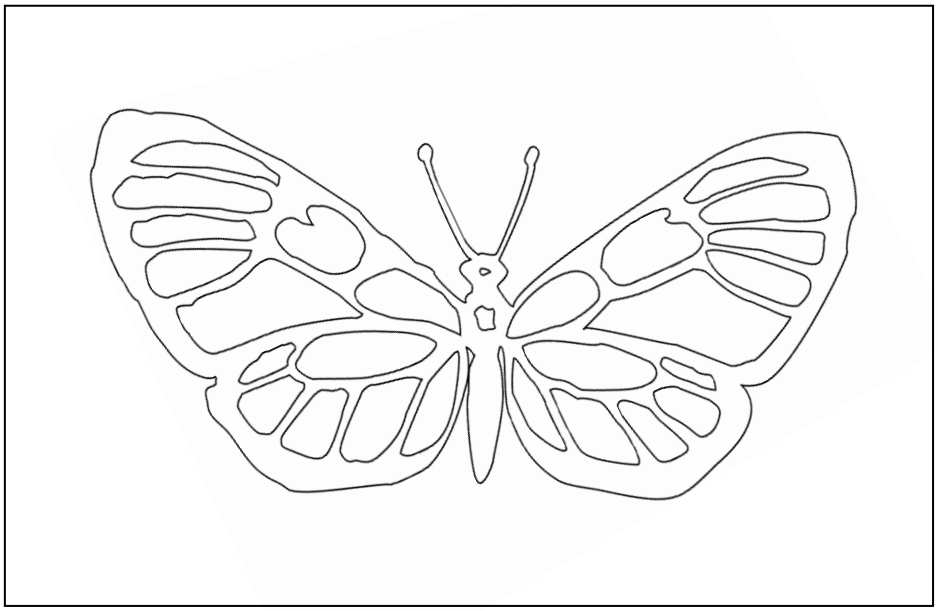

This picture of a butterfly was created to be embroidered on a set of cushions for a playroom. On the picture mark these details:

a. Choose **three** embroidery stitches and draw on the design, showing clearly where each stitch will be worked. Name each stitch used. (3, 3 marks)

b. Suggest a colour scheme using **three** colours. Colour in carefully without covering stitches. (3 marks)

c. Name a suitable fabric for the background. Give a reason for your choice.

Fabric _____ (1 mark)

Reason _____

_____(2 marks)

d. Suggest **two** decorations that can be added to the design to make it more interesting.

_____ _____ (2 marks)

e. Name **two** techniques *(methods)* that can be used to make up the design *(butterfly)*.

_____ _____ (2 marks)

e. Name **two** other items where this design can be used.

Example- the design can be stencilled on the curtains of the same room.

_____ _____ (2 marks)

www.StudentBounty.com
Homework Help & Pastpapers