StudentBounty.com

JUNIOR LYCEUM ANNUAL EXAMINATIONS 2009

Directorate for Quality and Standards in Education
Educational Assessment Unit

FORM 2 **TEXTILES STUDIES** **TIME: 1h 30min**

Name: _____ **Class:** _____

1.

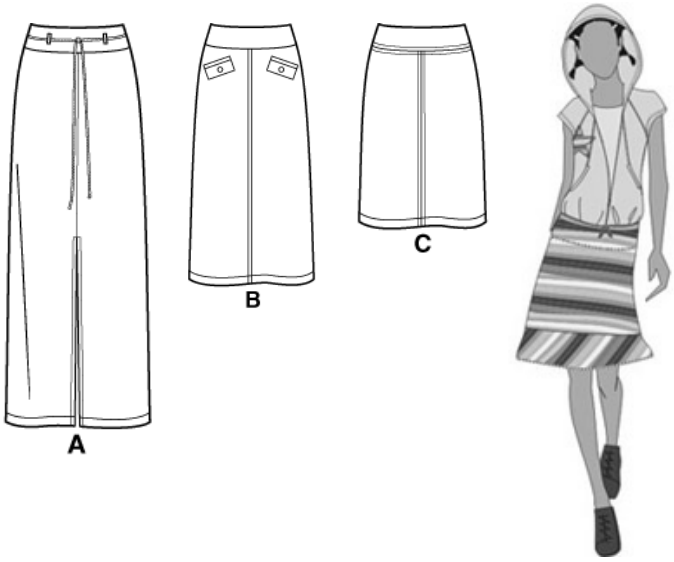

These are the sketches of a pencil skirt.
   They are variations of the same pattern.

a. Name a suitable fabric for the skirt.

_____ (1 mark)

b. Give **two** reasons for choosing this fabric.

(i) _____

_____

(ii)_____

_____

(2, 2 marks)

c. On the template provided, draw **two** other style variations of this skirt.

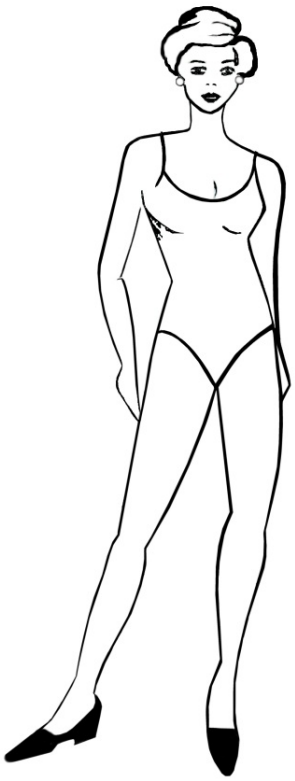

A

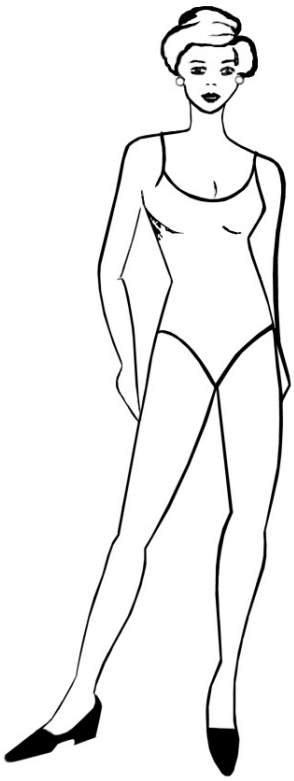

B

(3, 3 marks)

www.StudentBounty.com
Homework Help & Pastpapers

StudentBounty.com

d. Name an occasion where you can wear each skirt.

Skirt A _____

Skirt B _____ (1, 1 marks)

e. Clothes are usually exposed to sunlight when we hang them on the roof to dry.

Describe an experiment to find out if the fabric you have chosen in *Question 1*a is resistant to sunlight. Draw a diagram to illustrate your answer.

Diagram **Method**

i. _____

ii. _____

iii. _____

iv. _____

(2, 4 marks)

f.

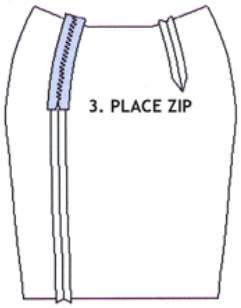

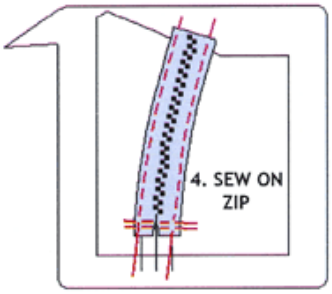

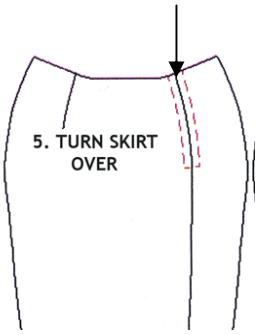

The diagrams show how a zip is inserted at the skirt back. Using the diagrams to help you, explain how to insert the zip, by completing these sentences.

1. Tack and machine centre back seam.
2. Tack zip opening securely.
3. Place zip _____.
4. Sew on zip _____.
5. Turn skirt over _____.
6. _____. (4 marks)

g.

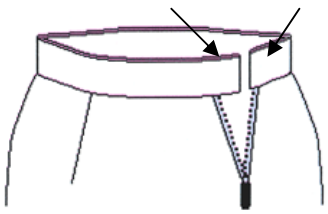

Name **one** type of fastener suitable for closing the waistband. Draw the fastener on the diagram, where the arrows are pointing.

(2 marks)

www.StudentBounty.com
Homework Help & Pastpapers

StudentBounty.com

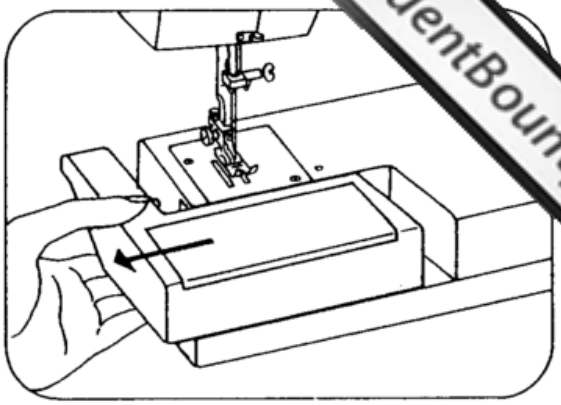

2a. Name the part of the sewing machine indicated by the arrow.

_____ (1 mark)

b. State the function of this part.

_____

_____

(2 marks)

c. Name **two** other parts of the sewing machine that can be seen in the picture.

(i) _____ (ii) _____ (2 marks)

d.

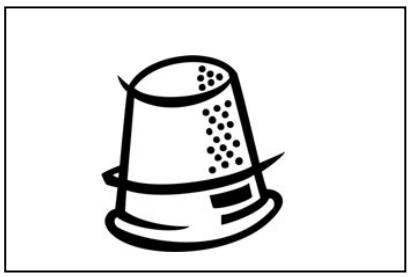

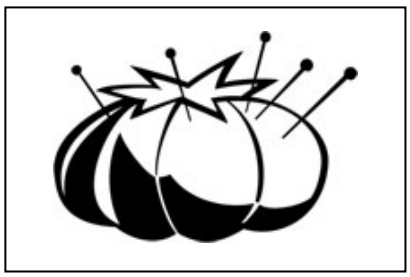

Name these **two** sewing tools.

(i) _____ (ii) _____ (2 marks)

e. Name **two** other small tools found in the needlework box.

(i) _____ (ii) _____ (2 marks)

f. Safety when ironing clothes is very important. List **three** safety rules to be kept in mind when using an iron.

(i) _____

(ii) _____

(iii)_____

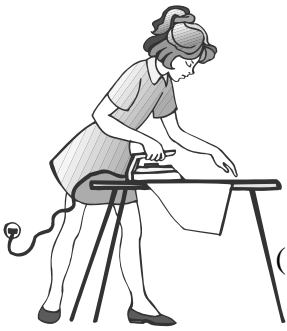

(3 marks)

g. Name **two** pieces of equipment used for ironing.

(i) _____ (ii) _____ (2 marks)

h. Draw the symbol and give the temperature for ironing these fabrics.

Cotton

Symbol →

Silk

Symbol →

Temperature _____ **Temperature** _____ (2, 2 marks)

www.StudentBounty.com
Homework Help & Pastpapers

StudentBounty.com

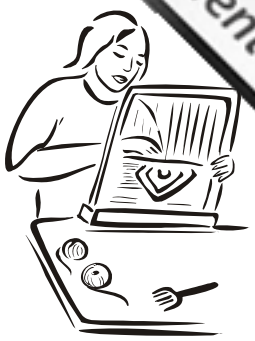

3. Fabrics are constructed (made) in different ways. One method is weaving.

a. Weaving is worked on a machine called a _____.

(1 mark)

b. Weaving is made up of two sets of threads, the _____ thread and the _____ thread. (2 marks)

c. Describe a project you can make with weaving, by drawing your design in the box provided.

d.

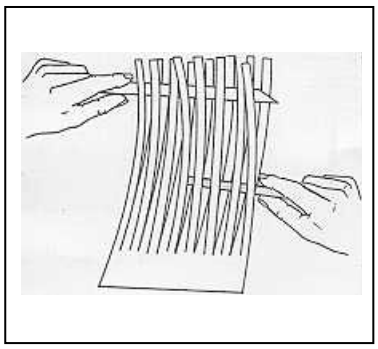

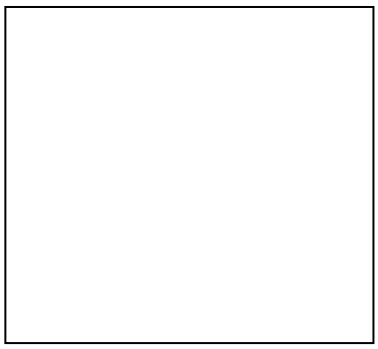

Name the item. _____ (1 mark)

(4 marks)

e.

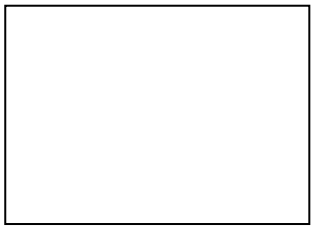

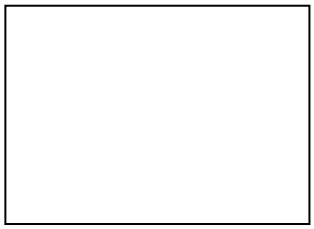

Name and draw **two** types of weaves.

(i) _____ (ii) _____ (2, 2 marks)

4a.

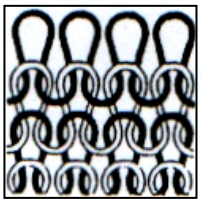

Name this method of fabric construction.

_____ (1 mark)

b. List **two** items that can be made with this fabric.

(i) _____ (ii) _____ (2 marks)

c.

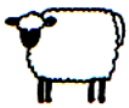

Woollen items are usually made in this way.

Wool is a natural fibre. Name the other natural fibres.

Natural Fibres

Wool _____ _____ _____

(3 marks)

www.StudentBounty.com
Homework Help & Pastpapers

StudentBounty.com

d. Wool is warm to wear. Name **two** other properties of wool.

(i) _____ (ii) _____ (2 ma

e. Wool needs to be washed carefully.

Explain how you would wash a jersey made from wool. Include a care label with washing, bleaching, drying and ironing instructions.

(i) _____

(ii) _____

(iii)_____

(iv)_____

(4, 4 marks)

f.

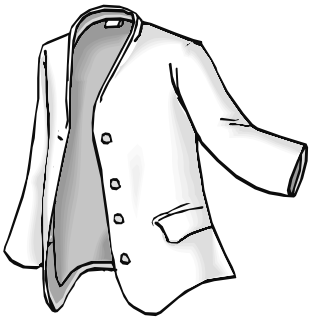

Recycling is very important to preserve our environment.

Name and draw **two** small new items you can make from an old uniform blazer made from felt. Colour your new items and show all details.

From an old blazer we can make: _____ _____

(3, 1, 3, 1 marks)

g. Name and draw the open seam which you might need to sew the new items.

Diagrams **Method**

(i) _____

(ii) _____

(iii) _____

(iv) _____

(v) _____

(2, 5 marks)

h. Name and draw **one** way of neatening an open seam.

Name _____ **Draw**

(1, 3 marks)

www.StudentBounty.com
Homework Help & Pastpapers

5a.

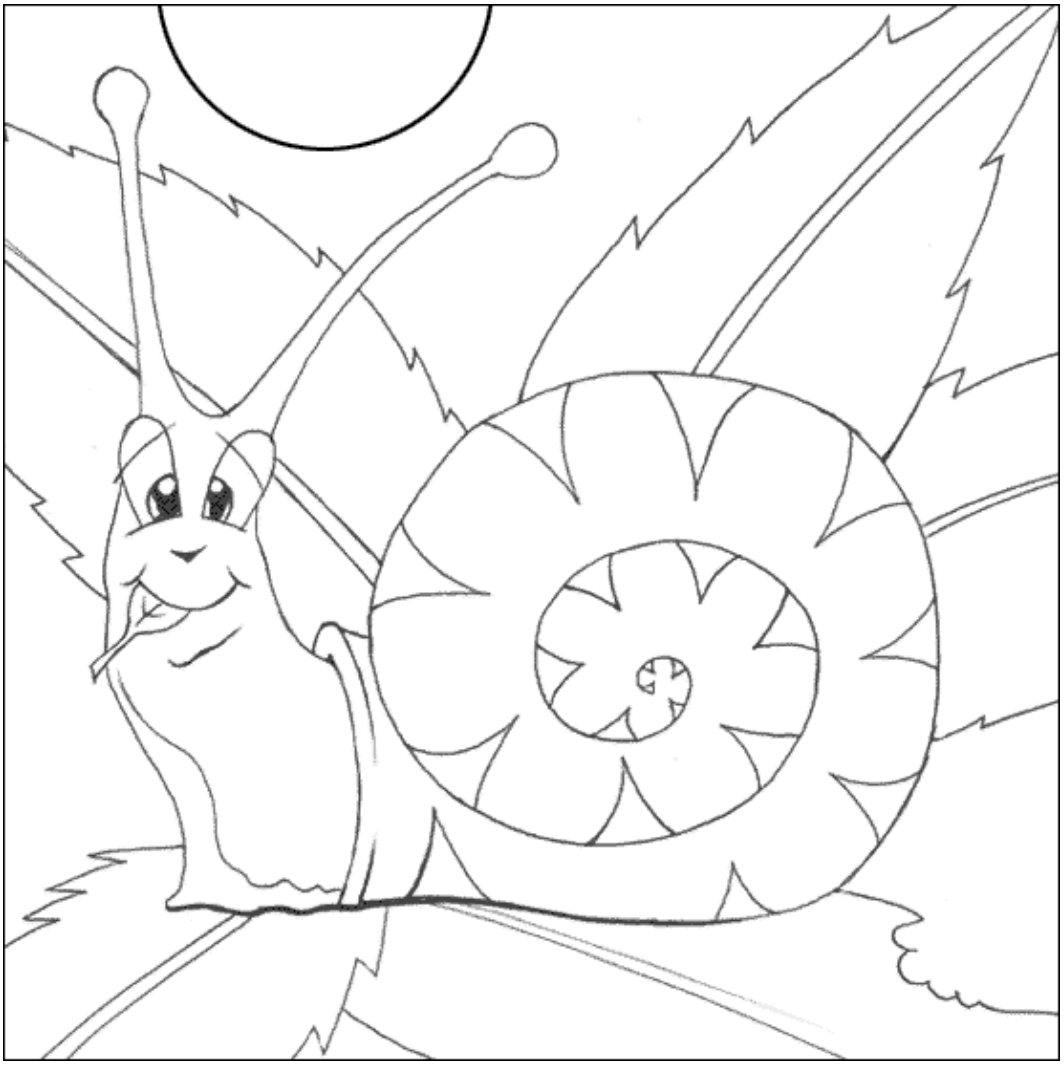

This is a picture of a collage. Fill in **three** embroidery stitches that can be used to de
picture. (3, 3 ma

b. Suggest a fabric suitable for the background of the collage.

_____ (1 mark)

c. Colour the design. (3, marks)

StudentBounty.com

www.StudentBounty.com
Homework Help & Pastpapers