StudentBounty.com

DIRECTORATE FOR QUALITY AND STANDARDS IN EDUCATION
Department for Curriculum Management and eLearning
Educational Assessment Unit
Annual Examinations for Secondary Schools 2012

Trac

FORM 4 **GEOGRAPHY (GENERAL)** **TIME: 1h 30min**

Name: _____ **Class:** _____

Answer all questions in the space provided.

1. (a) Use the world map on page 5 to name the seas lettered **A** and **B**.
Choose from: **North Sea, Arabian Sea, Coral Sea, Mediterranean Sea, Aral Sea.**
(2)

(b) The countries listed below have their coastline touching either the North Sea or the Mediterranean Sea. Place the countries that have a coastline with the North Sea in the first column and those touching the Mediterranean Sea in the second column.

Malta, Greece, Denmark, Netherlands, Italy, Great Britain

North Sea	*Mediterranean Sea*

(3)

(c) List **four** ways how the North Sea is being polluted.

_____

_____

_____

_____

_____

(4)

(d) Underline the desert marked by the letter **C** on the world map on page 5.
Choose from: **Namib Desert, Australian Desert, Sahara Desert, Arabian Desert**. **(2)**

www.StudentBounty.com
Homework Help & Pastpapers

StudentBounty.com

(e) Shade the factors that affect the population density of the desert named above.

Very hot | **Good fertile soil** | **Very dry**

Good water supply | **Poor soils** | **Good communications**

(3)

(f) Name the country shaded and marked by the letter **D**.
Choose from: **India, China, Bangladesh, Australia.**

_____ **(2)**

(g) The population of country **D** is dense. What does this mean?

_____

_____

_____

(2)

(h) Name the countries marked by the letters **E**, **F** and **G** which are major oil producing countries. Choose from: **Libya, Canada, Egypt, USA (Alaska), Mexico, Indonesia, Australia, Jamaica.**

E	
F	
G	

(3)

(i) Why, do you think, is it difficult to drill for oil in the country marked by the letter **G**?
Tick (✓) the correct answer.

Drilling for oil is difficult because of dense tropical forests.	
Drilling for oil is difficult because it is found in residential areas where people live.	
Drilling for oil is difficult because the ground is frozen.	
Drilling for oil is difficult as the temperatures are very hot during the day.	

(2)

www.StudentBounty.com
Homework Help & Pastpapers

StudentBounty.com

(j) Why, do you think, is it difficult to drill for oil in the country marked by the let
Tick (✓) the correct answer.

Drilling for oil is difficult because of dense tropical forests.	
Drilling for oil is difficult because it is found in residential areas where people live.	
Drilling for oil is difficult because the ground is frozen.	
Drilling for oil is difficult as the temperatures are very hot during the day.	

(2)

(k) Name **two** ways by which oil can be transported from one country to another.

_____

_____ **(2)**

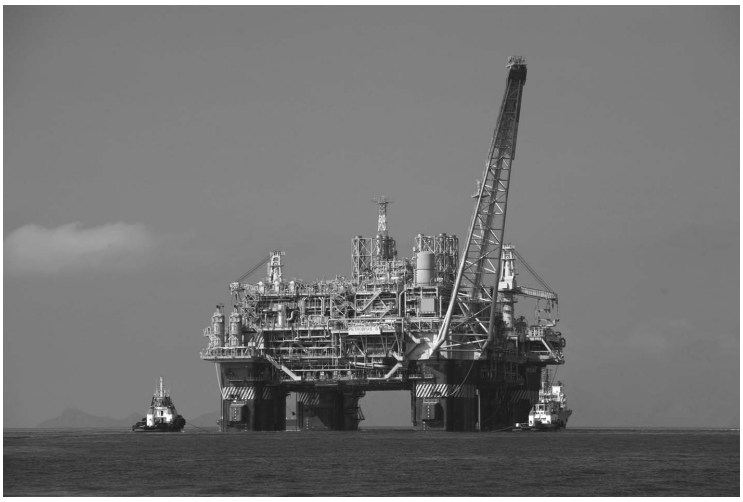

(l) What do we call the structure seen in the photo below?

_____ **(1)**

(m) What are these structures used for?

_____

_____

_____

(2)

www.StudentBounty.com
Homework Help & Pastpapers

(n) Describe **two** ways how structures similar to those seen in question (l) above ca
environment following an explosion.

_____

_____

_____

(2)

(o) Name the cities lettered **H**, **I** and **J** on the World Map on page 5.
Choose your answers from:

Addis Ababa, Seoul, Madras, Mexico City, São Paulo.

H	
I	
J	

(3)

(p) Which city mentioned in the list in question (o) above is found in South America?

_____ **(1)**

(q) Explain why cities such as the ones named in question (o) above are growing at a very fast rate.

_____

_____

_____

_____

_____

(4)

StudentBounty.com
www.StudentBounty.com
Homework Help & Pastpapers

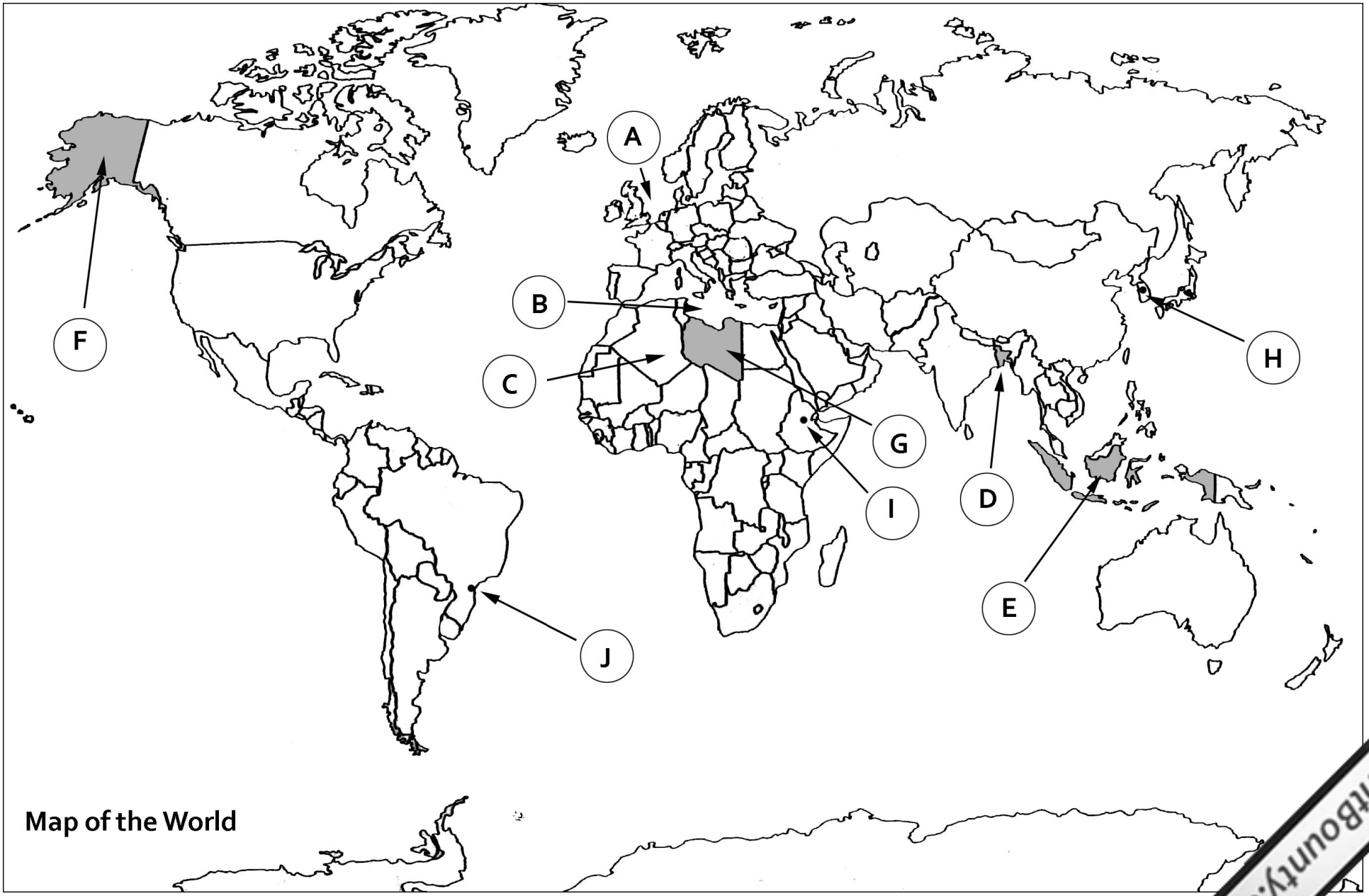

Map of the World

www.StudentBounty.com
Homework Help & Pastpapers
StudentBounty.com

StudentBounty.com

2. (a) Complete these sentences on the process of weathering by using the following

contracts, expands, cooled, onion, desert, roots, acid, statues, plants, water

Onion-skin weathering is very common in _____ areas where the rock is repeatedly heated and _____. As the rock is heated it _____, while as it cools it _____. When this is repeated over and over again, small pieces of the rock surface start to peel like the skin of an _____.

Chemical weathering is caused by _____ which contains small amounts of _____. As a result of chemical weathering _____ usually become pitted and in time are worn away.

Biological weathering is caused by the action of animals and _____. Seeds very often grow in cracks and while they are growing their _____ force these cracks to widen and finally rocks break up.

(10)

(b) By means of labelled diagrams, show how **freeze-thaw weathering** can break up rocks.

(6)

www.StudentBounty.com
Homework Help & Pastpapers

StudentBounty.com

3.

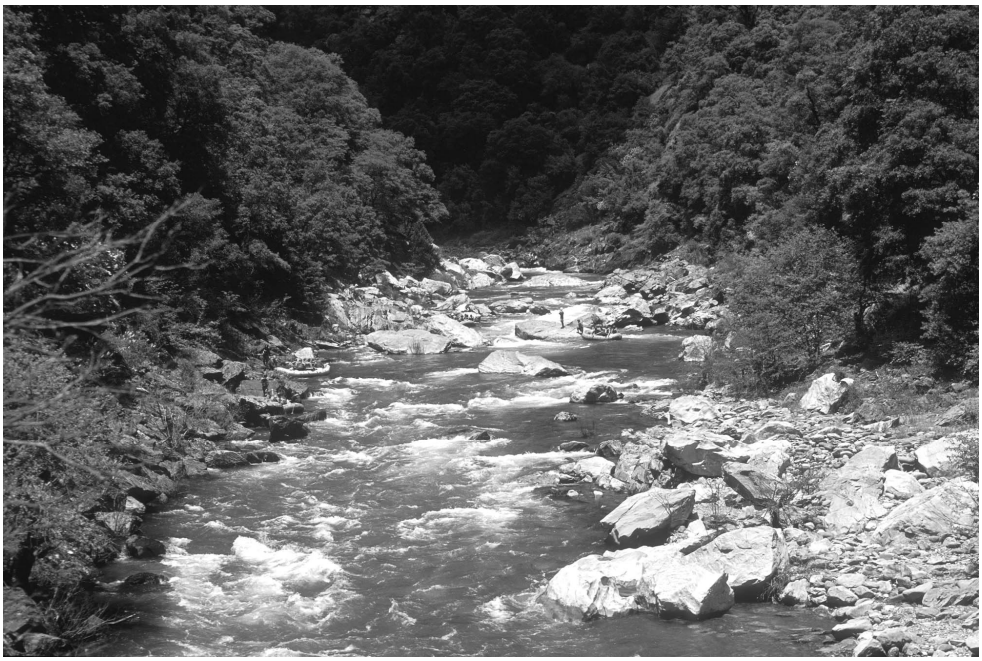

Look carefully at the photo below. It shows a river moving along its course.

(a) Name **four** ways how rivers can be useful to people.

_____

_____

_____

_____

(4)

(b) Describe how the river seen in the picture can erode and move material downstream.

_____

_____

_____

_____

(4)

www.StudentBounty.com
Homework Help & Pastpapers

StudentBounty.com

(c) Write the correct geographical term next to each description.
Choose from: **river source, river mouth, V-shaped valley, U-shaped valley, ri**
river banks, waterfall, meander.

Where a river starts.	
The shape of a river valley in its upper course.	
The bottom of a river channel.	
The sides of a river channel.	

(4)

4.

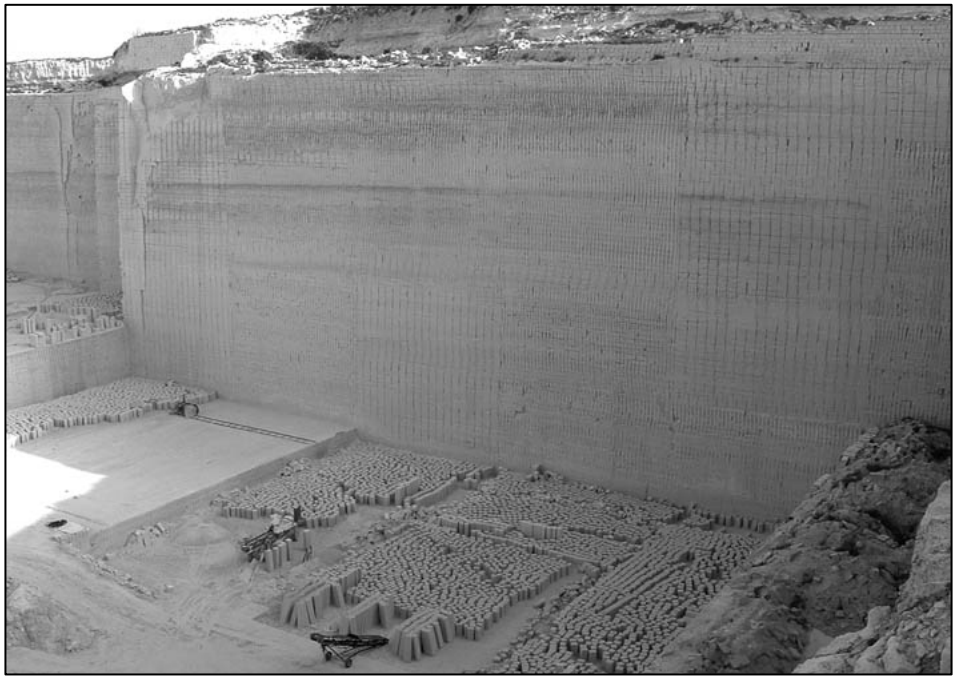

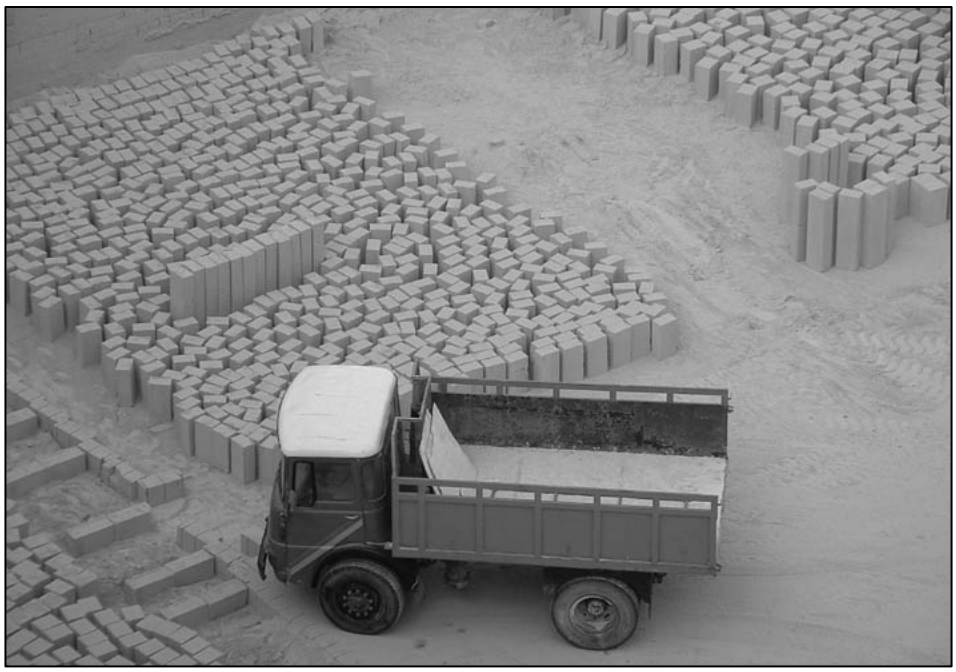

Look carefully at the photos below.

www.StudentBounty.com
Homework Help & Pastpapers

(a) Name the natural resource that is being quarried.

_____

(b) Under which sector of the economy does this occupation fall?
Choose from: **Primary, Secondary** or **Tertiary Industry**.

_____ **(2)**

(c) Why is such an industry important to the economy of Malta?

_____

_____

_____

_____

(2)

(d) List **two** ways how the quarry seen in the picture can create negative effects to the environment and to the people living close by.

_____

_____

_____

_____

_____

(4)

5. (a) What is a **renewable source** of energy?

_____

_____

(2)

(b) Name **two** renewable sources of energy that can easily be used in Malta.

_____

_____ **(2)**

StudentBounty.com
www.StudentBounty.com
Homework Help & Pastpapers

(c) What is **hydro-electricity** and why cannot such a source of power be used in M

_____

_____

_____

_____

_____

(4)

(d) Why, do you think, is the government of Malta encouraging the local population to buy and install renewable sources of energy?

_____

_____

_____

_____

_____

(4)

6.

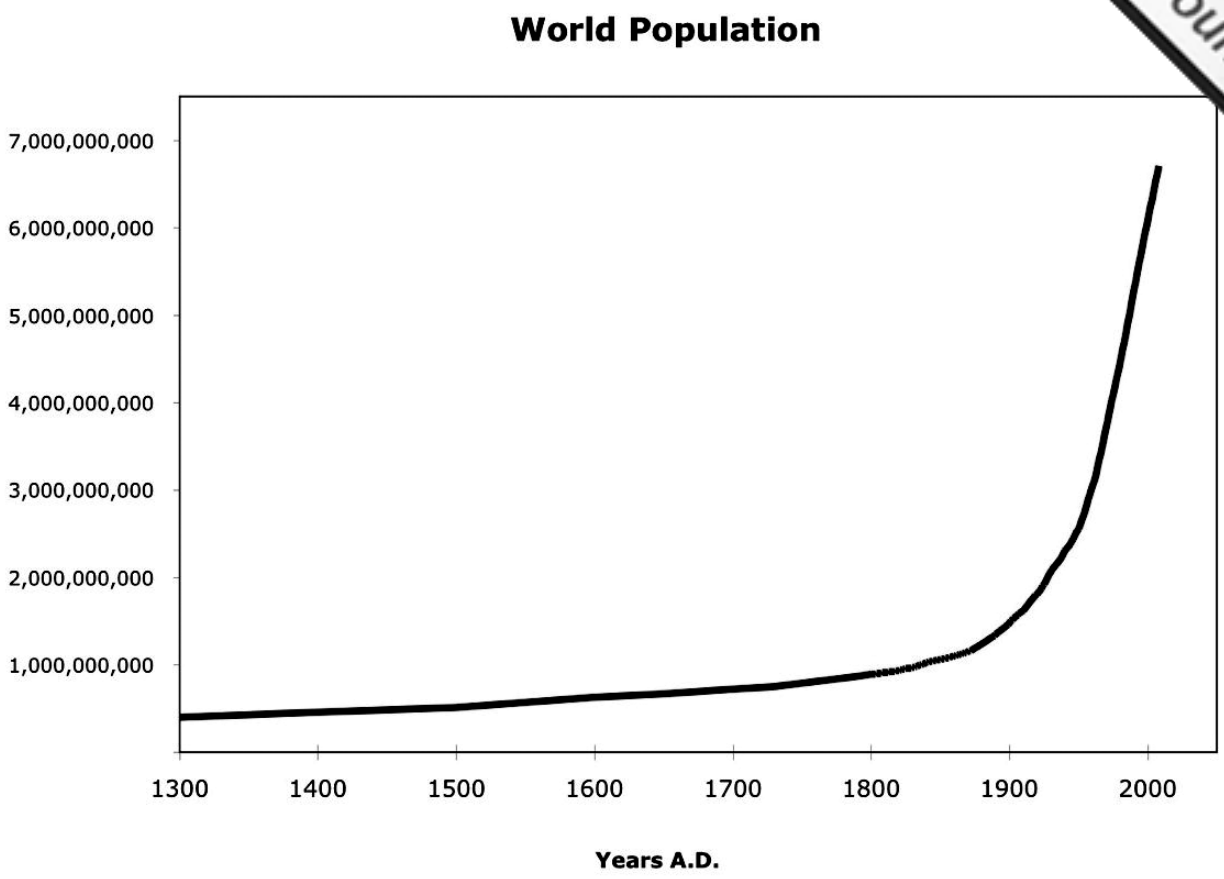

Look carefully at the graph on page 11 entitled **World Population** showing how the world population changed over time. (Note that 1,000,000,000 = 1 billion)

(a) Underline the correct word from the brackets to describe the population of the world.

(i) The population of the world is (**increasing, decreasing, stable**).

(ii) There were less than 1,000,000,000 people in the year (**2000, 1994, 1500**).

(iii) In recent years the population of the world is growing at a (**slow, fast, medium**) rate.

(iv) In 1850 there were (**1, 3, 6**) billion people living on this planet and now it is over (**6, 8, 9**) billion.

(5)

StudentBounty.com
www.StudentBounty.com
Homework Help & Pastpapers

StudentBounty.com

(b) Tick (✓) whether the following statements about population are true or false.

		True	False
i.	Population is growing at a very fast rate in developing countries.		
ii.	The death rate is the number of people who die in a year.		
iii.	If the birth rate and the death rate of a country are the same, then the population will grow.		
iv.	Population increases if the death rate is higher than the birth rate.		
v.	In developed countries the population is growing at a very slow rate.		

(5)

www.StudentBounty.com
Homework Help & Pastpapers

(c) Rewrite the false statements from the above exercise correctly in the space prov

_____

_____

_____

_____

_____

(2)

StudentBounty.com

www.StudentBounty.com
Homework Help & Pastpapers