SECONDARY SCHOOL ANNUAL EXAMINATIONS 2004

Educational Assessment Unit – Education Division

FORM 3 **TEXTILES STUDIES** **TIME: 1h 30min**

Name: _____ **Class:** _____

1.

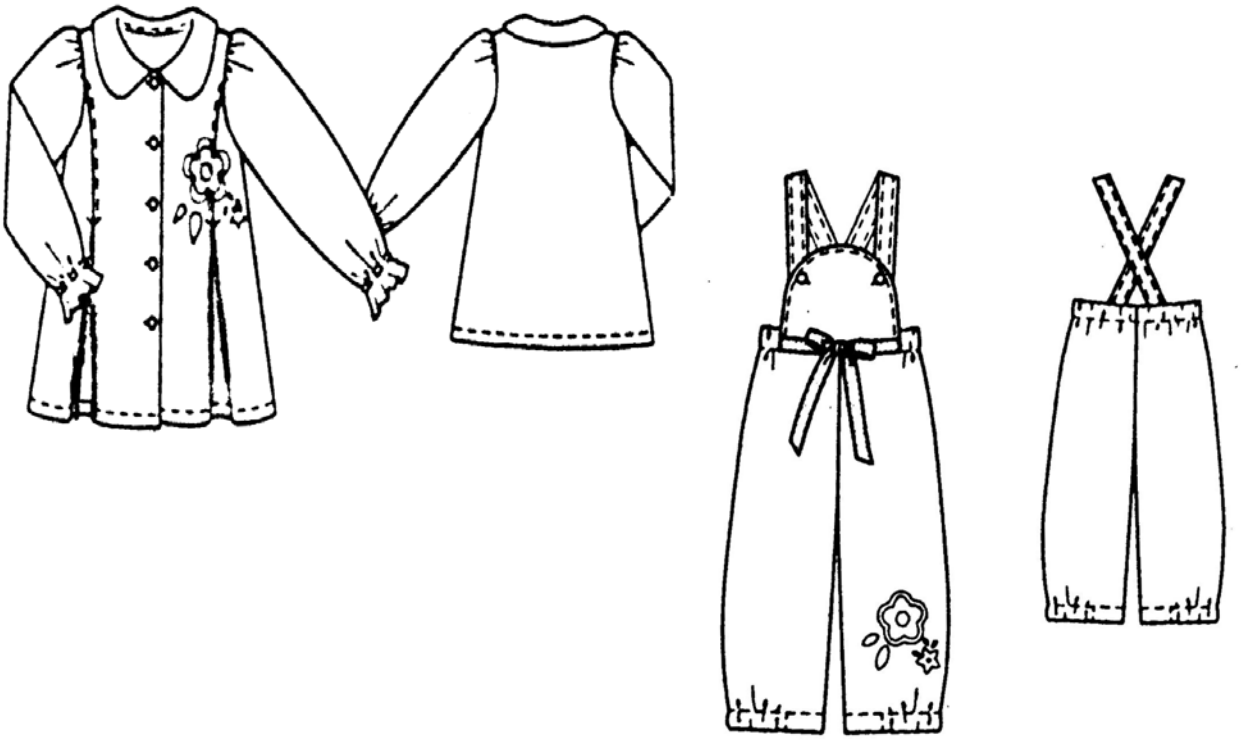

Look at these garments and answer the following questions:

a. For whom would these garments be suitable?

_____ (1 mark)

b. For which occasion can the blouse be worn?

_____ (1 mark)

c. On the diagrams *(question 1a),* name any **two** methods of disposing of fullness.
ex – pleat on each side of blouse.

(i) _____ (ii) _____ (2 marks)

d.

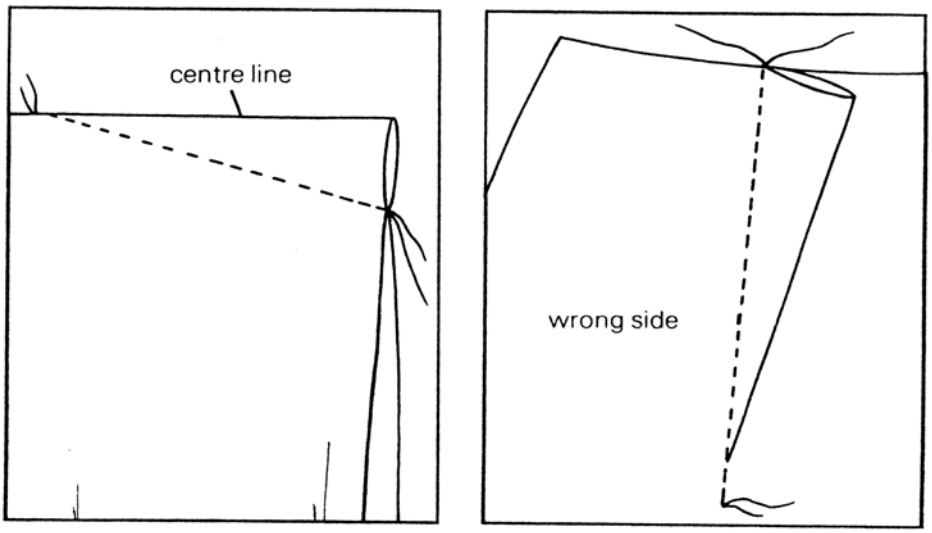

Darts are also methods of disposing of fullness. With the help of these diagrams, explain how to stitch these darts.

(i) _____

(ii) _____

(iii) _____

(iv) _____

(4 marks)

e. Draw **two** garments showing the use of darts. Show front and back views.

Garment 1 **Garment 2**

Front **Back** **Front** **Back**

(2, 2 marks)

f. Name **one** occasion when you can wear these garments.

Garment 1 _____

Garment 2 _____ (1, 1 mark)

g. List **four** Needlework tools required to make **one** of these garments. State the use of each tool.

example

	cutting out shears	**to cut out fabric**
(i)	_____	_____
(ii)	_____	_____
(iii)	_____	_____
(iv)	_____	_____

(4, 4 marks)

h. Buttons and Buttonholes are used on the garments in question 1a. Name **two** other types of fasteners and state where each can be used.

Name _____ **Name** _____

Use _____ **Use** _____

(2, 2 marks)

i. Name and draw **one** type of collar.

Name _____ **Draw**

(1, 1 marks)

2a.

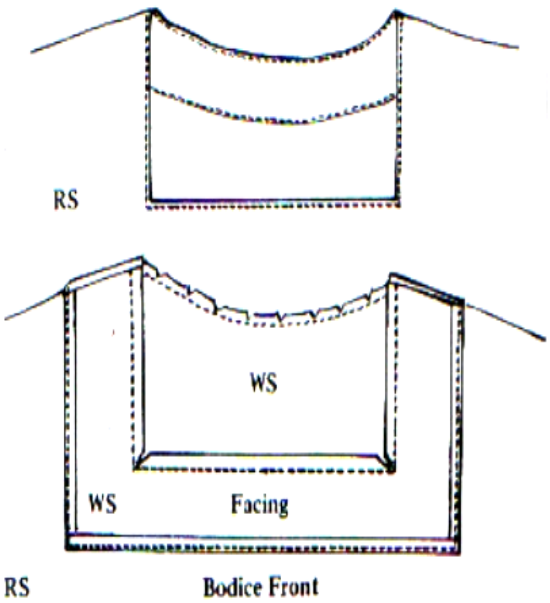

Using the following diagrams, explain how to make and attach the facing to the neckline of a dress.

(i) _____

_____

(ii) _____

_____

(iii) _____

_____

(iv) _____

_____

(v) _____

_____

(vi) _____

_____

(6 marks)

3a.

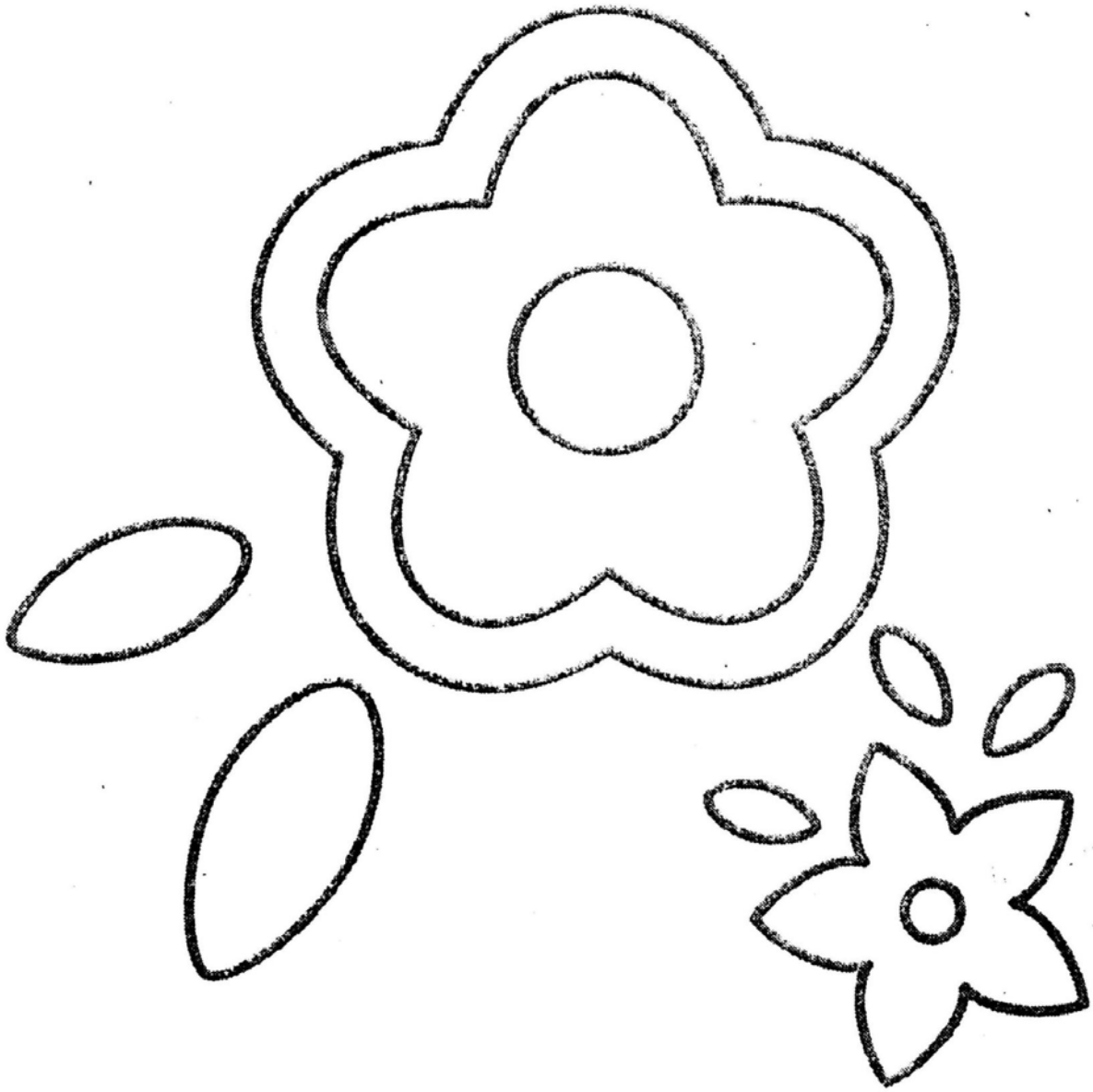

This design is used to decorate the garments in question 1a.
On the diagram label:

(i) **three** colours (3 marks)

(ii) **two** fabrics (2 marks)

(iii) **four** embroidery stitches
(draw and name the stitches.) (4, 4 marks)

(iv) **two** other decorations (2 marks)

b.

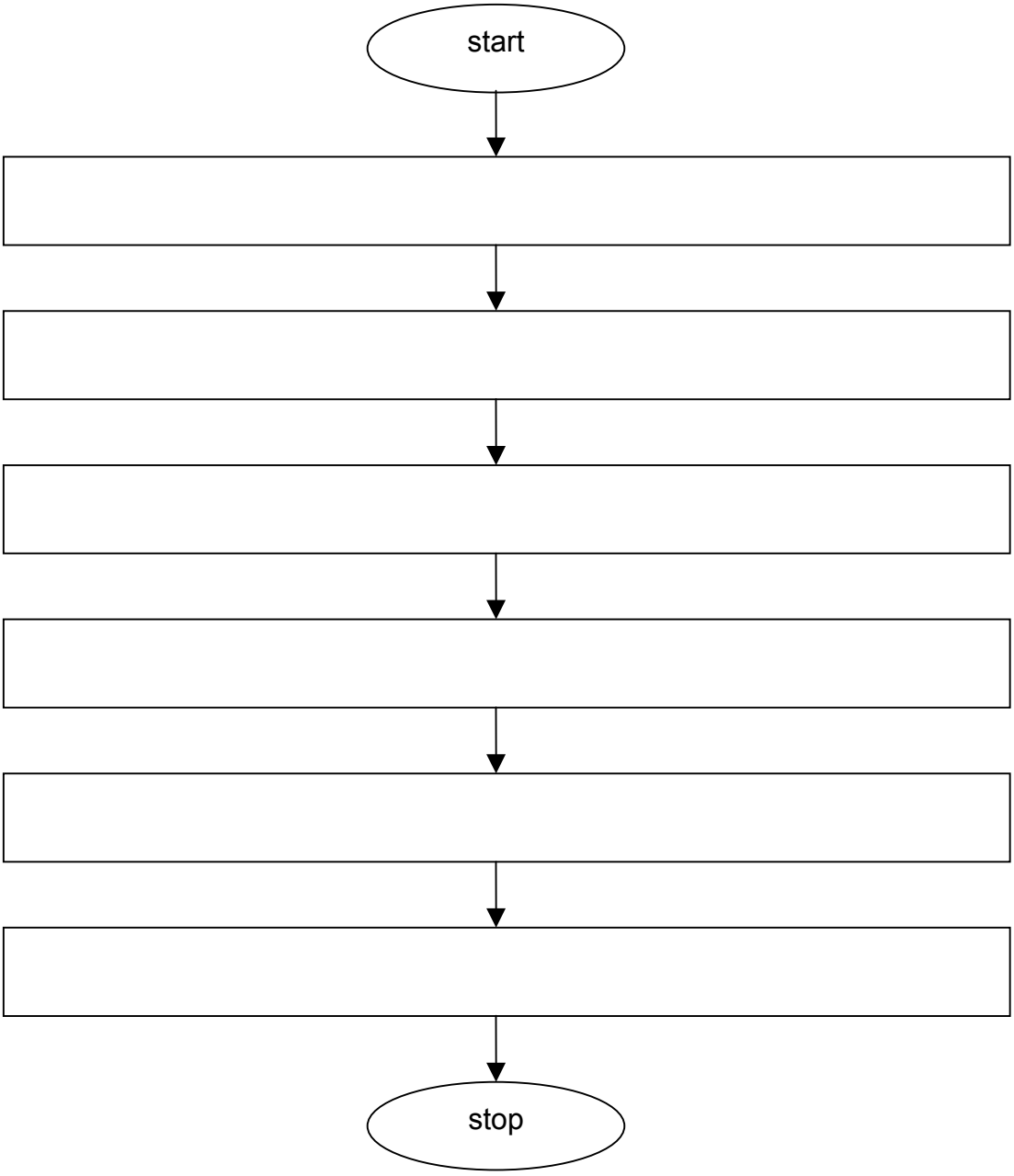

Fill in this flow chart, explaining how to make up this design.

(6 marks)

c. Suggest **two** items where this design can be used.

(i) _____

(ii) _____ (2 marks)

4a.

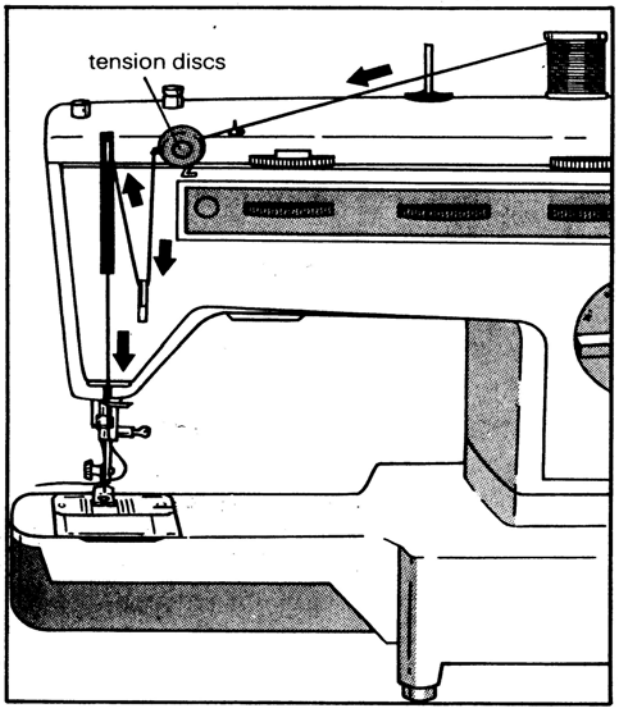

Look at the diagram of this sewing machine. Write the order of threading the machine by completing these sentences.

- Place a spool of thread in the spool pin.
- Pass thread through _____ .
- Through _____ .
- Then through the _____ .
- And finally _____ . (4 marks)

b. Name **three** ironing tools found in the home. State the use of each tool.

	Name	**Use**
(i)	_____	_____
(ii)	_____	_____
(iii)	_____	_____

(3, 3 marks)

c. Write **five** points about the general care of electrical equipment so that they are safe in use.

(i) _____

(ii) _____

(iii) _____

(iv) _____

(v) _____

(5 marks)

5a. The dungaree in question 1a is made of knitted fabric.
Name **one** property of knitted fabric.

Property _____ (1 mark)

b. Many knitted items are made from wool. How can wool be washed to keep it in good condition?

- _____
- _____
- _____
- _____ (4 marks)

c. Draw the care label symbols for washing and drying wool.

washing → [ ] [ ] ← drying

(2 marks)

d. Wool shrinks but does not catch fire.
Describe an experiment to find out if a woollen fabric has **one** of these properties.

Name of Experiment _____ (1 mark)

Diagram

Method

- _____
- _____
- _____
- _____

(2, 4 marks)

e. **Fill in using these words.**

cotton, weaving, linen, fraying, wool, silk, woven, stockings

(i) Knitting is used to make ski pants and __ __ __ __ __ __ __ __ __ .

(ii) Felt and vilene are non w __ __ __ __ fabrics.

(iii) We __ __ __ __ __ is produced (made) on a machine called a loom.

(iv) Woven fabric must be neatened by zig-zag to stop it from __ __ __ __ __ __ __.

(v) __ __ __ __ is a fine fabric and is used to make evening dresses and scarfs.

(vi) __ __ __ __ is warm to wear and is used to make coats and jackets.

(vii) __ __ __ __ __ __ is cool to wear and is suitable for summer.

(viii) __ __ __ __ __ is strong and is used to make tablecloths and napkins.

(8 marks)

6a. Name and draw **two** accessories (example – handbags) fashionable this year.

Name _____ **Name** _____

Draw **Draw**

(2, 2 marks)

b. Name **two** fashion designers you have read about. (*example Gucci*)

(i) _____ (ii) _____

(1 mark)

c. Write a sentence about this year's fashion trends.

_____

_____ (1 mark)