SECONDARY SCHOOL ANNUAL EXAMINATIONS 2004

Educational Assessment Unit – Education Division

FORM 1 **TEXTILES STUDIES** **TIME: 1h 30min**

Name: _____ **Class:** _____

1a.

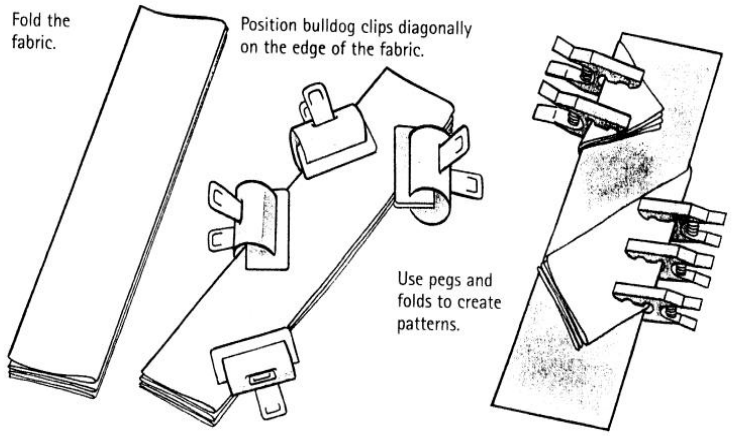

Name this method of colouring fabric.

Random tying

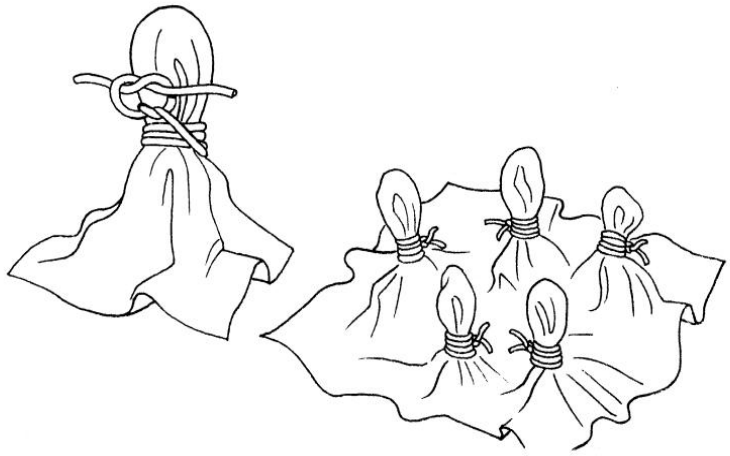

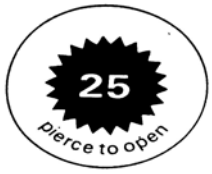

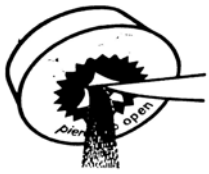

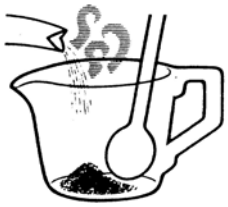

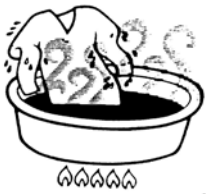

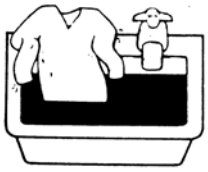

Simply draw up the fabric using your fingers and tie with thread. Do this randomly over the fabric.

Method _____ (1 mark)

b. List **six** things needed to make these designs *(use diagrams to help you)*.

(i) _____ (ii) _____

(iii) _____ (iv) _____

(v) _____ (vi) _____

(6 marks)

c. T. shirts can be dyed *(coloured)* in this way.

Name **three** other things that can be coloured using this method.

(i) _____ (ii) _____ (iii) _____

(3 marks)

d. Name a fabric that can be easily coloured.

Give a reason for choosing this fabric.

Fabric: _____

Reason: _____ (1, 2 marks)

e.

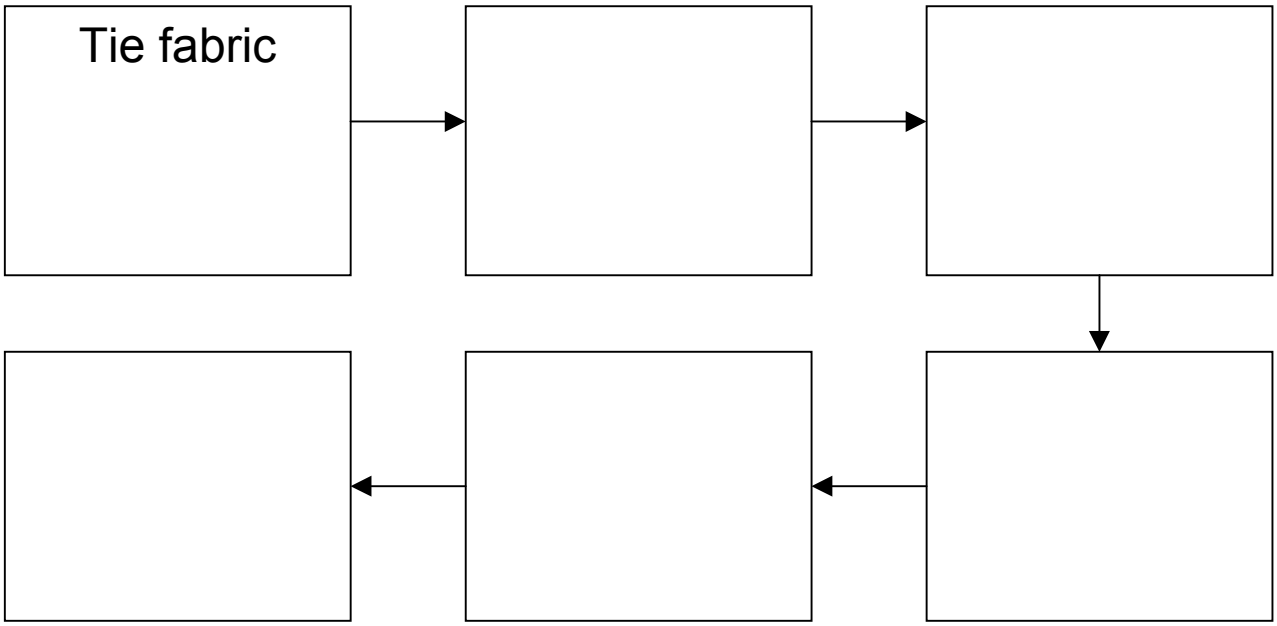

Write the order of work for making this method, by completing this flow chart.

(5 marks)

f. Name **two** safety rules to keep in mind when dyeing fabrics.

(i) _____

(ii) _____

(2 marks)

g. Fruit and vegetables are natural colours.

Name **three** natural food items that can be used to colour fabric.

example: curry powder can be used to colour fabric yellow.

(i) _____ (ii) _____ (iii) _____

(3 marks)

h. Fill in the blanks.

colour fabrics clean salt

Natural dyes help to keep the environment _____. But natural dyes are not _____ fast and fade easily when washed. _____ and vinegar can be used to make _____ colourfast, because they help to fix the dye. (4 marks)

i.

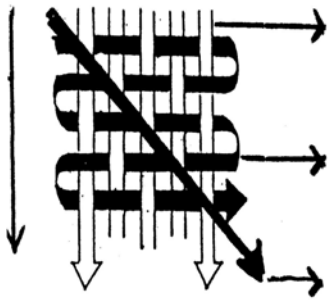

On the diagram mark:

(i) the warp thread

(ii) the weft thread

(iii) the selvedge

(iv) the bias

(4 marks)

j. Draw arrows to match the methods of making fabrics.

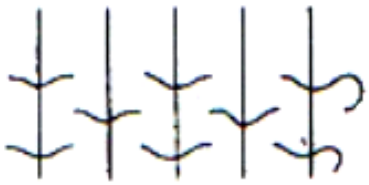

Knitting

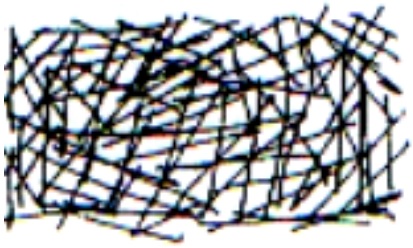

Weaving

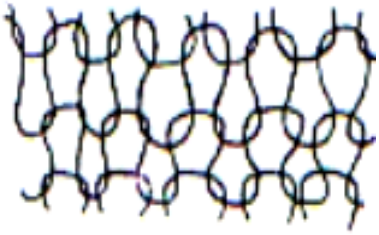

Non-Woven

(3 marks)

2a.

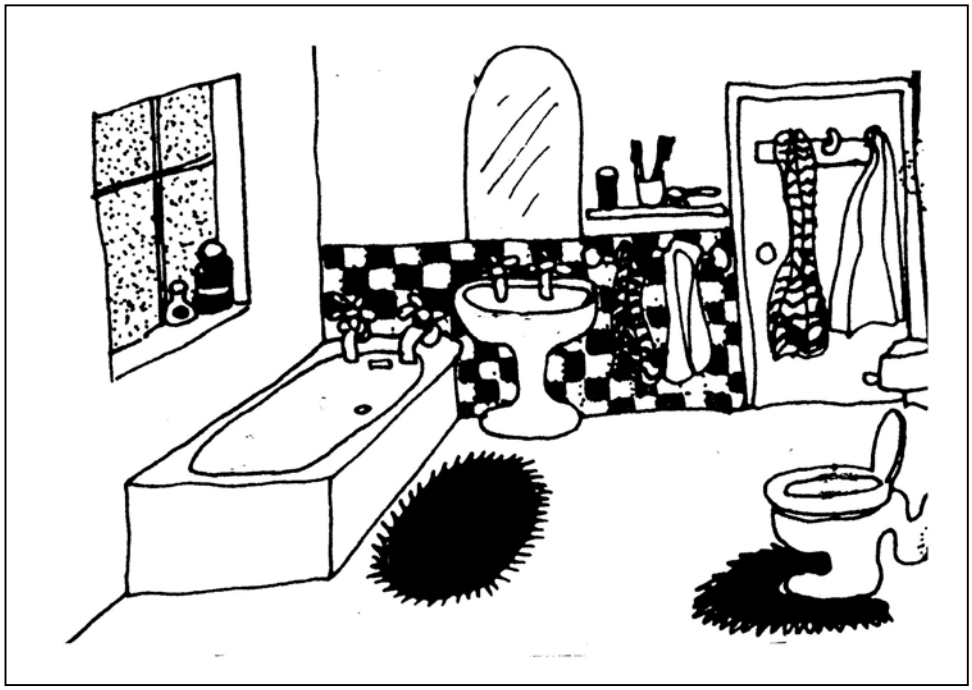

Bathroom accessories are washed regularly.

In a bathroom, we find towels, bath robes, mats and curtains. Look at the bathroom picture. All accessories are made from cotton. Make a list of **three** properties of cotton.

Properties of cotton (i) _____

(ii) _____

(iii) _____

(3 marks)

b. Give the symbol and temperature for ironing cotton.

	Symbol	**Temperature**
Cotton		

(2 marks)

c.

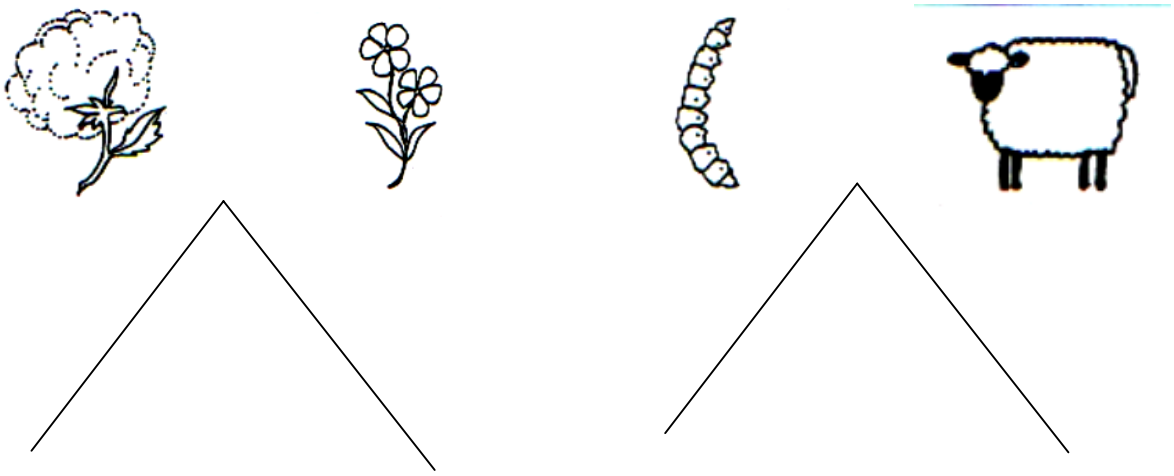

Fill in the name of the fibres

C _____ L _____ S _____ W _____

(4 marks)

d.

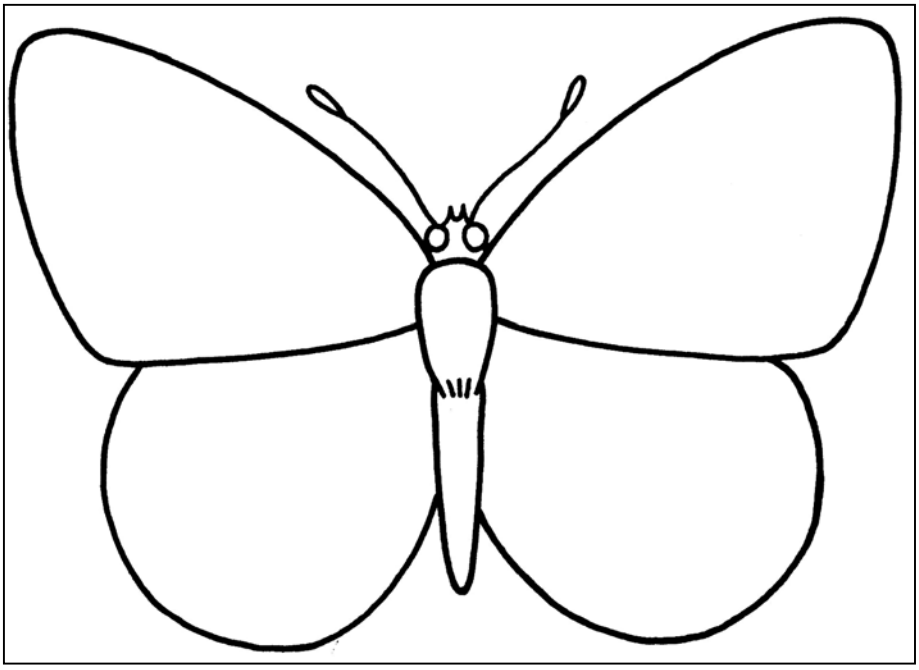

The bathroom in question 2a needs a curtain. This design *(butterfly)* will be used to decorate the curtain. Fill in the design showing

(i) **two** types of fabric

(ii) **one** colour for the curtain.

(iii) **three** colours for applique

(iv) **five** embroidery stitches.

(2, 1, 3, 5 marks)

e.

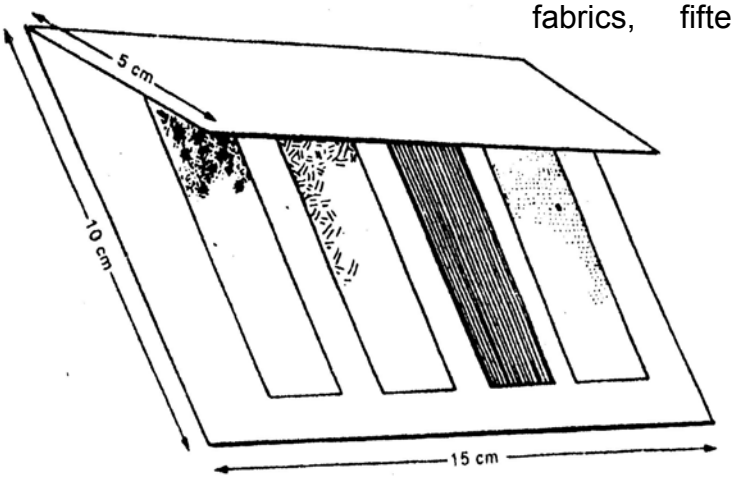

It is important for curtains to be sunlight resistant. With the help of this diagram, fill in the sentences for carrying out this experiment.

Sunlight Resistance

fabrics, fifteen, sunlight, 5

Method

1. Cut cardboard and bend _____ cm as shown.
2. Cut samples of _____ 2 cm by 8 cm.
3. Staple to cardboard as shown.
4. Expose to _____ .
5. Check after _____ days.

(4 marks)

f. Make a list of things needed to carry out this experiment.

(i) _____ (ii) _____ (iii) _____

(3 marks)

g. List **four** points to keep in mind when buying bathroom accessories.

(i) _____

(ii) _____

(iii) _____

(iv) _____ (4 marks)

3a. Draw these stitches

		Draw
(i)	herringbone stitch	
(ii)	machining *(straight stitch)*	
(iii)	chain stitch	
(iv)	overlock or overcasting	

(4 marks)

b. These stitches are all p _____ stitches. (1 mark)

c. Draw these stitches. Give the use of each stitch.

Draw

(i) Tailors' Tacking

Use _____

(ii) Even Tacking

Use _____

(2, 2 marks)

d. These stitches are all t _____ stitches. (1 mark)

4a.

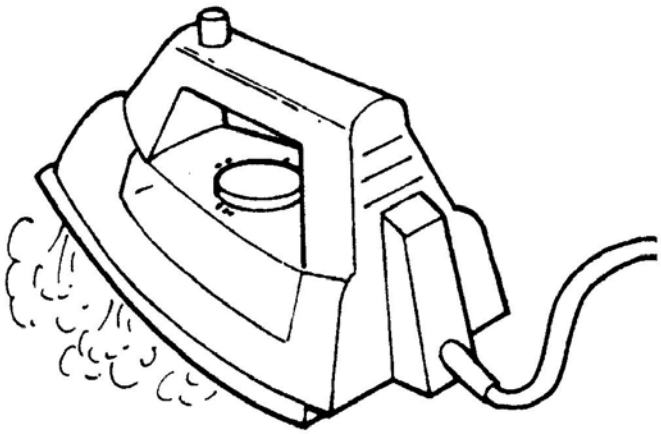

A steam iron should have these important features. Give a reason for each.

(i) A steam iron should have a transparent *(see through)* water tank.

Reason _____

(ii) It should be lightweight.

Reason _____

(iii) Have a temperature regulator marked with symbols.

Reason _____

(3 marks)

b. Name and draw **four** other pressing tools.

Name **Draw**

(i) _____

(ii) _____

(iii) _____

(iv) _____

(4, 4 marks)

c. List **four** parts of the sewing machine.

(i) _____

(ii) _____

(iii) _____

(iv) _____ (4 marks)

d. Name **two** important tools you should have in your sewing machine tool box.

(i) _____ (ii) _____

(2 marks)

e. Name and draw:

	Draw ↓	**Draw** ↓	
Two measuring tools			
Name →			← **Name**
Two cutting tools			
Name →			← **Name**

(2, 2, 2, 2 marks)