# SECONDARY SCHOOL ANNUAL EXAMINATIONS 2002

Educational Assessment Unit – Education Division

**FORM 1 TEXTILES STUDIES (NEEDLECRAFT) TIME: 1h 30min**

Name: _____ Class: _____

1.

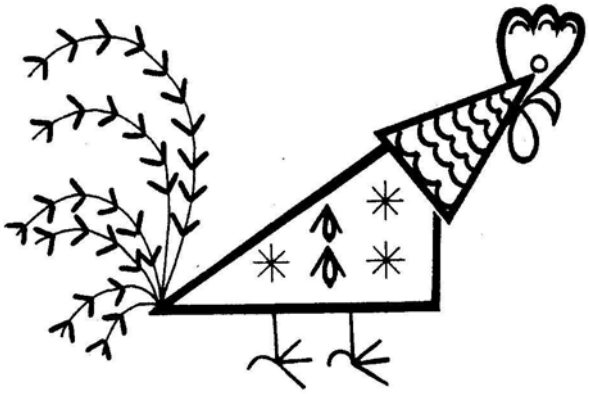

The picture was created by using geometrical shapes. **Embroidery** stitches were used on the design.

a. Name **two** embroidery stitches used on the design.

(i) _____ (ii) _____

(2 marks)

b.

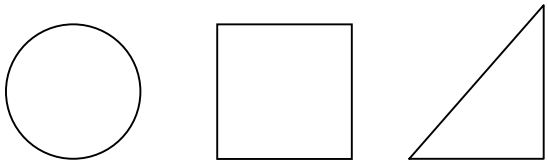

You are going to make a wall hanging for your sister's nursery.
Create a suitable design using these geometrical patterns. *(The shapes can be used more than once)*

(4 marks)

c. The fabric used for the background was dyed Black.
Describe briefly how the fabric was dyed.

(i) _____

(ii) _____

(iii) _____

(iv) _____

(v) _____

(5 marks)

d. List **four** other colours used on the collage.

(i) _____ (ii) _____

(iii) _____ (iv) _____

(4 marks)

e. Name **three** different types of fabrics used and give a reason for your choice.

| | **Fabric** | **Reason** |
|---|---|---|
| (i) | _____ | _____ |
| (ii) | _____ | _____ |
| (iii) | _____ | _____ |

(3, 6 marks)

f. List **two** items used to decorate the wall hanging.

(i) _____ (ii) _____

(2 marks)

g. Draw and name **two** tacking stitches used on the wall hanging.

| | **Sketch** | **Name** |
|---|---|---|
| (i) | | _____ |
| (ii) | | _____ |

(2 marks)

h. How should a fabric collage be finished after all the work has been done?

(i) _____

(ii) _____

(iii) _____ (3 marks)

2.

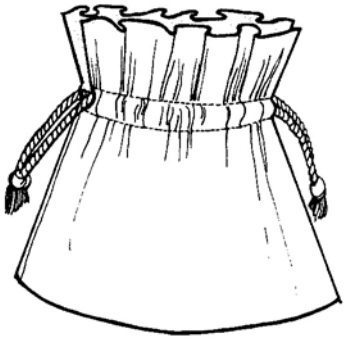

The **bag** in the picture is made from strong **Red** cotton fabric.

a. Name the type of **fabric** suitable to make the bag.

**Fabric** _____

(1 mark)

b. Is **red** a primary or a secondary colour?

_____ (1 mark)

c. Draw the symbol for cotton

(1 mark)

d. Why is cotton suitable to make the bag?
Name **one** reason.

_____ (2 marks)

e. The open seam was used to sew the bag.
Describe how to work this seam. (*use sketches*)

**Method** **Sketches**

(i) _____

(ii) _____

(iii) _____

(3, 2 marks)

f.

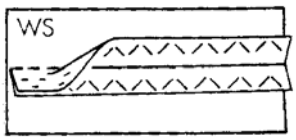

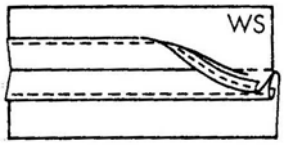

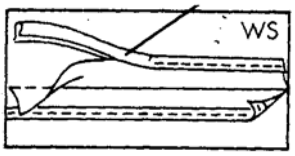

Open seams must be neatened to avoid fraying. The diagrams show **three** methods of neatening seams. Name each method.

(i) _____ (ii) _____ (iii) _____

(3 marks)

g. Cotton is an easy care fabric.
Draw the care label symbols for:

washing

hang dry

ironing

(3 marks)

3. All these items of textile equipment are available in the needlework room.

a.

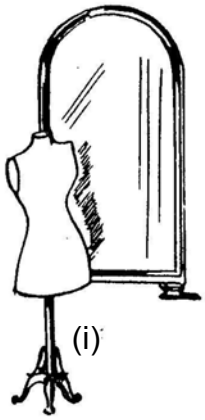

Name each item.

(i)

(ii)

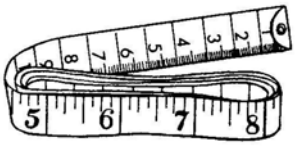

(iii)

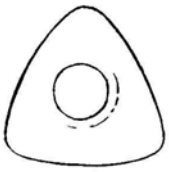

(iv)

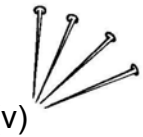

(v)

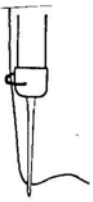

(vi)

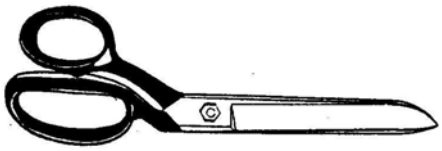

(vii)

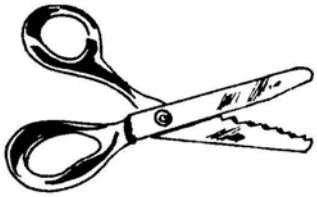

(viii)

(i) _____ (v) _____

(ii) _____ (vi) _____

(iii) _____ (vii) _____

(iv) _____ (viii) _____

(8 marks)

b. Press as you sew is a good motto while sewing.
Name **two** different types of irons.

(i) _____ (ii) _____

(2 marks)

c. List **two** other pressing equipment and state their use.

(i) Name _____ (ii) Name _____

Use _____ Use _____

(2, 2 marks)

d. Your mother bought a new iron. When she started to use it, she found the thermostat was faulty.

(i) What is the use of the thermostat in the iron?

_____ (1 mark)

(ii) Should she return it to the shop after she has used it?

_____ (1 mark)

(iii) List **two** steps she should take as a consumer in this situation.

- _____
- _____ (4 marks)

e.

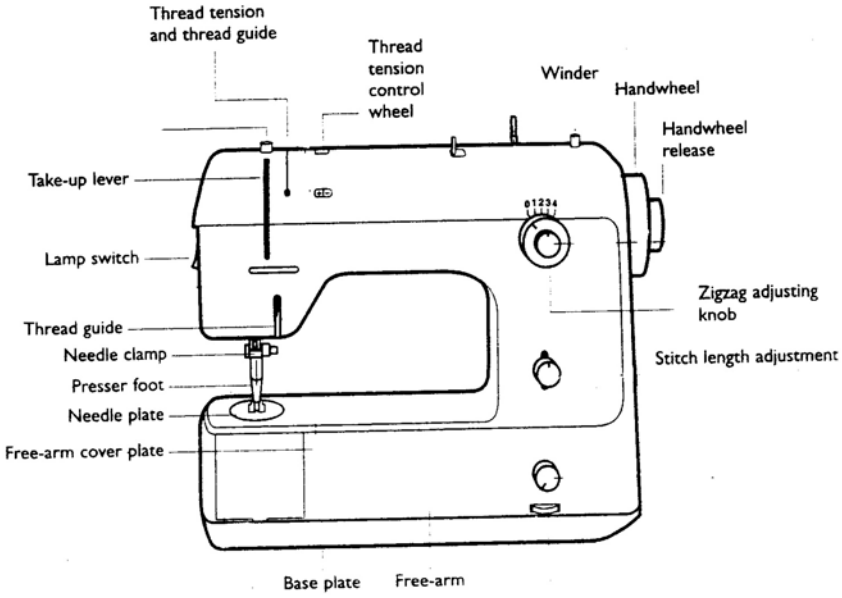

It is important to thread the **sewing machine** correctly. Using the sewing machine in the picture, describe how the thread passes from the spool pin to the needle.

_____
_____
_____
_____
_____
_____
_____
_____

(4 marks)

f.

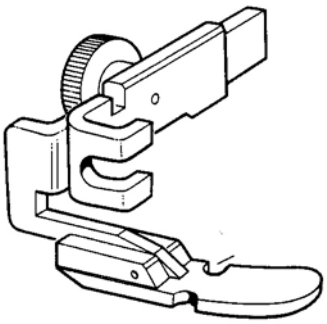

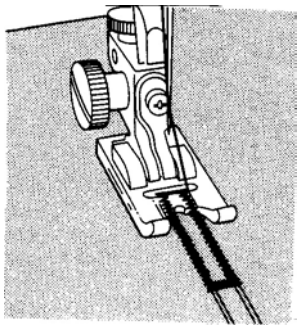

Name the **two** sewing machine attachments in the pictures and give their use.

(i) **Sewing machine Attachment**

_____

**Use** _____

_____

(ii) **Sewing machine Attachment**

_____

**Use** _____

_____

(2, 2 marks)

g.

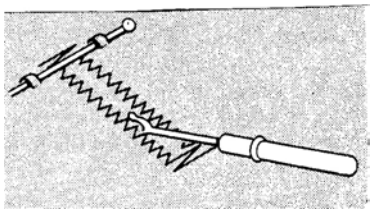

What is the name of this tool?

_____

(1 mark)

h.

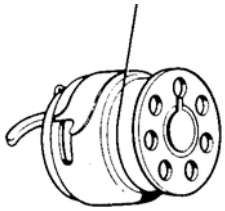

Name these **two** attachments of the sewing machine.

(i) _____

(ii) _____

(1 mark)

What is their function (*work*) in the sewing machine?

_____ (2 marks)

4. Silk is a strong, soft, shiny fabric.

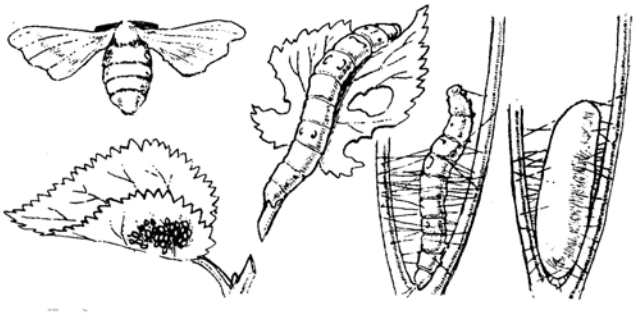

The pictures below show how the silk moth produces the silk thread.

a. Number the process in the correct order.

| | |
|---|---|
| | silkworm stops eating and spins cocoon. |
| | eggs hatch into silkworms. |
| | silk moth lays eggs. |
| | silkworm feeds for five weeks. |
| | silk thread spun and woven into fabric. |
| | silkworm killed and silk taken from the cocoon. |

(6 marks)

b. Why do you think silk is an expensive fabric?

_____ (1 mark)

c. List **three** items made from silk.

(i) _____ (ii) _____

(iii) _____ (3 marks)

d. Draw the iron symbol for pressing silk.

**Symbol** ☐

(1 mark)

5. Uniforms should be worn for school.

a. List **two** advantages of having a uniform for school.

(i) _____

(ii) _____ (2 marks)

b. Your school has decided to change your summer uniform. Design an outfit suitable for summer.

(2 marks)

c. Suggest a fabric suitable for each item of your winter school uniform.

| | **Garment** | **Fabric** |
|---|---|---|
| (i) | skirt | _____ |
| (ii) | blouse | _____ |
| (iii) | jersey | _____ |
| (iv) | blazer | _____ |

(4 marks)

d. Different fabrics react differently when soaked in water.
Underline the correct reaction for cotton

the water stays on the surface 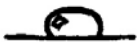 — 'repellent

the water is absorbed slowly 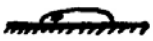 — 'absorbs slowly'

the water disappears immediately 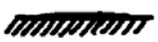 — 'very absorbent'

(2 marks)