X036/12/01

NATIONAL QUALIFICATIONS 2013

TUESDAY, 21 MAY
1.00 PM – 4.00 PM

TECHNOLOGICAL STUDIES
HIGHER

200 marks are allocated to this paper.

Answer **all** questions in Section A (120 marks).

Answer **two** questions from Section B (40 marks each).

Where appropriate, you may use sketches to illustrate your answer.

Reference should be made to the Higher Data Booklet (2008 edition) which is provided.

SQA ©

SECTION A

Marks

Attempt all the questions in this Section. (Total 120 marks)

1. The operation of an industrial stamping machine is controlled by a logic system with inputs and output as shown in the following table.

INPUTS	OUTPUT
L (= 1 when left-hand button is pressed)	S (= 1 to operate stamping machine)
R (= 1 when right-hand button is pressed)	
G (= 1 when guard is in position)	

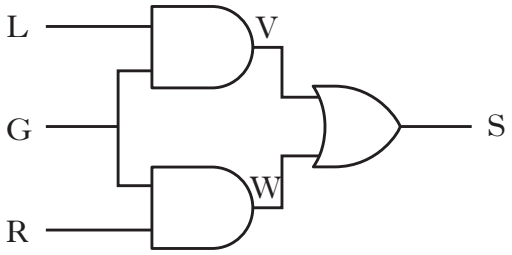

Figure Q1(*a*)

The logic system shown in Figure Q1(*a*) ensures that the machine only operates when the guard is in place and either button is pressed.

(*a*) Write a Boolean expression for the output S in terms of the inputs L, G and R. **3**

(*b*) Using only two-input NAND gates, draw a logic system equivalent to the logic system shown in Figure Q1(*a*). Delete any redundant gates. **4**

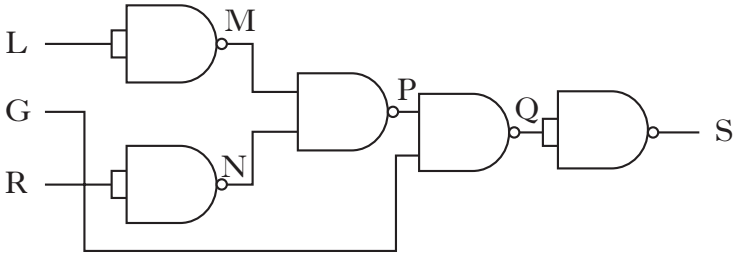

Figure Q1(*b*)

The logic system shown in Figure Q1(*b*) was designed to provide the same logic function as the logic system shown in Figure Q1(*a*).

(*c*) Draw and complete a truth table for the logic system shown in Figure Q1(*b*). Include the intermediate logic values M, N, P & Q. **5**

(*d*) Draw a logic system equivalent to that shown in Figure Q1(*b*) using only two-input AND and OR gates. **3**

(15)

Marks

2.

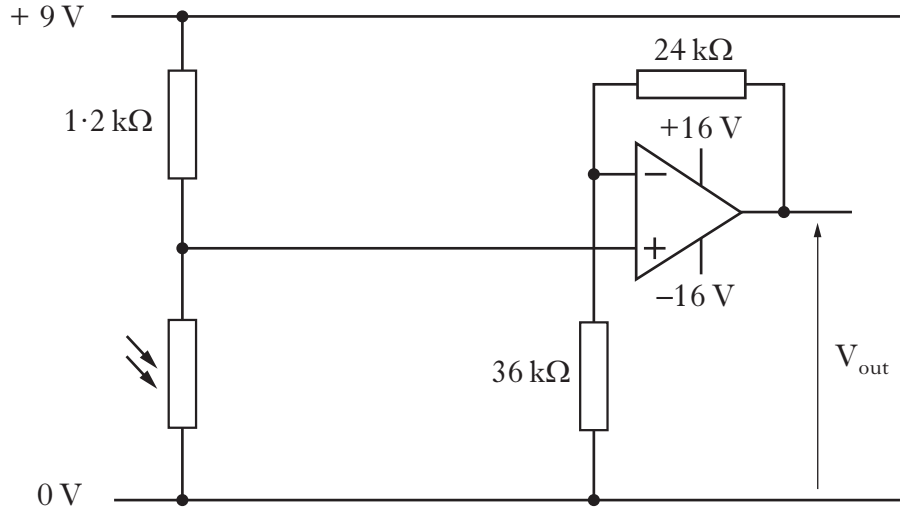

Figure Q2

The circuit shown in Figure Q2 is used in a light-sensing system for a camera.

(*a*) Calculate the output voltage, V_{out}, when the light level is 80 lux. **5**

(*b*) Determine the minimum light level that this system can respond to before the operational amplifier (op-amp) saturates. **6**

MOSFET transistors are used in the camera.

(*c*) State **two** advantages of a MOSFET transistor, when compared with a bipolar transistor. **2**

(13)

[Turn over

Marks

3.

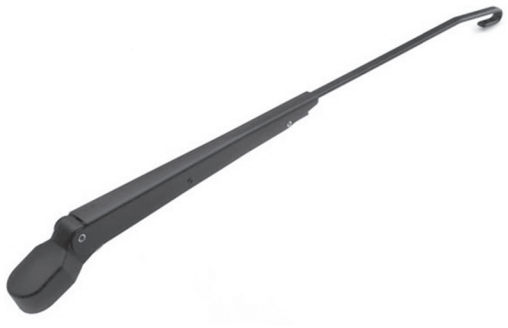

Figure Q3(*a*)

The windscreen-wiper arm shown in Figure Q3(*a*) is used to hold a windscreen wiper against a car windscreen.

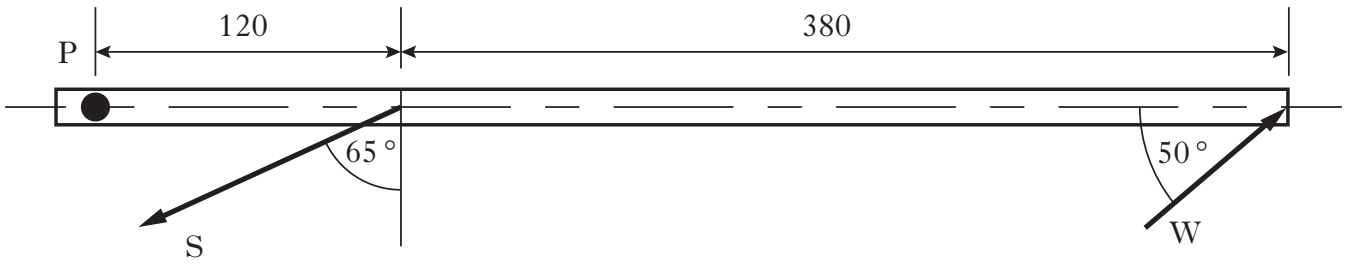

Figure Q3(*b*) All dimensions in mm

The forces exerted on the windscreen-wiper arm by a retaining spring and by the windscreen wiper are shown in Figure Q3(*b*). P is the pivot-point.

Calculate, for a force, W, of 6·25 N:

(*a*) the force S exerted by the spring (take moments about P); **5**

(*b*) the magnitude and direction of the reaction force at the pivot P. **11**

(16)

Marks

4.

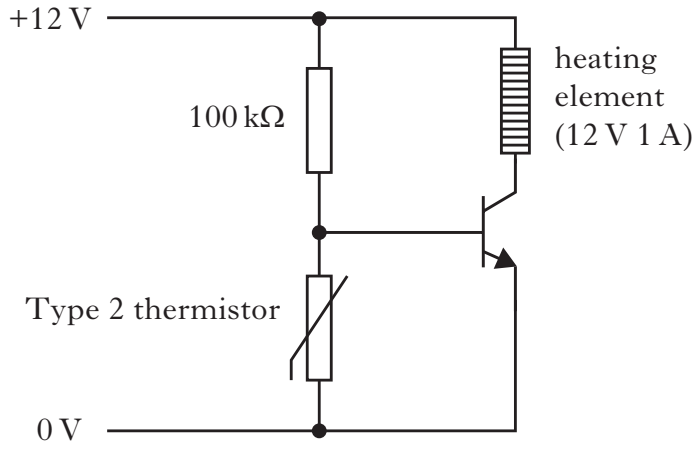

Figure Q4

The circuit shown in Figure Q4 is designed to switch on a greenhouse heater when the temperature in the greenhouse falls to 15 °C.

(*a*) Calculate, for a temperature of 15 °C with the transistor switched on and saturated:

(i) the current flowing through the 100 kΩ resistor; **2**

(ii) the current flowing through the thermistor; **3**

(iii) the current flowing into the base of the transistor. **1**

The heating element is rated at 12 V, 1 A.

(*b*) Calculate the minimum current gain, h_{FE}, required for the heating element to fully switch on at 15 °C. **2**

As the required gain could not be achieved with a single transistor, the circuit was modified by substituting a Darlington pair with an overall h_{FE} of at least 40,000. The following transistors were available.

TRANSISTOR	h_{FE}	$I_{c(max)}$ (A)
A	450	0·1
B	300	0·5
C	100	1
D	50	2

(*c*) Draw a suitable Darlington pair. Label each transistor in the Darlington pair with the appropriate letter from the table above. **4**

(12)

5.

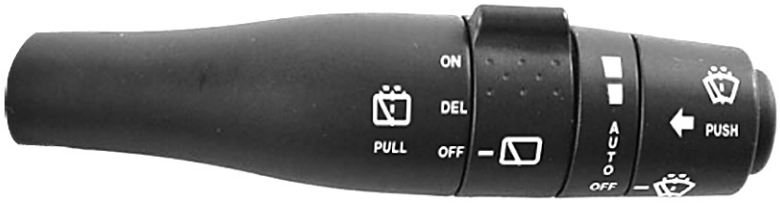

Figure Q5(*a*)

The windscreen-wipers of a car have three modes of operation controlled by a switch which sends signals to a microcontroller. The switch is mounted on a stalk beside the steering wheel, as shown in Figure Q5(*a*).

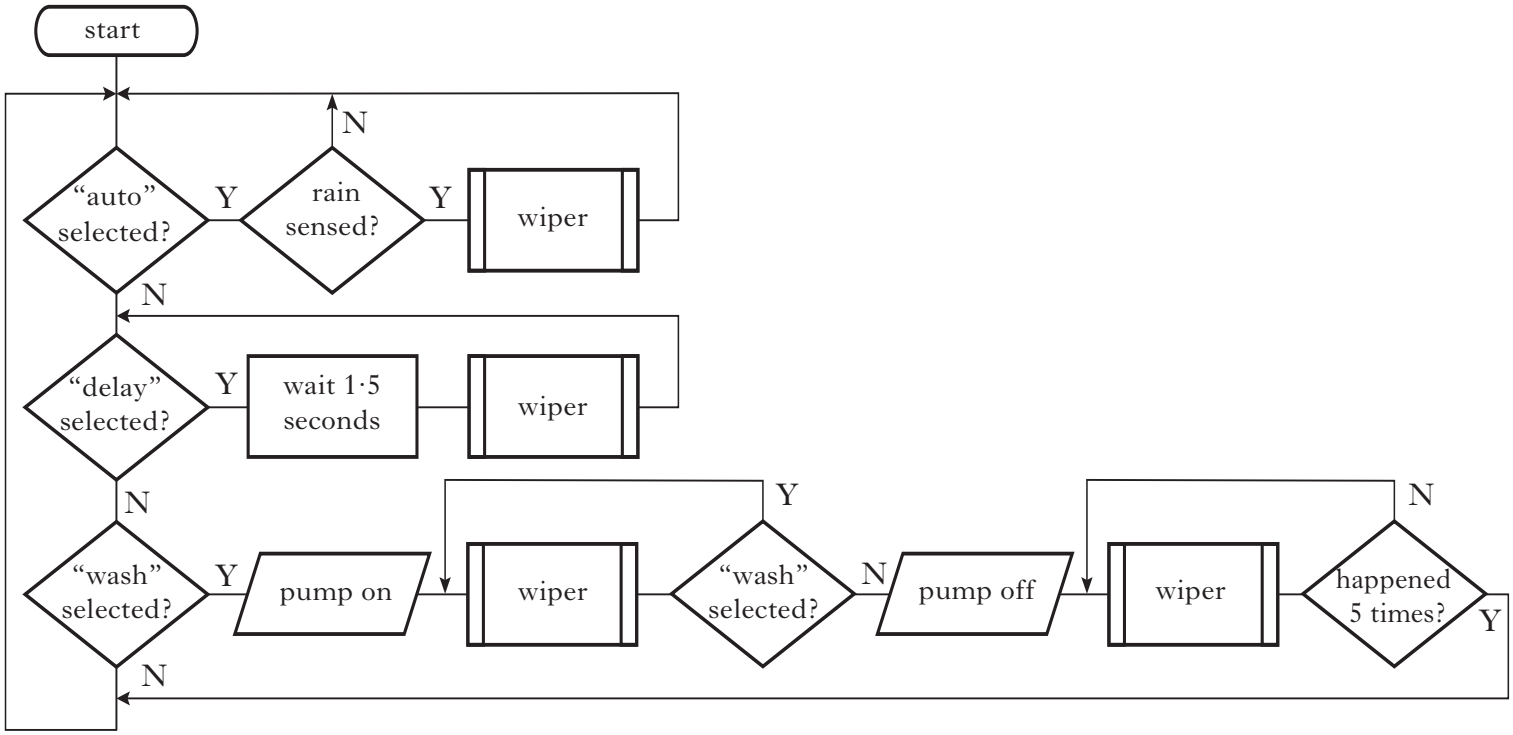

Figure Q5(*b*)

Marks

The control sequence is represented by the flowchart shown in Figure Q5(*b*).

5. (continued)

The relevant connections to the microcontroller are shown in Figure Q5(*c*).

INPUTS	PIN	OUTPUTS
"auto" switch (= 1 when auto selected)	0	
"delay" switch (= 1 when delay selected)	1	
"wash" switch (= 1 when wash selected)	2	
	3	
	4	
rain sensor (= 1 when rain sensed)	5	
	6	pump
	7	

Figure Q5(*c*)

Write, in PBASIC, the control program represented by the flowchart in Figure Q5(*b*). **17**

(17)

6. A support wire for an outdoor suspended sign is in tension. While still in its elastic range, it extends by 0·15 mm when under a load of 717 N.

The support wire has a diameter of 12 mm and a length of 2600 mm.

(*a*) (i) Calculate Young's Modulus for the support wire. **7**

(ii) State the name of the material used in the support wire. **1**

A Factor of Safety of 7 is applied to the support wire.

(*b*) Calculate the maximum safe working load for the support wire. **4**

(*c*) State **two** reasons for the choice of a high Factor of Safety in this application. **2**

(14)

[Turn over

Marks

7.

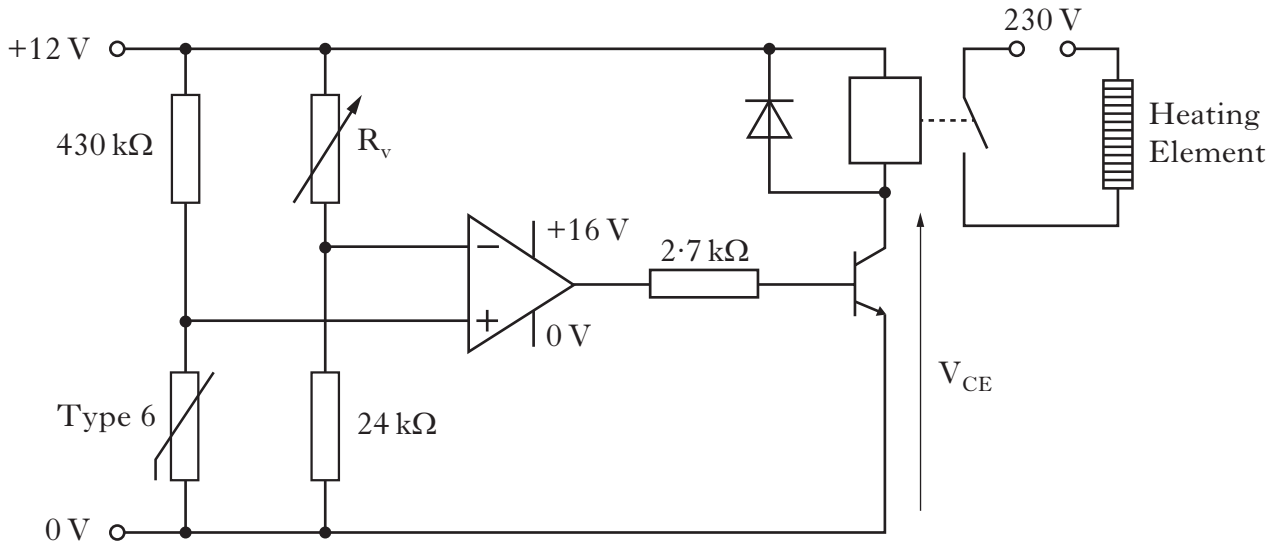

Figure Q7

A room heating system uses the control circuit shown in Figure Q7. A thermistor monitors the room temperature.

(*a*) State the full name of the type of control used. **2**

(*b*) State the function of the diode in this circuit. **1**

(*c*) Explain clearly the operation of the circuit as the temperature falls. **6**

The heating element should switch on at 16 °C.

(*d*) Calculate the required value of resistor R_V. **5**

The relay has a coil resistance of 60 Ω. When the transistor is fully saturated, $V_{CE} = 0{\cdot}2$ V.

(*e*) Calculate the minimum required current gain, h_{FE}, of the transistor. **7**

(21)

Marks

8. A car is fitted with a two-speed heater fan. The power to the heater-fan motor is controlled by a single pin from a microcontroller. Assuming no losses in the output driver, the heater-fan motor receives either 100% or 60% of the full power available.

(*a*) State the full name of the technique used to vary the power to an output device using a single pin of a microcontroller. **1**

(*b*) Draw a clearly labelled graph, showing how this technique could be used to control the heater-fan motor so that it runs at 60% of its full power. **3**

A MOSFET output-driver circuit provides current to the heater-fan motor.

(*c*) Draw the output-driver circuit showing connections to the motor, the power-supply rails, and to the output pin of the microcontroller. **4**

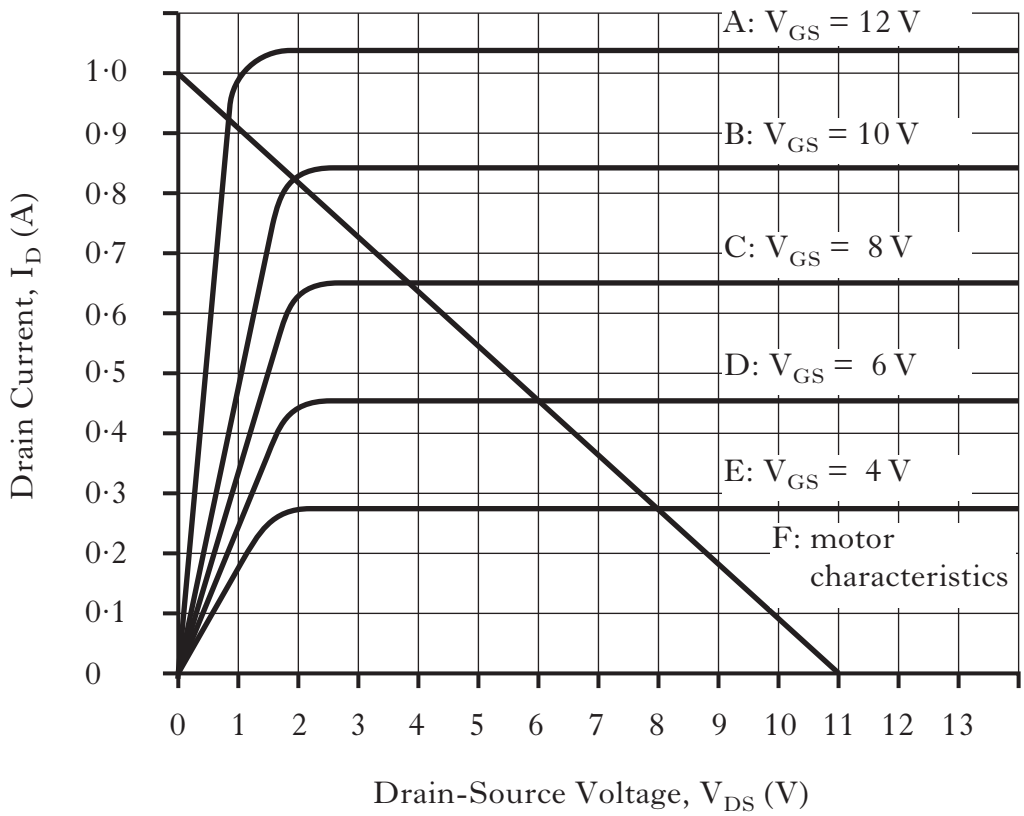

Figure Q8

Figure Q8 shows the operational characteristics of the output-driver circuit. Lines A, B, C, D, and E show the characteristics of the MOSFET for five different gate-source voltages (V_{GS}). Line F shows the characteristics of the motor.

(*d*) For a signal of 4 V on the microcontroller output pin:

(i) determine the Drain-Source Voltage; **1**

(ii) determine the Drain Current; **1**

(iii) calculate the power dissipated in the MOSFET. **2**

(12)

[*END OF SECTION A*]

SECTION B

Marks

Attempt any TWO questions in this Section.

Each question is worth 40 marks.

9.

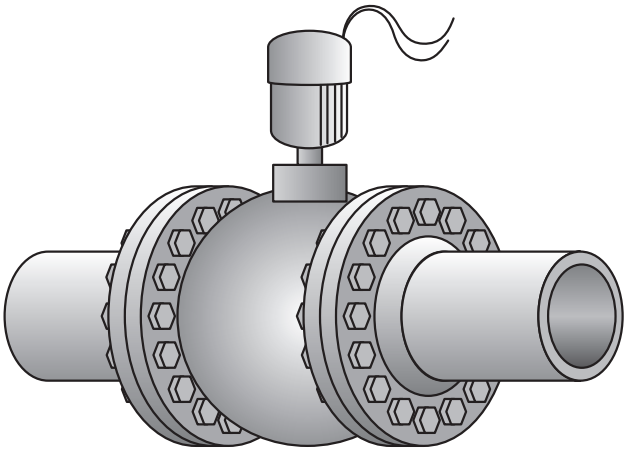

Figure Q9(*a*)

The coolant in a power plant flows through large pipes. A motorised flow-control valve (FCV) in one pipe is shown in Figure Q9(*a*).

The coolant exerts a force of 820 kN on the pipe flange, which is secured by 28 Mild Steel bolts. A Factor of Safety of 4·5 is applied, and each bolt is pre-stressed by 10 N/mm^2 due to initial tightening.

(*a*) Calculate the minimum required diameter of the bolts. **7**

The initial effective length of the bolts is 60 mm.

(*b*) Calculate the extension of the bolts. **5**

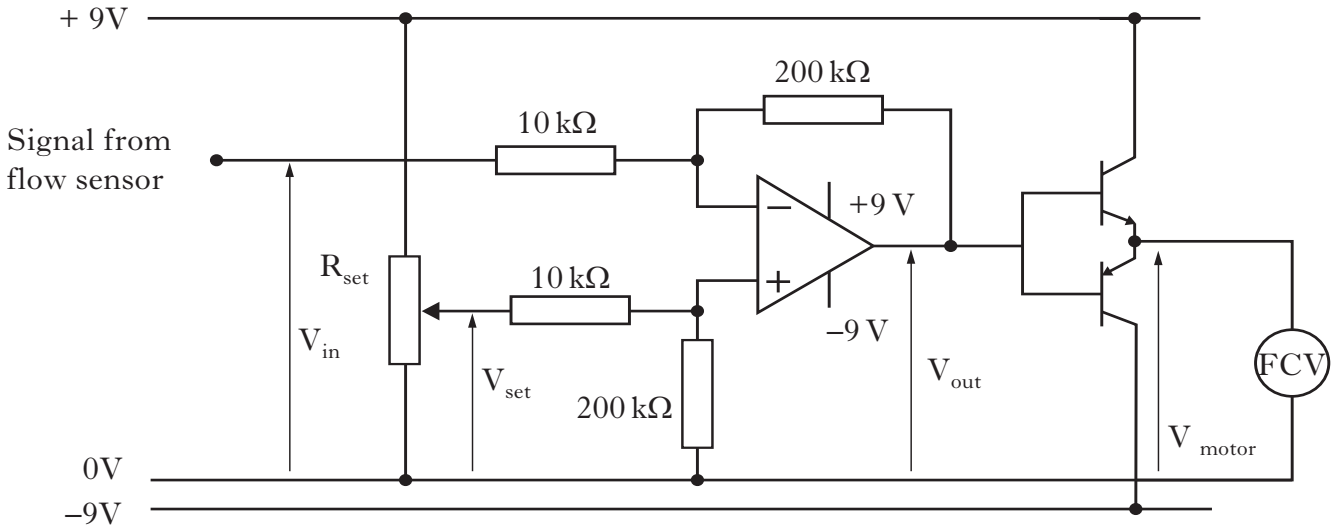

Figure Q9(*b*)

Marks

The coolant flow rate is controlled by the electronic circuit shown in Figure Q9(*b*).

9. (continued)

When the flow rate is zero, the FCV is fully open.

(c) Explain the operation of this circuit as the flow rate increases from zero. **6**

The FCV closes when the PNP transistor saturates, and when $V_{motor} = -4\,V$.

(*d*) Calculate the minimum required signal (V_{in}) from the flow sensor to close the FCV when V_{set} is 1·47 V. **7**

The coolant flow rate is monitored and recorded by a data-logging system. An 8-bit A-D converter has a reference voltage of 2·8 V and the maximum signal from the flow sensor is 4 V.

(*e*) Draw a circuit diagram based on op-amps to condition the signal from the flow sensor. Show all resistor values. **5**

A sub-procedure *recorddata* reads and stores 480 readings of coolant flow-rate over a 40 minute period, in memory addresses on page 0 and page 1 of an EEPROM.

Two pre-written sub-procedures are used: *adcread* reads the current value from the ADC and stores it in the variable DATA; *eewrite* stores the variable DATA in the EEPROM.

(*f*) Write, in PBASIC, the sub-procedure *recorddata*. **10**

(40)

[Turn over

Marks

10. A small-scale community-based hydroelectric scheme uses the water in a river to turn a turbine and generator. The turbine should turn at a constant speed.

A tachogenerator on the turbine shaft generates a voltage proportional to the shaft speed. A control system processes this signal to control the turbine inlet valve, operated by a motor which turns one way to open the valve and the opposite way to close the valve.

(*a*) Draw a control diagram for this control system. Label all sub-systems. **6**

The tachogenerator provides an output voltage with a linear response of 1 V per 1000 r/min of the turbine shaft. The control system voltage, V_{out}, sent to the motor driver is given by the formula:

$$V_{out} = \frac{R_f \times (3 - V_{tach})}{1000}$$

where V_{tach} is the tachogenerator output voltage

(*b*) Show that the desired turbine speed is 3000 r/min. Include all calculations. **3**

When the turbine speed is 1% below the desired speed of 3000 r/min, V_{out} should be 12 V.

(*c*) Calculate the required value of R_f, using the equation for V_{out} shown above. **4**

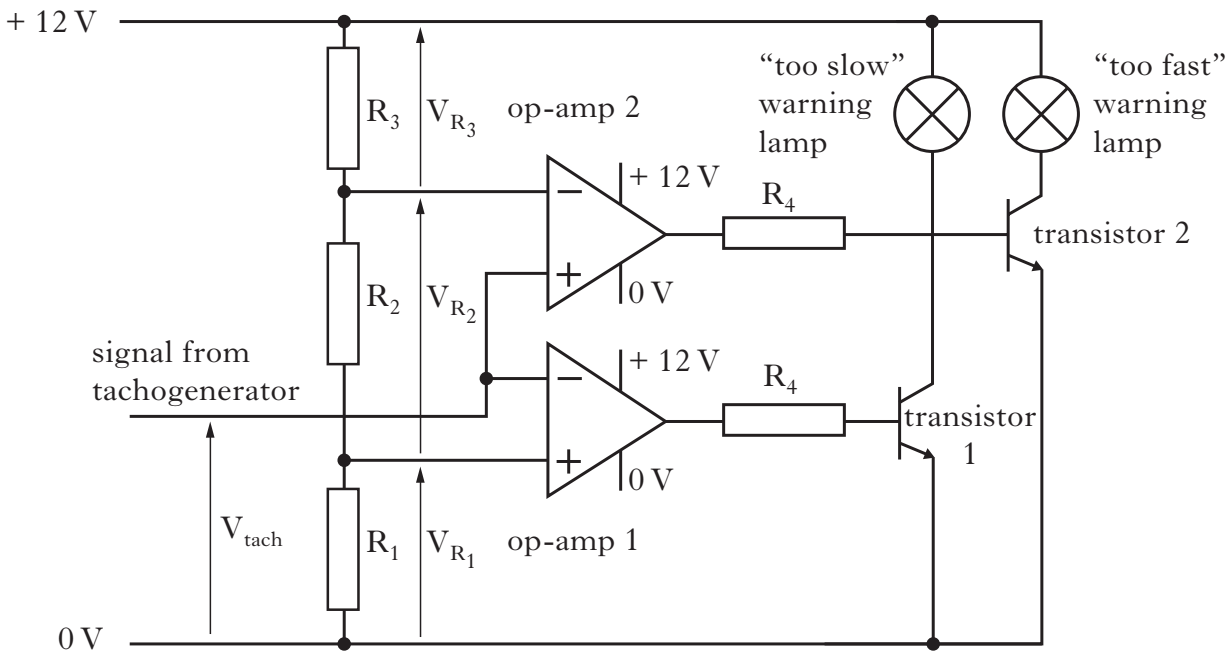

Figure Q10(*a*)

The circuit shown in Figure Q10(*a*) gives a warning if the turbine speed is either too fast or too slow.

(*d*) Explain in detail the operation of the circuit shown in Figure Q10(*a*). **6**

10. (continued)

A warning light shows when the turbine speed varies by more than 5% from the desired speed of 3000 r/min. The total resistance of the resistor ladder in Figure Q10(*a*) is 12 kΩ.

(*e*) Calculate appropriate values for resistors R_1, R_2, and R_3. (The tachogenerator gives a linear output voltage of 1 V per 1000 r/min.) **9**

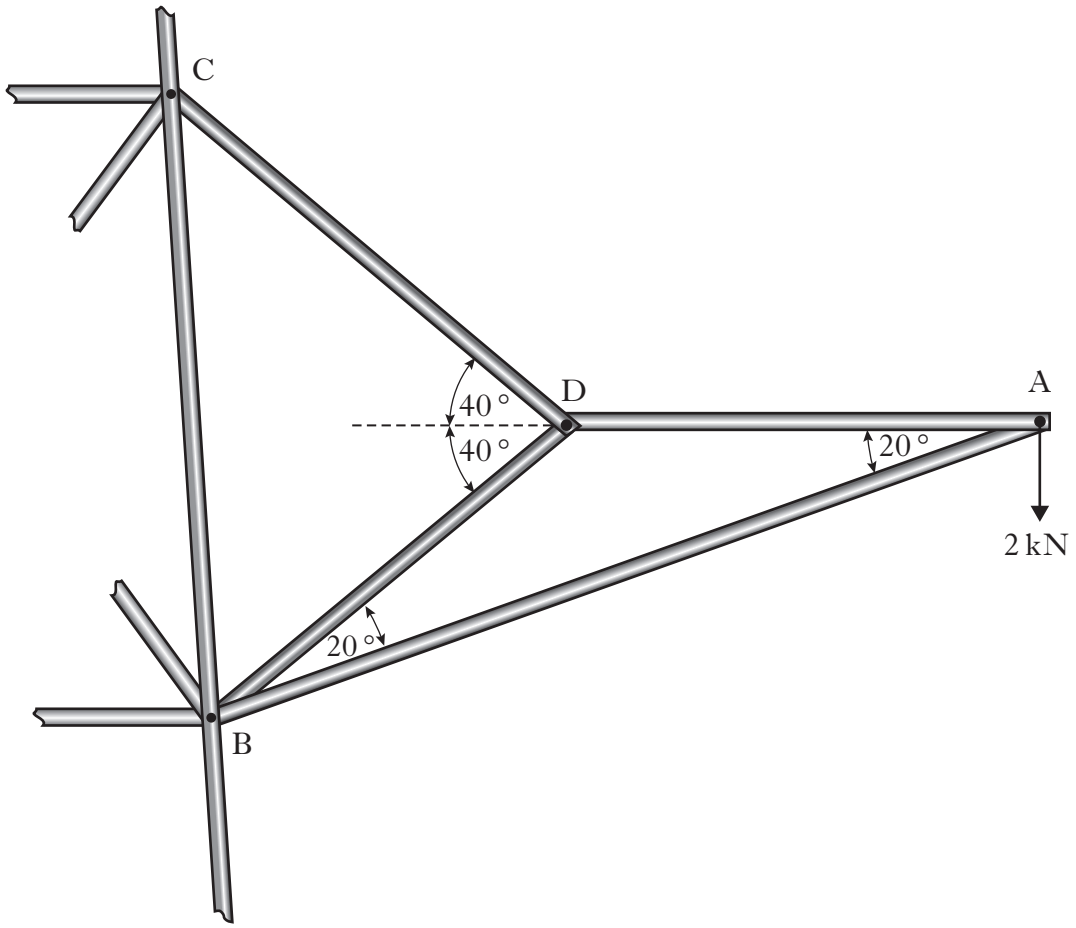

Figure Q10(*b*)

The power supply cable from the generator is supported on pylons. Figure Q10(*b*) shows the force on a pylon arm due to the weight of the cable.

(*f*) Calculate the magnitude and nature of the forces in members AB, AD, BD and CD. **12**

(40)

[Turn over

Marks

11.

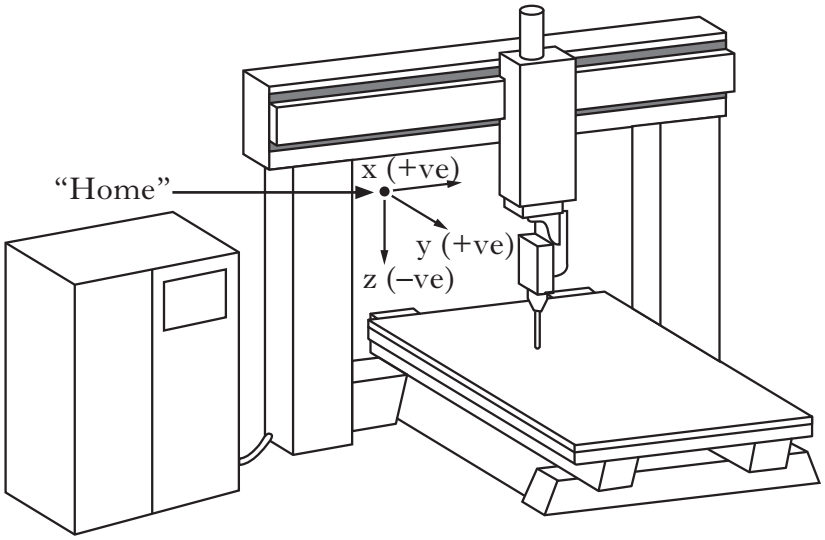

Figure Q11(*a*)

The computer-controlled milling machine shown in Figure Q11(*a*) uses a rotating cutter head to produce 3-D models. Three stepper motors move the cutter head horizontally in the x-axis and y-axis, and vertically in the z-axis.

Each of the three axes has a limit switch which registers the cutter head "home" position at the origin of that axis. Before starting any new sequence the cutter head always moves to its "home" position, (x=0, y=0, z=0). The stepper motors are controlled by a stepper-motor-driver integrated circuit (IC).

A sub-procedure *startpos_x* moves the cutter head to the x-axis home position. The step-angle of the stepper motor is 7·5 ^{o} and each full revolution of the stepper motor moves the cutter head 4·8 mm.

(*a*) (i) Calculate the required time interval between stepper-driver pulses to move the cutter head at 25 mm/s. **4**

(ii) Draw a flowchart to represent the sub-procedure *startpos_x*. **6**

A combinational logic system provides a safety feature which switches off the rotating cutter head if the cut being taken is too deep.

The drive motor for the cutter head is controlled by a relay (R). When R=0 the drive motor is off.

The safety feature operates according to the Boolean statement:

$$\overline{R} = S.\overline{P}.\overline{D} + S.P.\overline{D}$$

S is a pressure sensor
P is a z-axis pulse
D is step direction

(*b*) (i) Draw the Truth Table for R in terms of S, P and D. **3**

(ii) Explain which of the signals S, P and D does <u>not</u> affect the state of R. **2**

Marks

11. (continued)

A digital-analogue converter (DAC) enables the microcontroller to run the cutter motor at different speeds. The inputs to the DAC are from pins 4, 5 and 6 of the microcontroller, and are either 0 V or 5 V. The output voltages from the DAC, for different microcontroller pin states, are shown in the table in Figure Q11(*b*).

Pin6	Pin5	Pin4	V_{out}(V)
0	0	0	0
0	0	1	1·2
0	1	0	2·4
0	1	1	3·6
1	0	0	4·8
1	0	1	6·0
1	1	0	7·2
1	1	1	8·4

Figure Q11(*b*)

A summing amplifier provides the D-A conversion.

(*c*) Draw an appropriate op-amp-based circuit that produces the output voltage V_{out} as shown in Figure Q11(*b*). Show all resistor values. **7**

(*d*) Calculate the minimum supply voltage required for the op-amp circuit. **2**

[Turn over

11. (continued)

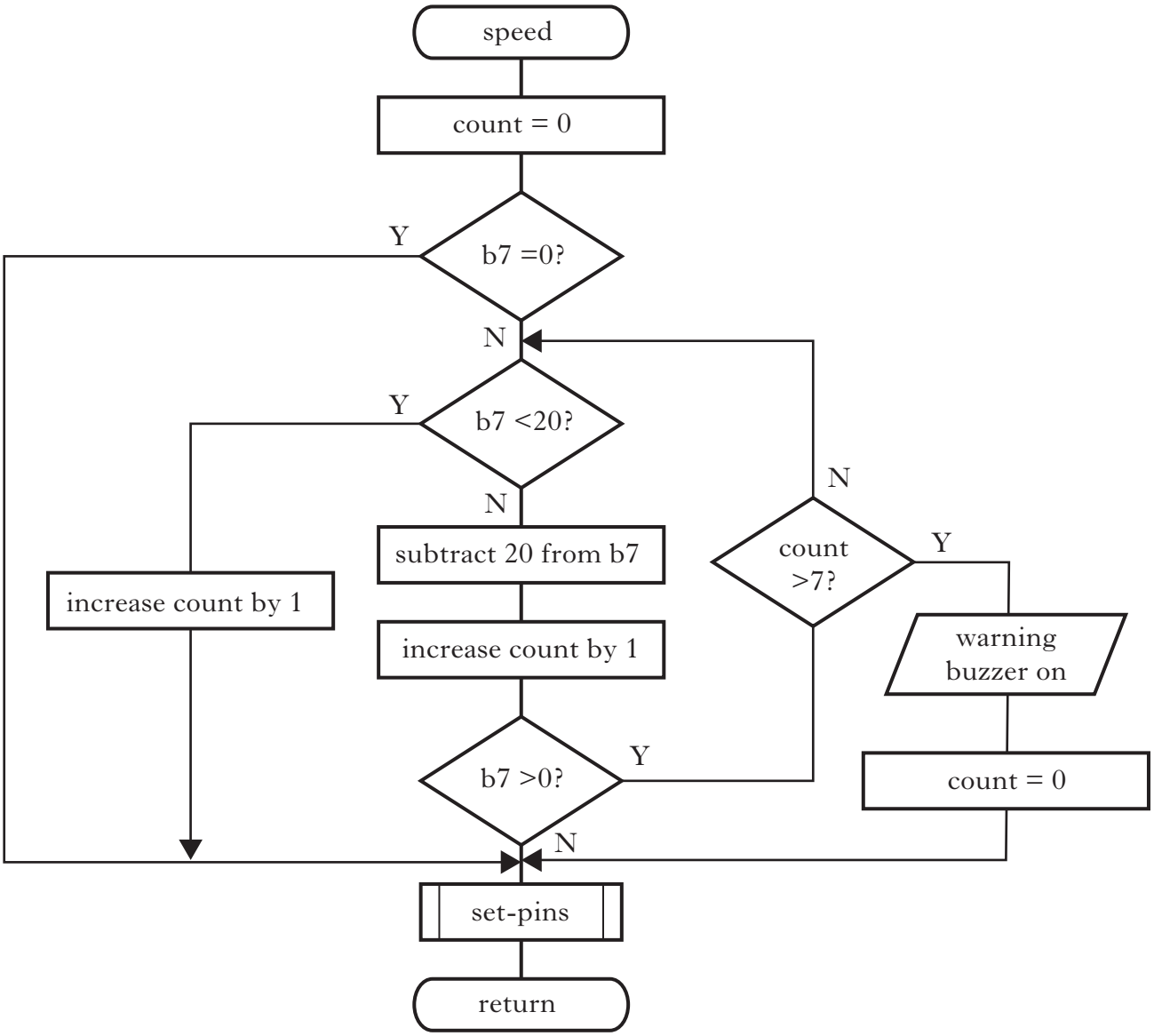

Figure Q11(*d*)

The sub-procedure *speed* shown in Figure Q11(*d*) uses the value stored in variable b7 to control the three output pins. A warning buzzer is connected to pin 7.

(*e*) Write, in PBASIC, the sub-procedure *speed*. **16**

(40)

[*END OF QUESTION PAPER*]