FOR OFFICIAL USE

F

KU	ES

Total Marks

1260/27/01

NATIONAL QUALIFICATIONS 2013

THURSDAY, 30 MAY
9.00 AM – 10.05 AM

GEOGRAPHY
STANDARD GRADE
Foundation Level

Fill in these boxes and read what is printed below.

Full name of centre

Town

Forename(s)

Surname

Date of birth

Day Month Year

Scottish candidate number

Number of seat

1 Read the whole of each question carefully before you answer it.

2 Write in the spaces provided.

3 Where boxes like this ☐ are provided, put a tick ✓ in the box beside the answer you think is correct.

4 Try all the questions.

5 Do not give up the first time you get stuck: you may be able to answer later questions.

6 Extra paper may be obtained from the Invigilator, if required.

7 Before leaving the examination room you must give this book to the Invigilator. If you do not, you may lose all the marks for this paper.

PB 1260/27/01 6/11910

SQA ©

Question 1

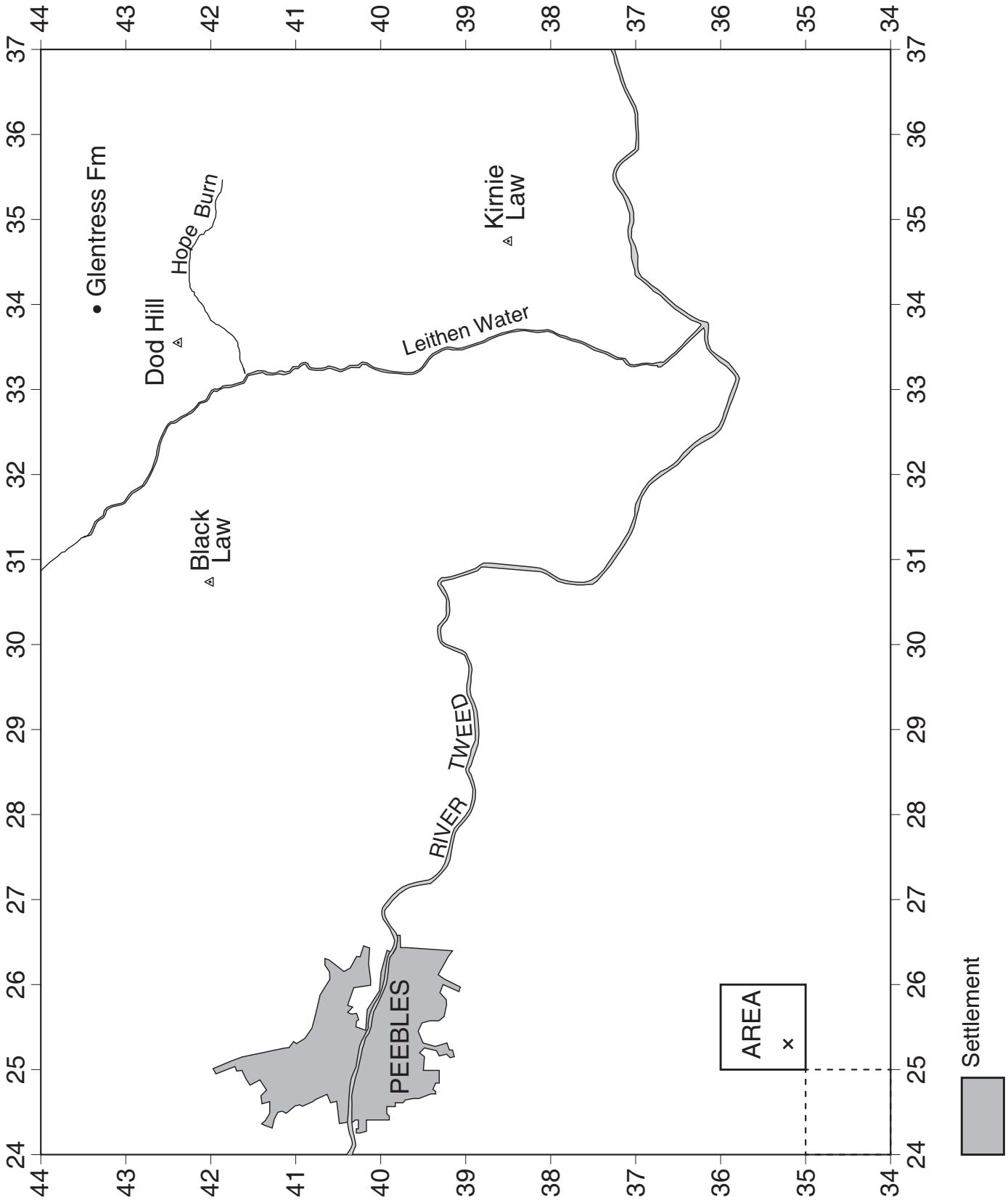

Diagram Q1

DO NOT WRITE IN THIS MARGIN

Marks | KU | ES

Question 1 (continued)

This question refers to Ordnance Survey Map Extract (No 2002/73) of the Peebles and Innerleithen area and Diagram Q1 on *Page two*.

(*a*) Match the following grid squares to the correct physical features in the table below.

Choose from: 2639 2943 3238

Physical Features	*Grid Reference*
Flat land	
V-shaped valley	
Hill	

2

(*b*) Find the Leithen Water and Hope Burn.

Give **two** ways in which the Leithen Water is different from Hope Burn.

1 _____

2 _____ **2**

(*c*) Find the three hills named below on the Ordnance Survey Map.

	Grid Square
Dod Hill	(3342)
Kirnie Law	(3438)
Black Law	(3042)

Put the hills in order of height in the table below.

	Hill
Highest	
↓	
Lowest	

2

[Turn over

DO NOT WRITE IN THIS MARGIN

Marks | KU | ES

Question 1 (continued)

(*d*) Match the land uses below to the correct grid squares in the table.

Forestry **Hill sheep farming** **Mixed farming**

Grid Square	*Land Use*
2941	
3640	
2739	

2

(*e*) Look at grid square 2840.

Give **two** pieces of map evidence that suggest this area is used for leisure.

1 _____

2 _____ **2**

(*f*) Find area X (grid square 2535) on Diagram Q1 and on the map extract.

Suggest **two** reasons why there is no settlement in this area.

1 _____

2 _____ **2**

(*g*) There are the remains of a fort in grid square 2738.

Give **two** advantages of this site for a fort.

_____

_____ **2**

DO NOT WRITE IN THIS MARGIN

Marks	KU	ES

Question 1 (continued)

(*h*) Do you think the main function of Peebles is a holiday resort or a service centre?

Tick (✓) your choice.

Holiday resort ☐ Service centre ☐

Give **two** reasons for your choice.

Reason 1 _____

Reason 2 _____ **2**

(*i*) Glentress (grid square 3343) is a hill sheep farm.

Give reasons why it is this type of farm.

_____

_____

_____ **2**

(*j*) Find the works in grid square 2739.

Give **one** advantage and **one** disadvantage of this site for a works.

Advantage _____

_____

Disdvantage _____

_____ **2**

[Turn over

DO NOT WRITE IN THIS MARGIN

Marks	KU	ES

Question 2

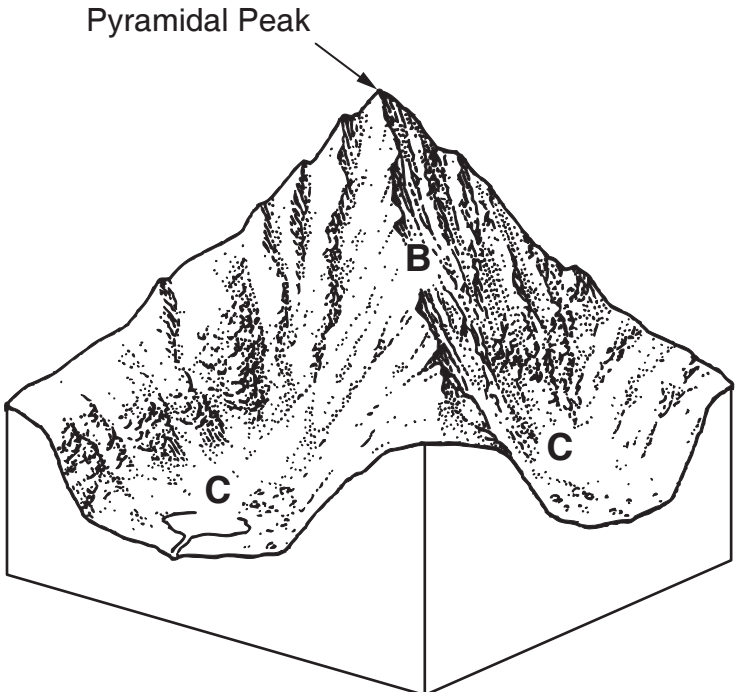

Diagram Q2: Part of a Glaciated Upland

Look at Diagram Q2.

Identify features B and C.

Choose from: **Corrie** **U-shaped Valley** **Arête**

Name of feature B _____

Name of feature C _____ **2**

DO NOT WRITE IN THIS MARGIN

Marks | KU | ES

Question 3

Diagram Q3A: Wind Rose for Kirkwall, February 2011

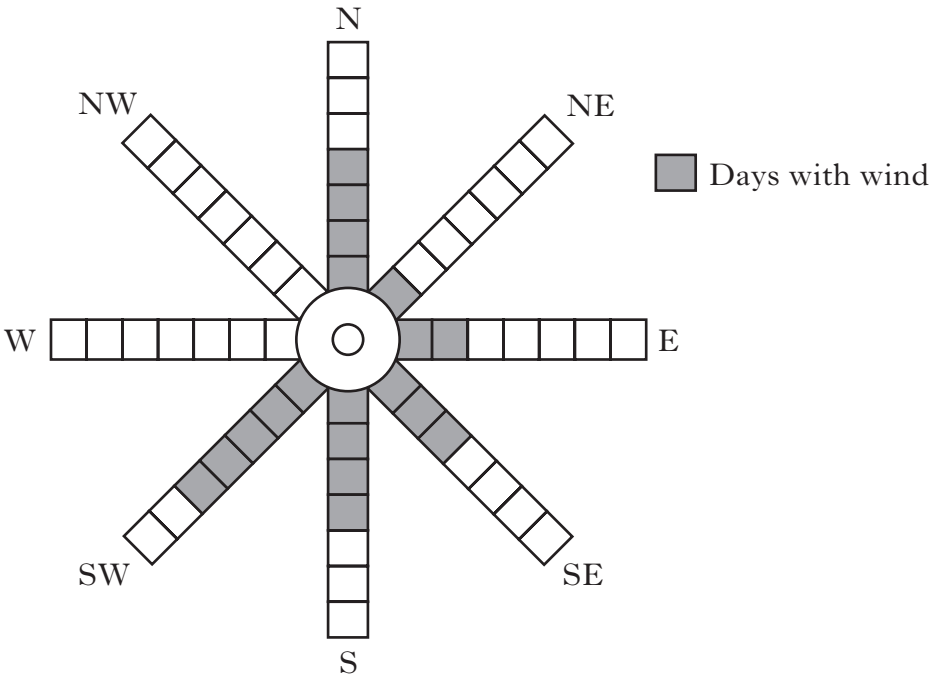

Diagram Q3B: Wind Direction Data for Kirkwall, February 2011

Wind direction	N	NE	E	SE	S	SW	W	NW
Number of days wind blew from each direction	4	1	2	3	4	5	7	2

(*a*) Complete the wind rose in Diagram Q3A by using the information given in Diagram Q3B above. **2**

Before you answer this question, make sure that you have completed part (*a*) above.

(*b*) Which **two** weather instruments could be used to gather information about wind?

Tick (✓) your choices.

Anemometer ☐

Barometer ☐

Weather vane ☐

Thermometer ☐ **2**

DO NOT WRITE IN THIS MARGIN

Marks KU ES

Question 4

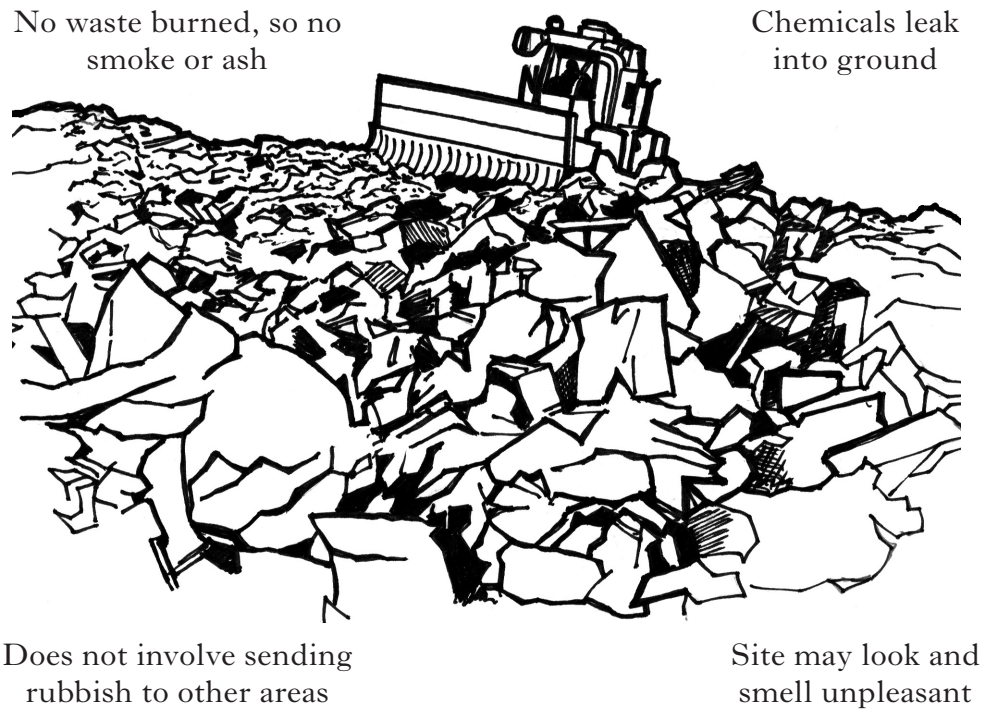

Diagram Q4: Work on a Landfill Site (Dump)

Look at Diagram Q4 above.

Name **one** advantage and **one** disadvantage of landfill sites for dumping of rubbish.

Advantage _____

_____

Disadvantage _____

_____ **2**

DO NOT WRITE IN THIS MARGIN

Marks | KU | ES

Question 5

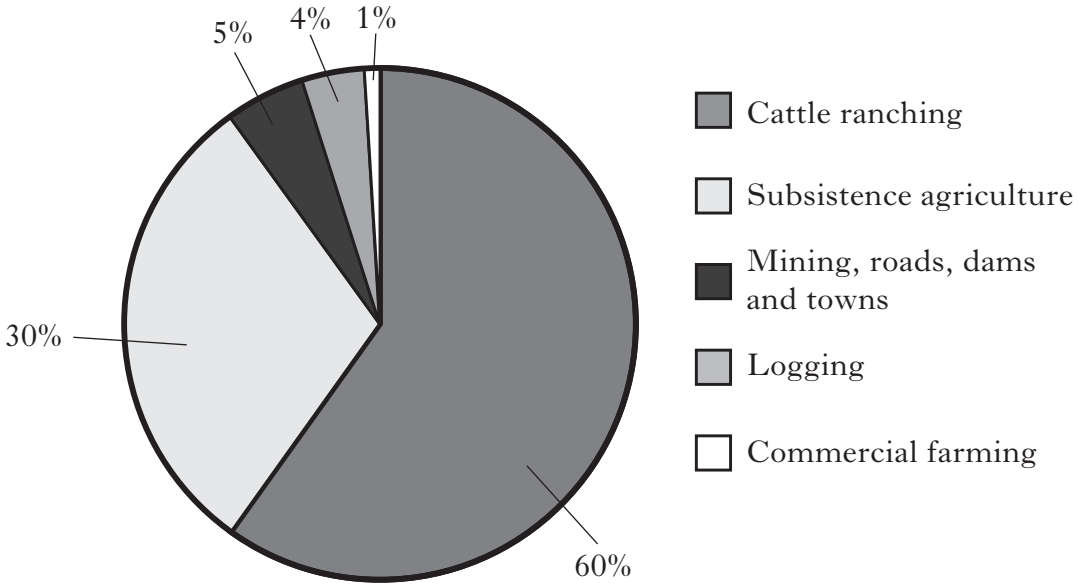

Diagram Q5: Deforestation in the Tropical Rain Forest of Amazonia

(*a*) Which **two** other techniques could be used to show the information in Diagram Q5?

Tick (✓) your choices.

Line graph ☐

Bar chart ☐

Table ☐

Flow chart ☐ **2**

(*b*) Give **two** effects which deforestation has on the rain forest environment.

Effect 1 _____

_____

Effect 2 _____

_____ **2**

[Turn over

DO NOT WRITE IN THIS MARGIN

Marks | KU | ES

Question 6

(*a*) Complete the table below by matching the examples shown to their correct order of service.

Choose from: **Department store** **Telephone box** **Secondary school**

Order of Service	*Example*
High order	
Middle order	
Low order	

2

(*b*) Which **two** of these statements are true?

Tick (✓) your choices.

Buildings are usually highest in the CBD* ☐

The suburbs are the oldest part of the city ☐

The inner city is a mixture of housing and industry ☐

The greenbelt is found beside the CBD* ☐ **2**

*CBD = Central Business District

DO NOT WRITE IN THIS MARGIN

Marks KU ES

Question 7

Diagram Q7: Changes on Bilsteam Farm

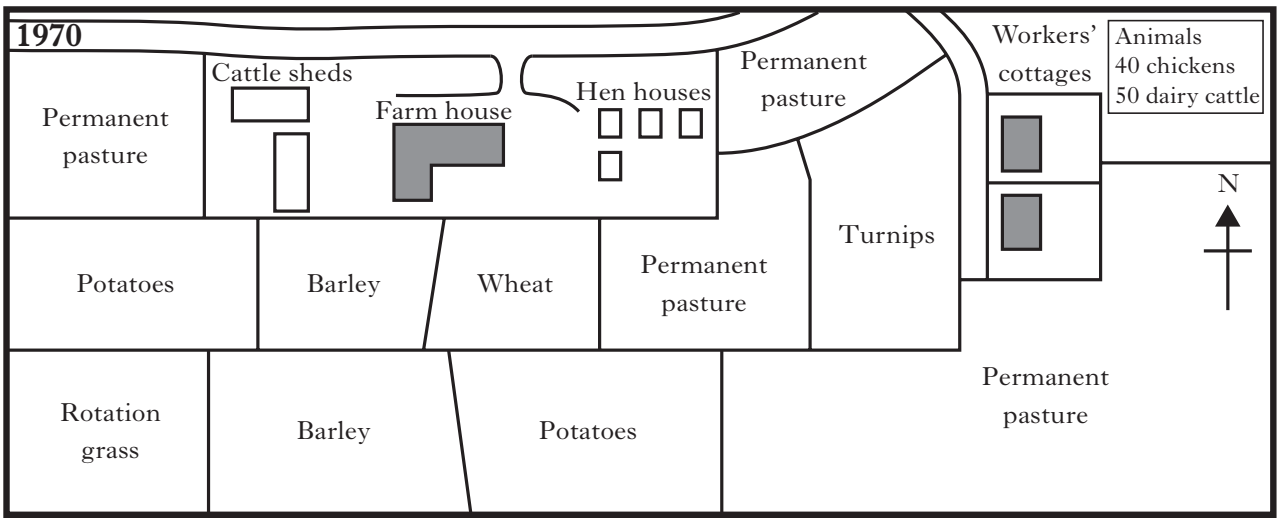

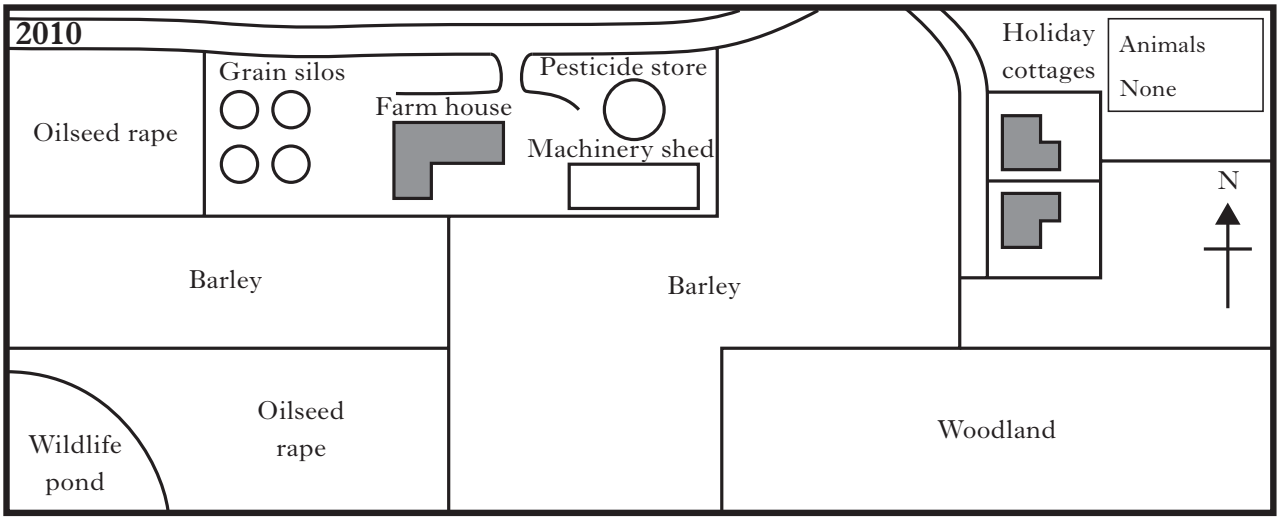

Look at Diagram Q7 above.

Give **three** changes on Bilsteam farm between 1970 and 2010.

Change 1 _____

_____

Change 2 _____

_____

Change 3 _____

_____ **3**

DO NOT WRITE IN THIS MARGIN

Marks KU ES

Question 8

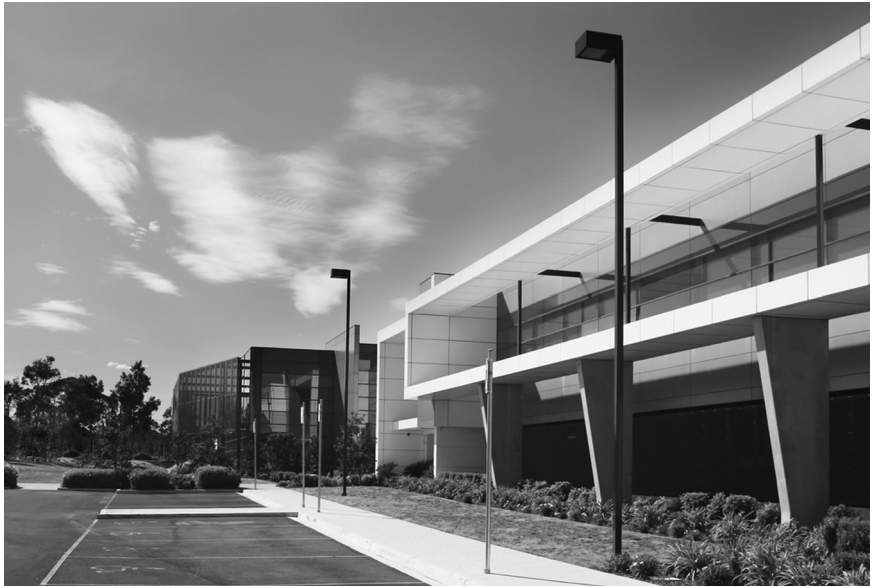

Diagram Q8: Factors influencing the location of an Electronics Factory

1 Closeness to a large town

2 Transport

3 Flat land

4 Government

Look at Diagram Q8.

Choose **three** of the factors shown and explain why each is important.

Factor number _____

Explanation _____

_____

Factor number _____

Explanation _____

_____

Factor number _____

Explanation _____

_____ **3**

DO NOT WRITE IN THIS MARGIN

Marks | KU | ES

Question 9

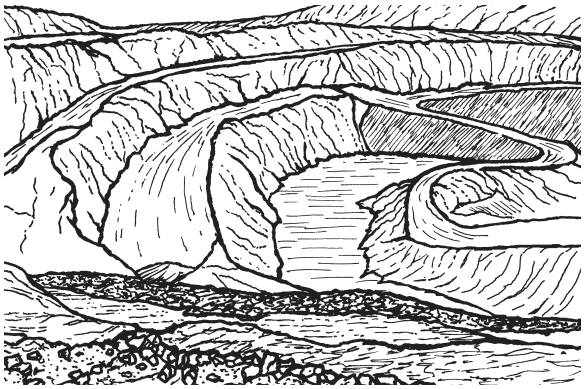

Diagram Q9A: Former China Clay Pit, Cornwall

Before

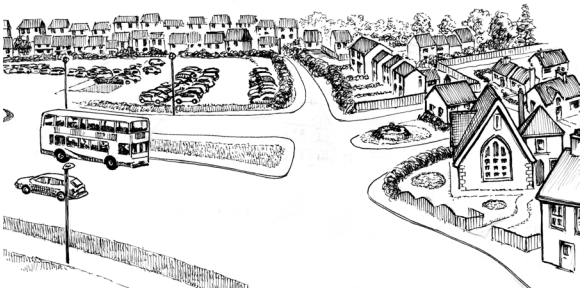

Diagram Q9B: New Housing Area, Cornwall

After

Look at Diagrams Q9A and Q9B above.

There are plans to develop a disused china clay pit in Cornwall into a new housing area.

Give **two** benefits of this development for Cornwall.

Benefit 1 _____

_____

Benefit 2 _____

_____ **2**

[Turn over

DO NOT WRITE IN THIS MARGIN

Marks KU ES

Question 10

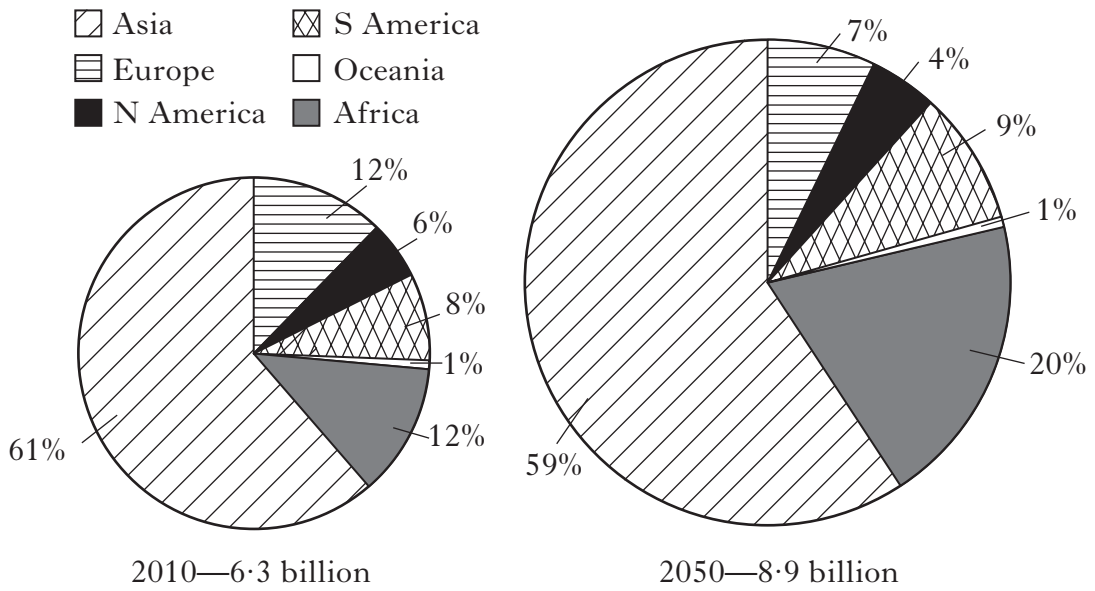

Diagram Q10A: Predicted Changes to World Population Distribution

(*a*) Look at Diagram Q10A.

Describe **three** changes in the world's population between 2010 and 2050.

1 _____

_____

2 _____

_____

3 _____

_____ **3**

Marks | KU | ES

Question 10 (continued)

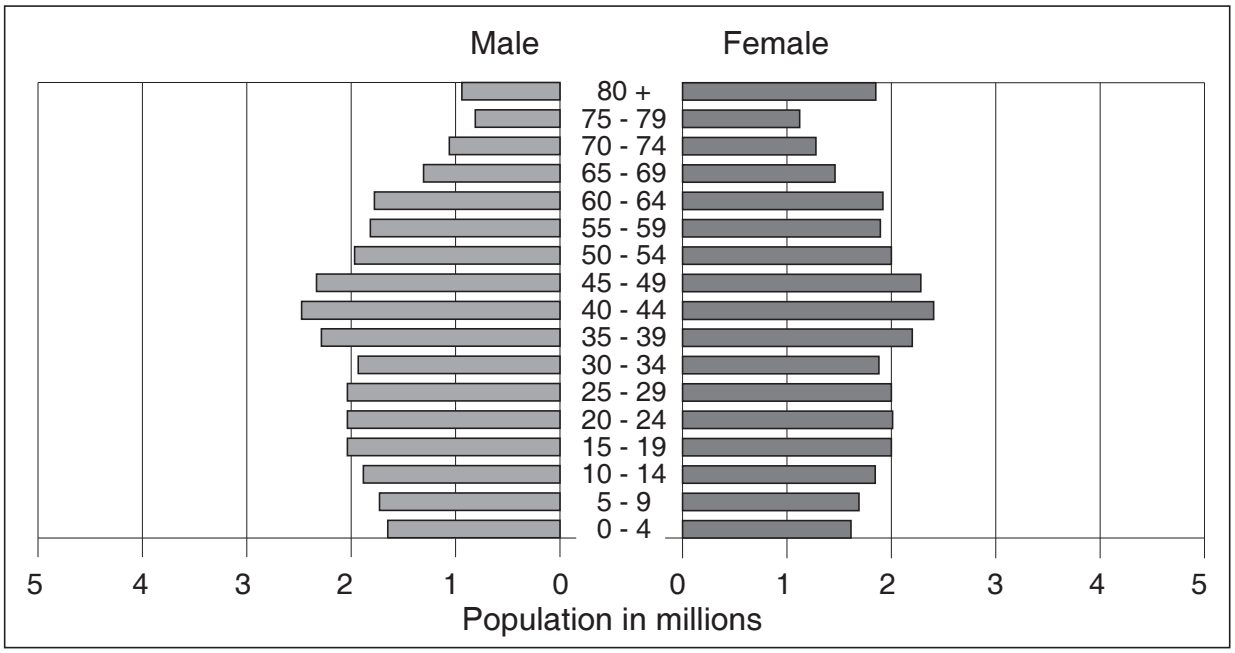

Diagram Q10B: A Population Pyramid

(*b*) Look at Diagram Q10B.

Which **two** of the following statements are true?

Tick (✓) your choices.

There are more females aged 80+ than males ☐

The birth rate is increasing ☐

The biggest age group is 40 – 44 ☐

The pyramid shows a developing country ☐ **2**

[Turn over

DO NOT WRITE IN THIS MARGIN

Marks KU ES

Question 11

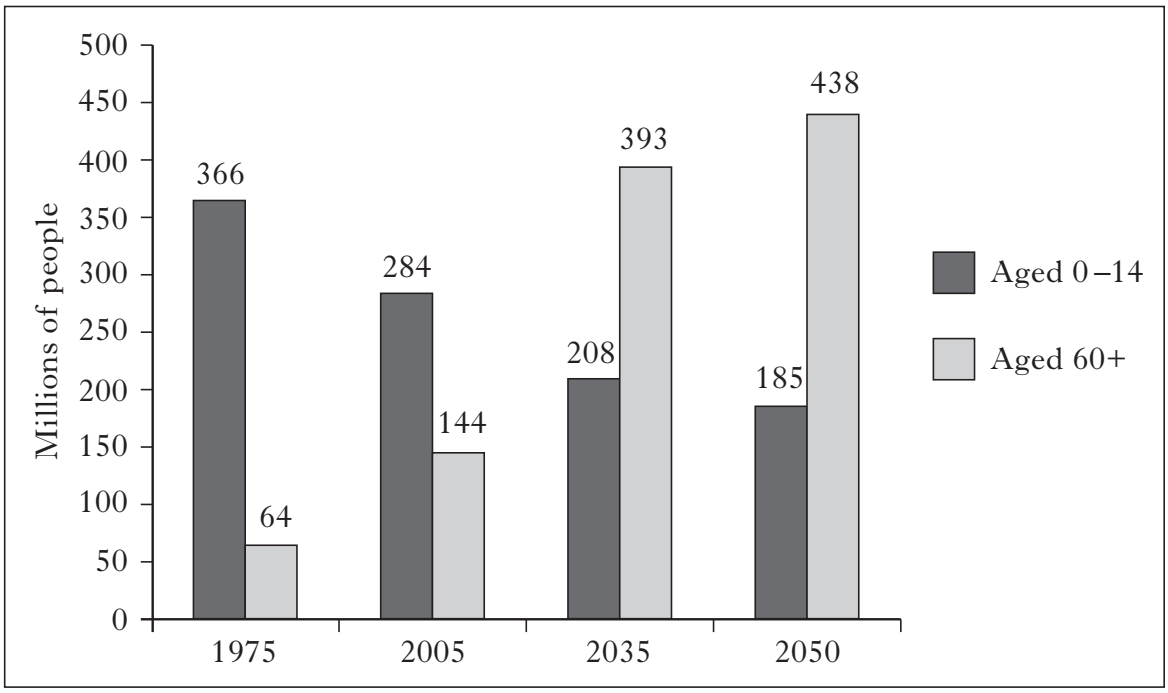

Diagram Q11: Changes in China's Children and Elderly Population 1975 – 2050

Look at Diagram Q11 above.

(*a*) Describe **one** change in the 0 – 14 age group in China.

_____

_____ **1**

(*b*) Describe **one** change in the over 60's age group in China.

_____

_____ **1**

DO NOT WRITE IN THIS MARGIN

Marks KU ES

Question 12

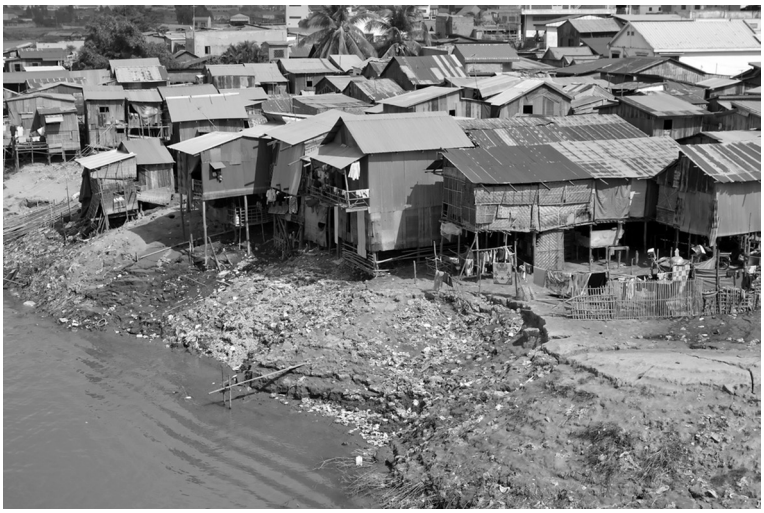

Diagram Q12: A Shanty Town

Look at Diagram Q12 above.

In developing countries many people are forced to live in shanty towns.

Describe **three** problems found in shanty towns.

Problem 1 _____

_____

Problem 2 _____

_____

Problem 3 _____

_____ **3**

[Turn over

DO NOT WRITE IN THIS MARGIN

Marks | KU | ES

Question 13

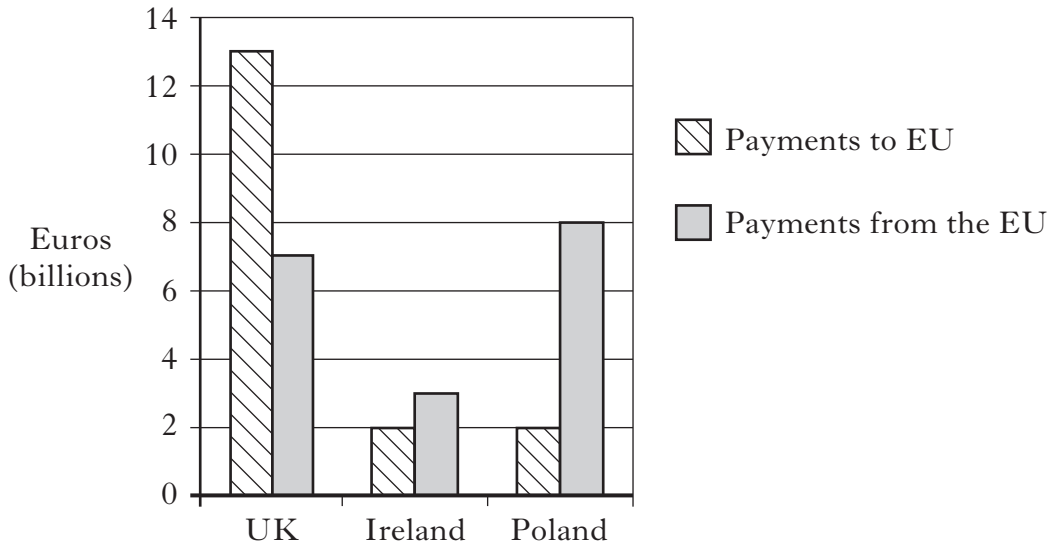

Diagram Q13: Payments in the European Union

Look at Diagram Q13 above.

(*a*) Which country pays most money to the EU?

_____ **1**

(*b*) Which country receives the most money from the EU?

_____ **1**

DO NOT WRITE IN THIS MARGIN

Marks | KU | ES

Question 14

Diagram Q14: Malawi Fact Boxes

A	Shortage of wood for fuel	D	Houses made from bricks
B	Electricity being supplied to many villages	E	Water from crocodile infested river
C	People live in huts made of mud and sticks	F	New water pumps in each village

Look at Diagram Q14 above.

(*a*) Using the letters in the fact boxes, identify **two** problems.

	Letter
Problem 1	
Problem 2	

2

(*b*) Using the letters in the fact boxes, identify **two** improvements.

	Letter
Improvement 1	
Improvement 2	

2

[*END OF QUESTION PAPER*]

[BLANK PAGE]