FOR OFFICIAL USE

F

	KU	ES
Total		

0820/27/01

NATIONAL QUALIFICATIONS 2013

FRIDAY, 26 APRIL
9.00 AM – 10.00 AM

ECONOMICS
STANDARD GRADE
Foundation Level

Fill in these boxes and read what is printed below.

Full name of centre

Town

Forename(s)

Surname

Date of birth

Day	Month	Year	Scottish candidate number	Number of seat

1 Read each question carefully.

2 Attempt **all** the questions.

3 All answers are to be written in this answer book.

4 Do **not** write in the margins.

5 Before leaving the examination room you must give this book to the Invigilator. If you do not, you may lose all the marks for this paper.

SQA ©

DO NOT WRITE IN THIS MARGIN

Marks KU ES

1.

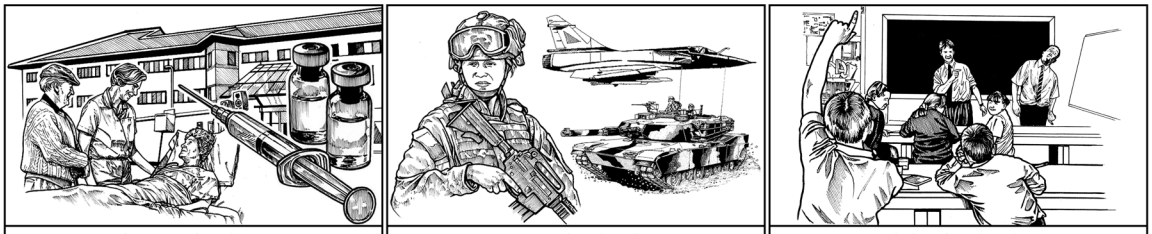

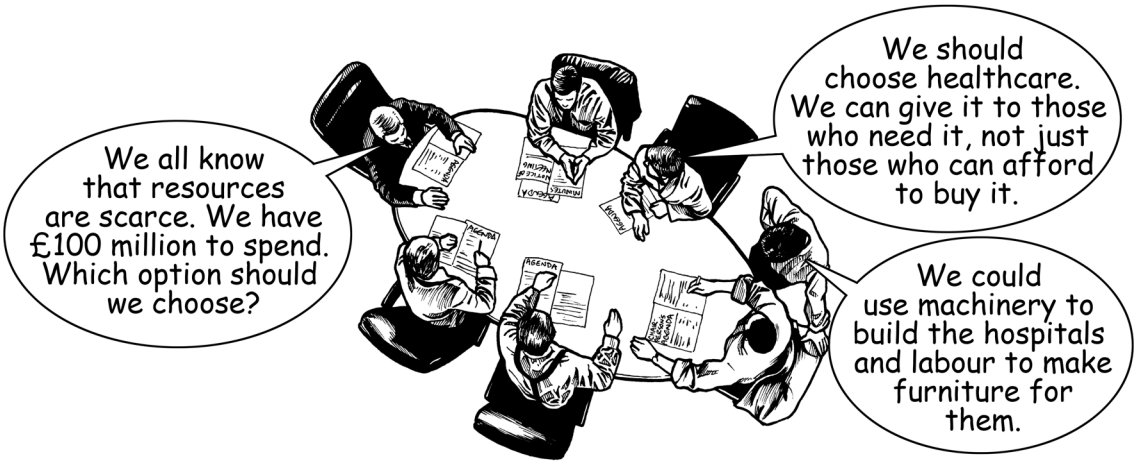

Study the picture below and answer the questions which follow.

The Government ministers of Sandland are meeting to decide how to spend £100 million.

First choice	**Second choice**	**Third choice**
Healthcare	Defence	Education

GOVERNMENT OF SANDLAND

(*a*) One Government minister said that "resources are scarce".

Explain what is meant by the economic term "scarce".

_____

_____

_____

_____ **2**

DO NOT WRITE IN THIS MARGIN

Marks	KU	ES

1. (continued)

(*b*) From the picture, identify **one** example of each of the following decisions:

(i) What to produce;

_____

(ii) How to produce it;

_____

(iii) Who to produce it for.

_____ **3**

(*c*) (i) Identify which sector of the economy is shown in the picture.

Tick the correct box.

Public Sector	
Private Sector	

1

(ii) Explain your answer to (*c*)(i)

_____

_____ **1**

(*d*) The Government of Sandland picks the **first choice** and spends the money on healthcare.

(i) From the picture, identify the opportunity cost of spending the money on healthcare.

_____ **1**

(ii) Explain your answer to (*d*)(i).

_____

_____ **1**

[Turn over

DO NOT WRITE IN THIS MARGIN

Marks	KU	ES

2.

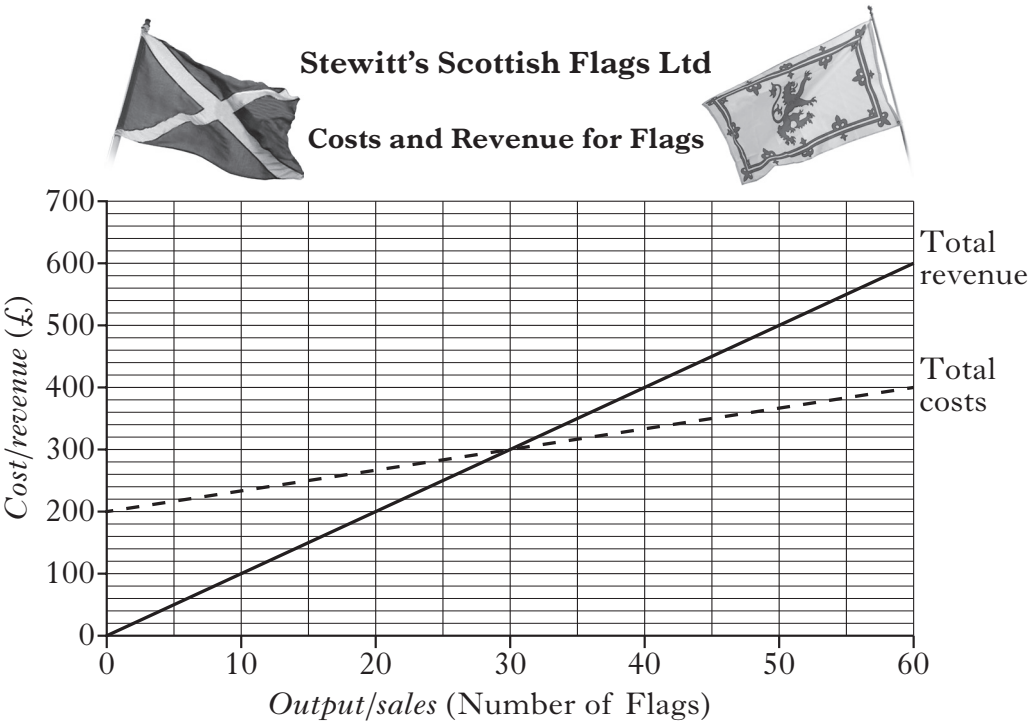

Study the graph below and answer the questions which follow.

(*a*) At an output level of **60**, identify:

(i) Total Revenue: £ _____ **1**

(ii) Total Cost: £ _____ **1**

(iii) if Stewitt's Scottish Flags Ltd makes a profit or a loss.

Tick the correct box.

Profit		Loss	

1

(iv) Explain your answer to (*a*)(iii).

_____

_____ **1**

(*b*) From the graph, calculate the selling price of one flag.

Answer: £_____

Show your working here.

2

DO NOT WRITE IN THIS MARGIN

2. (continued)

Marks | KU | ES

(*c*) (i) From the graph, identify the value of fixed costs for Stewitt's Scottish Flags Ltd.

Answer: £ _____ **1**

(ii) Give **one** example of a possible fixed cost for Stewitt's Scottish Flags Ltd.

_____

_____ **1**

(*d*) The Commonwealth Games are being held in Scotland next year and the **market** for Scottish flags is expected to increase.

(i) Explain what is meant by the term "**market**".

_____

_____ **1**

(ii) A shop is one example of a market. Give **2** other examples of a market.

1 _____

2 _____ **2**

[Turn over

DO NOT WRITE IN THIS MARGIN

3.

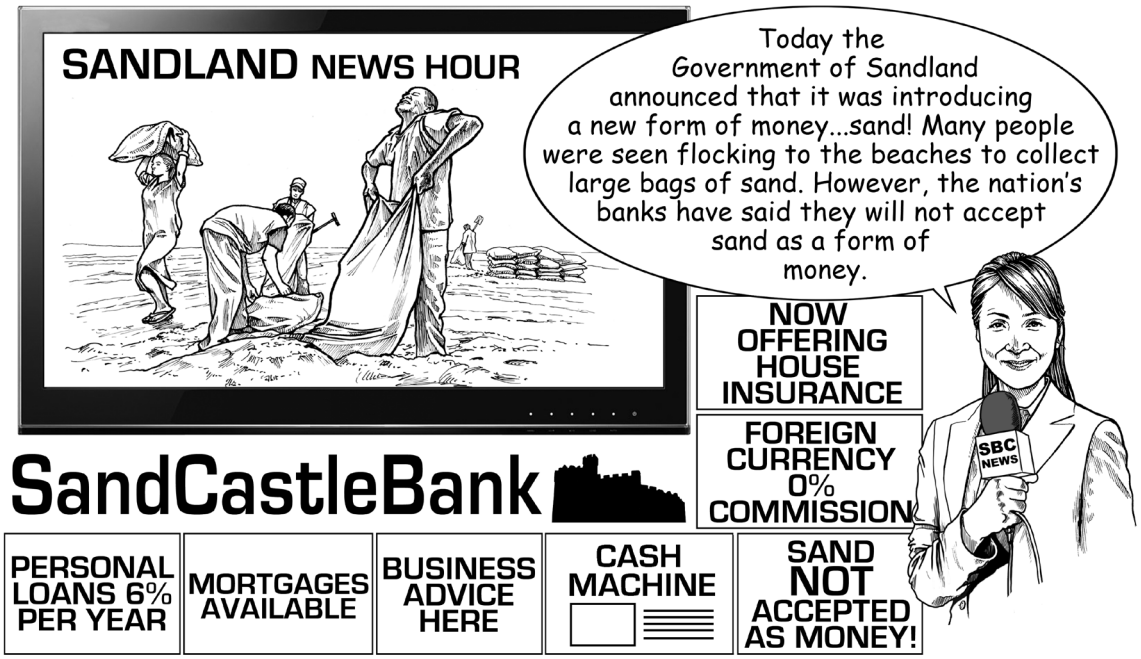

Study the picture below and answer the questions which follow. *Marks*

(*a*) The Government of Sandland has decided to use sand as a form of money.

Other than not being accepted as money, give **2** reasons why sand would not be a good form of money.

1 _____

_____

2 _____

_____ **2**

(*b*) (i) In the UK, notes and coins are used to pay for goods and services.

Name **2** other ways to pay for goods and services.

1 _____

2 _____ **2**

(ii) Choose one of the methods of payment suggested in (*b*)(i).

Explain why someone might prefer to use this form of money instead of notes and coins.

_____

_____

_____

_____ **2**

KU	ES

DO NOT WRITE IN THIS MARGIN

3. (continued)

Marks | KU | ES

(*c*) From the picture, identify **3** services offered by The SandCastle Bank.

1 _____

2 _____

3 _____ **3**

[Turn over

DO NOT WRITE IN THIS MARGIN

Marks | KU | ES

4.

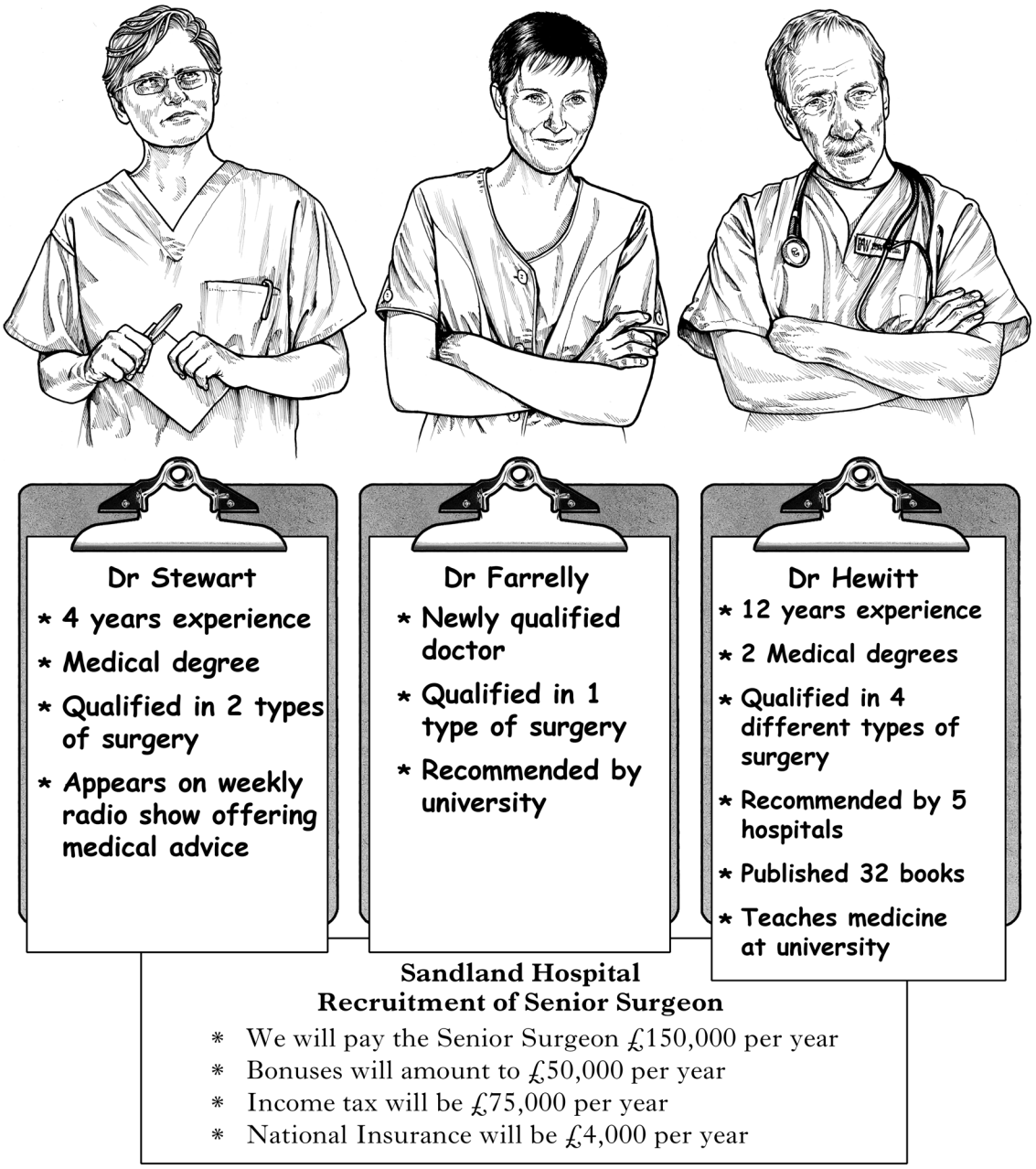

Study the picture below and answer the questions which follow.

(*a*) Sandland Hospital has decided to appoint Dr Hewitt as their Senior Surgeon.

(i) What type of resource is Dr Hewitt?

Tick the correct box.

a natural resource	
a human resource	
a man-made resource	

1

DO NOT WRITE IN THIS MARGIN

4. (*a*) (continued) *Marks* KU ES

(ii) From the picture, identify **3** reasons why Sandland Hospital selected Dr Hewitt.

1 _____

_____

2 _____

_____

3 _____

_____ **3**

(*b*) (i) How much money will Dr Hewitt receive in **salary** each year?

Answer: £ _____ **1**

(ii) How much money will Dr Hewitt earn in **total** each year?

Answer: £ _____ **1**

(iii) Calculate Dr Hewitt's "take home pay".

Answer: £ _____ **1**

(*c*) Only 5 people applied for the job of Senior Surgeon at Sandland Hospital.

Suggest **2 economic** reasons why so few people decided to apply for the job of Senior Surgeon.

1 _____

_____

2 _____

_____ **2**

[Turn over

DO NOT WRITE IN THIS MARGIN

4. (continued)

Marks | KU | ES

(*d*) Suggest **3** non-financial rewards which Sandland Hospital might have offered Dr Hewitt to encourage him to take the job at the hospital.

1 _____

_____

2 _____

_____

3 _____

_____ **3**

[Turn over for Question 5 on *Page twelve*

DO NOT WRITE IN THIS MARGIN

Marks | KU | ES

5.

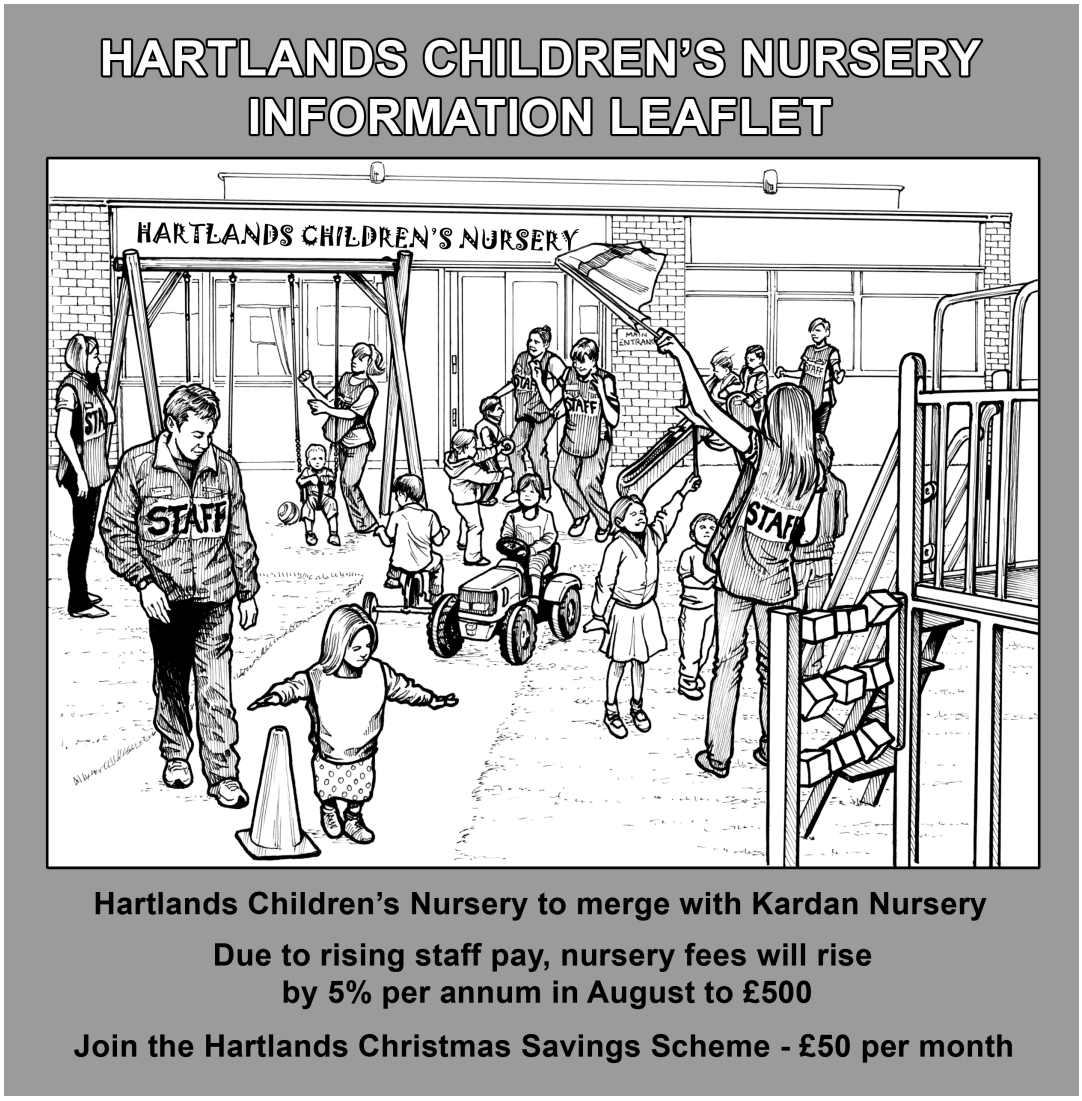

Study the picture below and answer the questions which follow.

(*a*) The nursery belongs to which sector of the economy?

Tick the correct box

Primary	
Secondary	
Tertiary	

1

(*b*) (i) From the picture, identify whether Hartlands Children's Nursery is capital intensive or labour intensive.

Tick the correct box.

Capital intensive	
Labour intensive	

1

DO NOT WRITE IN THIS MARGIN

5. (*b*) (continued) *Marks* KU ES

(ii) Explain your answer to (*b*)(i).

_____

_____ **1**

(*c*) From the picture, identify:

(i) an example of money being used as a **measure of value**;

_____ **1**

(ii) an example of money being used as a **store of value**;

_____ **1**

(iii) evidence of **inflation**.

_____ **1**

(iv) Explain the effect inflation might have on the number of people bringing their children to the nursery.

_____

_____

_____

_____ **2**

(*d*) Hartlands Children's Nursery is going to merge with Kardan Nursery to become one business.

(i) Which type of integration is this?

Tick the correct box.

Horizontal Integration	
Vertical Integration	

1

(ii) Explain your answer to (*d*)(i)

_____

_____

_____

_____ **2**

DO NOT WRITE IN THIS MARGIN

5. (*d*) (continued)

Marks | KU | ES

(iii) State **one** advantage and **one** disadvantage of this merger for those using the nursery:

advantage;

_____

_____

disadvantage.

_____

_____ **2**

[Turn over for Question 6 on *Page sixteen*]

DO NOT WRITE IN THIS MARGIN

6.

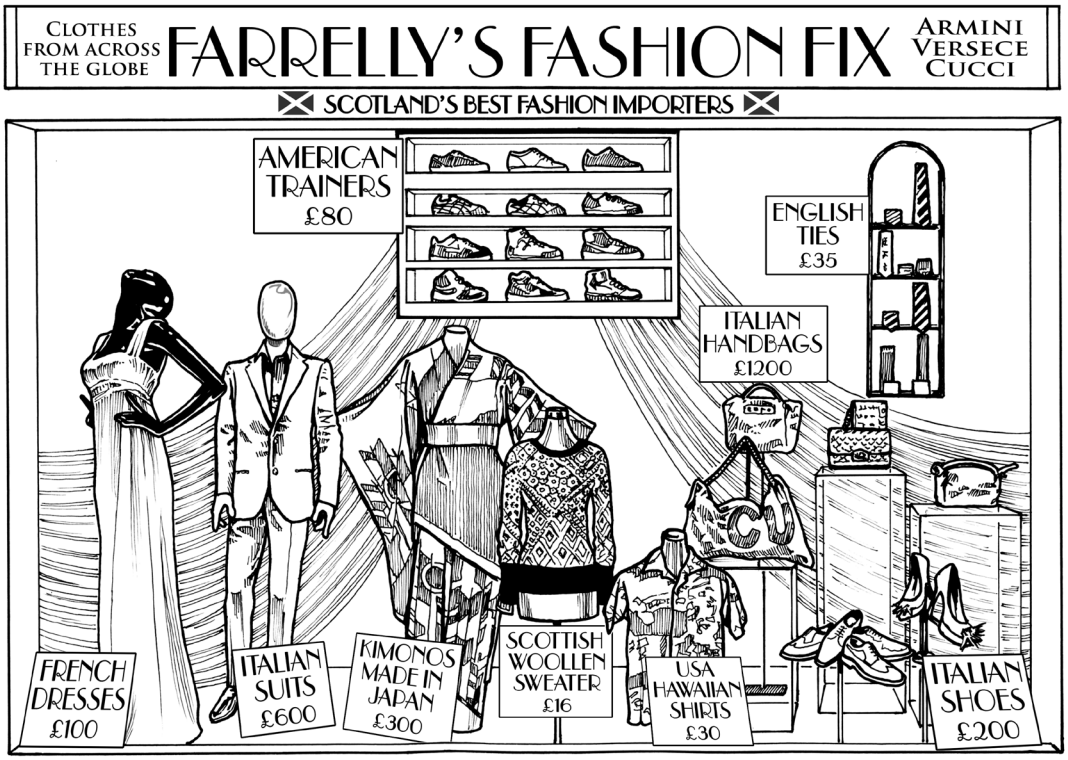

Study the picture below and answer the questions which follow. *Marks* KU ES

(*a*) Suggest **2** ways in which customers of Farrelly's Fashion Fix benefit from the shop buying clothes from abroad.

1 _____

_____

2 _____

_____ **2**

(*b*) UK clothes shops increase the amount they spend on clothing from abroad.

(i) Identify the effect of this action.

Tick the correct box.

Imports will rise	
Exports will rise	

1

(ii) Explain your answer to (*b*)(i).

_____

_____ **1**

DO NOT WRITE IN THIS MARGIN

6. (continued)

Marks | KU | ES

(*c*) Name the currency which the producer of the kimonos would expect to be paid in.

_____ **1**

(*d*) Scottish firms import 10,000 shirts from a company in the USA. The American firm charges 20 Dollars per shirt. If the exchange rate is £1 = $2, what will be the total amount paid for the order in Sterling?

Answer: £_____

Show your working here.

2

(*e*) Identify in what way each of the following events may affect the **supply** of Scottish sweaters to Farrelly's Fashion Fix.

Tick the correct box. The first one is done for you.

Events	*Increase in Supply*	*Fall in Supply*
The cost of transporting wool falls.	✓	
The price of wool rises.		
Foot and mouth disease kills many sheep.		
The Government increases the rate of Corporation Tax.		

3

[Turn over

DO NOT WRITE IN THIS MARGIN

Marks | KU | ES

7.

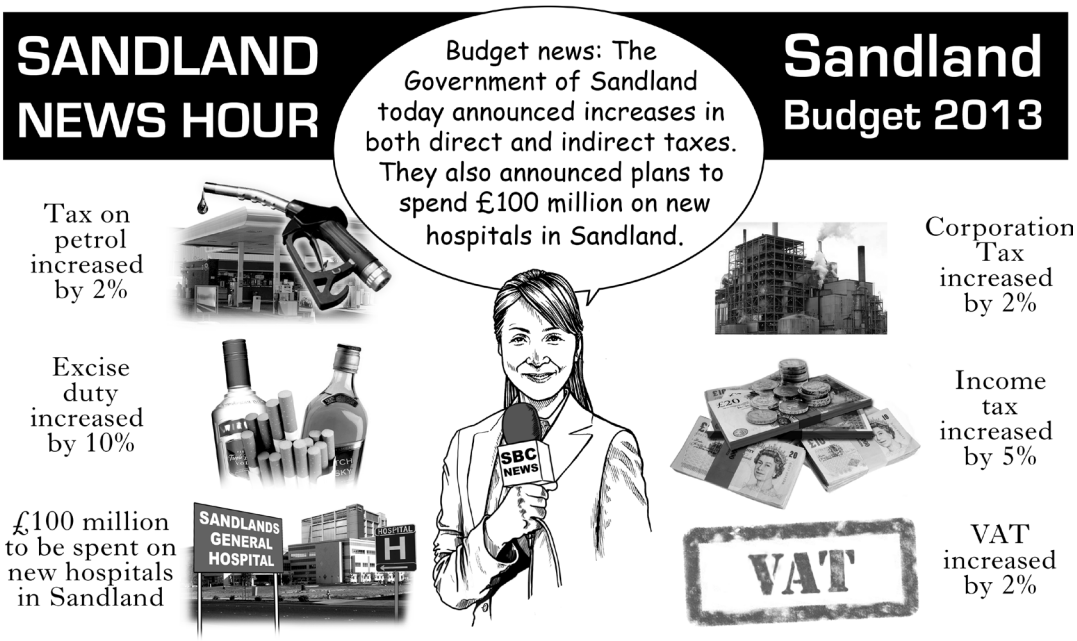

Study the picture below and answer the questions which follow.

(*a*) From the picture identify:

a direct tax; _____

an indirect tax. _____ **2**

(*b*) Identify **2** ways the Government of Sandland intends to raise the money needed to pay for the building of the new hospitals.

1 _____

_____

2 _____

_____ **2**

(*c*) (i) What effect might the changes in taxation have on the standard of living of workers in Sandland?

Tick the correct box.

Increase		Decrease	

1

DO NOT WRITE IN THIS MARGIN

7. (*c*) (continued)

Marks KU ES

(ii) Explain your answer to (*c*)(i)

_____

_____

_____

_____ **2**

(*d*) Suggest **one** item of capital expenditure and **one** item of current expenditure in each of the following areas of Government spending.

	Capital	*Current*
Education		
Health		

4

[*END OF QUESTION PAPER*]

[BLANK PAGE]