FOR OFFICIAL USE

F

Total

0700/401

NATIONAL QUALIFICATIONS 2007

TUESDAY, 15 MAY
9.00 AM – 9.45 AM

DRAMA
STANDARD GRADE
Foundation Level

Fill in these boxes and read what is printed below.

Full name of centre

Town

Forename(s)

Surname

Date of birth

Day Month Year

Scottish candidate number

Number of seat

1 Read each question carefully.

2 Attempt **all** questions in **both** sections.

3 You may use sketches and diagrams to illustrate your answers.

4 All answers are to be written in this answer book. If there is not enough space for you to complete your answer to any question, **additional paper** can be obtained from the invigilator.

5 The Stimuli for Section A are supplied in a separate paper. Check that you have this paper before the examination begins.

6 Before leaving the examination room you must give this book to the invigilator. If you do not, you may lose all the marks for this paper.

SA 0700/401 6/6170

SCOTTISH QUALIFICATIONS AUTHORITY ©

DO NOT WRITE IN THIS MARGIN

Marks

SECTION A

Answer **all** of the following questions.

Your answers should be based on work from the **stimulus material**.
(*A copy of the Stimulus Paper is provided.*)

My group chose stimulus _____ (*enter number from Stimulus Paper*).

1. Think back to the story of the drama created by your group.

(*a*) What happened at the beginning of your drama?

3

(*b*) What happened at the end of your drama?

3

DO NOT WRITE IN THIS MARGIN

Marks

2. Complete the following Character Card for **your character.**

Full name and age: _____ **1**

Occupation: _____ **1**

Appearance: _____

_____

_____

_____ **3**

Name **two** items of costume for your character:

_____

_____ **2**

Name **one** personal prop for your character:

_____ **1**

[Turn over

DO NOT WRITE IN THIS MARGIN

Marks

3. Read all of the parts of this question before you start to write.

Think back to the drama created by your group.

(*a*) Which part of the action was the most dramatic?

_____

_____ **1**

(*b*) Give a reason for your answer.

_____

_____ **1**

(*c*) Name a character in that part of the action.

_____ **1**

(*d*) How did that character **speak** in that part of the action?

_____

_____

_____ **2**

(*e*) How did that character **move** in that part of the action?

_____

_____

_____ **2**

3. (continued)

Marks

(*f*) Theatre arts are:

Lighting	**Sound**	**Props**	**Set**	**Costume**	**Make-up**

Choose two of these you would like to use at this dramatic part of the action.

This is how I would use them and why:

Theatre art 1

_____

_____

_____ **2**

Theatre art 2

_____

_____

_____ **2**

[Turn over

SECTION B

Answer **all** of the following questions.

> Your answers should **not** be based on work from the **stimulus material**.

4. Here is a ground plan.

Look at it carefully and answer the questions on the opposite page.

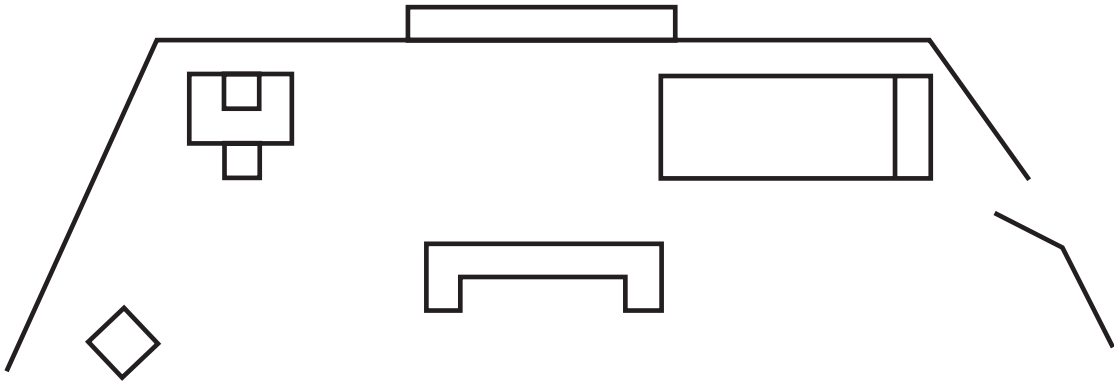

Audience

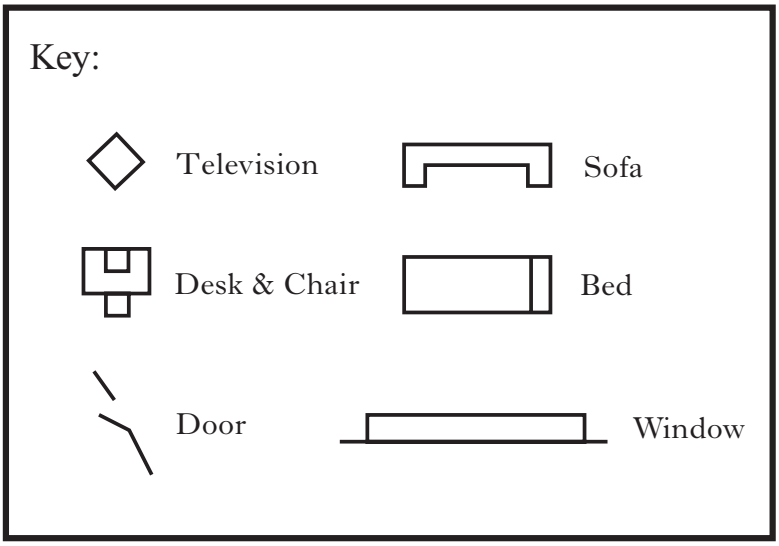

DO NOT WRITE IN THIS MARGIN

4. (continued)

Marks

(*a*) The door is
(Tick (✓) **one** box.)

- ☐ USR
- ☐ DSR
- ☐ CSL

1

(*b*) The sofa is
(Tick (✓) **one** box.)

- ☐ USL
- ☐ CSR
- ☐ CS

1

(*c*) The desk and chair are
(Tick (✓) **one** box.)

- ☐ USR
- ☐ DSL
- ☐ CSR

1

(*d*) Where is the television? _____ **1**

(*e*) Where is the bed? _____ **1**

(*f*) Where is the window? _____ **1**

[Turn over

DO NOT WRITE IN THIS MARGIN

Marks

5.

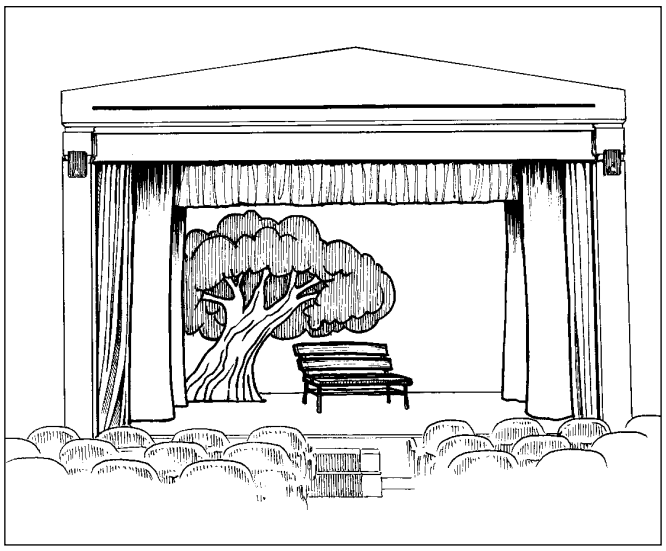

Imagine this is the opening scene of a drama.

A public park.
It is sunny and hot.

This is a drawing of the set.

Two characters are about to enter.

(*a*) Who might they be?

Character 1 _____

Character 2 _____ **2**

(*b*) Why might they be there?

Character 1 (*reason*) _____

_____

Character 2 (*reason*) _____

_____ **2**

(*c*) In what two ways would you like to **light** this scene, and why?

1 _____

Reason _____

2 _____

Reason _____ **4**

DO NOT WRITE IN THIS MARGIN

5. (continued)

Marks

(*d*) In what two ways would you like to use **sound** in this scene, and why?

1 _____

Reason _____

2 _____

Reason _____ **4**

[Turn over for Question 6 on *Page ten*

DO NOT WRITE IN THIS MARGIN

Marks

6. Write the correct word(s) in the space provided.

(*a*) A drama which includes song and/or music is a _____ **1**

(*b*) The people watching a drama are called the _____ **1**

(*c*) Clothes worn by actors for their character are called _____ **1**

(*d*) To leave the acting area is to _____ **1**

(*e*) Blocks or platforms used to create levels are called _____ **1**

(*f*) A stage with the audience seated on three sides of the acting area is called

_____ **1**

(*g*) Movement performed at a slowed down speed is called _____ **1**

[*END OF QUESTION PAPER*]

[BLANK PAGE]

[BLANK PAGE]