FOR OFFICIAL USE

| | | | | | |
|---|---|---|---|---|---|
| | | | | | |

**G**

| | KU | EV |
|---|---|---|
| Total | | |

# 0520/29/01

NATIONAL QUALIFICATIONS 2012

WEDNESDAY, 25 APRIL
10.20 AM – 11.35 AM

# CLASSICAL STUDIES
## STANDARD GRADE
General Level

**Fill in these boxes and read what is printed below.**

Full name of centre

Town

Forename(s)

Surname

Date of birth

Day Month Year

Scottish candidate number

Number of seat

Answer **all** the questions.

Before leaving the examination room you must give this book to the Invigilator. If you do not, you may lose all the marks for this paper.



SQA ©

DO NOT WRITE IN THIS MARGIN

| Marks | KU | EV |
|---|---|---|

**1. Life in 5th century Athens**

Entertainment was important to the people of Athens.

(*a*) Give **three** examples of types of entertainment which were available in Athens.

_____

_____

_____

_____

_____

_____ **3**

(*b*) Would you have liked to have attended these types of entertainment?

Give **three** reasons for your answer.

_____

_____

_____

_____

_____

_____ **3**

(*c*) Entertainment was often linked with worship of the gods. Which forms of entertainment were linked in this way?

_____

_____

_____

_____ **2**

DO NOT WRITE IN THIS MARGIN

*Marks* | KU | EV

**2. Life in 5th century Athens**

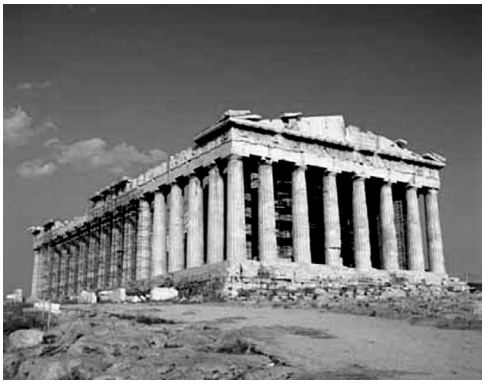

The picture above shows the Parthenon.

(*a*) Do you think it would have been an impressive sight for a visitor to Athens?

Give **two** reasons for your answer.

_____

_____

_____

_____ **2**

(*b*) There was a yearly festival for Athena, called the Panathenaia. Would you have liked to have seen this?

Give **two** reasons for your answer.

_____

_____

_____

_____ **2**

(*c*) Give **two** examples of what happened at this festival.

_____

_____

_____

_____ **2**

DO NOT WRITE IN THIS MARGIN

*Marks* | KU | EV

**3. Life in 5th century Athens**

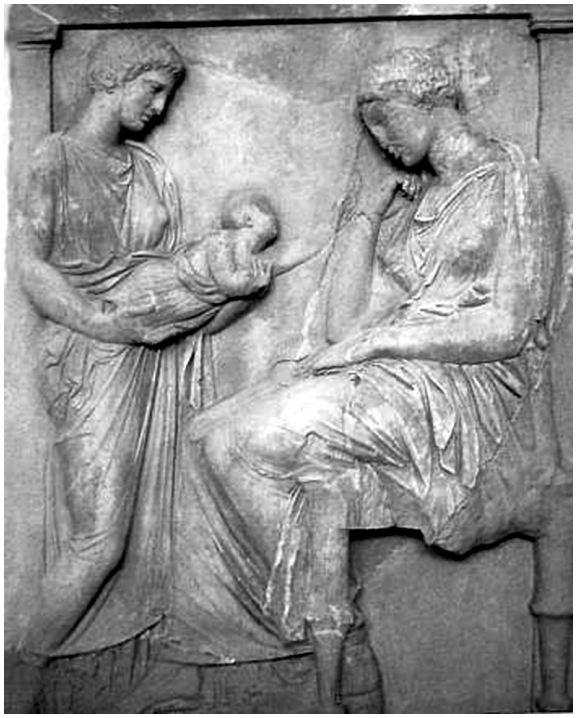

The picture above shows a baby.

(*a*) Describe the ways in which new-born babies were welcomed by the family.

_____

_____

_____

_____

_____

_____ **3**

DO NOT WRITE IN THIS MARGIN

| Marks | KU | EV |
|---|---|---|

**3. (continued)**

Some babies were left outside to die.

(*b*) Do you think this was a reasonable way to treat a new-born baby?

Give **three** reasons for your answer.

_____

_____

_____

_____

_____

_____ **3**

**[Turn over**

DO NOT WRITE IN THIS MARGIN

| Marks | KU | EV |
|---|---|---|

**4. Homer—Odyssey, Books 9, 10 and 12**

(*a*) Describe the adventure Odysseus and his men had with the Cicones.

_____

_____

_____

_____

_____

_____ **3**

(*b*) Do you think Odysseus acted like a good leader in this story?

Give **two** reasons for your answer.

_____

_____

_____

_____ **2**

DO NOT WRITE IN THIS MARGIN

| Marks | KU | EV |
|---|---|---|

**5. Homer—Odyssey, Books 9, 10 and 12**

After their escape from the Cyclops' cave, Odysseus did something that almost caused all their deaths.

(*a*) What did Odysseus do?

_____

_____ **1**

(*b*) What did the Cyclops do as a result?

_____

_____ **1**

**6. Homer—Odyssey, Books 9, 10 and 12**

Odysseus' men were defeated by the Laestrygonians. Why do you think this happened?

Give **three** reasons for your answer.

_____

_____

_____

_____

_____

_____ **3**

**[Turn over**

DO NOT WRITE IN THIS MARGIN

Marks | KU | EV

**7.**

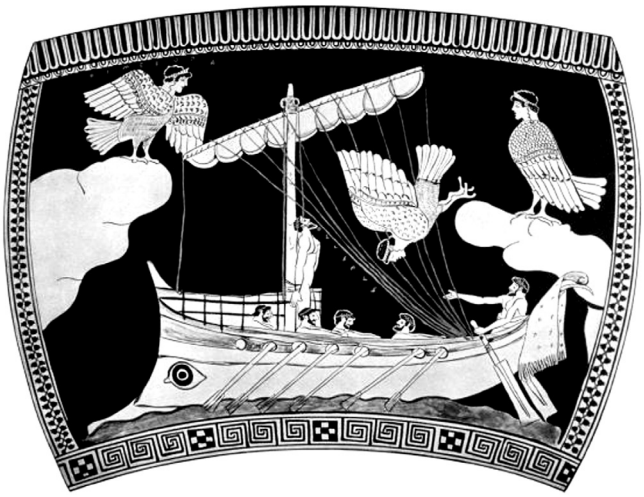

**Homer—Odyssey, Books 9, 10 and 12**

Below is a vase painting of the Sirens and Odysseus' ship.

Circe warned Odysseus about the danger presented by the Sirens. She also gave him advice as to how he should deal with this danger.

(*a*) Why do you think Odysseus trusted Circe then, when she had treated some of his crew badly at the start of their adventure?

Give **two** reasons.

_____

_____

_____

_____ **2**

(*b*) Write a brief description of the danger presented by the Sirens to passing ships.

_____

_____

_____

_____ **2**

DO NOT WRITE IN THIS MARGIN

| Marks | KU | EV |
|---|---|---|

**7. (continued)**

(*c*) "The way Odysseus and his crew dealt with the Sirens can be described as a good team effort."

Do you agree with this statement? Give reasons for your answer.

**3**

**8. Homer—Odyssey, Books 9, 10 and 12**

"With regard to the monsters Scylla and Charybdis, there could never be any chance of complete victory for anyone who dared to challenge either of them."

Explain this statement.

**3**

**[Turn over**

DO NOT WRITE IN THIS MARGIN

Marks | KU | EV

**9.**

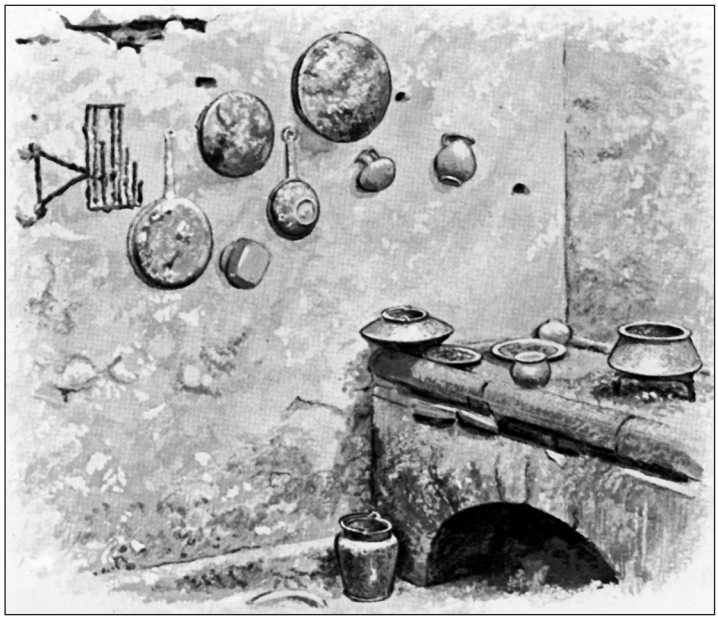

**Pompeii—79 AD**

The picture below shows a kitchen just as it looked when it was excavated.

(*a*) Write a brief description of this kitchen. Include in your description the following:

(i) the way in which the food was cooked;

(ii) the reason for the utensils hanging on the wall;

(iii) the arched section below the cooking area.

_____

_____

_____

_____

_____

_____ **3**

DO NOT WRITE IN THIS MARGIN

| Marks | KU | EV |
|---|---|---|

**9. (continued)**

(*b*) How difficult do you think it might have been to work in this kitchen? Give **two** reasons for your answer.

_____

_____

_____

_____ **2**

**10.**

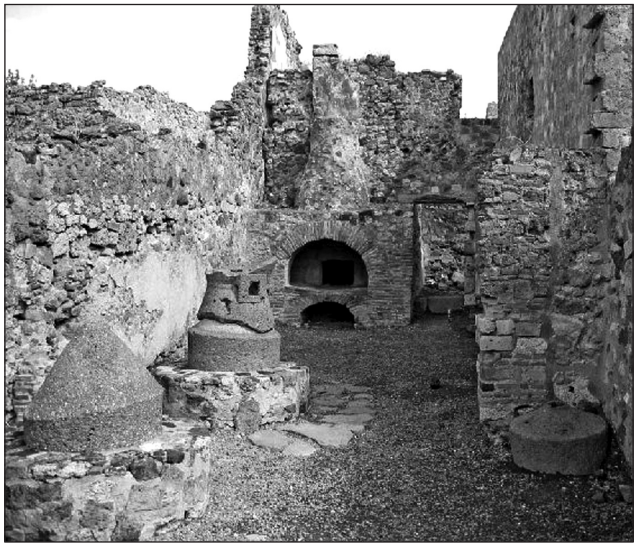

**Pompeii—79 AD**

The photograph below shows the remains of one of the many bakeries in Pompeii.

The flour for baking the bread was produced on the premises.

(*a*) Describe the way in which this was done.

_____

_____

_____

_____

_____

_____ **3**

DO NOT WRITE IN THIS MARGIN

*Marks* | KU | EV

**10.**

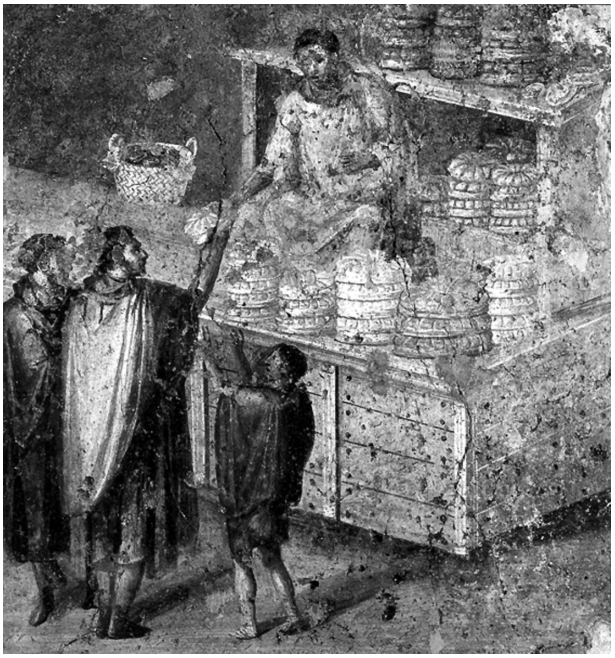

**(continued)**

The wall painting below shows a baker selling bread to his customers.

While the customers were buying bread, slaves would be busy making more bread in another part of the shop.

(*b*) Give **two** reasons why bakeries were such busy places in Pompeii.

_____

_____

_____

_____ **2**

(*c*) Do you think it might have been enjoyable to work in a bakery?

Give **two** reasons for your answer.

_____

_____

_____

_____ **2**

DO NOT WRITE IN THIS MARGIN

| Marks | KU | EV |
|---|---|---|

**11.**

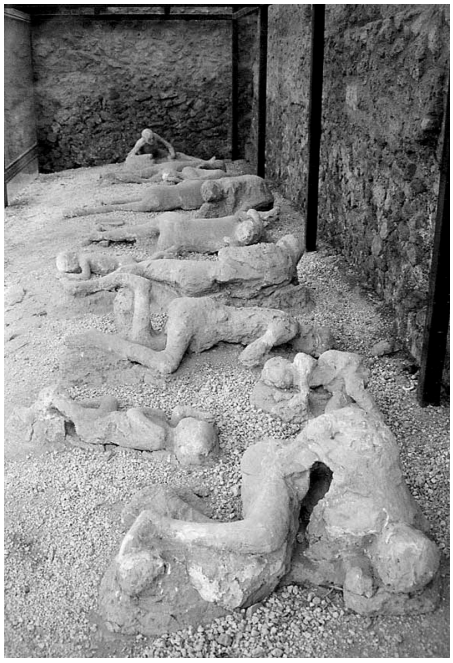

**Pompeii—79 AD**

The photograph below shows the plaster casts of some adults and children who died while trying to escape the eruption of Vesuvius.

(*a*) Write a brief account of how these plaster casts were made.

_____

_____

_____

_____ **2**

**[Turn over for Questions 11(*b*) and (*c*) on *Page fourteen*

DO NOT WRITE IN THIS MARGIN

| Marks | KU | EV |
|---|---|---|

**11. (continued)**

Some victims were found with items such as keys and jewellery beside them.

(*b*) Why do you think they took these items along with them?

Give **two** reasons for each item.

Keys _____

_____

_____

_____ **2**

Jewellery _____

_____

_____

_____ **2**

Another victim was found lying on the ground with a box of medical instruments beside him.

(*c*) Why do you think he had taken this box with him, even though it must have been quite heavy?

Give **two** reasons.

_____

_____

_____

_____ **2**

[*END OF QUESTION PAPER*]

**[BLANK PAGE]**

FOR OFFICIAL USE

| | KU | EV |
|---|---|---|
| Athens | | |
| Homer | | |
| Pompeii | | |
| Total | | |

ACKNOWLEDGEMENTS

Question 9 (*a*)—Picture of a kitchen in Pompeii is taken from Page 36 of *Pompeii*, by Peter Connolly, ISBN 0 19 917158 0. Published by Oxford University Press (OUP). Reproduced by permission of AKG Images.

Question 10 (*a*)—Picture showing remains of a bakery is taken from Page 26 of *Pompeii*, by Ian Andrews, ISBN 0 521 20973 0. Published by Cambridge University Press (CUP). Permission is being sought from CUP.

Question 10 (*b*)—Picture of a baker selling bread to customers is taken from Page 58 of *Pompeii*, by Peter Connolly, ISBN 0 19 917158 0. Published by Oxford University Press (OUP). Reproduced by permission of AKG Images.

Question 11 (*a*)—Photo of plaster casts of adults and children who died while trying to escape the eruption of Vesuvius is taken from Page 175 of *Cambridge Latin Course* (CLC), Book 1, 4th Edition, ISBN 0 521 63543 8. Published by Cambridge University Press (CUP). Permission is being sought from CUP.