FOR OFFICIAL USE

F

	KU	EV
Total		

0520/27/01

NATIONAL QUALIFICATIONS 2013

FRIDAY, 26 APRIL
9.00 AM – 10.00 AM

CLASSICAL STUDIES
STANDARD GRADE
Foundation Level

Fill in these boxes and read what is printed below.

Full name of centre

Town

Forename(s)

Surname

Date of birth

Day		Month		Year	

Scottish candidate number

Number of seat

Answer **all** the questions.

Before leaving the examination room you must give this book to the Invigilator. If you do not, you may lose all the marks for this paper.

SQA ©

DO NOT WRITE IN THIS MARGIN

Marks	KU	EV

1.

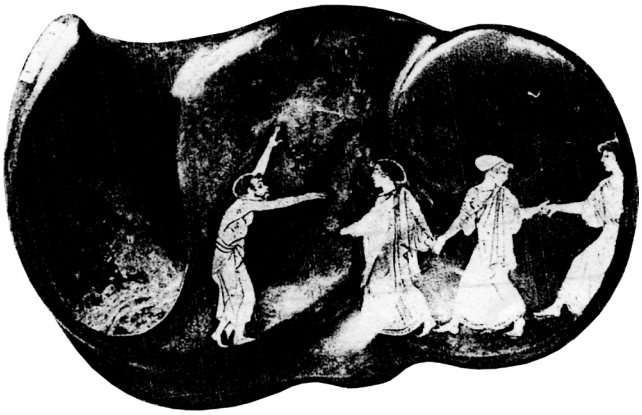

Life in 5th century Athens

The scene below shows that some Athenian girls at least were taught dancing.

(*a*) Girls in ancient Athens were usually taught things other than dancing.

Write down any **two** of those things.

1 _____

_____

2 _____

_____ **2**

(*b*) Write down **one** occasion when the girls in the painting would have used their dancing skills.

_____

_____ **1**

(*c*) Do you think the girls enjoyed their dancing lessons?

Tick **one** box.

YES	
NO	

Give **two** reasons for your answer.

Reason 1 _____

_____

Reason 2 _____

_____ **2**

DO NOT WRITE IN THIS MARGIN

Marks KU EV

2.

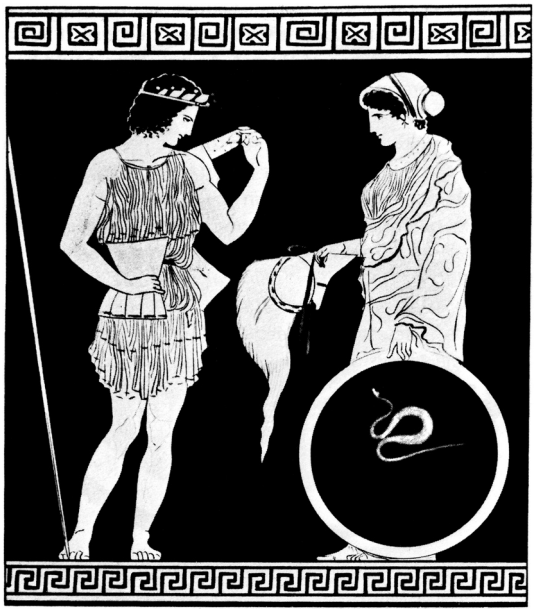

Life in 5th century Athens

The vase-painting below shows a young man putting on his armour before he goes off to war.

(*a*) In what **two** ways do you think his school education would have helped him prepare to be a soldier?

1 _____

_____

2 _____

_____ **2**

[Turn over

DO NOT WRITE IN THIS MARGIN

Marks | KU | EV

2. (continued)

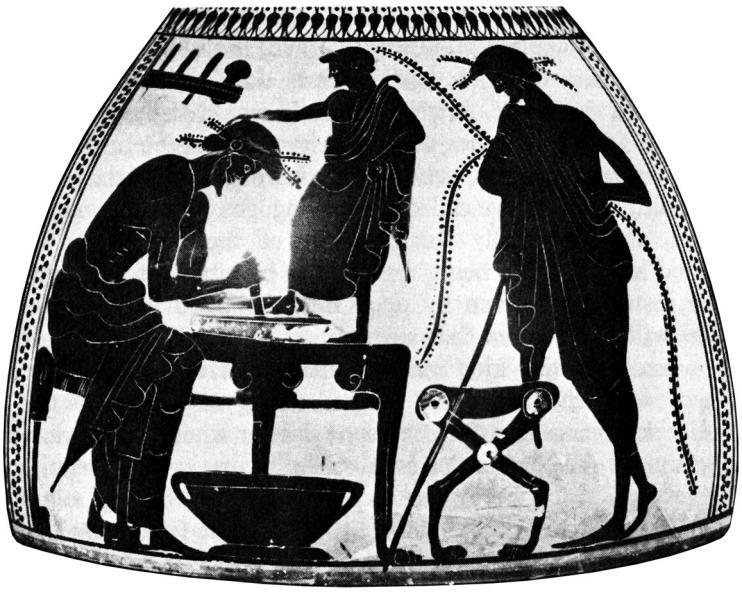

Many boys learned trades such as the one in the scene painted below.

(*b*) In what way was an Athenian boy taught the skills required to become a tradesman?

_____

_____ **1**

DO NOT WRITE IN THIS MARGIN

Marks | KU | EV

3.

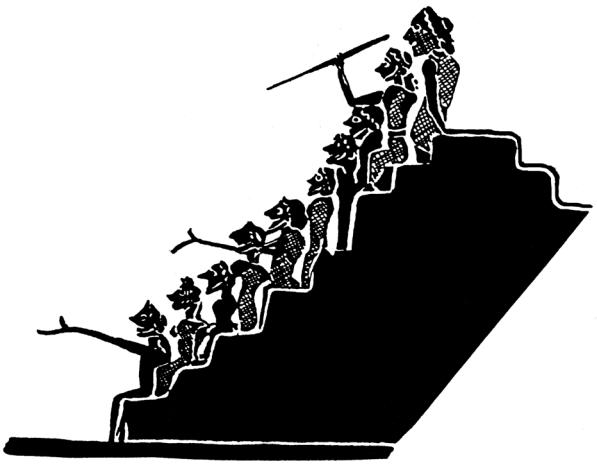

Life in 5th century Athens

During the Festival of Dionysus the Athenians enjoyed attending the theatre built in his honour. The scene below is from a vase painting.

(*a*) Why was the seating in the theatre arranged in this way?

Give **two** reasons for your answer.

Reason 1 _____

_____

Reason 2 _____

_____ **2**

(*b*) There were special seats at the front of the seating area reserved for important people.

What kind of important person might have sat there?

_____

_____ **1**

(*c*) Write down **two** main differences between a modern theatre and the Theatre of Dionysus.

1 _____

_____

2 _____

_____ **2**

[Turn over

DO NOT WRITE IN THIS MARGIN

Marks	KU	EV

4.

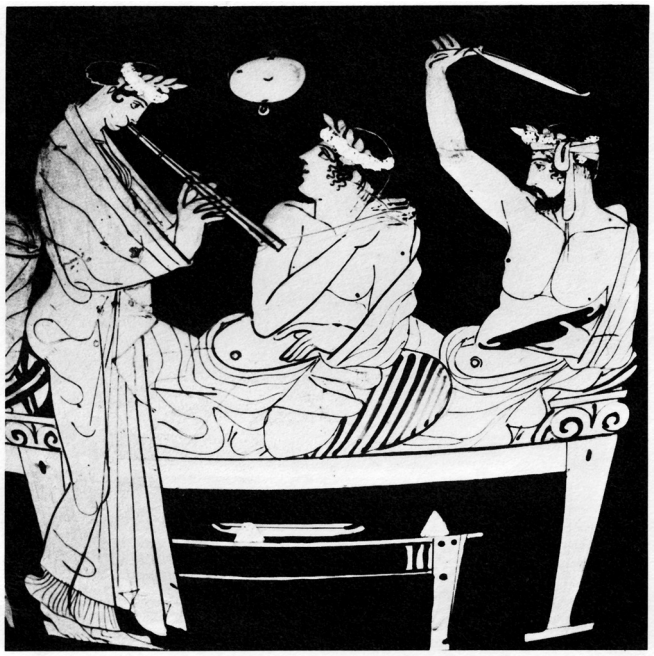

Life in 5th century Athens

Dinner parties followed usually by drinking parties were very popular with Athenian men. Below is a typical scene from one of these.

(*a*) Apart from eating and drinking, why do you think these events were so popular?

Give **two** reasons for your answer.

Reason 1 _____

_____

Reason 2 _____

_____ **2**

(*b*) Where did these parties usually take place?

_____

_____ **1**

DO NOT WRITE IN THIS MARGIN

Marks | KU | EV

5. Life in 5th century Athens

The Athenians invented democracy. However some people did **not** have the right to vote.

(*a*) Name **two** groups of people who did **not** have this right.

1 _____

_____

2 _____

_____ **2**

(*b*) Do you think this was a fair system?

Tick **one** box.

YES	
NO	

Give **two** reasons for your answer.

Reason 1 _____

_____

Reason 2 _____

_____ **2**

[Turn over

DO NOT WRITE IN THIS MARGIN

Marks | KU | EV

6. Homer—Odyssey, Books 9, 10 and 12

When he first met the Cyclops, Odysseus warned him that it was his duty to treat guests well, according to the wishes of the gods.

(*a*) Which god in particular did Odysseus mention as the god of guests?

_____ **1**

The Cyclops' response to this warning made Odysseus realise how dangerous their situation was.

(*b*) What was the Cyclops' response?

_____

_____ **1**

The Cyclops wanted to find out where Odysseus had moored his ship.

(*c*) Why do you think he wanted to know?

_____

_____ **1**

DO NOT WRITE IN THIS MARGIN

Marks | KU | EV

7. Homer—Odyssey, Books 9, 10 and 12

Odysseus said he and his men felt completely helpless after the Cyclops had killed and devoured the first two of Odysseus' men.

(*a*) Why did he not draw his sword and kill the Cyclops as he lay in a drunken stupor?

_____

_____ **1**

After his meal of human flesh, the Cyclops stretched out among his sheep and fell asleep.

(*b*) Why do you think he slept along with his sheep?

_____

_____ **1**

Odysseus asked his men to draw lots to find out who would help him to blind the Cyclops.

(*c*) Why do you think Odysseus asked his men to do this?

_____

_____ **1**

Odysseus told the Cyclops his name was Nobody.

(*d*) Why did Odysseus do this?

Give **two** reasons for your answer.

Reason 1 _____

_____

Reason 2 _____

_____ **2**

[Turn over

DO NOT WRITE IN THIS MARGIN

Marks | KU | EV

8. Homer—Odyssey, Books 9, 10 and 12

Aeolus gave Odysseus the Bag of Winds to help him on his journey home.

Odysseus described the behaviour of himself and his men on this journey as **senseless** and **stupid**.

Do you agree with this description?

Tick **one** box.

YES	
NO	

Give **two** reasons for your answer.

Reason 1 _____

_____

Reason 2 _____

_____ **2**

9. Homer—Odyssey, Books 9, 10 and 12

Odysseus and his men saw smoke on the island. He sent some men to find out about the island. The men found a beautiful lady at a loom.

Who was this lady?

_____ **1**

DO NOT WRITE IN THIS MARGIN

Marks | KU | EV

10. Homer—Odyssey, Books 9, 10 and 12

She tricked the men and turned them into pigs.

(*a*) Why do you think she did this?

Give **two** reasons for your answer.

Reason 1 _____

_____

Reason 2 _____

_____ **2**

(*b*) What did Odysseus do when he found out about his men?

_____

_____ **1**

(*c*) Which god helped him?

_____ **1**

11. Homer—Odyssey, Books 9, 10 and 12

Odysseus wanted to hear the Sirens' song.

(*a*) Who were the Sirens?

_____

_____ **1**

(*b*) What normally happened to anyone listening to them?

_____

_____ **1**

[Turn over

DO NOT WRITE IN THIS MARGIN

Marks	KU	EV

12. Homer—Odyssey, Books 9, 10 and 12

Odysseus and his crew all survived this adventure.

Why did this happen?

Give **two** reasons for your answer.

Reason 1 _____

_____

Reason 2 _____

_____ **2**

13. Homer—Odyssey, Books 9, 10 and 12

Later Odysseus had to face Scylla or Charybdis. He chose Scylla.

Why did Odysseus choose Scylla?

_____

_____ **1**

DO NOT WRITE IN THIS MARGIN

Marks | KU | EV

14.

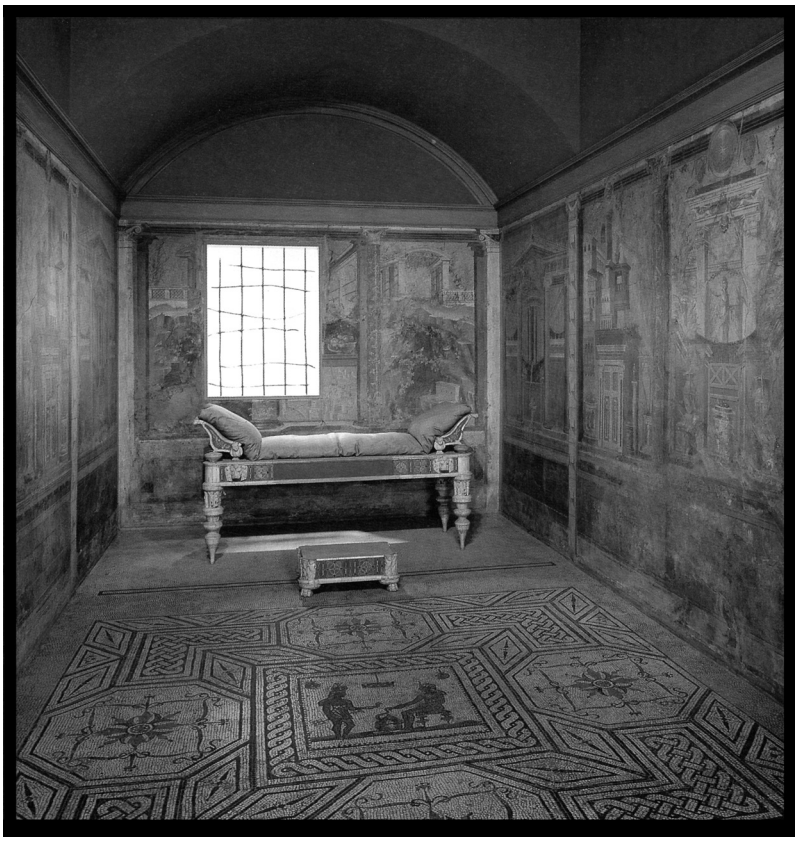

Pompeii—79 AD

The picture below shows a bedroom in a house in Pompeii.

(*a*) The **walls** were decorated with _____ **1**

(*b*) The **floor** is decorated with _____ **1**

[Turn over

DO NOT WRITE IN THIS MARGIN

Marks | KU | EV

14. (continued)

(*c*) Would you like to have had a bedroom like this?

Tick **one** box.

YES	
NO	

Give **two** reasons for your answer.

Reason 1 _____

_____

Reason 2 _____

_____ **2**

15.

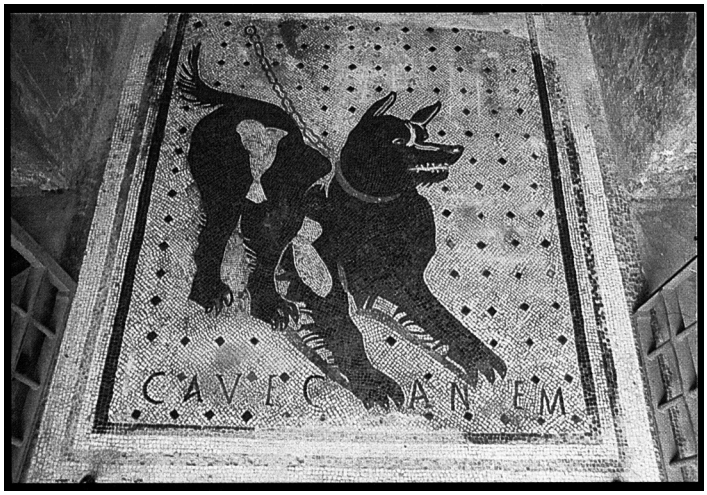

Pompeii—79 AD

The picture below shows something that was found at a house in Pompeii.

(*a*) In which part of the house was it found?

_____

_____ **1**

(*b*) Why was it there?

_____

_____ **1**

DO NOT WRITE IN THIS MARGIN

Marks | KU | EV

15. (continued)

(*c*) Do you think this would work today?

Tick **one** box.

YES	
NO	

Give a reason for your answer.

_____

_____ **1**

16. Pompeii—79 AD

Going to watch plays was popular in Pompeii.

(*a*) Give **two** examples of the kinds of plays the people of Pompeii watched.

Example 1 _____

_____

Example 2 _____

_____ **2**

(*b*) Give evidence to show that the theatre was a popular place in Pompeii.

_____

_____ **1**

[Turn over

DO NOT WRITE IN THIS MARGIN

Marks	KU	EV

17. Pompeii—79 AD

Today we shop in retail parks and shopping malls.

(*a*) Where did the people of Pompeii do their shopping?

_____

_____ **1**

(*b*) What types of food do you think they would have bought every day?
Give **two** examples.

Example 1 _____

Example 2 _____ **2**

(*c*) Why would they have had to shop more often than we do?
Give **two** reasons for your answer.

Reason 1 _____

_____

Reason 2 _____

_____ **2**

18. Pompeii—79 AD

Religion was important in the lives of the people of Pompeii.

Do you agree?

Tick **one** box.

YES	
NO	

Give **two** reasons for your answer.

Reason 1 _____

_____

Reason 2 _____

_____ **2**

DO NOT WRITE IN THIS MARGIN

Marks	KU	EV

19.

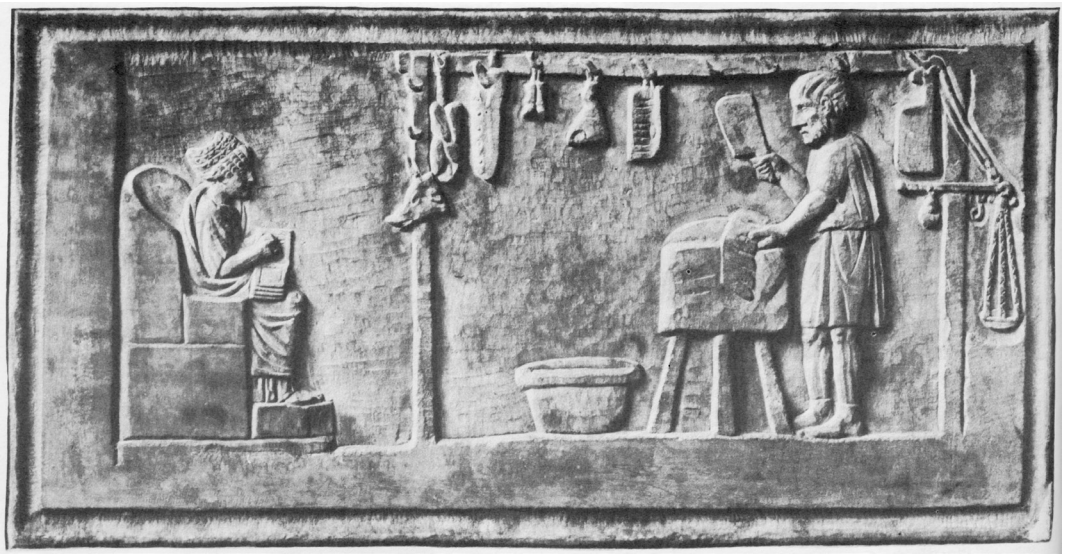

Pompeii—79 AD

The picture below shows a shop in Pompeii.

(*a*) What do you think the seated woman is doing?

_____

_____ **1**

(*b*) Do you think it would have been easy to get a job in Pompeii?
Tick **one** box.

YES	
NO	

Give **two** reasons for your answer.

Reason 1 _____

_____

Reason 2 _____

_____ **2**

[*END OF QUESTION PAPER*]

[BLANK PAGE]

[BLANK PAGE]

FOR OFFICIAL USE

	KU	EV
Athens		
Homer		
Pompeii		
Total		

ACKNOWLEDGEMENTS

Question 1—Pottery: red-figured vessel in the form of a knucklebone (astragalos), showing a male figure, perhaps Aeolus at the mouth of his cave, directing the dance of the clouds; The Sotades Painter; Reg. No 1860, 1201.2; Image 0037553001. © The Trustees of the British Museum. All rights reserved.

Question 2(*a*)—Vase painting (Ref TLPE: 169002626). © Mansell/Getty Images.

Question 2(*b*) – Attic black-figure pelike (Accession #: AN1896-1908 G.247) is reproduced by kind permission of Ashmolean Museum, University of Oxford.

Question 3—Vase painting is taken from "*The History of Greek and Roman Theater*" by M Bieber. Published by Princeton University Press. Permission is being sought from Princeton University Press.

Question 4(*a*)—Vase painting is reproduced by permission of Staatliche Antikensammlungen und Glyptothek München. Photograph by: Renate Kühling.

Question 14—Photograph of a bedroom in "*Pompeii*" by Shecter Lee (Rogers Fund, 1903 (03.14.13)) is reproduced by kind permission of The Metropolitan Museum of Art, New York. Image © The Metropolitan Museum of Art.

Question 15—Photograph of Cave Canem mosaic is reproduced by kind permission of The Cambridge Schools Classics Project.

Question 19(*a*)—Stone carving of a butcher's shop. Permission is being sought from Museo della Civilita Romana.