FOR OFFICIAL USE

F

	KU	EV
Total		

0520/401

NATIONAL QUALIFICATIONS 2007

TUESDAY, 8 MAY
9.00 AM – 10.00 AM

CLASSICAL STUDIES
STANDARD GRADE
Foundation Level

Fill in these boxes and read what is printed below.

Full name of centre

Town

Forename(s)

Surname

Date of birth
Day Month Year

Scottish candidate number

Number of seat

Answer **all** the questions.

Before leaving the examination room you must give this book to the invigilator. If you do not, you may lose all the marks for this paper.

PB 0520/401 6/870

SCOTTISH QUALIFICATIONS AUTHORITY ©

DO NOT WRITE IN THIS MARGIN

Marks	KU	EV

1.

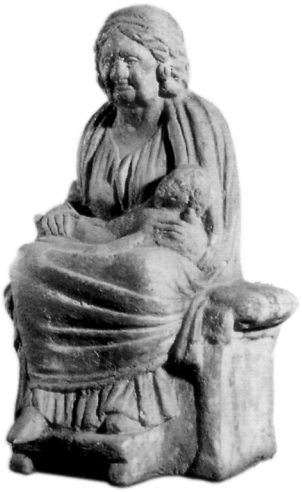

Life in 5th century Athens

The statue below is a midwife holding a new baby in her lap.

(*a*) What decision did a baby's father have to make after the baby was born?

_____

_____ **1**

(*b*) Do you think that childbirth was difficult for a mother living in ancient Athens?

Tick **one** of the boxes below.

YES	
NO	

Give **two** reasons for your answer.

Reason 1 _____

_____

Reason 2 _____

_____ **2**

DO NOT WRITE IN THIS MARGIN

Marks	KU	EV

1. (continued)

(*c*) In what way did the family announce the birth of

(i) a girl?

_____

(ii) a boy?

_____ **2**

[Turn over

DO NOT WRITE IN THIS MARGIN

Marks	KU	EV

2.

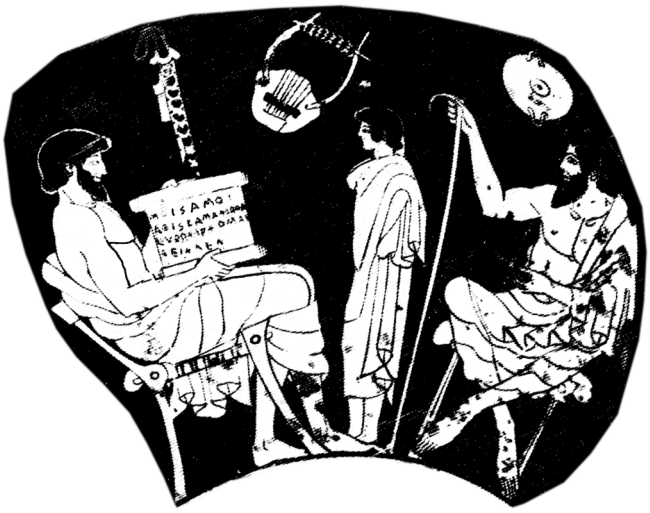

Life in 5th century Athens

The vase-painting below shows a school scene.

(*a*) Look at what the teacher (on the left of the picture) is holding. What work do you think the boy is doing along with his teacher?

_____

_____

_____ **1**

(*b*) Who is the person (on the right of the picture) sitting behind the boy?

_____ **1**

(*c*) Give **two** reasons why you think this person is holding a long stick.

Reason 1 _____

_____

Reason 2 _____

_____ **2**

(*d*) There is evidence in the painting that the boy studies another subject. What is the subject?

_____ **1**

DO NOT WRITE IN THIS MARGIN

Marks	KU	EV

3. Life in 5th century Athens

There were thousands of slaves in ancient Athens.

(*a*) Write down **one** way in which the Athenians got their slaves.

_____ **1**

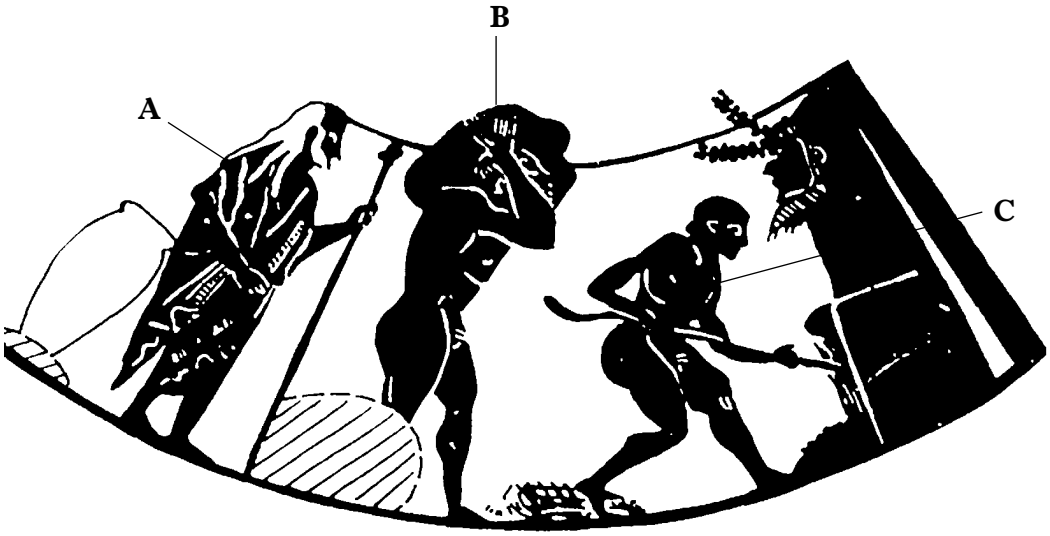

(*b*) The vase-painting below shows a workshop in ancient Athens. There are three people in the painting, marked **A**, **B** and **C**.

(i) Write down in the box below the **letter** for the person who in your opinion is the **master**.

☐

Give a reason for your answer.

Reason _____

_____ **1**

(ii) Write down in the box below the **letter** for the person who in your opinion is a **slave**.

☐

Give a reason for your answer.

Reason _____

_____ **1**

DO NOT WRITE IN THIS MARGIN

4.

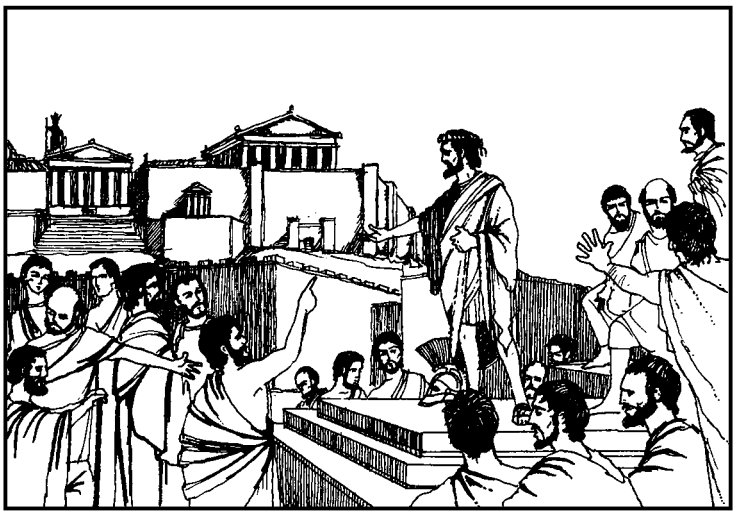

Life in 5th century Athens

Marks | KU | EV

The picture below is a drawing of a meeting of the Assembly in Athens.

(*a*) Write down **two** groups of people who were **not** allowed to take part in the meetings of the Assembly.

_____

_____ **2**

(*b*) In what way did people at these meetings vote?

_____ **1**

(*c*) Do you think the way we make decisions in Britain today is better?

Tick **one** of the boxes below.

YES	
NO	

Give a reason for your answer.

Reason _____

_____ **1**

DO NOT WRITE IN THIS MARGIN

Marks	KU	EV

4.

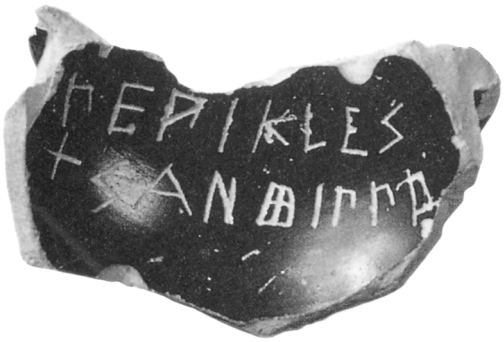

(continued)

Below is a photograph of an ostrakon, a piece of broken pottery.

(*d*) In what way did Athenians use this piece of pottery?

_____

_____ **1**

(*e*) Archaeologists are very pleased to have found a large number of these pieces of pottery.

Why do you think they are so pleased with this discovery? Give **two** reasons for your answer.

Reason 1 _____

_____

Reason 2 _____

_____ **2**

[Turn over

DO NOT WRITE IN THIS MARGIN

Marks | KU | EV

5. Homer—Odyssey, Books 9, 10 and 12

(*a*) The Lotus-eaters showed kindness to Odysseus' men.

Do you agree with this statement?

Tick **one** of the boxes below.

YES	
NO	

Give a reason for your answer.

Reason _____

_____ **1**

(*b*) Do you think **you** would have eaten the fruit of the lotus plant if you had been there?

Tick **one** of the boxes below.

YES	
NO	

Give a reason for your answer.

Reason _____

_____ **1**

(*c*) Write down **two** things Odysseus did to rescue his men from the Lotus-eaters.

1 _____

_____

2 _____

_____ **2**

DO NOT WRITE IN THIS MARGIN

Marks | KU | EV

5. (continued)

(*d*) If **you** had been one of Odysseus' men, would you have felt **grateful** or **angry** because he had rescued you?

Tick **one** of the boxes below.

grateful	
angry	

Give a reason for your answer.

Reason _____

_____ **1**

6. Homer—Odyssey, Books 9, 10 and 12

(*a*) Write down any **two** things Aeolus did which showed kindness to Odysseus and his men.

1 _____

2 _____ **2**

(*b*) Aeolus was **not always** kind to Odysseus and his men.

Write down anything which Aeolus **did** or **said** which shows that he was **not** kind.

_____

_____ **1**

[Turn over

DO NOT WRITE IN THIS MARGIN

Marks | KU | EV

7. Homer—Odyssey, Books 9, 10 and 12

While the Laestrygonians were killing his men, Odysseus sailed away.

Do you think this was the **right** thing for him to do?

Tick **one** of the boxes below.

YES	
NO	

Give **two** reasons for your answer.

Reason 1 _____

_____

Reason 2 _____

_____ **2**

8. Homer—Odyssey, Books 9, 10 and 12

(*a*) What did Circe do to Odysseus' men?

_____

_____ **1**

(*b*) Why do you think she did this?

Give **two** reasons for your answer.

Reason 1 _____

_____

Reason 2 _____

_____ **2**

(*c*) Write down **one** thing Odysseus did to rescue his men.

_____

_____ **1**

DO NOT WRITE IN THIS MARGIN

Marks	KU	EV

9. Homer—Odyssey, Books 9, 10 and 12

(*a*) What usually happened to men who listened to the Sirens?

_____

_____ **1**

(*b*) Why was Odysseus able to listen safely to the Sirens?
Give **two** reasons for your answer.

Reason 1 _____

_____

Reason 2 _____

_____ **2**

10. Homer—Odyssey, Books 9, 10 and 12

(*a*) Odysseus next had to face Scylla and Charybdis.
What do you think was the **most** frightening thing about each?
I think the **most** frightening thing about Scylla was

_____

_____

and the **most** frightening thing about Charybdis was

_____

_____ **2**

(*b*) Odysseus was brave when facing Scylla and Charybdis.
Do you agree?
Tick **one** box.

YES	
NO	

Give a reason for your answer.

Reason _____

_____ **1**

DO NOT WRITE IN THIS MARGIN

Marks	KU	EV

11.

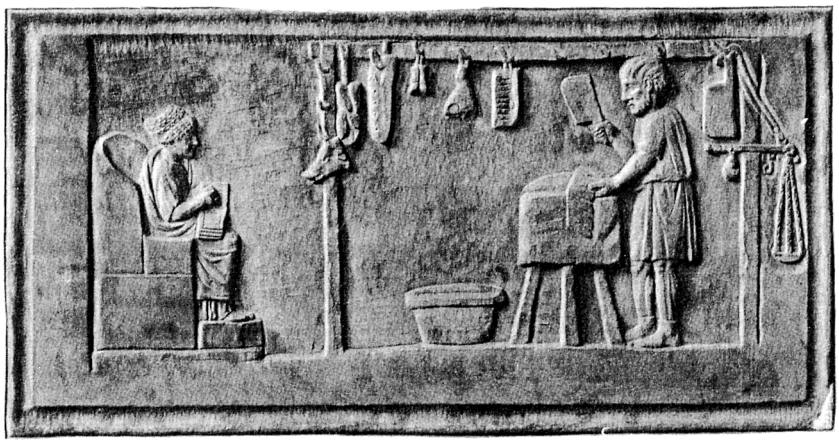

Pompeii—79 AD

Shopping was a part of everyday life in Pompeii.

The picture below shows a shop in Pompeii.

(*a*) What kind of shop is shown in the picture above?

_____ **1**

(*b*) Imagine visiting this shop. Write down **two** things you would find unusual.

1 _____

2 _____ **2**

(*c*) Give **two** other examples of **shops in Pompeii**.

Example 1 _____

Example 2 _____ **2**

(*d*) Would you have enjoyed shopping in Pompeii then?

YES	
NO	

Give **two** reasons for your answer.

Reason 1 _____

_____

Reason 2 _____

_____ **2**

DO NOT WRITE IN THIS MARGIN

Marks | KU | EV

12.

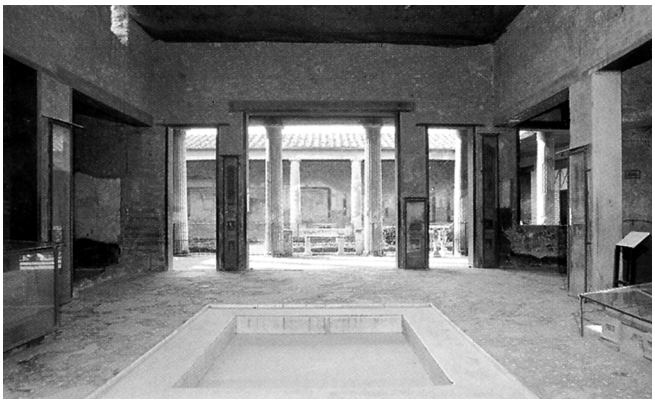

Pompeii—79 AD

The picture below shows the main room in a house.

(*a*) What do you think is the most unusual part of this room?

_____

_____ **1**

(*b*) Describe **two** other parts of this room.

1 _____

_____

2 _____

_____ **2**

(*c*) In what way did the owners use this room?

_____

_____ **1**

[Turn over

DO NOT WRITE IN THIS MARGIN

Marks	KU	EV

13. Pompeii—79 AD

(*a*) What could you do at the public baths in Pompeii, as well as washing yourself?

Give **two** examples.

Example 1 _____

_____

Example 2 _____

_____ **2**

(*b*) Going to the baths was very popular then.

Why do you think it was popular?

Give **two** reasons for your answer.

Reason 1 _____

_____

Reason 2 _____

_____ **2**

(*c*) What do you think would be the same sort of place today?

Give a reason for your answer.

_____

_____ **1**

DO NOT WRITE IN THIS MARGIN

Marks	KU	EV

14.

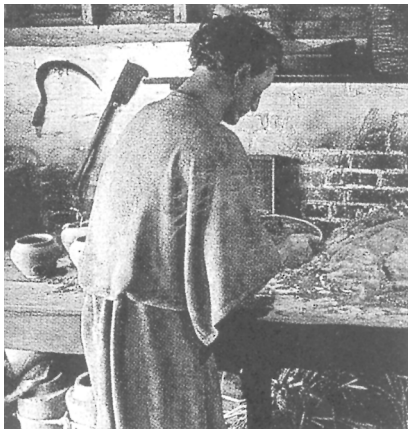

Pompeii—79 AD

The picture below shows a slave.

Many people owned slaves in Pompeii.

(*a*) Give **two** examples of the kinds of work slaves did in Pompeii.

Example 1 _____

_____

Example 2 _____

_____ **2**

(*b*) Would you have liked to own a slave in Pompeii?
Tick **one** box.

YES	
NO	

Give **two** reasons for your answer.

Reason 1 _____

_____

Reason 2 _____

_____ **2**

[*END OF QUESTION PAPER*]

FOR OFFICIAL USE

	KU	EV
Athens		
Homer		
Pompeii		
Total		

ACKNOWLEDGEMENTS

Question 1 – Nurse and baby statue is taken from Page 26 of *Readers Digest Journeys into the Past: Life in Ancient Greece* by Sophia Sackville-West ISBN 0 276 42129 9. Published by Readers Digest. Reproduced by permission of akg-images, London. Permission sought from Cyprus Museum of Natural History, Nicosia.

Question 2 – Vase painting is taken from Page 105 of *Discovering the Greeks* by Corsar, MacKinnon, Reid, Rooney and Smith ISBN 0 7131 0033 8. Published by Edward Arnold. Reproduced by permission of Bildarchiv Preuβischer, Kulturbesitz, Berlin.

Question 3 – Vase painting is taken from Page 25 of *Work in Ancient Greece and Rome* by David Taylor ISBN 0 04 930005 9. Published by George Allen & Unwin. Reproduced by kind permission of Taylor Francis Group.

Question 4 – Illustration by Philip M L Page is taken from Page 44 of *Discovering the Greeks* by Corsar, MacKinnon, Reid, Rooney and Smith ISBN 0 7131 0033 8. Published by Edward Arnold. Reproduced by kind permission of Philip M L Page.

Question 4(*d*) – Picture of ostrakon is taken from page 93 of *Readers Digest Journeys into the Past: Life in Ancient Greek* by Sophia Sackville-West ISBN 0 276 42129 9. Published by Readers Digest. Reproduced by permission of Ancient Agora Museum, Hellenic Ministry of Culture – Archaeological Receipts Fund. Permission sought from Hellenic Republic Ministry of Culture, Athens.

Question 11 – Carving of a butcher's shop is taken from Page 14 of *The Roman House* by Peter Hodge ISBN 0 582 20300 7. Published by Longman. Reproduced by kind permission of Skulpturensammlung, Staatliche Kunstammlungen Dresden.

Question 12 – Photograph is taken from page 130 of *Pompeii* by Salvatore Nappo. Published by Weidenfield and Nicolson. Publisher unable to trace copyright holder.

Question 14 – Picture of a slave working in the potting shed (A reconstruction at Fishbourne) is taken from *Cambridge Latin Course Book* II ISBN 0 521 64468 2. Published by Cambridge University Press. Reproduced by permission of Fishbourne Roman Palace.