Cambridge International Examinations
Cambridge Ordinary Level

COMBINED SCIENCE **5129/12**

Paper 1 Multiple Choice **October/November 2014**

1 hour

Additional Materials: Multiple Choice Answer Sheet
Soft clean eraser
Soft pencil (type B or HB is recommended)

READ THESE INSTRUCTIONS FIRST

Write in soft pencil.
Do not use staples, paper clips, glue or correction fluid.
Write your name, Centre number and candidate number on the Answer Sheet in the spaces provided unless this has been done for you.
DO **NOT** WRITE IN ANY BARCODES.

There are **forty** questions on this paper. Answer **all** questions. For each question there are four possible answers **A**, **B**, **C** and **D**.
Choose the **one** you consider correct and record your choice in **soft pencil** on the separate Answer Sheet.

Read the instructions on the Answer Sheet very carefully.

Each correct answer will score one mark. A mark will not be deducted for a wrong answer.
Any rough working should be done in this booklet.
A copy of the Periodic Table is printed on page 16.
Electronic calculators may be used.

This document consists of **14** printed pages and **2** blank pages.

© UCLES 2014

1 Red blood cells have a relatively large surface area.

How does this help the red blood cell carry out its function?

A It can absorb oxygen more quickly.

B It can carry more oxygen.

C It can maintain a concentration gradient.

D It can pass through small blood vessels.

2 Some animal cells are placed in a concentrated sugar solution.

What happens to the cells?

A They lose sugar and shrivel up.

B They lose water and shrivel up.

C They take in sugar and burst.

D They take in water and burst.

3 Three test-tubes contain equal amounts of a liquid food. The pH of the liquid food in each tube is different.

Equal quantities of the same enzyme are added to each tube.

The fastest digestion of the liquid food occurs in the test-tube at pH 2.

Which part of the alimentary canal was the enzyme extracted from?

A large intestine

B mouth

C small intestine

D stomach

© UCLES 2014

4

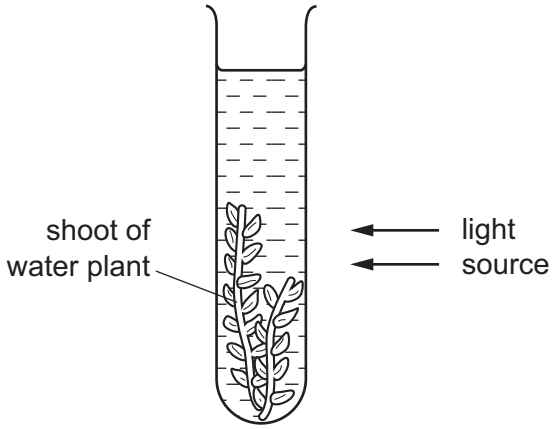

The diagram shows an investigation into the effect of light intensity on the rate of photosynthesis. The rate is measured by counting the number of bubbles released per minute.

The experiment is repeated using different light intensities.

Which graph shows the result of the investigation?

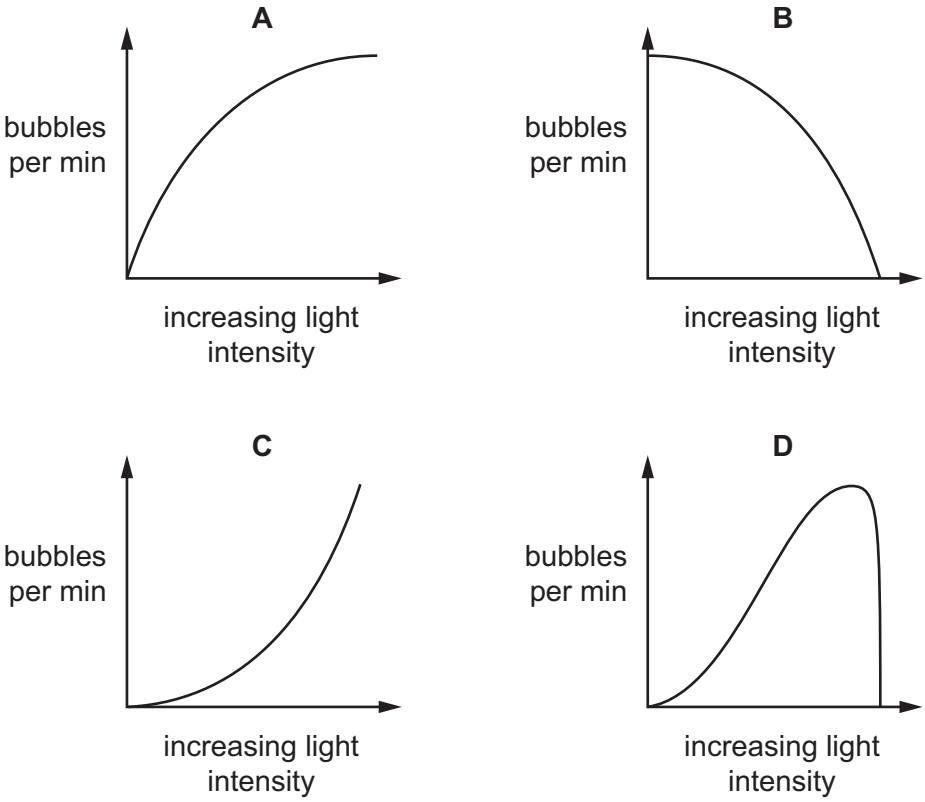

5 Nitrogen-containing ions are found in fertilisers.

How do plants use these ions?

A enzyme synthesis

B photosynthesis

C respiration

D transpiration

6 Blood donated in a hospital sometimes has the fibrinogen removed from it.

What is the effect of removing fibrinogen from the blood?

A The blood would carry less oxygen.

B The blood would not be rejected by a recipient.

C The blood would not clot.

D The blood would not produce antibodies.

7 What are the products of anaerobic respiration in muscle cells?

A carbon dioxide and a large amount of energy

B carbon dioxide and a small amount of energy

C lactic acid and a large amount of energy

D lactic acid and a small amount of energy

8

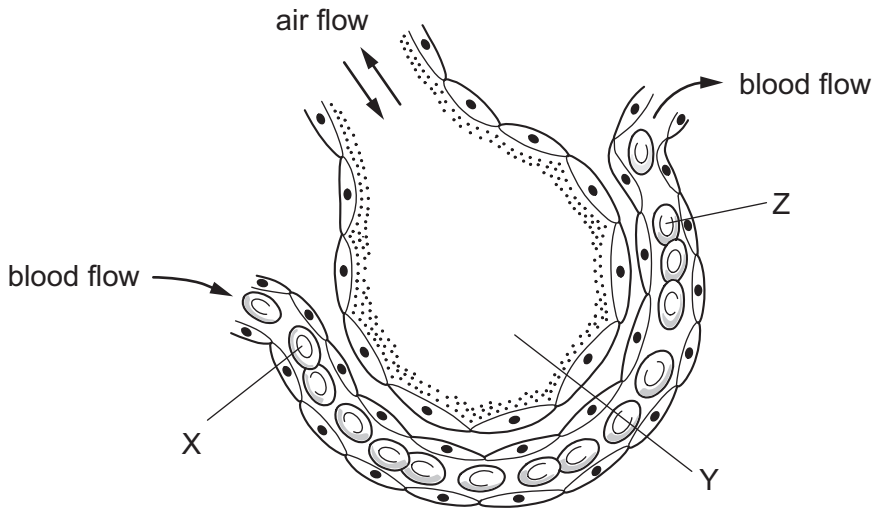

The diagram shows a section through an alveolus and a blood capillary.

Which row describes the oxygen concentrations at X, Y and Z?

	X	Y	Z
A	high	low	high
B	high	low	low
C	low	high	high
D	low	high	low

9 What is the excretory product in blood that is removed by the lungs?

A carbon dioxide

B glucose

C lactic acid

D urea

10 Which processes take place in the eye when a person moves into dim light?

	size of pupil	circular muscles of iris	radial muscles of iris
A	enlarges	contract	relax
B	enlarges	relax	contract
C	reduces	contract	relax
D	reduces	relax	contract

11 When a car driver has been drinking alcohol there is more chance of an accident.

This is because the alcohol

A affects the driver's liver.

B increases reaction time.

C is addictive.

D is a stimulant.

12 Which human action is harmful to the ecosystem?

A creating new habitats for organisms

B cutting down more trees

C increasing the number of nature reserves

D slowing down the rate of human population growth

13

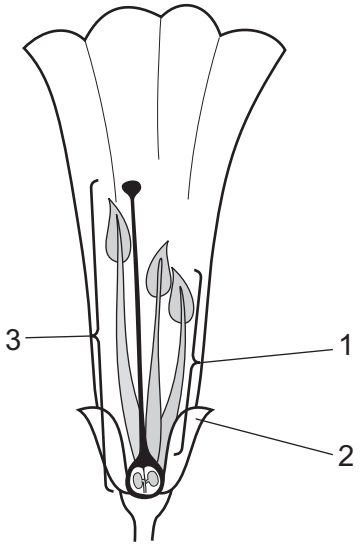

The diagram shows the structure of an insect-pollinated flower.

What are the numbered parts?

	1	2	3
A	carpel	sepal	stamen
B	carpel	stamen	sepal
C	stamen	carpel	sepal
D	stamen	sepal	carpel

14 A student investigates a food colouring using chromatography.

Which diagram shows the correct arrangement of apparatus at the beginning of the experiment?

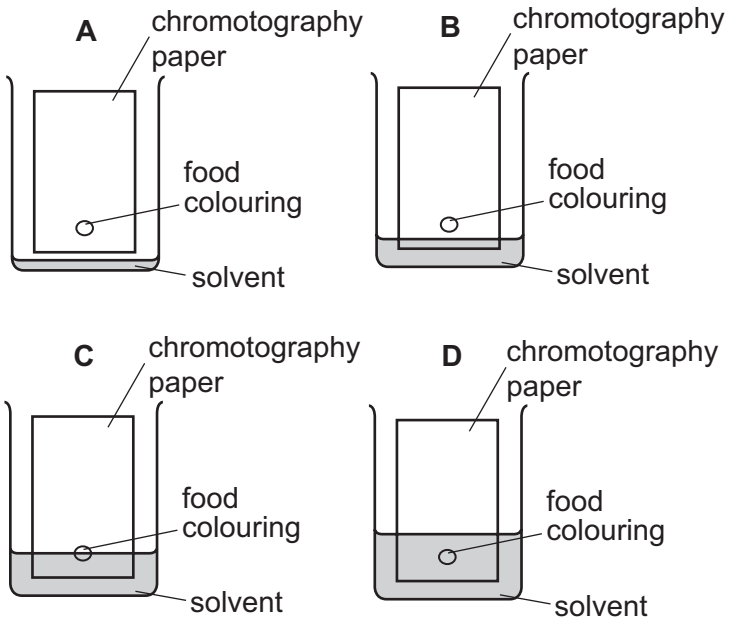

15 Details of two atoms are shown.

$^{40}_{18}Q$ $^{40}_{19}R$

Which statement is correct?

A Q and R are in the same group of the Periodic Table.

B Q and R are in the same period of the Periodic Table.

C Q and R have the same number of neutrons.

D Q and R have the same number of nucleons in the nucleus.

16 Which atom forms an ion with a charge of 2+?

	proton (atomic) number
A	6
B	8
C	12
D	16

17 The table shows the electronic structure of four elements.

element	electronic structure
W	2,6
X	2,8
Y	2,8,1
Z	2,8,7

Which pair of atoms form a covalent molecule?

A two atoms of W

B two atoms of X

C an atom of W and an atom of X

D an atom of Y and an atom of Z

18 Magnesium reacts with steam to produce hydrogen and a white solid, magnesium oxide.

What is the correct balanced equation for this reaction?

A $Mg(s) + H_2O(l) \rightarrow MgO(s) + H_2(g)$

B $Mg(s) + H_2O(g) \rightarrow MgO(s) + H_2(g)$

C $Mg(s) + 2H_2O(g) \rightarrow MgO_2(s) + 2H_2(g)$

D $Mg(s) + 2H_2O(g) \rightarrow MgO_2(s) + 4H(g)$

19 A beaker contains dilute hydrochloric acid of pH 2.

Which statement is **not** correct?

A If alkali is added the pH will increase.

B If sodium carbonate is added, carbon dioxide is given off.

C If some of the solution is removed, the pH of the remaining solution will still be 2.

D If Universal Indicator is added, the solution goes yellow.

20

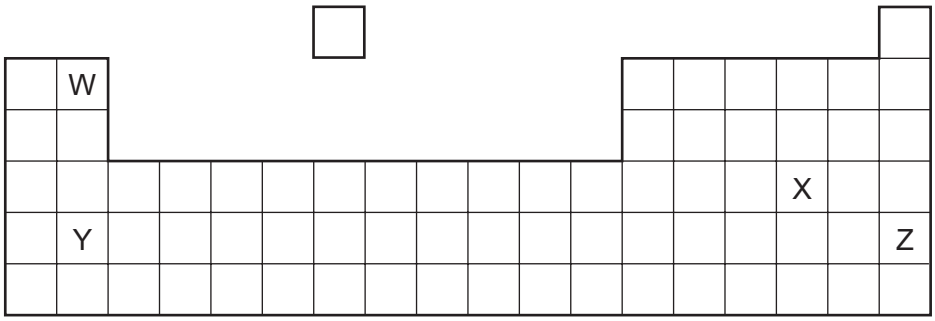

Part of the Periodic Table is shown.
The letters in the table are not the usual symbols of the elements.

Which statement is correct?

A W is a metal and X is a non-metal

B X has more electrons than Y

C Y and Z are both non-metals

D Z has fewer electron shells than W

21 Which diagram represents the structure of an alloy?

A

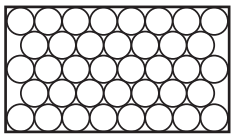

B

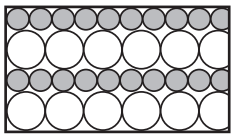

C

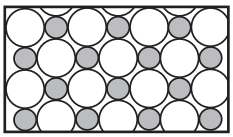

D

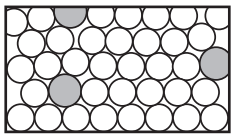

22 The following statements show properties of three metals, W, X and Y.

Water is formed when hydrogen gas is passed over the heated oxide of metal W.

Metal X does not react with water but reacts with steam to produce hydrogen gas.

Metal Y reacts with cold water to produce hydrogen gas.

What is the order of reactivity of the elements?

	most reactive	→		least reactive
A	hydrogen	Y	W	X
B	W	hydrogen	X	Y
C	X	W	Y	hydrogen
D	Y	X	hydrogen	W

23 Which two gases are both pollutants of the atmosphere?

A carbon monoxide and oxygen

B carbon monoxide and sulfur dioxide

C nitrogen and oxygen

D nitrogen and sulfur dioxide

24 Which gases are used to make ammonia in the Haber process?

A nitrogen and hydrogen

B nitrogen and methane

C nitrogen and water vapour

D nitrogen oxide and hydrogen

25 Alkanes have the general formula C_nH_{2n+2}

What is the formula of hexane, an alkane containing six carbon atoms?

A C_6H_{10} **B** C_6H_{12} **C** C_6H_{14} **D** C_6H_{16}

26 Which statement about alkenes is **not** correct?

A They are saturated hydrocarbons.

B They burn to form carbon dioxide and water.

C They can be used to form polymers, e.g. polythene from ethene.

D They have structures containing a C = C bond.

27 Ethanol is a fuel.

What are the products when ethanol burns in a plentiful supply of oxygen?

A carbon, hydrogen and water

B carbon dioxide and water

C carbon monoxide and hydrogen

D carbon monoxide and water

28

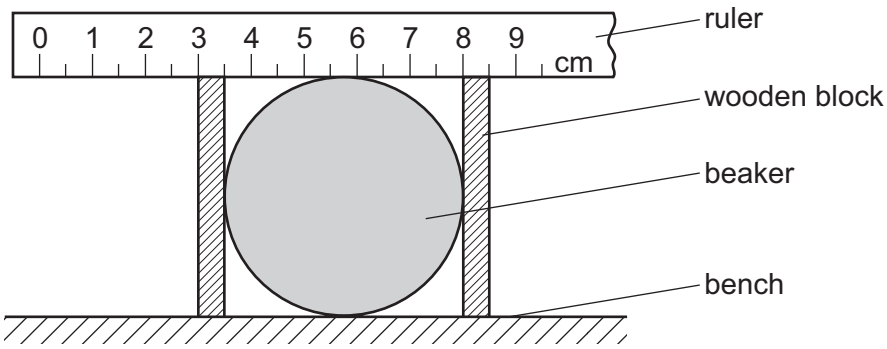

The diagram shows a method of measuring the diameter of a beaker.

What is the diameter of the beaker?

A 4.5 cm **B** 5.0 cm **C** 5.5 cm **D** 8.0 cm

29 A force is exerted on an object so that it accelerates.

Which change would double the size of the acceleration?

A doubling the force and halving the mass of the object

B doubling the force only

C doubling the mass of the object and halving the force

D doubling the mass only

30 When an object is taken from the Earth to the Moon, what changes occur in mass and weight?

	mass	weight
A	decrease	decrease
B	decrease	increase
C	no change	no change
D	no change	decrease

31 Which type of energy is converted to thermal energy when **atoms** combine?

A chemical

B kinetic

C nuclear

D solar

32 Four kettles have different power ratings.

The energy converted and the time taken for the conversion for each kettle is shown in the table.

Which kettle has the highest power rating?

	energy converted	time taken
A	1000 J	2 s
B	3000 J	2 s
C	4000 J	5 s
D	6000 J	5 s

33

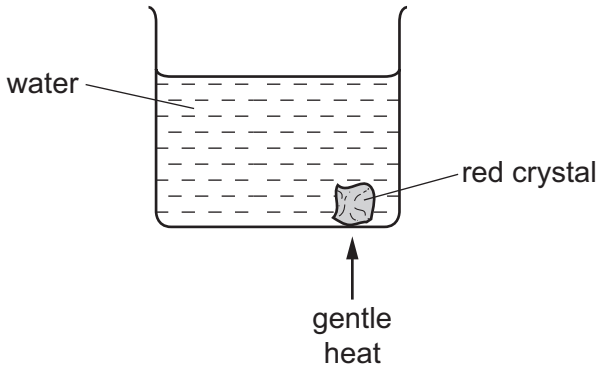

A beaker of water contains a red crystal which is slowly dissolving.

Gentle heat is applied below the crystal.

The red colour rises.

What is the name of this process?

A conduction

B convection

C evaporation

D radiation

34 The uniform increase in the volume of a liquid with temperature is used to measure temperature.

At 20.0 °C the volume of a liquid is 40 mm^3.

At 60.0 °C the volume of the same liquid is 44 mm^3.

Which temperature is indicated by a volume of 46 mm^3 of this liquid?

A 62.7 °C **B** 80.0 °C **C** 82.7 °C **D** 90.0 °C

35 Twelve complete water waves pass a point in 4.0 s. The wavelength of the waves is 2.0 cm.

What is the speed of the waves?

A 0.67 cm / s **B** 1.5 cm / s **C** 6.0 cm / s **D** 8.0 cm / s

36 Which pair of statements correctly compares X-rays and radio waves?

A One is longitudinal and the other is transverse; they have the same speed in a vacuum.

B One is longitudinal and the other is transverse; they have the same wavelengths and frequencies in a vacuum.

C They are both longitudinal; they have the same wavelengths and frequencies in a vacuum.

D They are both transverse; they have the same speed in a vacuum.

37

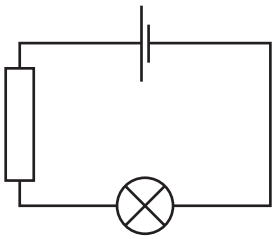

In the circuit shown, 2.0 C move through the lamp in a time of 6.0 s.

What is the current in the circuit?

A 12 A **B** 4.0 A **C** 3.0 A **D** 0.33 A

38

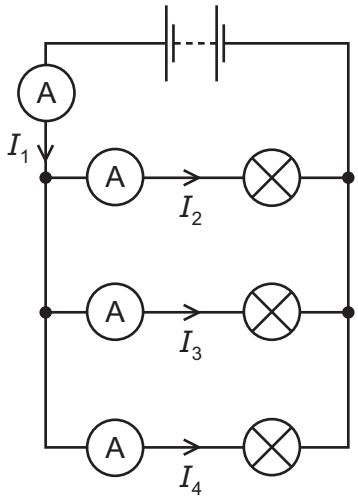

A student sets up the circuit shown.

The currents measured by the ammeters are shown.

Which equation is correct?

A $I_1 = I_2 + I_3 + I_4$

B $I_1 = I_2 = I_3 = I_4$

C $I_2 + I_3 = I_4 + I_1$

D $I_4 = I_3 + I_2 + I_1$

39 A 750 W microwave oven is used in a house where the mains voltage is 240 V.

Which fuse should be used in the plug?

A 3 A **B** 5 A **C** 10 A **D** 13 A

40 What do all nuclei of carbon contain?

A electrons only

B neutrons only

C electrons and neutrons

D neutrons and protons

BLANK PAGE

BLANK PAGE

DATA SHEET
The Periodic Table of the Elements

Group I	Group II											Group III	Group IV	Group V	Group VI	Group VII	Group 0
							1 **H** Hydrogen 1										4 **He** Helium 2
7 **Li** Lithium 3	9 **Be** Beryllium 4											11 **B** Boron 5	12 **C** Carbon 6	14 **N** Nitrogen 7	16 **O** Oxygen 8	19 **F** Fluorine 9	20 **Ne** Neon 10
23 **Na** Sodium 11	24 **Mg** Magnesium 12											27 **Al** Aluminium 13	28 **Si** Silicon 14	31 **P** Phosphorus 15	32 **S** Sulfur 16	35.5 **Cl** Chlorine 17	40 **Ar** Argon 18
39 **K** Potassium 19	40 **Ca** Calcium 20	45 **Sc** Scandium 21	48 **Ti** Titanium 22	51 **V** Vanadium 23	52 **Cr** Chromium 24	55 **Mn** Manganese 25	56 **Fe** Iron 26	59 **Co** Cobalt 27	59 **Ni** Nickel 28	64 **Cu** Copper 29	65 **Zn** Zinc 30	70 **Ga** Gallium 31	73 **Ge** Germanium 32	75 **As** Arsenic 33	79 **Se** Selenium 34	80 **Br** Bromine 35	84 **Kr** Krypton 36
85 **Rb** Rubidium 37	88 **Sr** Strontium 38	89 **Y** Yttrium 39	91 **Zr** Zirconium 40	93 **Nb** Niobium 41	96 **Mo** Molybdenum 42	**Tc** Technetium 43	101 **Ru** Ruthenium 44	103 **Rh** Rhodium 45	106 **Pd** Palladium 46	108 **Ag** Silver 47	112 **Cd** Cadmium 48	115 **In** Indium 49	119 **Sn** Tin 50	122 **Sb** Antimony 51	128 **Te** Tellurium 52	127 **I** Iodine 53	131 **Xe** Xenon 54
133 **Cs** Caesium 55	137 **Ba** Barium 56	139 **La** Lanthanum 57 *	178 **Hf** Hafnium 72	181 **Ta** Tantalum 73	184 **W** Tungsten 74	186 **Re** Rhenium 75	190 **Os** Osmium 76	192 **Ir** Iridium 77	195 **Pt** Platinum 78	197 **Au** Gold 79	201 **Hg** Mercury 80	204 **Tl** Thallium 81	207 **Pb** Lead 82	209 **Bi** Bismuth 83	**Po** Polonium 84	**At** Astatine 85	**Rn** Radon 86
Fr Francium 87	226 **Ra** Radium 88	227 **Ac** Actinium 89 †															

140 **Ce** Cerium 58	141 **Pr** Praseodymium 59	144 **Nd** Neodymium 60	**Pm** Promethium 61	150 **Sm** Samarium 62	152 **Eu** Europium 63	157 **Gd** Gadolinium 64	159 **Tb** Terbium 65	162 **Dy** Dysprosium 66	165 **Ho** Holmium 67	167 **Er** Erbium 68	169 **Tm** Thulium 69	173 **Yb** Ytterbium 70	175 **Lu** Lutetium 71
232 **Th** Thorium 90	**Pa** Protactinium 91	238 **U** Uranium 92	**Np** Neptunium 93	**Pu** Plutonium 94	**Am** Americium 95	**Cm** Curium 96	**Bk** Berkelium 97	**Cf** Californium 98	**Es** Einsteinium 99	**Fm** Fermium 100	**Md** Mendelevium 101	**No** Nobelium 102	**Lr** Lawrencium 103

*58-71 Lanthanoid series
†90-103 Actinoid series

Key

a	
X	a = relative atomic mass
	X = atomic symbol
b	b = proton (atomic) number

The volume of one mole of any gas is 24 dm^3 at room temperature and pressure (r.t.p.).

Permission to reproduce items where third-party owned material protected by copyright is included has been sought and cleared where possible. Every reasonable effort has been made by the publisher (UCLES) to trace copyright holders, but if any items requiring clearance have unwittingly been included, the publisher will be pleased to make amends at the earliest possible opportunity.

Cambridge International Examinations is part of the Cambridge Assessment Group. Cambridge Assessment is the brand name of University of Cambridge Local Examinations Syndicate (UCLES), which is itself a department of the University of Cambridge.

© UCLES 2014