Cambridge International Examinations
Cambridge Ordinary Level

COMBINED SCIENCE **5129/11**

Paper 1 Multiple Choice **October/November 2014**

1 hour

Additional Materials: Multiple Choice Answer Sheet
Soft clean eraser
Soft pencil (type B or HB is recommended)

READ THESE INSTRUCTIONS FIRST

Write in soft pencil.
Do not use staples, paper clips, glue or correction fluid.
Write your name, Centre number and candidate number on the Answer Sheet in the spaces provided unless this has been done for you.
DO **NOT** WRITE IN ANY BARCODES.

There are **forty** questions on this paper. Answer **all** questions. For each question there are four possible answers **A**, **B**, **C** and **D**.
Choose the **one** you consider correct and record your choice in **soft pencil** on the separate Answer Sheet.

Read the instructions on the Answer Sheet very carefully.

Each correct answer will score one mark. A mark will not be deducted for a wrong answer.
Any rough working should be done in this booklet.
A copy of the Periodic Table is printed on page 16.
Electronic calculators may be used.

This document consists of **15** printed pages and **1** blank page.

© UCLES 2014

1 Cell P and cell Q are animal cells.

Cell P is placed into a concentrated salt solution.

Cell Q is placed into distilled (pure) water.

What is the appearance of the two cells after ten minutes?

	cell P	cell Q
A	burst	burst
B	burst	shrivelled
C	shrivelled	burst
D	shrivelled	shrivelled

2 Every seed contains a food reserve.

What makes this food available to the young plant at germination?

A cellulose

B chlorophyll

C enzymes

D lactic acid

© UCLES 2014

3

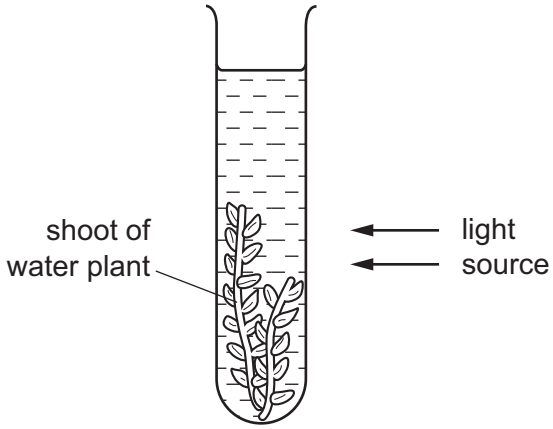

The diagram shows an investigation into the effect of light intensity on the rate of photosynthesis. The rate is measured by counting the number of bubbles released per minute.

The experiment is repeated using different light intensities.

Which graph shows the result of the investigation?

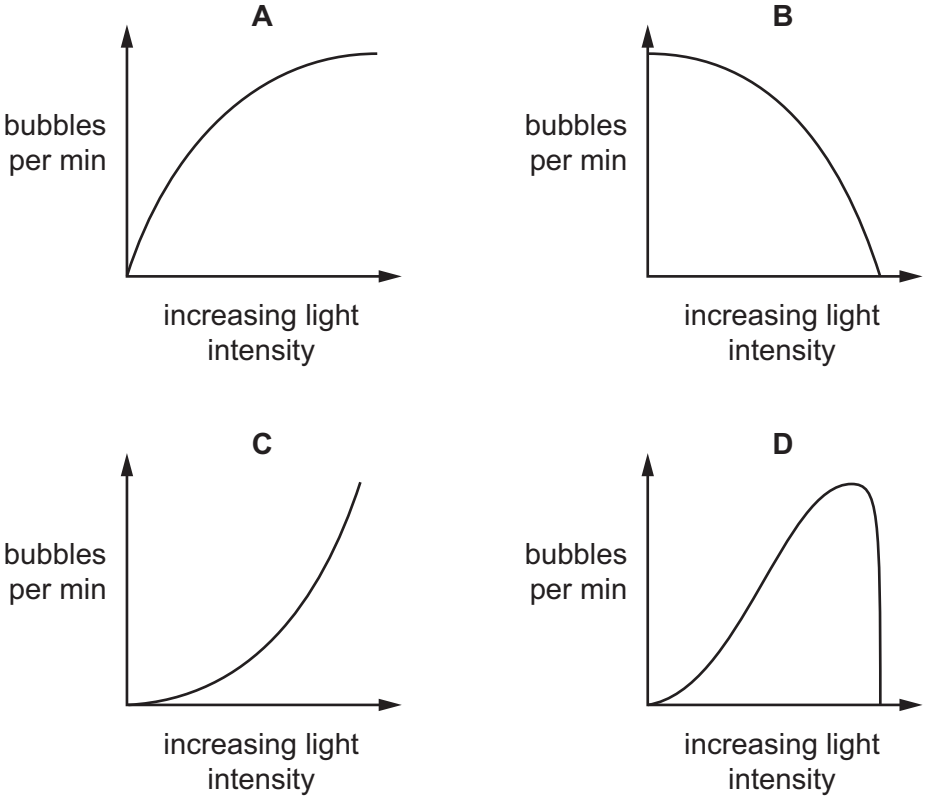

4 Which statement describes the effect of a lack of nitrogen on plants?

A faster root growth and purple leaves

B faster root growth and yellow leaves

C poor plant growth and purple leaves

D poor plant growth and yellow leaves

5 When a child sucks a sweet it may stay in their mouth for some time.

How does this contribute to tooth decay?

A The sugar in the sweet stops bacteria from growing.

B The teeth are damaged by acid being produced in the mouth.

C The teeth are damaged by alkali being produced in the mouth.

D The teeth are damaged by artificial flavourings in the sweet.

6 Which row does **not** correctly link a component of blood and its function?

	component of blood	function
A	plasma	transports urea
B	platelets	blood clotting
C	red blood cells	transport oxygen
D	white blood cells	transport CO_2

7

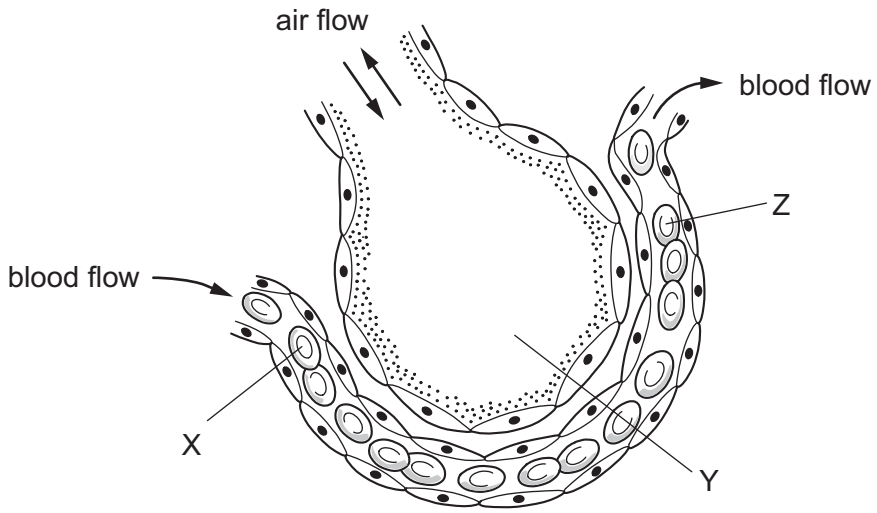

The diagram shows a section through an alveolus and a blood capillary.

Which row describes the oxygen concentrations at X, Y and Z?

	X	Y	Z
A	high	low	high
B	high	low	low
C	low	high	high
D	low	high	low

8 What is the excretory product in blood that is removed by the lungs?

A carbon dioxide

B glucose

C lactic acid

D urea

9 Which processes take place in the eye when a person moves into dim light?

	size of pupil	circular muscles of iris	radial muscles of iris
A	enlarges	contract	relax
B	enlarges	relax	contract
C	reduces	contract	relax
D	reduces	relax	contract

10 What is **not** an effect of excessive alcohol consumption?

A addiction

B depression

C lack of self control

D quicker reaction times

11 What is the main source of energy for food webs?

A chemical reactions

B heat from the centre of the Earth

C heat from the Sun

D light from the Sun

12 Which are results of deforestation in tropical rainforests?

A increased atmospheric carbon dioxide and decreased biodiversity

B increased atmospheric carbon dioxide and increased biodiversity

C increased atmospheric oxygen and decreased biodiversity

D increased atmospheric oxygen and increased biodiversity

© UCLES 2014

13 Which combination of factors is least likely to stop menstruation?

	diet	stress
A	balanced	high
B	balanced	low
C	unbalanced	high
D	unbalanced	low

14

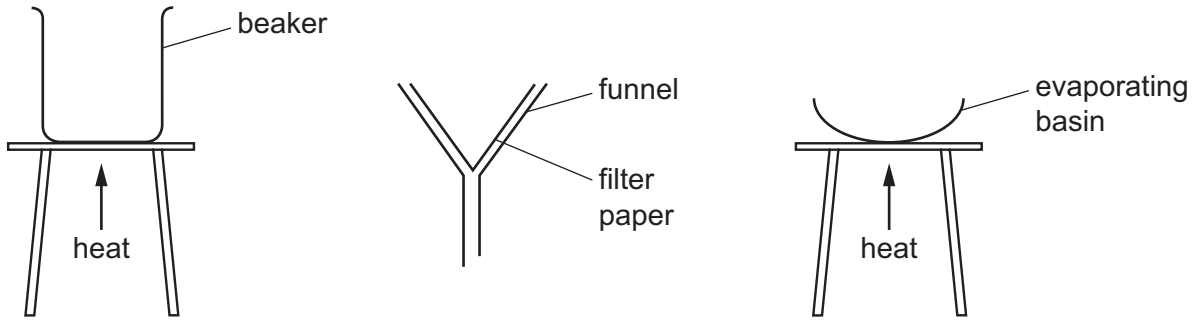

Powdered magnesium carbonate is slowly added to dilute sulfuric acid.

Which pieces of apparatus are needed to continue the experiment to obtain a sample of magnesium sulfate crystals?

1 2 3

A 1 and 3 **B** 1 only **C** 2 and 3 **D** 3 only

15 An atom of sodium is represented by $^{23}_{11}Na$.

What are the numbers of neutrons and protons in this atom?

	number of neutrons	number of protons
A	11	12
B	12	11
C	23	11
D	23	12

16 Which atom forms an ion with a charge of 2+?

	proton (atomic) number
A	6
B	8
C	12
D	16

17 The table shows the electronic structure of four elements.

element	electronic structure
W	2,6
X	2,8
Y	2,8,1
Z	2,8,7

Which pair of atoms form a covalent molecule?

A two atoms of W

B two atoms of X

C an atom of W and an atom of X

D an atom of Y and an atom of Z

18 Which formula has the greatest number of atoms?

A $Ca_3(PO_4)_2$

B $Cu(CH_3COO)_2$

C $Fe_2(SO_4)_3$

D $(NH_4)_2CO_3$

19 An element forms an amphoteric oxide.

Which substances will react with this amphoteric oxide?

	acids	alkalis
A	✓	✓
B	✓	✗
C	✗	✓
D	✗	✗

key

✓ = reacts

✗ = does not react

20 An element X from Period 2 in the Periodic Table is heated in air.

It forms an oxide which dissolves in water.

Universal Indicator added to the solution turns blue.

Which row describes element X?

	metal or non-metal	position in the period
A	metal	on the left side
B	metal	on the right side
C	non-metal	on the left side
D	non-metal	on the right side

21 Which diagram represents the structure of an alloy?

A

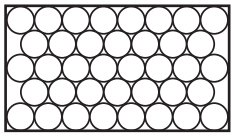

B

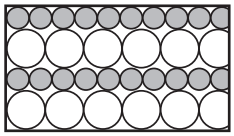

C

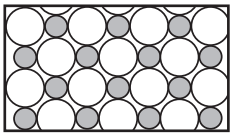

D

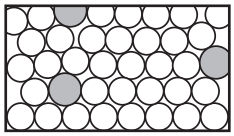

22 Part of the reactivity series of metals is given below.

barium

calcium

magnesium

chromium

iron

copper

palladium

platinum

Which statement is **not** correct?

A Barium will not react with cold water but will react with steam.

B Chromium will react with dilute hydrochloric acid.

C Palladium will not react with cold water or steam.

D Platinum will not react with dilute hydrochloric acid.

23 Which two gases are both pollutants of the atmosphere?

A carbon monoxide and oxygen

B carbon monoxide and sulfur dioxide

C nitrogen and oxygen

D nitrogen and sulfur dioxide

24 Ammonia is made in the Haber process.

Which conditions are used in the Haber process?

	temperature / °C	pressure / atm	catalyst
A	200	450	aluminium oxide
B	200	450	iron
C	450	200	aluminium oxide
D	450	200	iron

25 The diagrams show the structures of four organic molecules.

P

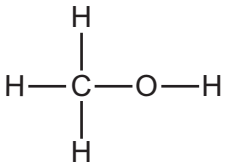

Q

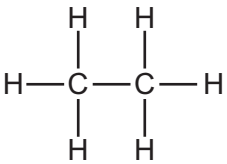

R

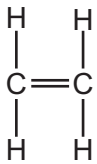

S

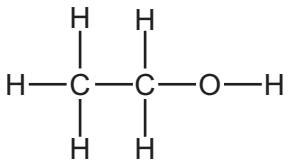

Which two are members of the same homologous series?

A P and R **B** P and S **C** Q and R **D** R and S

26 Which statement about alkenes is **not** correct?

A Alkenes are made by cracking.

B Alkenes are saturated compounds.

C Alkenes contain carbon-carbon double bonds.

D Alkenes turn bromine water colourless.

27 The properties of ethanol make it a very useful substance.

Which statement is **not** correct?

A Ethanol burns to form carbon dioxide and water and is often used as a fuel.

B Ethanol can be formed from sugar and is found in wine.

C Ethanol is a useful solvent because it is able to dissolve many different substances.

D Ethanol is very slippery and so is used as a lubricant.

28

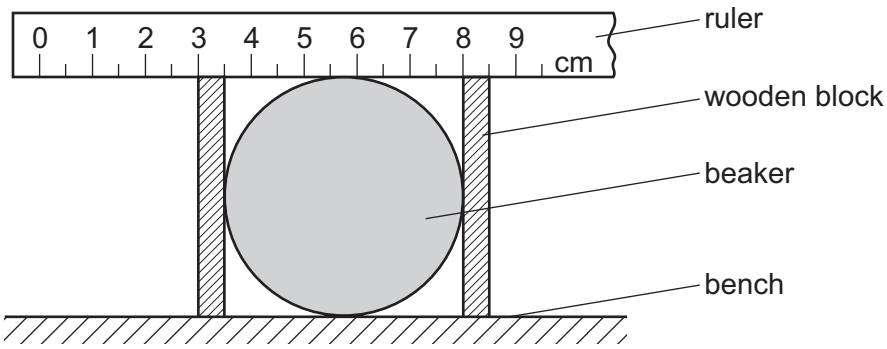

The diagram shows a method of measuring the diameter of a beaker.

What is the diameter of the beaker?

A 4.5 cm **B** 5.0 cm **C** 5.5 cm **D** 8.0 cm

29 The gradient of the line on a graph gives the acceleration of a moving object.

What are the quantities on the horizontal and vertical axes of this graph?

	quantity on horizontal axis	quantity on vertical axis
A	speed	distance
B	speed	time
C	time	distance
D	time	speed

30 An unbalanced force is applied to a moving object.

Which statement does **not** describe the possible motion of the object?

A the object accelerates

B the object's direction alters

C the object's speed decreases

D the object's velocity remains constant

31

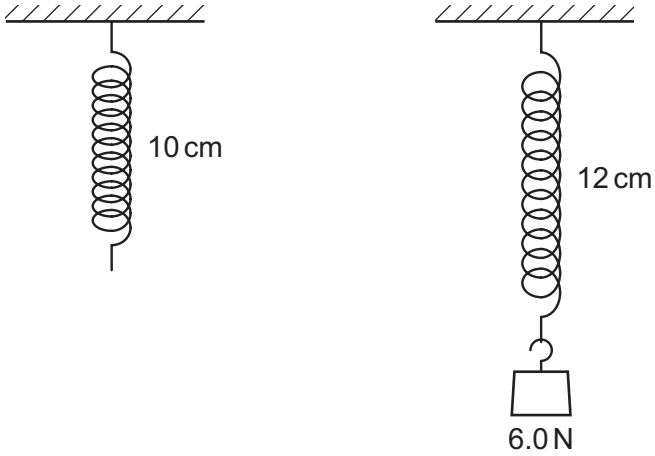

The diagrams show how a spring extends when a weight of 6.0 N is hung on it.

Which weight hanging from the spring causes the length to become 15 cm?

A 7.5 N **B** 15 N **C** 30 N **D** 45 N

32 Which type of energy is converted to thermal energy when **atoms** combine?

A chemical

B kinetic

C nuclear

D solar

33

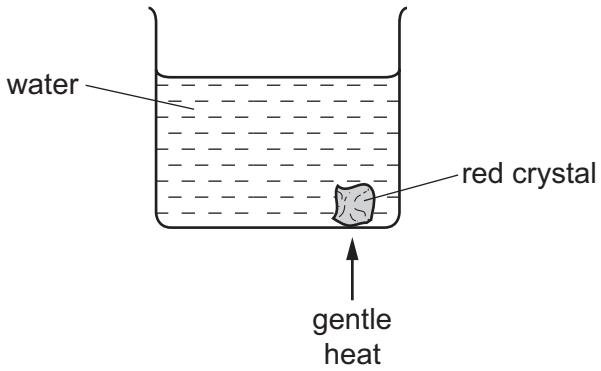

A beaker of water contains a red crystal which is slowly dissolving.

Gentle heat is applied below the crystal.

The red colour rises.

What is the name of this process?

A conduction

B convection

C evaporation

D radiation

34 Which line in the table shows examples of transverse and longitudinal waves?

	transverse	longitudinal
A	gamma-rays	light
B	infra-red	sound
C	radio	water waves
D	sound	X-rays

35

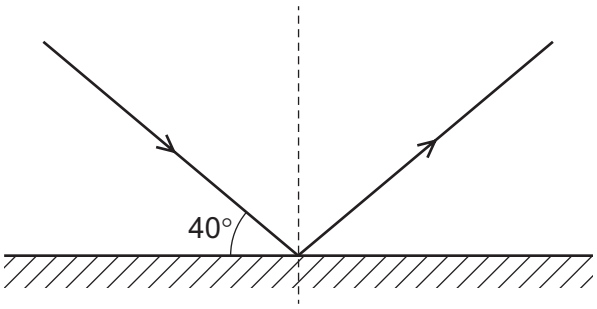

The ray diagram shows light reflecting off a plane mirror.

What is the angle between the incident and reflected rays?

A 40° **B** 50° **C** 80° **D** 100°

36

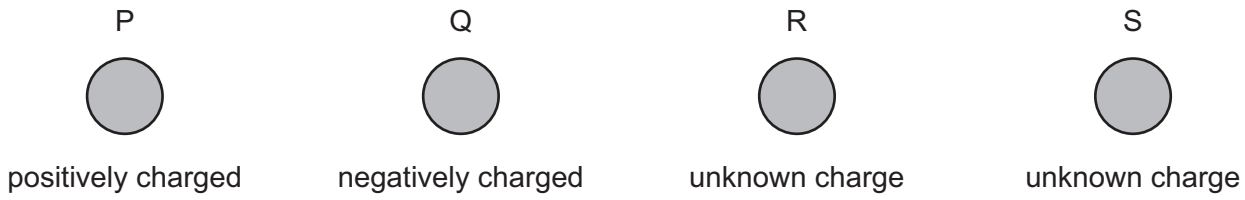

The diagram shows four charged objects, P, Q, R and S.

It is found that P attracts R but repels S.

Which statement is correct?

A Q attracts R.

B Q repels S.

C R attracts S.

D R repels S.

37

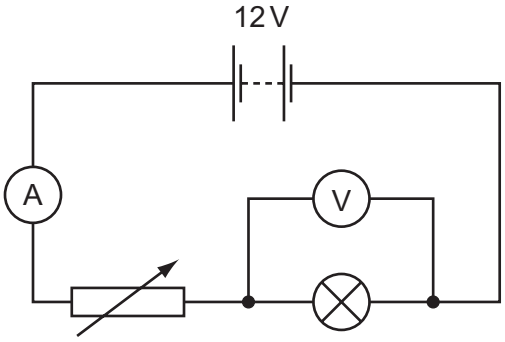

The circuit shown is used to determine the resistance of a lamp for two different brightness settings.

When the lamp brightness is low, the voltmeter reading is 2 V and the ammeter reading is 2 A.

When the lamp brightness is normal, the readings are 12 V and 4 A.

What was the increase in filament resistance?

A 1 Ω **B** 2 Ω **C** 3 Ω **D** 4 Ω

38 A 750 W microwave oven is used in a house where the mains voltage is 240 V.

Which fuse should be used in the plug?

A 3 A **B** 5 A **C** 10 A **D** 13 A

39

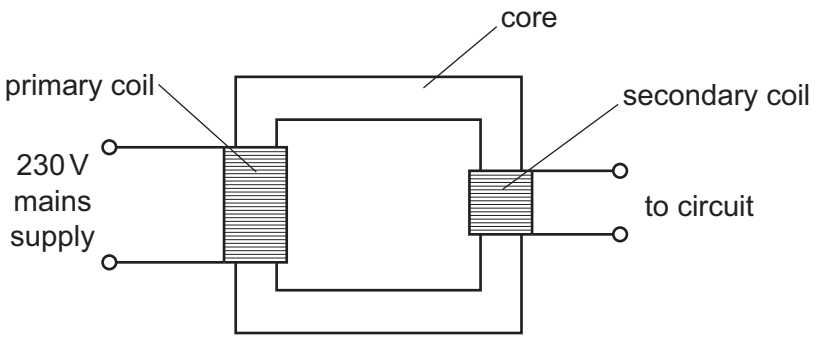

The diagram shows a transformer.

There is a current in the primary coil and another current in the secondary coil.

Why is there a current in the secondary coil?

A because electricity is conducted through the core

B because the current in the primary coil does not change

C because there are more turns on the primary coil than on the secondary coil

D because there is a changing magnetic field in the core

40 The count rate produced by a source containing a radioactive nuclide falls from 1200 to 75 in 3 minutes.

What is the half-life of the radioactive nuclide?

A 0.75 minutes

B 1.0 minutes

C 3.0 minutes

D 12.0 minutes

© UCLES 2014

BLANK PAGE

DATA SHEET
The Periodic Table of the Elements

Group I	Group II											Group III	Group IV	Group V	Group VI	Group VII	Group 0
							1 **H** Hydrogen 1										4 **He** Helium 2
7 **Li** Lithium 3	9 **Be** Beryllium 4											11 **B** Boron 5	12 **C** Carbon 6	14 **N** Nitrogen 7	16 **O** Oxygen 8	19 **F** Fluorine 9	20 **Ne** Neon 10
23 **Na** Sodium 11	24 **Mg** Magnesium 12											27 **Al** Aluminium 13	28 **Si** Silicon 14	31 **P** Phosphorus 15	32 **S** Sulfur 16	35.5 **Cl** Chlorine 17	40 **Ar** Argon 18
39 **K** Potassium 19	40 **Ca** Calcium 20	45 **Sc** Scandium 21	48 **Ti** Titanium 22	51 **V** Vanadium 23	52 **Cr** Chromium 24	55 **Mn** Manganese 25	56 **Fe** Iron 26	59 **Co** Cobalt 27	59 **Ni** Nickel 28	64 **Cu** Copper 29	65 **Zn** Zinc 30	70 **Ga** Gallium 31	73 **Ge** Germanium 32	75 **As** Arsenic 33	79 **Se** Selenium 34	80 **Br** Bromine 35	84 **Kr** Krypton 36
85 **Rb** Rubidium 37	88 **Sr** Strontium 38	89 **Y** Yttrium 39	91 **Zr** Zirconium 40	93 **Nb** Niobium 41	96 **Mo** Molybdenum 42	**Tc** Technetium 43	101 **Ru** Ruthenium 44	103 **Rh** Rhodium 45	106 **Pd** Palladium 46	108 **Ag** Silver 47	112 **Cd** Cadmium 48	115 **In** Indium 49	119 **Sn** Tin 50	122 **Sb** Antimony 51	128 **Te** Tellurium 52	127 **I** Iodine 53	131 **Xe** Xenon 54
133 **Cs** Caesium 55	137 **Ba** Barium 56	139 **La** Lanthanum 57 *	178 **Hf** Hafnium 72	181 **Ta** Tantalum 73	184 **W** Tungsten 74	186 **Re** Rhenium 75	190 **Os** Osmium 76	192 **Ir** Iridium 77	195 **Pt** Platinum 78	197 **Au** Gold 79	201 **Hg** Mercury 80	204 **Tl** Thallium 81	207 **Pb** Lead 82	209 **Bi** Bismuth 83	**Po** Polonium 84	**At** Astatine 85	**Rn** Radon 86
Fr Francium 87	226 **Ra** Radium 88	227 **Ac** Actinium 89 †															

140 **Ce** Cerium 58	141 **Pr** Praseodymium 59	144 **Nd** Neodymium 60	**Pm** Promethium 61	150 **Sm** Samarium 62	152 **Eu** Europium 63	157 **Gd** Gadolinium 64	159 **Tb** Terbium 65	162 **Dy** Dysprosium 66	165 **Ho** Holmium 67	167 **Er** Erbium 68	169 **Tm** Thulium 69	173 **Yb** Ytterbium 70	175 **Lu** Lutetium 71
232 **Th** Thorium 90	**Pa** Protactinium 91	238 **U** Uranium 92	**Np** Neptunium 93	**Pu** Plutonium 94	**Am** Americium 95	**Cm** Curium 96	**Bk** Berkelium 97	**Cf** Californium 98	**Es** Einsteinium 99	**Fm** Fermium 100	**Md** Mendelevium 101	**No** Nobelium 102	**Lr** Lawrencium 103

*58-71 Lanthanoid series
†90-103 Actinoid series

Key

a	
X	a = relative atomic mass
	X = atomic symbol
b	b = proton (atomic) number

The volume of one mole of any gas is 24 dm^3 at room temperature and pressure (r.t.p.).

Permission to reproduce items where third-party owned material protected by copyright is included has been sought and cleared where possible. Every reasonable effort has been made by the publisher (UCLES) to trace copyright holders, but if any items requiring clearance have unwittingly been included, the publisher will be pleased to make amends at the earliest possible opportunity.

Cambridge International Examinations is part of the Cambridge Assessment Group. Cambridge Assessment is the brand name of University of Cambridge Local Examinations Syndicate (UCLES), which is itself a department of the University of Cambridge.

© UCLES 2014