UNIVERSITY OF CAMBRIDGE INTERNATIONAL EXAMINATIONS
General Certificate of Education Ordinary Level

COMBINED SCIENCE **5129/01**

Paper 1 Multiple Choice **May/June 2011**

1 hour

Additional Materials: Multiple Choice Answer Sheet
Soft clean eraser
Soft pencil (type B or HB is recommended)

READ THESE INSTRUCTIONS FIRST

Write in soft pencil.
Do not use staples, paper clips, highlighters, glue or correction fluid.
Write your name, Centre number and candidate number on the Answer Sheet in the spaces provided unless this has been done for you.

There are **forty** questions on this paper. Answer **all** questions. For each question there are four possible answers **A**, **B**, **C** and **D**.
Choose the **one** you consider correct and record your choice in **soft pencil** on the separate Answer Sheet.

Read the instructions on the Answer Sheet very carefully.

Each correct answer will score one mark. A mark will not be deducted for a wrong answer.
Any rough working should be done in this booklet.
A copy of the Periodic Table is printed on page 16.

This document consists of **15** printed pages and **1** blank page.

IB11 06_5129_01/2RP
© UCLES 2011

UNIVERSITY of CAMBRIDGE International Examinations

1 A plumber needs to measure the internal diameter of a water tap as accurately as possible.

Which instrument should be used?

A measuring tape

B metre rule

C micrometer

D vernier calipers

2

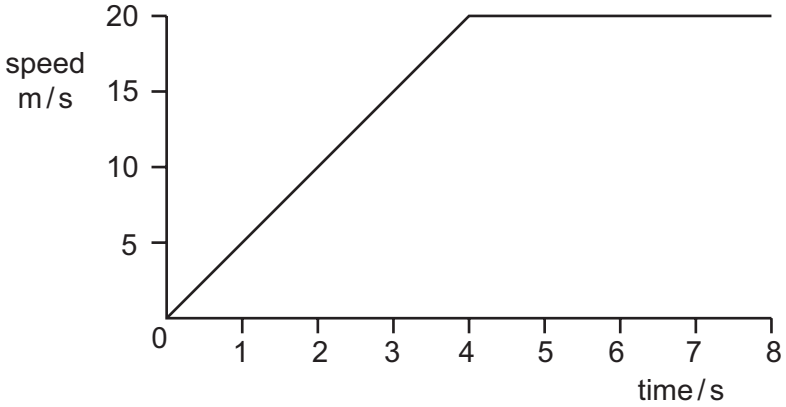

A speed-time graph for a car starting from rest is shown.

What is the acceleration of the car between 4 s and 8 s?

A $0\,m/s^2$ **B** $2.5\,m/s^2$ **C** $5\,m/s^2$ **D** $10\,m/s^2$

3

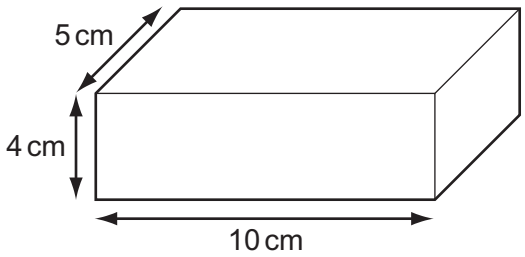

A rectangular metal block measures 4 cm × 5 cm × 10 cm. The mass of the block is 800 g.

What is the density of the metal?

A $0.25\,g/cm^3$ **B** $2.5\,g/cm^3$ **C** $4.0\,g/cm^3$ **D** $40\,g/cm^3$

4 A horseshoe can be made from a piece of metal by first heating and then hammering the metal.

Which property of the metal changes during the hammering action?

A density

B mass

C shape

D volume

5 A box is subjected to a force of 60 N and moves a distance of 15 m in the direction of the force.

What is the work done?

A 0.25 J **B** 4.0 J **C** 75 J **D** 900 J

6 Density changes are responsible for which method of thermal energy transfer?

A conduction only

B convection only

C radiation only

D conduction, convection and radiation

7

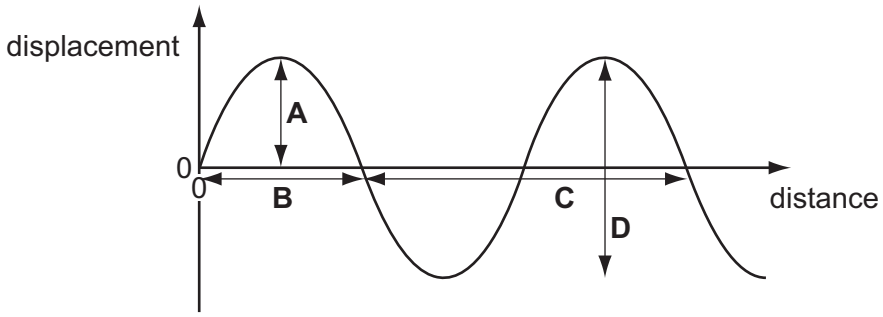

The diagram shows the displacement across a wave pattern.

Which value is multiplied by the frequency to give the speed of the wave?

8

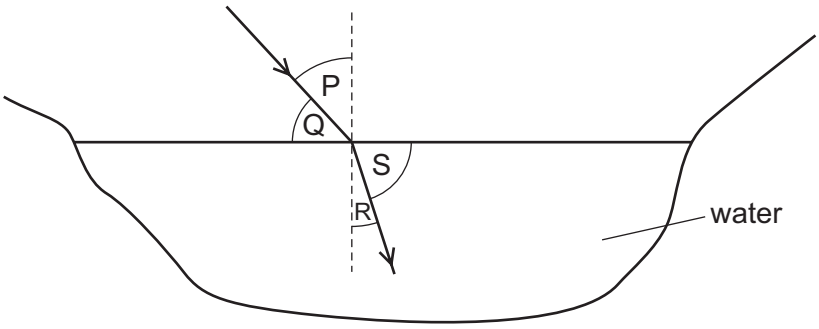

The diagram shows the path of a ray of light travelling towards and into a pool of water.

Four angles are labelled.

Which two angles would be correctly used in the equation $\frac{\sin i}{\sin r}$ = constant?

A P and R **B** P and S **C** Q and R **D** Q and S

9 Which type of electromagnetic radiation travels at the highest speed through a vacuum?

A gamma rays

B light waves

C radio waves

D none – all have the same speed

10

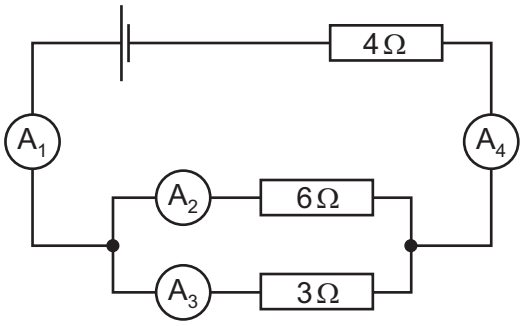

The diagram shows an electrical circuit.

The reading of ammeter A_2 is 1 A and of A_4 is 3 A.

What are the readings of ammeters A_1 and A_3?

	A_1 / A	A_3 / A
A	1.5	0.5
B	2	1
C	3	1
D	3	2

11 A 750 W microwave oven is used in a house where the mains voltage is 240 V.

Which fuse should be used in the plug?

A 3 A **B** 5 A **C** 7 A **D** 10 A

12 Which nuclide has equal numbers of neutrons and protons?

A $^{1}_{1}H$ **B** $^{4}_{2}He$ **C** $^{7}_{3}Li$ **D** $^{9}_{4}Be$

13 How do the ionising abilities of beta-particles and gamma-rays compare with the ionising abilities of alpha-particles?

	beta-particles	gamma-rays
A	less	less
B	less	more
C	more	less
D	more	more

14 Which property shows that a liquid is pure?

A It turns anhydrous copper(II) sulfate blue.

B It is colourless and odourless.

C It has no effect on red or blue litmus paper.

D It boils at a fixed temperature at a given pressure.

15 Which particle has the smallest mass?

A electron

B hydrogen ion

C neutron

D proton

16 The table gives the electronic structure of four elements.

element	electronic structure
W	2,7
X	2,8,5
Y	2,8,6
Z	2,8,8,2

Which two elements form an ionic compound?

A W and X **B** W and Y **C** W and Z **D** X and Y

17

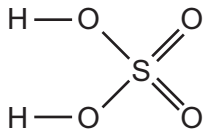

The bonding in sulfuric acid can be represented by the structure shown.

What is the total number of electrons in the covalent bonds surrounding the sulfur atom?

A 4 **B** 6 **C** 8 **D** 12

18 The compound iron(II) sulfide contains iron and sulfur in the proportion 7 g of iron to 4 g of sulfur.

It is made by heating iron and sulfur together.

A powdered mixture of 7 g of iron and 7 g of sulfur is heated.

No gases are released during the experiment.

What is present in the final mixture?

	mass of iron(II) sulfide / g	mass of iron / g	mass of sulfur / g
A	11	3	0
B	11	0	3
C	11	0	0
D	14	0	0

© UCLES 2011

19 Aluminium chloride dissolves in water to form a solution with a pH less than 7.

Which ion makes the solution have a pH less than 7?

A aluminium

B chloride

C hydrogen

D hydroxide

20 Rubidium, Rb, is an element in Group I of the Periodic Table.

Which statement about rubidium is correct?

A It forms a sulfate, Rb_2SO_4.

B It forms an insoluble hydroxide.

C It has a higher melting point than sodium.

D It reacts slowly with water.

21 Zinc and aluminium both react with dilute hydrochloric acid.

Why does zinc react more quickly than aluminium?

A Aluminium is lower than hydrogen in the reactivity series.

B Aluminium has an oxide coating.

C Zinc is an amphoteric element.

D Zinc is higher than aluminium in the reactivity series.

22 Three types of steel have different properties.

steel 1 is easily shaped

steel 2 is brittle

steel 3 is resistant to corrosion

What are the names of these three types of steel?

	steel 1	steel 2	steel 3
A	high carbon	mild	stainless
B	high carbon	stainless	mild
C	mild	high carbon	stainless
D	mild	stainless	high carbon

23 Which gas is **not** produced when hydrocarbons are burned in the internal combustion engine?

A carbon dioxide

B carbon monoxide

C hydrogen

D nitrogen oxide

24 Which conditions are suitable for the following reaction in the Haber Process?

$$N_2(g) + 3H_2(g) \rightarrow 2NH_3(g)$$

	temperature / °C	pressure / atmospheres	catalyst
A	450	1	V_2O_5
B	450	200	Fe
C	450	200	V_2O_5
D	1000	200	Fe

25 Methane, CH_4, the first member of the alkane homologous series, has a boiling point of –161 °C.

Which molecular formula and boiling point could be correct for another alkane?

	molecular formula	boiling point / °C
A	C_2H_4	–88
B	C_2H_6	–185
C	C_3H_6	–69
D	C_3H_8	–42

© UCLES 2011

26 The structures of four organic compounds are shown.

1

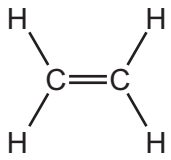

2

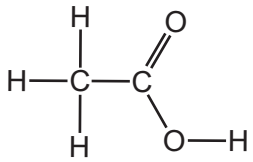

3

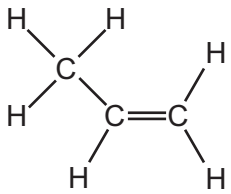

4

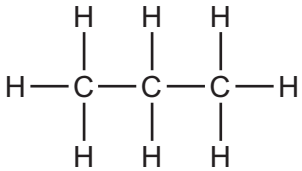

Which compound or compounds decolourise aqueous bromine?

A 1 and 3 **B** 2 and 3 **C** 3 only **D** 3 and 4

27 Compound X decolourises aqueous bromine. It reacts with hydrogen to form ethane.

What would be the molecular formula of the alcohol formed when X reacts with steam?

A C_2H_4O **B** C_2H_5O **C** C_2H_6O **D** C_2H_7O

28

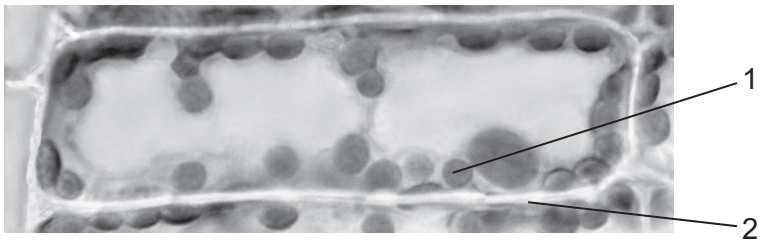

The photomicrograph shows a plant cell.

What are the parts labelled 1 and 2?

	1	2
A	chloroplast	cell wall
B	chloroplast	vacuole
C	nucleus	cell wall
D	nucleus	vacuole

29

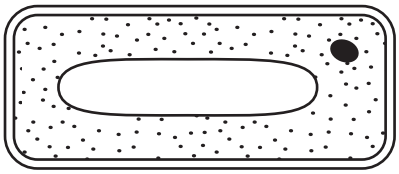

diagram 1

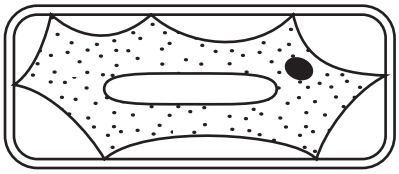

diagram 2

Diagram 1 shows an onion cell in pure water.

The cell is now placed in a concentrated sugar solution, and it changes to appear as in diagram 2.

Which statement explains the change?

A Sugar has moved into the cell.

B Sugar has moved out of the cell.

C Water has moved into the cell.

D Water has moved out of the cell.

30

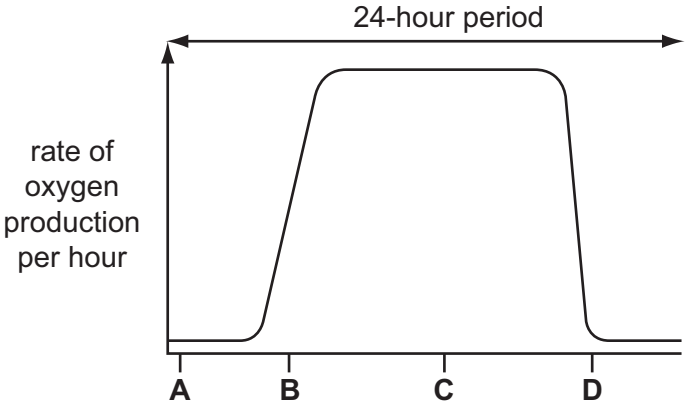

The graph shows the rate of oxygen production by a green plant during a 24-hour period.

Which letter represents midnight?

31 Where is amylase secreted in the digestive system, and what is the end product of the reaction it catalyses?

	secreted from	end product
A	pancreas and salivary glands	glucose
B	pancreas and salivary glands	maltose
C	stomach and small intestine	glucose
D	stomach and small intestine	maltose

32 A young plant is dug up and then re-planted. Later, the plant wilts.

What causes the wilting?

A The leaves lose less water.

B The roots cannot take up mineral ions.

C The stomata close.

D The surface area of the roots is reduced.

33

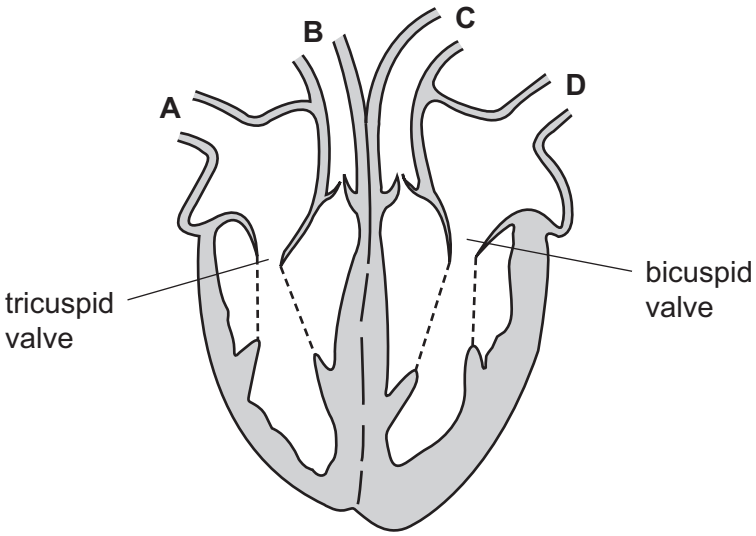

The diagram shows the heart in section.

Which vessel is an artery carrying deoxygenated blood?

34

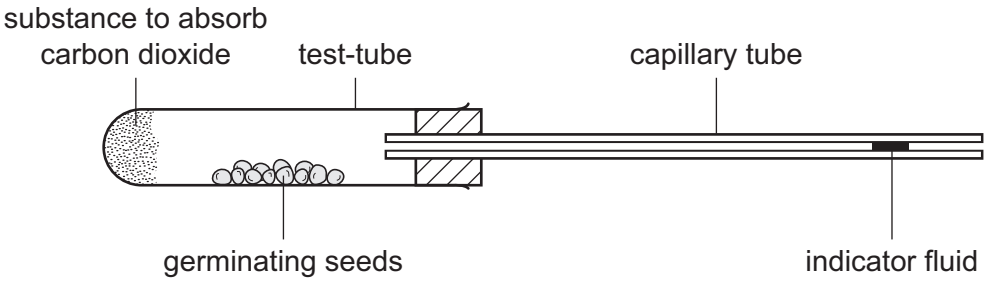

The diagram shows an investigation into the respiration of germinating seeds.

The indicator fluid in the capillary tube will

A move away from the test-tube because of oxygen output by the seeds.

B move towards the test-tube because of carbon dioxide uptake by the seeds.

C move towards the test-tube because of oxygen uptake by the seeds.

D remain stationary, because carbon dioxide output and oxygen intake are equal.

35 What is the pathway of diffusion of carbon dioxide during gaseous exchange in the lungs?

A alveolar wall → alveolus → blood → capillary wall

B blood → capillary wall → alveolar wall → alveolus

C capillary wall → blood → alveolus → alveolar wall

D alveolus → alveolar wall → capillary wall → blood

36 Which processes take place in the eye when a person moves into dim light?

	size of pupil	circular muscles of iris	radial muscles of iris
A	enlarges	contract	relax
B	enlarges	relax	contract
C	reduces	contract	relax
D	reduces	relax	contract

37

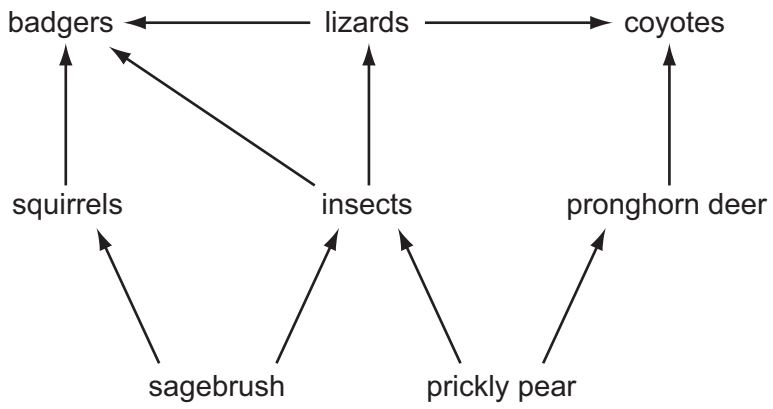

The diagram shows a food web from North America.

If the population of insects decreases, which other population will decrease the most?

A badgers

B lizards

C sagebrush

D squirrels

38 What increases the risk of famine?

A decreased air pollution

B decreased population size

C increased carbon dioxide concentration in the air

D increased soil erosion

39

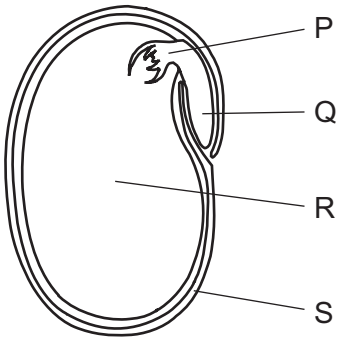

The diagram shows the structure of a seed in longitudinal section.

What is the embryo?

A P only

B P and Q only

C P, Q and R only

D P, Q, R and S

40 What is **not** an advantage of feeding babies on breast milk?

A Both parents can feed the baby.

B No sterile bottle is needed.

C The milk contains antibodies.

D The milk is at the correct temperature.

BLANK PAGE

DATA SHEET
The Periodic Table of the Elements

Group I	Group II											Group III	Group IV	Group V	Group VI	Group VII	Group 0
							1 **H** Hydrogen 1										4 **He** Helium 2
7 **Li** Lithium 3	9 **Be** Beryllium 4											11 **B** Boron 5	12 **C** Carbon 6	14 **N** Nitrogen 7	16 **O** Oxygen 8	19 **F** Fluorine 9	20 **Ne** Neon 10
23 **Na** Sodium 11	24 **Mg** Magnesium 12											27 **Al** Aluminium 13	28 **Si** Silicon 14	31 **P** Phosphorus 15	32 **S** Sulfur 16	35.5 **Cl** Chlorine 17	40 **Ar** Argon 18
39 **K** Potassium 19	40 **Ca** Calcium 20	45 **Sc** Scandium 21	48 **Ti** Titanium 22	51 **V** Vanadium 23	52 **Cr** Chromium 24	55 **Mn** Manganese 25	56 **Fe** Iron 26	59 **Co** Cobalt 27	59 **Ni** Nickel 28	64 **Cu** Copper 29	65 **Zn** Zinc 30	70 **Ga** Gallium 31	73 **Ge** Germanium 32	75 **As** Arsenic 33	79 **Se** Selenium 34	80 **Br** Bromine 35	84 **Kr** Krypton 36
85 **Rb** Rubidium 37	88 **Sr** Strontium 38	89 **Y** Yttrium 39	91 **Zr** Zirconium 40	93 **Nb** Niobium 41	96 **Mo** Molybdenum 42	**Tc** Technetium 43	101 **Ru** Ruthenium 44	103 **Rh** Rhodium 45	106 **Pd** Palladium 46	108 **Ag** Silver 47	112 **Cd** Cadmium 48	115 **In** Indium 49	119 **Sn** Tin 50	122 **Sb** Antimony 51	128 **Te** Tellurium 52	127 **I** Iodine 53	131 **Xe** Xenon 54
133 **Cs** Caesium 55	137 **Ba** Barium 56	139 **La** Lanthanum 57 *	178 **Hf** Hafnium 72	181 **Ta** Tantalum 73	184 **W** Tungsten 74	186 **Re** Rhenium 75	190 **Os** Osmium 76	192 **Ir** Iridium 77	195 **Pt** Platinum 78	197 **Au** Gold 79	201 **Hg** Mercury 80	204 **Tl** Thallium 81	207 **Pb** Lead 82	209 **Bi** Bismuth 83	**Po** Polonium 84	**At** Astatine 85	**Rn** Radon 86
Fr Francium 87	226 **Ra** Radium 88	227 **Ac** Actinium 89 †															

140 **Ce** Cerium 58	141 **Pr** Praseodymium 59	144 **Nd** Neodymium 60	**Pm** Promethium 61	150 **Sm** Samarium 62	152 **Eu** Europium 63	157 **Gd** Gadolinium 64	159 **Tb** Terbium 65	162 **Dy** Dysprosium 66	165 **Ho** Holmium 67	167 **Er** Erbium 68	169 **Tm** Thulium 69	173 **Yb** Ytterbium 70	175 **Lu** Lutetium 71
232 **Th** Thorium 90	**Pa** Protactinium 91	238 **U** Uranium 92	**Np** Neptunium 93	**Pu** Plutonium 94	**Am** Americium 95	**Cm** Curium 96	**Bk** Berkelium 97	**Cf** Californium 98	**Es** Einsteinium 99	**Fm** Fermium 100	**Md** Mendelevium 101	**No** Nobelium 102	**Lr** Lawrencium 103

*58-71 Lanthanoid series
†90-103 Actinoid series

Key

a	
X	a = relative atomic mass
	X = atomic symbol
b	b = proton (atomic) number

The volume of one mole of any gas is 24 dm^3 at room temperature and pressure (r.t.p.).

Permission to reproduce items where third-party owned material protected by copyright is included has been sought and cleared where possible. Every reasonable effort has been made by the publisher (UCLES) to trace copyright holders, but if any items requiring clearance have unwittingly been included, the publisher will be pleased to make amends at the earliest possible opportunity.

University of Cambridge International Examinations is part of the Cambridge Assessment Group. Cambridge Assessment is the brand name of University of Cambridge Local Examinations Syndicate (UCLES), which is itself a department of the University of Cambridge.

© UCLES 2011