1. Cuboids

(a) These cuboids are made from small cubes.

Write **how many small cubes** there are in each cuboid.

The first is done for you.

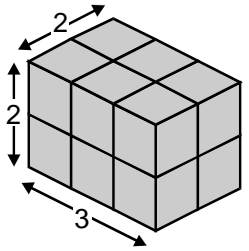

Number of cubes: ...12...

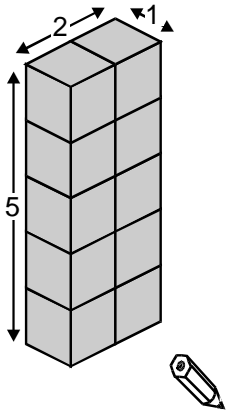

Number of cubes: .....

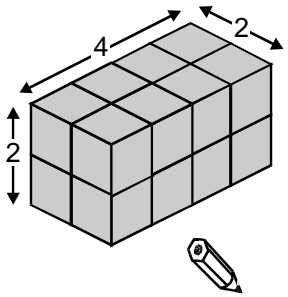

Number of cubes: .....

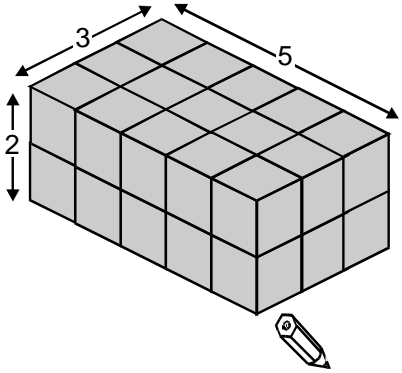

Number of cubes: .....

3 marks

(b)

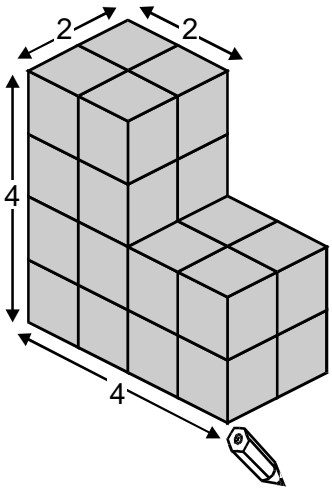

This shape is made with two cuboids.

Write **how many small cubes** there are in this shape.

Number of cubes: .....

1 mark