Ma

KEY STAGE
2

LEVEL
6

2012

Mathematics tests

Paper 2

Calculator allowed

First name						
Middle name						
Last name						
Date of birth	Day		Month		Year	
School name						
DfE number						

Distributed by SATsPapers.co.uk

http://www.satspapers.co.uk

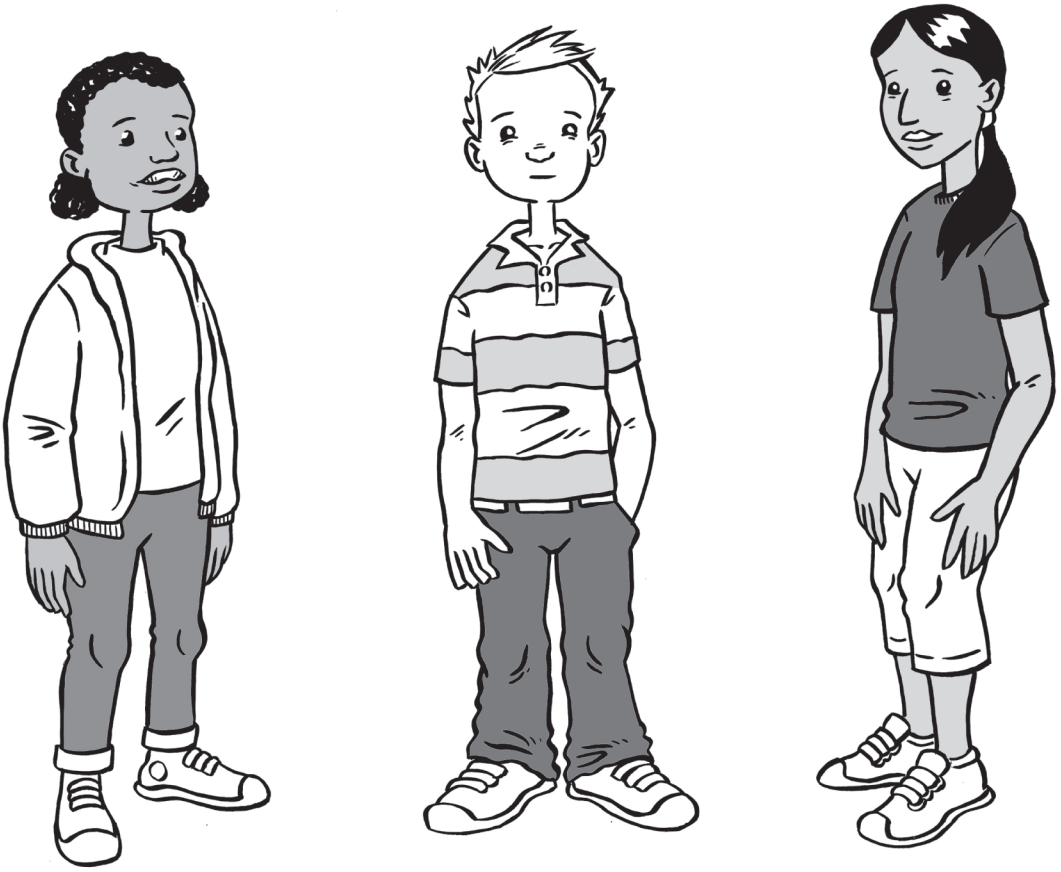

Distributed by SATsPapers.co.uk
http://www.satspapers.co.uk

Instructions

You **may** use a calculator to answer any questions in this test paper.

- Work as quickly and as carefully as you can.
- You have 30 minutes for this test paper.
- If you cannot do one of the questions, **go on to the next one**.
  You can come back to it later, if you have time.
- If you finish before the end, **go back and check your work**.

Follow the instructions for each question carefully.

This shows where you need to put the answer.

If you need to do working out, you can use any space on a page.

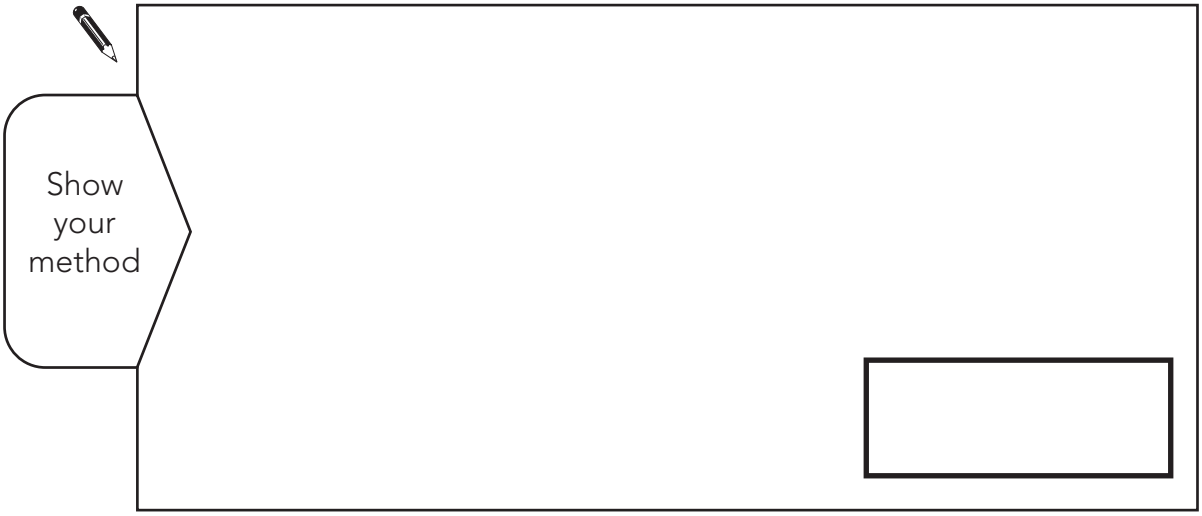

Some questions have an answer box like this:

For these questions you may get a mark for showing your method.

Distributed by SATsPapers.co.uk http://www.satspapers.co.uk

1

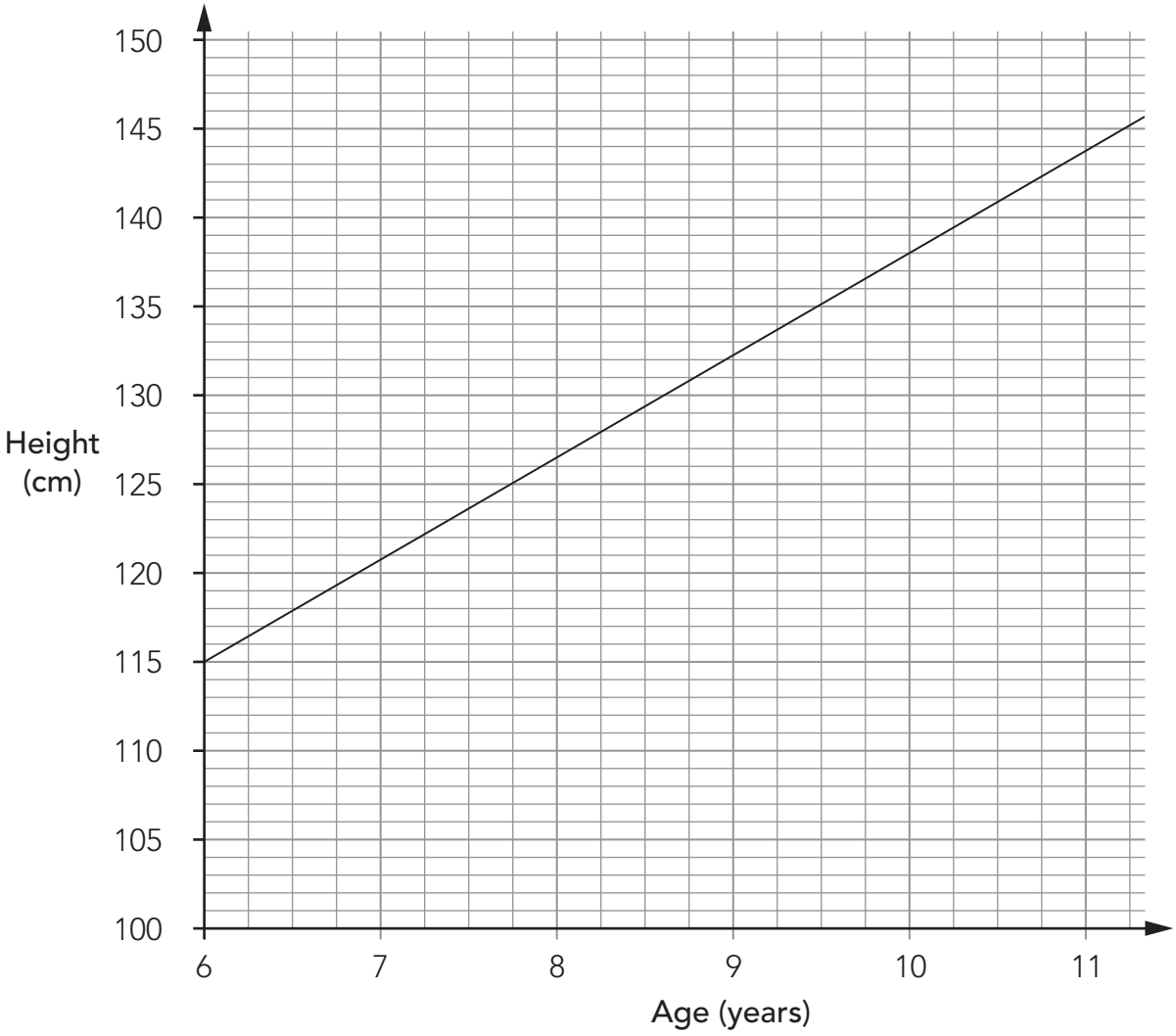

The graph shows the average heights of girls in the UK from age 6 – 11 years.

Emily is **1.38m** tall.

She is the **average** height for her age.

How old is she?

years old

(1 mark)

Zoe is **$9\frac{1}{2}$ years old**.

She is also 1.38m tall.

How much taller than average is she?

Give your answer in centimetres.

cm

(1 mark)

Distributed by SATsPapers.co.uk http://www.satspapers.co.uk

2

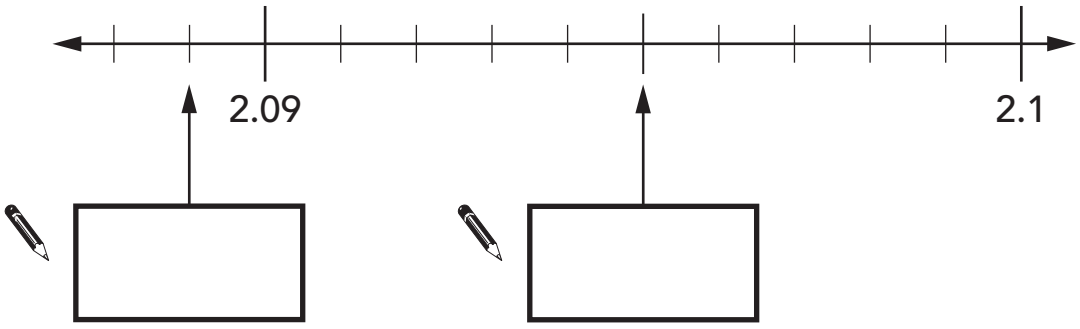

This is part of a number line.

Write in the missing numbers.

(1 mark)

(1 mark)

Distributed by SATsPapers.co.uk http://www.satspapers.co.uk

3

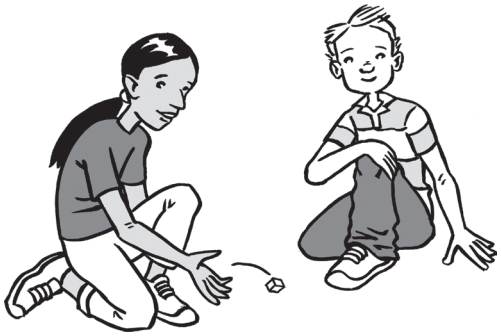

Runa and Jon are playing a game using a fair six-sided dice.

Runa throws the dice first, then Jon.

Jon wins the game if his number is **greater** than Runa's.

Runa throws the dice.

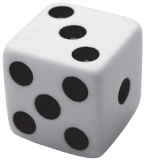

It shows **3**

What is the probability that Jon will win the game?

(1 mark)

Runa throws the dice again.

The probability that Jon will win this game is $\frac{1}{3}$

What **number** did Runa throw?

(1 mark)

Distributed by SATsPapers.co.uk http://www.satspapers.co.uk

4

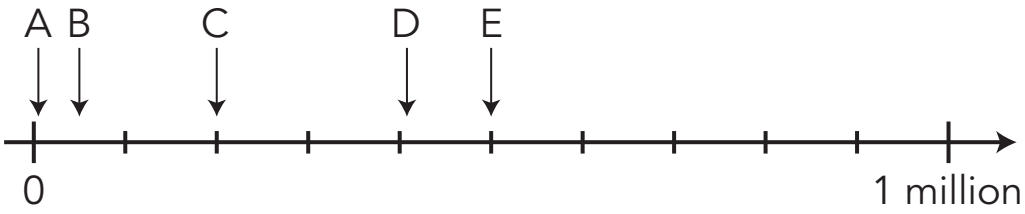

Write the letter of the arrow that points to the number 50 000

_____ *(1 mark)*

Distributed by SATsPapers.co.uk
http://www.satspapers.co.uk

5

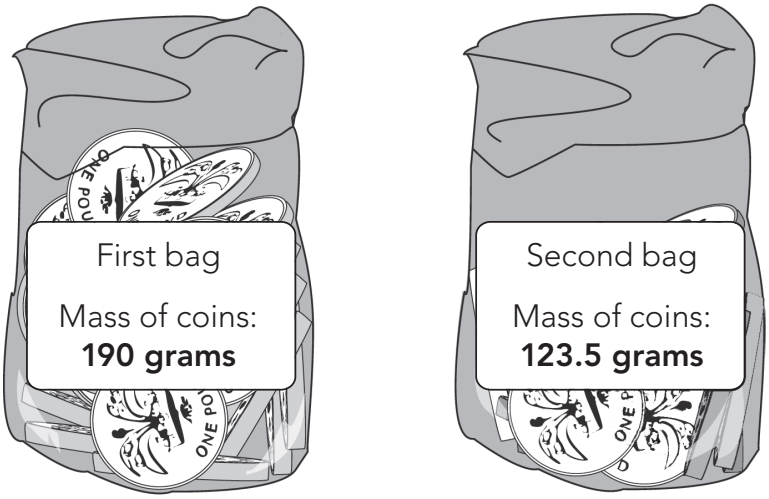

Here are two plastic bags of £1 coins.

The **first** bag contains **20** £1 coins.

How many £1 coins does the **second** bag contain?

Show your method

(2 marks)

Distributed by SATsPapers.co.uk http://www.satspapers.co.uk

6 Which square number is **closest** to 1000?

(1 mark)

Distributed by SATsPapers.co.uk http://www.satspapers.co.uk

7 The box below shows **all** the possible values for x.

x is a whole number.

$$40 < x < 45$$

x could be *41, 42, 43 or 44*

Write **all** the possible values for k.

k is a whole number.

$$29 < 2k < 35$$

k could be _____

Write **all** the possible values for w.

w is a whole number.

$$18 < 3w + 1 < 24$$

w could be _____

(3 marks)

Distributed by SATsPapers.co.uk http://www.satspapers.co.uk

8 The factors of 11 sum to 12

Write the other number whose factors sum to 12

(1 mark)

Distributed by SATsPapers.co.uk http://www.satspapers.co.uk

9

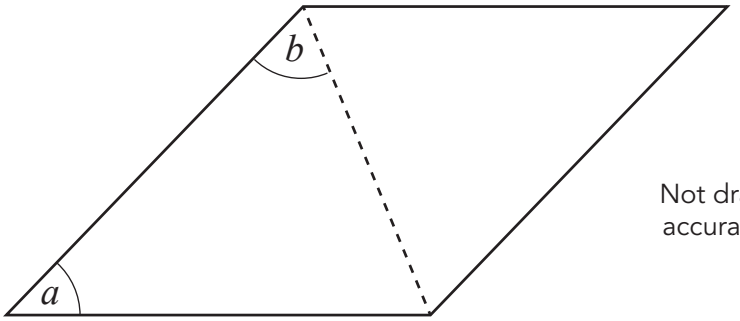

The dotted line is a diagonal of this **rhombus**.

Not drawn accurately

Show your method

If angle a = 80°, what is angle b?

°

If angle b = 80°, what is angle a?

°

(3 marks)

Distributed by SATsPapers.co.uk http://www.satspapers.co.uk

10 Look at these equations.

$$a = 2b$$

$$b = 3c$$

Which equation below is also true?

Put a ring round the correct one.

$b = 2a$ $\quad$ $a = 2b + 3c$ $\quad$ $a = 5c$

$a = 6c$ $\quad$ $a + b = 5$ *(1 mark)*

Distributed by SATsPapers.co.uk http://www.satspapers.co.uk

11

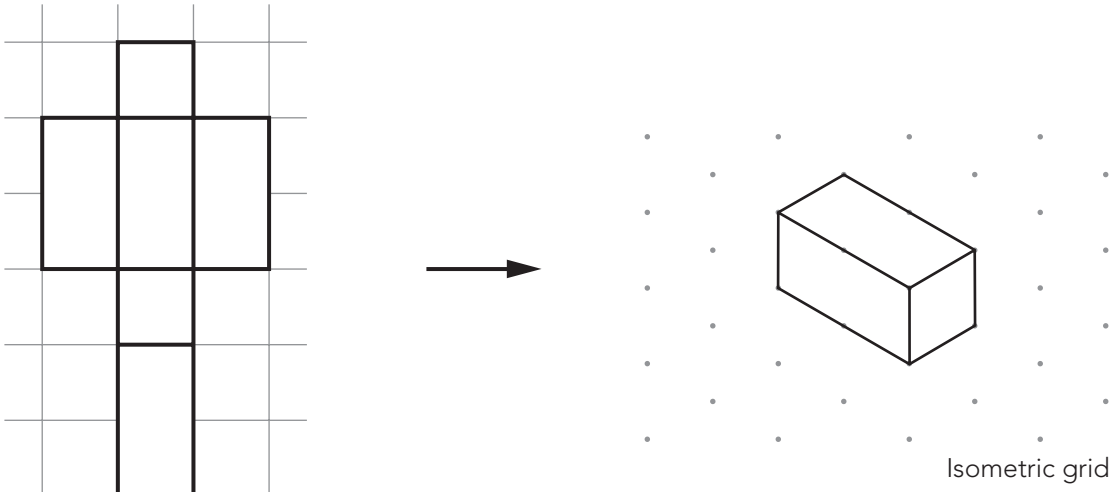

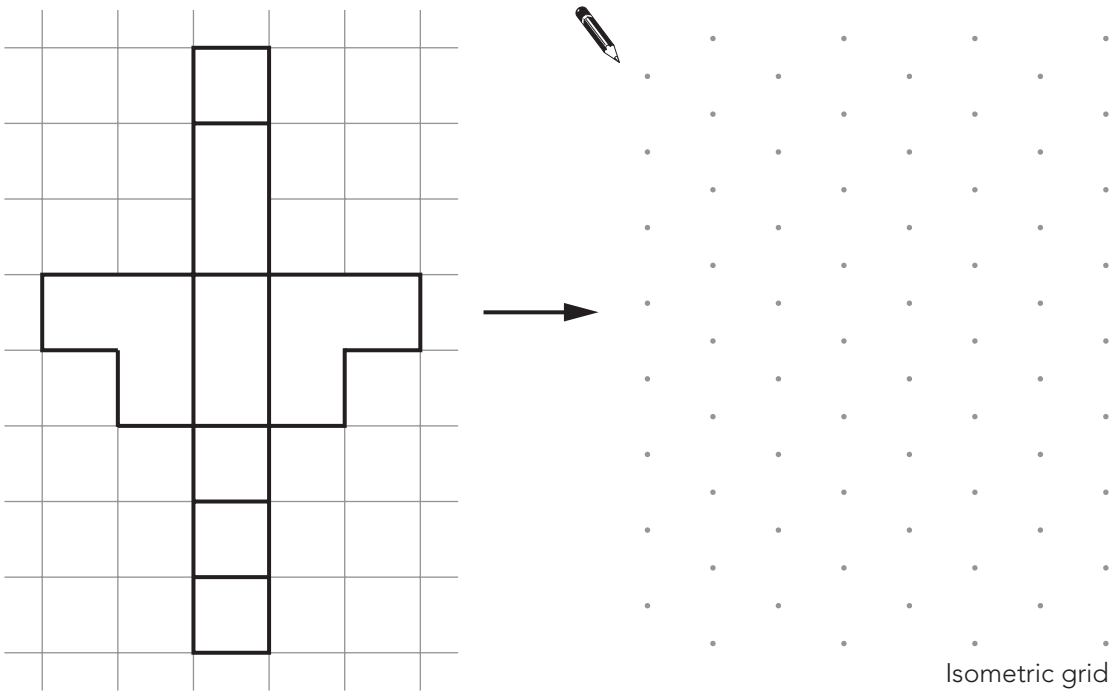

Look at the net drawn on square paper.

It folds to make a prism.

The net below folds to make a different prism.

Draw it on the grid.

(2 marks)

Distributed by SATsPapers.co.uk http://www.satspapers.co.uk

12

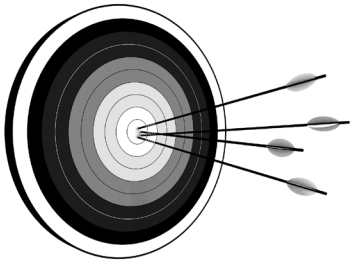

Archery is an Olympic sport.

In 2008, two archers called Park and Zhang were in the women's final.

Both archers shot **12 arrows**.

Zhang won the final **by 1** point.

Complete the table for Zhang below.

You can use the space to show your calculations.

Show your method

Name of archer: **Park**	
What she scored with her **12 arrows**	
Number of points	Frequency
7	0
8	4
9	3
10	5

Name of archer: **Zhang**	
What she scored with her **12 arrows**	
Number of points	Frequency
7	1
8	0
9	
10	

(2 marks)

Distributed by SATsPapers.co.uk http://www.satspapers.co.uk

13

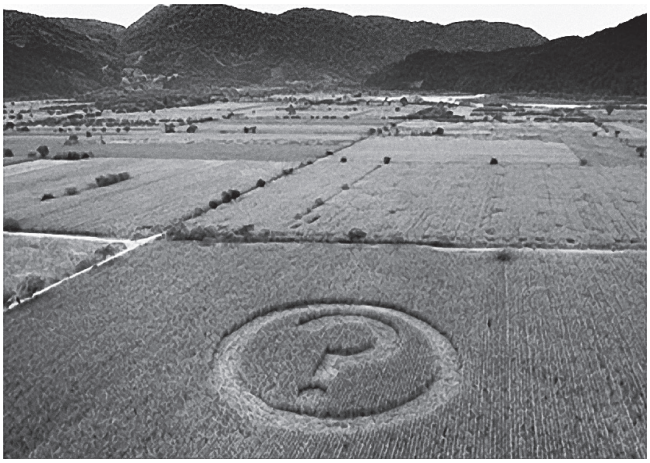

The photograph shows a crop circle that was made in Mexico.

People flattened crops to make a pattern inside a circle.

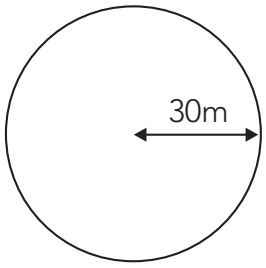

Some people are planning to make a crop circle.

Here is what they plan to do:

- They will make a circle of radius **30m**.
- They will flatten about **60%** of the area of the circle.
- Together, they can flatten **450m²** in **one hour**.

The question is on the next page.

Distributed by SATsPapers.co.uk http://www.satspapers.co.uk

About how many hours do the people plan to spend making the crop circle?

You will need to use this formula:

The area of a circle is **3.142** × **(radius)²**

Show your method

hours (to the nearest hour)

(3 marks)

Distributed by SATsPapers.co.uk

http://www.satspapers.co.uk

END OF TEST

Distributed by SATsPapers.co.uk http://www.satspapers.co.uk

[BLANK PAGE]

Distributed by SATsPapers.co.uk http://www.satspapers.co.uk

END OF TEST

The photograph on page 16 of this test paper
has been provided courtesy of Greenpeace.

© Crown copyright 2012

STA/12/5685 (Pupil pack)
STA/12/5686 (Mark scheme pack)

Distributed by SATsPapers.co.uk http://www.satspapers.co.uk