JUNIOR LYCEUM ANNUAL EXAMINATIONS 2003

Educational Assessment Unit - Education Division

FORM 2 **TEXTILES STUDIES** **TIME: 1hr 30mins**

Name: _____ Class: _____

1a.

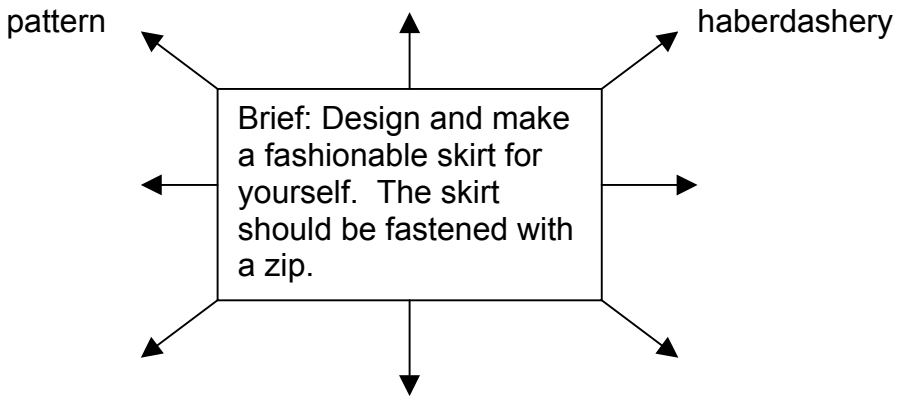

Complete the web diagram for designing and making a skirt. Name **five** important points that you think are important.

(5 marks)

b. Sketch (*draw*) **three** types of skirts you would like to make. Name each skirt.

Skirt A **Skirt B** **Skirt C**

Name: _____ **Name:** _____ **Name:** _____

(3, 3 marks)

c. Choose **one** skirt | Skirt chosen letter _____ |

(i) For which occasion would this skirt be suitable?

_____ (1 mark)

(ii) Suggest a fabric suitable for making the skirt.

_____ (1 mark)

(iii) Give **two** properties of this fabric.

a. _____ b. _____ (2 marks)

d.

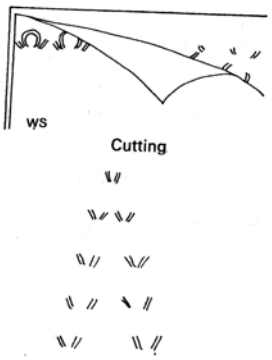

(i) Name this method of marking used for the skirt.

Name

_____

(1 mark)

(ii) Suggest a quicker method of marking the pattern instead of this method.
Other method _____

(1 mark)

e. Draw diagrams and write short points to explain how to sew the side seam of the skirt.

Diagrams

Method

- _____
- _____
- _____

(2, 3 marks)

f.

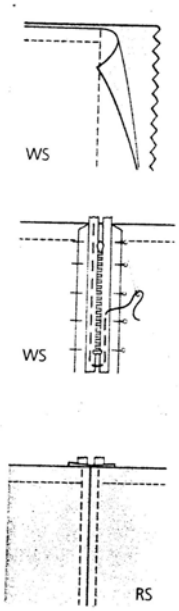

The diagrams show the method for inserting a zip fastener. Put the method in order, by placing the numbers in the boxes. (*look at the diagrams to do this*) The first one has been done for you.

	Press seam open.
	Place zip right side down on the wrong side of the seam.
	Remove pins and machine stitch.
1	Sew the seam up to the place you want to insert the zip.
	Press and remove tacking.
	Tack zip opening.
	Pin and tack the zip in place.

(6 marks)

g. Name **two** other types of fasteners.

(i) _____ (ii) _____ (2 marks)

h. Give the name and use of this small equipment needed to make the skirt.

(i)

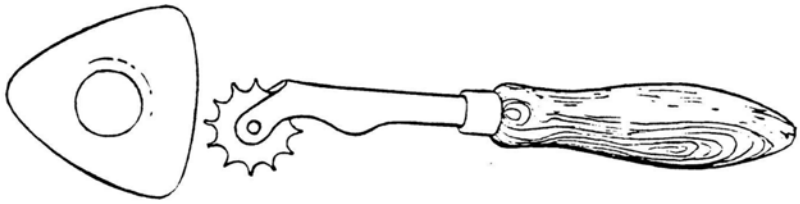

(ii)

(iii)

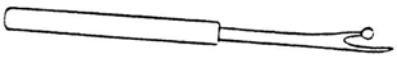

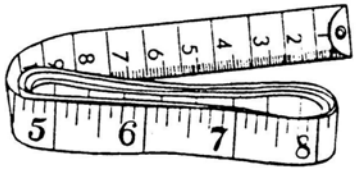

(iv)

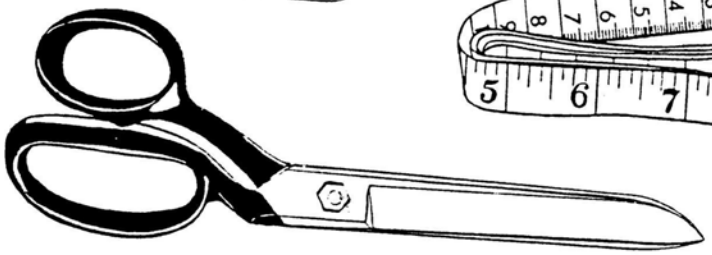

(v)

(i) **Name** _____ (ii) **Name** _____

Use _____ **Use** _____

(iii) **Name** _____ (iv) **Name** _____

Use _____ **Use** _____

(v) **Name** _____

Use _____ (5, 5 marks)

i. Your family has just bought a new steam iron. List **four** points to keep in mind when using this iron, to avoid danger to yourself and to others.

- _____
- _____
- _____
- _____ (4 marks)

j. When buying a steam iron, which of these factors should a consumer consider as the most important:

(i) the price? (ii) the weight of the iron?

(iii) the design and colour?

Choose the most important: _____

Give a reason for your choice.

_____

(1, 1 marks)

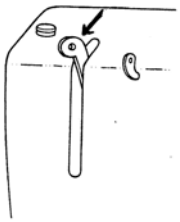

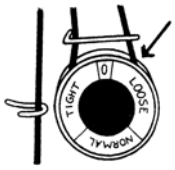

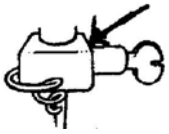

k. State the name and use of these parts of the sewing machine.

Name: _____

Use: _____

Name: _____

Use: _____

Name: _____

Use: _____

(6 marks)

l. What are permanent stitches?

_____ (1 mark)

m. Name and draw **four** permanent stitches.

Name **Draw**

- _____
- _____
- _____
- _____

(4, 4 marks)

2. (i) Colour is used to create different effects. It is also used to communicate information.
Example: red is a warm colour.
red is also used to indicate (*show*) danger.

Suggest **two** uses for white and green.

White: _____

_____

Green: _____

_____ (2, 2 marks)

3. Each of these fibres listed in the chart has different properties.
10 is the most, 0 is the least.

	strength	flammability	warmth	crease resistance	water absorbency
Cotton	8	1	5	1	10
Linen	10	1	5	0	10
Wool	1	5	10	10	10

(i) Using this chart, list:

a. the warmest fibre _____

b. the strongest fibre _____

c. the least flammable _____ (3 marks)

(ii) Which fibre creases most? _____ (1 mark)

(iii) All these fibres are called n_____ fibres. (1 mark)

(iv) From the fibres in the chart, choose **one** most suitable for these items. Give a reason for you choice.

underwear	**fibre**	_____
	reason	_____
sweater	**fibre**	_____
	reason	_____
T. towels	**fibre**	_____
	reason	_____

(3, 3 marks)

(v) Describe an experiment to find out if a fabric is flammable.

Diagrams

Method

- _____
- _____
- _____
- _____

(1, 4 marks)

4. (i) Fill in:

W_____ fabrics are made by crossing two sets of yarns. These are the warp and the _____ yarns. The edge formed by weaving is called the _____. Another method of making fabric is _____.

(4 marks)

(ii) In the box provided, draw the plain weave.

(2 marks)

5.

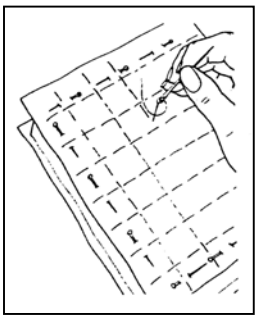

(i) Name this method of fabric decoration.

_____.

(1 mark)

(ii) List the materials needed to make this fabric decoration. (*question 5*)

a. _____ b. _____ c. _____

(3 marks)

(iii) This motif will be worked with the method in question (5 i.). In **four** short steps, explain how to work this method.

- _____
- _____
- _____
- _____

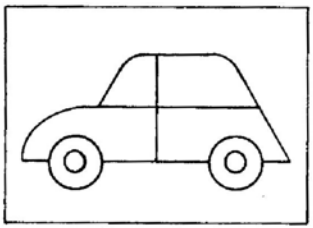

Basic Motif

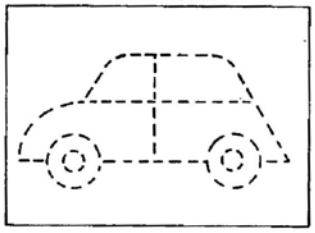

(4 marks)

(iv)

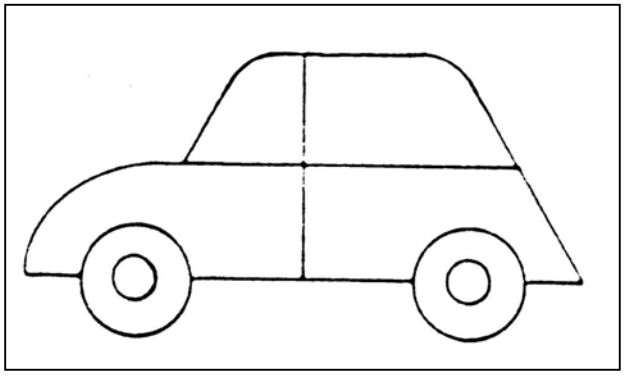

The same motif was also used for a collage, to be put in a child's room.
Fill in **five** embroidery stitches to be used for this collage. Name each stitch used.

(5 marks)