JUNIOR LYCEUM ANNUAL EXAMINATIONS 2003

Educational Assessment Unit - Education Division

FORM 1 **TEXTILES STUDIES** **TIME: 1hr 30mins**

Name: _____ Class: _____

1.

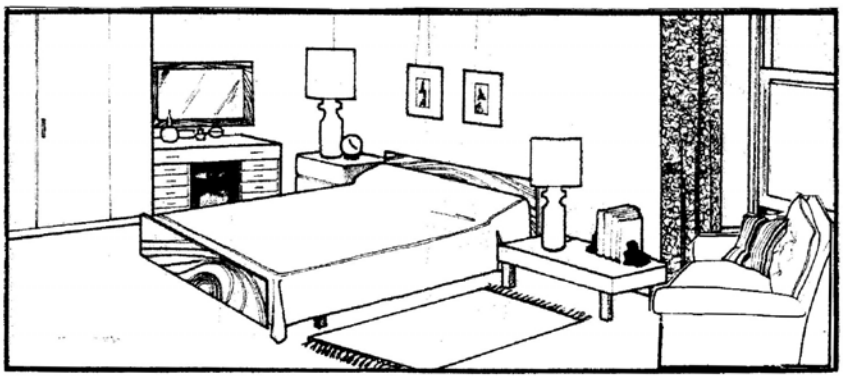

Look at this picture of a bedroom, and answer the following:

a. List **three** items made from fabric found in the room. Name **one** important property of each item. (*An example has been done for you.*)

(i) Curtain → <u>insulating</u> (*keeps out the cold*)

(ii) _____ → _____

(iii) _____ → _____

(iv) _____ → _____

(3, 3 marks)

b.

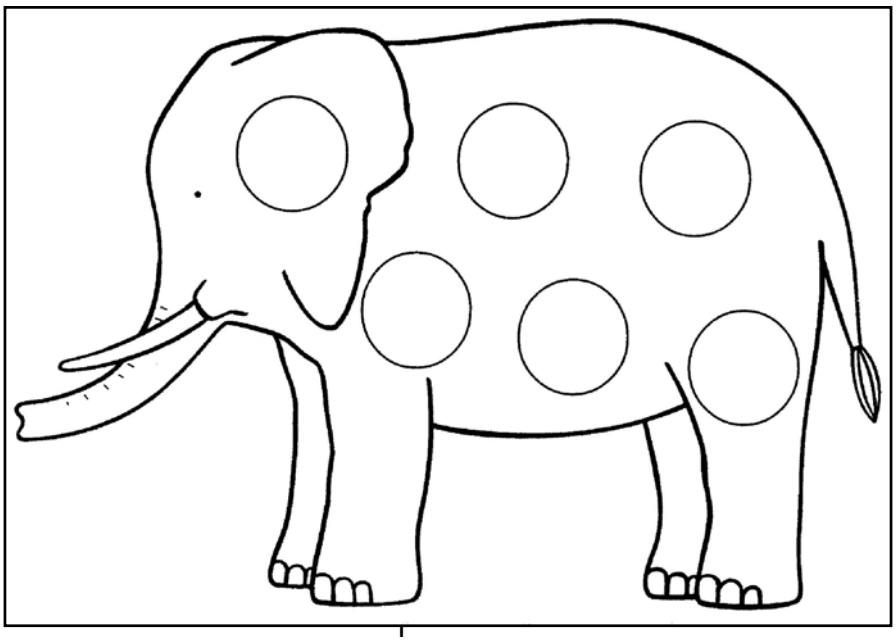

This room is going to be used as a bedroom and playroom by a small child. Using this sketch of an elephant, create a wall-hanging to replace (*change*) the old pictures above the bed.

On the design:

(i) Fill in **five** different embroidery stitches you would use to work this design. (5 marks)

(ii) Name each stitch used. (5 marks)

(iii) Suggest a fabric suitable for the background and **two** fabrics for the design. (1, 2 marks)

(iv) Name the colours (a) of the background.

(b) of the fabrics. (1, 2 marks)

(v) List **two** things you can add to the design to make it more interesting.

_____ _____ (2 marks)

c. Show by sketching on the picture in question 1a how the same design (*elephant*) can be used to decorate the bedspread / quilt cover. (3 marks)

d. The same elephant was made into a soft toy for the child. The fabric used was flannelette (*brushed cotton*).

(i) Name **two** properties of this fabric.

(a) _____ (b) _____ (2 marks)

(ii) Make a list of materials needed to make the soft toy.

(a) flannelette fabric (b) _____ (c) _____

(2 marks)

(iii) Which seam would you use to sew the soft toy?

Name of seam _____ (1 mark)

(iv) Explain, with the help of diagrams, how to work this seam.

_____

_____

_____

(2, 3 marks)

(v) How would you wash and dry this soft toy when it is dirty?

- _____
- _____
- _____ (3 marks)

(vi) Number the order of making up the soft toy. (*The first **one** has been done for you*.)

	Machine front body to back body leaving a gap (*opening*) for stuffing.
	Attach eyes in place.
	Attach ears to head.
1	Cut out fabric.
	Tack pieces (*front and back*)
	Stuff toy and sew up opening.

(5 marks)

2.

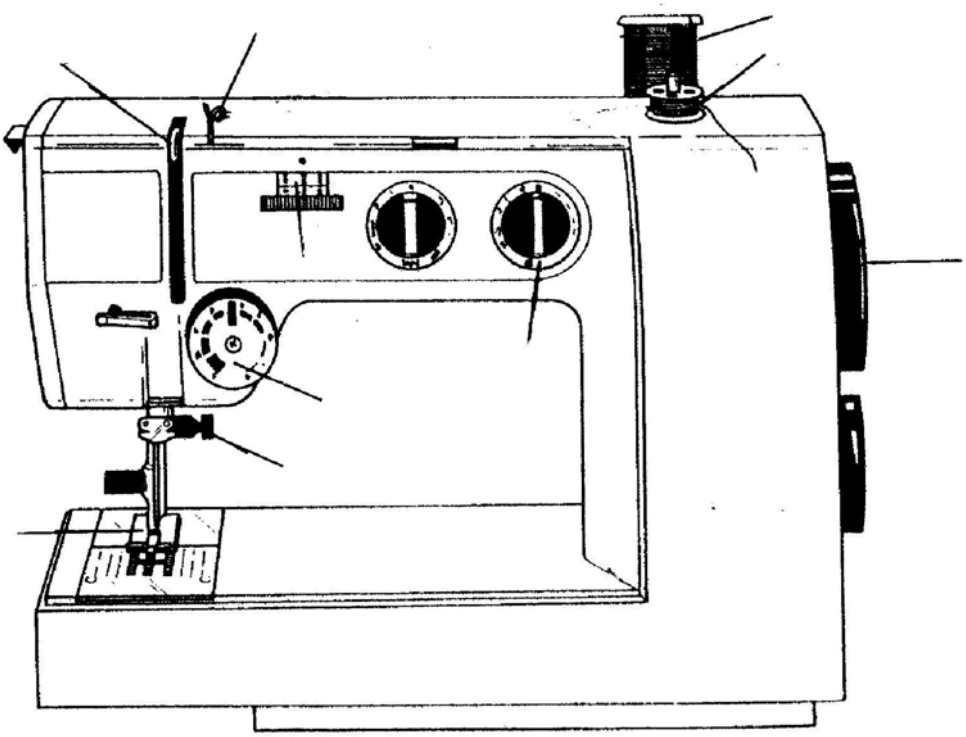

(a) Name **five** parts of the sewing machine in the diagram.

(5 marks)

(b) On the same diagram thread the sewing machine, using a coloured pen. (5 marks)

(c) Write **five** points about the care of a sewing machine.

(i) _____

(ii) _____

(iii) _____

(iv) _____

(v) _____ (5 marks)

(d) List **five** important tools found in the Needlework box.
Give the use of each tool.

	Tool	**Use**
(i)	_____	_____
(ii)	_____	_____
(iii)	_____	_____
(iv)	_____	_____
(v)	_____	_____ (5, 5 marks)

(e) Temporary stitches are removed after machining.
Permanent stitches are l_____ on the garment. (1 mark)
Name and draw **two** temporary and **two** permanent stitches.

Name **Draw**

Temporary

(i) _____

(ii) _____

Permanent

(i) _____

(ii) _____ (4, 4 marks)

3. Blue jeans should be washed separately (*alone*) not with other clothes. This is because they are not colourfast and may stain if the colour runs.

a. Describe an experiment to find out if a fabric is colourfast.

- _____
- _____
- _____
- _____ (4 marks)

b. Suggest **three** factors a consumer should keep in mind when buying clothes.

(i) _____

(ii) _____

(iii) _____ (3 marks)

c. Name **two** fasteners commonly used on jeans.

(i) _____ (ii) _____ (2 marks)

d. Blue is a primary colour.

(i) Name the other **two** primary colours.

➢ _____ ➢ _____

(2 marks)

(ii) Green is obtained by mixing blue with _____. (1 mark)

(iii) Green is a _____ colour. (1 mark)

(iv) Name **two** natural dyes that can be used to colour fabrics.

➢ _____ ➢ _____

(2 marks)

4. a. Sketch a woollen winter top (*front and back*) to be worn with a pair of blue jeans.

Front	**Back**

(2 marks)

b. Give the iron temperature and symbol for ironing wool.

	Temp.	Symbol
Wool		

(1, 1 marks)

c. Wool is a natural fibre.
Name **two** other natural fibres.

(i) _____ (ii) _____ (2 marks)