JUNIOR LYCEUM ANNUAL EXAMINATIONS 2008

DIRECTORATE FOR QUALITY AND STANDARDS IN EDUCATION
Educational Assessment Unit

FORM 1 | **INFORMATION AND COMMUNICATION TECHNOLOGY** | **TIME: 1 h 30 min**

Name: _____ **Class:** _____

Answer ALL questions.

1 Two major components of a computer system are **Hardware** and **Software**.
For each of the following, write whether it is **Hardware or Software**.

Hardware or Software?	
Mouse	
Laser Printer	
Windows 2000	
Joystick	
Web Browser	
Speaker	

Hardware or Software?	
Monitor	
Spreadsheet	
Keyboard	
Word processor	
Windows XP	
MS Paint	

12

2 **Tick ☑ ONE correct answer.**

a) The internet is an example of

i. LAN ☐
ii. WAN ☐
iii. ALU ☐
iv. CPU ☐

b) Which of the following **storage devices** holds all the programs of a PC?

i. Floppy Disk ☐
ii. CD ROM ☐
iii. DVD ROM ☐
iv. Hard Disk ☐

c) Which of the following **peripheral** devices is used to play games?

i. Scanner ☐
ii. Joystick ☐
iii. Microphone ☐
iv. Printer ☐

d) The **monitor** is also referred to as

i. VDU ☐
ii. VCU ☐
iii. USB ☐
iv. UPS ☐

e) Which of the following peripheral devices is an output device?

i. Scanner ☐
ii. Printer ☐
iii. Joystick ☐
iv. Keyboard ☐

f) Which one of the following programs is used to **type a letter**?

i. MS Excel ☐
ii. MS Word ☐
iii. MS Paint ☐
iv. MS Power point ☐

6

3 Write the number from 1 to 5 to match the icons with their names. The first one is done for you to show you how.

0	My Computer icon
1	Word processing file
2	Spreadsheet file
3	Recycle Bin icon
4	Internet Browser shortcut
5	Folder

0	
	budget.xls
	project.doc

5

4 Gabriella is planning her holiday and uses a spreadsheet to calculate her expenses.

Microsoft Excel - holidays.xls

File Edit View Insert Format Tools Data Window Help

110%

Arial 10

A8 Excursions

	A	B	C	D	E
1	Holiday Budget				
2					
3	**Item**	**Cost per item**	**Number Needed**	**Total cost of item**	
4	Flights	€ 450.00	1	€ 450.00	
5	Hotel (per night)	€ 60.00	7	€ 420.00	
6	Meals	€ 12.50	7	€ 87.50	
7	Spending Money (per day)	€ 50.00	7	€ 350.00	
8	Excursions	€ 20.50	3	€ 61.50	
9					
10			Total Cost	€ 1,369.00	
11					

Madrid 2007 | **Rome 2008** | London 2008

a) Give **one reason** why Gabriella uses a **spreadsheet** rather than a **word processor**.

_____

_____ 2

b) What did Gabriella name her **workbook**? _____ 2

c) What is the name of the **active worksheet**? _____ 2

d) Which is the **active cell** in the worksheet above? _____ 1

e) How much is the spreadsheet **magnified** (zoomed)? _____ 1

f) Gabriella was told that the Flight was reduced by €15. Complete the following:

i. She needs to change the value in cell _____. 1

ii. Two other cells are automatically changed by the spreadsheet.

These are **cell** _____ and **cell** _____**.** 2

g) How can Gabriella widen **Column A?**

_____

_____ 3

h) Using cell references, write the formula which Gabriella typed in cell D4,

given that the **Total Cost of Item = Cost per item × Number Needed.**

Formula in cell D4: [ ] 3

5

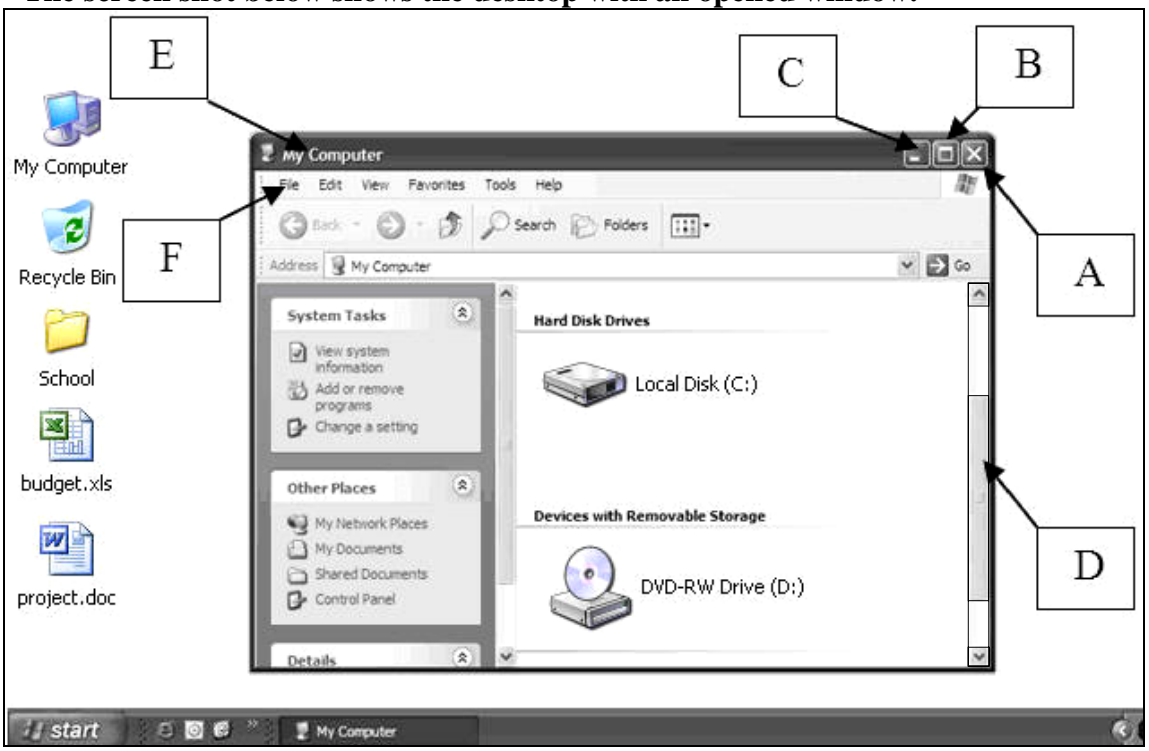

The screen shot below shows the desktop with an opened window.

a) **Write the names of the labeled parts of window in the space below:**

i.	**A**		
ii.	**B**		
iii.	**C**		
iv.	**D**		
v.	**E**		
vi.	**F**		6

b) Look carefully at the Desktop picture on page 3 and answer the following:

i. What is the **letter** used to identify the local hard drive? _____ 2

ii. How many **files** are saved on the desktop? _____ 1

c) i. What is the use of the **Recycle Bin**?

_____

_____ 2

ii. How can you **empty** the Recycle Bin?

_____

_____ 2

d) **Tick** ☑ which three keys are used to **shut down a non-responding application**?

i. CTRL + SHIFT + ALT ☐

ii. CTRL + TAB + DELETE ☐

iii. CTRL + ALT + DELETE ☐ 2

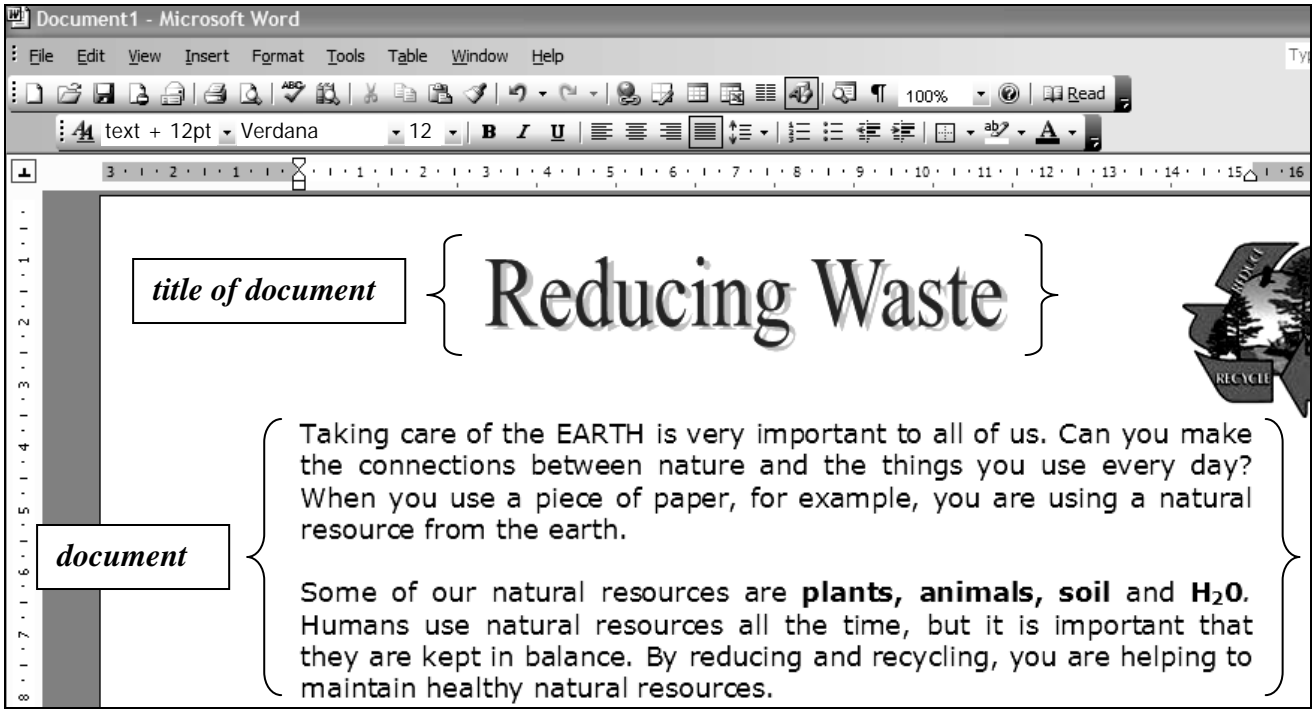

6 Denise is using a word processor to type her project. Below is a screenshot showing part of her project.

a) Underline the correct answer. What **formatting effect** did Denise use on the **title** of her project?

i) Shadow ii) Italic iii) Superscript 1

b) What **font type** and **size** did Denise use to type the document?

_____ 2

c) What is the **alignment** of the first paragraph? _____ 1

d) Underline the correct answer. What is the formatting effect of the word **EARTH** in line 1? 1

i) Small Caps ii) All Caps iii) Subscript 1

e) What font style was used in the words **plants, animals, soil** and **H_20** to make them look darker?

_____ 2

f) Tick ☑ the correct one. Which of these effects was used to type the text $_2$ in **H_2O?**

☐ Strikethrough ☐ Superscript 1

☐ Double strikethrough ☐ Subscript

g) Denise inserted a picture in the document from the folder ***My Pictures*** on her computer. List the steps to insert a picture from the ***My Pictures*** folder.

_____

_____

_____ 3

h)

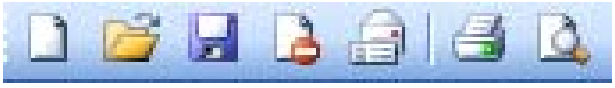

Denise wants to save her work. Draw a circle round the tool button she has to click.

1

i)

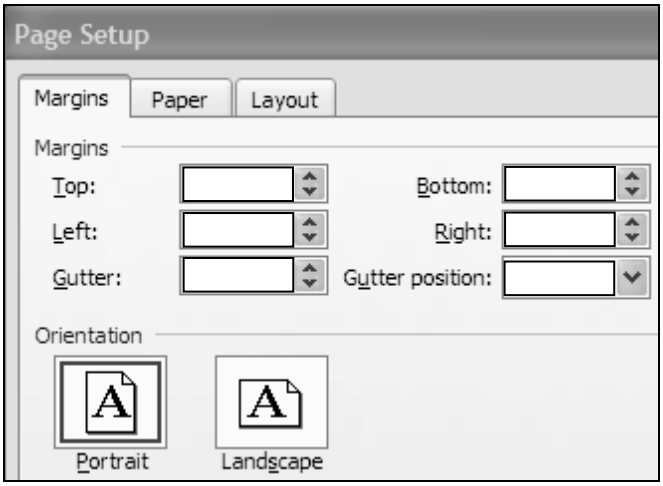

Before printing her project, Denise wants to check the **page setup** to check the **orientation** and change the **margins.**

i. List the steps to get to the dialog box shown by the above picture?

_____

_____ 2

ii. What is the **orientation** of the document? _____ 1

iii. Denise wants the **top** and **bottom** margins to be **2.30cm.** Write on the picture above the **measurements** in their correct space. 2

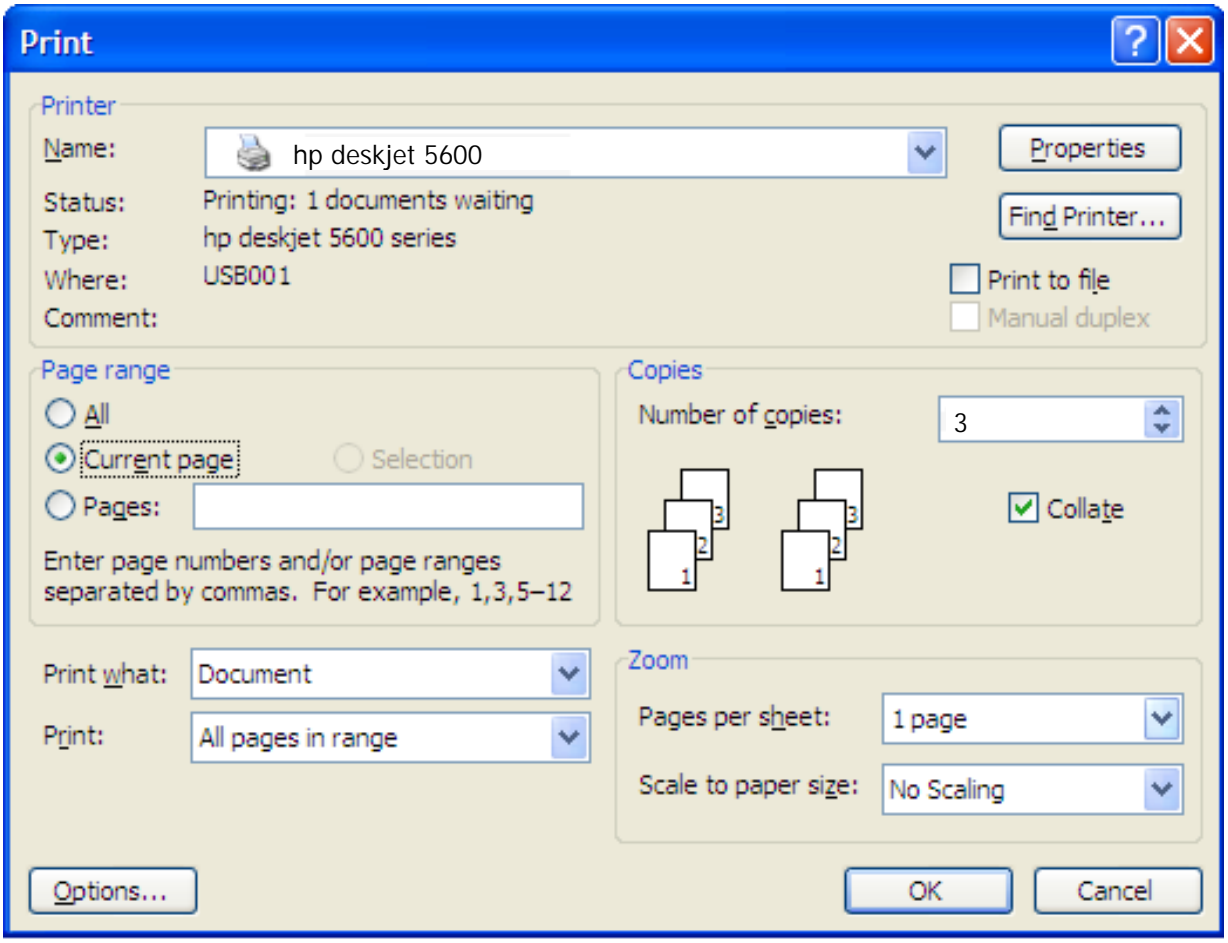

j) Denise wants to print her work. The picture below shows different settings applied.

i. What is the name of the **printer**? _____ 2

ii. Denise's project is 5 pages long. Will all 5 pages be printed out when she clicks the **OK** button? Give a reason for your answer.

_____

_____ 2

iii. Look carefully at the above picture. How many copies will be printed?

_____ 1

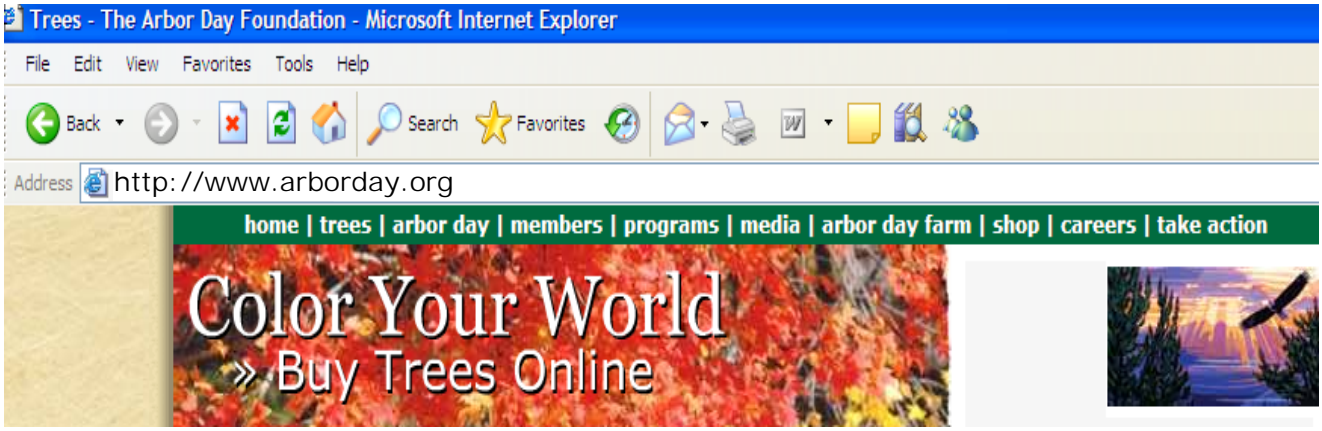

7 Kevin is surfing the internet to find some information for a Geography project. The picture below shows part of a website he found.

a) i. The website Kevin found has other **hyperlinks.** What is a hyperlink? 2

_____

_____

ii. Look carefully at the menu bar of the website. On which **hyperlink** should Kevin click if he wants to become a **member**? _____ 1

iii. When Kevin becomes a member, to login onto the member's personal web pages, he needs to use his _____ and _____. 2

b) Write down the **address** of the website Kevin is browsing. 1

_____

c) Kevin wants to **bookmark** this website to use it again. Write the **name** of the menu item he needs to use in order to do so: 2

_____

d)

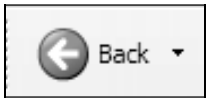

If Kevin clicks on the **Back** button what happens? 2

_____

e) Kevin wants to find information about trees. What will help him **find** other websites by entering **keywords**? _____ 2

f)

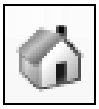

What happens if Kevin clicks on this icon? 2

_____

g) State whether the following statements are **True** or **False**

i.	**ISP** stands for Internal Server Provider	1
ii.	A **Browser** is the program used to view websites	1
iii.	A **modem** is needed to connect you to the internet	1

8 Victoria checked her email application program and found the messages below.

Mark Read | Mark Unread | Delete | 20

Status	From	Subject	Size	Received
	Kevin Borg	School Project	707	12:34:41 05-Oct-07
	Kevin Borg	**summer holidays**	**781**	**12:21:58 05-Oct-**

INBOX

Reply To All | Delete | Delete & Next | -> Next Unread

From: Kevin Borg
Subject: School Project
Date: Fri, 05 Oct 2007 12:34:41
To: vickyd2375@skola.gov.mt

Hi Victoria,
I am doing a school project and I need your help. Are you free sometime this week?

Thanks

a) How many messages did she **receive**? _____ 1

b) How many emails are still **unread**? _____ 1

c) Write the **subject** of the email which Victoria opened. _____ 1

d) What is Victoria's **email address**? _____ 2

e)

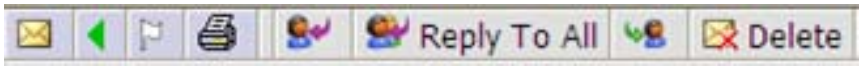

Victoria wants to **reply** back to the message Kevin sent her. Draw a circle around the button that she has to use.

2

END OF EXAMINATION PAPER