JUNIOR LYCEUM ANNUAL EXAMINATIONS 2006

Educational Assessment Unit - Education Division

FORM 2 **GEOGRAPHY** **TIME: 1 h 30 min**

Name : _____ **Class:** _____

N.B. Answer FIVE questions in all. Answer Question 1 and Question 2 that are both **compulsory**. Choose any THREE of questions 3, 4, 5 and 6. All questions carry equal marks (20). Write clearly.

1. **(compulsory)**

a.

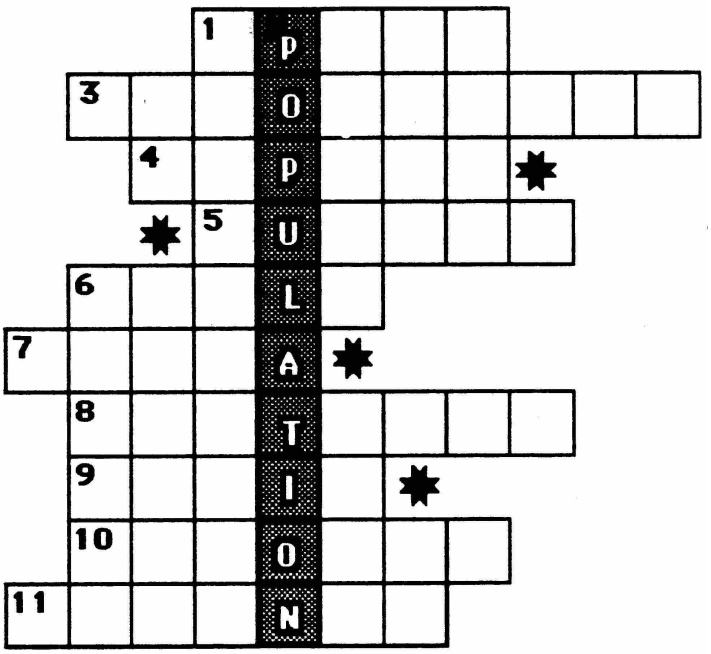

Figure 1 - Crossword Puzzle

Complete the crossword puzzle Figure 1. The answers should all be names of Mediterranean countries. (10 marks)

Clues:

1. The larger country in the *Iberian Peninsula*.
3. Serbia and Montenegro are also called so.
4. An island state in the Eastern Mediterranean.
5. If you go there you may be given some Turkish delight (*lakumja*).
6. Its capital city was founded by the Romans.
7. A country south of Malta, having a population density of only 3 persons per km^2.
8. Its capital is Lisbon. It touches the Atlantic, but it is Mediterranean in climate.
9. This is what the Syrians call their country.
10. The westernmost country of the Maghreb.
11. Its two most important neighbours are Syria and Israel.

b. Join these sentences by writing the letter of the HEADS near the proper TAILS. (10 marks)

	HEADS		TAILS
A	Many Sicilians migrate to		in large refugee camps.
B	Usually people move		are called tourists.
C	Thousands of Palestinians live		go to Spain to find work.
D	People who go abroad for pleasure		from the poorer countries.
E	Hundreds of Moroccans		northern Italy for work.

---

2. **(compulsory)**

a. Fill in with proper words: (6 marks)

In the _____ town of Milan, there are nearly 2 million _____. The Milanese have a high _____ of living, so that most families have at least one car. Added to this there are also large numbers of industrial _____ such as trucks or _____. With most of these vehicles on the streets of Milan, a huge amount of _____ is produced daily.

b. Answer the following questions briefly: (14 marks)

i. What does *consumer society* mean? _____

_____

ii. What is a wasteful society? _____

_____

iii. Which parts of the world have a consumer society? _____

_____

iv. Which parts of the world use less resources? _____

_____

v. Why do they not use so many resources? _____

_____

vi. Who are more wasteful, people of Southern Europe or people of North Africa?

_____

vii. Why is this so? _____

_____

N.B. Answer THREE of questions 3, 4, 5 and 6

3. a. Underline the FIVE *mountain ranges* that are near the Mediterranean Sea.

Atlas Mountains, *Himalayas,* *Appennines,* *Taurus Mountains,*

Dinaric Alps, *Andes,* *Rockies,* *Urals,*

Pyrenees *Drakensberg* (5 marks)

b. Write the names of FIVE *volcanoes* that are near the Mediterranean Sea.

_____ _____ _____

_____ _____ (5 marks)

c.

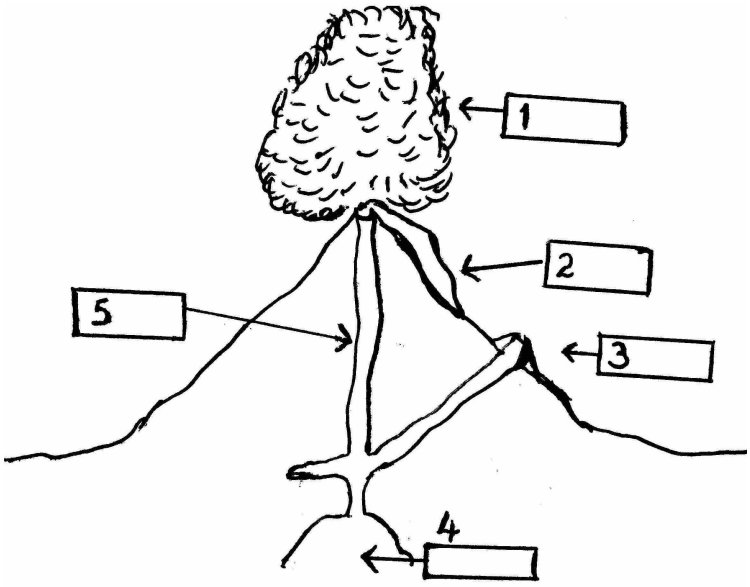

Figure 2: Cross section of a volcano

Here is Figure 2 that is a cross section of a volcano. Name the labels from 1 to 5.

1. _____ 2. _____ 3. _____

4. _____ 5. _____ (5 marks)

d. Write *I agree* or *I disagree* near the following statements: (5 marks)

i. The North Italian Plain, where there are many large towns, is sparsely populated.

_____.

ii. The population density in the Pyrenees is rather low. _____.

iii. Mountain villages are always to be found in valleys below the permanent snow-line.

_____.

iv. Avalanches occur mostly in spring when snow and ice begin to melt.

_____.

v. Pastoral farming is the growing of vegetables on flat land. _____.

---

4. a. Answer briefly: (12 marks)

i. Where is evaporation greatest: from the roof tank? From the farmer's cistern/tank (*giebja*)?; or from the geyser? _____

ii. During which season is the rate of evaporation greatest? _____

iii. During which season is the loss of water from trees least? _____

iv. There are several reasons to explain why valleys in Mediterranean lands are either dry or partly dry in summer. Name two of these. _____

_____

_____

v. During which season should Maltese farmers cover their cistern (*giebja*)? Why?

_____

_____

vi. Which of the five layers of rock found in Malta, is impermeable?

_____

b. Say how water can be properly used and managed. Give FOUR examples. (8 marks)

_____

_____

_____

_____

_____

_____

---

5. a. What are the instruments that measure i. *temperature* and ii. *air pressure* called? i. _____ ii. _____ (2 marks)

b. If you were a farmer in Malta, how would you solve each of the following problems? (10 marks)

i. Dry soil in summer _____

ii. Nowhere to store rainfall _____

iii. Strong winds _____

iv. How to grow summer crops in winter _____

v. Soil erosion with heavy rain showers _____

c.

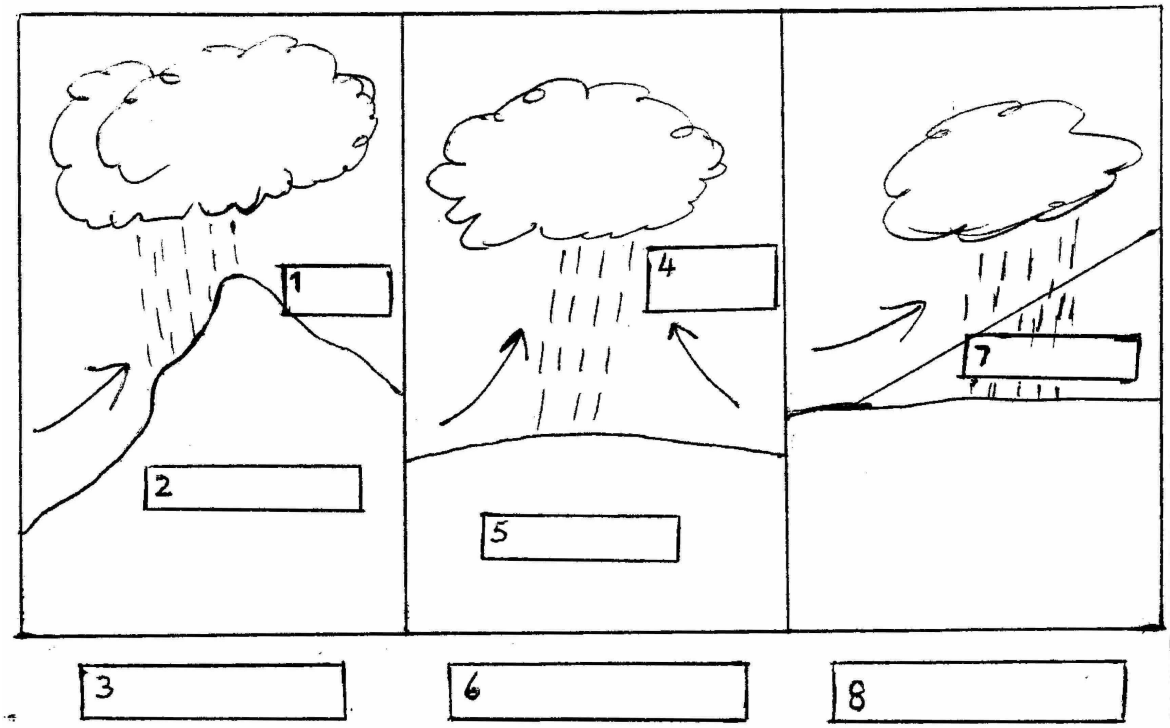

Figure 3: Three Types of Rainfall

Below is figure 3 showing Three Types of Rainfall. Fill in the 8 labels with the following words: (8 marks)

earth or ground *cold air* *relief or orographic rainfall*
cyclonic or frontal rainfall *rain shadow* *convectional currents*
mountain *convectional rainfall*

---

6. a.

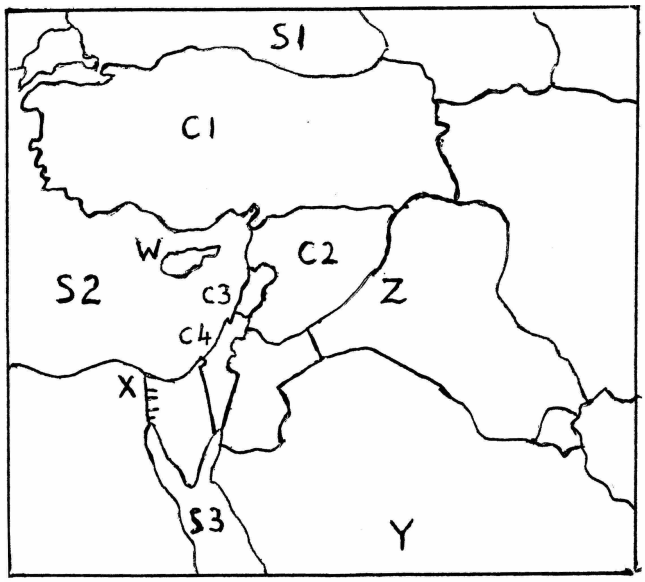

Figure 4: Map of the Middle East

Here is a map of the Middle East in Figure 4:

i. Name the *Countries* marked: C1_____ C2 _____

C3 _____ C4 _____

ii. Name the *Seas* marked: S1 _____ S2 _____

S3 _____

iii. By what letter of W , X, Y, Z are the following places marked on the map?

A. fertile crescent _____ B. Arabian Desert _____

C. Suez Canal _____ D. Cyprus _____ (11 marks)

b. Here is a list of 9 jobs. Write them down near the headings Primary, Secondary, or Tertiary industry: (9 marks)

loader, sewer, farmer, airline pilot, footballer, potter, miner, fisherman, confectioner

Primary Industry: _____ _____ _____

Secondary Industry: _____ _____ _____

Tertiary Industry: _____ _____ _____

----------*end of paper* ----------