JUNIOR LYCEUM ANNUAL EXAMINATIONS 2006

Educational Assessment Unit - Education Division

FORM 1 GEOGRAPHY TIME: 1 h 30 min

Name: _____ **Class:** _____

N.B. Answer all questions. Write clearly. You may use an extra paper for Question 8.

1. Look at the MAP in Figure 1 of Aston Newtown, near Birmingham in England, and then answer the following questions or choose the right answer from the brackets:

a. The Community Centre is on the (North, South, East West) of the Market Hall. (1)
b. Crocodile Works are to the (north-east, north-west, south-east, south-west) of the Bingo Hall. (1)
c. The Government Offices are to the (north-west, north-east, south-west, south-east) of Inkerman House. (1)
d. The (West, East, north-east, South) part of town has a wooded park with trees. (1)
e. The Market Hall is in grid square (7088, 7190, 7189, 7389). (1)
f. Crocodile Works are in grid square (7088, 7089, 7188, 7189). (1)
g. Which building is peculiar or unique in shape? _____

What shape is it? _____ (2)

h. What is the straight line distance between the centre of Market Hall and the centre of Bingo Hall? _____ (1)

i. The distance from Manton House to Saw Mills along Newbury Road, High Street, and Phillips Street is _____ (2)

j. The word "WORKS" shows us that this town is mostly (agricultural, residential, tourist resort, industrial). (1)
k. What sport do the girls practise there? _____ How do you know?

_____ (2)

l. One building in grid square 7290 tells us about a favourite pastime of the people of Aston Newtown. What is it? _____ (1)
m. The houses in Burlington Street are (fully detached villas, flats with no garden, terraced houses with one yard, terraced houses with front and backyard) (1)
n. The Car Park in High Street alone did not solve the parking problem. How was this problem solved? _____ (2)

o. What evidence is there in grid square 7387 that a wood or a forest is quite near?

_____ (2)

p. Judging by the pattern, shapes and distribution of the buildings and streets, Aston Newtown must be (50, 100, 500, 1000) years old. (2)
q. Aston Newtown is in the Midlands and far away from the sea. What building in grid squares 7189 and 7190 proves this? _____ (2)

2. These notes include some of the latest information about AIR MALTA. Fill in the blanks with the words chosen from the following list to complete the write-up.

LIST : *hangars, destinations, schedule, air carrier, Luqa, companies, hotels, 1 April 1974, Rome, leased, passengers, aims*

Air Malta is Malta's national _____. It was formed by a resolution of Malta's Parliament in 1973, but started flying operations on _____. The _____ of Air Malta are to establish, maintain, develop and operate air transport services to and from Malta by means of carriage of _____, freight and mail in order to serve Malta's national interest. Air Malta's Headquarters are at _____, and its home airport is Malta International Airport. At Luqa are large _____ in which aeroplanes are overhauled for good maintenance.

In 1973 Air Malta had only two Boeing 720 Bs, _____ (hired) from Pakistan International Airways. Today Air Malta owns 4 Airbus A320s, 5 Airbus A 319, and 5 Boeing 737-300. The first _____ served by Air Malta were London, Birmingham, Manchester, _____, Frankfurt, Paris, and Tripoli. Its _____ now serves around 50 destinations in Europe, North Africa and the Eastern Mediterranean. Air Malta owns two major _____ in Malta as well as various subsidiary _____. (12)

3. a. Here is a list of TEN products. Near each one of them write the means of transport normally used for it from either: SEA; AIR, or BOTH (10)

	product	**transport**			**product**	**transport**
i	coal			vi	newspapers	
ii	cranes			vii	computer parts	
iii	cameras			viii	cement	
iv	watches			ix	freezers	
v	trucks			x.	meat	

b. In which year was the European Union started? _____ (1)
c. How many countries are full members of the European Union? _____ (1)
d. In which year did Malta join the European Union? _____ (1)
e. Mention two countries that have applied to join the European Union?
_____ _____ (2)
f. Why cannot Brazil ever become a member of the European Union?
_____ (1)

4.

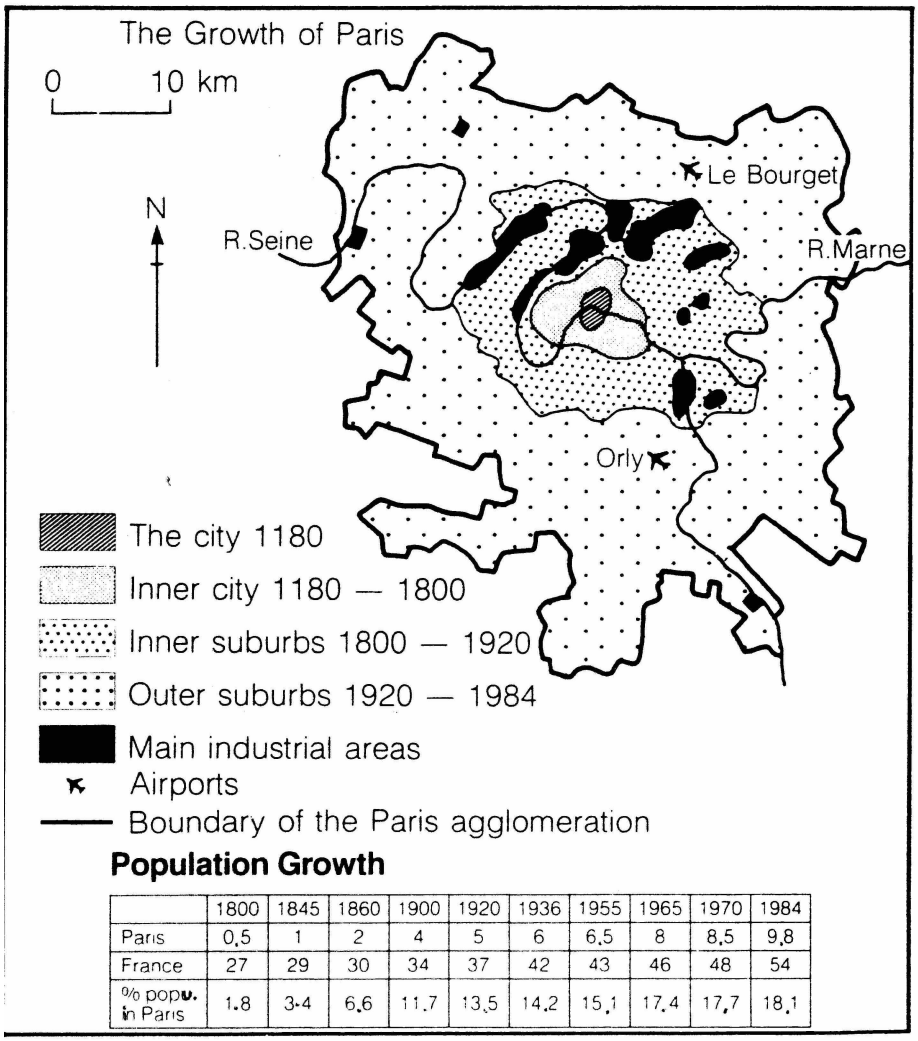

Figure 2: Map of Paris

Here is Figure 2 : MAP OF PARIS, which shows us how Paris, the capital city of France, grew over the years. Below is a table showing the population of Paris and France in millions of people during selected years. Study the map and table and answer the following questions or choose the right answer: (10)

Population Growth

	1800	1845	1860	1900	1920	1936	1955	1965	1970	1984
Paris	0,5	1	2	4	5	6	6,5	8	8,5	9,8
France	27	29	30	34	37	42	43	46	48	54
% popu. in Paris	1.8	3.4	6,6	11.7	13,5	14,2	15,1	17,4	17,7	18,1

a. The city of Paris was very small in (1800, 1920, 1180, 1500).

b. There were (1, 2, 8, 9.8) million people in Paris in 1800.

c. The population of France in 1984 was (43, 46, 48, 54) million people.

d. The main industrial areas of Paris are in the (city, inner city, inner suburbs, outer suburbs).

e. There are two international airports in Paris. They are both in the (city, outer suburbs, inner suburbs, inner city).

f. Greater Paris, including the outer suburbs, is about (25, 50, 100, 200) kilometres across.

g. The Central Business District (CBD) of Paris is in the (city, inner city, inner suburbs, outer suburbs).

h. Give one reason why Paris never had any great problem for water.

_____

i. In what year did the population of Paris reach 5 million? _____

j. The largest part of Paris is the Outer Suburbs. It is mostly (industrial, residential, recreational, business) area.

5.

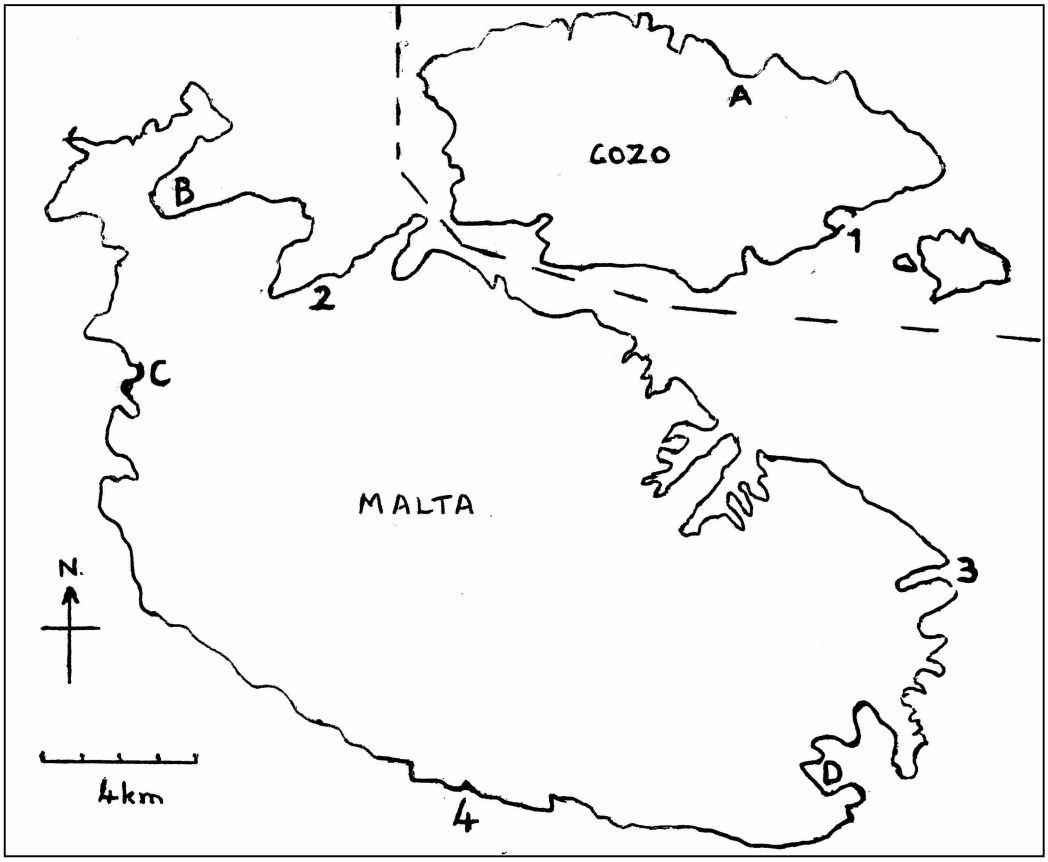

Figure 3: Map of the Maltese Islands

Here is figure 3: Map of the Maltese Islands, showing 4 sandy bays and 4 rocky bays that are very popular. Name them in the blank spaces near their proper number or letter: (8)

Sandy Bays		**Rocky Bays**	
A	_____	1	_____
B	_____	2	_____
C	_____	3	_____
D	_____	4	_____

6. Here are twelve KEY WORDS you have learned in Geography. Write them near their proper meaning below: (12)

KEY WORDS: - *archipelago, atlas, eastings, compass, origin, freight, convenience shops, residential areas, atmospheric pressure, fossil, cash crops, lampara*

key words **meanings**

a. _____ place where a journey or voyage starts.

b. _____ imaginary vertical grid lines on Ordnance Survey Maps.

c. _____ cargo or goods transported from one place to another.

d. _____ vegetables and fruit that earn a lot of money when sold.

e. _____ remains of old dead things that have turned to rock.

f. _____ a group of nearby islands.

g. _____ a fishing method where light is used to attract fish.

h. _____ the weight of the air as measured by a barometer.

i. _____ place where people have their homes.

j. _____ a book of maps.

k. _____ place where we can buy things of daily use.

l. _____ the instrument that shows us the directions.

7. Write TRUE or FALSE near each of the following ten statements: (10)

a. Malta is made up of only volcanic igneous rock. _____
b. Geologists call the ancient Mediterranean Sea, Tethys Sea. _____
c. There are five major layers of rock in the Maltese Islands. _____
d. The Upper Coralline Limestone can break into large blocks. _____
e. Greensand is called *Franka* in Maltese. _____
f. Geology is the study of the universe and the stars. _____
g. Clay is a very permeable type of rock. _____
h. The Upper Coralline Limestone is the oldest rock in Malta and Gozo. _____
i. Lower Coralline Limestone is crushed into spalls for concrete. _____
j. Malta's Great Fault is also called the Victoria Lines Fault. _____

8. Write a paragraph about ONE of the following: (8)

either: The Physical and Human Inputs in Farming

or : The Importance for Fishing of the Fishing Grounds around the Maltese Islands in the Central Mediterranean.

_____

_____

_____

_____

_____

_____

_____

_____

_____

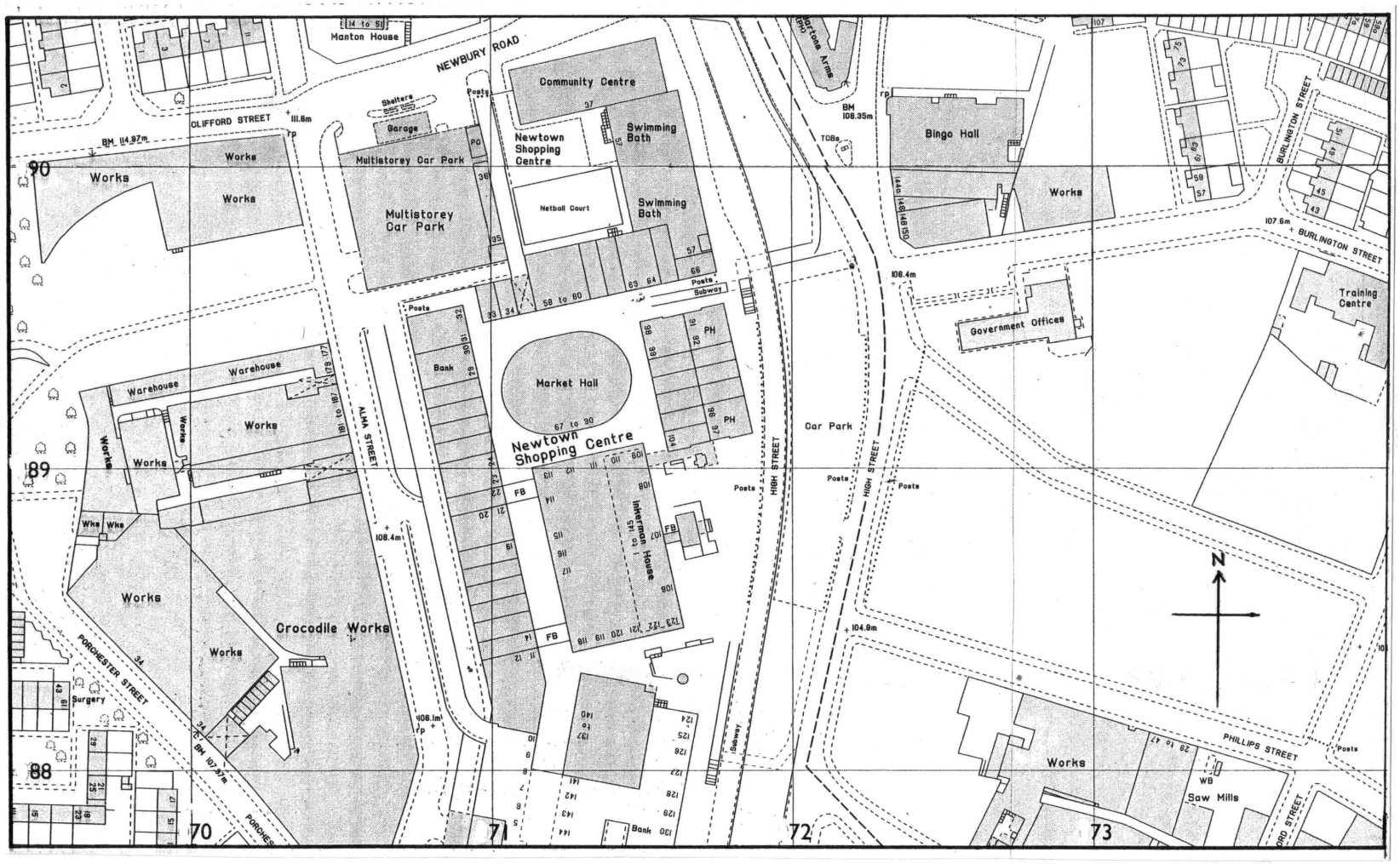

Figure 1 for Question 1: Map of Aston Newtown

Scale 6 cm = 1 km or 6 mm = 100 m.