JUNIOR LYCEUM ANNUAL EXAMINATIONS 2004

Educational Assessment Unit - Education Division

FORM 1 **GEOGRAPHY** **TIME: 1 hr 30 mins**

Name: _____ **Class:** _____

N.B. Answer all questions. Write clearly and write your name and class if you use any other paper.

1.

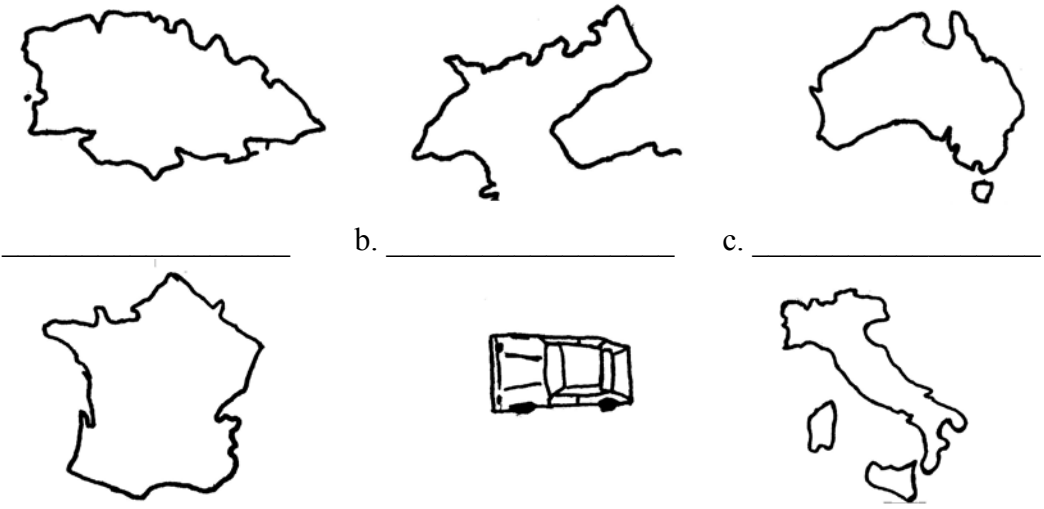

Figure 1: Shapes

Figure 1 includes shapes of five places and one object as seen from above. Name them in the space provided under each: (6 marks)

a. _____ b. _____ c. _____

d. _____ e. _____ f. _____

2. What mode (or type) of transport is best suited for the following journeys? (6 marks)

a. To bring precious diamonds from Holland. _____
b. From Malta to Gozo. _____
c. From Mosta to Zabbar. _____
d. To bring large objects by sea. _____
e. To catch and bring over fish. _____
f. From Rome to Naples. _____

3. Six out of these fifteen places are proper landforms. Underline them. (6 marks)

road,	valley,	scarp,	trees,	plateau,
garden,	hill,	cliff,	fault,	footpath,
drive-in,	motorway,	ocean,	runway,	railway

4.

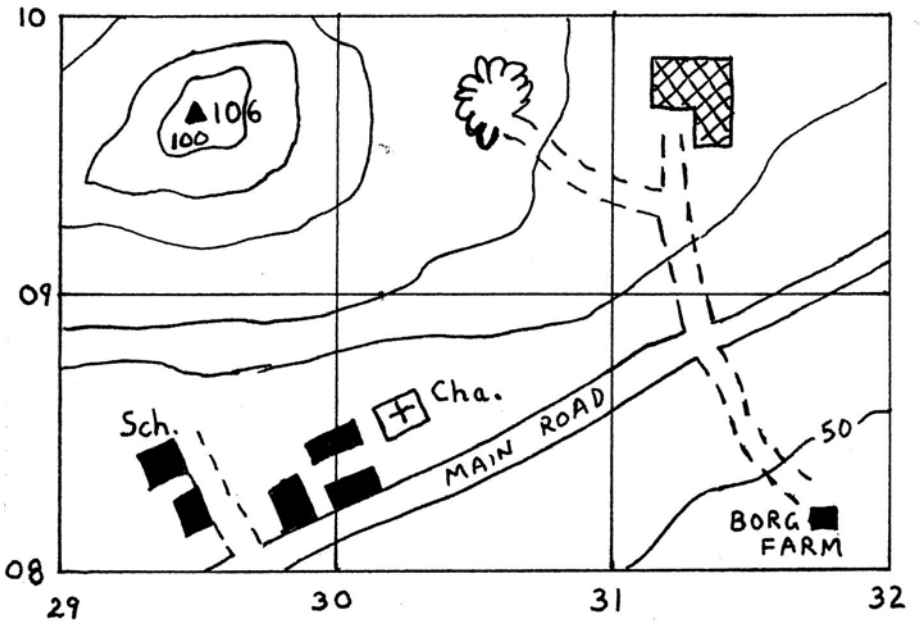

Fig. 2 Map

Look at the map Figure 2 below and answer the following questions: (18 marks)

a. How high is the hill? _____ metres
b. In which grid square is it? _____
c. What economic activity is carried on in grid square 3009? _____
d. In which grid square is the factory? _____
e. What is the contour interval in metres? _____ metres
f. Which building is in the lowest place of the map? _____
g. Is Main Road steep? _____
h. How do you know? _____
i. In which grid square do most of the children of the village stay during the day?

_____

j. Which is the highest above sea level: the Chapel; the factory; or the quarry?

_____

k. What is the straight line distance in metres between the hilltop and the school if 1 cm represents 200 metres on the ground? _____
l. What is the distance along the roads from the school to Borg Farm, if 1 cm represents 200 metres on the ground? _____
m. Give the compass direction:

i. The factory is on the _____ of the quarry, but the quarry is on the _____ of the factory.
ii. The school is on the _____ of the factory, but the factory is on the _____ of the school.
iii. Borg Farm is to the _____ of the hilltop, but the hilltop is to the _____ of Borg Farm.

5. Match the following words with the proper meaning or sentence. (12 marks)

CBD,	built-up area,	Mgarr,	urban settlement,
linear settlement,	isolated,	rural settlement,	high-order goods,
nucleated,	hamlet,	pedestrian precincts,	Victoria (Rabat)

a. A village made up of houses mostly built along a main road _____
b. A very small village of just a few farm houses _____
c. A village where houses are closely spaced, generally around a central church _____
d. A farmhouse that stands alone in the country _____
e. Villages that have merged into each other _____
f. A Maltese village that is still surrounded by fields _____
g. A village that is still surrounded by fields _____
h. A large town _____
i. The largest town in Gozo _____
j. Streets reserved for persons on foot, not for cars _____
k. Area in town where there are many offices and shops _____
l. Jewellery, computers, cars, and fashion wear are such things _____

6.

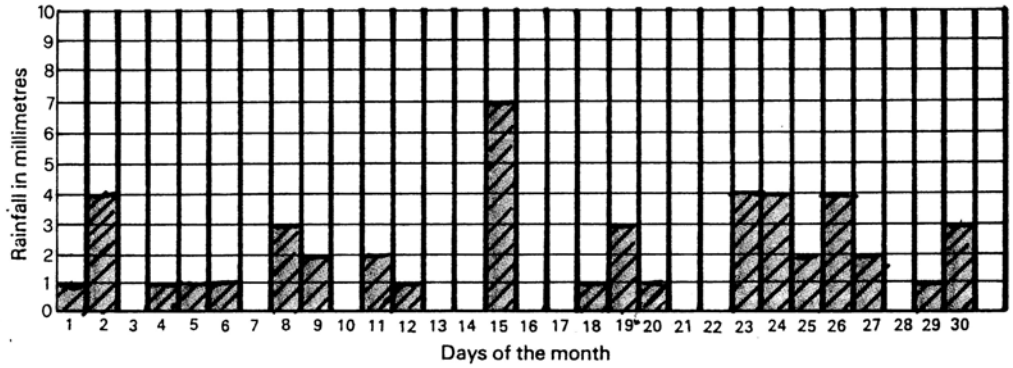

Figure 3 : Record of rain for one month

Look at Figure 3, that is the record of rain which fell in one month, then answer the following questions: (10 marks)

a. Which day of the month had the heaviest rain? _____
b. How many millimetres were recorded for this day? _____
c. How many rainy days were there during this month? _____
d. How many rainless days were recorded for the month? _____
e. Calculate the total rain for the month. _____

7. Here are nine statements on pollution and the environment. State whether these actions are GOOD or BAD for our environment. (9 marks)

a. Dumping untreated sewerage into the sea. _____
b. Factories let chemicals into nearby rivers. _____
c. Treating sewerage for the production of humus and water for irrigation. _____
d. Reducing the capacity of flash toilets not to waste water. _____
e. Closing the water tap after use. _____
f. Using public transport as much as possible._____

g. Leaving electrical lights and appliances on when not present or in use.
_____

h. Oil tankers cleaning their large tanks out at sea. _____

i. Using less wrapping and packaging for products and re-using them as much as possible. _____

8. In one sentence or phrase, say what each of the following means: (12 marks)

a. Perennials _____

b. Annuals _____

c. *Raba` baghli* _____

d. *Raba` saqwi* _____

e. market gardening _____

f. dairy farmer _____

9. Answer the following questions briefly: (21 marks)

a. Name TWO types of rock in Malta. _____ _____ (2)

b. What is the soil that is formed from the Upper Coralline Limestone called? _____ (1)

c. On what type of rock was Mellieha built? _____ (1)

d. Why are dairy farms important in Malta? _____ (1)

e. Which are the 2 main weather inputs that are essential to Maltese farming system? _____ _____ (2)

f. Give one reason why agricultural land has decreased in Malta. _____ _____ (1)

g. During which season are *lampuki* mostly caught? _____ (1)

h. Give ONE reason why fish farming is practised. _____ _____ (1)

i. What type of buildings can be found at Marsa Industrial Estate? _____ (1)

j. Name three industrial estates. _____ _____ _____ (3)

k. What is the place where ships are repaired or built called? _____ (1)

l. For the Maltese people, where are *exported goods* produced? _____ (1)

m. How many countries are members of the European Union? _____ (1)

n. Mention TWO countries, other than Malta, that are members of the European Union. _____ _____ (2)

o. From which country do most tourists come to Malta? _____ (1)

p. Why is tourism called an *invisible export*? _____ _____ (1)