Coimisiún na Scrúduithe Stáit
State Examinations Commission

LEAVING CERTIFICATE EXAMINATION, 2015

WRITE YOUR EXAMINATION NUMBER HERE ☛

MUSIC – ORDINARY LEVEL
COMPOSING (100 marks)
THURSDAY 18 JUNE – AFTERNOON 3.15–4.45

CENTRE STAMP

FOR THE EXAMINER

Total marks

QUESTION	MARK			
1				
2				
3				
4				
5				
6				
TOTAL				
GRADE				

INSTRUCTIONS TO CANDIDATES

- *Write your examination number in the box above.*
- *Answer the questions in the spaces provided in this answer book.*
- *Use the blank staves throughout the answer book for roughwork.*

1. Total of end of page totals	
2. Aggregate total of all disallowed questions	
3. Total mark awarded (1 minus 2)	

ROUGH WORK

Answer TWO questions – ONE from Section A (Melody Composition) and ONE from Section B (Harmony)

SECTION A – MELODY COMPOSITION (40 marks)

Answer ONE QUESTION ONLY *in this section*: Q1 *or* Q2 *or* Q3.

Q.1 CONTINUATION OF A GIVEN OPENING

Answer (a) *and* (b).

(a)

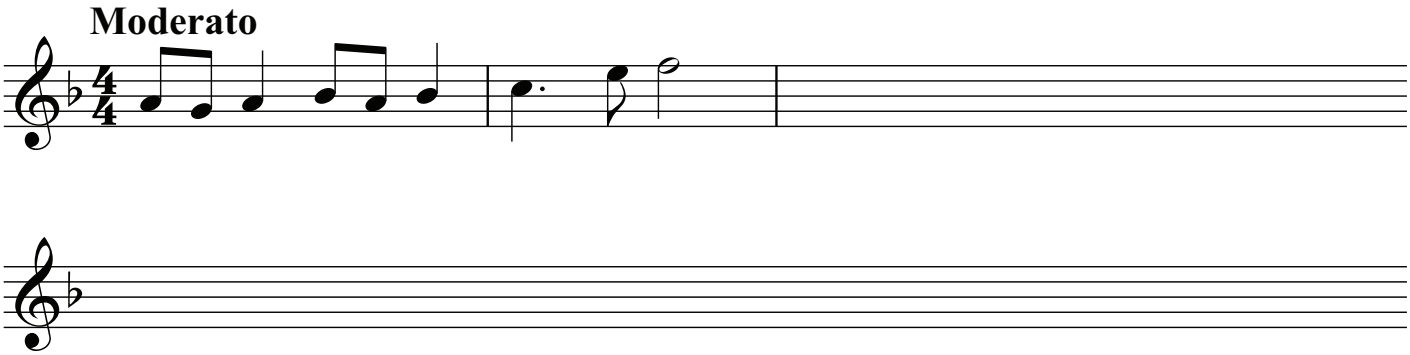

• Continue the given opening to make an eight-bar melody, ending on the keynote, that is, doh.

• Add appropriate phrasing and expression marks to the melody.

• Choose a suitable instrument for your melody from the following list:

❒ violin ❒ flute ❒ oboe ❒ trumpet

AND

(b)

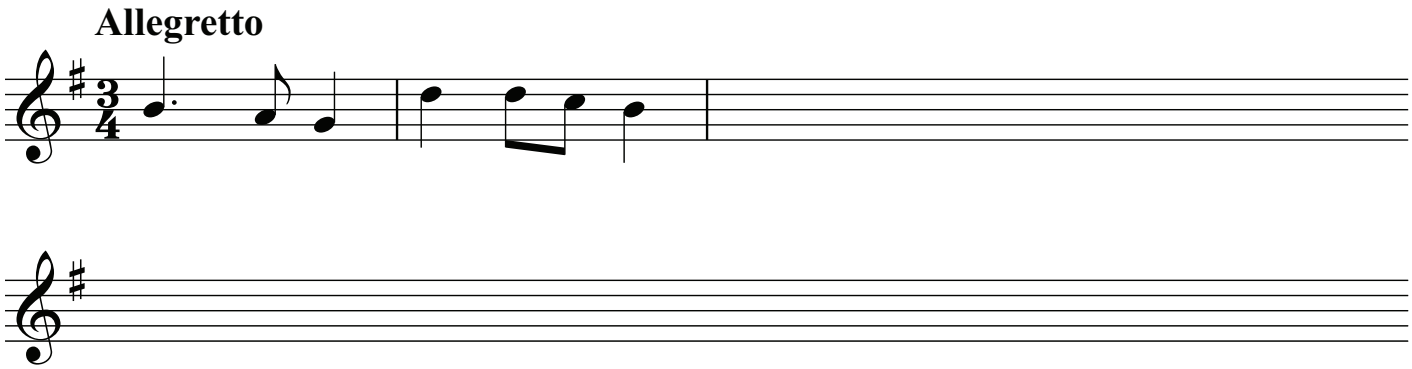

• Continue the given opening to make an eight-bar melody, ending on the keynote, that is, doh.

• Add appropriate phrasing and expression marks to the melody.

• Choose a suitable instrument for your melody from the following list:

❒ descant recorder ❒ trumpet ❒ violin ❒ clarinet

(40)

Q.2 SETTING MUSIC TO A GIVEN TEXT

Answer (a) *and* (b).

Here is an extract from the poem *Auguries of Innocence* by William Blake.

God appears and God is Light
To those poor souls who dwell in Night,
But does a Human Form display
To those who dwell in realms of Day.

(a)

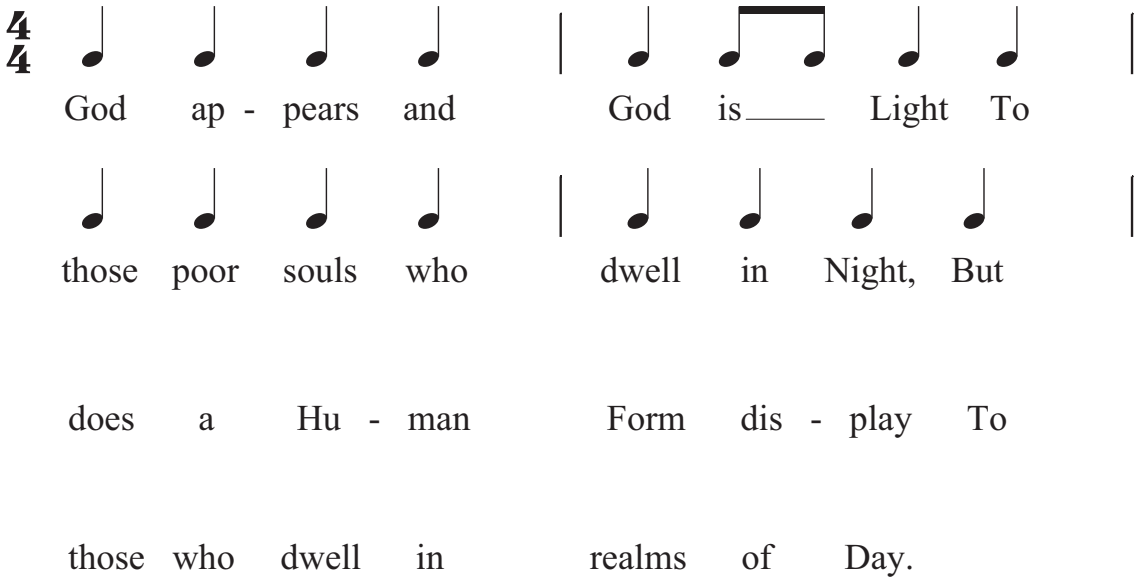

• The first two lines have been set to a rhythm. Compose a rhythm to fit the remaining words.

(b)

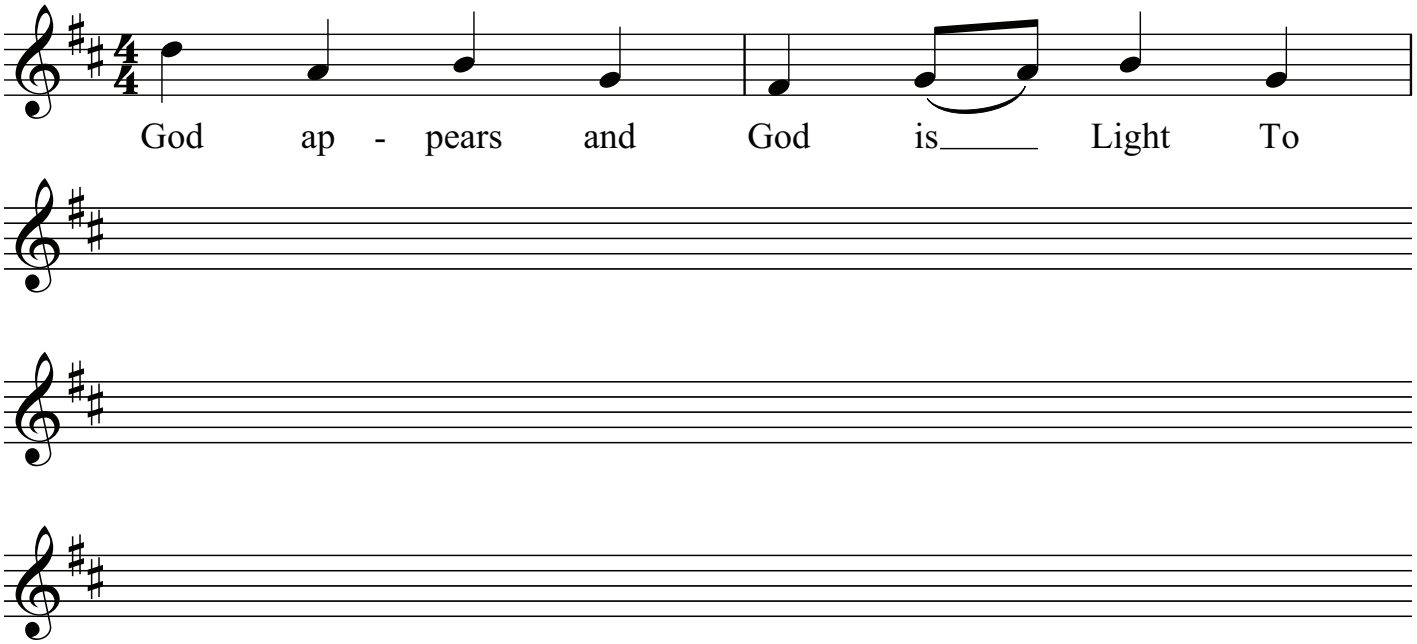

• USING THIS RHYTHM, continue the opening below to make a melody of eight bars.
• End on the keynote, that is, doh.
• Write the words under the notes.
• Add appropriate phrasing and expression marks to the melody.

(40)

Q.3 COMPOSING TO A GIVEN DANCE RHYTHM OR METRE OR FORM

Answer (a) *and* (b).

(a)

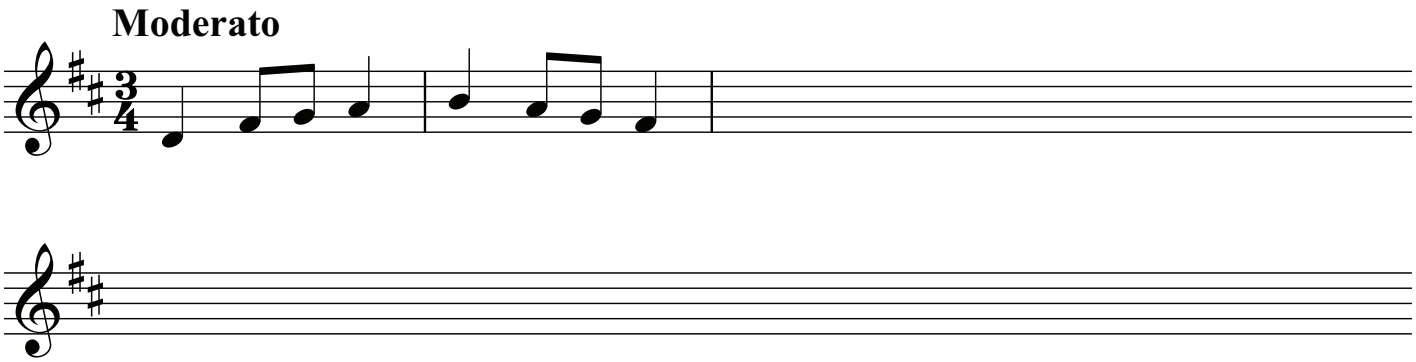

• Study this opening of a waltz.

• Continue the given opening to make an eight-bar melody, ending on the keynote, that is, doh.

• Add appropriate phrasing and expression marks to the melody.

• Choose a suitable instrument for your melody from the following list:

❒ clarinet ❒ violin ❒ flute ❒ descant recorder

AND

(b)

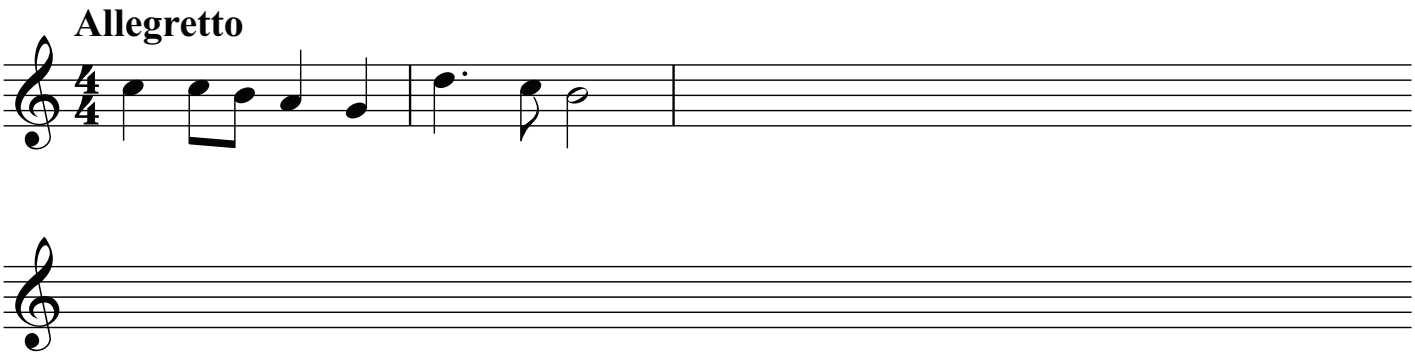

• Study this opening of a march.

• Continue the given opening to make an eight-bar melody, ending on the keynote, that is, doh.

• Add appropriate phrasing and expression marks to the melody.

• Choose a suitable instrument for your melody from the following list:

❒ oboe ❒ trumpet ❒ violin ❒ horn

(40)

SECTION B – HARMONY (60 marks)

Answer ONE QUESTION ONLY *in this section*: Q4 *or* Q5 *or* Q6

Q.4 COMPOSING MELODY AND BASS NOTES FROM A SET OF CHORDS

PREPARATORY WORK

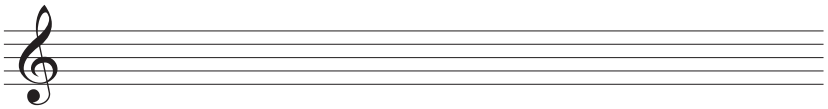

• Write out the scale of C major on the stave below:

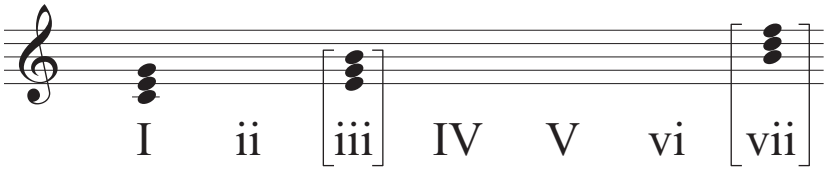

• Plot the chords available in this key (I, ii, IV, V and vi) either in the chord bank grid *or* on the stave below. The first chord is given.

Notes of chord	G E C		B G E				F D B
Chord symbol	C		Em				Bdim
Roman numeral	I	ii	iii	IV	V	vi	vii

ROUGH WORK

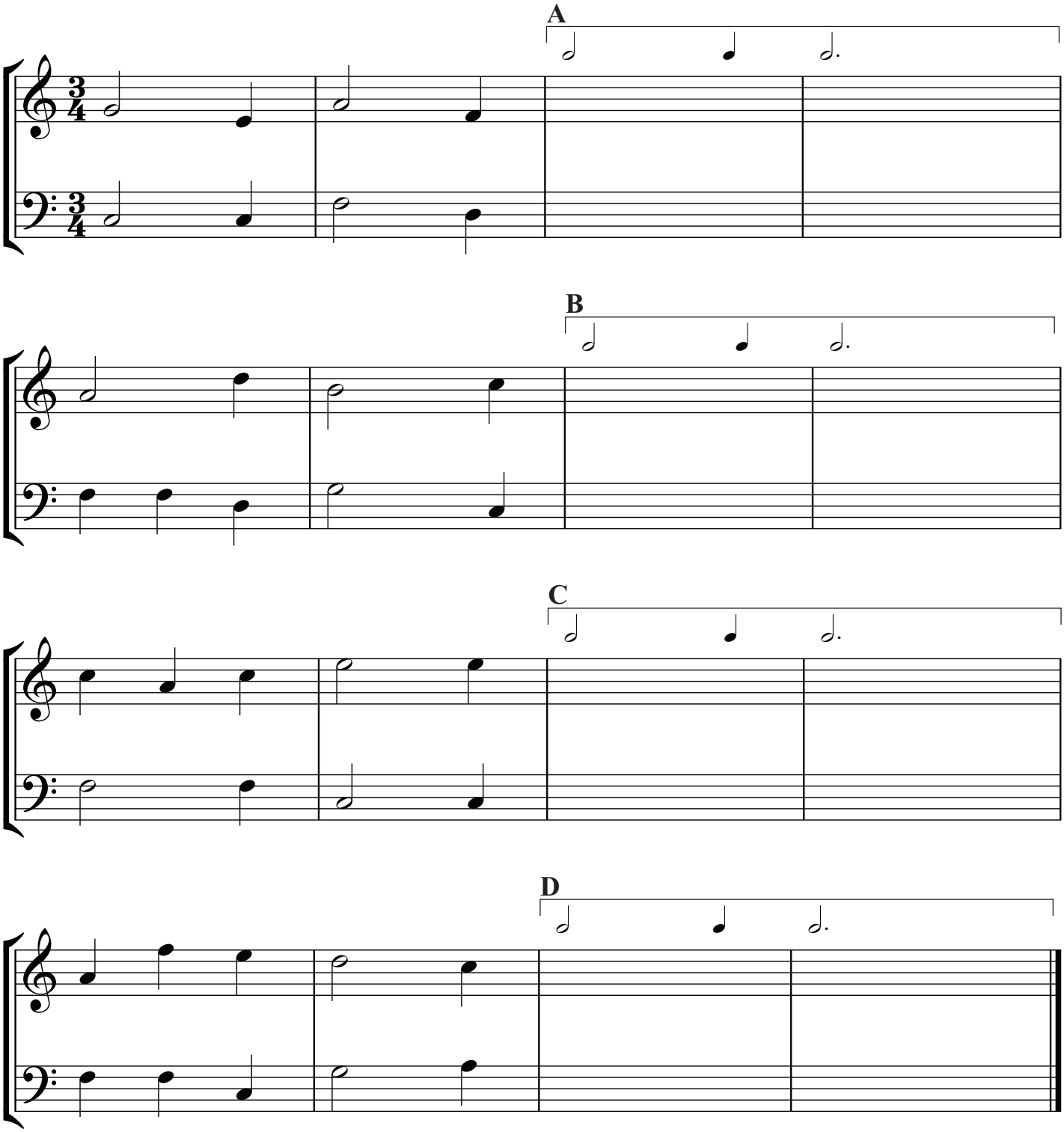

• Study the piece of music below.

• Using the given rhythms, add melody and bass notes to complete each phrase with cadence and approach chords as follows:

(i) At A, an IMPERFECT cadence with approach chord (vi—IV—V)

(ii) At B, a PLAGAL cadence with approach chord (vi—IV—I)

(iii) At C, an INTERRUPTED cadence with approach chord (IV—V—vi)

(iv) At D, a PERFECT cadence with approach chord (ii—V—I)

(60)

Q.5 ADDING BASS NOTES AND CHORD INDICATIONS AT CADENCE POINTS

PREPARATORY WORK

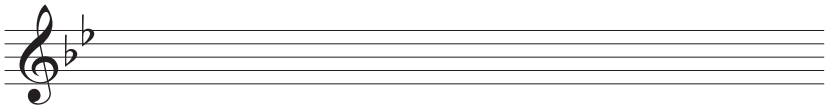

• Write out the scale of B♭ major on the stave below:

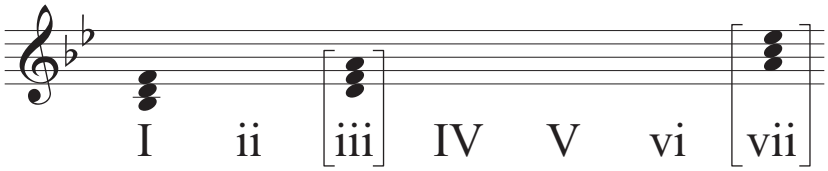

• Plot the chords available in this key (I, ii, IV, V and vi) either in the chord bank grid *or* on the stave below. The first chord is given.

Notes of chord	F D B♭		A F D				E♭ C A
Chord symbol	B♭		Dm				Adim
Roman numeral	I	ii	iii	IV	V	vi	vii

ROUGH WORK

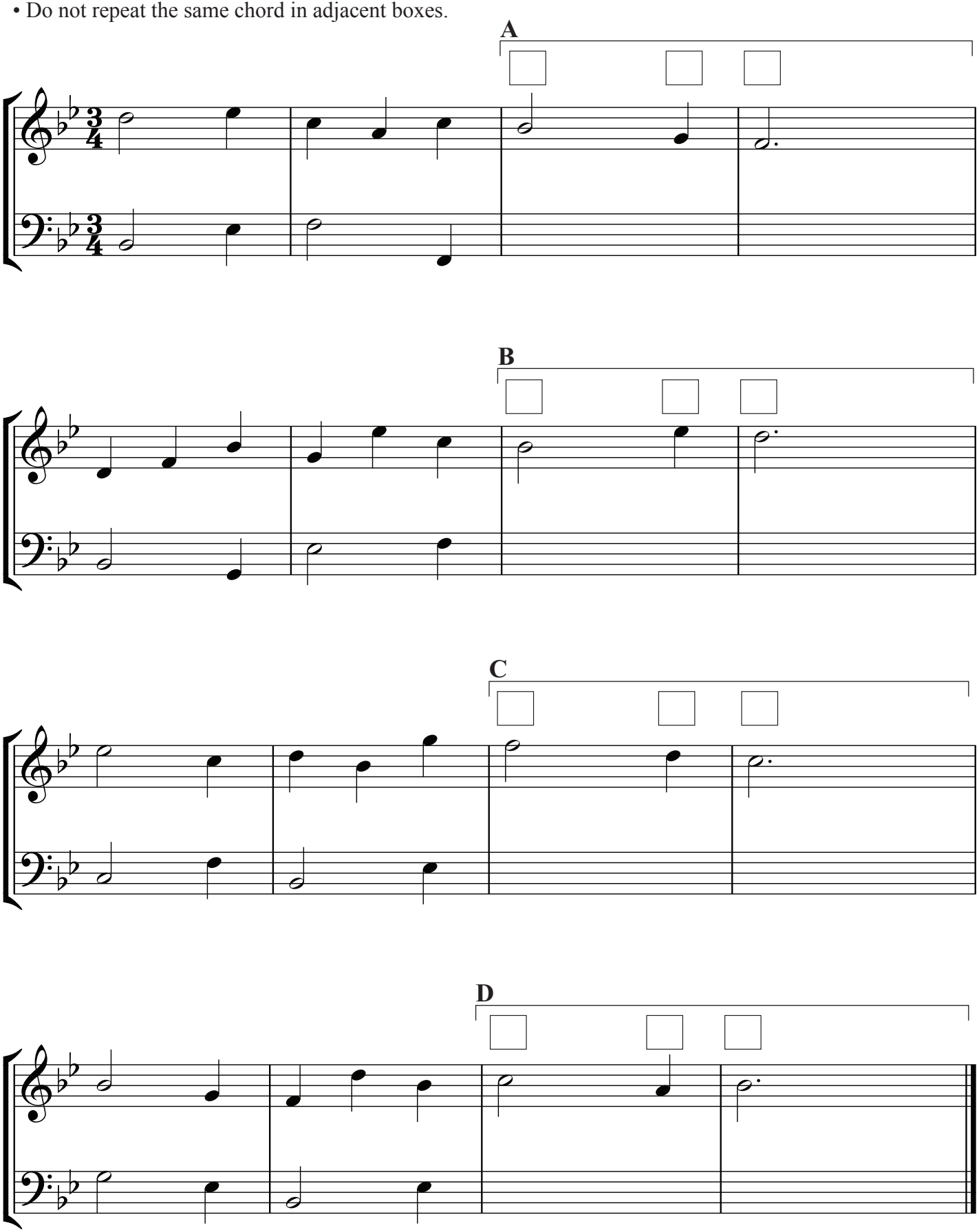

- Study the piece of music below.
- Add suitable bass notes and chord indications to complete the cadences at A, B, C and D.
- You may use either chord symbols *or* Roman numerals, but not both.
- Do not repeat the same chord in adjacent boxes.

(60)

Q.6 ADDING DESCANT NOTES AND CHORD INDICATIONS AT CADENCE POINTS

PREPARATORY WORK

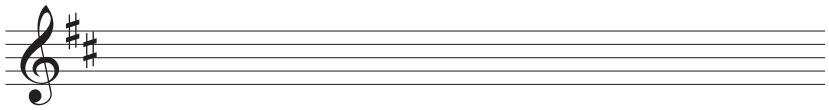

• Write out the scale of D major on the stave below:

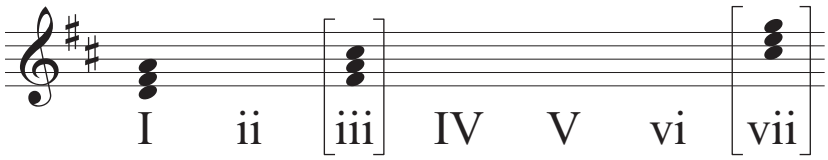

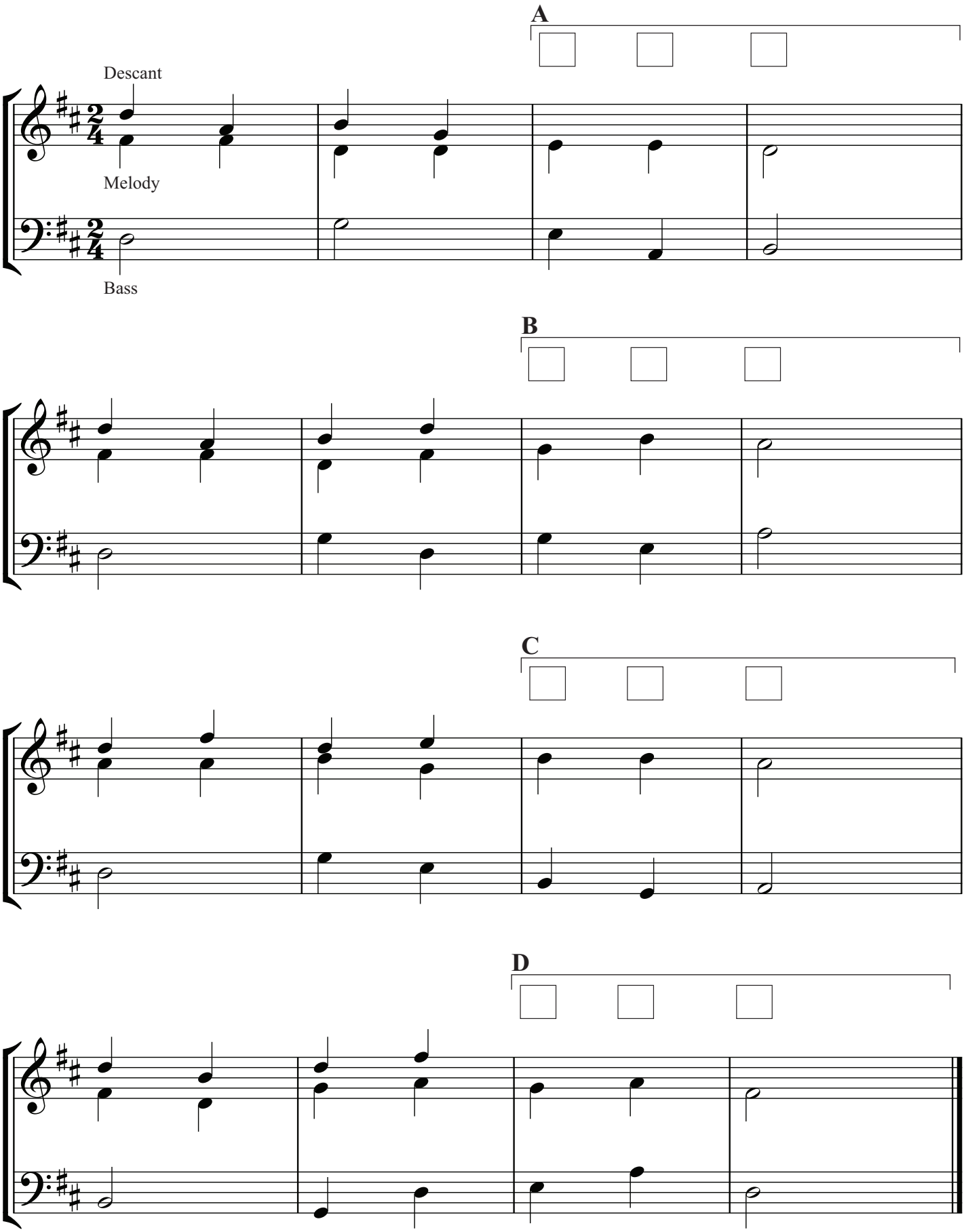

• Plot the chords available in this key (I, ii, IV, V and vi) either in the chord bank grid *or* on the stave below. The first chord is given.

Notes of chord	A F♯ D		C♯ A F♯				G E C♯
Chord symbol	D		F♯m				C♯dim
Roman numeral	I	ii	iii	IV	V	vi	vii

ROUGH WORK

• Study the piece of music below.

• Complete the phrase endings by adding suitable chords and descant notes at A, B, C and D.

• You may use either chord symbols *or* Roman numerals, but not both.

(60)

ROUGH WORK

ROUGH WORK

ROUGH WORK

ROUGH WORK

BLANK PAGE