Coimisiún na Scrúduithe Stáit
State Examinations Commission

LEAVING CERTIFICATE EXAMINATION, 2010

WRITE YOUR EXAMINATION NUMBER HERE ☛

MUSIC – ORDINARY LEVEL
COMPOSING (100 marks)
THURSDAY 24 JUNE – AFTERNOON 3.15–4.45

STAMPA AN IONAID
(Centre Stamp)

DON SCRÚDAITHEOIR

Móriomlán na marcanna

CEIST	MARC			
1				
2				
3				
4				
5				
6				
IOM				
GRÁD				

INSTRUCTIONS TO CANDIDATES

- *Write your examination number, as required, in the box above.*
- *Answer the questions in the spaces provided in this question-answer book.*
- *You may use the spaces in the middle and at the end of the question-answer book for rough work.*

1. Total of end of page totals	
2. Aggregate total of all disallowed questions	
3. Total mark awarded (1 minus 2)	

BLANK PAGE

Answer TWO questions – ONE from Section A (Melody Composition) and ONE from Section B (Harmony)

SECTION A – MELODY COMPOSITION (40 marks)

Answer ONE QUESTION ONLY *in this section*: Q1 *or* Q2 *or* Q3. *Note that both Q1 and Q3 contain two sections*.

Q.1 CONTINUATION OF A GIVEN OPENING

In the case of both (a) *and* (b),

• Continue the given opening to make an eight-bar melody, ending on the keynote, that is, doh.

• Add appropriate phrasing and expression marks to the melody.

• Choose a suitable instrument for each of your melodies from the list given.

(a)

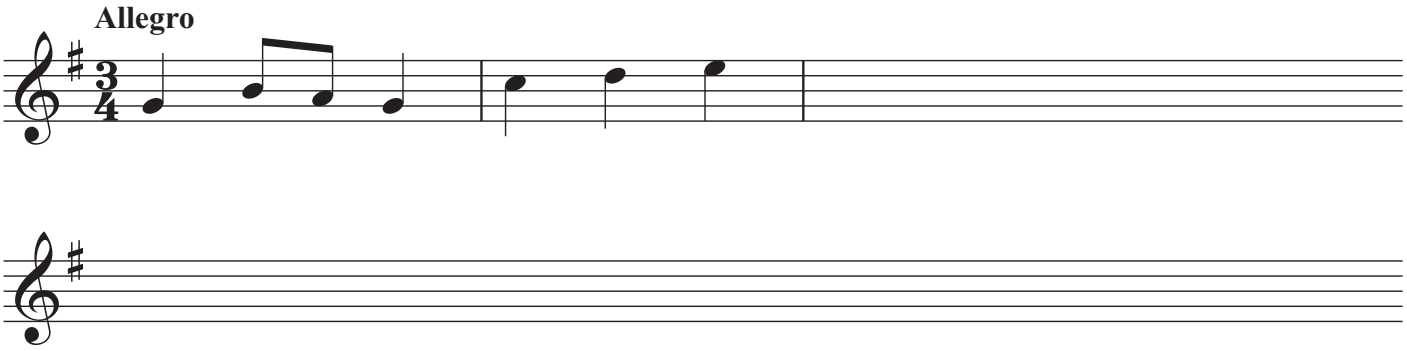

❒ clarinet ❒ flute ❒ violin ❒ trumpet

AND

(b)

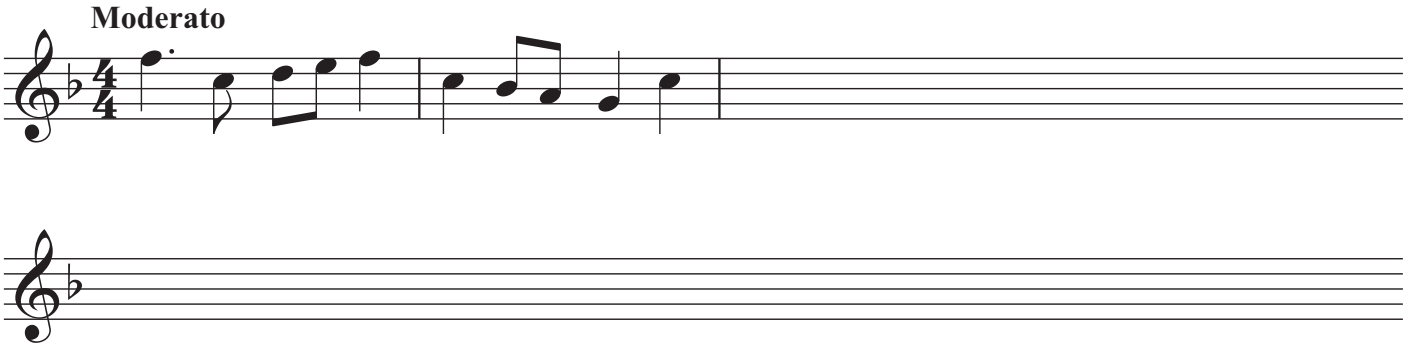

❒ trumpet ❒ violin ❒ oboe ❒ clarinet

(40)

Q.2 SETTING MUSIC TO A GIVEN TEXT

Here is an extract from *How Doth The Little Crocodile* . . . by Lewis Carroll:

How doth the little crocodile

Improve his shining tail,

And pour the waters of the Nile

On every golden scale.

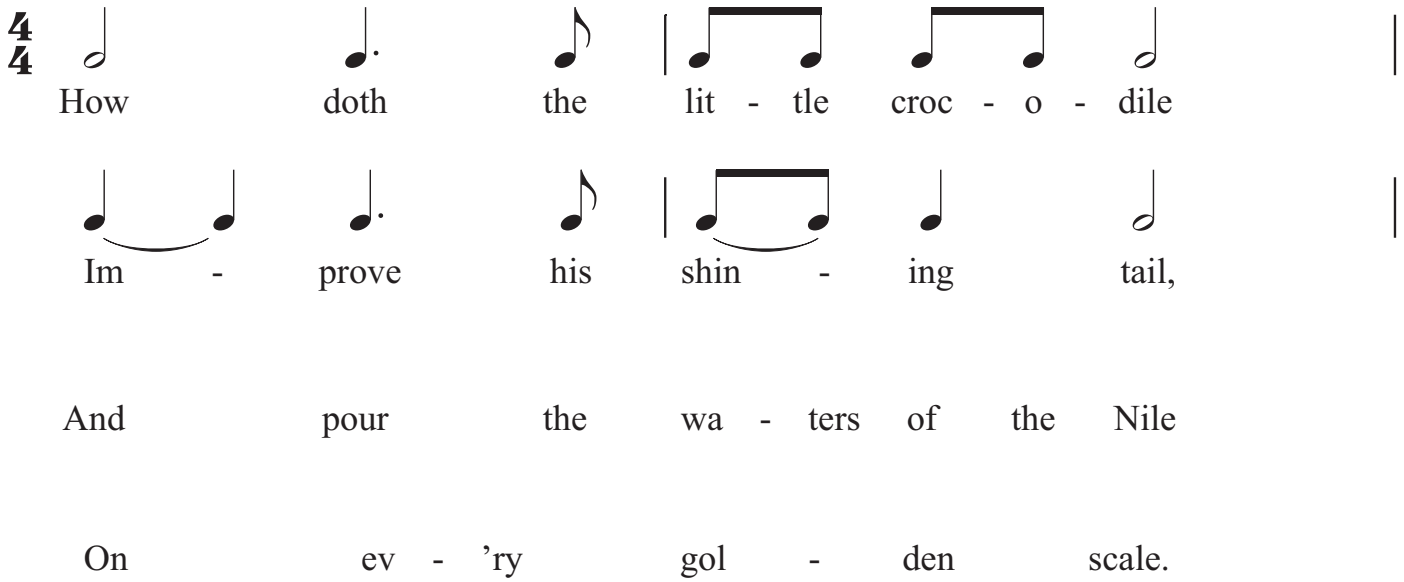

• The first two lines have been set to a rhythm. Compose a rhythm to fit the remaining words.

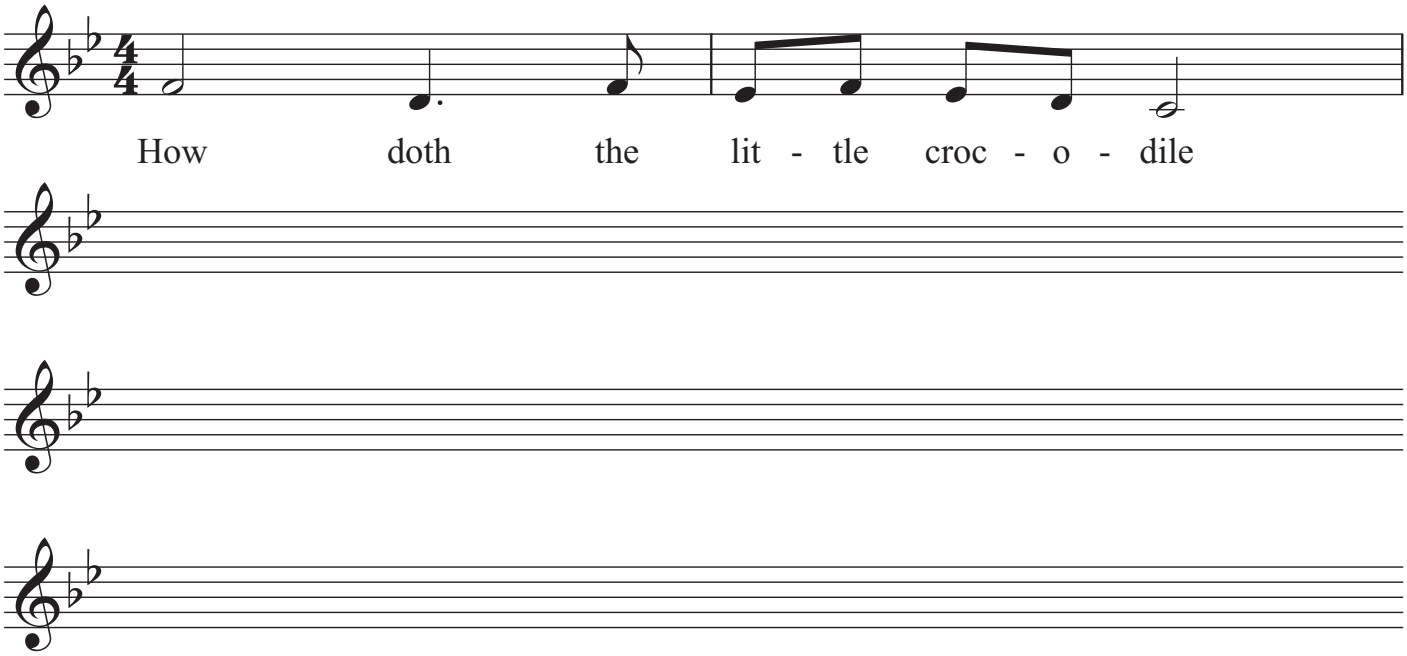

• Using this rhythm, compose a melody of eight bars, beginning as indicated and ending on the key note, that is, doh.

• Add appropriate phrasing and expression marks to the melody.

(40)

Q.3 COMPOSING TO A GIVEN DANCE RHYTHM OR METRE OR FORM

Answer (a) *and* (b).

(a)

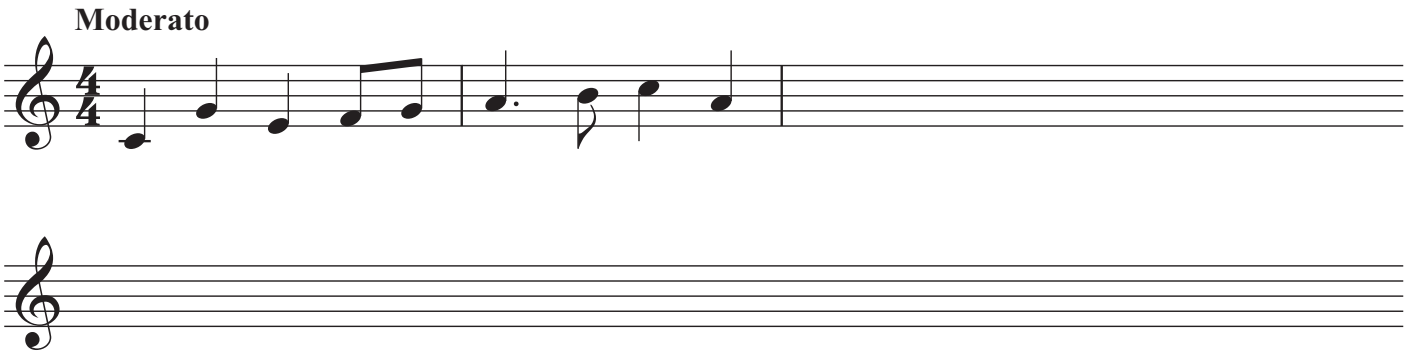

Study this opening of a march.

• Complete the first phrase.

• Compose an answering phrase, ending on the keynote, that is, doh.

• Add appropriate phrasing and expression marks to the melody.

• Choose a suitable instrument for your melody from the following list:

❒ descant recorder ❒ violin ❒ flute ❒ trumpet

AND

(b)

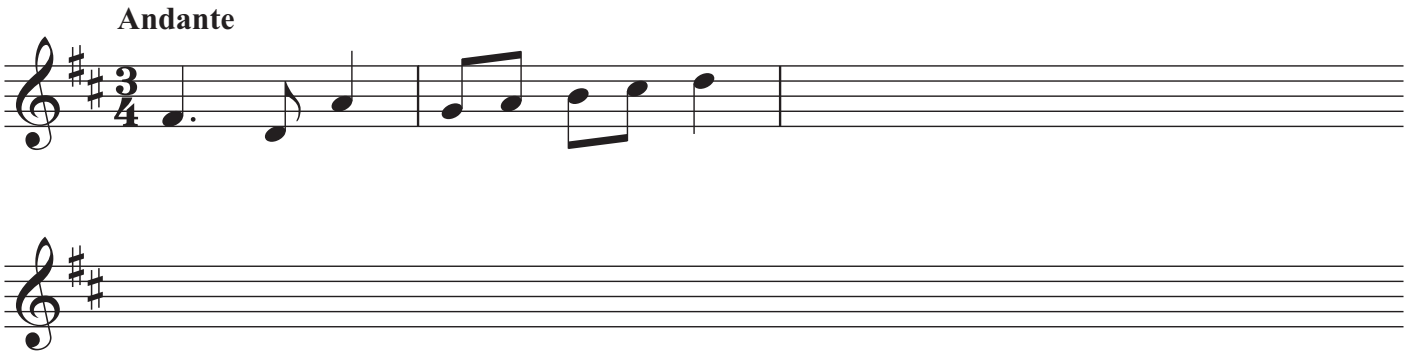

Study this opening of a minuet.

• Complete the first phrase.

• Compose an answering phrase, ending on the keynote, that is, doh.

• Add appropriate phrasing and expression marks to the melody.

• Choose a suitable instrument for your melody from the following list:

❒ clarinet ❒ flute ❒ violin ❒ oboe

(40)

SECTION B – HARMONY (60 marks)

Answer ONE QUESTION ONLY *in this section*: Q4 *or* Q5 *or* Q6

Q.4 COMPOSING MELODY AND BASS NOTES FROM A SET OF CHORDS

PREPARATORY WORK

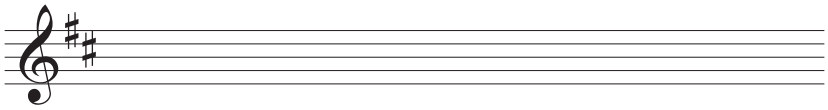

• Write out the scale of D major on the stave below:

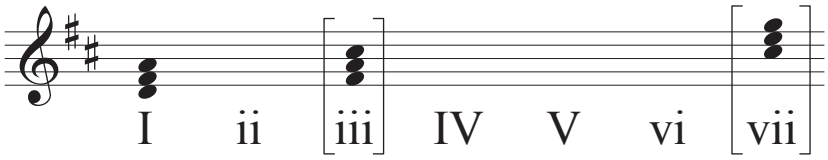

• Plot the chords available in this key (I, ii, IV, V, and vi) either in the chord bank grid *or* on the stave below. The first chord is given.

Notes of chord	A F♯ D		C♯ A F♯				G E C♯
Chord symbol	D		F♯m				C♯dim
Roman numeral	I	ii	iii	IV	V	vi	vii

ROUGH WORK

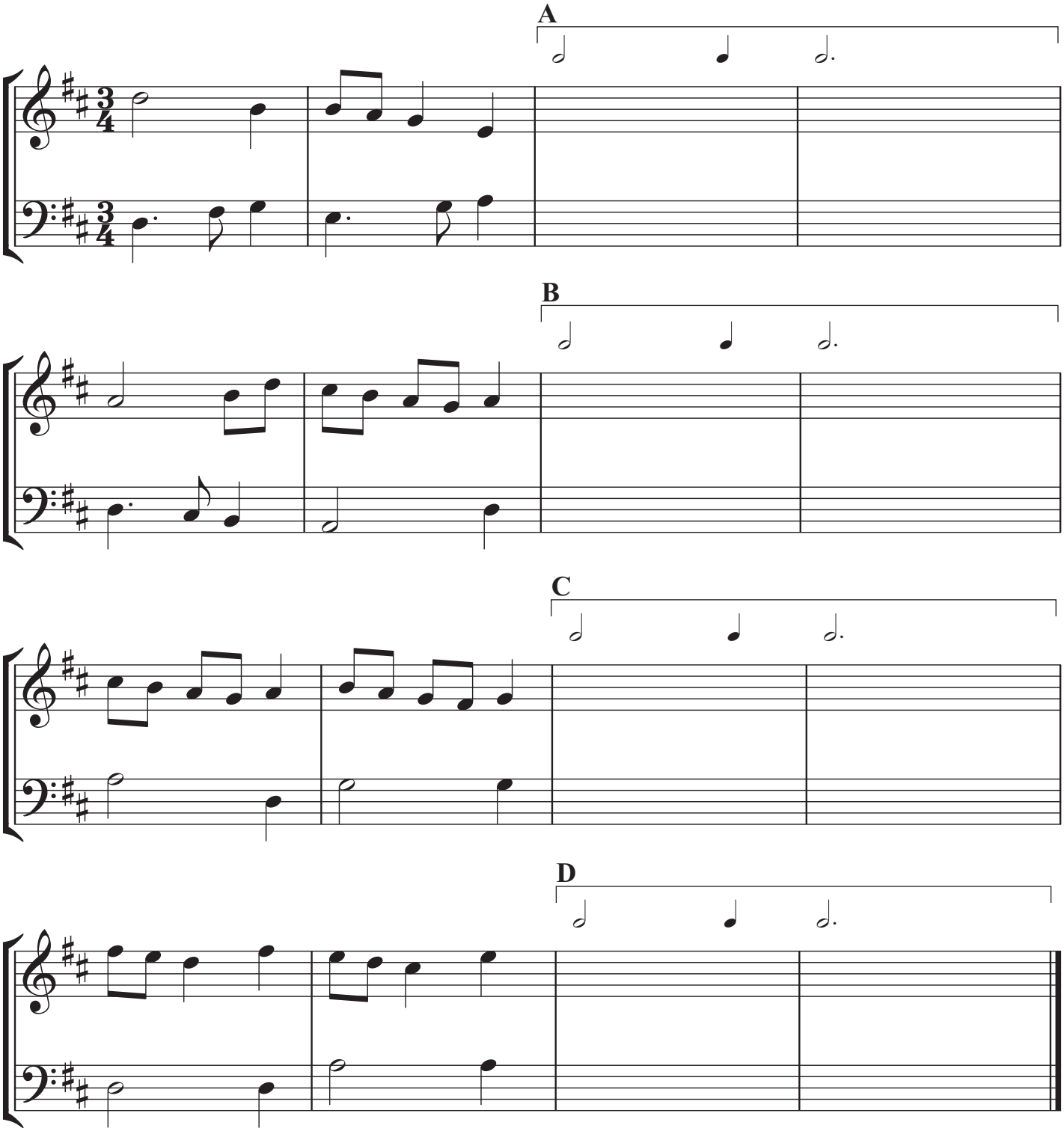

• Study the piece of music below.

• Using the given rhythms, add melody and bass notes to complete the cadences and approach chords as follows:

(i) At A, an IMPERFECT cadence with approach chord (I—IV—V)

(ii) At B, a PLAGAL cadence with approach chord (ii—IV—I)

(iii) At C, an INTERRUPTED cadence with approach chord (I—V—vi)

(iv) At D, a PERFECT cadence with approach chord (IV—V—I)

(60)

Q.5 ADDING BASS NOTES AND CHORD INDICATIONS AT CADENCE POINTS

PREPARATORY WORK

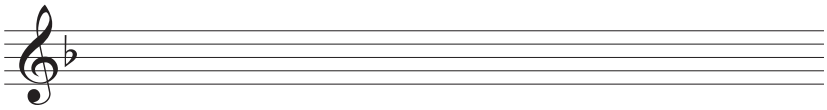

• Write out the scale of F major on the stave below:

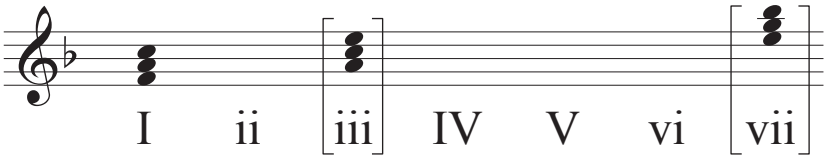

• Plot the chords available in this key (I, ii, IV, V, vi) either in the chord bank grid *or* on the stave below. The first chord is given.

Notes of chord	C A F		E C A				B♭ G E
Chord symbol	F		Am				Edim
Roman numeral	I	ii	iii	IV	V	vi	vii

ROUGH WORK

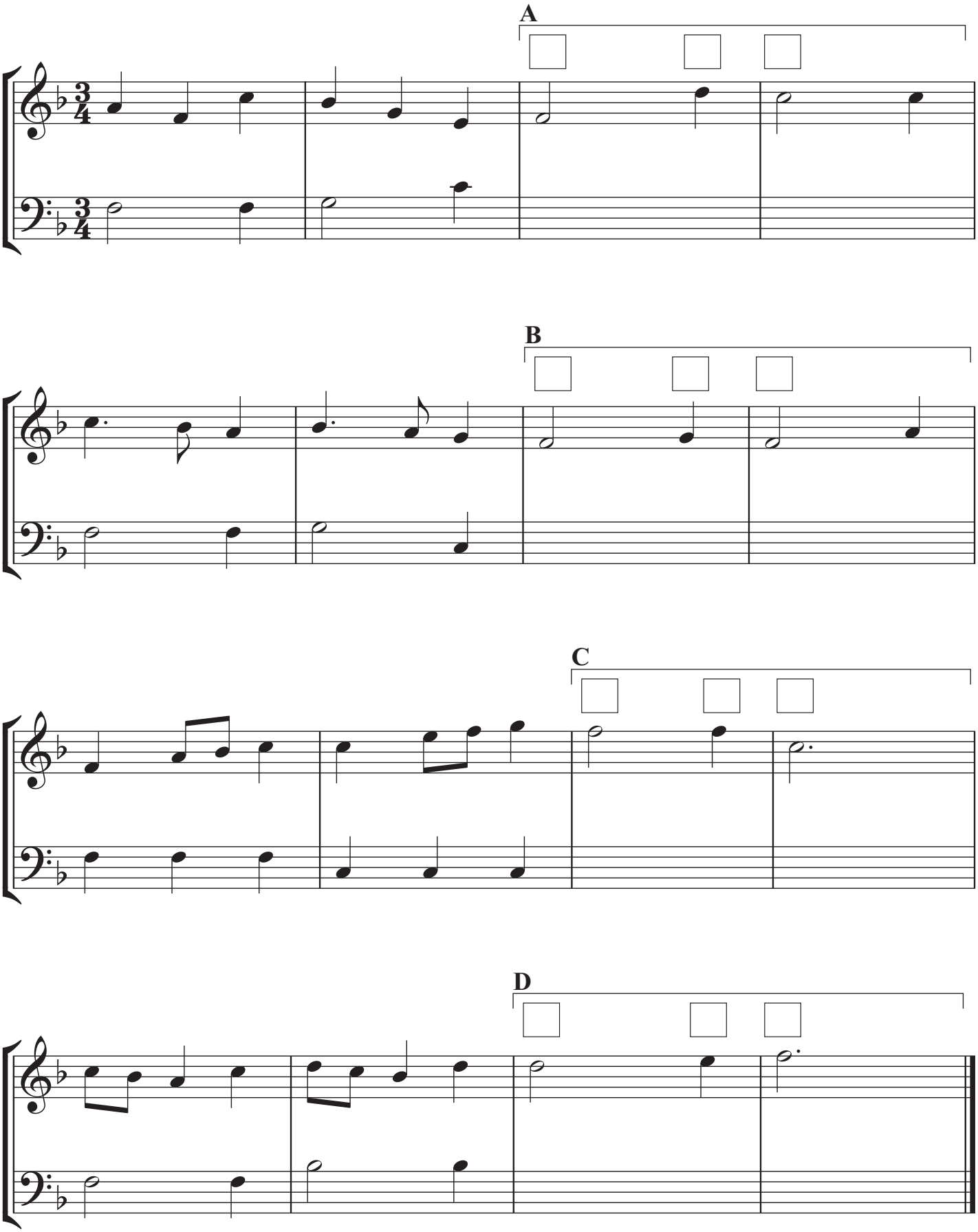

• Study the piece of music below.

• Add suitable bass notes and chord indications to complete the cadences at A, B, C and D.

• You may use either chord symbols *or* Roman numerals, but not both.

(60)

Q.6 ADDING DESCANT NOTES AND CHORD INDICATIONS AT CADENCE POINTS

PREPARATORY WORK

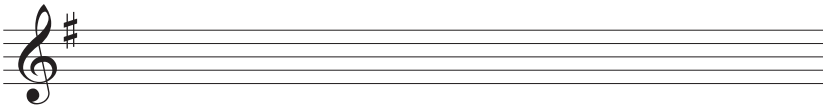

• Write out the scale of G major on the stave below:

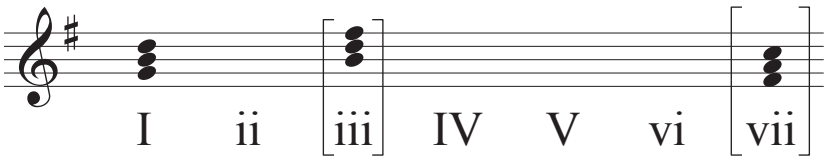

• Plot the chords available in this key (I, ii, IV, V, vi) either in the chord bank grid *or* on the stave below. The first chord is given.

Notes of chord	D B G		F♯ D B				C A F♯
Chord symbol	G		Bm				F♯dim
Roman numeral	I	ii	iii	IV	V	vi	vii

ROUGH WORK

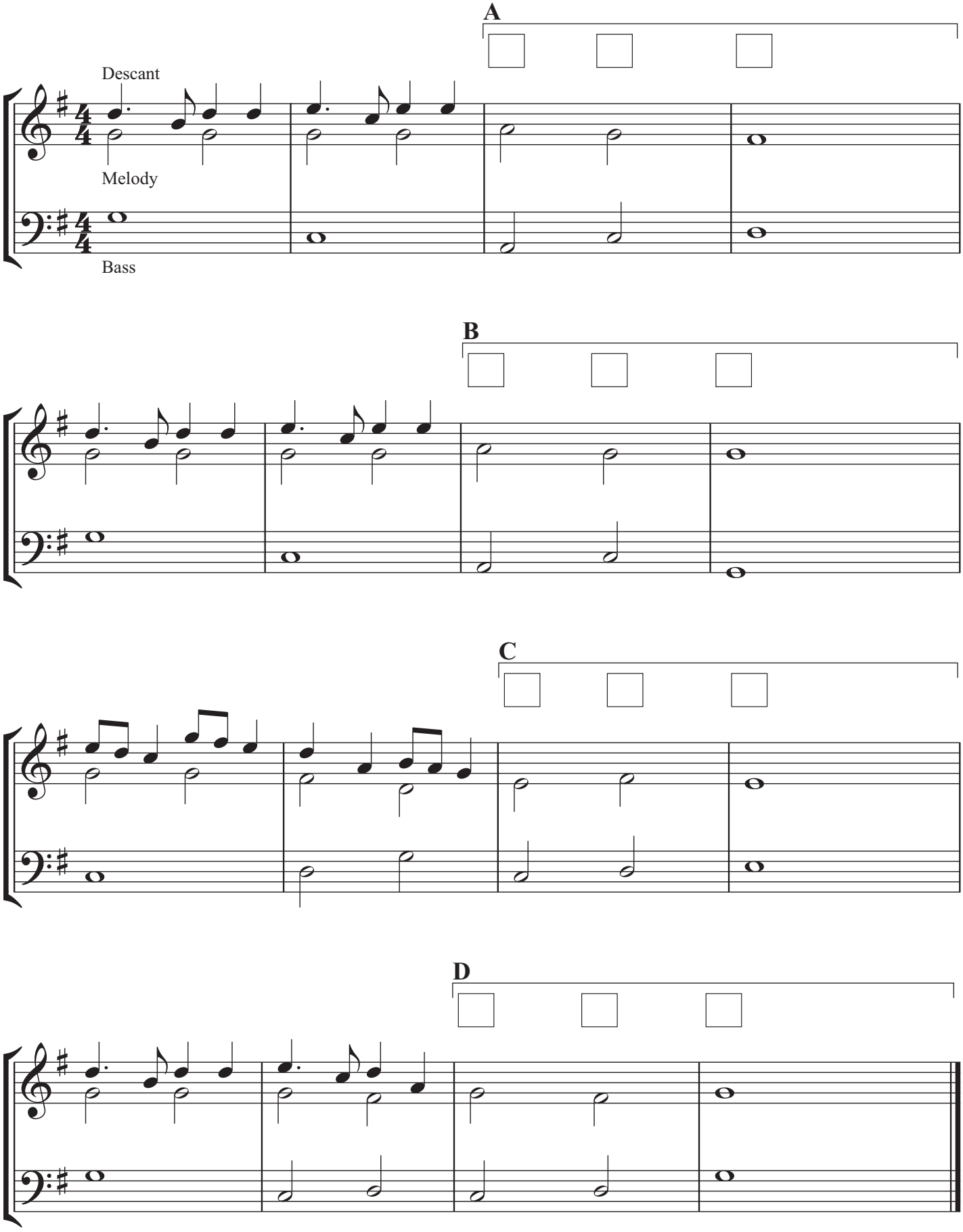

• Study the piece of music below.

• Complete the phrase endings by adding suitable chords and descant notes at A, B, C and D.

• You may use either chord symbols *or* Roman numerals, but not both.

(60)

ROUGH WORK

ROUGH WORK

ROUGH WORK

ROUGH WORK

BLANK PAGE