Coimisiún na Scrúduithe Stáit
State Examinations Commission

LEAVING CERTIFICATE EXAMINATION 2007

WRITE YOUR EXAMINATION NUMBER HERE ☛

MUSIC – HIGHER LEVEL
COMPOSING (100 marks)
THURSDAY 21 JUNE – AFTERNOON, 2.00 to 3.30

STAMPA AN IONAID
(Centre Stamp)

DON SCRÚDAITHEOIR

Móriomlán na Marcanna

CEIST	MARC
1	
2	
3	
4	
5	
6	
MÓRIOMLÁN	
GRÁD	

INSTRUCTIONS TO CANDIDATES

- *Write your examination number, as required, in the box above.*
- *Answer the questions in the spaces provided in this question-answer book.*
- *You may use the spaces in the middle and at the end of the question-answer book for rough work.*

1. Total of end of page totals	
2. Aggregate total of all disallowed questions	
3. Total mark awarded (1 minus 2)	

ROUGH WORK

Answer TWO questions – ONE from Section A (Melody Composition) and ONE from Section B (Harmony)

SECTION A – MELODY COMPOSITION (40 marks)

Answer ONE QUESTION ONLY *in this section*: Q1 *or* Q2 *or* Q3

Q.1

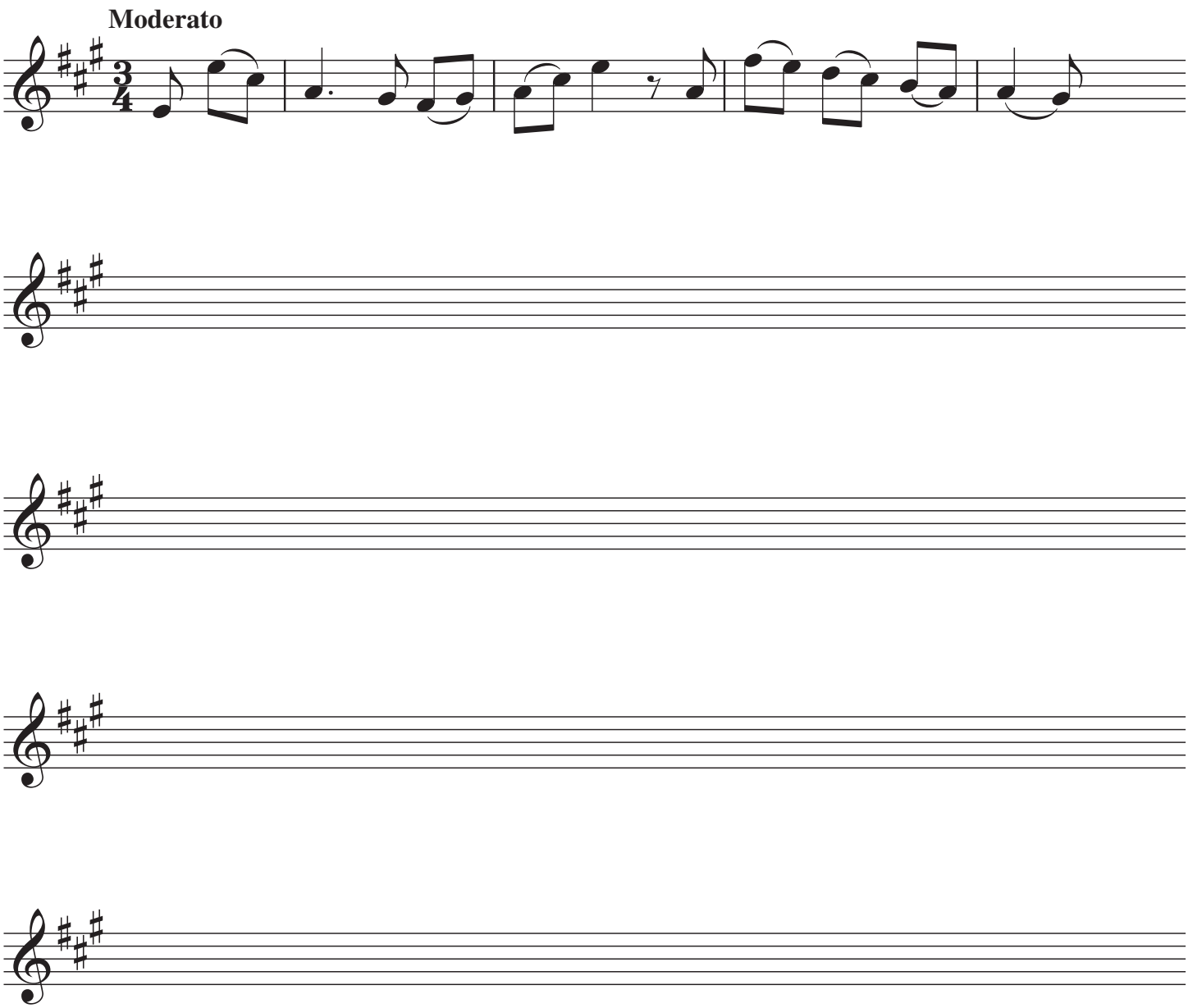

CONTINUATION OF A GIVEN OPENING

• Continue the opening below to make a 16–bar melody.

• Include a modulation to the dominant at a suitable point.

• Add appropriate performing directions (phrasing and dynamics) to the melody.

• Choose a suitable instrument for your melody from the following list:

❒ flute ❒ violin ❒ oboe ❒ horn

(40)

Q.2

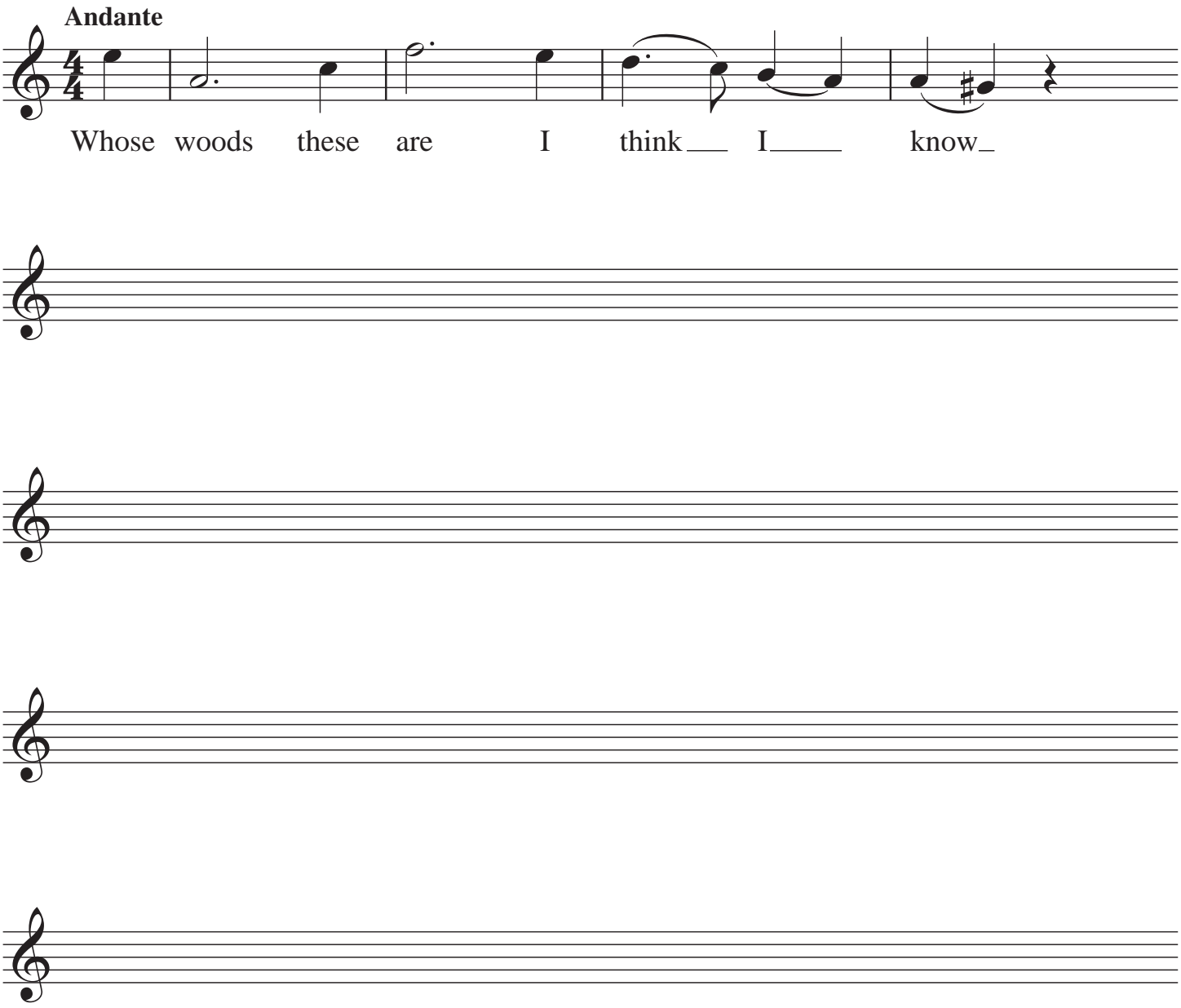

SETTING MUSIC TO A GIVEN TEXT

Here is an excerpt from *Stopping By Woods on a Snowy Evening* by Robert Frost.

Whose woods these are I think I know
His house is in the village though;
He will not see me stopping here
To watch his woods fill up with snow.

- The opening line has been set to music below.
- Set the remaining words to make a melody of 16 bars. (You may exceed this number of bars, and include a modulation, if you wish.)
- Add appropriate performing directions (phrasing and dynamics) to the melody.

(40)

Q.3

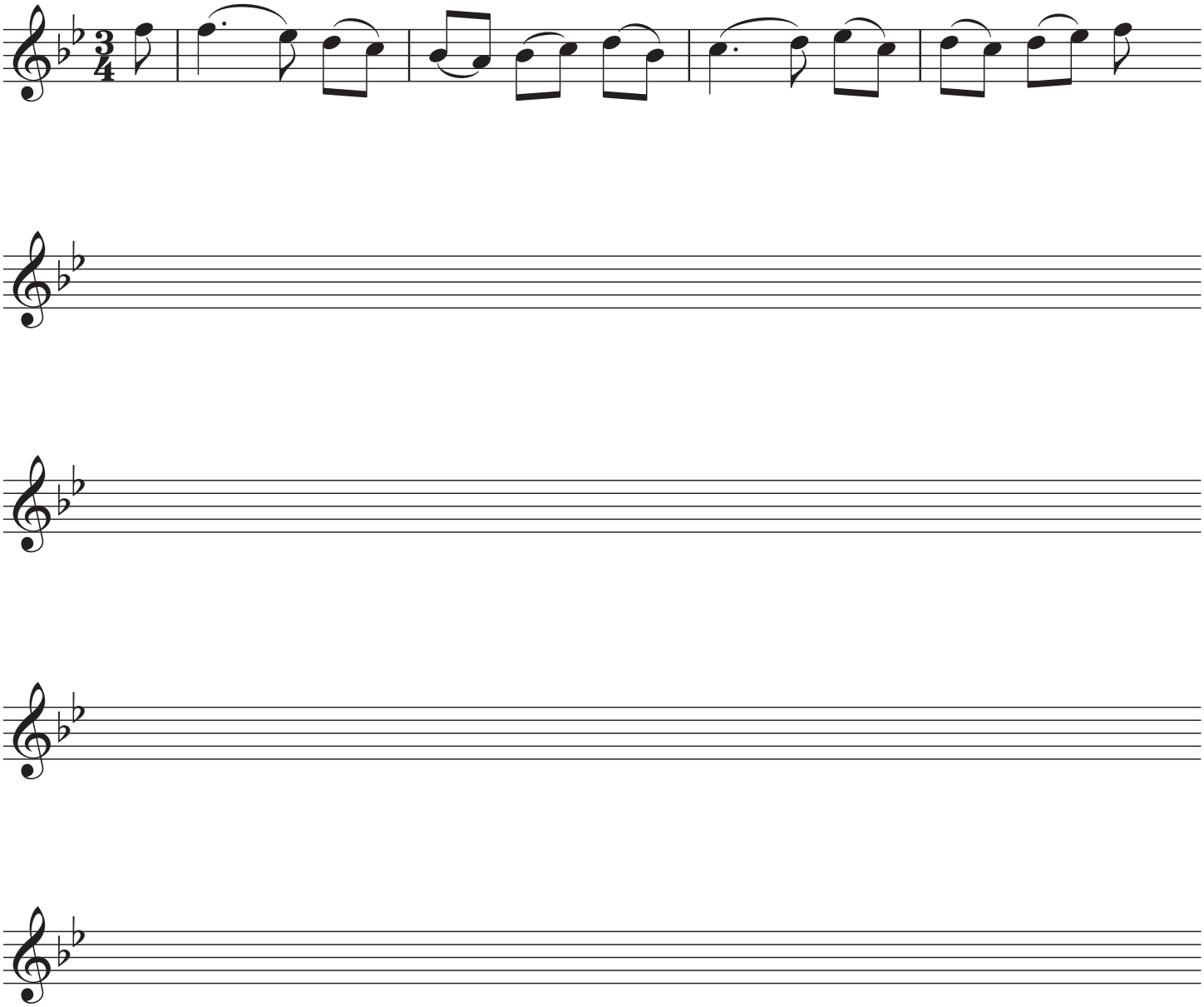

COMPOSING TO A GIVEN DANCE RHYTHM OR METRE OR FORM

The opening phrase of a minuet is given below.

• Continue the given opening to make a 16-bar melody.

• Use the form AA^1BA^2.

• Include a modulation to the dominant at a suitable point.

• Add appropriate performing directions (phrasing and dynamics) to the melody.

• Choose a suitable instrument for your melody from the following list:

❒ flute ❒ oboe ❒ piccolo ❒ violin

Tempo di minuetto

(40)

SECTION B – HARMONY (60 marks)

Answer ONE QUESTION ONLY *in this section*: Q4 *or* Q5 *or* Q6

Q.4 COMPOSING MELODY AND BASS NOTES FROM A SET OF CHORDS

PREPARATORY WORK

• Plot the chords available in the key of E♭ major, either in the chord bank grid *or* on the stave below.

Notes of chord	B♭ G E♭		D B♭ G				A♭ F D
Chord symbol	E♭		Gm				Ddim
Roman numeral	I	ii	iii	IV	V	vi	vii

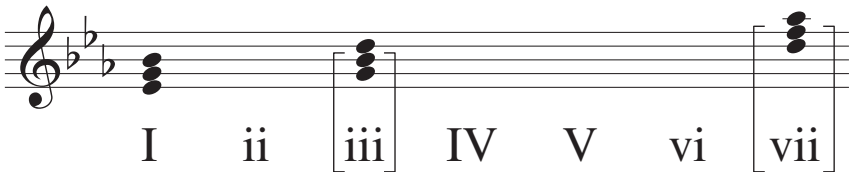

ROUGH WORK

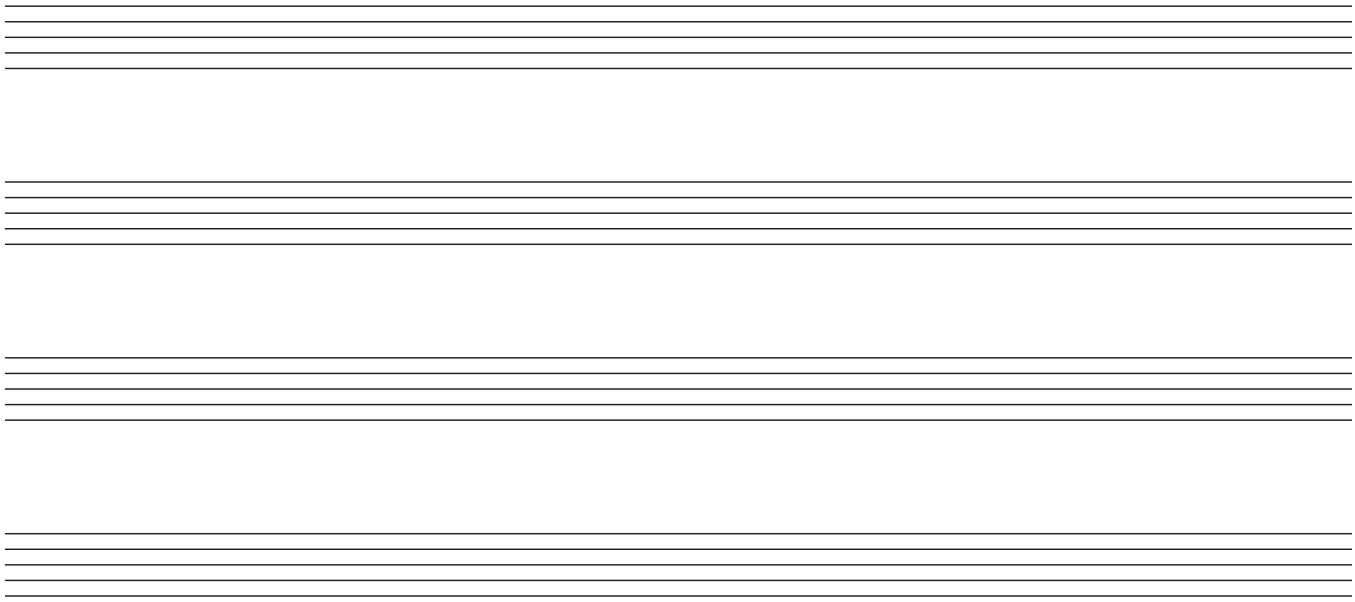

B	
BQ	
MEL	

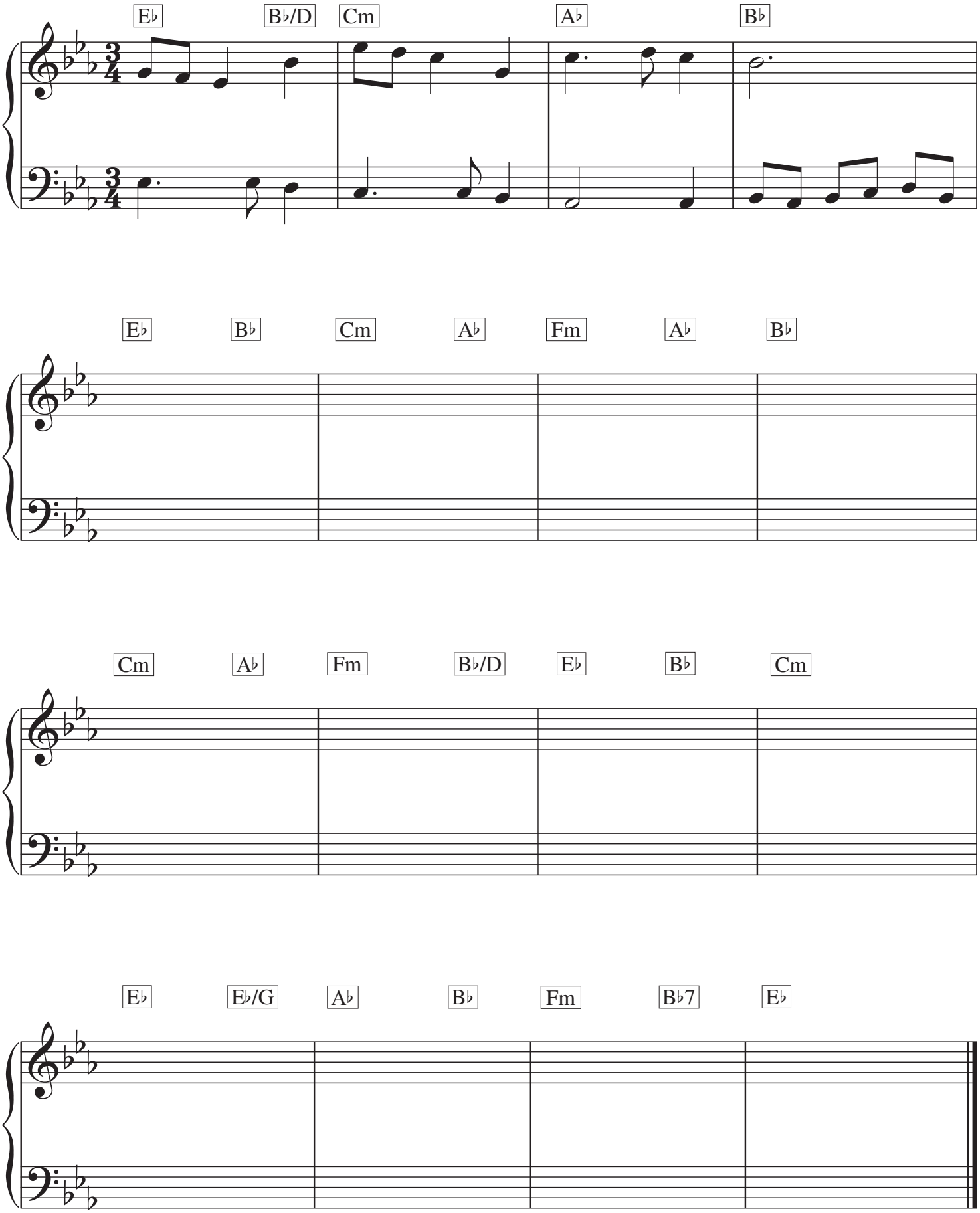

• Study the following piece of music.

• Using the chords indicated, compose melody and bass notes to complete the piece in the given style.

Moderato

(60)

Q.5 COMPOSING BASS NOTES AND CHORD INDICATIONS TO A GIVEN TUNE

PREPARATORY WORK

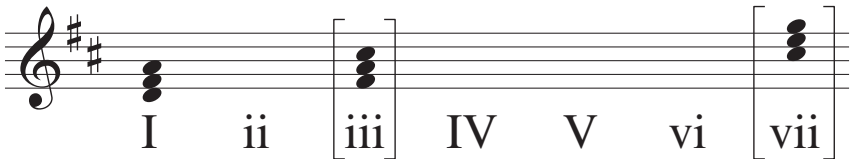

• Plot the chords available in the key of D major, either in the chord bank grid *or* on the stave below.

Notes of chord	A F♯ D		C♯ A F♯				G E C♯
Chord symbol	D		F♯m				C♯dim
Roman numeral	I	ii	iii	IV	V	vi	vii

ROUGH WORK

C	
CH Q	
B	
BQ	

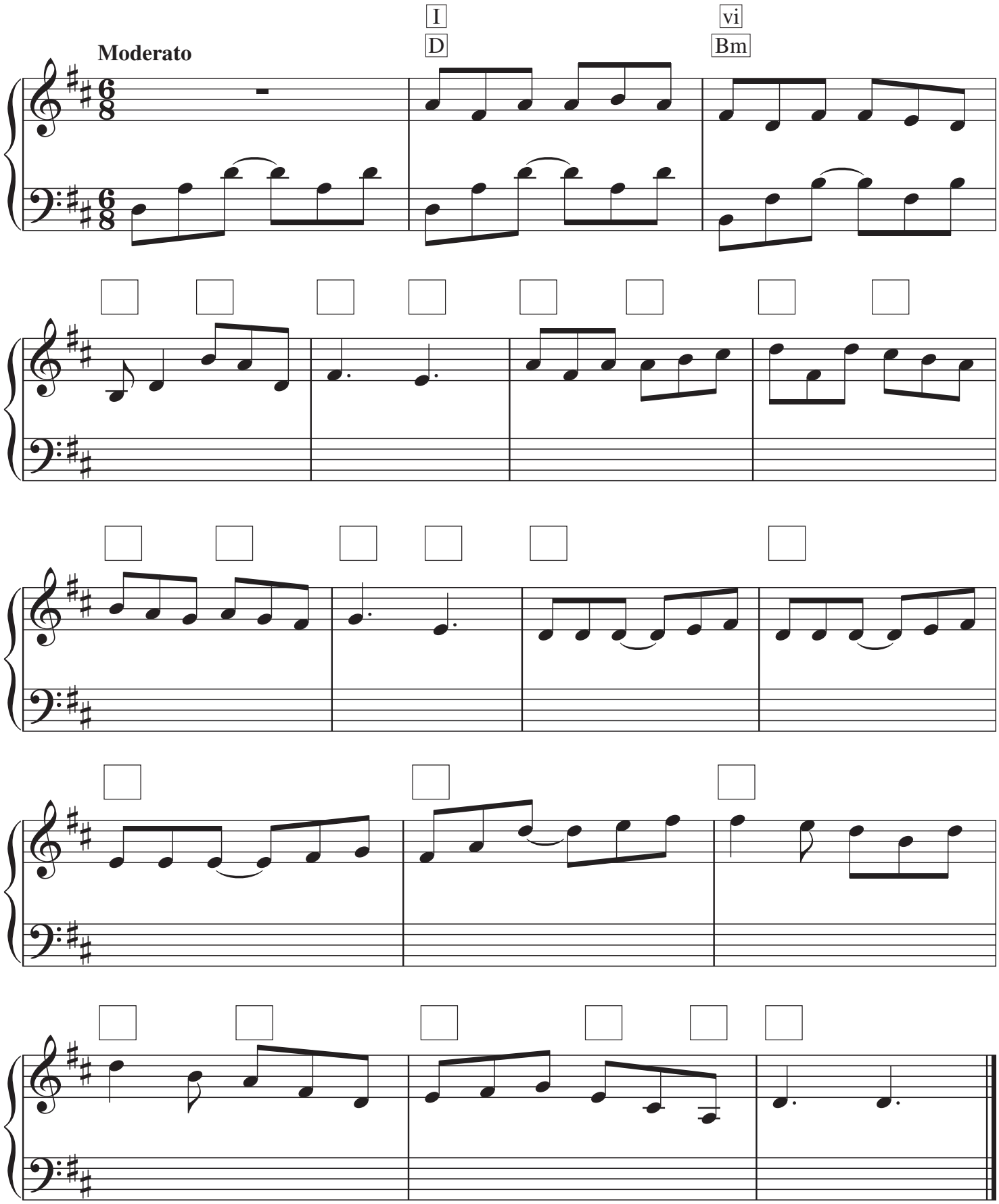

Study the following piece and insert suitable bass notes and chord indications in the style of the given opening.

- Do *not* repeat the same chord *in the same position* in adjacent boxes.
- You may use chord symbols or Roman numerals, but not both.
- If you choose Roman numerals, use *lower case* for *minor* chords.

(60)

Q.6 ADDING A COUNTERMELODY OR DESCANT AND CHORDAL SUPPORT TO A GIVEN TUNE

PREPARATORY WORK

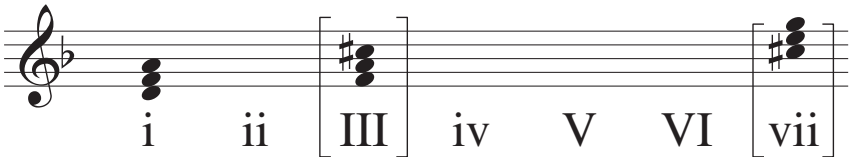

• Plot the chords available in the key of D minor, either in the chord bank grid *or* on the stave below.

Notes of chord	A F D		C♯ A F				G E C♯
Chord symbol	Dm		F aug				C♯ dim
Roman numeral	i	ii	III	iv	V	VI	vii

ROUGH WORK

CH	
CAD	
DESC	

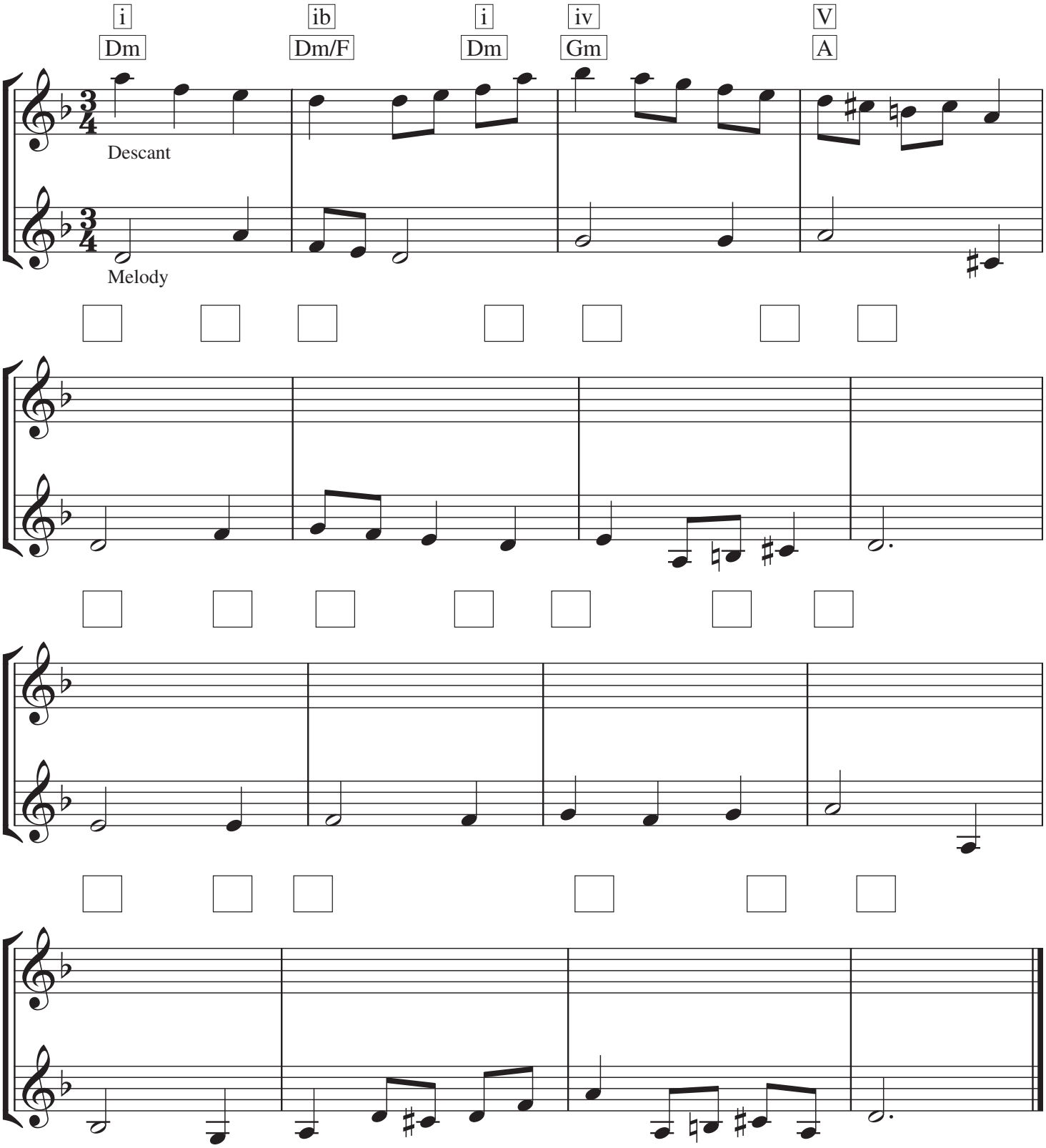

- Study the following piece of music.
- Insert suitable chord indications in the boxes provided and continue the descant part in the given style to complete the piece.
- You may use either chord symbols or Roman numerals, but not both.
- If you choose Roman numerals, use *lower case* for *minor* chords.
- Do not repeat the same chord *in the same position* in adjacent boxes.

(60)

ROUGH WORK

ROUGH WORK

ROUGH WORK

ROUGH WORK

BLANK PAGE