AN ROINN OIDEACHAIS AGUS EOLAÍOCHTA

LEAVING CERTIFICATE EXAMINATION, 2001

GEOGRAPHY - ORDINARY LEVEL

MONDAY, 11 JUNE - AFTERNOON, 1.30 to 4.50

INSTRUCTIONS TO CANDIDATES

Question 1 concerns the Ordnance Survey map and is compulsory.

The other questions, from 2 to 18, are laid out in **FOUR** sections. These are Physical Geography, Social Geography, Economic Geography, Regional and World Geography.

Five questions must be answered but **not more than two questions** may be answered from any one section. Candidates must attempt:

- Question 1;
- One Regional and World Geography question [from Questions 14 – 18];
- Three other questions from 2 - 18;

  The choice of questions from 2 to 18 is subject to the restriction, specified above, that **not more than two questions** may be answered from any one section.

PLEASE MAKE SURE YOU HAVE AN ORDNANCE SURVEY MAP AND AN AERIAL PHOTOGRAPH BEFORE ATTEMPTING THIS PAPER.

THIS QUESTION MUST BE ANSWERED

QUESTION 1. ORDNANCE SURVEY

Examine the 1:50 000 Ordnance Survey Map and legend supplied with this paper.

(i) Draw a sketch map of the area covered by the Ordnance Survey Map. On the sketch map, show and name the following:

- A Named River
- A Golf Course
- An Electricity Transmission Line
- A County Boundary
- The Built up area of Ardee
- A National Secondary Route

(30 marks)

[Note: The sketch map should not be a tracing.]

(ii) Using evidence from the Ordnance Survey Map only, suggest **THREE** reasons why the town of Ardee grew up at this location.

(30 marks)

(iii) "The area shown on the map has a long history of settlement". Identify **THREE** different types of information from the map that support this statement.

(20 marks)

PHYSICAL GEOGRAPHY

Questions 2 - 5

QUESTION 2. GLACIAL LANDFORMS

Hanging Valley, Corrie (Cirque), Glaciated Valley, Drumlin, Esker and Outwash Plain.

(i) Select **THREE** of the above glacial features and, using a diagram, describe how each of them was formed. **(60 marks)**

(ii) Give **TWO** reasons why glaciated landscapes are very attractive to tourists.

(20 marks)

QUESTION 3. RIVERS

(i) Name **TWO** features formed by river erosion and **TWO** features formed by river deposition.

(20 marks)

(ii) Explain, with the aid of a diagram or diagrams, how any **THREE** of the features you have named in part (i) were formed.

(60 marks)

QUESTION 4.

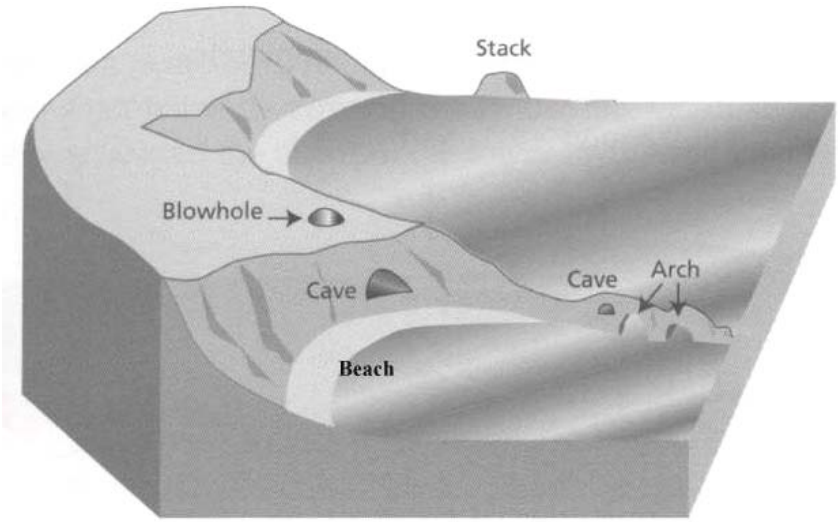

THE SEA

(i) Sea Stack, Sea Arch, Sea Cave, Blowhole and Beach.

Select any **THREE** of the features above and in the case of **EACH**:

- Describe and explain, with the aid of a diagram, how it was formed. **(60 marks)**

(ii) The sea is eroding the coastline in many places.

Explain any **TWO** ways to limit this erosion. **(20 marks)**

QUESTION 5. **THE PHYSICAL WORLD**

Explain **TWO** of the following statements in some detail:

(i) Rocks have many economic uses. **(40 marks)**

(ii) Many occupations depend on accurate weather forecasts. **(40 marks)**

(iii) Soil erosion continues to be a major problem in many parts of the world. **(40 marks)**

(iii) Name and briefly describe **ONE** cause and **TWO** consequences (results) of earthquakes. **(40 marks)**

SOCIAL GEOGRAPHY

Questions 6 - 9

QUESTION 6. AERIAL PHOTOGRAPH

Draw a sketch map (not a tracing) of the area covered by the aerial photograph of Ardee supplied with this paper.

(i) On the sketch map name and identify:

- A church and graveyard
- A modern housing development
- A timber storage yard
- An area of agricultural land use
- The main shopping area

(30 marks)

(ii) Identify and name **THREE** town functions in the town of Ardee. Give evidence from the map and the photograph in support of your answer.

(30 marks)

(iii) Suggest a suitable location for a supermarket in the area covered by the photograph. State the location, with reference to foreground, background etc. and explain **ONE** advantage and **ONE** disadvantage of using evidence from the photograph only.

(20 marks)

QUESTION 7.

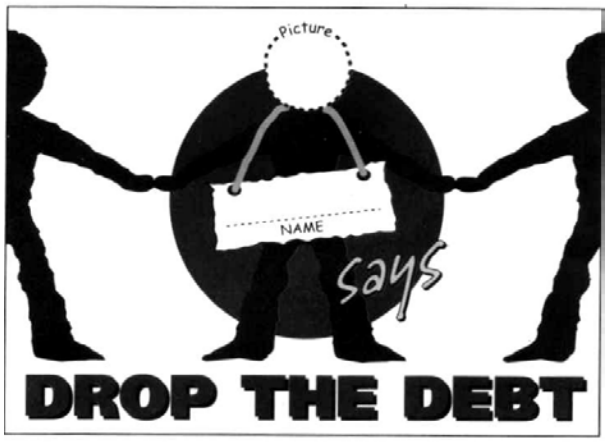

FOREIGN DEBT

Source - Trócaire: "Taking Action on Debt."

(i) "Each year Developing Countries pay the Developed World much more in debt repayments than they receive in grants."

Explain **TWO** effects this debt has on the countries in the Developing World. **(40 marks)**

(ii) What measures can the Developed World take to reduce debt repayments from the Developing World?

(40 marks)

QUESTION 8. **POPULATION STUDIES**

(i) A number of problems are made worse by high population densities in cities or towns; some are listed below:

- Over crowding
- Traffic congestion
- Poor health conditions
- Pollution
- Unemployment

Select any **THREE** of the above problems and explain them with reference to any **ONE** city or town you have studied.

(60 marks)

(ii) The Irish Government plans to move some Government Departments out of Dublin to other parts of the country. Explain **TWO** of the effects this will have on

- Dublin
- Other parts of the country **(20 marks)**

QUESTION 9. **SOCIAL GEOGRAPHY ISSUES**

Explain **TWO** of the following statements in some detail:

(i) Families are usually larger in the Developing World. **(40 marks)**

(ii) Civil war is a major problem for countries in Africa. **(40 marks)**

(iii) Finding enough land for housing development is becoming a serious problem in some cities. **(40 marks)**

(iv) Labour shortages are now a major issue in many parts of Ireland. **(40 marks)**

ECONOMIC GEOGRAPHY

QUESTIONS 10 - 13

QUESTION 10.

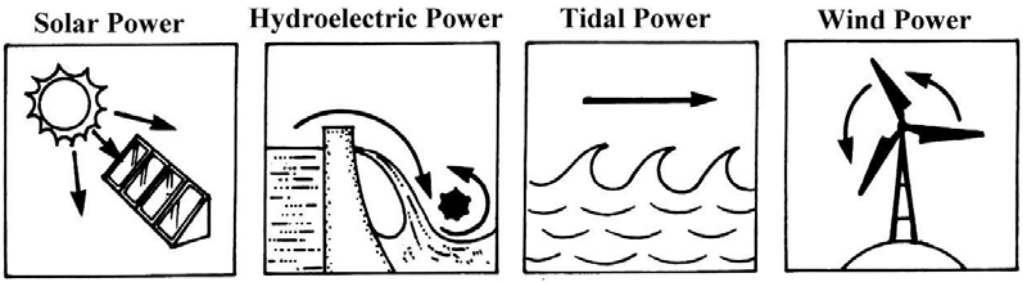

ENERGY

(i) Describe and explain any **THREE** of the above types of renewable energy sources. **(60 marks)**

(ii) Explain **TWO** ways in which people can save energy in the home. **(20 marks)**

QUESTION 11. AGRICULTURE

(i) Agriculture is a system with **INPUTS**, **PROCESSES** and **OUTPUTS**.

Explain this system with reference to agriculture in any country you have studied. **(60 marks)**

(ii) Why are so many farmers leaving agriculture in the **Developed World**? **(20 marks)**

QUESTION 12. ECONOMIC GEOGRAPHY ISSUES

Explain **TWO** of the following statements in some detail:

(i) Pollution control has economic consequences. **(40 marks)**

(ii) Ireland is a world leader in computer manufacturing. **(40 marks)**

(iii) Public transport provision is now a major concern in urban areas. **(40 marks)**

(iv) Rising oil prices are a growing concern in the world today. **(40 marks)**

QUESTION 13. FIELDWORK

With reference to **ANY** fieldwork exercise that you have completed in Geography:

(i) State the **title** and **aims** of the exercise. **(8 marks)**

(ii) Describe how **you prepared** for the exercise. **(16 marks)**

(iii) Describe the **methods you used to gather** the information. **(24 marks)**

(iv) Describe the **results** of the fieldwork. **(12 marks)**

(v) Explain the **methods you used to present** your results. **(12 marks)**

(vi) Did your fieldwork exercise **help you to understand** the practical value of Geography? **(8 marks)**

REGIONAL AND WORLD GEOGRAPHY

Questions 14 – 18

- **You must attempt at least One Question from Regional and World Geography but you may not attempt more than Two Questions.**

QUESTION 14. TYPES OF REGIONS

- **Core/Developed Regions,**
- **Peripheral/Underdeveloped Regions,**
- **Depressed/Resource Declining Regions,**

Select any **TWO** of these three types of regions and for **EACH**:

(i) Name **ONE** example of each type in Europe. **(10 marks)**

(ii) Describe and explain some of the main characteristics of the **TWO** regions chosen. **(70 marks)**

QUESTION 15. **COUNTRIES AND THEIR REGIONS**

Ireland, Switzerland, Germany, Spain, Belgium and France

In the case of **ANY ONE** of the above countries you have studied:

(i) Draw a sketch map to show how you would divide the whole country into **TWO OR MORE REGIONS.**

(20 marks)

(ii) Select **TWO** of these regions and, in the case of each, describe the development of the region using the following headings:

- Physical Geography
- Agriculture
- Manufacturing **or** Services **(60 marks)**

QUESTION 16.

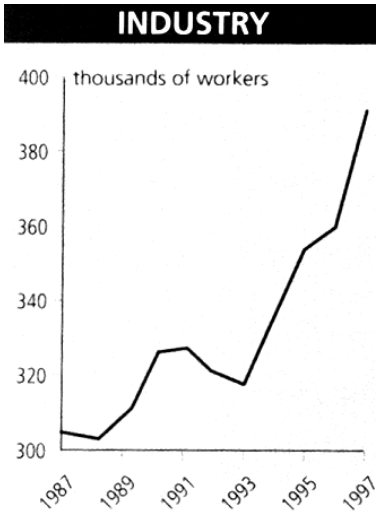

INDUSTRY IN IRELAND

Number of workers employed in Irish Industry 1987 to 1997

(i) Explain **THREE** reasons why the number of industrial workers has increased so rapidly in Ireland. Refer to the graph above in your answer.

(50 marks)

(ii) The vast majority of Irish industries are concentrated in Dublin and other cities. Explain **TWO** ways that industry can be attracted to other areas in Ireland.

(30 marks)

QUESTION 17. **STATEMENTS ON EUROPE**

Select any **TWO** of the following statements and discuss them in detail:

(i) Irish agriculture is facing many challenges in the future. **(40 marks)**

(ii) Norway is one of Europe's largest fishing nations. **(40 marks)**

(iii) Italy has many attractions for tourists. **(40 marks)**

(iv) The Ruhr in Germany is one of Europe's leading industrial regions. **(40 marks)**

QUESTION 18.

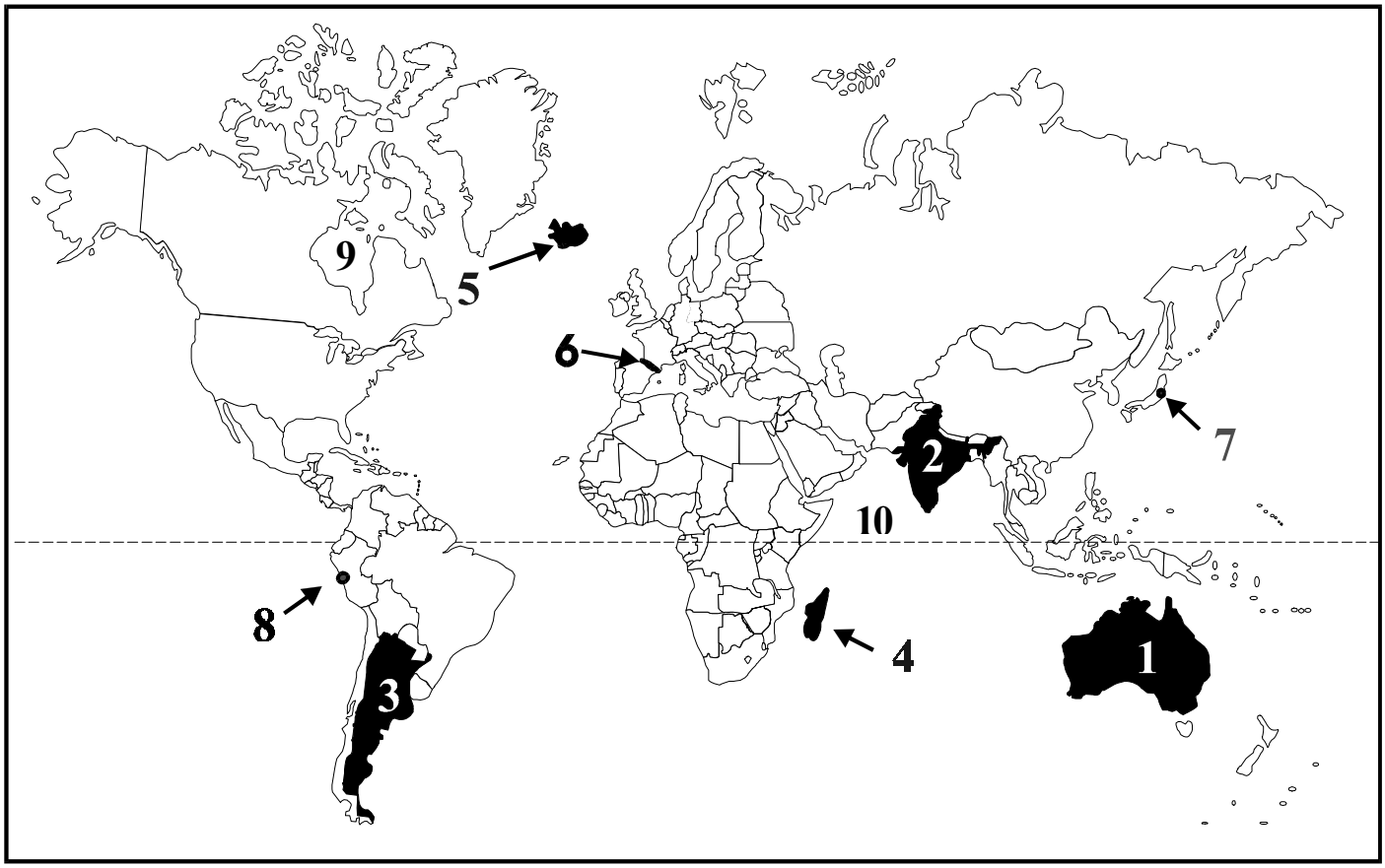

WORLD GEOGRAPHY

Examine the map of the world above.

(i) **In your answerbook**, name the items numbered 1 – 10.

Countries 1, 2 and 3; Islands 4 and 5; Mountain Range 6; Capital Cities 7 and 8; Sea Areas 9 and 10.

(20 marks)

*Note the world map is on the examination paper rather than on a separate sheet.

(ii) The following areas have made world headlines in recent years.

- Yugoslavia and its neighbours
- Middle East
- Northern Ireland

Select **ONE** of the above areas and describe the issues involved. **(40 marks)**

(iii) "The movement of refugees and asylum seekers across borders is becoming a major feature of the world today."

Discuss this statement by referring to any **ONE** area you have studied **(20 marks)**