Coimisiún na Scrúduithe Stáit
State Examinations Commission

Leaving Certificate 2012

Marking Scheme

ECONOMICS

Higher Level

Coimisiún na Scrúduithe Stáit
State Examinations Commission

LEAVING CERTIFICATE 2012
MARKING SCHEME

ECONOMICS
HIGHER LEVEL

ECONOMICS
HIGHER LEVEL

Marking Scheme and Support Notes

- There is no suggestion that the enclosed notes are exhaustive or complete.
- Further relevant information presented by candidates will be marked and rewarded on its merits.
- The detail required in any answer is determined by the context and the manner in which the question is asked and by the number of marks assigned to the answer in the examination paper. Requirements may therefore vary from year to year.

INDEX TO QUESTIONS

No.	Topic	Page(s)
	Section A	**3 - 7**
	Section B	
1	**Equi-Marginal Principle / PED / CED**	**8 - 10**
2	**Perfect Competition and comparison with Monopoly**	**11 - 14**
3	**Terms / Entrepreneurship / Small firms survival**	**15 - 18**
4	**Costs / Location of business**	**19 - 21**
5	**Population / Economic growth / Thomas Malthus**	**22 - 25**
6	**Economic Aims, Taxation, Third level education funding**	**26 - 28**
7	**Trade / Competitiveness / Slowdown in euro growth rates**	**29 - 32**
8	**Emigration / Unemployment / John Maynard Keynes**	**33 - 36**

SECTION A (100 marks)

1. State **three** reasons why the demand curve for bottled water may shift to the right.

(i) **Incomes**: consumer income may have increased resulting in increased demand.
(ii) **Taste / Preference**: because of increased advertising / branding / greater health consciousness the consumer is demanding more water.
(iii) **Expectations**: if consumers expect a 'big freeze' then they may stock up on bottled water.
(iv) **Price of substitute goods**: if the price of products such as soft drinks have increased then more people may buy water.
(v) **Unplanned factors**: if there was an unexpected heat wave, demand for water may increase / if a pollutant damaged the water supply then demand for bottled water may increase.
(vi) **Government policies**: if the government initiated a promotional campaign outlining the benefits of drinking water then demand may increase.

3 points: 6 + 5 + 5 marks.

2. State **three** areas of responsibility of the European Central Bank (ECB).

1. **Price Stability:**
   Monitors inflation in member countries and adjusts the base ECB interest rate so as to adjust spending and maintain price stability.
2. **EU monetary policy:**
   ECB implements monetary policy - monitors and advises on rates of interest, money supply, credit availability & protects the value of the euro.
3. **Official reserves of the euro area countries:**
   It **holds and manages** the EUs official holdings of gold, foreign currencies and other reserves held as security against the issue of the euro. The ECB manages these reserves on behalf of the countries.
4. **Supervision:**
   The member central banks of the Eurozone countries must provide prudential supervision of credit institutions and ensure stability in the financial system / lending to Eurozone central banks.
5. **Issues euro currency:**
   The ECB has the exclusive / sole right to issue euro bank notes and coins within the euro area.

3 points: 6 + 5 + 5 marks.

3. Outline **two** reasons for the growth of the 'Black Economy' **and** state **two** effects for the Exchequer.

Two reasons for the growth of the 'Black Economy':

Reduced disposable incomes: people can't afford to pay the legitimate prices for goods / services.
Increased VAT rates: causing prices to increase and consumers want to avoid the higher taxes.
Unemployment: those who have lost their jobs cannot afford VAT inclusive prices and/or are prepared to take a job for cash only to avoid paying income tax.
Disillusionment with government policies: some think that the tax system is unfair.

Two effects for the Exchequer:

Loss of tax revenue: reduced VAT / Income tax revenues.
Increased government expenditure: may have to increase spending on law enforcement.
Unemployment bill is higher: some are claiming social welfare and earning an income.
Decline in legitimate business activity: leading to possible job losses and a further drop in tax revenues e.g. buying diesel in the Black Market.
Pressure on government finances / provision of services:
Government may have to cut spending; additional sources of tax revenue considered (e.g. stealth taxes) and/or reduced volume of services provided.

2 reasons at 4 marks each. 2 effects at 4 marks each.

4. In relation to each statement listed below, indicate whether it is an **internal** or **external** (a) **economy of scale** or (b) **diseconomy of scale**. (Place a tick (√) for each correct answer.)

	(a) Economy of Scale		(b) Diseconomy of Scale	
Statement	**Internal**	**External**	**Internal**	**External**
Repetitive tasks, workers are bored			√	
R&D costs are shared by many firms		√		
Discounts are available for bulk buying	√			
Inadequate infrastructure				√

4 correct answers at 4 marks each.

5. 'Inferior products have a negative Income Elasticity of Demand (YED)'.

(a) Explain this statement. **10 marks**

As a consumer's income decreases s/he will buy more of an inferior product.

(b) State **one** example of an inferior product, giving a reason for your answer.

Example: Remould tyres / low price cuts of meat / supermarket own brands / potatoes / white bread / instant noodles / public transport (bus service).

Reason:
As incomes decline the demand for supermarket own brands may increase as this is all families can afford.

6 marks

6. Study the table below and calculate **(i)** and **(ii)**, showing all your workings.

Year	National Income	Consumption	Investment	Exports	Imports
1	€24,000	€15,000	€6,000	€10,000	€7,000
2	€34,000	€22,000	€8,000	€16,000	€12,000

(i)

The Marginal Propensity to Save (MPS)	**MPC**
Savings = Y – C Year 1: €24,000 – €15,000 = € 9,000 Year 2: €34,000 – €22,000 = €12,000 MPS = $\frac{€3,000}{€10,000}$ = 0.3 or 30%	MPS = 1 – MPC ↑ in C: € 7,000 ↑ in Y: = €10,000 MPC = $\frac{€7,000}{€10,000}$ = 0.7 or 70% MPS = **1 – 0.7 = 0.3**

9 marks

(ii) The size of the Multiplier.

Increase in imports: €12,000 – €7,000 = €5,000

MPM = $\frac{€5,000}{€10,000}$ = 0.5 or 50%

Method 1	**Method 2**
$\frac{1}{MPS + MPM}$ $\frac{1}{0.3 + 0.5}$ $\frac{1}{0.8}$ 1.25	MPC = 1 – MPS = 1 – 0.3 = 0.7 $\frac{1}{1 - (MPC - MPM)}$ $\frac{1}{1 - (0.7 - 0.5)}$ $\frac{1}{0.8}$ 1.25

8 marks

7. Outline **three** factors **currently** affecting the rate of savings in the Irish economy.

Confidence in economy
People are concerned about the future of the economy which is affecting consumer confidence.
As a result people are tending to postpone purchasing and save instead. Consumers are spending less and are deferring spending until later. This results in forced savings.

Security of savings
Due to the current economic climate people are less inclined towards risky investments and prefer the security of state backed savings. Due to the on-going banking crisis consumers are seeking greater security for their savings e.g. An Post's 'National Solidarity Bond'.

(Real) **Rate of interest**
Savers will seek an interest rate greater than the current rate of inflation so as to maintain purchasing power. If the products available produce reasonable returns / time deposits, then people are more likely to use them as a form of saving.

Income levels
For some people income levels have fallen and so they are able to save less.

Rate of DIRT
The government increased the rate of DIRT in the December budget. This may discourage some people from saving.

3 points: 6 + 6 + 5 marks.

8. 'Imperfect Competition is wasteful of resources'. Do you agree with this statement? Yes /No
Explain your answer.

Yes. It does not produce at the lowest point of average cost. This is due to spending by the firm on advertising its products / services or the firm does not produce a sufficient quantity to benefit from economies of scale.

Or

No. If a firm invests in innovation and increases sales it may not be considered wasteful e.g. Apple's investment confers an advantage on the company that it would not enjoy without such spending.

(1+8+8) marks.

9. The Irish Government introduced the household charge (property tax) of €100 per household in its 2012 budget.

(a) State **two** advantages of this charge/tax for the exchequer.

1. Government revenue
These charges will increase revenues for the state / local councils.

2. Stable tax
This tax broadens the tax base, in accordance with the Troika aims. It is payable by every homeowner and so, in theory, it should be a more stable form of tax.

3. Less need to raise direct taxes / not act as disincentive to work
With revenue earned from this it may reduce the need for the government to increase direct taxation. As income taxes are not raised then this tax will not act as a disincentive to work.

4. Economic
The cost of collection for the state is to date quite low due to the online method of collection.

5. Ease introduction of property tax
Despite the problems with the household tax, its introduction is preparing the population for the introduction of the proposed property tax.

6. Government planning
As this is a flat charge, the revenue collected is certain, thereby facilitating government planning.

2 points at 4 marks each.

(b) Is this a progressive tax or a regressive tax? Explain your answer.

Regressive.
• Because it does not take into account a person's ability to pay the tax. • People on lower income would pay a greater proportion of their income in tax.

9 marks

Q1 Equi-Marginal Principal / PED / CED

(a) (i) Explain the Equi-Marginal Principle of consumer behaviour.
(ii) State and explain **three** other economic assumptions used to analyse consumer behaviour. (25)

(i)

Consumers will spend their incomes in such a way that the ratio of marginal utility to price is the same for all the goods consumed. They then enjoy maximum satisfaction.

10 marks.

(ii) **Three** other economic assumptions used to analyse consumer behaviour.

1. **The consumer has a limited income.**
   The consumer's income is not large enough to satisfy all his/her needs and wants, therefore, the consumer must choose between those goods s/he wishes to buy.

2. **The consumer acts rationally.**
   The consumer acts in that manner consistent with his preferences – if a consumer prefers fruit to chocolate and they both cost the same, then a rational consumer will buy fruit.
   If the person sees an identical commodity priced differently in two adjoining shops s/he will act rationally and buy the commodity at the lower price.

3. **The consumer is subject to the law of diminishing marginal utility.**
   As consumers consume additional units of a good their marginal utility for this good will eventually decline.

3 at 5 marks each.

(b) A manufacturer of three different products calculates the price elasticity of demand (PED) for each product as follows:

Product A: -2.8 Product B: -1.0 Product C: -0.5

The manufacturer wishes to maximise its revenues. Explain in respect of **each** of these products, what change, if any, the manufacturer should make in the prices currently being charged to enable it to achieve its aim.
Illustrate your answers with the aid of a demand curve for **each** product. (30)

	Product A: - 2.8	**Product B: - 1.0**	**Product C: - 0.5**
Price Change	**Decrease** price	Leave price **unchanged**	**Increase** price
Type of good	**Elastic**	**Unit elastic**	**Inelastic**
Reason	Because: the **% ↑ in demand** exceeds the **% ↓ in price**	Because: the % Δ in demand equals the % Δ in price	Because: the % ↑ in price exceeds the % ↓ in demand
Effect on Total Revenue	This will increase	Will remain unchanged	This will increase
Demand Curve	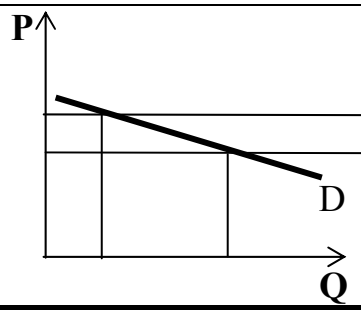	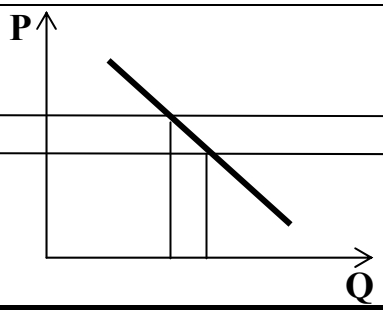	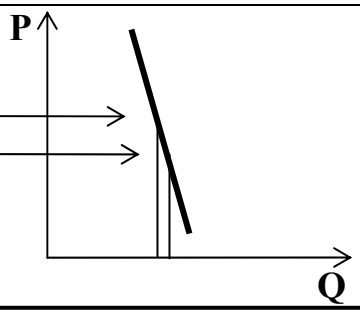
	10 marks	**10 marks**	**10 marks**

(c) You are given the following information about certain products:

Cross Elasticity of Demand between Product X & Product A = -0.8
Cross Elasticity of Demand between Product X & Product B = +3.2
Cross Elasticity of Demand between Product X & Product C = -1.6
Cross Elasticity of Demand between Product X & Product D = +0.5

(i) Which of the products above are substitutes for Product X? Explain your answer.
(ii) Which product is the closer complement to Product X? Explain your answer. (20)

Products B and D are substitutes to Product X.

This is because substitutes have a positive CED, which means that as the price of product X rises the demand for both product B and D rises.

10 (4+6) marks

Product C is the closer complement to Product X.
Product C has the highest numerical value of the two products A & C so this is the closest complement.
If the price of Product X rises then the demand for Product C will fall by a greater percentage than the demand for Product A.

10 (4+6) marks

Q2 Perfect Competition and comparison with monopoly

(a) (i) Explain the reason for the shape of the demand curve of an individual firm in perfect competition.
(ii) Outline **two** advantages of perfect competition. (20)

(i)

- A firm in perfect competition is a price taker / it accepts the market price.

6 marks

- The single firm by its own actions cannot influence the market price because the single firm represents such a small proportion of the total supply.

Or

- If a firm increases price quantity demanded will fall to zero as consumers switch to the cheaper identical goods available.

4 marks

(ii) Outline **two** advantages of perfect competition.

Low prices
The firm sells its products at the lowest possible prices.

Efficient
The firm produces at the lowest point of average costs so there is no waste of scarce resources.

No advertising
As the goods are homogeneous there is no need for wasteful advertising.

Normal profits earned
Because freedom of entry exists no firm will continue to earn SNPs in the long run as new firms will enter / no exploitation of consumers.

2 at 5 marks each.

(b) (i) Explain, with the aid of a labelled diagram, the equilibrium position of a firm in **short run perfect competition.**

(ii) With the aid of labelled diagrams, explain the impact which the entry of new firms would have on the market **and** on the equilibrium position of the firm. (35)

(i)

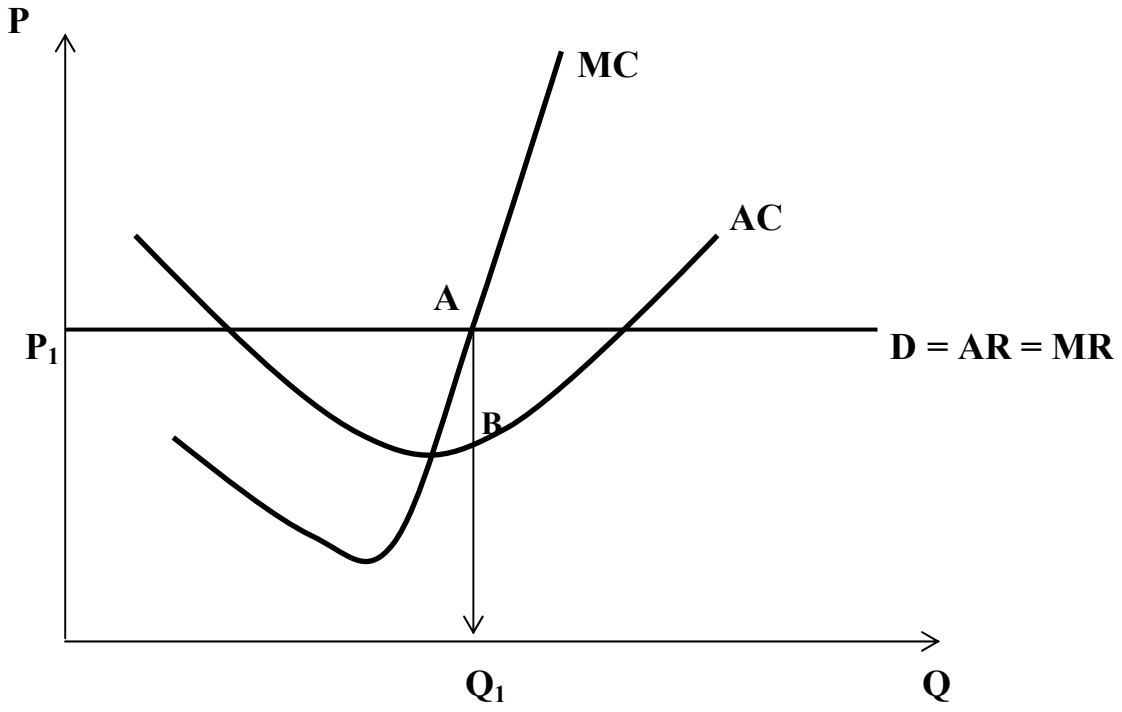

Diagram	*Explanation*
7 marks	**10 marks: 5 at 2 marks each**
• MC curve	• Equilibrium at point A: MC = MR and MC cuts MR from below.
• AC curve	• The firm produces Q1
• D = AR = MR	• Firm will sell this output at P1
• Point A	• Cost of production is at point B.
• P1	• Firm will earn SNP's because AR exceeds AC.
• Q1	
• Cost is at point B.	

17 marks

(ii)

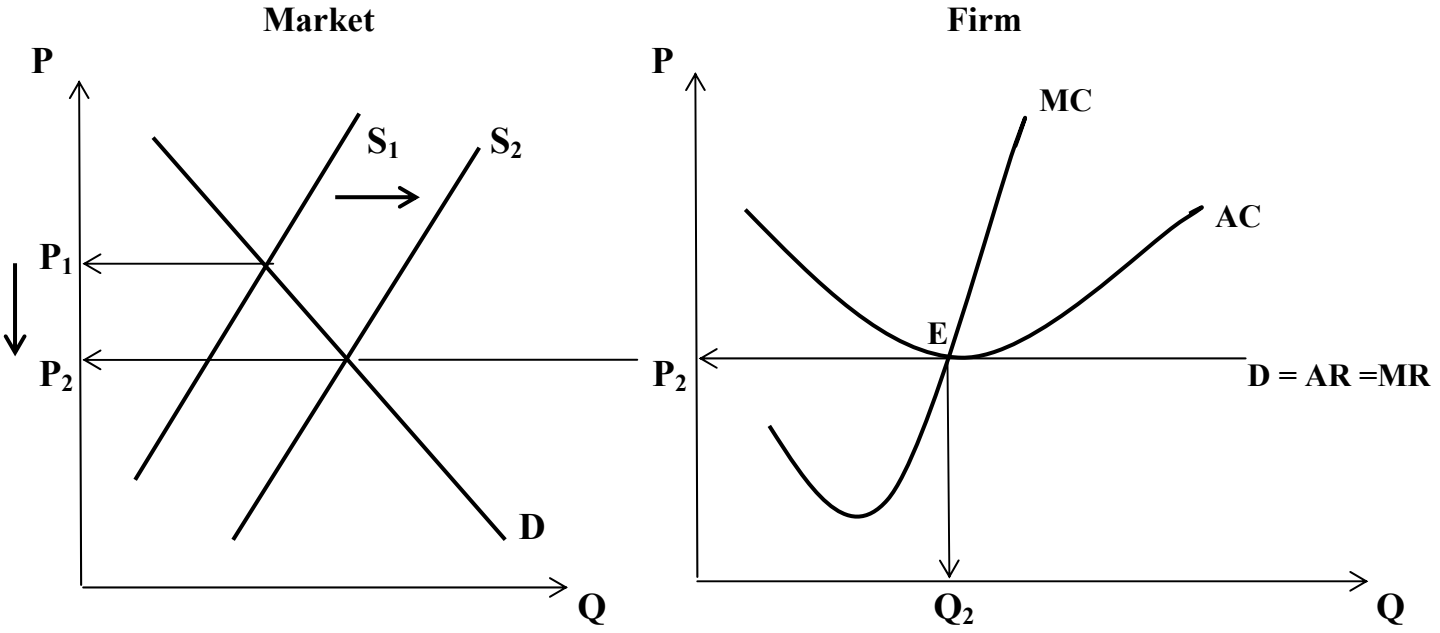

With the aid of labelled diagrams, explain the impact which the entry of new firms would have on the market **and** on the equilibrium position of the firm.

Market and Individual Firm

Market Diagram	Firm Diagram	Explanation
4 marks	**4 marks**	**10 marks: 5 at 2 marks each**
• S_1	• D = AR =MR (new)	• Market supply curve shifts out to the right.
• S_2	• P_2	• The market price falls
• P_1	• Q_2	• Individual firm's D/C falls / its price falls
• P_2	• Equilibrium point (E)	• Firm will now produce a smaller quantity.
		• Amount of SNP's earned will fall / are eliminated.

18 marks

(c) Contrast the characteristics of perfect competition with monopoly under the following headings:

- Barriers to entry;
- Profits in the long run;
- Economies of scale;
- Price discrimination. (20)

Barriers to entry: 6 marks

Perfect Competition	Monopoly
No barriers to entry exist. • Because there is free entry and exit into the industry.	**Barriers to entry do exist.** • Firms cannot enter as they may face cost barriers /government regulation which prohibits free entry.

Profits in the long run: 6 marks

Perfect Competition	Monopoly
Only earns normal profit. • Because there is free entry and exit into the industry new firms will enter and the SNP will be eroded. • As AR = AC.	**Can earn SNPs.** • Firms cannot enter and so this firm can continue to earn SNPs. • AR can exceed AC.

Economies of scale: 4 marks

Perfect Competition	Monopoly
Tend not to benefit from E/S. • Because they produce only a small fraction of total output they cannot achieve E/S.	**May benefit from E/S.** • As there is only one firm in the industry they can expand and may benefit from E/S.

Price discrimination: 4 marks

Perfect Competition	Monopoly
Cannot practise price discrimination. • The firm does not have control over the price it charges because it must accept the market price.	**Could practise price discrimination.** • It has monopoly power or has control over the price charged or output produced and so can charge different prices to different consumers for the same good.

Q3 Terms, Entrepreneurship, Survival of Small firms

(a) (i) Explain the following terms in relation to a factor of production:

- Supply Price;
- Transfer Earnings.

(ii) Explain the concept *Economic Rent* **and** outline **two** circumstances under which a factor of production can earn it. (25)

(i)

Supply Price:

The minimum payment necessary to bring a factor into use and maintain it in that particular use.

5 marks

Transfer Earnings:

The earnings of a factor in the next best alternative employment.

or

What a factor must receive to keep it in its present use and prevent it from transferring to another use.

5 marks.

(ii)

Economic Rent:

Any earnings of a factor of production above its supply price/transfer earnings.

5 marks.

Two circumstances under which a factor of production can earn it:

1. **Shortage in the supply of any factor of production**
   If land / labour is in short supply, its price will increase.

2. **Possession of a rare skill or talent**
   If a person has a skill which is in great demand e.g. a professional soccer player then they can command high fees.

3. **Rent of Ability**
   An entrepreneur who invents a much sought after commodity may command high income.

4. **Completely specific factors of production**
   There is no opportunity cost in the use of an existing factor of production which is completely specific (not adaptable to other uses e.g. a railway station) . If a payment is made for the use of this specific factor then this entire payment would be economic rent as the opportunity cost is zero.

2 points at 5 marks each.

(b) (i) State and explain the economic reasons why entrepreneurship is important to the development of the Irish economy.

(ii) State and explain **three** means by which the Irish Government could encourage entrepreneurship in Ireland. (30)

(i) The economic reasons why entrepreneurship is important to the development of the Irish economy.

1. Creates employment
Entrepreneurs need workers to produce goods/services. They provide viable employment opportunities for labour and help decrease unemployment.

2. Organises production
Entrepreneurs organise the other factors of production into production units. Without entrepreneurs these factors of production would lie idle.

3. What to produce / prices to charge
Entrepreneurs decide which goods and services are going to be produced and in what quantities, by anticipating consumer demand and deciding the prices to be charged.

4. Innovation
Successful entrepreneurs may invest part of their profits into developing new commodities which will benefit society thereby improving the standard of living / quality of life.

5. Encourages further investment / Enterprise culture
Entrepreneurs put both their money and skills into a business in the hope of making a profit and this may encourage further investment in the economy if successful.

6. Outlet for savers funds
Entrepreneurs provide an investment outlet for savers funds, generating a return on savings.

7. Revenue for the government
Entrepreneurs help generate revenue for the government through taxation revenues: corporation tax; VAT; income taxes.

8. Improve Balance of Payments
If the goods produced by the entrepreneurs are exported this will help improve the balance of payments position.

9. Creates wealth
Successful entrepreneurs create wealth, thereby leading to economic growth / increase in GNP.

3 at 5 marks each.

(ii) State and explain **three** means by which the Irish Government could encourage entrepreneurship in Ireland.

1. Enterprise education
If the government encouraged greater emphasis on enterprise education in schools and colleges then more individuals may be willing to undertake the risks involved.

2. Taxation policies
If the government maintains corporation profits tax rates then individuals may see the possibility of greater profitability. Similarly a reduction in VAT rates may increase demand for commodities and increase sales.

3. Government Policies / regulation
If the government reduced the regulations involved in setting up a business or removed administration obstacles then more people might become entrepreneurs. Also, if they offer grants and other incentives for establishing a business then more people might do so / create a favourable business environment.

4. Labour market policies
The availability of an educated / skilled workforce acts an incentive to individuals to establish a business. Investment in universities / 3rd level colleges.

5. Improved economic outlook / confidence in economy
If the government, through its economic and social policies, presents a positive outlook about the economy then individuals may take more risk.

6. Develop infrastructure
Investment in communications technology through the provision of broadband access will encourage people to start up business.

7. Improve competitiveness
Currently the competitiveness of Irish industry is improving. If measures can be taken to improve competitiveness further then individuals may be encouraged to start a business e.g. more competitive quotes for communications, insurance, energy etc.

8. Availability of bank credit
By stabilising the banks the government may make it possible for the banks to provide credit and so encourage people to borrow and establish a business.

9. Government initiatives
Examples include: 'Action Plan for Jobs 2012' provides support for businesses struggling to access credit with €100m Micro Finance Loan Scheme, €150m Development Capital Scheme and a Loan Guarantee Scheme.

3 at 5 marks each.

(c) 'There are 200,000 small firms in Ireland employing 655,000 people'.
(Small Firms Association, December 2011)
Discuss the reasons why small firms survive in the Irish economy. (20)

1. Small size of market / Scale of operation
The restricted size of the market may not facilitate the operation of large scale business e.g. in a rural area a small shop may be viable while a large supermarket may not.

2. Personal services
Consumers may desire personal attention in the provision of goods or services and a small firm may be the only type of business which can provide this e.g. a plumber providing repair services to households.

3. Consumer loyalty
A small firm may have built up a reputation over the years in the provision of goods and services to its customers and they may respond by being loyal to that firm, making it difficult for other firms to gain a foothold.

4. Support the community
Citizens in smaller communities may support local business so that the continuity of supply is guaranteed, thus helping to maintain a viable community e.g. farmers' markets supplying local produce to local business.

5. Traditional / Niche markets
- The type of product / service being supplied might make it more suitable for a small firm. Examples include: wedding planners; handmade/ craft products; perishable products etc.
- A small firm may find it easier to locate close to the market where it might be difficult for a larger firm to do so e.g. roadside sellers of local produce can be flexible in choosing their location.

6. Exclusive nature of the commodity
Heavy goods which are costly to transport may be manufactured locally on a small scale to supply nearby markets e.g. the manufacture of concrete blocks in areas which service local markets.

7. Availability of capital
Small firms may find it very difficult to get the finance to expand their operations and hence the business remains small.

8. Membership of voluntary groups.
Some firms producing on a small scale may offset the disadvantage they have in competition with large firms by engaging in a joint marketing strategy with other small suppliers – hotel groups, individually owned grocery shops trading under a shared name (Spar, Centra etc)

4 at 5 marks each.

Q4 Costs / Location of business

(a) With the aid of **two** clearly labelled diagrams, explain the relationship **between**:
(i) the short run average cost curve and long run average cost curve.
(ii) the short run average cost curve and marginal cost curve. (25)

(i)

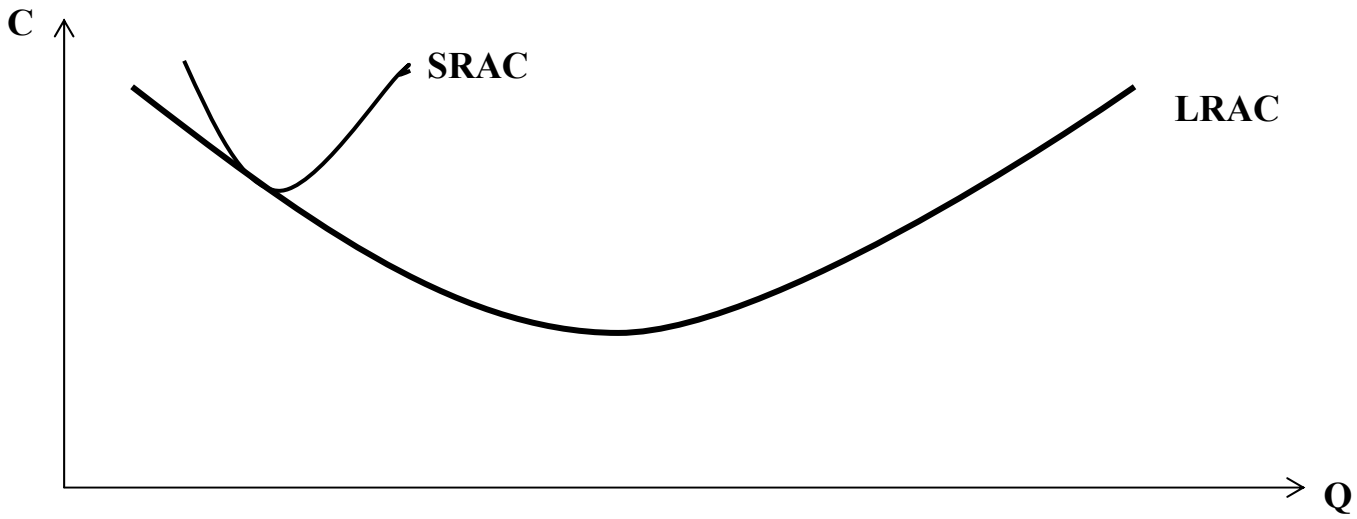

the short run average cost curve and long run average cost curve.

SRAC: Each SRAC curve represents a different scale of operation / size of firm.

or

As a firm expands each SRAC represents its costs at a different stage of development.

LRAC: Is made up of all the lowest points on the SRAC curves.

or

The aim of any firm is to maximise its profits so the firm will produce where unit costs of production are cheapest i.e. along LRAC.

13 (6+3+4) marks.

(ii)

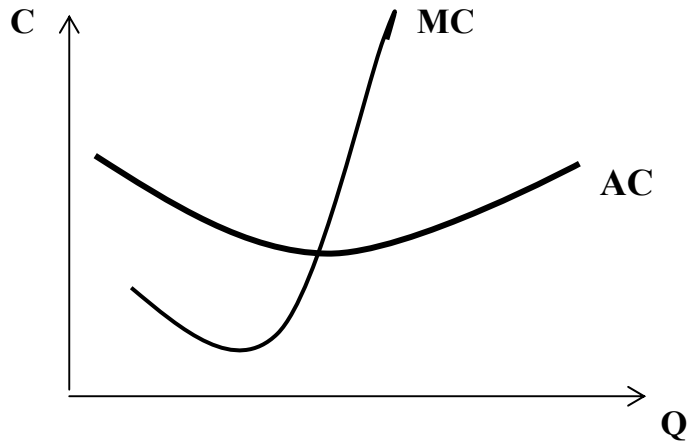

the short run average cost curve and marginal cost curve.

When MC **is greater than** AC then **AC is rising**
When MC **is less than** AC then **AC is falling**
When MC **equals** AC then **AC is at a minimum** / constant

12 (6+6) marks.

(b) Economic factors to be considered by a firm when deciding where to locate its operations. (25)

Within countries

Transport infrastructure Firm may require good efficient transport infrastructure to get their goods to the market, source raw materials etc. This may include a good road network and possible closeness to a seaport and/or airport.

Access to water supplies / power
A manufacturing firm will require the uninterrupted supply of power and the supply of clean water.

Land for expansion / cost of land
If the firm plans to extend it will require land at a reasonable price for expansion.

Planning permission
Firms must ensure that appropriate planning permission is available from the local authority.

Environmental regulations
A particular industry may be subject to certain environment regulations and these must be checked with the appropriate authority.

Workforce availability
The firm will require a skilled / English speaking workforce.

Government incentives
There may be tax incentives / grants towards location available if the firm locates in certain areas of the country.
The rate of Corporation Profits Tax in Ireland is one of the reasons why MNCs locate here.
Other incentives may be available to attract firms i.e. less restrictive planning permission etc.

Proximity to the market
A firm which relies on a steady flow of consumers must locate close to the market i.e. a boutique.

Proximity to the raw materials
A firm which requires the usage of large amount of raw materials must locate close to the availability of these e.g. a power generating station.

Other: Availability of social infrastructure / availability of back-up services (insurance / banking etc) / Government regulatory framework (bureaucratic red-tape, regulations).

Across Countries

Access to EU market / Member of the euro currency
Firms will locate where they have access to free movement of their goods within the EU. Membership of the euro makes payment for international transactions within the euro zone easier.

Good industrial relations
Firms want industrial peace so that production can continue uninterrupted by industrial action.

Attractiveness of return on investments
Firms will locate where the rate of return on their investment is sufficiently good to attract them to a particular location.

Stable economic climate / economic growth
Countries that are performing well / are experiencing economic growth offer increased business confidence, larger domestic markets and this may encourage firms to locate there.

Low wage / production costs
Firms may locate to regions where wage rates are low and / or production costs are low.

5 at 5 marks each.

(c) Ocean Blue Ltd produces two boats weekly and incurs the following weekly costs:

- Rent: €1,200
- Raw materials: €2,000
- Labour: €1,600
- Normal profit: €1,000

What is the minimum price at which **each** boat can be sold if production is to continue:
(i) in the short run? (ii) in the long run?

Explain your answers in **each** case. (25 marks)

(i) Short run:

	€
Raw Materials	2,000
Labour	1,600
Total variable costs	3,600 / 2
Minimum price per boat	1,800

Explanation: a firm must cover its variable costs in the short run

15 (9+6) marks.

(ii) Long run:

	€
Raw Materials	2,000
Labour	1,600
Rent	**1,200**
Normal profit	**1,000**
Total costs	5,800 / 2
Minimum price per boat	2,900

Explanation: a firm must cover all its costs in the long run

10 (6+4) marks.

Q5 Population, Economic Growth and Thomas Malthus

(a) The following table shows the world population and the projection for 2012, according to the United States Census Bureau (USCB) estimates:

Population in Billions	**1**	**2**	**3**	**4**	**5**	**6**	**7**
Year	1804	1927	1960	1974	1987	1999	2012
Years elapsed	-	123	33	14	13	12	13

(i) Suggest **two** reasons for the rapid growth in world population in recent times.
(ii) Discuss the economic effects of an increasing population on the Irish economy. (30)

(i) Suggest **two** reasons for the rapid growth in world population in recent times.

1. **Birth rate higher than death rate**

As the birth rate exceeds the death rate there is a natural increase in the world's population.

2. **Health care**

Advances in health care technology and medicine have led to fewer people dying from illnesses. The availability of antibiotics and access to vaccines has led to the elimination of many diseases such as measles and tuberculosis.

3. **Government policies**

Better sanitation has led to fewer diseases being spread through water.
Development of safe drinking water leads to less contamination.
Access to medication for various illnesses.

4. **Increased agricultural productivity**

Improved agricultural practices have led to fewer famines, allowing farming to sustain much larger numbers of people. Improved fertilizers and pesticides increase crop yields and reduce crops lost to pests thereby increasing the supply of food.

5. **Increased life expectancy**

Advancements in health care and improved standards of living are allowing people live longer.

6. **International migration**

In the developed regions population growth is largely due to high levels of international migration.

2 at 5 marks each.

(ii) Discuss the economic effects of an increasing population on the Irish economy.

1. Larger domestic market

- With a rising population the demand for goods and services within the country grows.
- This may lead to increased opportunities for investment.
- Firms who increase output may benefit from economies of scale.

2. Pressure on infrastructure / economic planning

- If the population lives in under-populated areas then services will be more fully utilised.
- Greater pressure is exerted on the current infrastructure of the country e.g. schools, hospitals, transport etc.
- An increase in population should lead to an increase in planning by both central and local authorities for future development of infrastructure/provision of services.

3. Dependency Ratio

- If increased numbers are in the labour force it will lower the dependency ratio and lead to increased tax revenues for the state.

or

- If the increase in population is due to an increase in the birth rate then the dependency ratio will increase requiring additional state finances.

4. Government employment strategy

- The numbers joining the labour market may be greater than anticipated making it important for the government to prioritise the creation of employment.

5. Land values

- As population density increases, available land becomes scarce and hence the price of land may increase.

6. Government finances

- If population increase is due to increased birth rates then increased spending on services is required i.e. education, health etc.
- If the increase in population is due to an increased labour force then tax revenue will increase i.e. VAT, income taxes etc.
- If the increase in population leads to increased unemployment then government current expenditure will increase / social welfare payments.

4 at 5 marks each.

(b) (i) State and explain the benefits of economic growth for developing countries (LDCs).
(ii) Discuss **one** advantage and **one** disadvantage for the Irish economy of increased growth rates in developing countries (LDCs). (25)

(i) State and explain the benefits of economic growth for developing countries (LDCs).

1. Increased standard of living
Higher incomes will enable people buy more goods and services and so their standard of living will increase.

2. Better services
Better education, improved health services, better housing should mean increased life expectancy.

3. Employment / less reliance on primary sector
Increased opportunities for employment through increased demand.
Less reliance on agriculture / the primary sector to create jobs.

4. Resources available to the government
Increased tax revenues will allow the government scope for further investment in the country.

5. Alleviation of poverty
More schools and houses and other essentials services will help reduce poverty.

6. Investment in Research & Development
More monies should become available for investment in R & D which will increase economic growth.

7. Reduced reliance on foreign aid / borrowing
With economic growth LDCs will need less foreign aid / may be able to reduce foreign borrowing.

3 points at 5 marks each.

(ii) **One** advantage and **one** disadvantage for the Irish economy of increased growth rates in LDCs.

Advantages	Disadvantages
Increased exports / larger market With higher incomes people in LDCs may be able to buy more exports resulting in increased economic growth in Ireland.	**Re-location of companies** Some MNCs / Irish firms may re-locate to LDCs resulting in unemployment in Ireland.
Lower Irish consumer prices LDCs may be able to sell their commodities in Ireland at cheaper prices than domestically produced goods.	**Greater import bill** If the goods from LDCs are cheaper it may result in increased imports, a higher import bill, job losses in Ireland.
Employment If exports increase then the opportunities for jobs in Ireland increases.	**Increased demand for resources** LDCs will be increasing their demand for scarce resources and this may increase prices e.g. oil prices.
Less need for Irish state aid / opportunity cost If LDCs experience growth then this may reduce the need for the Irish government to fund development / the government can use this money for something else.	**Increased world pollution** Economic growth may cause increased pollution with the consequent necessity of Ireland having to address this / increased carbon emissions.
Disposable incomes in Ireland There may be less need to give financial aid and so Irish citizens may have increased disposable income.	
Economies of Scale If Irish firms increase production to supply the LDCs they may benefit from economies of scale.	
1 at 5 marks.	**1 at 5 marks.**

(c) The classical economist, Thomas Malthus, in his work *An Essay on the Principle of Population* (1798) created a theory on population.

(i) Explain Malthus's theory on population.

(ii) Is Malthus's theory on population relevant today? Explain your answer. (20)

(i) Explain Malthus's theory on population.

- Malthus stated that population increases in a geometric progression (i.e. 2, 4, 8, 16 etc) while food supply increases in an arithmetic progression (i.e. 2, 3, 4, 5 etc).
- Population would outgrow the means of subsistence. The outcome would be famine, disease etc.

10 (4+4+2) marks.

(ii) Is Malthus's theory on population relevant today? Explain your answer.

	Yes His theory is relevant today	**No** His theory is not relevant today
Population	• The rapid increase in population • World population has exceeded 7 bn • There is an uneven distribution of population worldwide between LDCs and DCs.	• Extensive population control measures are in place worldwide which are helping control population growth. • Some countries impose strict population controls e.g. China's 'One Child Policy'.
Food Production	• The rapid increase in population cannot be matched with a proportionate increase in food production. • In some developing countries there is malnutrition. • The UN estimates that in Africa if population and soil degradation continues, the continent might be able to feed just 25% of its population by 2025.	• Because of the development of high yielding crops /Genetic modification means that food production is being increased. • The availability of cheaper imports from developed nations (EU; North America) is helping the distribution of food worldwide.
	2 points at 5 marks each.	**2 points at 5 marks each.**

Q6 Economic Aims, Taxation, Third level education funding

(a) One of the economic aims of the Irish Government at present is to decrease government current expenditure. Discuss **four** other economic aims of the Government **and** use relevant statistics/information to justify your choice. (20)

1. Reduce unemployment (curb emigration)
Pursue policies which will improve our competitiveness, boost exports and so help create jobs in Ireland. This would help reduce the numbers emigrating from Ireland. Unemployment currently stands at 14.8%.

2. Achieve economic growth
Growth rates for the Irish economy are low: 0.5% for 2012. The government is hoping for a return to a position of improved economic growth so that jobs are created, investment takes place and the state's financial position improves.

3. Broaden the tax base
The government has introduced the household charge, septic tank tax inspection charge and are planning to introduce a water tax. This will provide stability and increased certainty for government revenue.

4. Reduce the national debt
At the end of May 2012 Ireland's National Debt was €129.03 bn.
The government must, in agreement with the Troika, reduce this. This may help confidence in the economy. The funds from the sale of state assets may be used to reduce the debt.

5. Stability in the banking sector
By nationalising the main banks the government wants to restore stability to this sector, generate confidence and so encourage bank lending, which may stimulate economic investment / economic growth.

6. Improve state services / make them more efficient
Trying to do more with less. The government wants to maintain services for the public but are giving less money to each department to fund these services.

7. Improve infrastructure
By investing in the infrastructure e.g. schools building programme €1.5 bn. public transport etc. the govt. hopes that it will help create employment, encourage further investment and help boost economic activity.

8. Boost exports / improve competitiveness
By taking steps to improve competitiveness the government hopes that Irish exports will continue to grow and so help create jobs. However, slowing economic growth rates in our exports markets may affect the demand for our exports.

9. Restore consumer confidence
The government aims to stabilise the economy in order to encourage people to spend. Consumer confidence has been low. The QNHS reports changing spending patterns among Irish households.

10. State finances
The government plans to reduce current expenditure, increase taxation revenue and so reduce the government budget deficit to 3% of GDP by 2015.
Budget 2012: Tax receipts:€35.6 bn / Non-Tax revenue: €2.5 bn / Current Expenditure: €51.2 bn so the Current Budget Deficit is expected to be €13.1 bn.

11. Promote balanced regional development
The National Development Plan aims to do this. The government must develop broadband, ensure the continuity of regional airports, develop/promote educational opportunities in the regions so as to stimulate economic activity and encourage economic growth.

12. Distribution of wealth
The government must continue to ensure that social welfare recipients' standard of living is maintained, that it provides adequately for future pensions and helps to redistribute income within the state, given the current constraints on government current spending.

4 at 5 marks each.
Must refer to current statistic or piece of relevant information.

(b) 'Most euro zone countries with large deficits are using VAT to generate revenue.'
(Irish Tax Institute, The Irish Times, November 2011)

(i) Explain, using examples, the difference between direct taxes and indirect taxes.
(ii) Discuss the economic advantages **and** disadvantages for the Government of increasing VAT rates instead of income tax rates in its most recent budget.
(iii) Outline how imposing a tax on sugary foods (e.g. fizzy drinks) could benefit the Irish economy. (35)

(i) **8 marks**

	Direct taxes	**Indirect taxes**
Explanation	Are taxes on income / wealth / profits	Are taxes on goods / services / spending
Example	Income tax; CPT; DIRT	VAT, Excise duties

(ii) Discuss the economic advantages and disadvantages for the Government of increasing VAT rates instead of income tax rates in its most recent budget.

Advantages (of increasing VAT instead of income tax rates)	**Disadvantages** (of increasing VAT instead of income tax rates)
Economic The costs of collection are borne by traders / retailers and not by the state. The revenue collected is much greater than the costs of collection.	**Inflation** Increased VAT rates will lead to higher prices causing cost- push inflation.
Impossible to evade As the tax is built into the selling price they are impossible to evade.	**Inequitable / Regressive** Indirect taxes do not take a person's ability to pay into account and so the burden falls more heavily on lower income groups.
Convenient As they are included in the selling price they are convenient for the taxpayer.	**Disincentive to spend** With rising prices in the current recession it may cause people to defer spending.
No disincentive to work With an increase in direct taxes taxpayers may feel a disincentive to work. This does not occur with an increase in VAT.	**May lead to black economy activities** Some consumers may switch to the black economy leading to a loss of revenue for the state.
Used by government to change consumption patterns. The government could increase VAT on those commodities which it deems harmful to the public i.e. cigarettes, alcohol	**Burden of collection passed to retailers/traders.** They act as revenue collectors and procedures must be put in place to collect, record and remit the revenue, increasing the costs for the firms.
Acts as a built in stabiliser. As the economy expands spending rises and so too will the revenue collected from taxation.	**Revenue uncertain** The revenue collected by the state is not as certain as that collected under direct taxes.
2 at 5 marks.	**2 at 5 marks.**

(iii) Outline how imposing a tax on sugary foods (e.g. fizzy drinks) could benefit the Irish economy.

1. Revenue for state
This tax would bring in much needed revenue for the government.

2. Help fund health initiatives
The revenue raised could be used to fund programmes which tackle obesity particularly among young people.

3. Reduce consumption of sugary foods
The tax would increase the price of these foods and this may act as a disincentive to purchasing these foods.

4. Help reduce future health costs / healthier population
By helping to reduce current consumption there may be less health problems in the future leading to less expenditure on health. Reduced illnesses in the population will help to reduce current health costs.

1st correct point at 4 marks.
2nd correct point at 3 marks.

(c) State and explain **two** economic arguments in favour of and **two** economic arguments against third level students contributing to the cost of their higher level education. (20)

Economic arguments in favour	Economic arguments against
Reduced cost for taxpayers State cost for each student attending is reduced and so the taxpayer is saved this amount. Taxpayers who don't go to 3rd level won't feel aggrieved that they must pay the cost.	**Discourage people from attending** The additional burden may discourage some people from attending third level as it may become too expensive / some students may drop out.
Opportunity cost The saving made on third level fees can be used by the government for other priorities.	**Reduce skills of population** If less people attend then the educational standard / skills of the population may decline.
Effect on third level institutions The extra revenue may be used to extend the range of courses, appoint new staff and improve the quality of education provided.	**Reduced incentive to invest** If MNCs see the quality of the workforce affected then they may not locate in Ireland.
Equitable Those students' families who can afford to pay may now pay a greater contribution towards their education and may allow greater grants to be given to those who cannot pay. If earning potential is increased then it is fair that they contribute more.	**Inequitable** The additional cost may fall more heavily on low income families and as they can least afford the fees it may be considered inequitable.
	Increased debt levels Some families may be forced to borrow to pay for their education. Reduced disposable incomes will reduce their standard of living.
2 at 5 marks.	**2 at 5 marks.**

Q7 Trade / Competitiveness / Slowdown in euro growth rates

(a) The table below illustrates the Law of Comparative Advantage.

Country	**Output (production per worker per week)**	
	Food	**Clothing**
United Kingdom	**40 units**	**10 units**
China	**60 units**	**20 units**
Total Output	**100 units**	**30 units**

(i) State the *Law of Comparative Advantage*.
(ii) Explain how both countries benefit from international trade in the above example.
(iii) Calculate the terms of trade for both goods. Show your workings. (30)

(i) Law of Comparative Advantage

The law states that a country should specialise in the production of those goods and services in which it is relatively most efficient / has the greatest comparative advantage and trade for the remainder of its requirements.

10 (6+4) marks.

(ii) Explain how both countries benefit from trade in the above example.

Option 1
If the student assumes that there are only 2 countries in the world and interprets the question as saying how the world will benefit from trade.

- With specialisation the output of clothing has increased by 10 units or **33.33%.**
- The output of Food has decreased by 20 units or **20 %**
- Therefore since the increase in the output of clothing of 33⅓% is greater than the decrease in the output of food of 20%: the world is better off.

8 (3+3+2) marks.

Option 2
The student answers part (ii) independently of answering part (iii)

UK
For each unit of Clothing which the UK imports, provided the UK gives China less than what it would have taken themselves to produce these clothes i.e. less than 4 units of Food, then the UK benefits from trade.

China
For each item of Food which China imports, provided China gives the UK less than what it would have taken them to produce this Food i.e. less than 0.33 units of Clothing, then China benefits from trade.

Option 3
The student answers part (iii) of the question first and then answers part (ii) using the info obtained.

If the UK can get more than **0.25 of a unit of clothing** for each 1 unit of food which it exports then it benefits from trade.

If China can get more than 3 **units of food** for each 1 unit of clothing which it exports then it benefits from trade.

8 marks

(iii) Calculate the **terms of trade** for both goods. Show your workings.

UK

1 unit of Food	is the equivalent of / equals	0.25 units of clothing
1 unit of Clothing	is the equivalent of / equals	4 units of food

China

1 unit of Food	is the equivalent of / equals	0.33 units of clothing
1 item of Clothing	is the equivalent of / equals	3 units of food

So the possible terms of trade for

FOOD: lies between 0.25 units of clothing and 0.3 units of clothing.
CLOTHING: lies between 4 units of food and 3 units of food.

4 at 3 marks.

(b) (i) Discuss **three** economic factors which affect the competitiveness of Irish firms in international trade.
(ii) Outline how international trade benefits Irish consumers. (25)

1. Irish inflation rates v. that of competitors

- If the level of inflation is lower in Ireland than in the firm's export markets then the firm's goods have a price advantage.

2. Value of the Euro v. that of other currencies

- If the value of the euro rises against that of other currencies then the price of that firm's exports will rise.
- In the recent past the euro fell against both the dollar and sterling making exports to these countries cheaper / imports from these countries dearer.

3. Transport costs

- As Ireland is an island nation transport costs can be significant when exporting goods from Ireland and must be included into the final price.
- Transport costs are rising: toll charges; fuel prices.
- The rise in world oil prices has meant that Irish producers face a rising transport bill.

4. Labour Market - Costs

- If labour costs in Ireland rise above that in export markets, then these additional costs must be borne by the final consumer and this increases the price of the exports.
- Industry representatives have stated that Ireland must limit wage increases so as to maintain international competitiveness / lower wages rates in the public sector.
- The introduction of the minimum wage rate has increased labour costs

5. Government policies which affect a firm's cost structure

- Any actions by the government or EU imposing further requirements on industry which have cost implications for firms will have the effect of making exports less competitive.
- Examples include increasing rates of VAT, additional regulations in the market.

6. Costs of production

- Many firms have expressed concern about the cost of utilities i.e. waste disposal; water provision.
- These cost increases force prices up and this makes exports less competitive.
- With rising oil prices energy costs rise leading to reduced competitiveness.

3 at 5 marks each.

(ii) Outline how international trade benefits Irish consumers.

1. **Greater choice of commodities / Commodities not produced in Ireland**
   - Trade allows us benefit from a greater variety of goods and services than would be available without trade.
   - Ireland lacks some essential raw materials for production and trade allows us to import these and produce commodities in Ireland.

2. **More competitive prices**
   - Trade results in greater competition on the market which should lead to more competitive prices for Irish consumers.
   - With trade companies may expand production and thus may benefit from economies of scale. These savings may be passed onto the consumers in the form of lower prices.

3. **Innovation**
   - To attract customers companies may invest heavily in product design and innovation. Consumers will benefit through the availability of up-to-date products i.e. Apple iPad.

2 at 5 marks each.

(c) 'Euro area growth is forecast to slow down from 1.6% in 2011 to 0.2% in 2012'. (OECD, 2011)
Discuss the possible effects on the Irish economy of the slowdown in the growth rate in the euro area. (20)

1. Exports
With declining incomes within the euro area the demand for Irish exports will fall.

2. Employment
If demand for Irish exports fall then there will be job losses and unemployment will rise.

3. Standard of living
With declining incomes and rising unemployment our standard of living will fall.

4. Government Finances
With declining economic activity the revenue collected by the government will decline.
As unemployment rises the expenditure on social welfare will increase.

5. Emigration
Due to the rise in unemployment in Ireland and the slowdown in economic growth the level of emigration from Ireland may increase.

6. Reduced FDI
With declining demand foreign companies may lack the incentive / funds necessary to expand.
This may cause foreign direct investment into Ireland to decline.

7. Imports
If demand for Irish exports falls then production will fall and this may lead to a fall in demand for imports.

8. Interest rate reduction
In an effort to stimulate economic growth the ECB may reduce interest rates.

4 at 5 marks each.

Q8 Emigration / Unemployment / John Maynard Keynes

(a) It is often said that 'push' factors and 'pull' factors drive emigration.

(i) Describe **two** economic 'push' factors OR **two** economic 'pull' factors currently affecting emigration from Ireland.

(ii) State and explain the positive **and** negative consequences of emigration for the Irish economy.(30)

(i) Push and pull factors

Push factors	Pull factors
Economic recession in Ireland This has resulted in increasing unemployment and with fewer available job opportunities people are emigrating / FDI is relocating to low cost economies.	**Job opportunities abroad** Those people who can are emigrating to find available jobs in those countries where vacancies exist e.g. Canada; Australia.
Wage rates in Ireland Wage rates in Ireland are falling. This means that the standard of living is declining and so people are seeking a better standard of living abroad.	**Develop skills abroad** Some skilled workers, as part of their professional development, emigrate to develop their skills.
Rising levels of taxation in Ireland. The introduction of the various income levies / new taxes have resulted in a reduced standard of living. Those people who are mobile may seek a higher standard of living abroad.	**Better standard of living** The possibility of better pay rates, lower taxes and a better lifestyle is attracting younger people to emigration.
Prospects for economic recovery Some people are concerned for their future in Ireland and see their prospects as poor. They are seeking opportunities for a better lifestyle elsewhere e.g. Canada / Australia / USA.	**More optimistic outlook / Existence of Irish networks abroad** Some people are emigrating because the outlook abroad is more positive and the existence of Irish communities makes emigration easier.

Any 2 push OR pull factors at 5 marks each.

(ii) State and explain the positive **and** negative consequences of emigration for the Irish economy.

Negative consequences	Positive consequences
Higher dependency ratio The active population is probably leaving leading to higher dependency ratio and the need for the government to finance this increasing dependent population.	**Unemployment reduced** Those people who emigrate may have been unemployed if they stayed in Ireland. This reduces the strain on the government finances to fund increasing social welfare payments.
Opportunity costs The state loses out on its investment in the education/training of these citizens. Ireland may be educating workers for foreign countries.	**Emigrants returning to Ireland** Emigrants when they return may help those companies involved in tourism such as airlines, pubs etc. Emigrants may also send home finance to their families and in the long term return home with newly acquired skills.
Loss of skills within the economy / "Brain Drain" Lose those workers / graduates who have acquired skills which are the skills needed to help the economy towards economic growth. The "brain drain" may deprive the economy of much needed skills.	**Contacts / Export opportunities** The people who emigrate may be willing contacts for Irish exporters who may be anxious to find markets abroad. Irish emigrants may set up business providing jobs to new emigrants, improving skills and providing an outlet for Irish exporters e.g. O'Neill's GAA jerseys.
Smaller domestic market As the domestic market contracts there may be reduced opportunities for investment by businesses / entrepreneurs.	**Demand for state services** With a declining population the demand for state service may decline e.g. schools, health care, transport etc
Upward pressure on Irish wage levels The highly trained and skilled workers are more mobile thus they leave. To try to retain these workers firms may have to increase wage levels.	
2 at 5 marks.	**2 at 5 marks.**

(b) (i) State the rate of unemployment in Ireland during 2012, as indicated by the Live Register.
(ii) Outline the limitations of the Live Register in measuring the rate of unemployment in the Irish economy. (20)

(i) State the rate of unemployment in Ireland during 2012, as indicated by the Live Register.

14.8% (*May 2012: 432,907)*

(Forecasted rate during 2012: 14.1%)

5 marks

(ii) The limitations of the Live Register in measuring the rate of unemployment in the Irish economy.

Included but should NOT be:

(a) It includes people who are legitimately working part time and signing on part time:

- All those on Jobseekers Benefit (JB) - excluding systematic short-time workers
- All those on Jobseekers Allowance (JA) - excluding smallholders/farm assists and self-employed persons
- Part-time workers (those who work up to 3 days a week), seasonal and casual workers entitled to Jobseekers Allowance or Benefit.

(b) It includes those people who may be drawing social welfare but who may also be working (in the black economy) at the same time.

(c) It includes those people who may not be actively seeking employment.

(d) It includes those signing on only for 'PRSI credits' and are not unemployed.

Excluded but should NOT be:

(e) People who though unemployed and seeking employment are not on the live register (because they are not entitled to any benefits).

3 at 5 marks each.

(c) The economist John Maynard Keynes, author of *The General Theory of Employment, Interest and Money* (1936), supported the use of fiscal policy by Government to create full employment.

(i) Explain the above statement.
(ii) Discuss **two** other key concepts which Keynes contributed to economic thought. (25)

(i) Explain the above statement.

- He suggested government cut direct taxation to boost income, therefore boosting expenditure to help create jobs.
- The government could increase its expenditure, thereby increasing demand (through direct public works) so as to help create jobs.

13 (9+4) marks.

(ii) Discuss **two** other key concepts which Keynes contributed to economic thought

Equilibrium National Income.
National income could reach equilibrium without reaching full employment.

Output is demand determined.
The size of national income depends on expenditure i.e. $Y = C + I + G + X - M$

Investment decisions by entrepreneurs.
He stated that investment by entrepreneurs depended more on businessmen's expectations than on the rate of interest.

Investment could be less than savings.
This could result in a leakage in spending which decreases national income and employment.

New Economic Concepts – The Multiplier
He developed new tools to explain his theories including the multiplier: Any initial increase in spending will cause a much greater increase in GNP due to the fact that one person's expenditure is another person's income. He developed concepts such as: MPC, MPM, etc.

Liquidity Preference Theory:
People may prefer to hold their wealth in money form for three reasons:
transactionary; precautionary and speculative reasons.

Managed system of exchange rates:
He favoured a system of foreign exchange rates which could be 'managed' by the state rather than the gold standard.

2 at 6 marks each.