Coimisiún na Scrúduithe Stáit
State Examinations Commission

Junior Certificate Examination, 2011

Technology

Higher Level

Wednesday, 22 June
Afternoon, 2:00 - 4:00

Section A

Instructions:

1. Answer **Section A** (short answer questions). 100 marks
2. Answer either **(a) or (b)** from each question in **Section B**. 50 marks
3. Answer **one** question from **Section C**. 50 marks
4. Hand up this paper at the end of the examination along with answer sheets for **Section B and Section C**.

Centre Number

Examination Number

For Examiner		
Question		**Mark**
Section A		
Section B	**Q1 (a)**	
	(b)	
	Q2 (a)	
	(b)	
Section C	**Q3**	
	Q4	
	Q5	
	Q6	
	Total	
	Grade	

Write your examination number in the box provided on this page.

Section A Answer 25 questions from this section - all questions carry equal marks. **100 marks**

1.

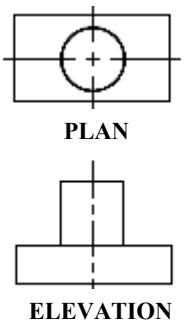

Name the type of drawing projection shown.

Projection: _____

2.

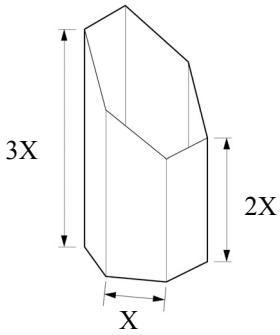

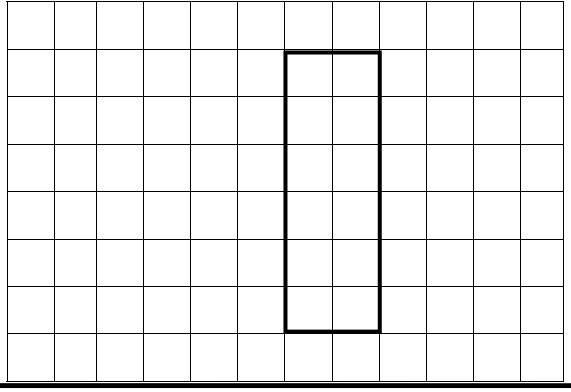

Complete the development of the hexagonal container shown.

3.

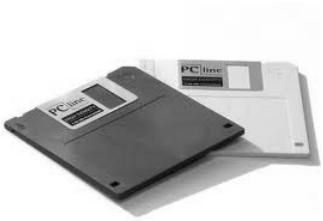

State **two** reasons why floppy disks are no longer in widespread use for data storage.

(i): _____

(ii): _____

4.

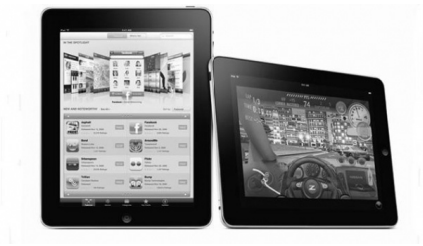

State **two** ways in which data on a computer can be protected from unauthorised access.

(i): _____

(ii): _____

5. State the meaning of **each** of the safety signs shown.

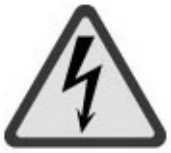

(i)

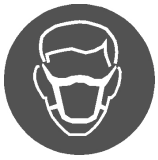

(ii)

(i): _____

(ii): _____

6.

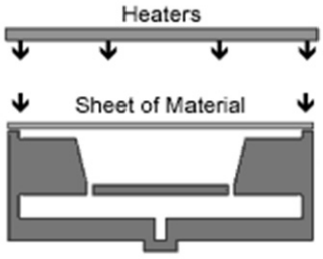

Name the plastic shaping process shown

and

explain why only a thin sheet of plastic can be used in the process.

Process: _____

Reason: _____

7.

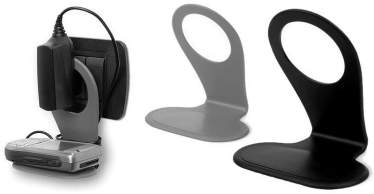

In relation to plastics, explain the term **thermoplastic**.

Thermoplastic: _____

8.

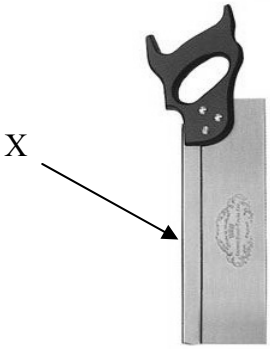

Name the type of saw shown

and

explain the purpose of part X on the saw.

Saw: _____

X: _____

9.

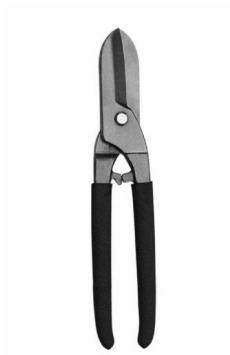

Name the tool shown

and

name a material which could be cut by the tool.

Name: _____

Material: _____

10.

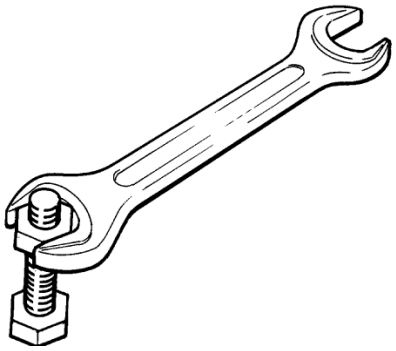

Indicate clearly on the sketch the location of:

(i) the fulcrum

and

(ii) the effort.

11.

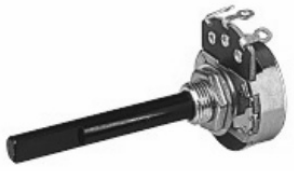

Name the electronic component shown

and

state the function of the component in a circuit.

Name: _____

Function: _____

12.

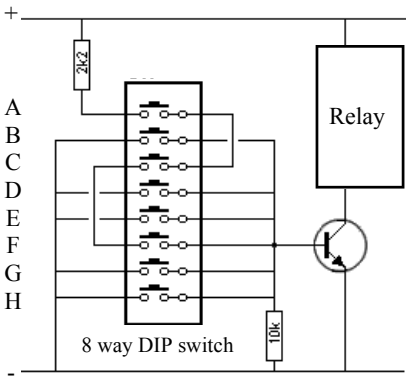

The relay, in the circuit shown, will only operate when a certain set of switches are closed.

Indicate if the switches listed should be 'open' *or* 'closed' to activate the relay.

SWITCH	OPEN	CLOSED
A		
C		
E		
G		

13.

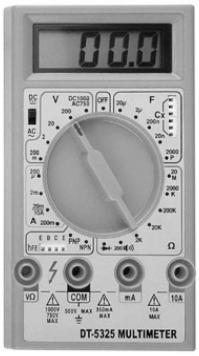

State the units used to measure:

(i) Current

and

(ii) Potential Difference.

Current: _____

Potential Difference: _____

14.

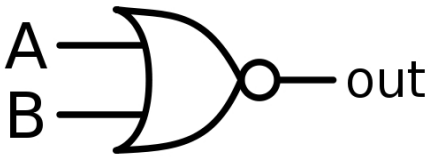

Complete the truth table for the logic gate shown.

Truth Table

A	B	out
1	1	
0	1	

15.

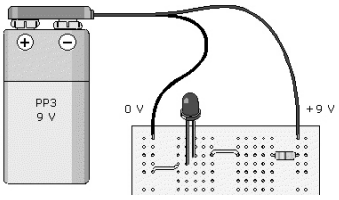

Assuming all components are in working order, give **two** reasons why the LED in the circuit shown might not light.

(i): _____

(ii): _____

16.

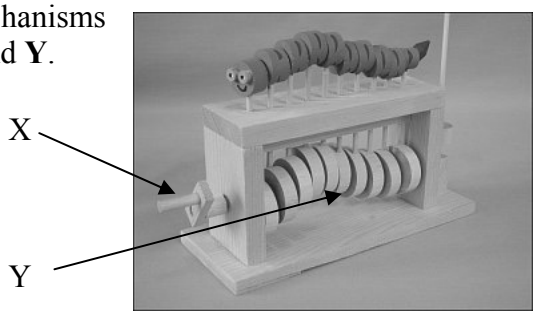

Name the mechanisms shown at **X** and **Y**.

X: _____

Y: _____

17.

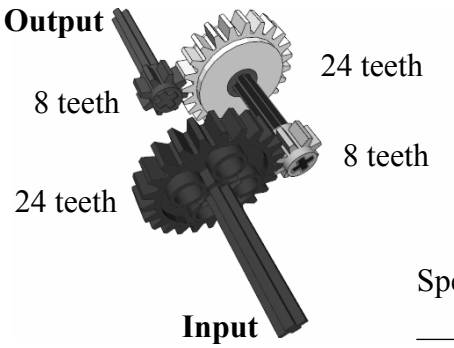

If the input shaft is turning at 180 RPM, calculate the speed of the output shaft.

Speed: _____

18.

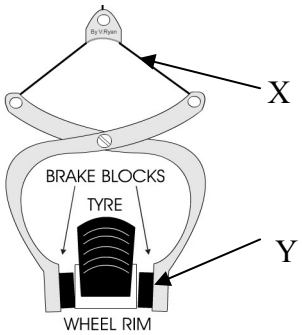

Name the forces acting at **X** and at **Y** on the bell-crank mechanism shown.

X: _____

Y: _____

19.

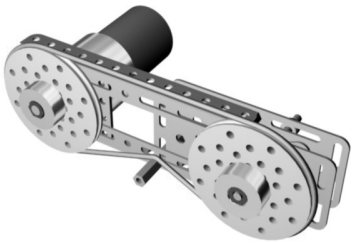

State **two** advantages of the pulley and belt system shown over a chain and sprocket system.

(i): _____

(ii): _____

20.

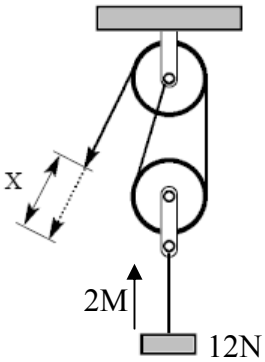

How much effort is required to lift the 12 N load shown?

and

how many metres of rope **X** will have to be pulled to lift the load 2 metres?

Effort: _____

Metres: _____

21.

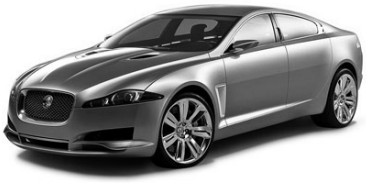

Name **two** safety features found in modern cars.

(i): _____

(ii): _____

22.

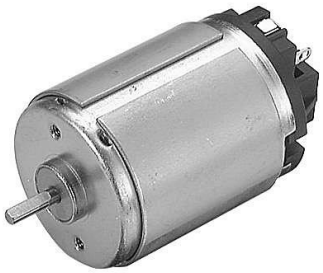

State **two** energy conversions taking place when an electric motor is running.

(i): _____

(ii): _____

23.

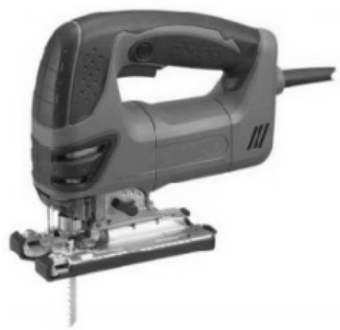

State **two** safety precautions which should be observed when using a jig saw.

(i): _____

(ii): _____

24.

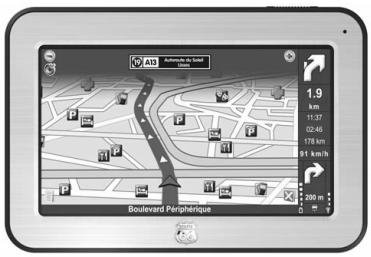

Name the technology which allows 'SatNav' devices to determine a location.

Technology: _____

25.

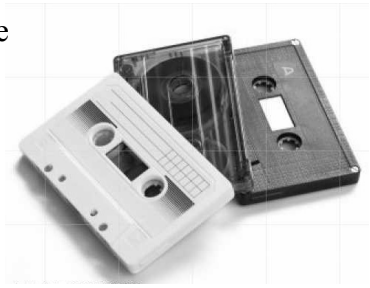

State **two** ways in which technology has changed the music industry in recent years.

(i): _____

(ii): _____

26.

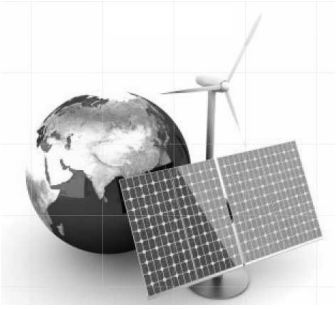

State **two** reasons why it is important to invest in renewable energy.

(i): _____

(ii): _____

27.

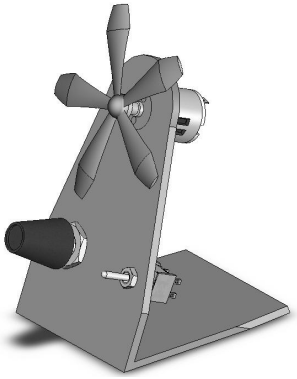

State **two** reasons why a completed task project (such as the desk fan shown) should be evaluated.

(i): _____

(ii): _____

28.

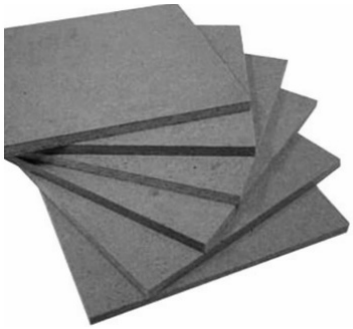

In relation to manufactured boards, explain the terms **MDF** and **Veneer.**

MDF: _____

Veneer: _____

29.

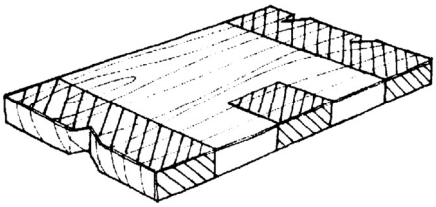

Explain the meaning of the hatched lines in the sketch shown.

Meaning: _____

30.

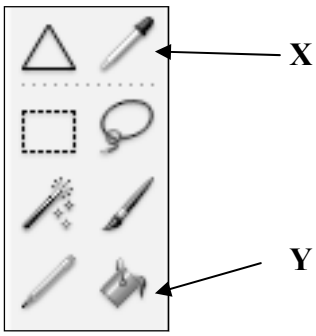

Explain the function of the symbols **X** and **Y** shown, found in a graphics application menu.

X: _____

Y: _____

31.

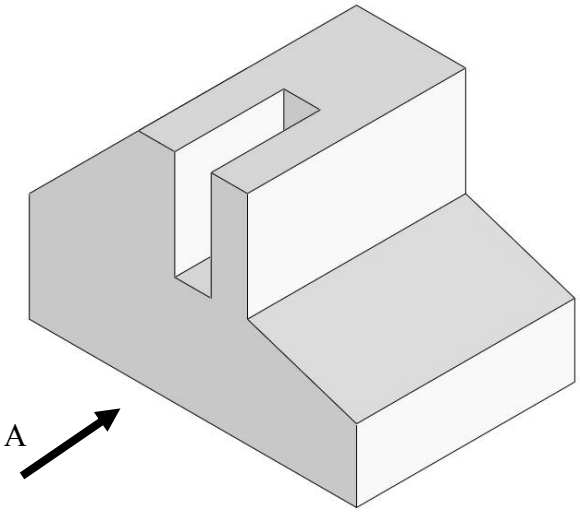

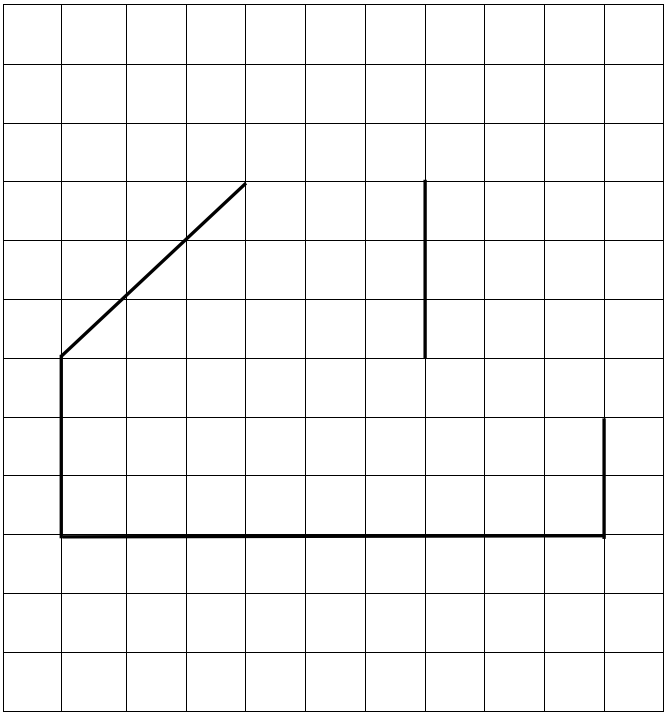

Complete the elevation of the object shown when viewed in the direction of arrow **A**.

32.

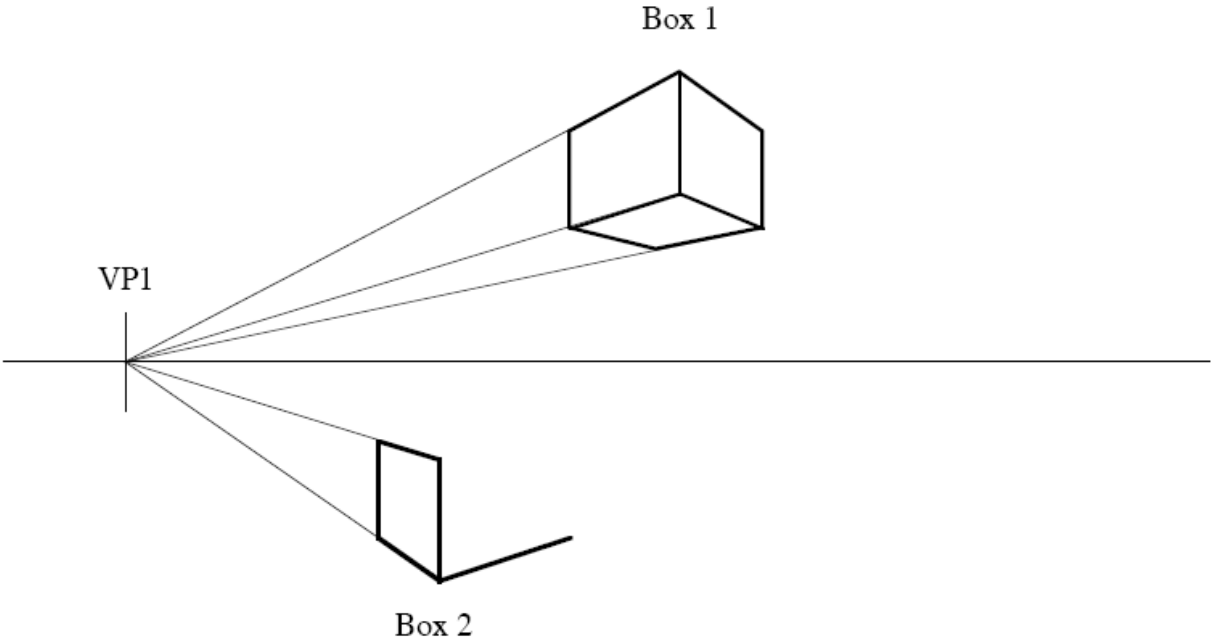

Locate the second vanishing point VP2 and complete the perspective of Box 2.