WARNING

You must return this paper with your answer book. Otherwise marks will be lost.

Write your Examination Number here:

Coimisiún na Scrúduithe Stáit
State Examinations Commission

JUNIOR CERTIFICATE EXAMINATION, 2011

GEOGRAPHY – ORDINARY LEVEL

SECTION 1 – FOLDER (60 marks)

FRIDAY, 10 JUNE – MORNING, 9.30 - 11.30

NOTE: SECTION 2 OF THIS PAPER IS SUPPLIED SEPARATELY

SECTION 1 (60 MARKS)

Answer **ALL** questions.
You have a choice within four questions.
Be sure to return this folder with your answer book.
Otherwise, marks will be lost.

1.

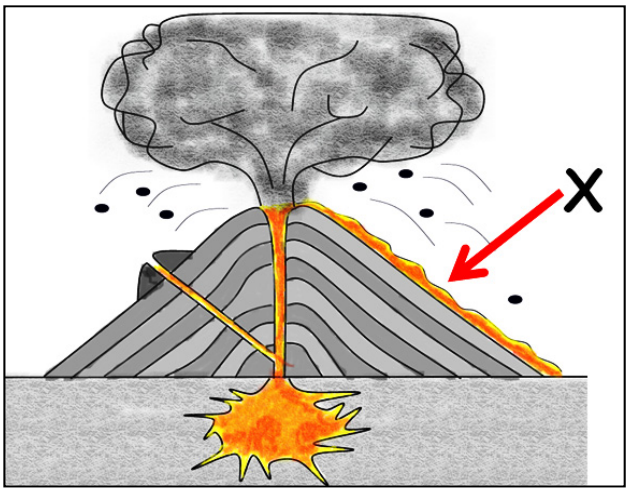

VOLCANOES

During a volcanic eruption, hot molten rock released on the surface, shown at **X** in this diagram is called:

Magma ☐

Volcanic ash ☐

Lava ☐

[tick ✓ the correct box]

2.

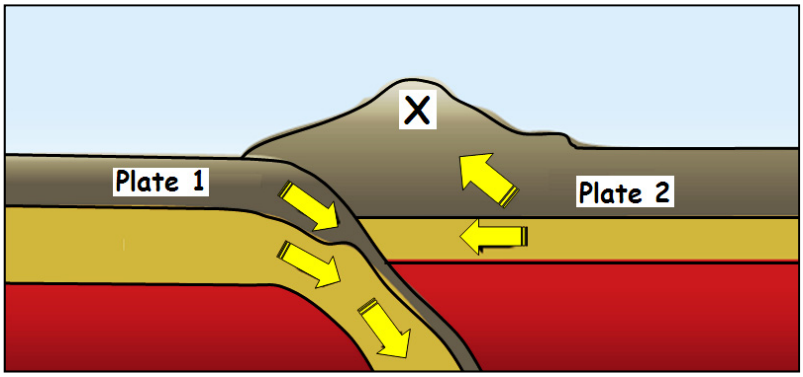

PLATES

The diagram above shows two of the earth's crustal plates colliding.

The feature shown at **X** is:

A Mid-Ocean Ridge ☐

A Fold mountain ☐

The Mantle ☐

[tick ✓ the correct box]

3.

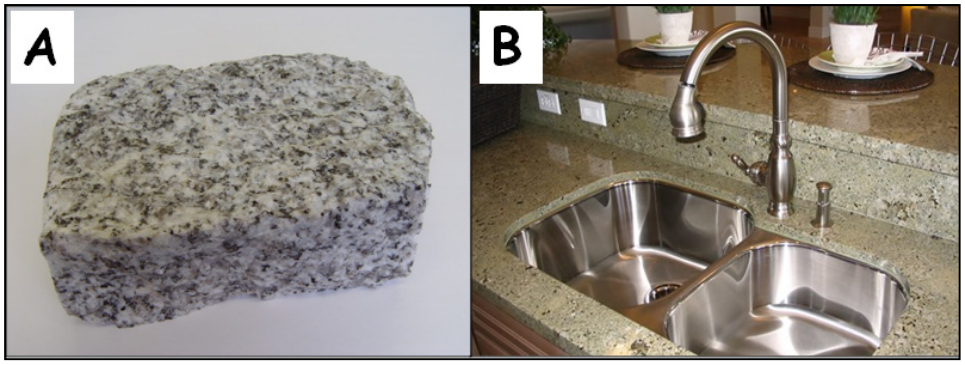

ROCKS

The rock in photograph **A** is sometimes used to make kitchen worktops, as shown in photograph **B**.

This rock is called:

Limestone ☐

Basalt ☐

Granite ☐

[tick ✓ the correct box]

4.

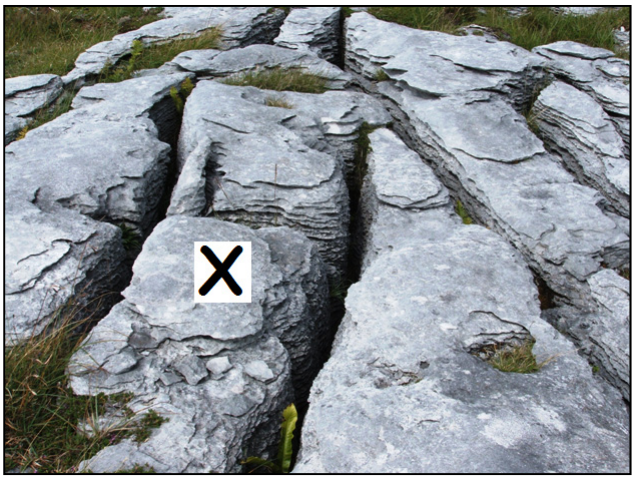

WEATHERING

This photograph shows a limestone pavement in the Burren, Co. Clare.

The feature labelled **X** is called a:

Clint ☐

Grike ☐

Swallow hole ☐

[tick ✓ the correct box]

5.

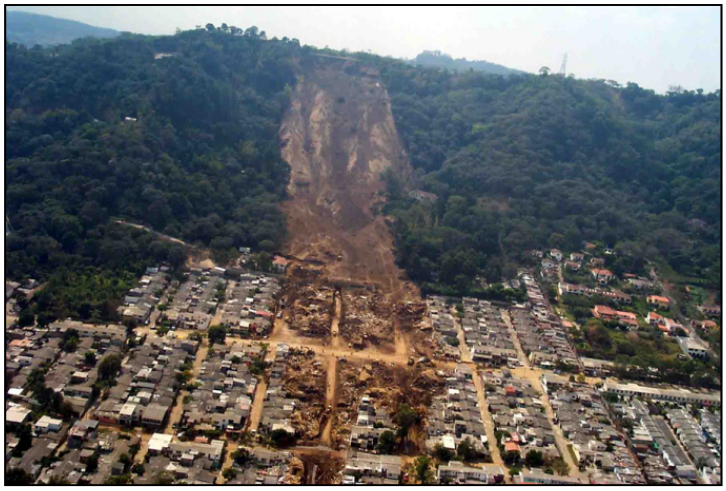

MASS MOVEMENT

The type of mass movement shown in the photograph above is:

A Bog burst ☐

Soil creep ☐

A Landslide ☐

An Avalanche ☐

[tick ✓ the correct box]

6. RIVER FEATURES

Which one of these river features is formed by **erosion**?

Delta ☐

Waterfall ☐

Leveé ☐

[tick ✓ the correct box]

7. ANSWER EITHER 7A OR 7B

7A. COASTAL PROCESSES

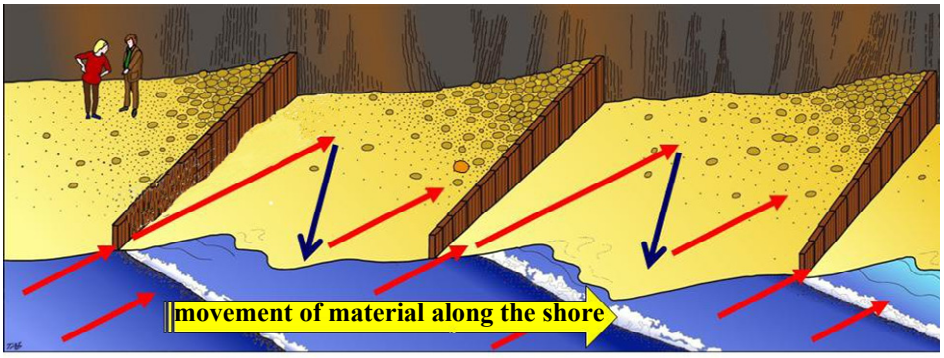

The diagram above shows how material is transported along the shore.

This process is called:

Erosion ☐

Longshore drift ☐

Suspension ☐

[tick ✓ the correct box]

OR

7B. GLACIATION

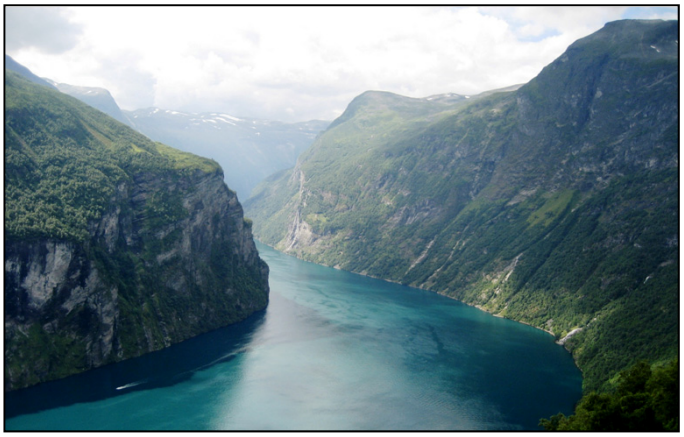

When the Ice Age ended, the meltwater caused the sea levels to rise, which flooded U-shaped valleys.

The feature shown in this photograph is called a:

Fiord ☐

Ria ☐

Corrie ☐

[tick ✓ the correct box]

8. ANSWER EITHER 8A OR 8B

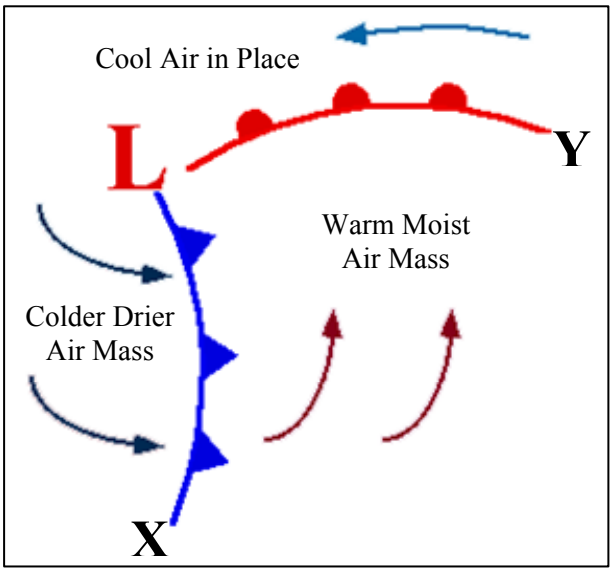

8A. WEATHER

Look carefully at this diagram showing weather fronts.

It shows:

A Warm Front at **X** and a Cold Front at **Y**. ☐

A Cold Front at **X** and a Warm Front at **Y**. ☐

[tick ✓ the correct box]

OR

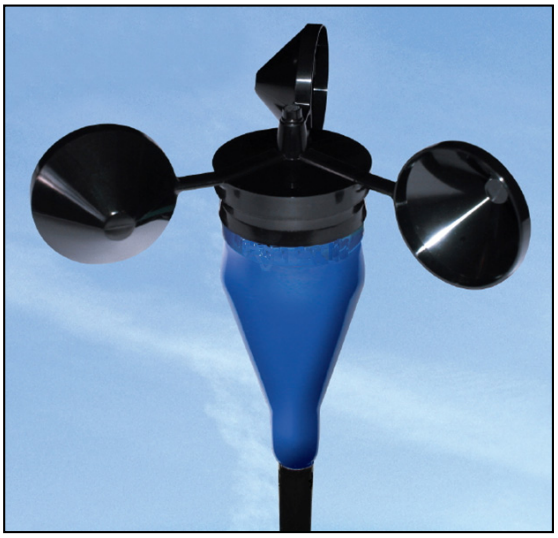

8B. WEATHER STATION

The weather instrument shown in this photograph measures windspeed.

It is called:

A Wind vane ☐

A Campbell Stokes recorder ☐

An Anemometer ☐

A Stevenson Screen ☐

[tick ✓ the correct box]

9. ANSWER EITHER 9A OR 9B

9A. COMMUNICATION LINKS

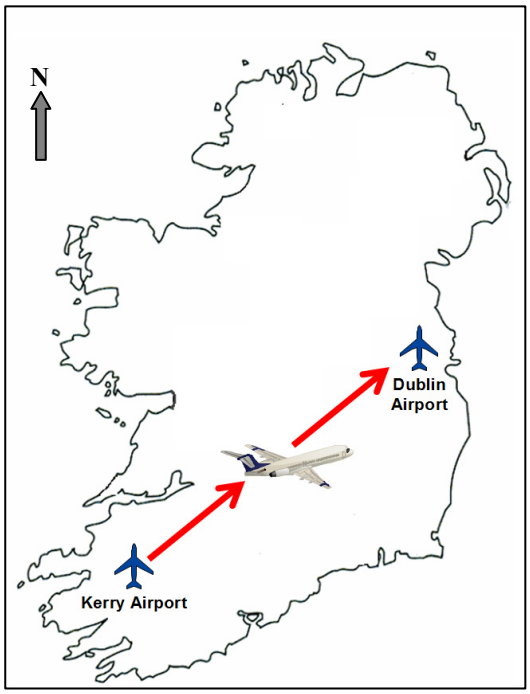

If you travelled by aeroplane from
Kerry airport to Dublin airport,
in which **direction** would you be travelling?

From North-East to South-West ☐

From South-East to North-West ☐

From South-West to North-East ☐

From South to North ☐

[tick ✓ the correct box]

OR

9B. DISTANCE ON A MAP

Look at the Ordnance Survey map supplied with this paper.

The distance in kilometres, in a straight line ('as the crow flies') from the Parking at **V 453 996** to the beach at **V 480 989** is:

2.8 kilometres ☐

5.6 kilometres ☐

11.2 kilometres ☐

[tick ✓ the correct box]

10. ANSWER EITHER 10A OR 10B

10A. POPULATION STUDIES

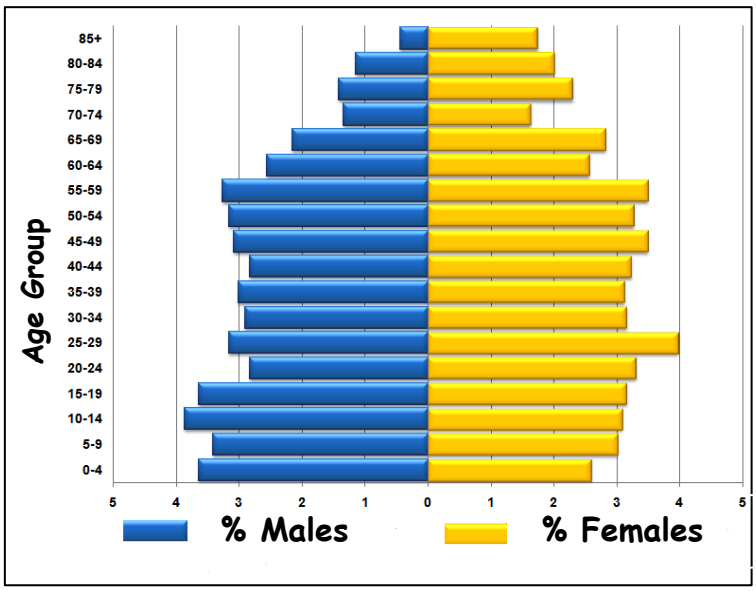

This pyramid shows the population structure of an Irish town in the 2006 census of population.

What is the percentage population of **females** in the 5 - 9 age group?

Adapted from CSO Small Area Population Statistics

- 3% ☐
- 4% ☐
- 5% ☐

[tick ✓ the correct box]

OR

10B. PEOPLE ON THE MOVE

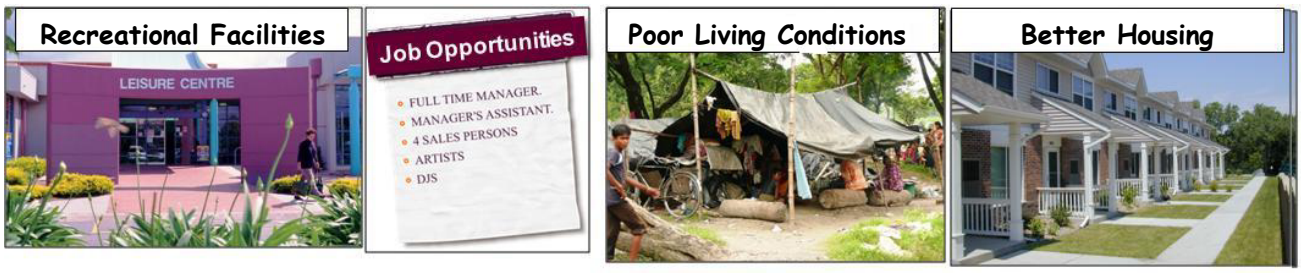

Look at the photographs above. Which one of these factors is most likely to cause people to move away from an area (Push Factor)?

- Good recreational facilities ☐
- Job opportunities ☐
- Poor living conditions ☐
- Better housing ☐

[tick ✓ the correct box]

11.

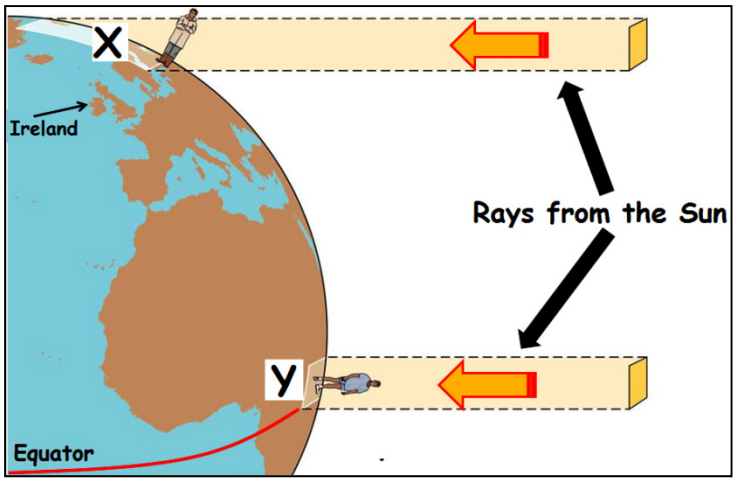

SOLAR ENERGY TO THE EARTH

Study the diagram above showing unequal heating of the earth's surface by the sun.

Which of the following statements is **TRUE**?

Heat from the sun is greatest in the northern hemisphere at **X**. ☐

Heat from the sun is greatest at the Equator at **Y**. ☐

[tick ✓ the correct box]

12.

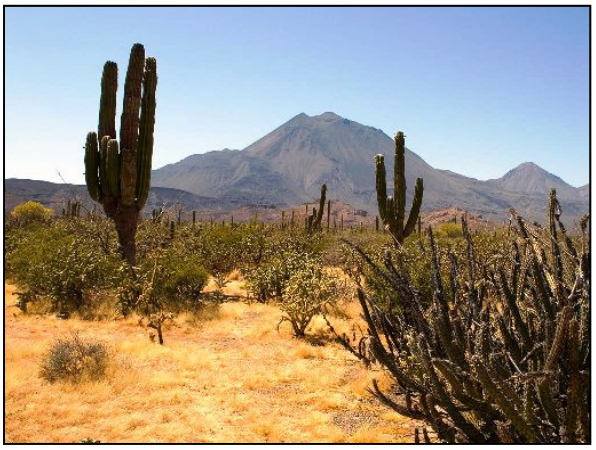

NATURAL VEGETATION

In which climate region / area would you expect to find the type of vegetation shown in the photograph?

Mediterranean ☐

Hot Desert ☐

Tundra ☐

Cool Temperate Oceanic ☐

[tick ✓ the correct box]

13. ECONOMIC ACTIVITIES

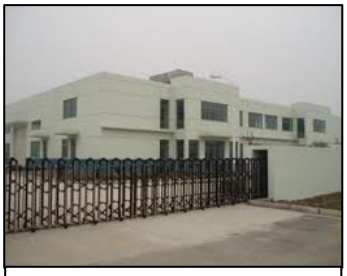

Factory

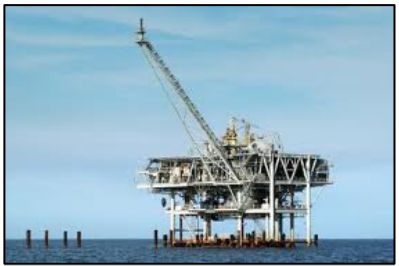

Gas Rig

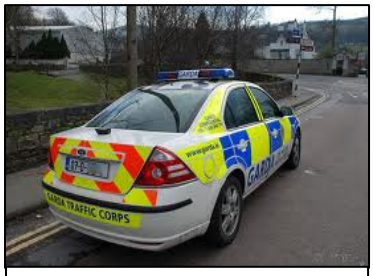

Garda

Which of the photographs above shows an example of a primary economic activity?

Factory ☐

Gas Rig ☐

Garda ☐

[tick ✓ the correct box]

14.

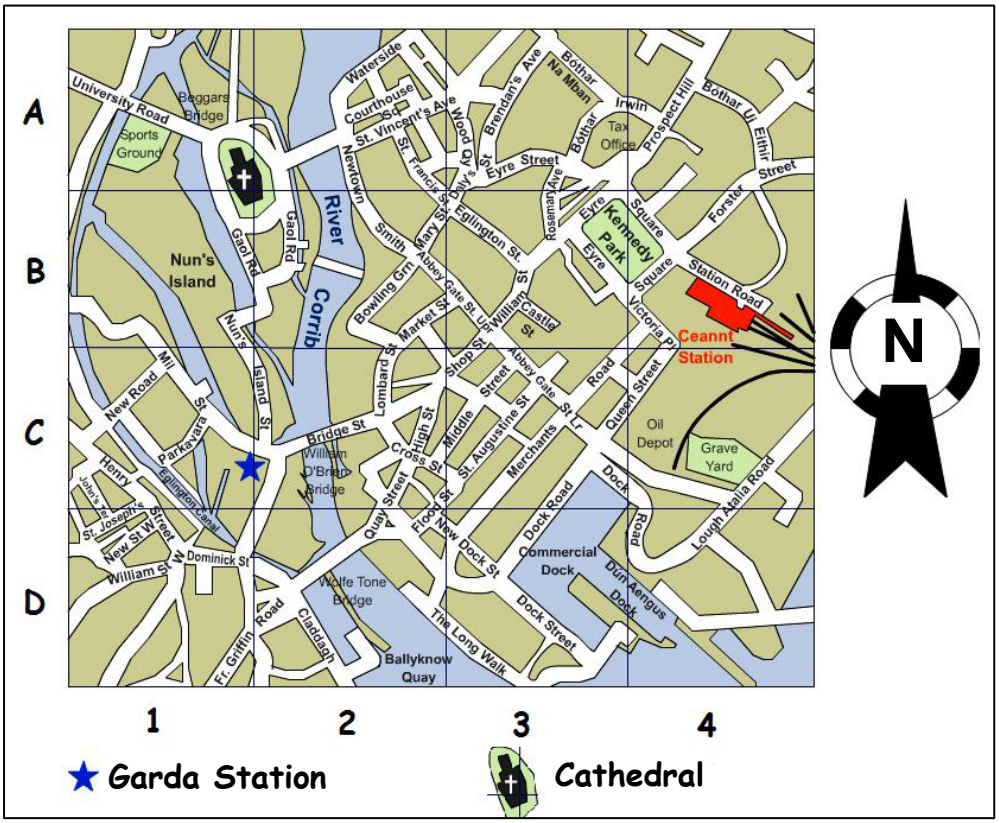

STREET MAP LOCATIONS

Look at the street map of Galway city centre above and circle the correct answer in **each** of the statements below.

- An example of a recreational facility in the north-west of the area shown is ***Kennedy Park / the Sports ground***.
- Commercial Dock and Dun Aengus Dock are in the ***north-east / south-east*** of the area shown.
- In the east of the area shown ***Ceannt Station / the River Corrib*** is an example of a transport facility.

15.

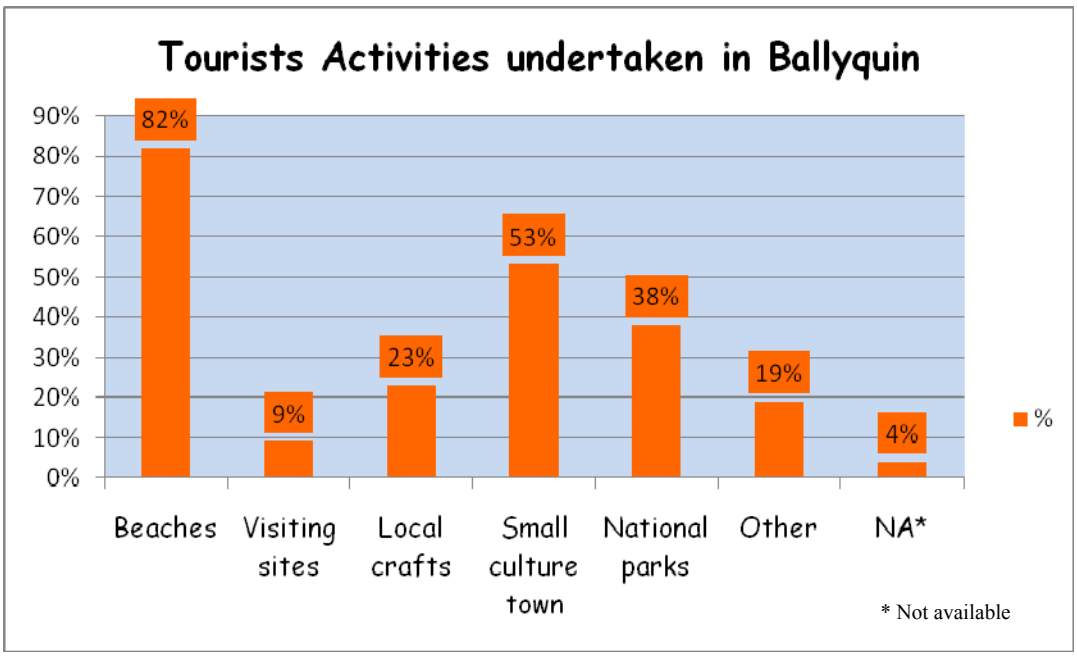

TOURISM STATISTICS

This chart shows activities undertaken by tourists during their stay in Ballyquin.

Which of the following statements is **TRUE**?

Visits to beaches 53%, visits to national parks 38% ☐

Visits to small culture town 53%, visits to national parks 19% ☐

Visits to beaches 82%, visits to small culture town 53% ☐

[tick ✓ the correct box]

16. AERIAL PHOTOGRAPH

Study the aerial photograph of Dingle/An Daingean provided.

The playing field is located in the:

Left foreground ☐

Right background ☐

Right foreground ☐

[tick ✓ the correct box]

17.

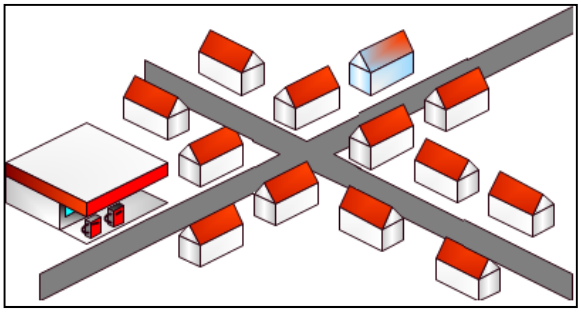

SETTLEMENT PATTERNS

The type of settlement pattern shown in this picture is:

Scattered ☐

Nucleated ☐

Historic ☐

[tick ✓ the correct box]

18. GRID REFERENCES

Look at the Ordnance Survey map supplied with this paper.

The service available at grid reference **Q 446 014** is a:

Garda Station ☐

Fire Station ☐

Post Office ☐

Tourist Information Centre ☐

[tick ✓ the correct box]

19. GRID REFERENCES

Look at the Ordnance Survey map supplied with this paper.

What is the grid reference for the Youth Hostel south-east of Dingle/An Daingean?

V 52 99 ☐

Q 46 00 ☐

Q 51 05 ☐

Q 47 00 ☐

[tick ✓ the correct box]

20.

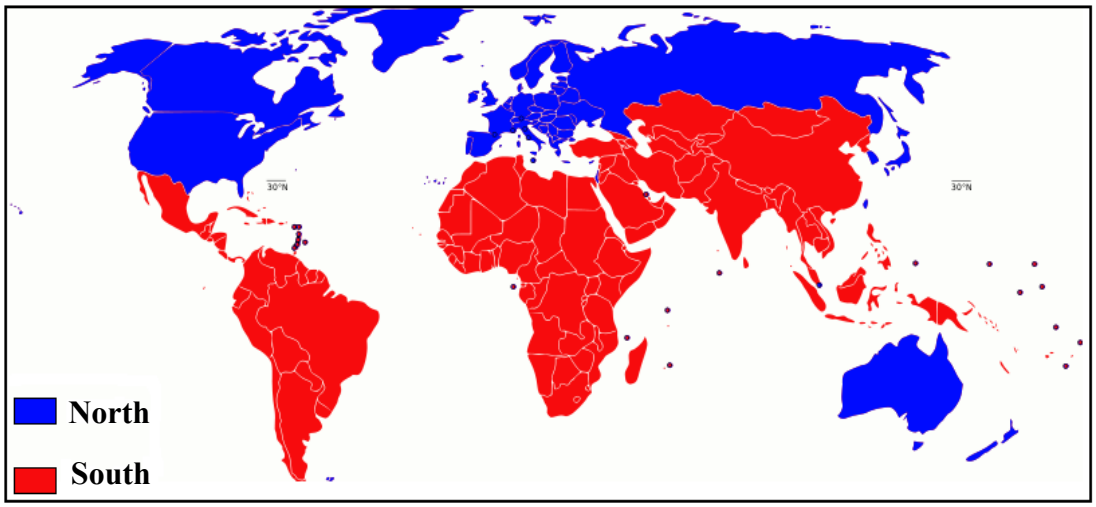

GLOBAL INEQUALITY

There is a general view that the world is divided into 'the rich North' and 'the poor South'.

In the South:

The countries owe very little money to banks ☐

The population is decreasing ☐

Most people work in offices and shops ☐

Many young children die from hunger and disease ☐

[tick ✓ the correct box]

Blank Page

Blank Page

Blank Page