Coimisiún na Scrúduithe Stáit
State Examinations Commission

JUNIOR CERTIFICATE EXAMINATION, 2005

GEOGRAPHY – ORDINARY LEVEL

SECTION 2

MONDAY, 13 JUNE - AFTERNOON, 1.30 to 3.30

SECTION 1 of this paper is in a separate folder, where spaces are provided for your answers.

N.B. PLEASE REMEMBER TO RETURN YOUR FOLDER WITH YOUR ANSWER-BOOK

SECTION 2 (90 MARKS)

Answer **THREE** questions

All questions carry equal marks

1. RIVERS

A. Landforms

- Name **ONE** landform formed by **river erosion.**
  Describe – with the help of diagrams – how the named landform was formed.

- Name **ONE** landform formed by **river deposition.**
  Describe – with the help of diagrams – how the named landform was formed.

[12]

B. Rivers are used by people for many different purposes.
Describe **THREE** ways in which people use rivers.

[12]

C. Rivers can also create problems for people.
Describe **ONE** example of this.

[6]

2. AERIAL PHOTOGRAPH

Study the Aerial photograph of Mullingar supplied with this paper.

[**HINT:** Remember – This is an **oblique photograph**. Therefore, you should use the correct terms: e.g. Left Background, Right Foreground, etc].

A. Draw a sketch map of the part of Mullingar shown on the photograph. **Mark** and **identify** the following on your sketch map:

- **TWO** Churches
- A Car park
- A residential area (housing)
- **TWO** connecting roads
- An area of Parkland

[14]

B. Mullingar is a large and busy town and has a lot of traffic.

(i) Explain **TWO** reasons why traffic congestion happens so often in Irish towns and cities. [8]

(ii) Imagine you are in charge of traffic for Mullingar. Describe **ONE** method you might use to ease traffic congestion. [4]

C. Using evidence from the aerial photograph, name **TWO** of the **services** available in Mullingar.

[4]

3. ORDNANCE SURVEY MAP

Look at the Ordnance survey map supplied with this paper.

A. Draw a sketch-map of the area shown on the O.S. map.
On the sketch, **mark and identify** the following:

- The built-up area of Mullingar town
- The Royal Canal
- The railway lines
- The Nature Reserve
- An area of coniferous forest

[12]

B. Transport.

Name and describe **THREE** methods of transport which can be seen on this map.
[12]

C. Suppose you wish to write a letter to a friend abroad, describing some of the main tourist attractions of this region, if your friend came to visit it.
In your letter, describe **TWO** important tourist attractions which can be seen from **either** the map **or** the aerial photograph, **or both.**

[6]

4. A FACTORY AS A SYSTEM

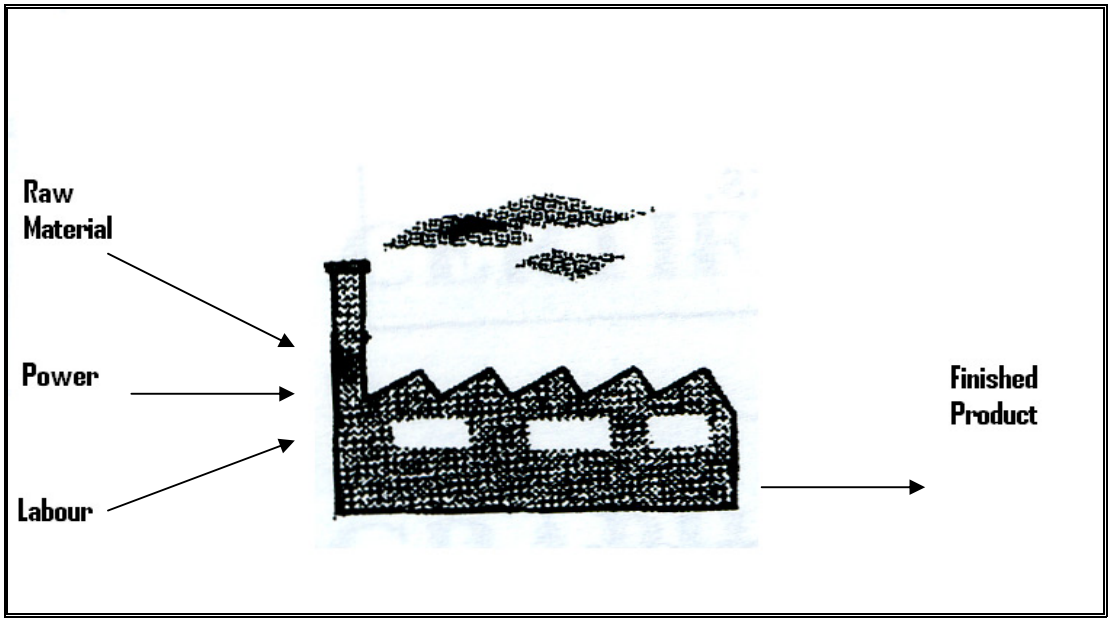

Examine this diagram, which shows how a **factory** can be described as a system – with **inputs, processes and outputs.**

A. Name a factory that you have studied.
Name **TWO** inputs, **TWO** processes and **ONE** output of the factory.
[8]

B. Referring to the factory that you named above, describe **THREE** reasons why it has developed at its present location.
[12]

C. Describe **TWO** ways in which a factory may cause damage to the environment.
[10]

5. A GEOGRAPHICAL MIX

Attempt ANY THREE of the questions: A, B, C, D.

A. Fossil Fuels and Energy

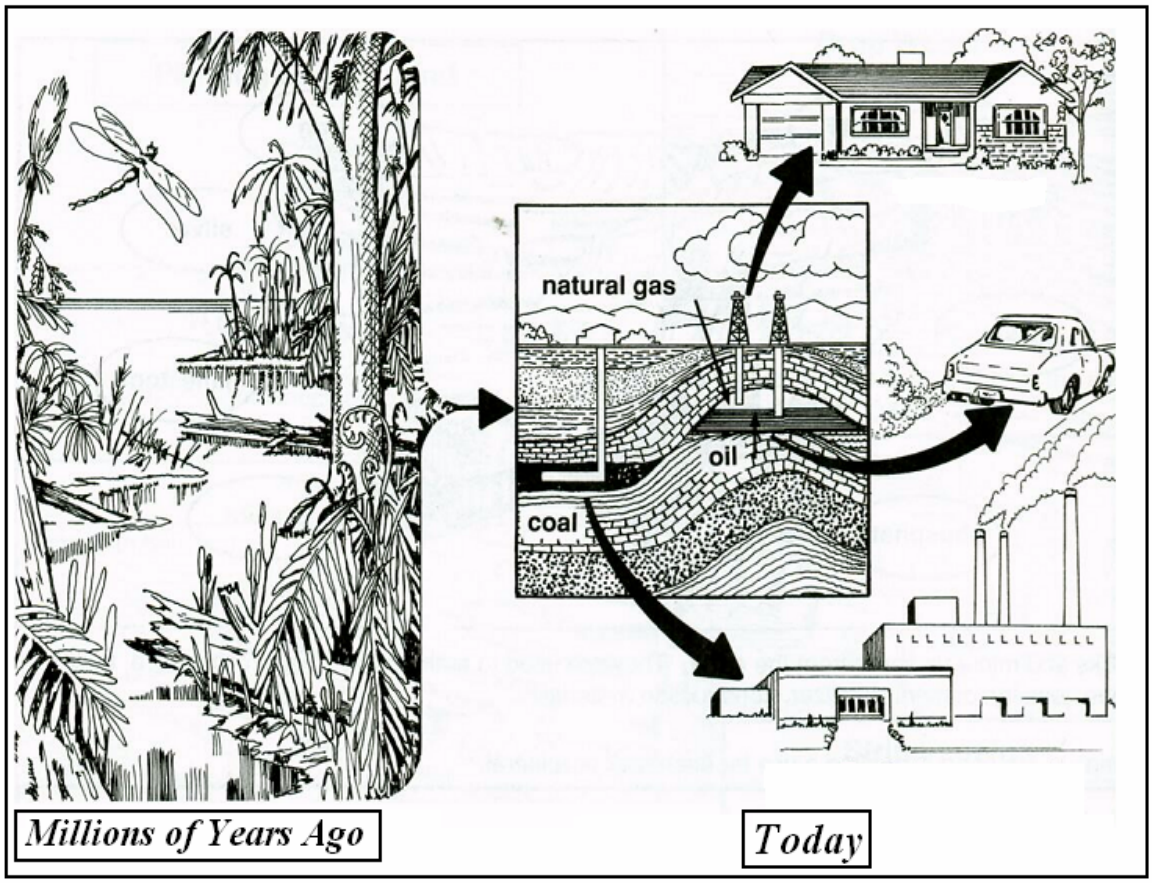

Examine the pictures above, which refer to fossil fuels used in today's world.

(i) Explain briefly how fossil fuels are formed. [3]

(ii) List **THREE** ways in which fossil fuels are used today. [3]

(iii) Explain why it is necessary to reduce the amount of fossil fuels which are burned. [4]

[Question 5 continues on next page]

5. A GEOGRAPHICAL MIX *continued*

B. The Importance of Water

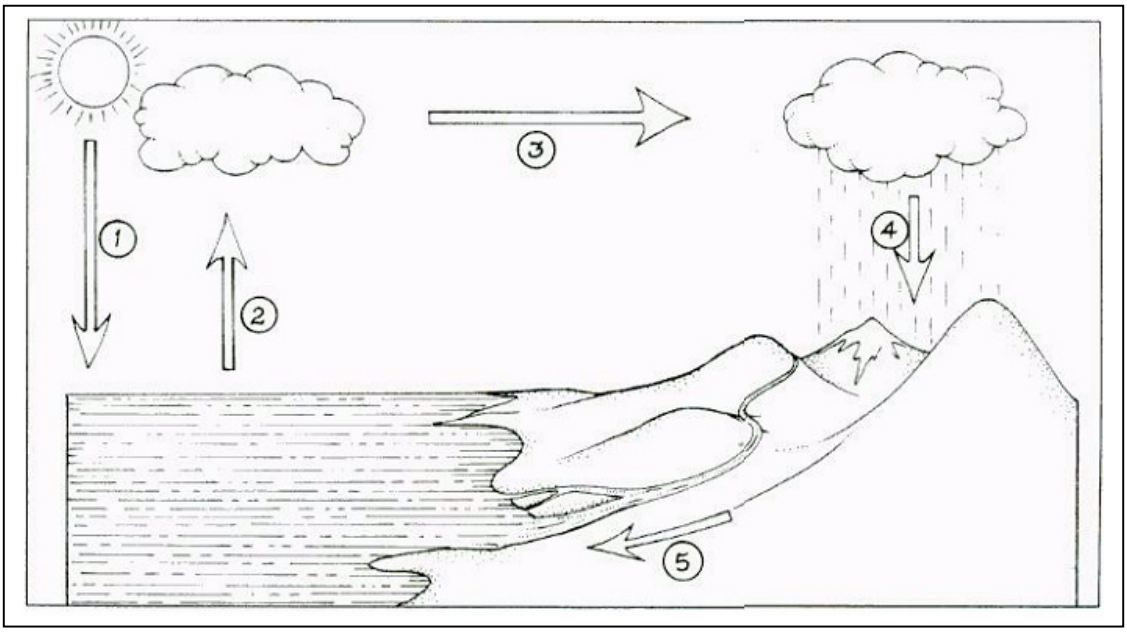

Study this diagram carefully and answer the questions that follow.

(i) Explain how this diagram shows that water is a **renewable** resource [4]

(ii) Explain how the building of a large Hydro Electric Dam can affect the course of a river. [4]

(iii) Name **ONE** way in which human activities can pollute or destroy water resources. [2]

[Question 5 continues on next page]

5. A GEOGRAPHICAL MIX *continued*

C. Development in Cities

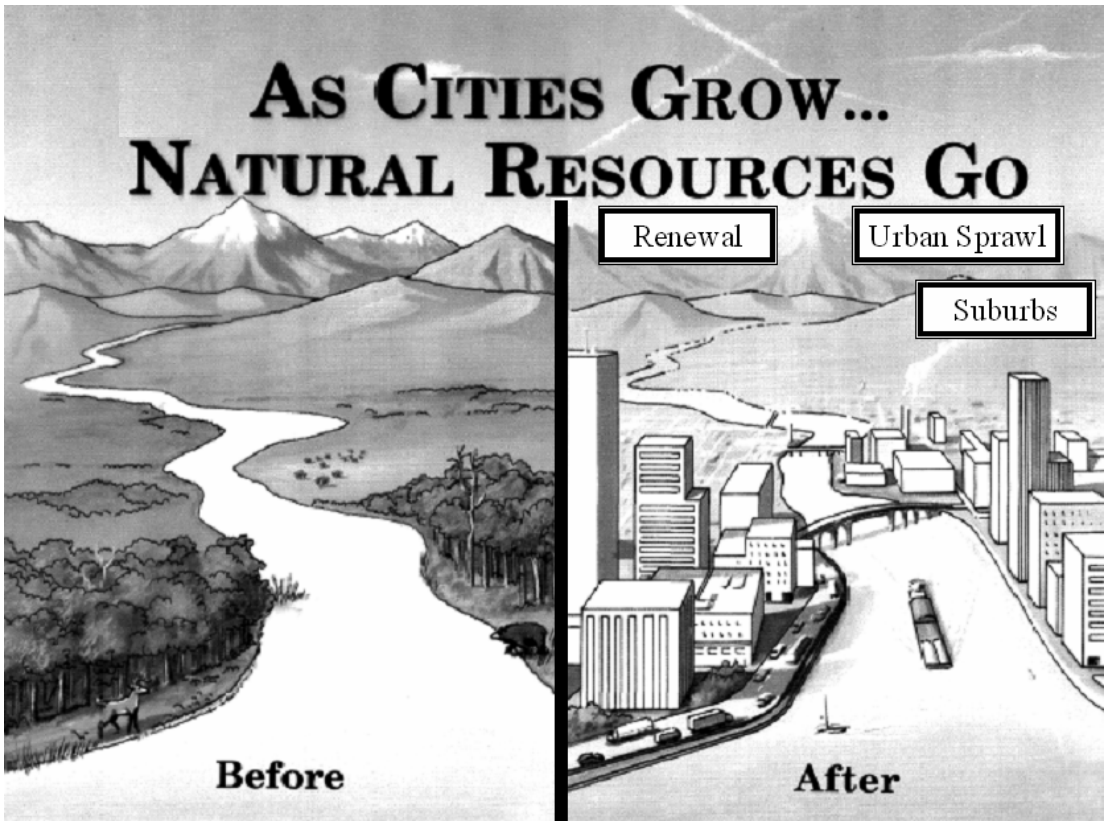

Use this diagram to help you answer the following.

(i). Rewrite the following sentences in your answer book using the correct word or phrase.

(a) Houses built around the edges of a city are known as **industrial estates / suburbs.** [2]

(b) The rebuilding of old housing areas in the inner city is known as **redevelopment / renewal** [2]

(c) **Rural to urban migration / urban to rural migration** has greatly increased the size of Dublin. [2]

(ii) ***"As cities grow natural resources go"***
Use the diagram above and name **TWO** natural resources that are lost or affected due to the growth of the city. [4]

[Question 5 continues on next page]

5. A GEOGRAPHICAL MIX *continued*

D. Statistical Diagrams in Geography - Women in the Work Force in Ireland

Study the pie charts below and answer the questions that follow.

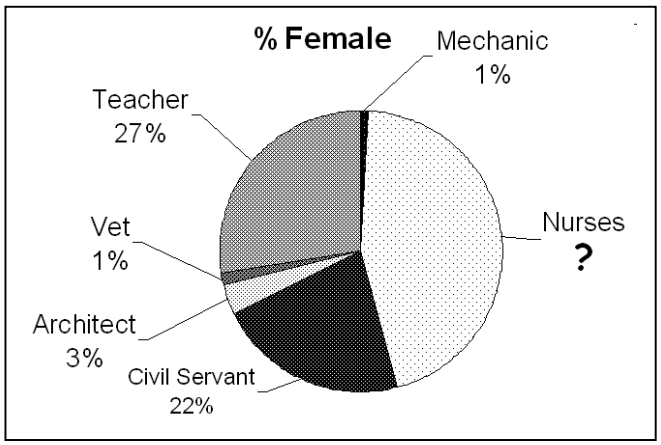

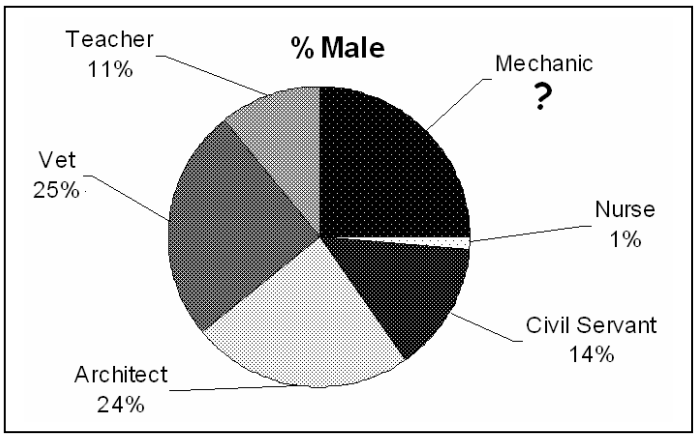

(i) What percentage of females are nurses in Ireland? [2]

(ii) Explain **TWO** of the major differences between the types of jobs that men and women in Ireland have.
Give examples from the charts to support your answer.
[4]

(iii) Do you think the pattern of jobs is changing? Explain your answer. [4]

Blank Page

Blank Page

Blank Page